General Algebra II
Lesson #1 Unit 6
Class Worksheet #1
For Worksheets #1 & #3

General Algebra II Unit 6 Class WS #1

General Algebra II Unit 6 Class WS #1

Relation:

General Algebra II Unit 6 Class WS #1

Relation: A relation is a set of ordered pairs.

General Algebra II Unit 6 Class WS #1

Relation: A relation is a set of ordered pairs.

A relation is given using the listing method in each problem.

General Algebra II Unit 6 Class WS #1

Relation: A relation is a set of ordered pairs.

A relation is given using the listing method in each problem.

(a) Graph the relation.

General Algebra II Unit 6 Class WS #1

Relation: A relation is a set of ordered pairs.

A relation is given using the listing method in each problem.

(a) Graph the relation.

(b) Complete the mapping diagram for the relation.

General Algebra II Unit 6 Class WS #1

Relation: A relation is a set of ordered pairs.

A relation is given using the listing method in each problem.

(a) Graph the relation.

General Algebra II Unit 6 Class WS #1

Relation: A relation is a set of ordered pairs.

A relation is given using the listing method in each problem.

(a) Graph the relation.

1. $A = \{ (-5, 6), (-3, 3), (-1, 0), (1, -3), (3, -6) \}$

General Algebra II Unit 6 Class WS #1

Relation: A relation is a set of ordered pairs.

A relation is given using the listing method in each problem.

(a) Graph the relation.

1. A = { (-5 , 6) , (-3 , 3) , (-1 , 0) , (1, -3) , (3 , -6) }

a.

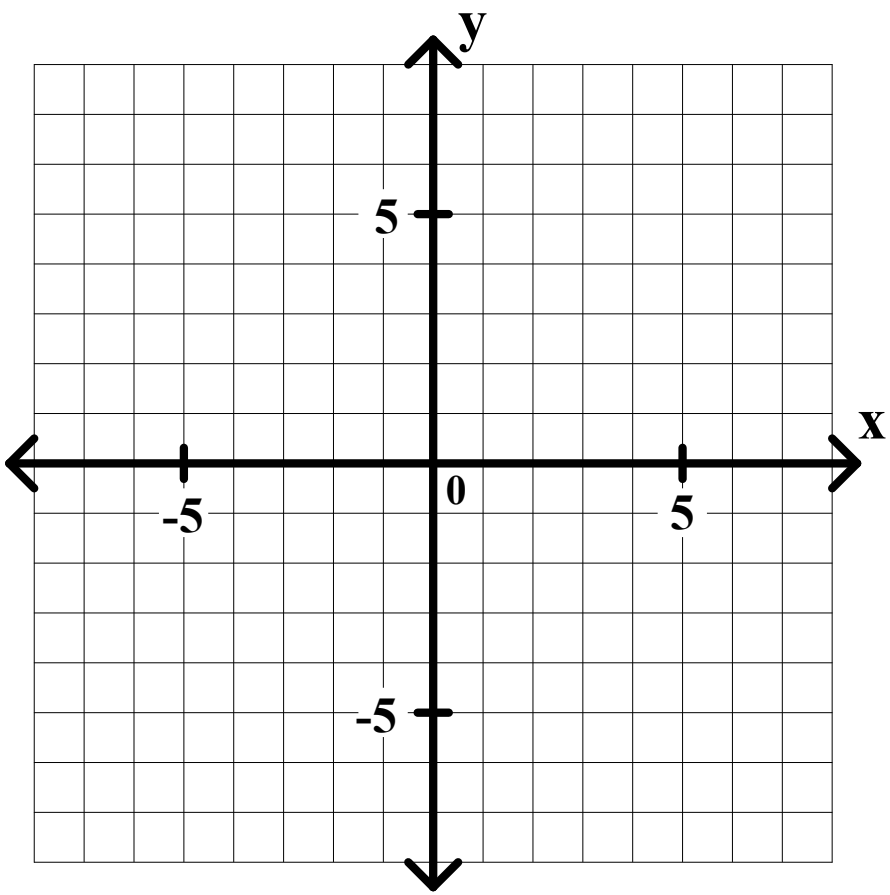

General Algebra II Unit 6 Class WS #1

Relation: A relation is a set of ordered pairs.

A relation is given using the listing method in each problem.

(a) Graph the relation.

1. A = { (-5 , 6) , (-3 , 3) , (-1 , 0) , (1, -3) , (3 , -6) }

a.

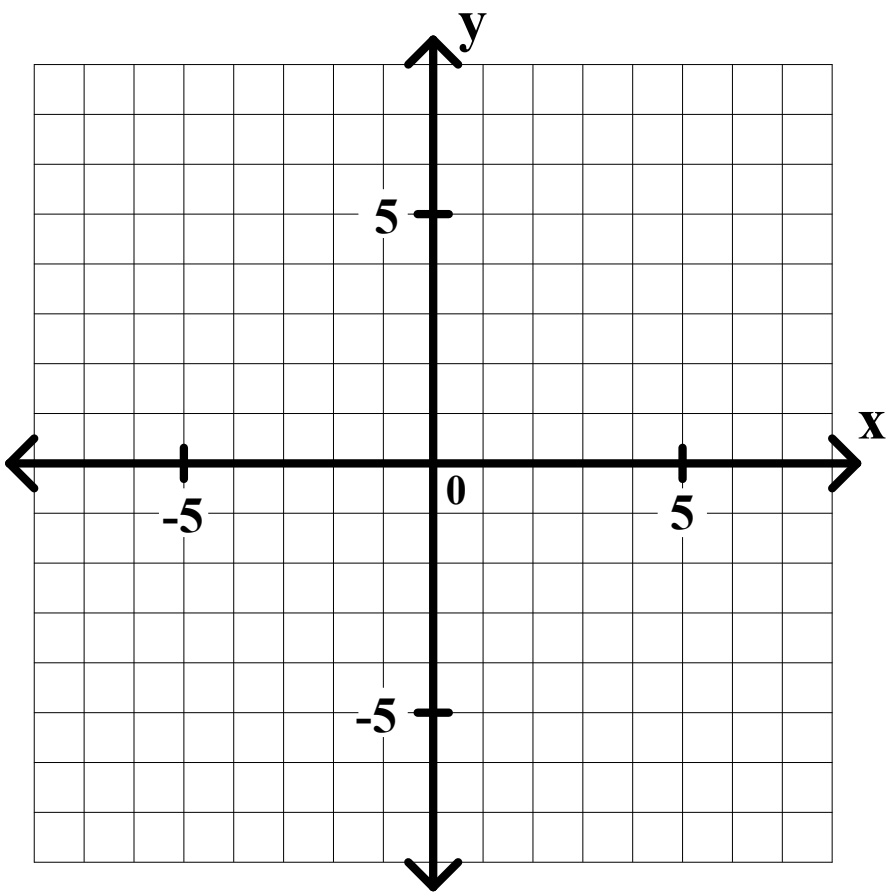

General Algebra II Unit 6 Class WS #1

Relation: A relation is a set of ordered pairs.

A relation is given using the listing method in each problem.

(a) Graph the relation.

1. A = { (-5 , 6) , (-3 , 3) , (-1 , 0) , (1, -3) , (3 , -6) }

a.

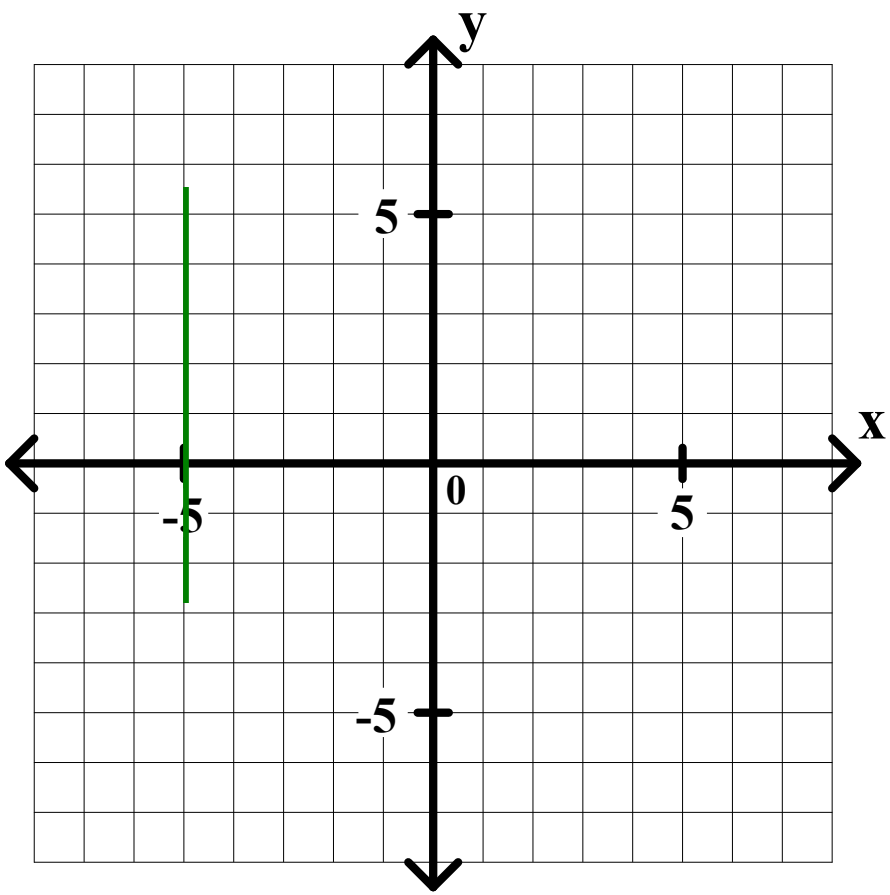

General Algebra II Unit 6 Class WS #1

Relation: A relation is a set of ordered pairs.

A relation is given using the listing method in each problem.

(a) Graph the relation.

1. A = { (-5 , 6) , (-3 , 3) , (-1 , 0) , (1, -3) , (3 , -6) }

a.

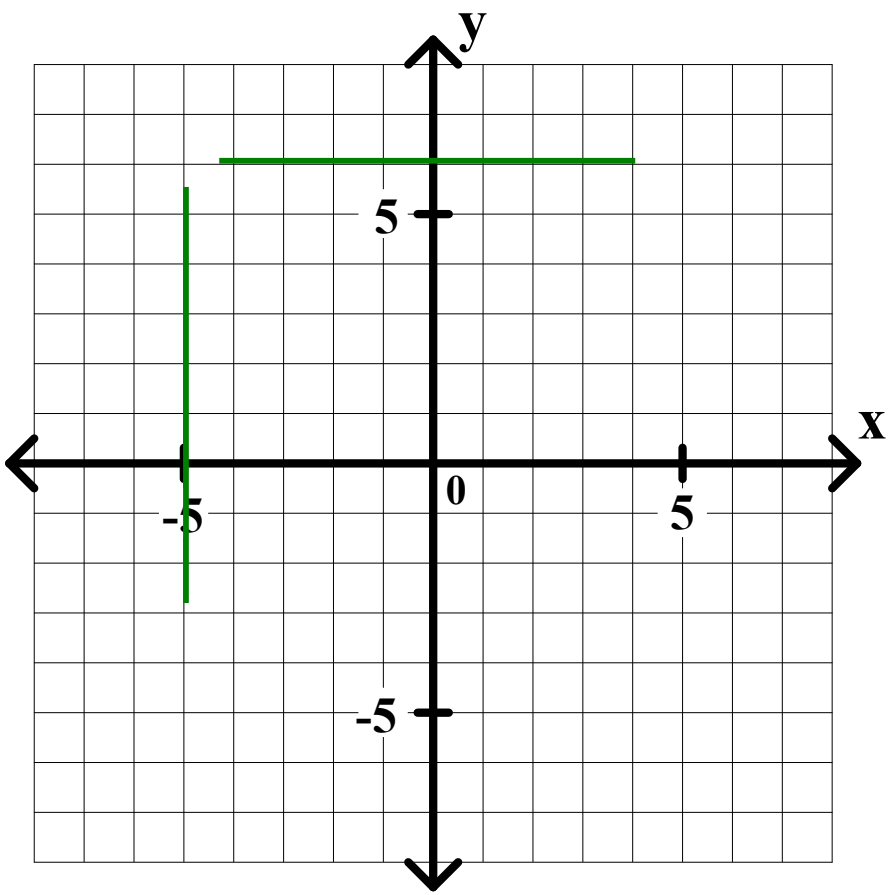

General Algebra II Unit 6 Class WS #1

Relation: A relation is a set of ordered pairs.

A relation is given using the listing method in each problem.

(a) Graph the relation.

1. A = { (-5 , 6) , (-3 , 3) , (-1 , 0) , (1, -3) , (3 , -6) }

a.

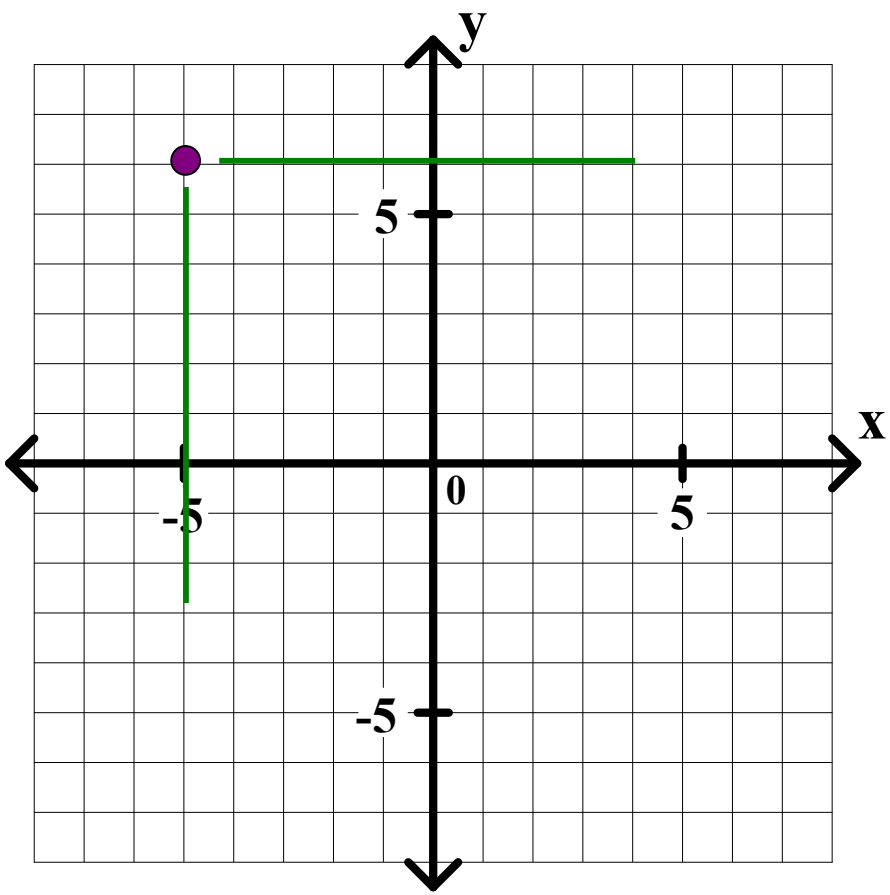

General Algebra II Unit 6 Class WS #1

Relation: A relation is a set of ordered pairs.

A relation is given using the listing method in each problem.

(a) Graph the relation.

1. A = { (-5 , 6) , (-3 , 3) , (-1 , 0) , (1, -3) , (3 , -6) }

a.

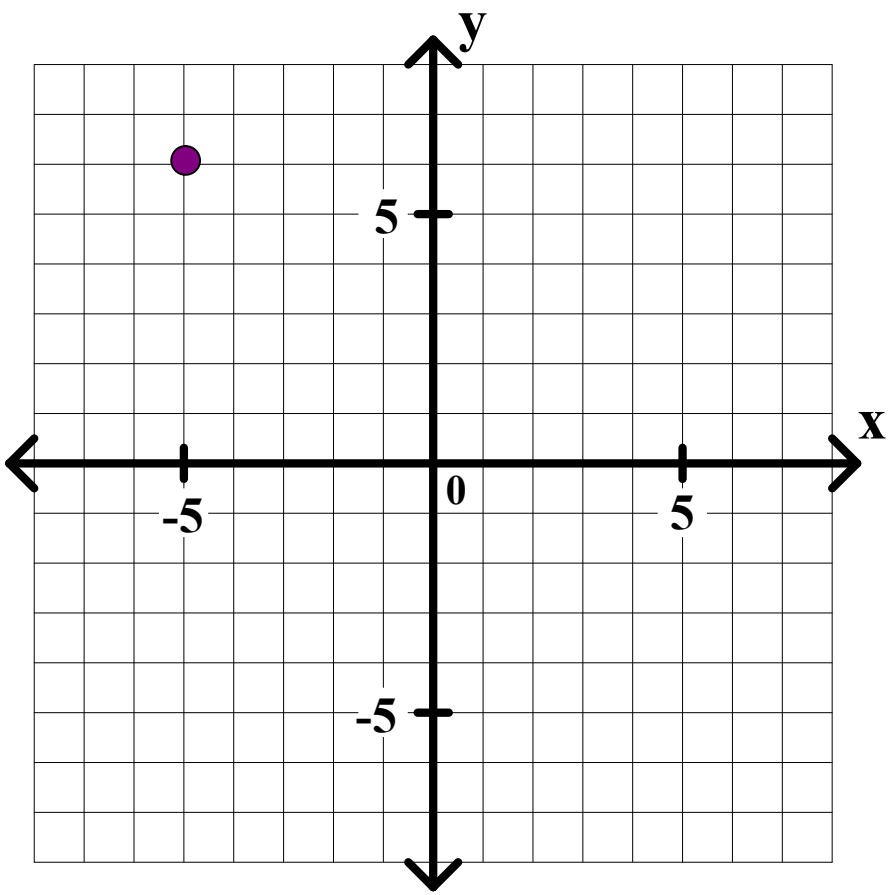

General Algebra II Unit 6 Class WS #1

Relation: A relation is a set of ordered pairs.

A relation is given using the listing method in each problem.

(a) Graph the relation.

1. A = { (-5 , 6) , (-3 , 3) , (-1 , 0) , (1, -3) , (3 , -6) }

a.

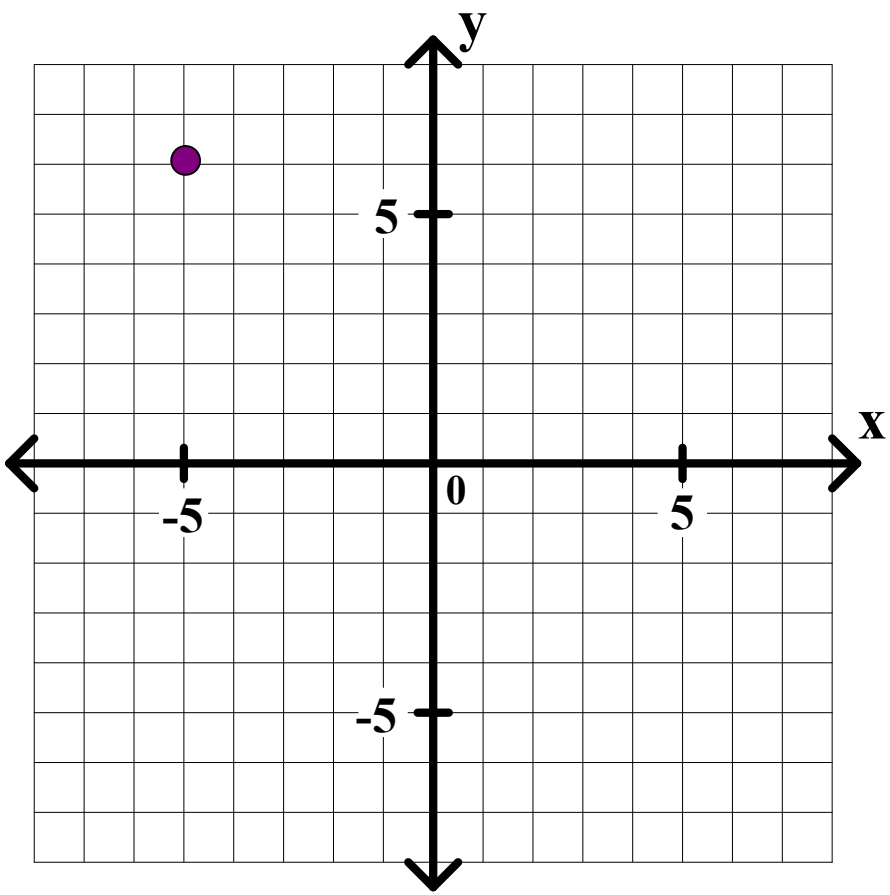

General Algebra II Unit 6 Class WS #1

Relation: A relation is a set of ordered pairs.

A relation is given using the listing method in each problem.

(a) Graph the relation.

1. A = { (-5 , 6) , (-3 , 3) , (-1 , 0) , (1, -3) , (3 , -6) }

a.

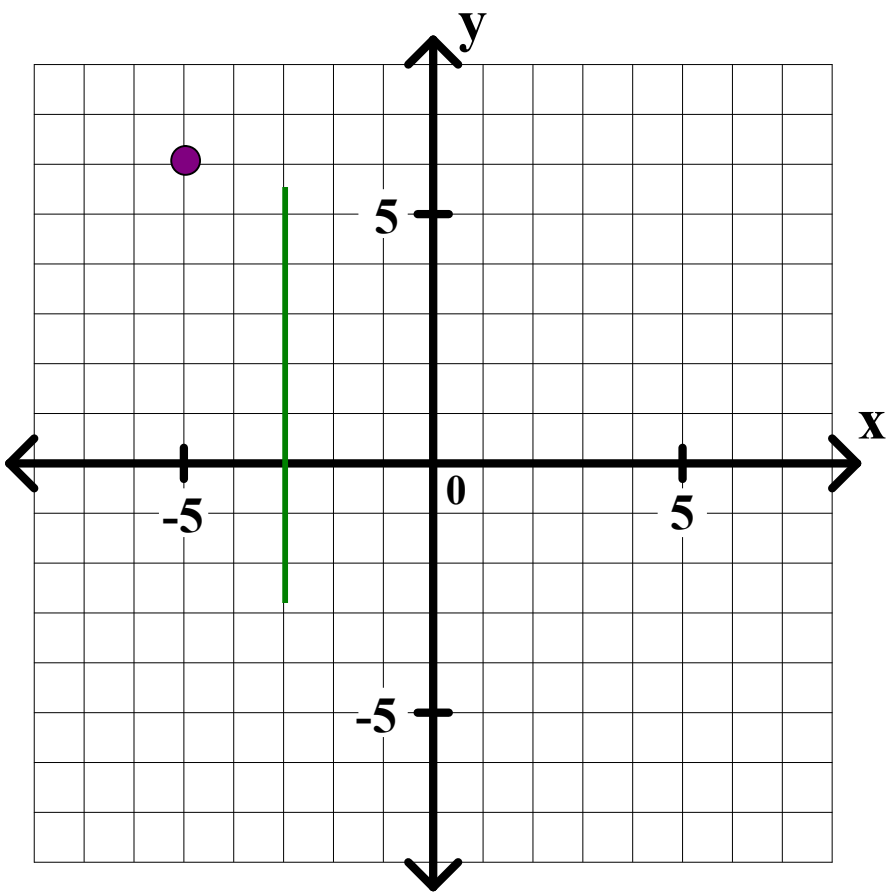

General Algebra II Unit 6 Class WS #1

Relation: A relation is a set of ordered pairs.

A relation is given using the listing method in each problem.

(a) Graph the relation.

1. A = { (-5 , 6) , (-3 , 3) , (-1 , 0) , (1, -3) , (3 , -6) }

a.

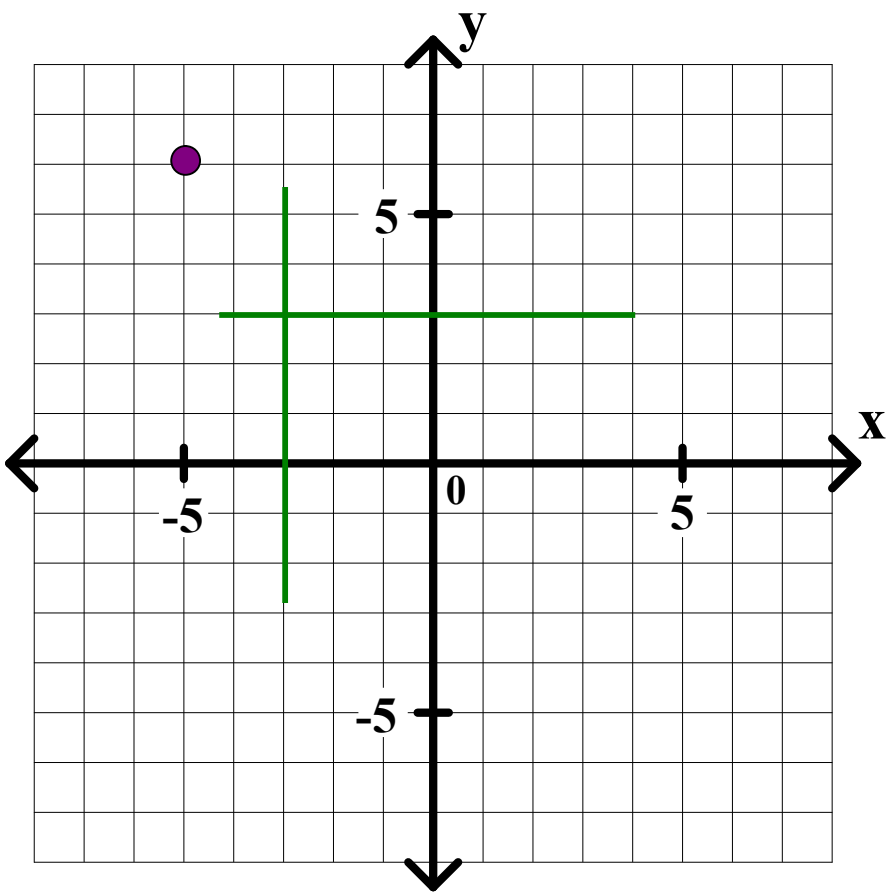

General Algebra II Unit 6 Class WS #1

Relation: A relation is a set of ordered pairs.

A relation is given using the listing method in each problem.

(a) Graph the relation.

1. A = { (-5 , 6) , (-3 , 3) , (-1 , 0) , (1, -3) , (3 , -6) }

a.

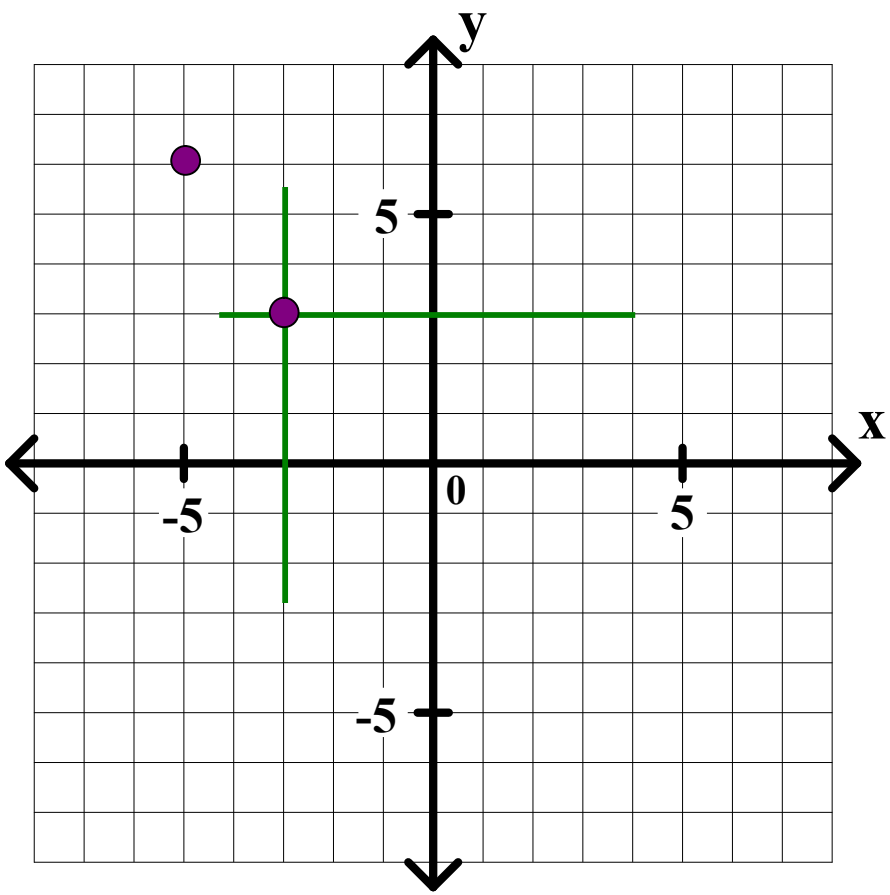

General Algebra II Unit 6 Class WS #1

Relation: A relation is a set of ordered pairs.

A relation is given using the listing method in each problem.

(a) Graph the relation.

1. A = { (-5 , 6) , (-3 , 3) , (-1 , 0) , (1, -3) , (3 , -6) }

a.

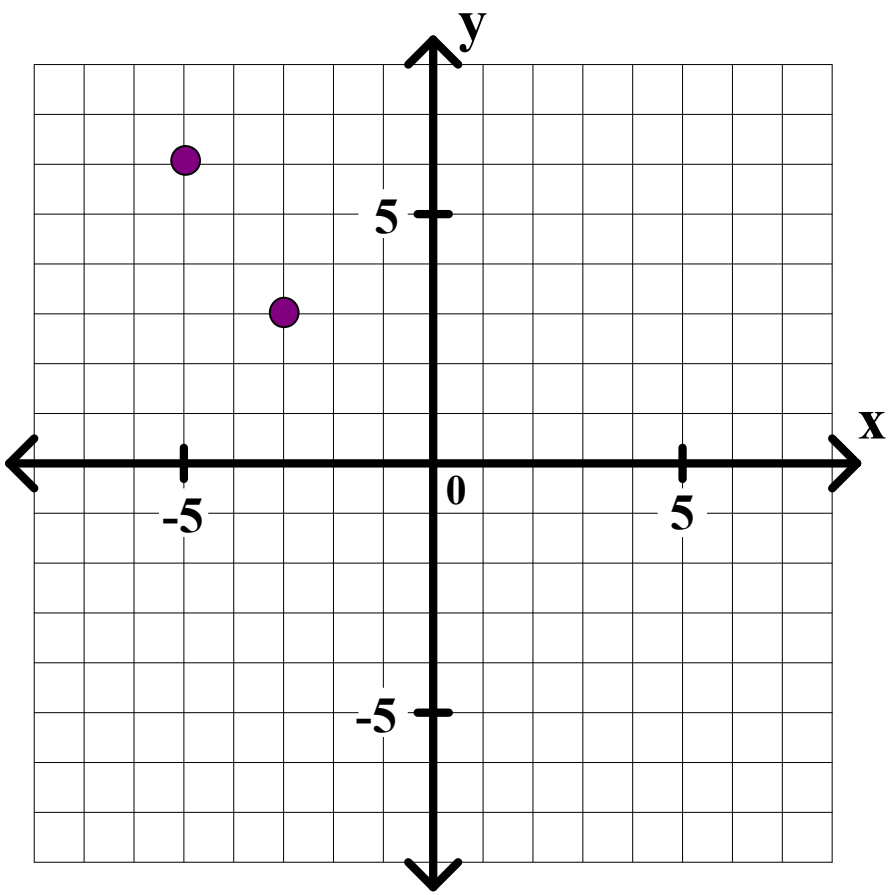

General Algebra II Unit 6 Class WS #1

Relation: A relation is a set of ordered pairs.

A relation is given using the listing method in each problem.

(a) Graph the relation.

1. A = { (-5 , 6) , (-3 , 3) , (-1 , 0) , (1, -3) , (3 , -6) }

a.

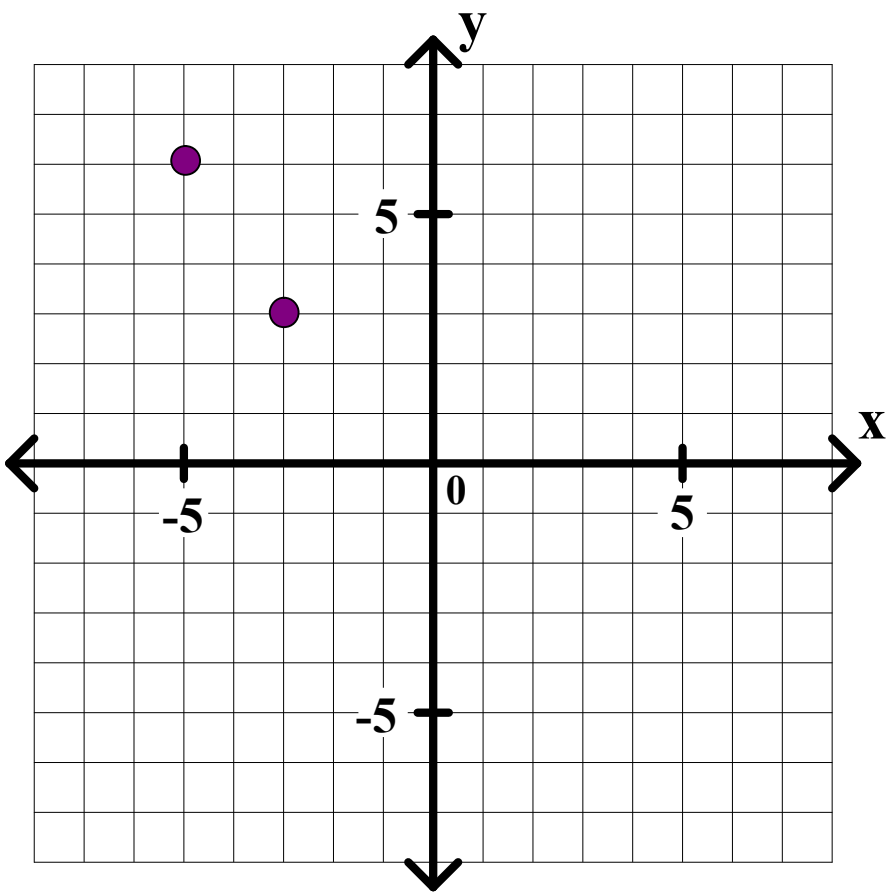

General Algebra II Unit 6 Class WS #1

Relation: A relation is a set of ordered pairs.

A relation is given using the listing method in each problem.

(a) Graph the relation.

1. A = { (-5 , 6) , (-3 , 3) , (-1 , 0) , (1, -3) , (3 , -6) }

a.

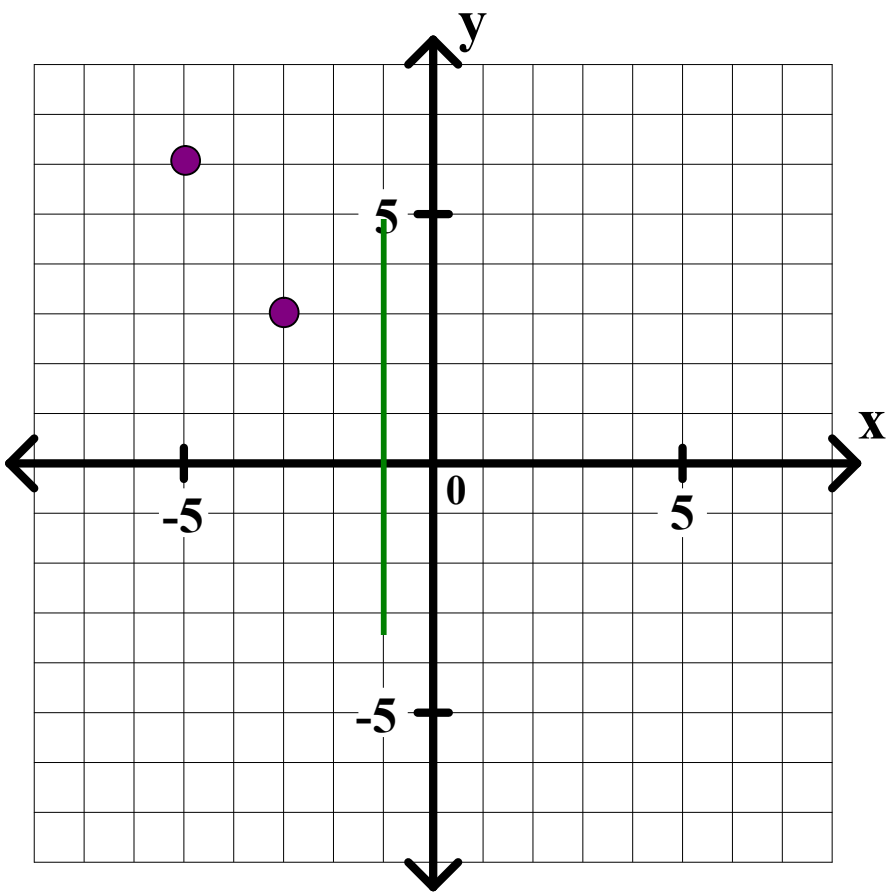

General Algebra II Unit 6 Class WS #1

Relation: A relation is a set of ordered pairs.

A relation is given using the listing method in each problem.

(a) Graph the relation.

1. A = { (-5 , 6) , (-3 , 3) , (-1 , 0) , (1, -3) , (3 , -6) }

a.

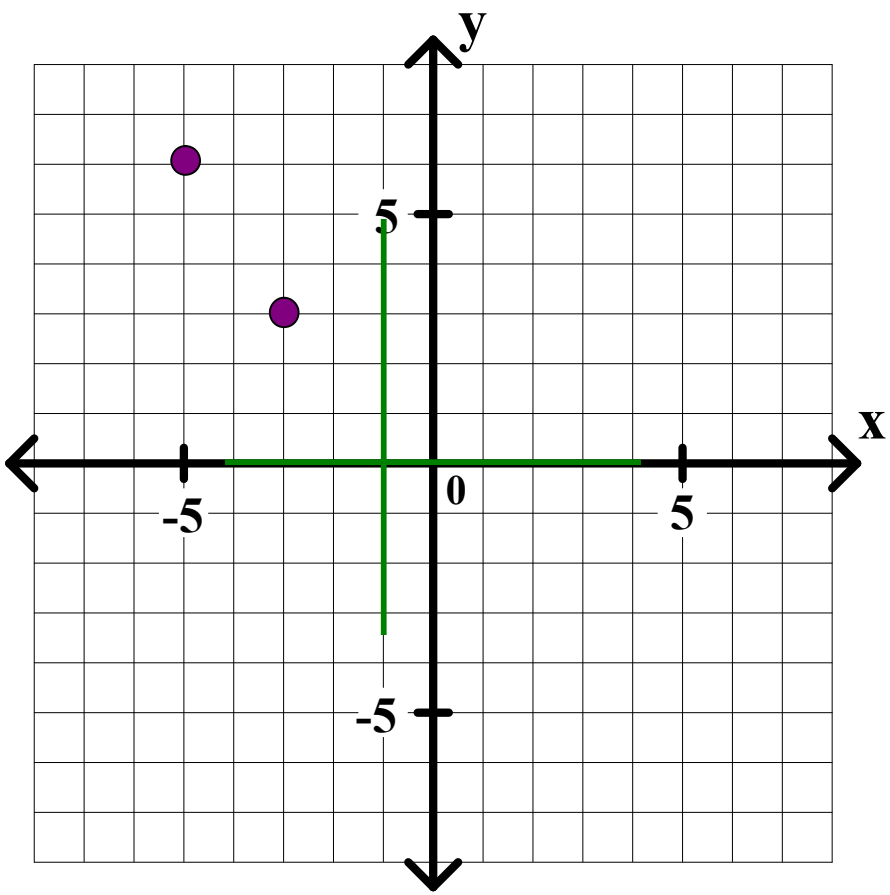

General Algebra II Unit 6 Class WS #1

Relation: A relation is a set of ordered pairs.

A relation is given using the listing method in each problem.

(a) Graph the relation.

1. A = { (-5 , 6) , (-3 , 3) , (-1 , 0) , (1, -3) , (3 , -6) }

a.

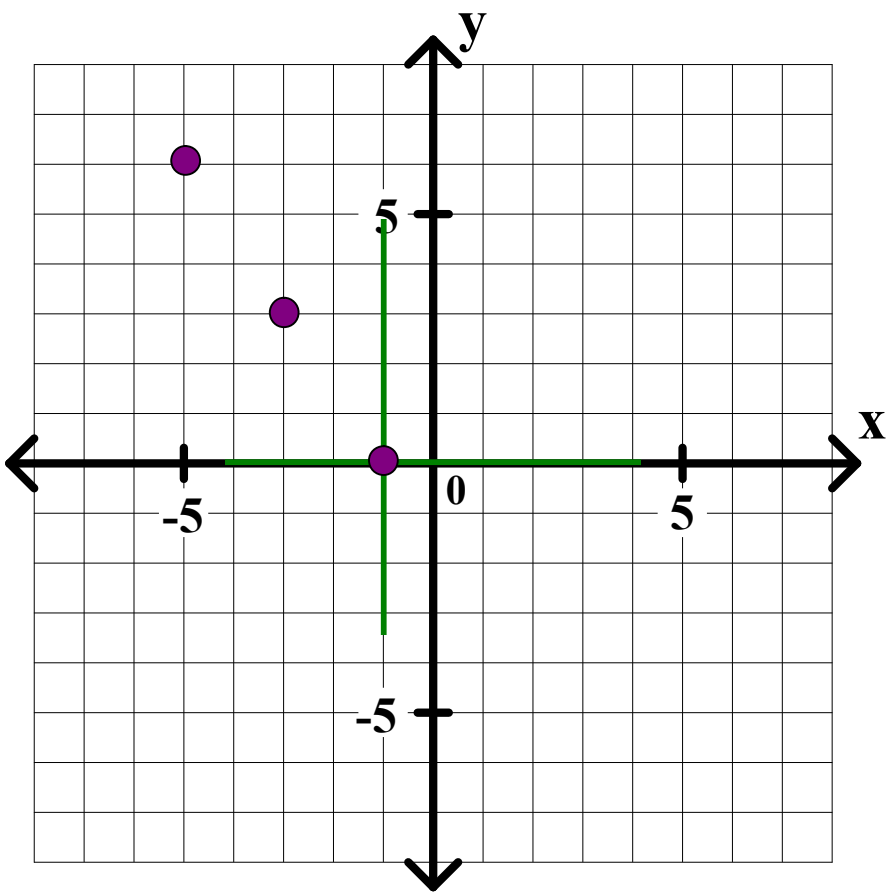

General Algebra II Unit 6 Class WS #1

Relation: A relation is a set of ordered pairs.

A relation is given using the listing method in each problem.

(a) Graph the relation.

1. A = { (-5 , 6) , (-3 , 3) , (-1 , 0) , (1, -3) , (3 , -6) }

a.

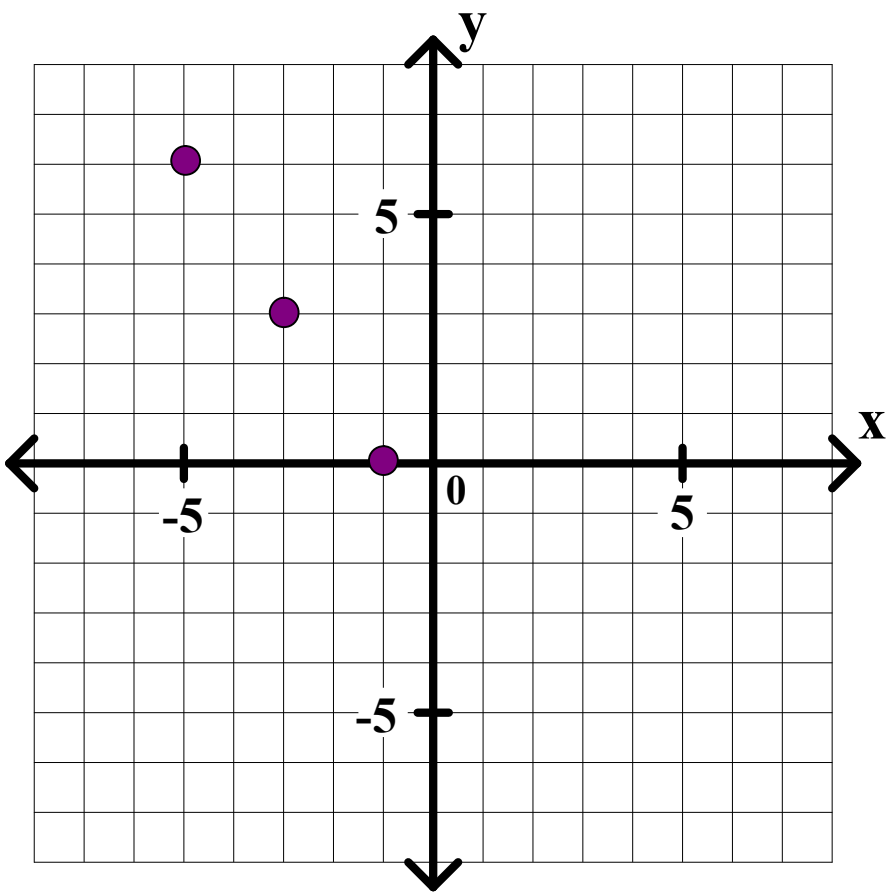

General Algebra II Unit 6 Class WS #1

Relation: A relation is a set of ordered pairs.

A relation is given using the listing method in each problem.

(a) Graph the relation.

1. A = { (-5 , 6) , (-3 , 3) , (-1 , 0) , (1, -3) , (3 , -6) }

a.

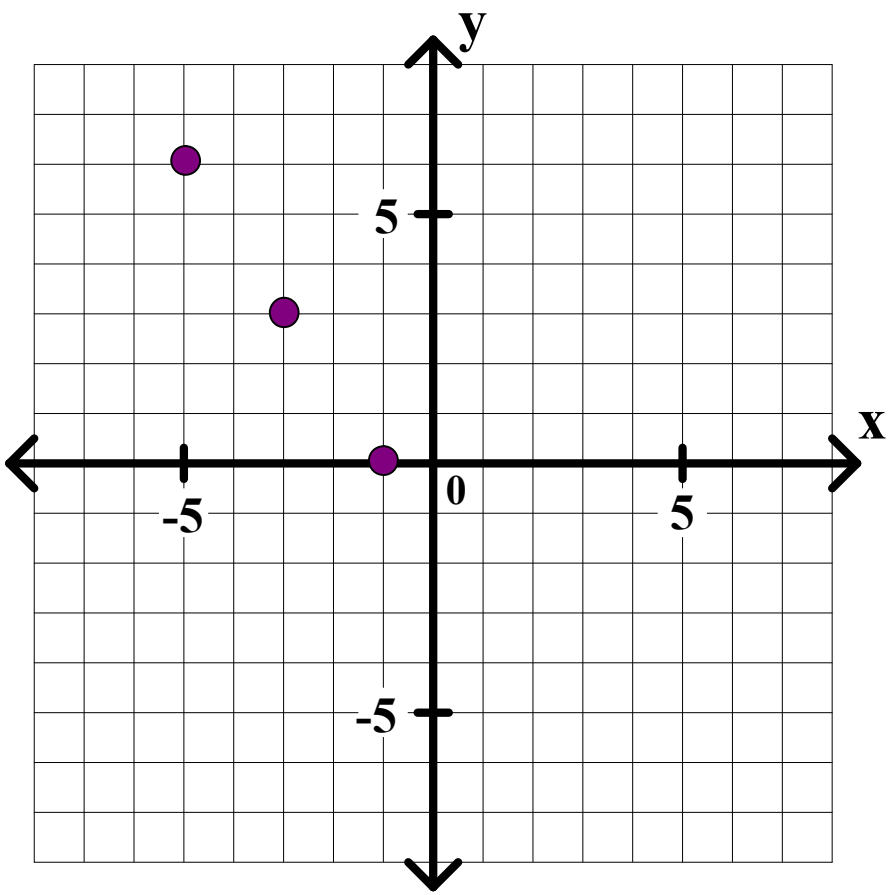

General Algebra II Unit 6 Class WS #1

Relation: A relation is a set of ordered pairs.

A relation is given using the listing method in each problem.

(a) Graph the relation.

1. A = { (-5 , 6) , (-3 , 3) , (-1 , 0) , (1, -3) , (3 , -6) }

a.

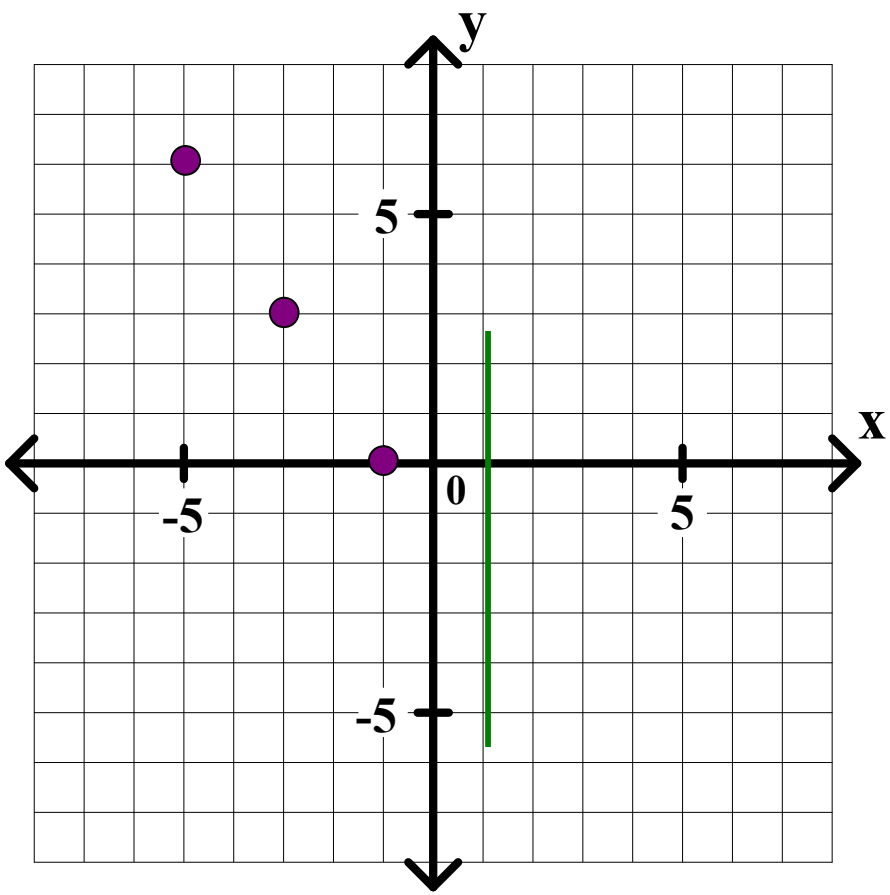

General Algebra II Unit 6 Class WS #1

Relation: A relation is a set of ordered pairs.

A relation is given using the listing method in each problem.

(a) Graph the relation.

1. A = { (-5 , 6) , (-3 , 3) , (-1 , 0) , (1, -3) , (3 , -6) }

a.

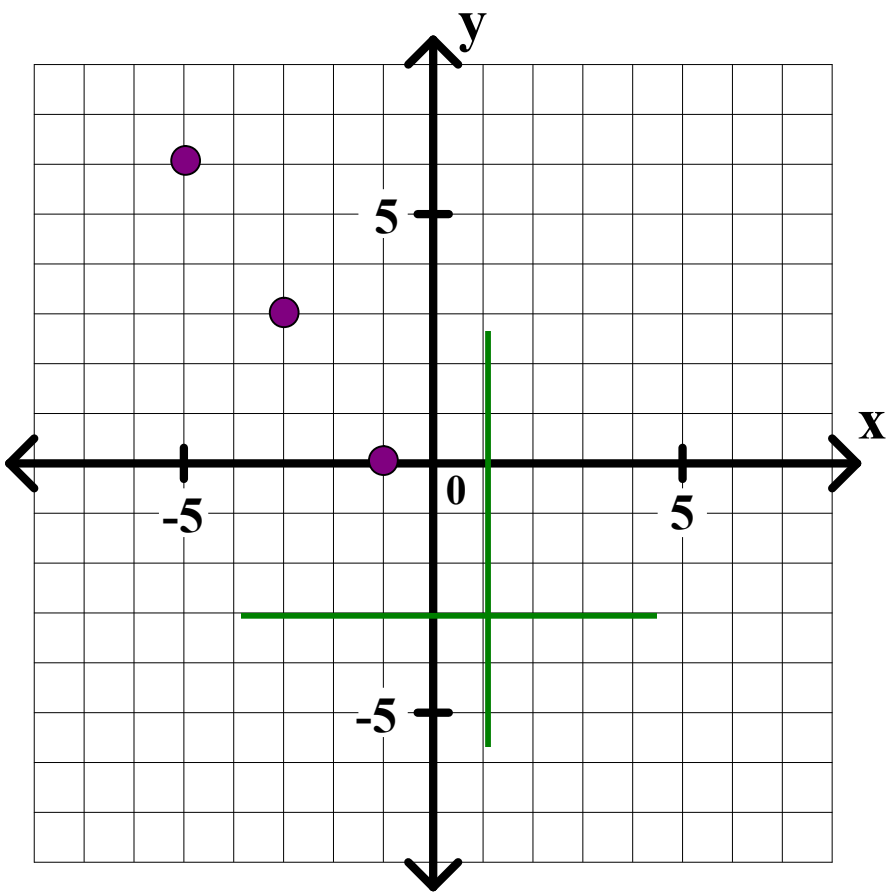

General Algebra II Unit 6 Class WS #1

Relation: A relation is a set of ordered pairs.

A relation is given using the listing method in each problem.

(a) Graph the relation.

1. A = { (-5 , 6) , (-3 , 3) , (-1 , 0) , (1, -3) , (3 , -6) }

a.

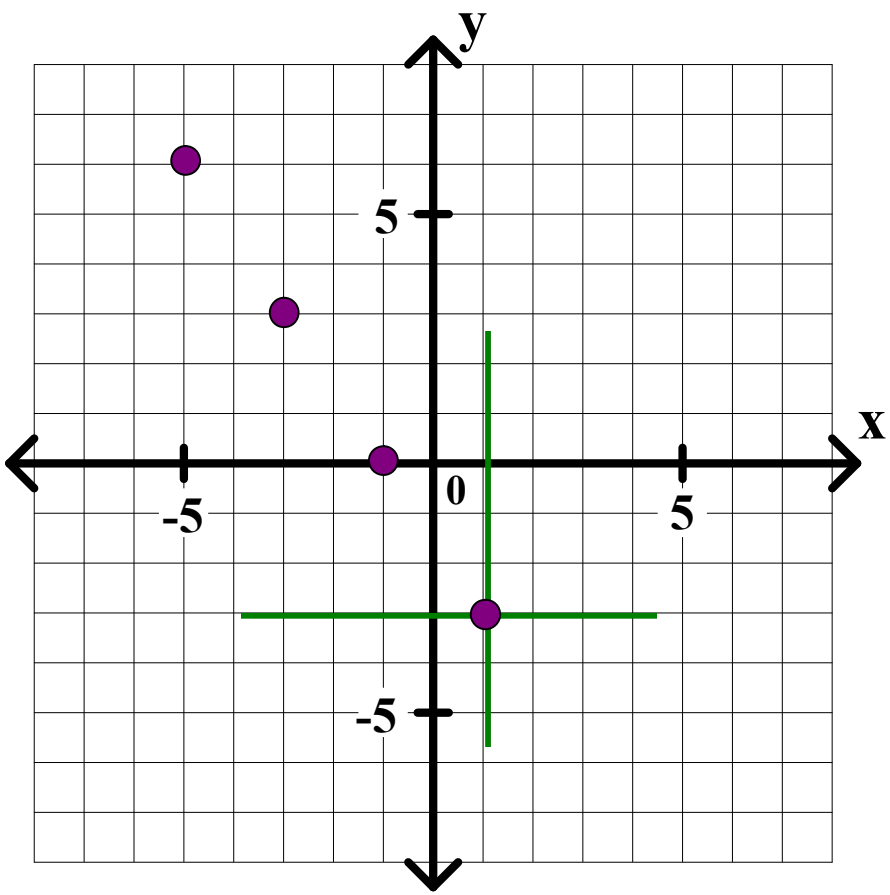

General Algebra II Unit 6 Class WS #1

Relation: A relation is a set of ordered pairs.

A relation is given using the listing method in each problem.

(a) Graph the relation.

1. A = { (-5 , 6) , (-3 , 3) , (-1 , 0) , (1, -3) , (3 , -6) }

a.

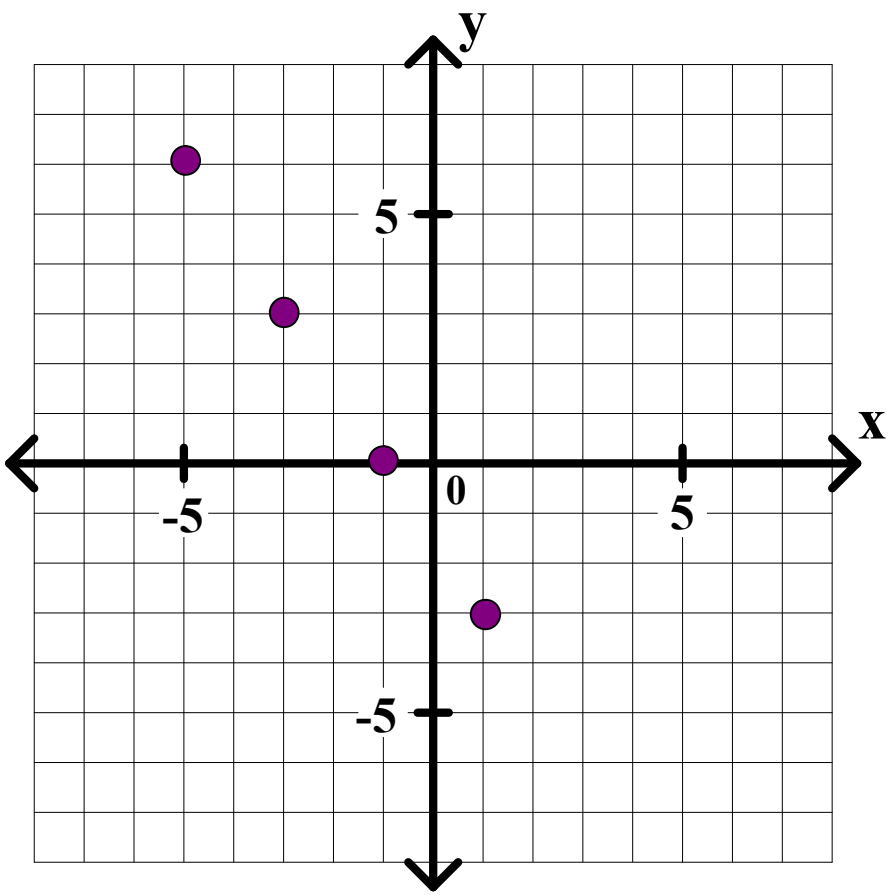

General Algebra II Unit 6 Class WS #1

Relation: A relation is a set of ordered pairs.

A relation is given using the listing method in each problem.

(a) Graph the relation.

1. A = { (-5 , 6) , (-3 , 3) , (-1 , 0) , (1, -3) , (3 , -6) }

a.

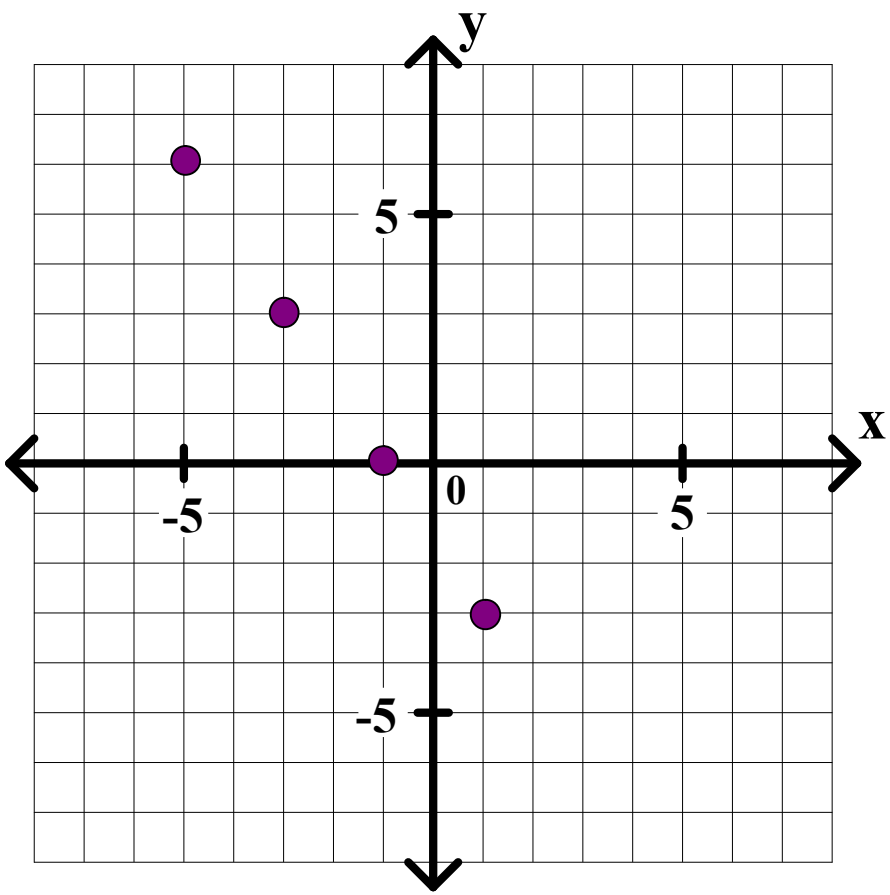

General Algebra II Unit 6 Class WS #1

Relation: A relation is a set of ordered pairs.

A relation is given using the listing method in each problem.

(a) Graph the relation.

1. A = { (-5 , 6) , (-3 , 3) , (-1 , 0) , (1, -3) , (3 , -6) }

a.

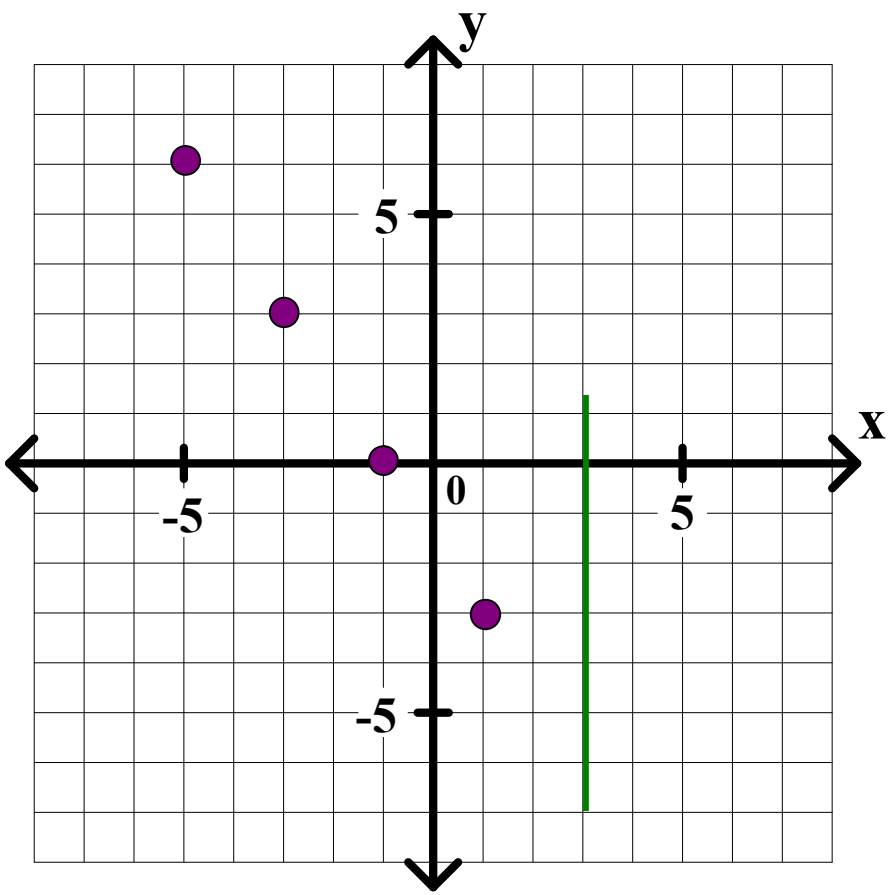

General Algebra II Unit 6 Class WS #1

Relation: A relation is a set of ordered pairs.

A relation is given using the listing method in each problem.

(a) Graph the relation.

1. A = { (-5 , 6) , (-3 , 3) , (-1 , 0) , (1, -3) , (3 , -6) }

a.

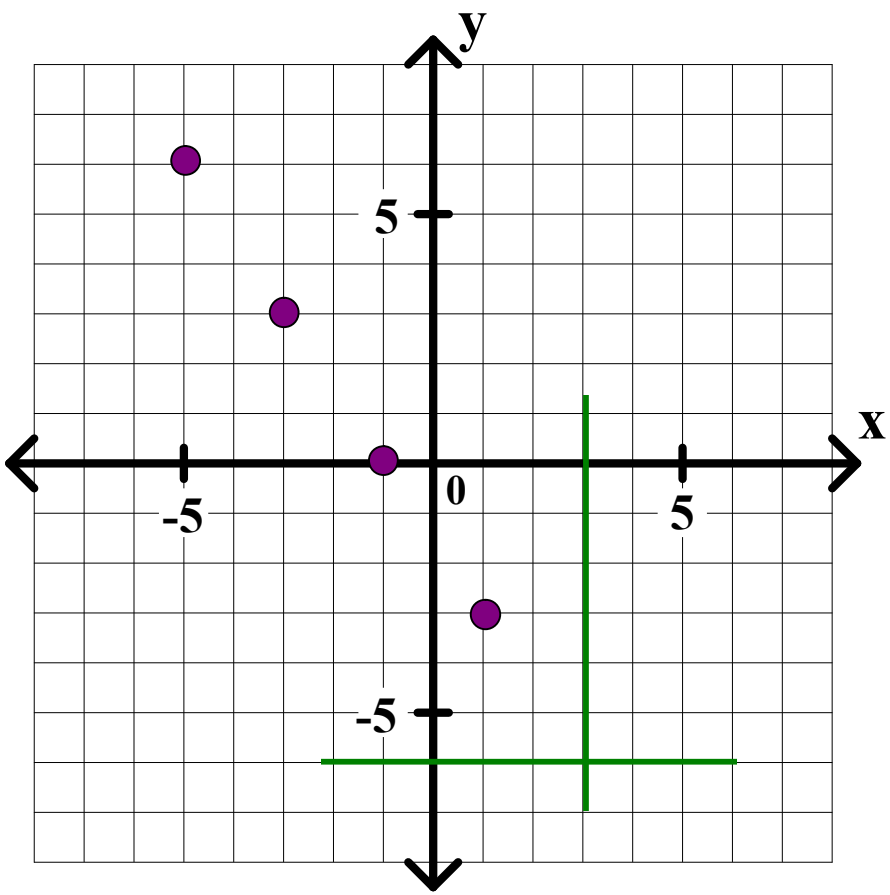

General Algebra II Unit 6 Class WS #1

Relation: A relation is a set of ordered pairs.

A relation is given using the listing method in each problem.

(a) Graph the relation.

1. A = { (-5 , 6) , (-3 , 3) , (-1 , 0) , (1, -3) , (3 , -6) }

a.

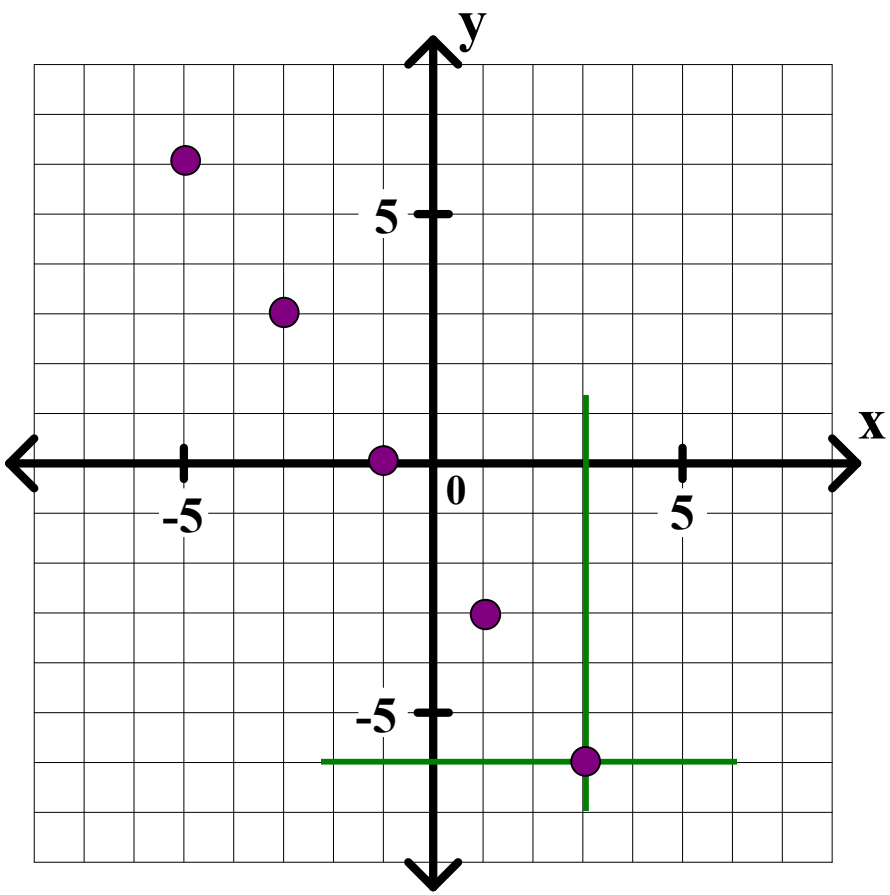

General Algebra II Unit 6 Class WS #1

Relation: A relation is a set of ordered pairs.

A relation is given using the listing method in each problem.

(a) Graph the relation.

1. A = { (-5 , 6) , (-3 , 3) , (-1 , 0) , (1, -3) , (3 , -6) }

a.

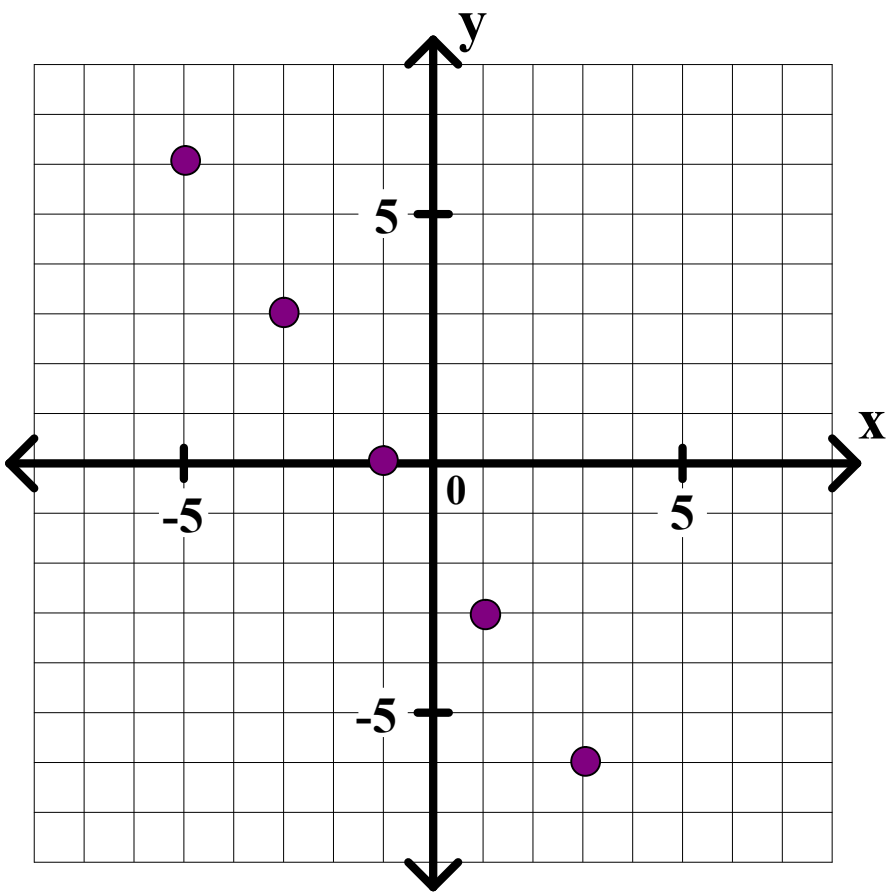

General Algebra II Unit 6 Class WS #1

Relation: A relation is a set of ordered pairs.

A relation is given using the listing method in each problem.

(a) Graph the relation.

1. A = { (-5 , 6) , (-3 , 3) , (-1 , 0) , (1, -3) , (3 , -6) }

a.

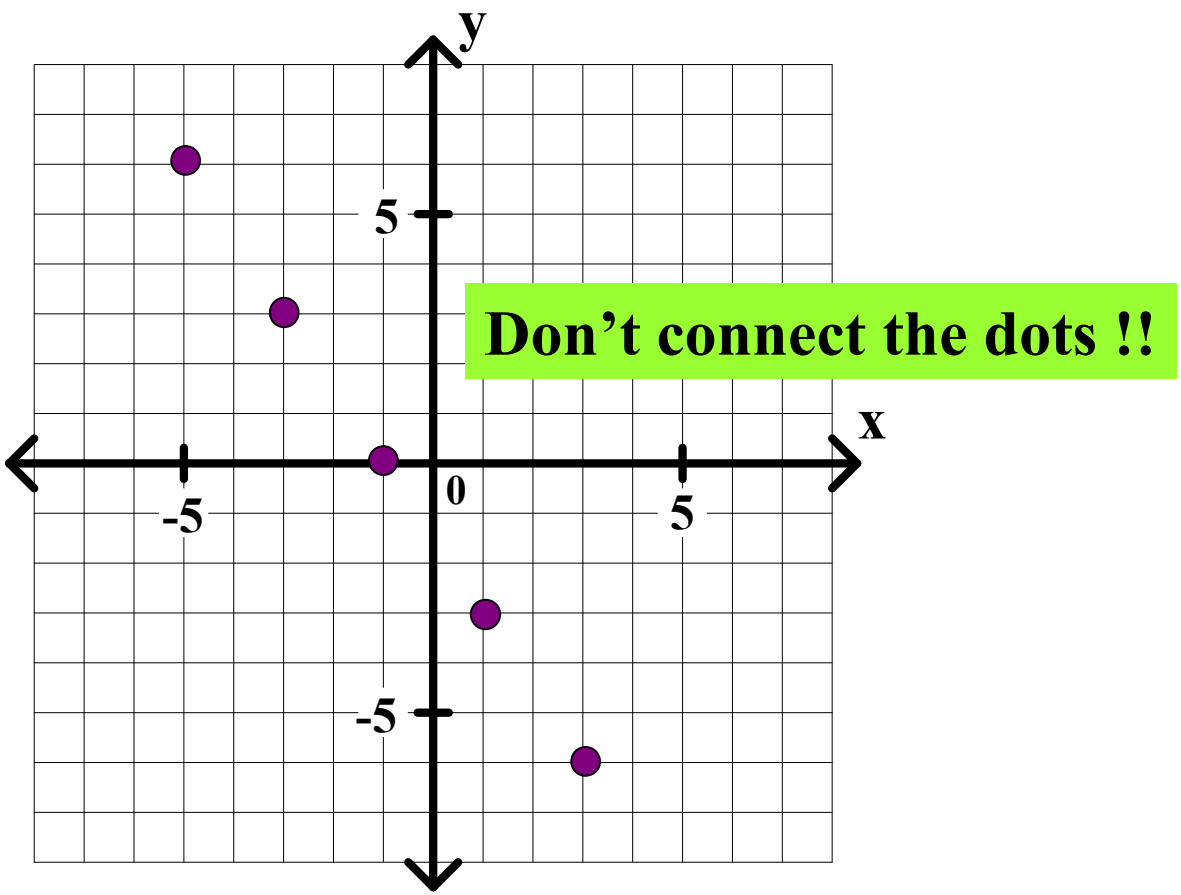

General Algebra II Unit 6 Class WS #1

Relation: A relation is a set of ordered pairs.

A relation is given using the listing method in each problem.

(a) Graph the relation.

1. A = { (-5 , 6) , (-3 , 3) , (-1 , 0) , (1, -3) , (3 , -6) }

a.

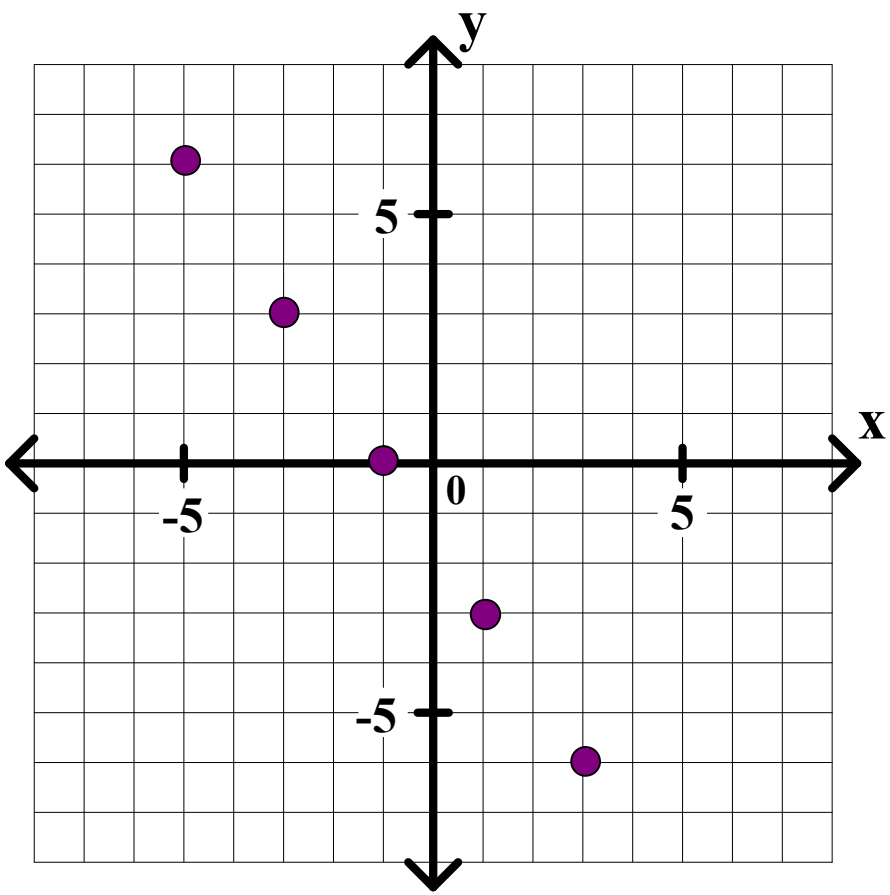

General Algebra II Unit 6 Class WS #1

Relation: A relation is a set of ordered pairs.

A relation is given using the listing method in each problem.

(b) Complete the mapping diagram for the relation.

1. $A = \{ (-5, 6), (-3, 3), (-1, 0), (1, -3), (3, -6) \}$

General Algebra II Unit 6 Class WS #1

Relation: A relation is a set of ordered pairs.

A relation is given using the listing method in each problem.

(b) Complete the mapping diagram for the relation.

1. A = { (-5 , 6) , (-3 , 3) , (-1 , 0) , (1, -3) , (3 , -6) }

b.

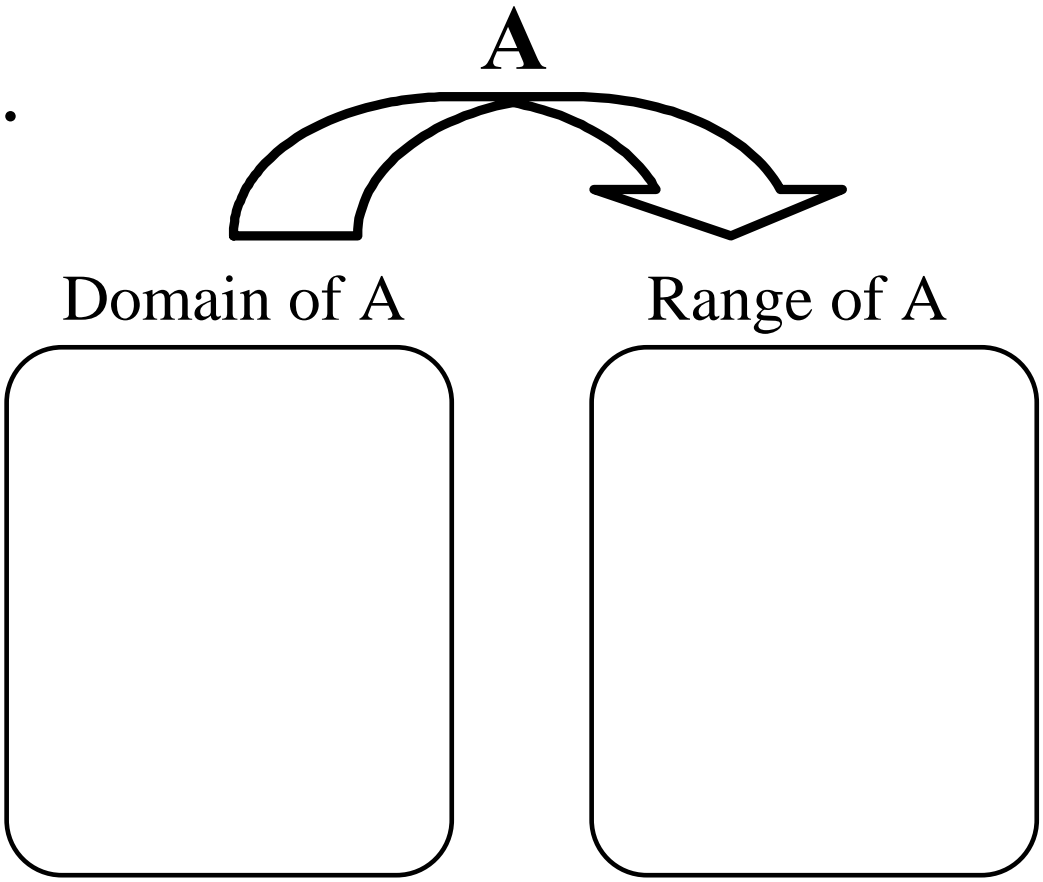

General Algebra II Unit 6 Class WS #1

Relation: A relation is a set of ordered pairs.

A relation is given using the listing method in each problem.

(b) Complete the mapping diagram for the relation.

1. A = { (-5 , 6) , (-3 , 3) , (-1 , 0) , (1, -3) , (3 , -6) }

b.

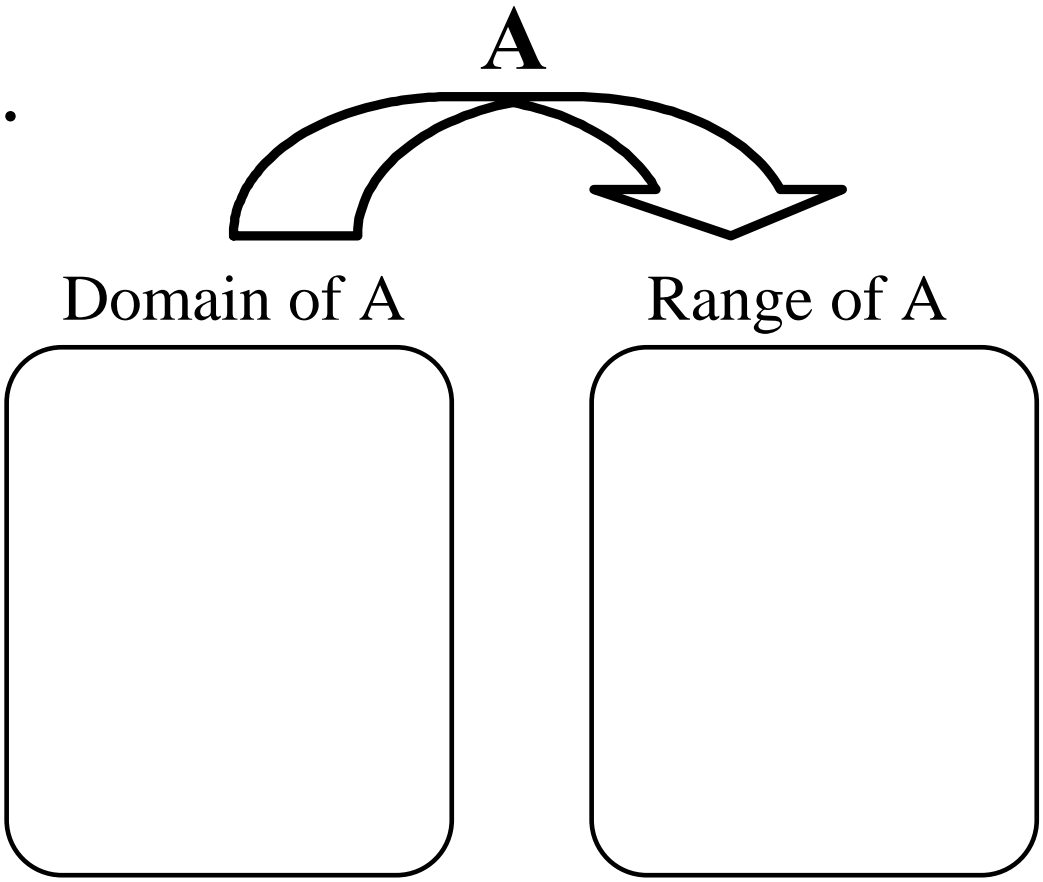

General Algebra II Unit 6 Class WS #1

Relation: A relation is a set of ordered pairs.

A relation is given using the listing method in each problem.

(b) Complete the mapping diagram for the relation.

1. A = { (-5 , 6) , (-3 , 3) , (-1 , 0) , (1, -3) , (3 , -6) }

b.

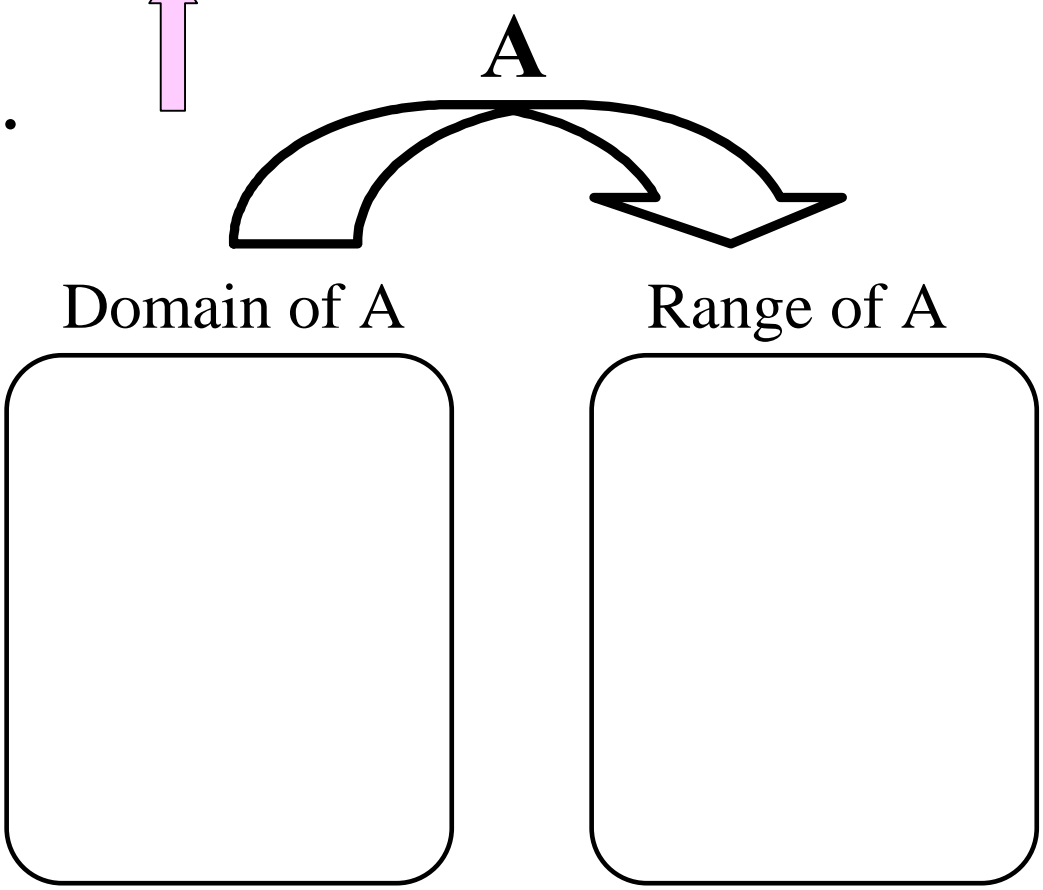

General Algebra II Unit 6 Class WS #1

Relation: A relation is a set of ordered pairs.

A relation is given using the listing method in each problem.

(b) Complete the mapping diagram for the relation.

1. A = { (-5 , 6) , (-3 , 3) , (-1 , 0) , (1, -3) , (3 , -6) }

b.

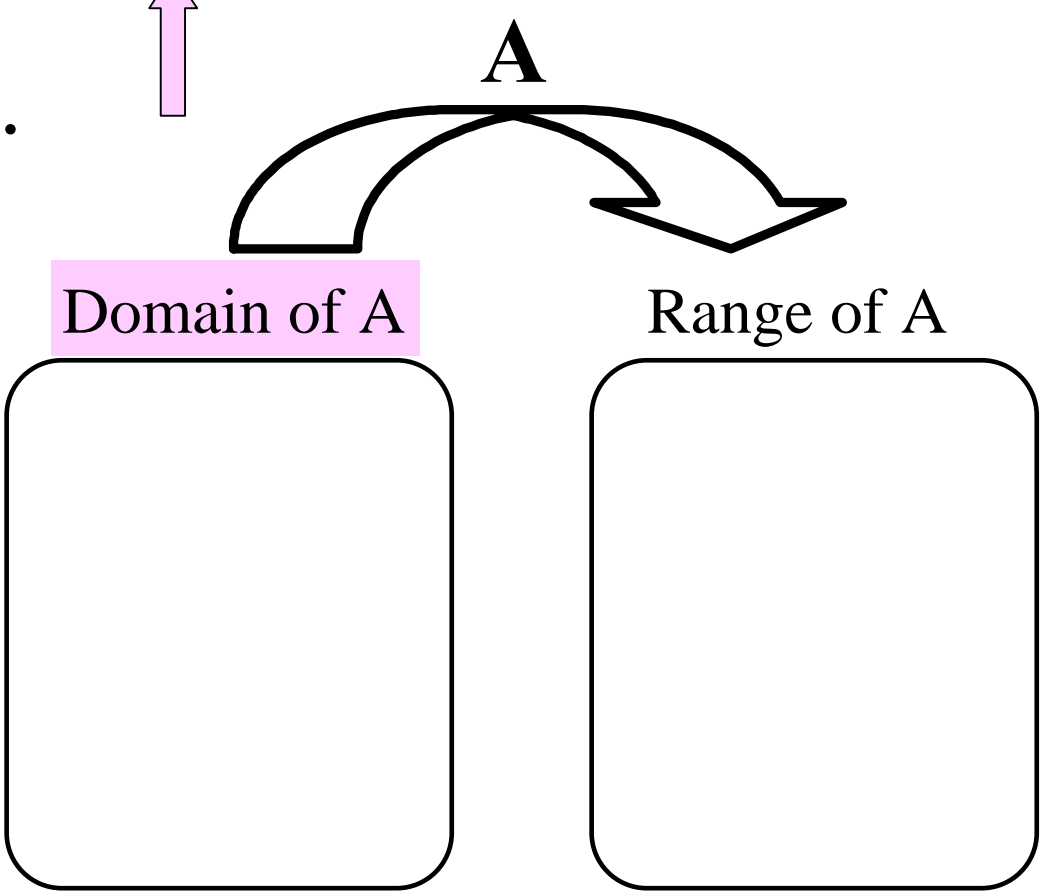

General Algebra II Unit 6 Class WS #1

Relation: A relation is a set of ordered pairs.

A relation is given using the listing method in each problem.

(b) Complete the mapping diagram for the relation.

1. A = { (-5 , 6) , (-3 , 3) , (-1 , 0) , (1, -3) , (3 , -6) }

b.

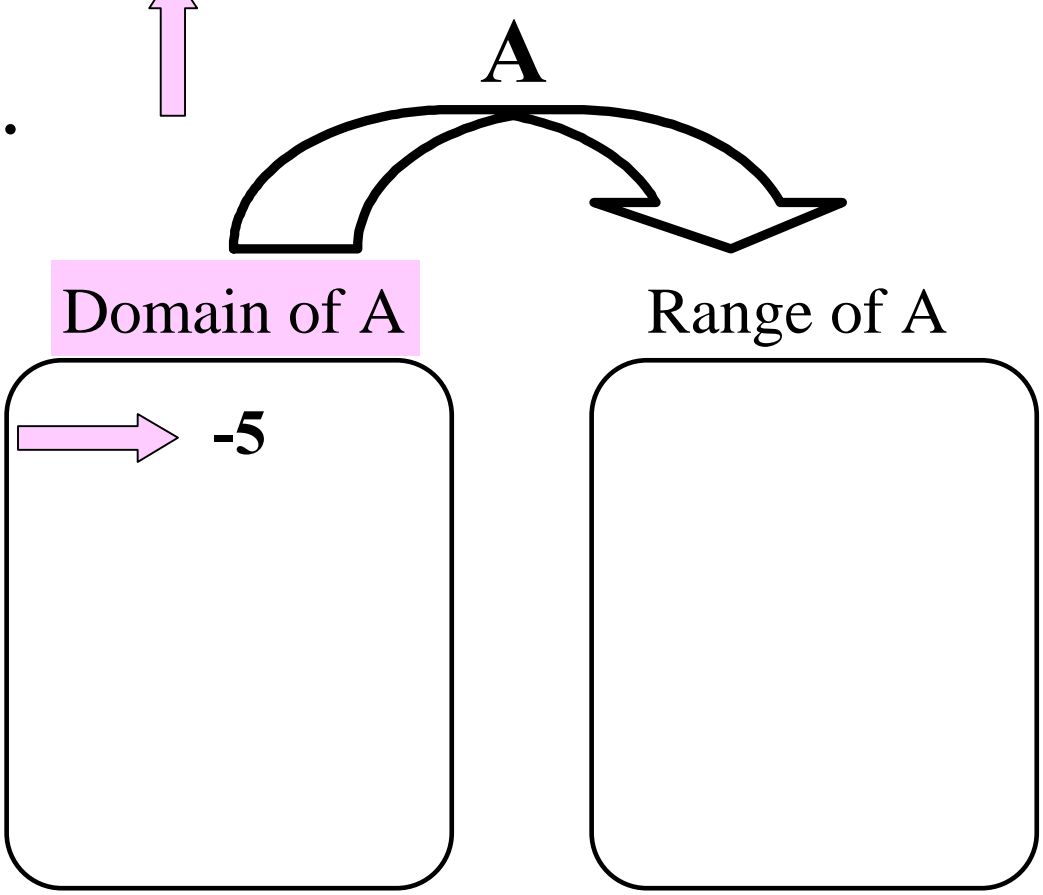

General Algebra II Unit 6 Class WS #1

Relation: A relation is a set of ordered pairs.

A relation is given using the listing method in each problem.

(b) Complete the mapping diagram for the relation.

1. A = { (-5 , 6) , (-3 , 3) , (-1 , 0) , (1, -3) , (3 , -6) }

b.

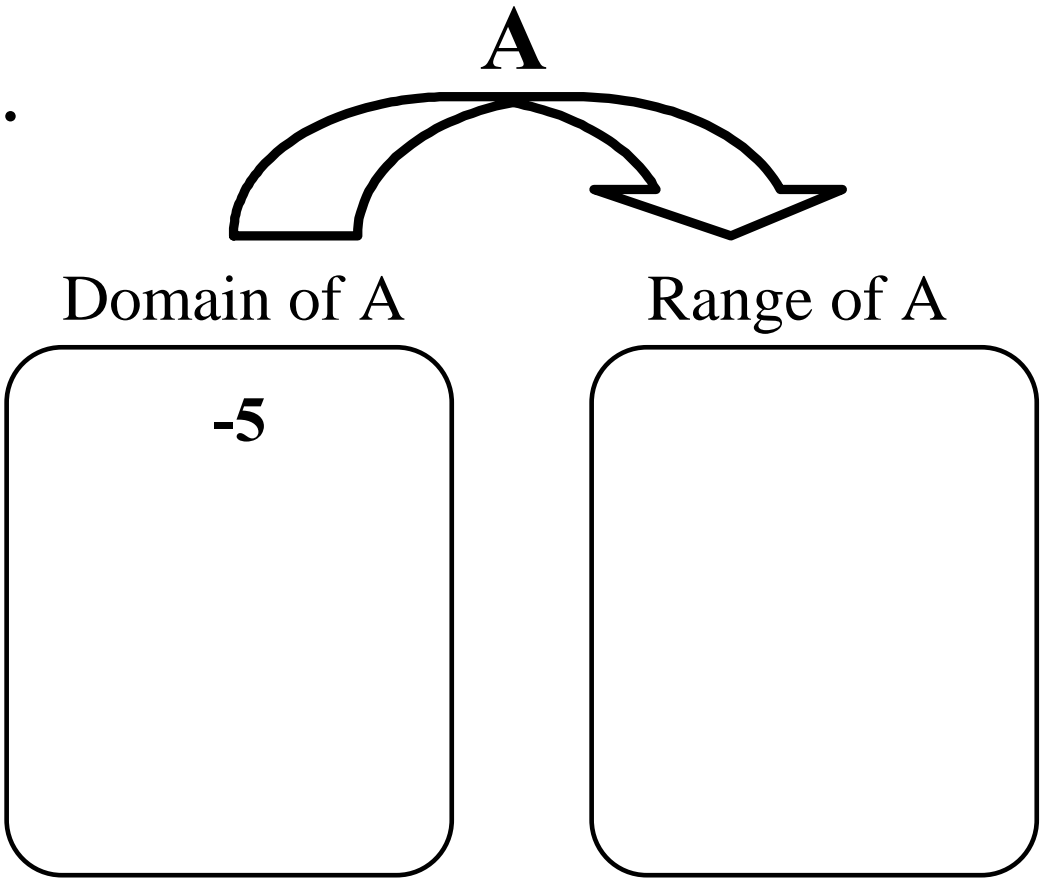

General Algebra II Unit 6 Class WS #1

Relation: A relation is a set of ordered pairs.

A relation is given using the listing method in each problem.

(b) Complete the mapping diagram for the relation.

1. A = { (-5 , 6) , (-3 , 3) , (-1 , 0) , (1, -3) , (3 , -6) }

b.

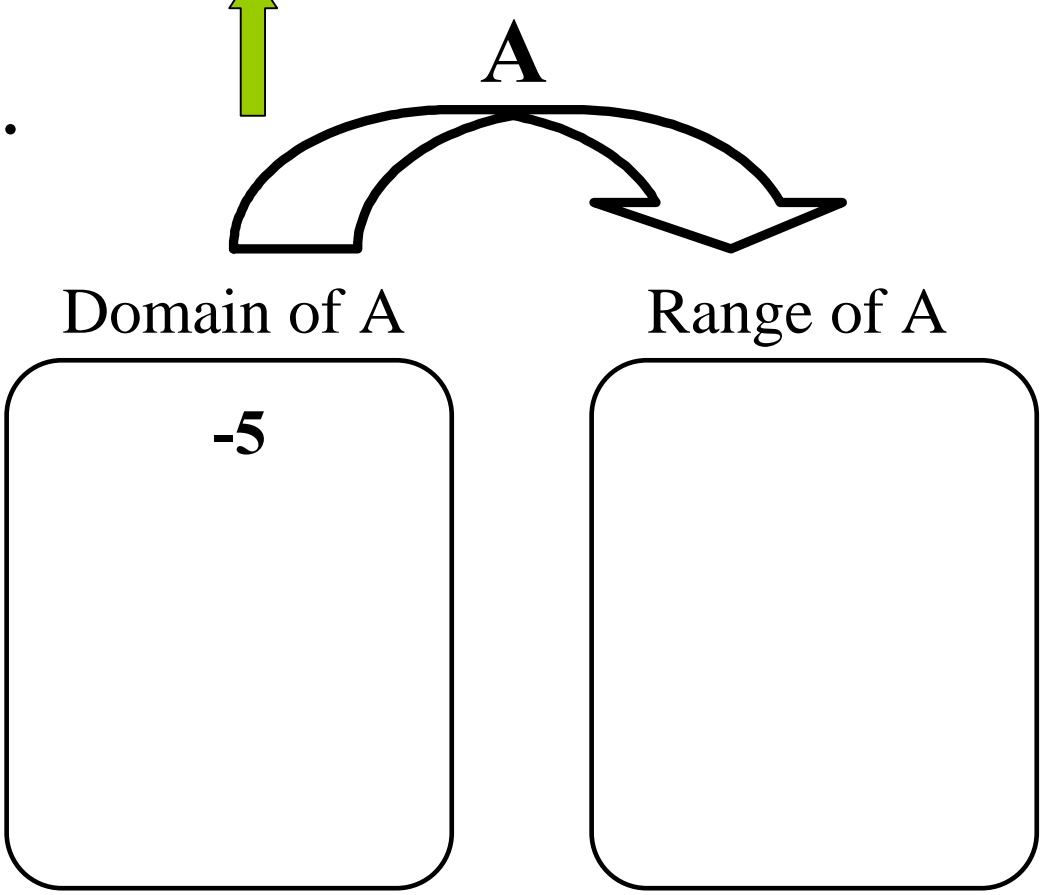

General Algebra II Unit 6 Class WS #1

Relation: A relation is a set of ordered pairs.

A relation is given using the listing method in each problem.

(b) Complete the mapping diagram for the relation.

1. A = { (-5 , 6) , (-3 , 3) , (-1 , 0) , (1, -3) , (3 , -6) }

b.

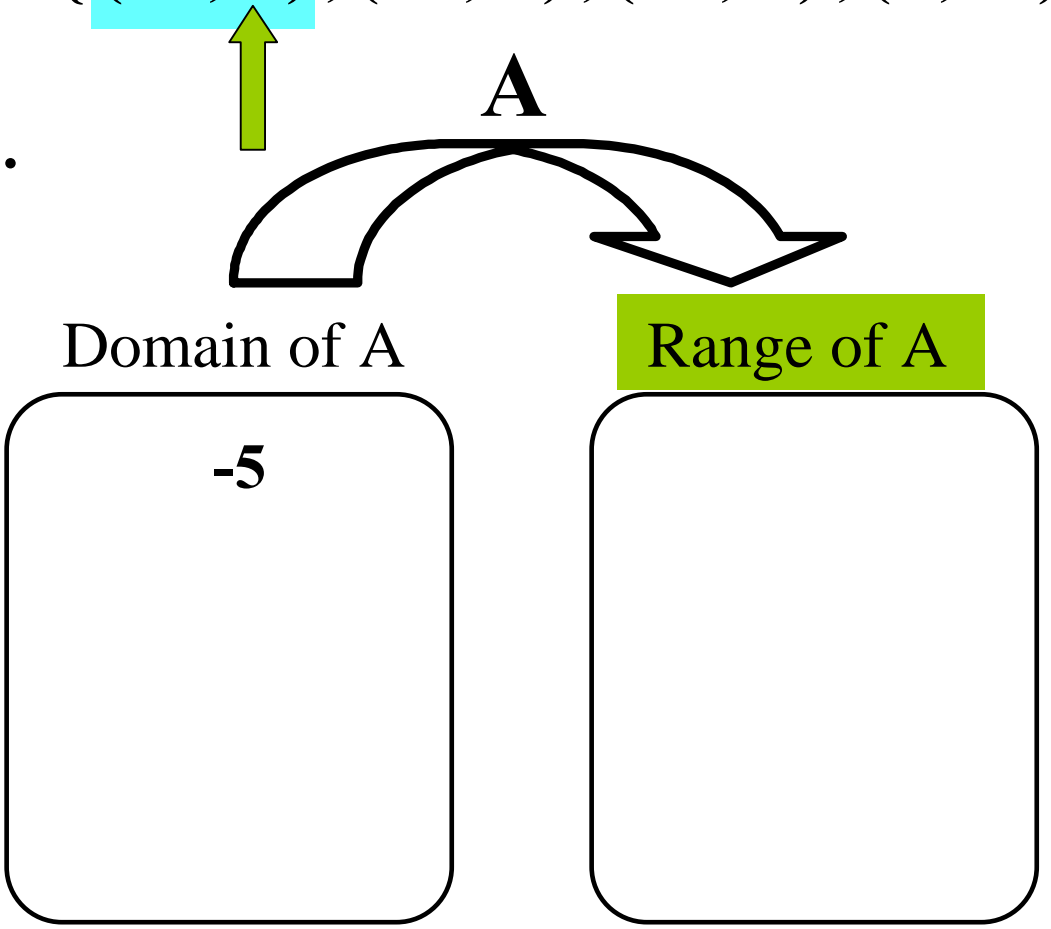

General Algebra II Unit 6 Class WS #1

Relation: A relation is a set of ordered pairs.

A relation is given using the listing method in each problem.

(b) Complete the mapping diagram for the relation.

1. A = { (-5 , 6) , (-3 , 3) , (-1 , 0) , (1, -3) , (3 , -6) }

b.

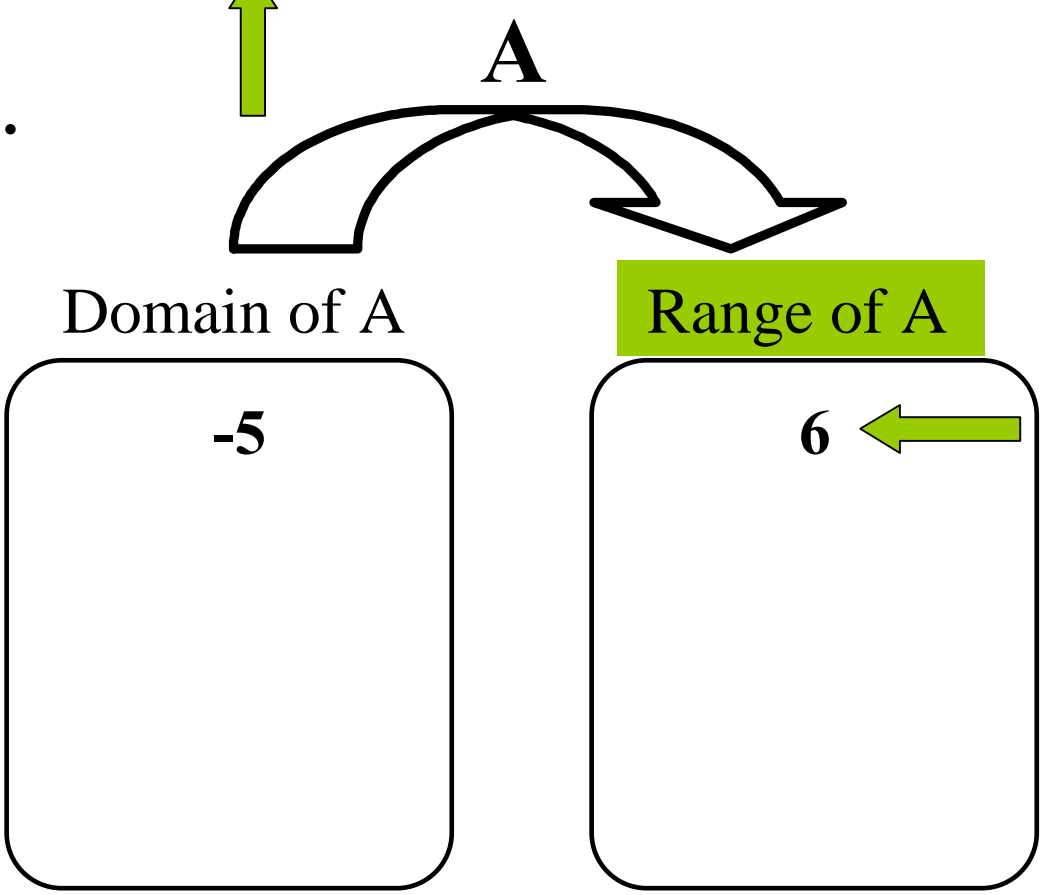

General Algebra II Unit 6 Class WS #1

Relation: A relation is a set of ordered pairs.

A relation is given using the listing method in each problem.

(b) Complete the mapping diagram for the relation.

1. A = { (-5 , 6) , (-3 , 3) , (-1 , 0) , (1, -3) , (3 , -6) }

b.

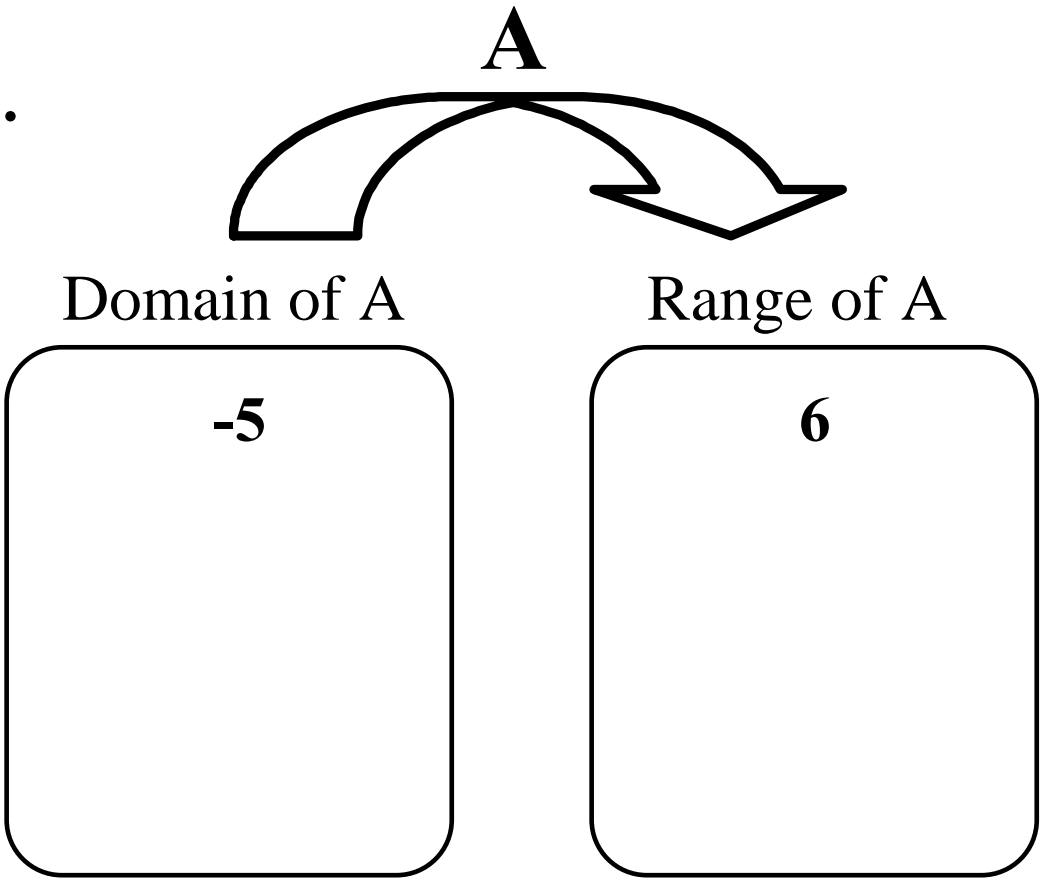

General Algebra II Unit 6 Class WS #1

Relation: A relation is a set of ordered pairs.

A relation is given using the listing method in each problem.

(b) Complete the mapping diagram for the relation.

1. A = { (-5 , 6) , (-3 , 3) , (-1 , 0) , (1, -3) , (3 , -6) }

b.

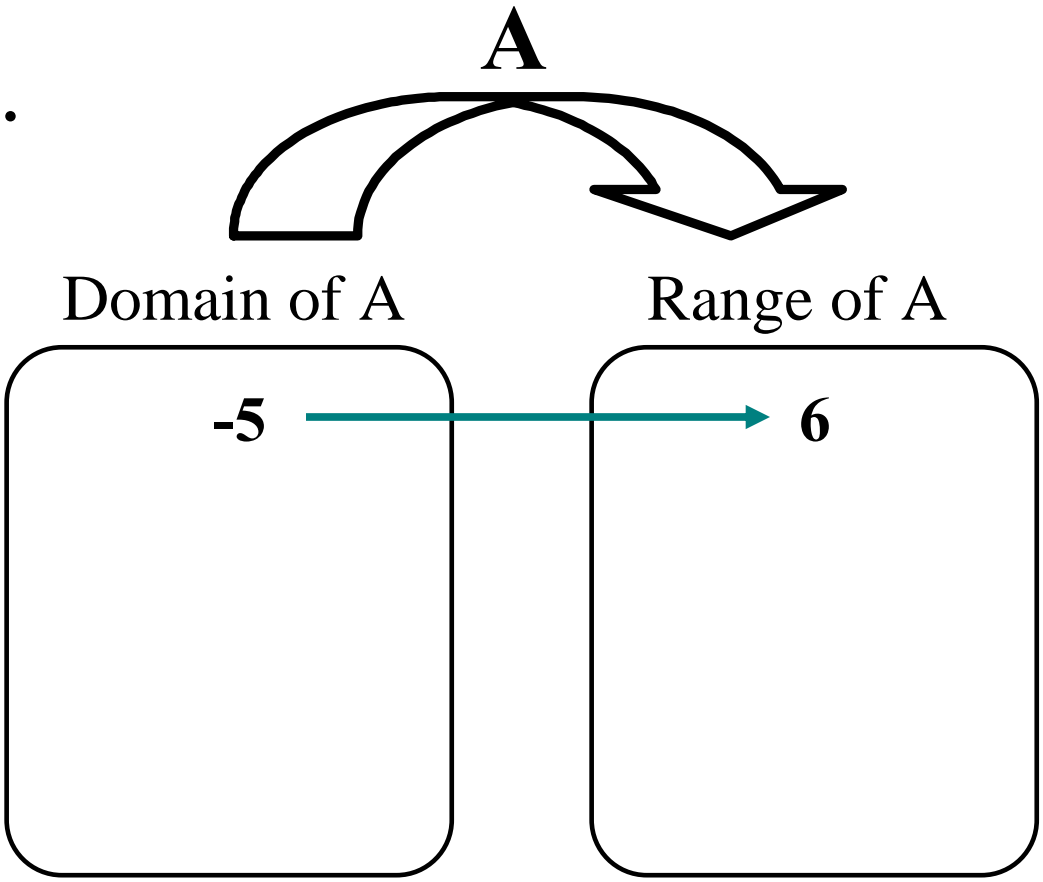

General Algebra II Unit 6 Class WS #1

Relation: A relation is a set of ordered pairs.

A relation is given using the listing method in each problem.

(b) Complete the mapping diagram for the relation.

1. A = { (-5 , 6) , (-3 , 3) , (-1 , 0) , (1, -3) , (3 , -6) }

b.

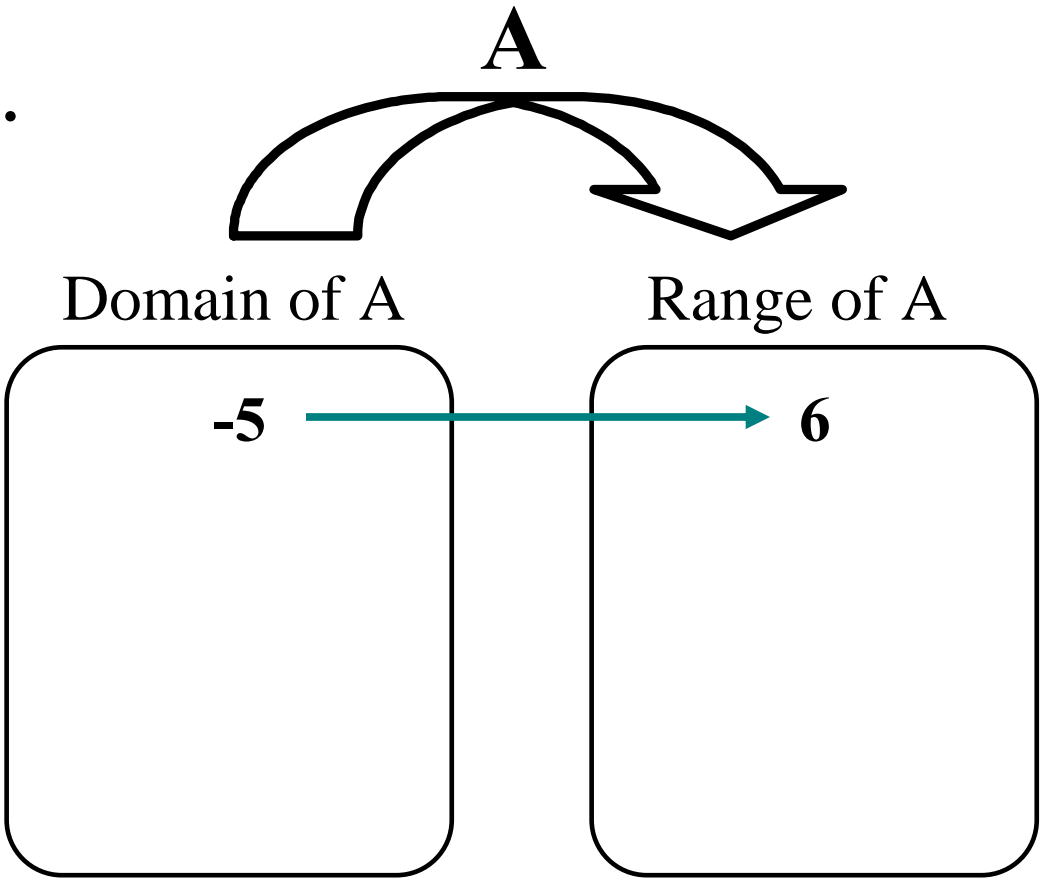

General Algebra II Unit 6 Class WS #1

Relation: A relation is a set of ordered pairs.

A relation is given using the listing method in each problem.

(b) Complete the mapping diagram for the relation.

1. A = { (-5 , 6) , (-3 , 3) , (-1 , 0) , (1, -3) , (3 , -6) }

b.

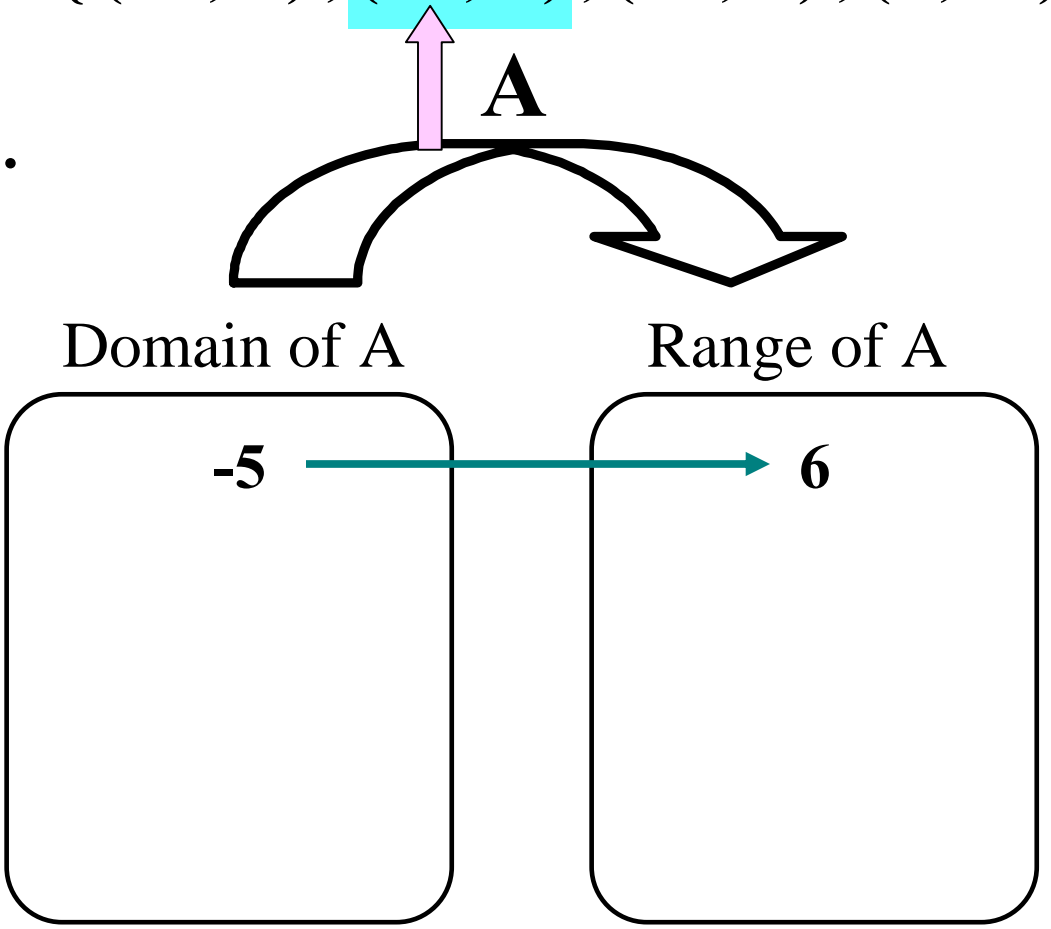

General Algebra II Unit 6 Class WS #1

Relation: A relation is a set of ordered pairs.

A relation is given using the listing method in each problem.

(b) Complete the mapping diagram for the relation.

1. A = { (-5 , 6) , (-3 , 3) , (-1 , 0) , (1, -3) , (3 , -6) }

b.

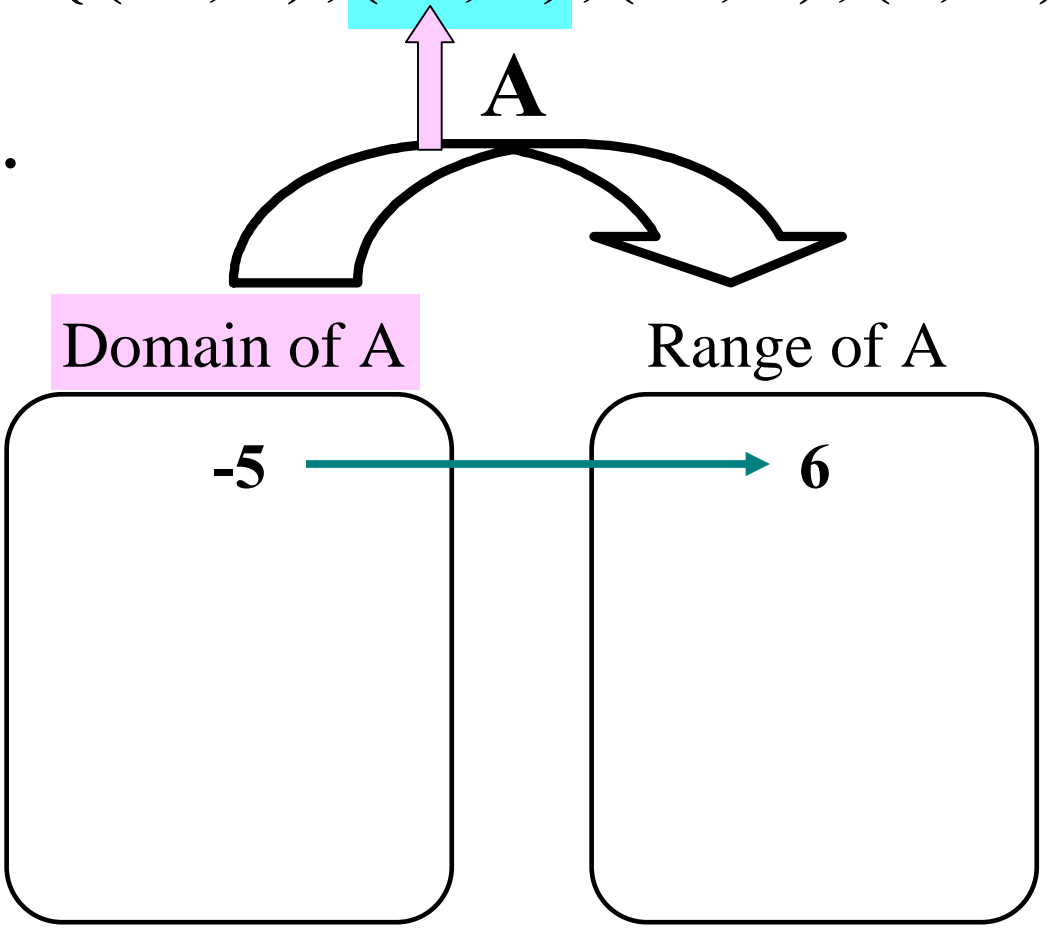

General Algebra II Unit 6 Class WS #1

Relation: A relation is a set of ordered pairs.

A relation is given using the listing method in each problem.

(b) Complete the mapping diagram for the relation.

1. A = { (-5 , 6) , (-3 , 3) , (-1 , 0) , (1, -3) , (3 , -6) }

b.

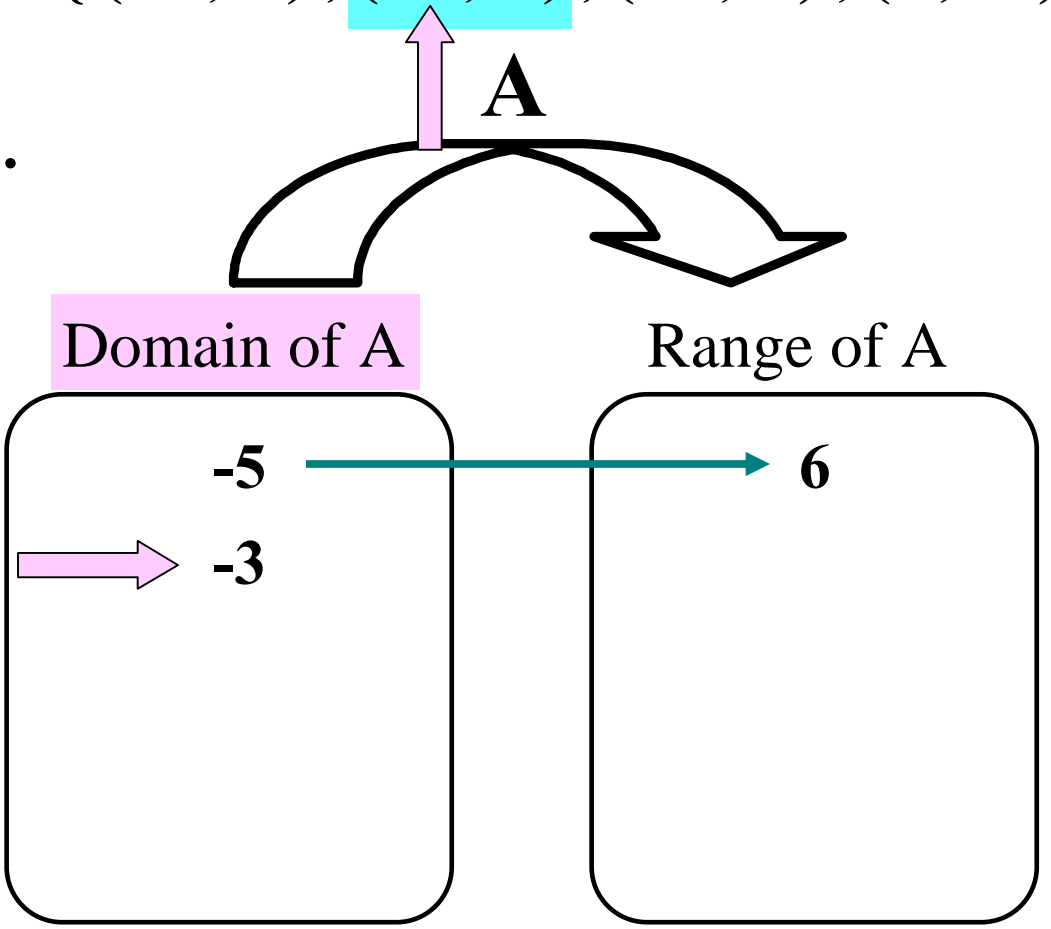

General Algebra II Unit 6 Class WS #1

Relation: A relation is a set of ordered pairs.

A relation is given using the listing method in each problem.

(b) Complete the mapping diagram for the relation.

1. A = { (-5 , 6) , (-3 , 3) , (-1 , 0) , (1, -3) , (3 , -6) }

b.

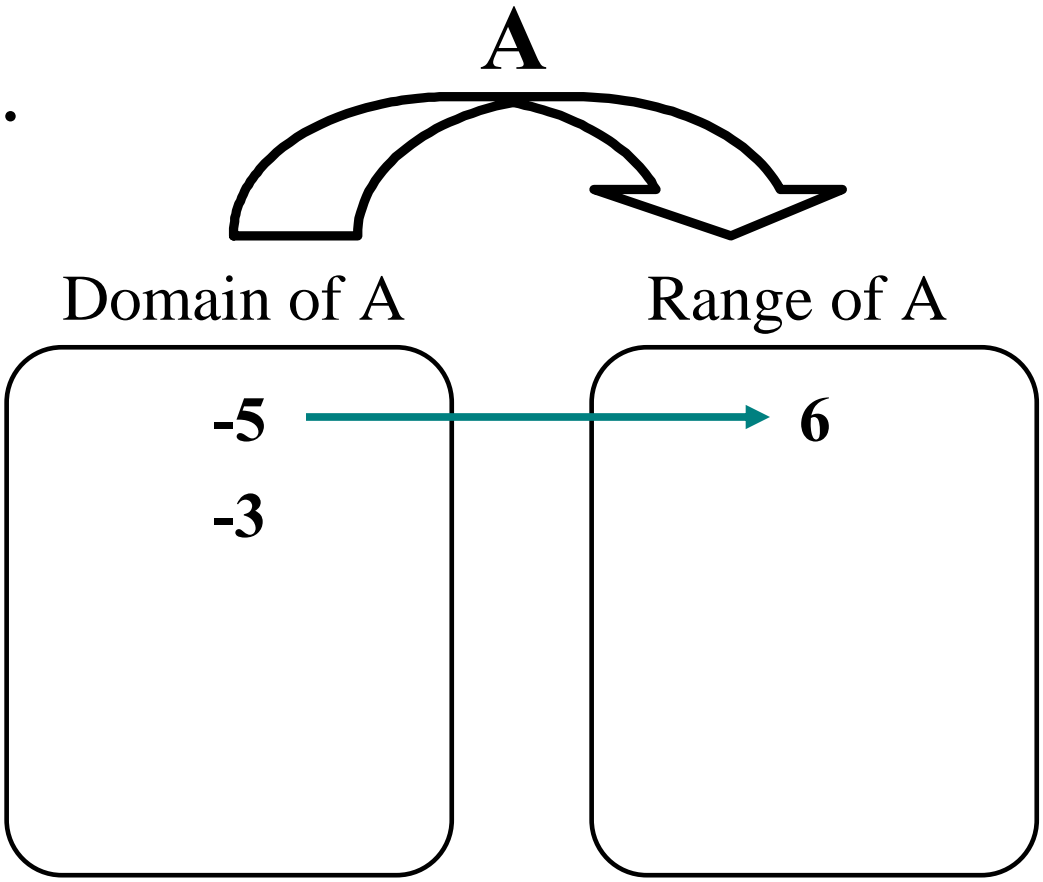

General Algebra II Unit 6 Class WS #1

Relation: A relation is a set of ordered pairs.

A relation is given using the listing method in each problem.

(b) Complete the mapping diagram for the relation.

1. A = { (-5 , 6) , (-3 , 3) , (-1 , 0) , (1, -3) , (3 , -6) }

b.

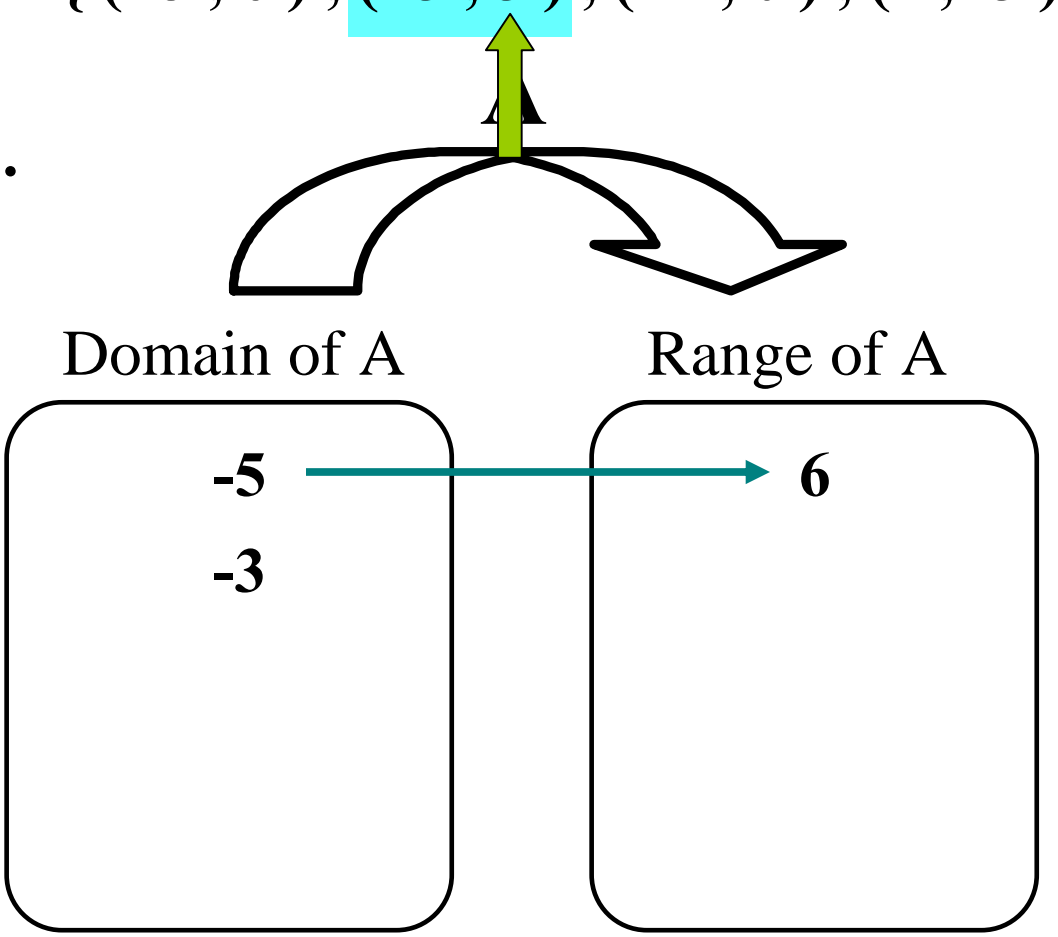

General Algebra II Unit 6 Class WS #1

Relation: A relation is a set of ordered pairs.

A relation is given using the listing method in each problem.

(b) Complete the mapping diagram for the relation.

1. A = { (-5 , 6) , (-3 , 3) , (-1 , 0) , (1, -3) , (3 , -6) }

b.

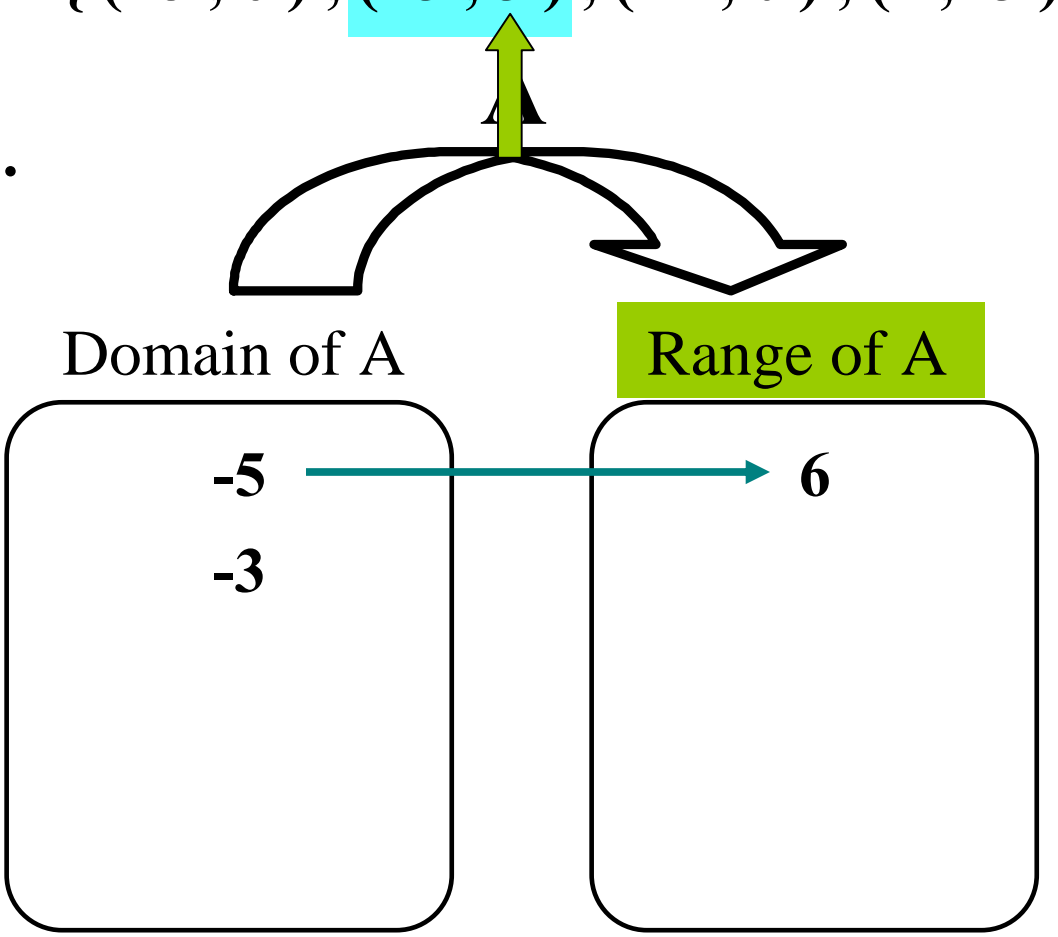

General Algebra II Unit 6 Class WS #1

Relation: A relation is a set of ordered pairs.

A relation is given using the listing method in each problem.

(b) Complete the mapping diagram for the relation.

1. A = { (-5 , 6) , (-3 , 3) , (-1 , 0) , (1, -3) , (3 , -6) }

b.

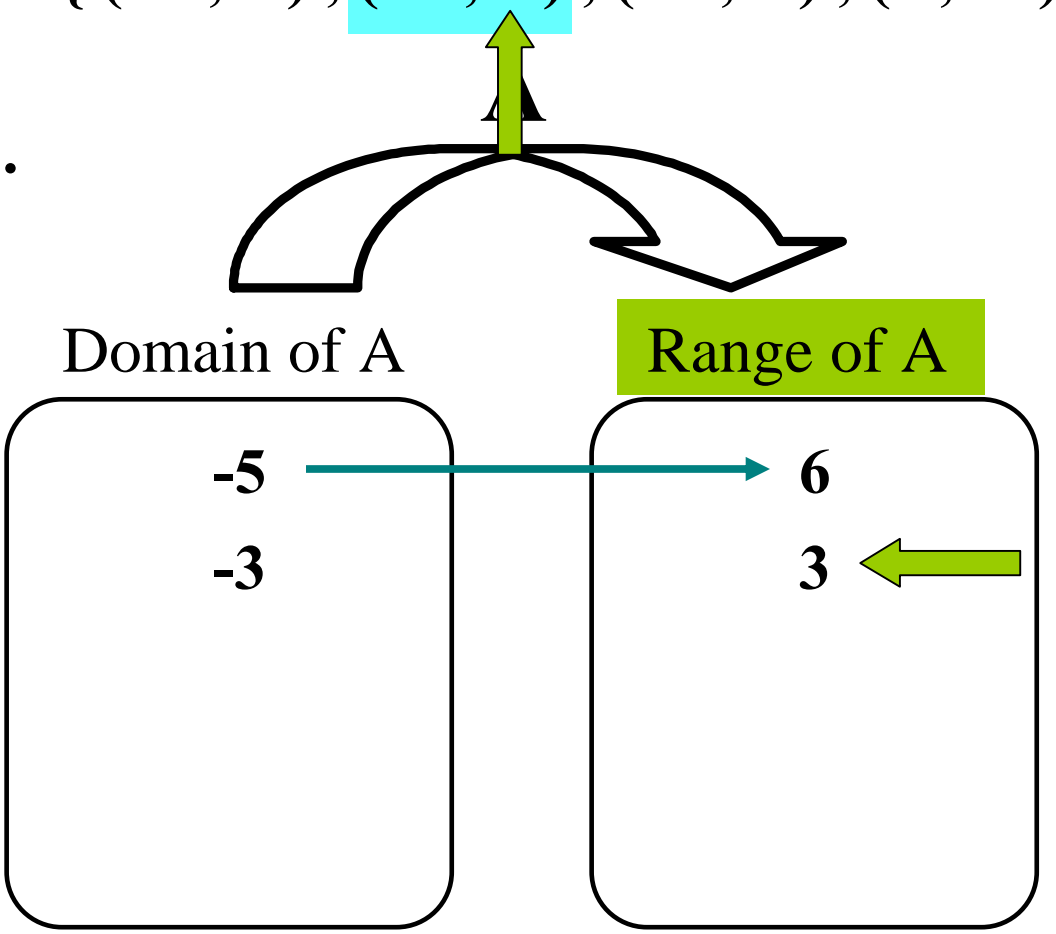

General Algebra II Unit 6 Class WS #1

Relation: A relation is a set of ordered pairs.

A relation is given using the listing method in each problem.

(b) Complete the mapping diagram for the relation.

1. A = { (-5 , 6) , (-3 , 3) , (-1 , 0) , (1, -3) , (3 , -6) }

b.

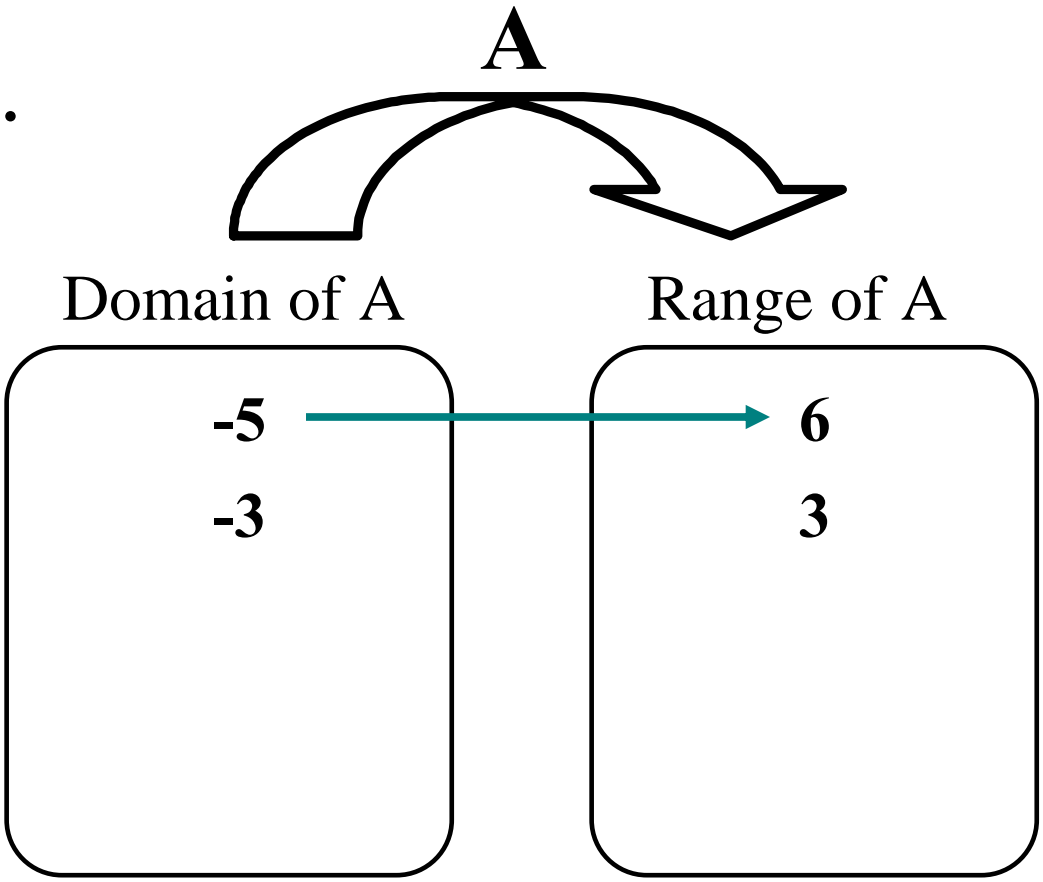

General Algebra II Unit 6 Class WS #1

Relation: A relation is a set of ordered pairs.

A relation is given using the listing method in each problem.

(b) Complete the mapping diagram for the relation.

1. A = { (-5 , 6) , (-3 , 3) , (-1 , 0) , (1, -3) , (3 , -6) }

b.

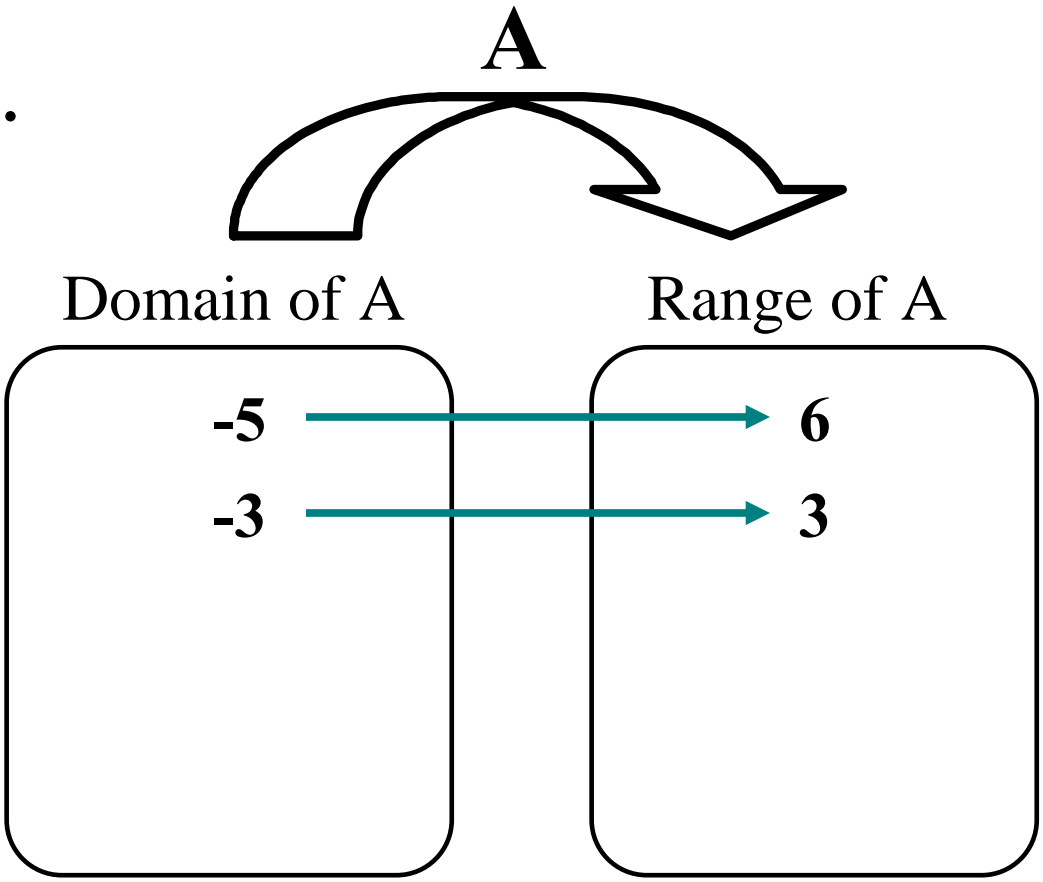

General Algebra II Unit 6 Class WS #1

Relation: A relation is a set of ordered pairs.

A relation is given using the listing method in each problem.

(b) Complete the mapping diagram for the relation.

1. A = { (-5 , 6) , (-3 , 3) , (-1 , 0) , (1, -3) , (3 , -6) }

b.

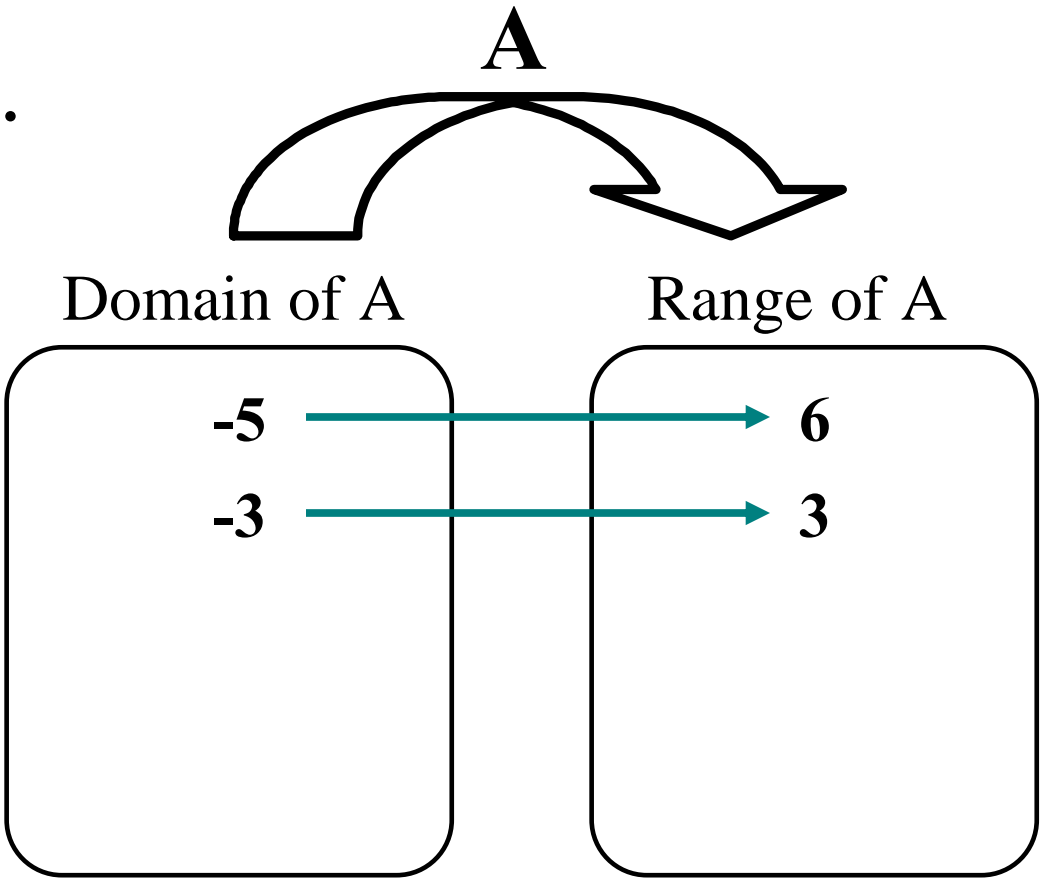

General Algebra II Unit 6 Class WS #1

Relation: A relation is a set of ordered pairs.

A relation is given using the listing method in each problem.

(b) Complete the mapping diagram for the relation.

1. A = { (-5 , 6) , (-3 , 3) , (-1 , 0) , (1, -3) , (3 , -6) }

b.

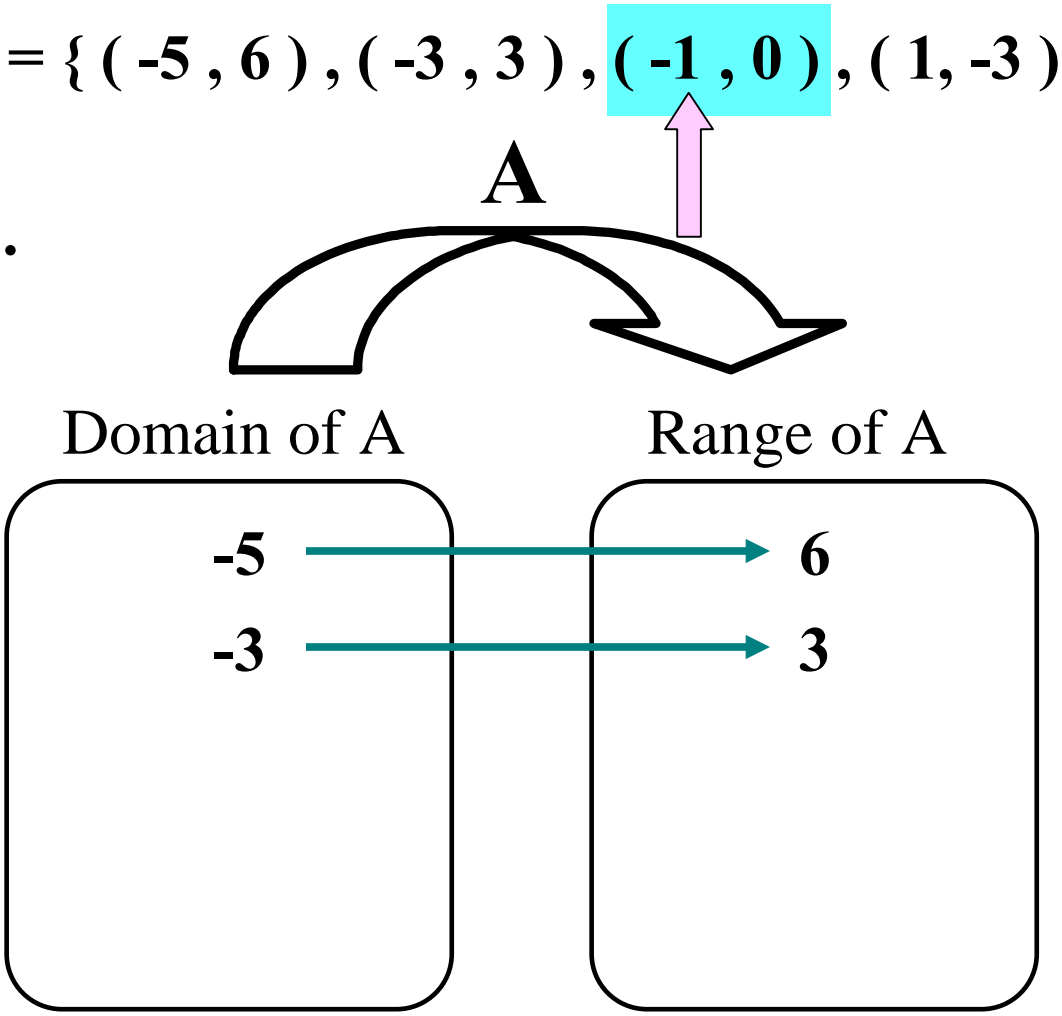

General Algebra II Unit 6 Class WS #1

Relation: A relation is a set of ordered pairs.

A relation is given using the listing method in each problem.

(b) Complete the mapping diagram for the relation.

1. A = { (-5 , 6) , (-3 , 3) , (-1 , 0) , (1, -3) , (3 , -6) }

b.

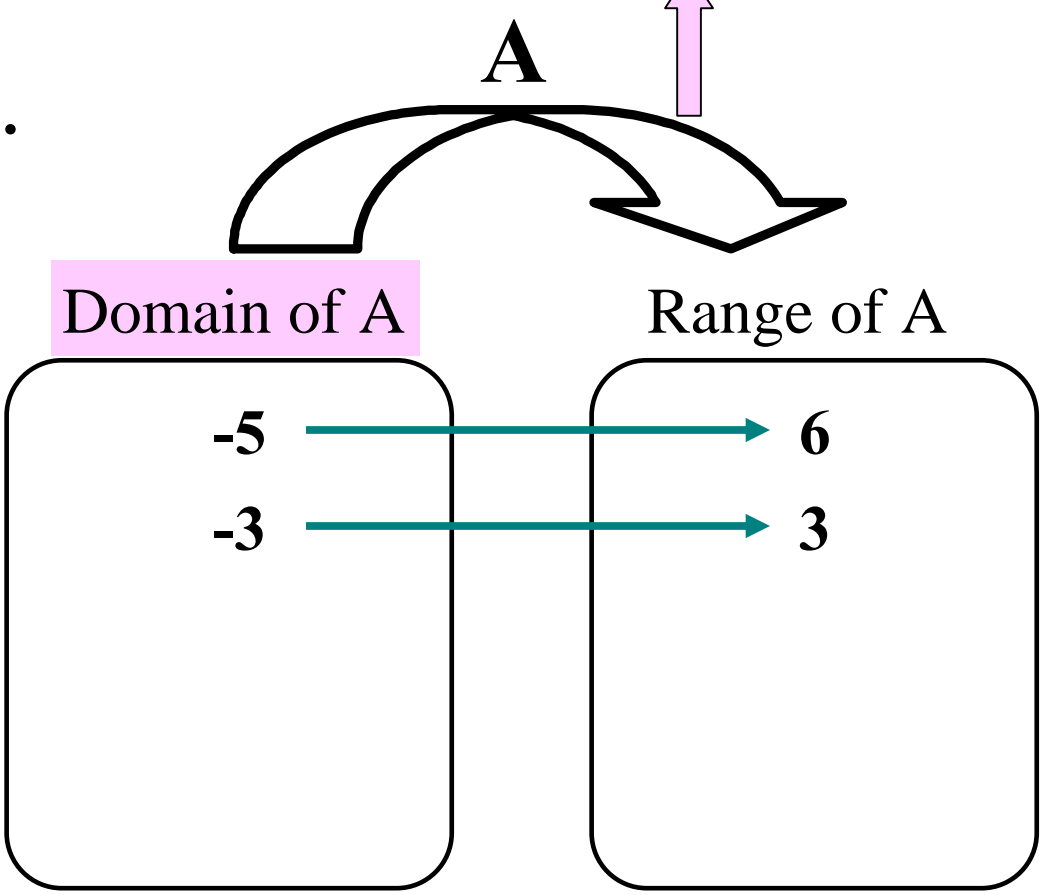

General Algebra II Unit 6 Class WS #1

Relation: A relation is a set of ordered pairs.

A relation is given using the listing method in each problem.

(b) Complete the mapping diagram for the relation.

1. A = { (-5 , 6) , (-3 , 3) , (-1 , 0) , (1, -3) , (3 , -6) }

b.

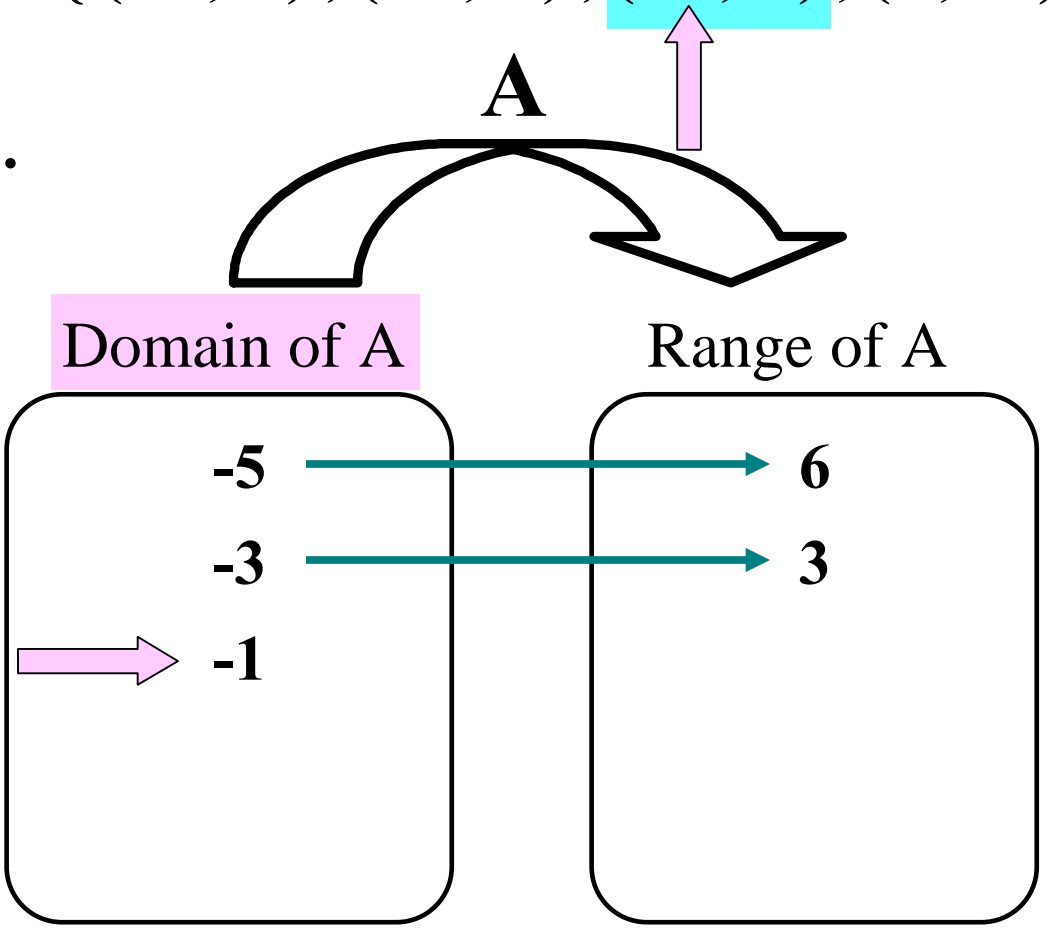

General Algebra II Unit 6 Class WS #1

Relation: A relation is a set of ordered pairs.

A relation is given using the listing method in each problem.

(b) Complete the mapping diagram for the relation.

1. A = { (-5 , 6) , (-3 , 3) , (-1 , 0) , (1, -3) , (3 , -6) }

b.

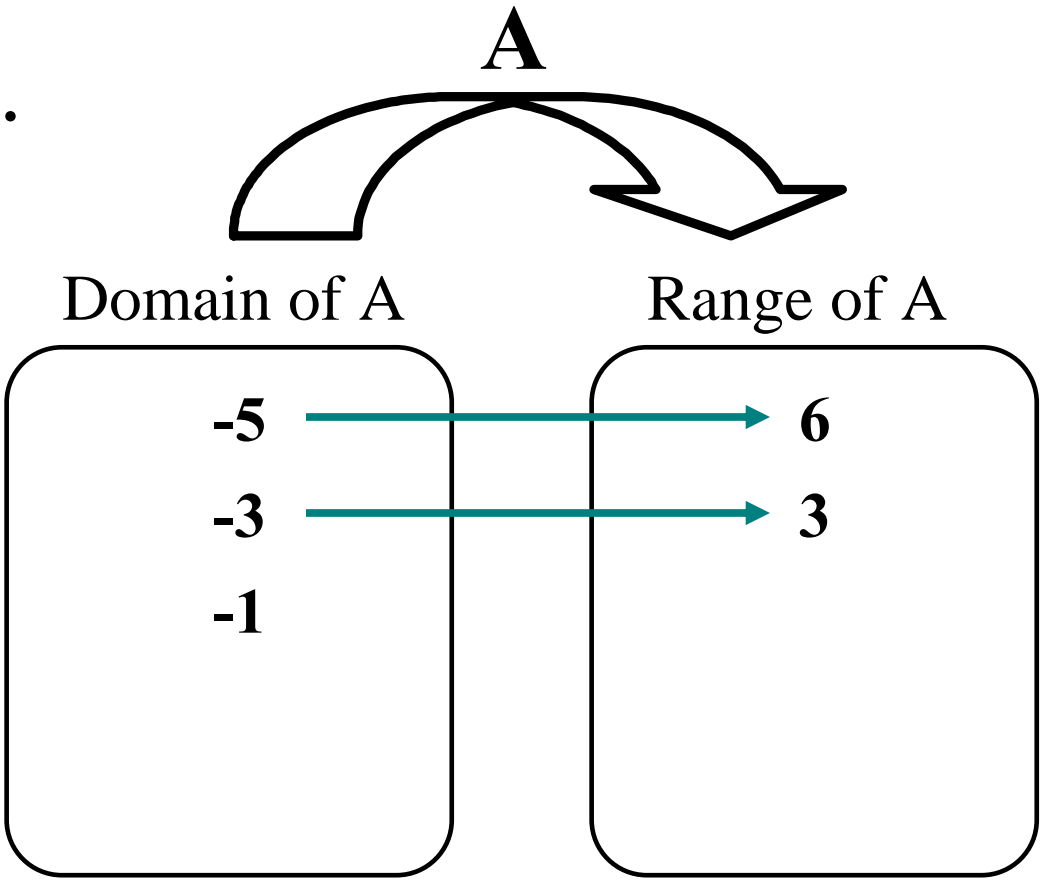

General Algebra II Unit 6 Class WS #1

Relation: A relation is a set of ordered pairs.

A relation is given using the listing method in each problem.

(b) Complete the mapping diagram for the relation.

1. A = { (-5 , 6) , (-3 , 3) , (-1 , 0) , (1, -3) , (3 , -6) }

b.

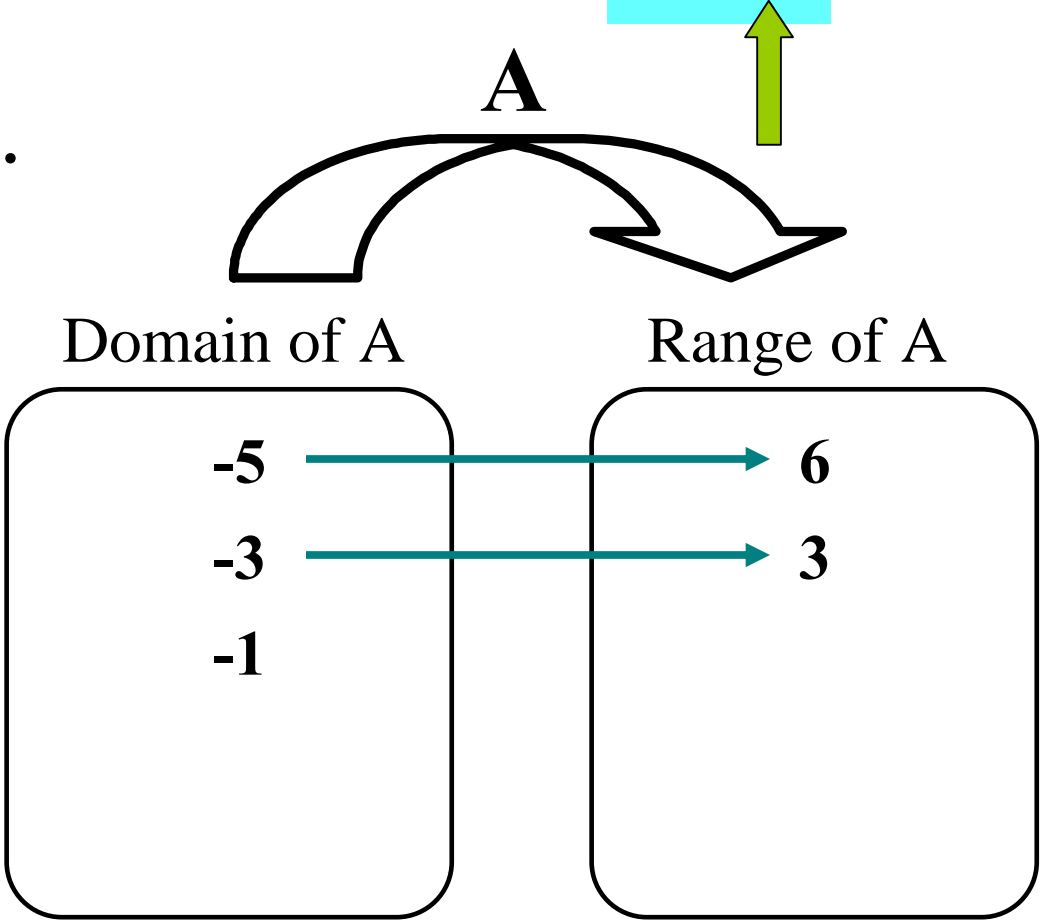

General Algebra II Unit 6 Class WS #1

Relation: A relation is a set of ordered pairs.

A relation is given using the listing method in each problem.

(b) Complete the mapping diagram for the relation.

1. A = { (-5 , 6) , (-3 , 3) , (-1 , 0) , (1, -3) , (3 , -6) }

b.

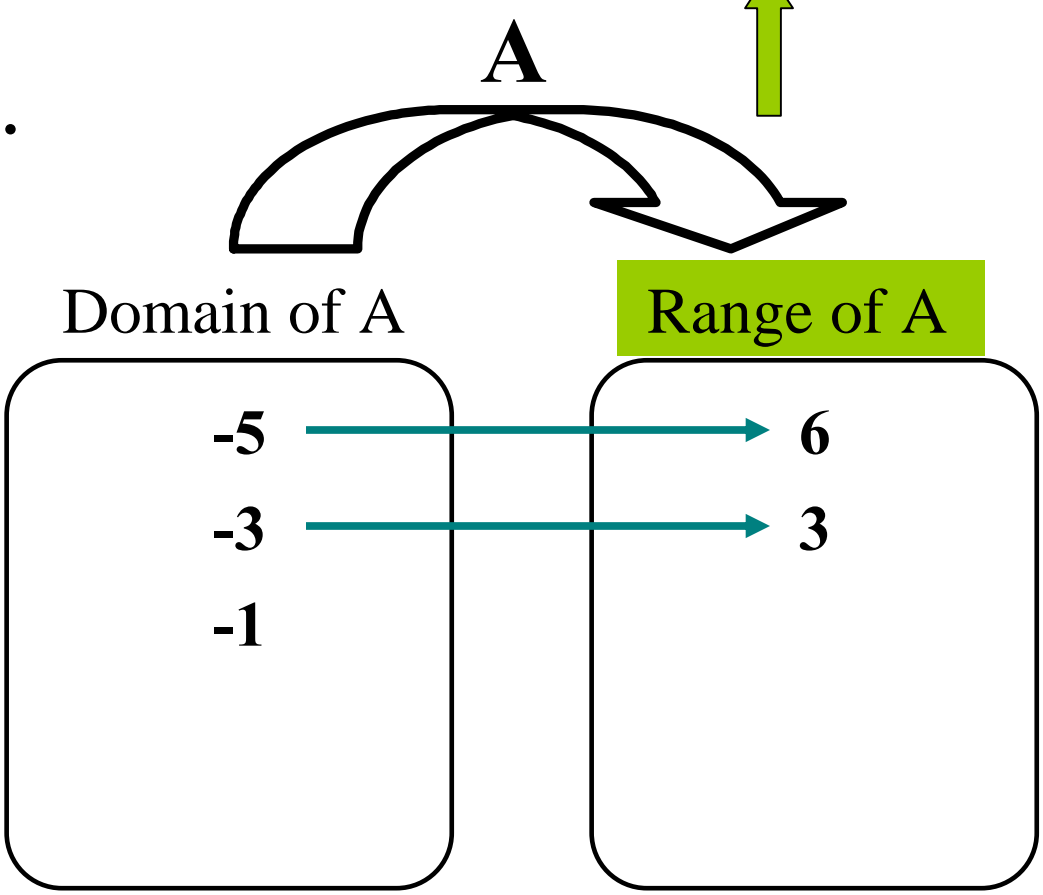

General Algebra II Unit 6 Class WS #1

Relation: A relation is a set of ordered pairs.

A relation is given using the listing method in each problem.

(b) Complete the mapping diagram for the relation.

1. A = { (-5 , 6) , (-3 , 3) , (-1 , 0) , (1, -3) , (3 , -6) }

b.

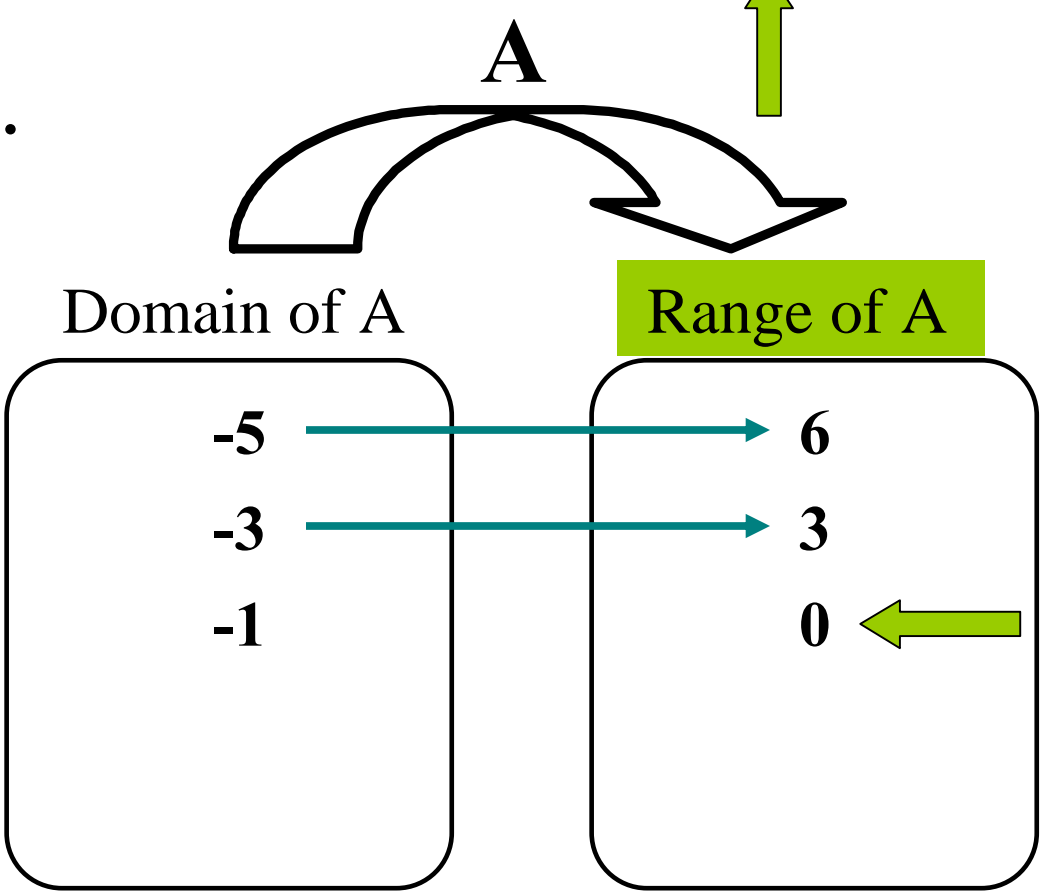

General Algebra II Unit 6 Class WS #1

Relation: A relation is a set of ordered pairs.

A relation is given using the listing method in each problem.

(b) Complete the mapping diagram for the relation.

1. A = { (-5 , 6) , (-3 , 3) , (-1 , 0) , (1, -3) , (3 , -6) }

b.

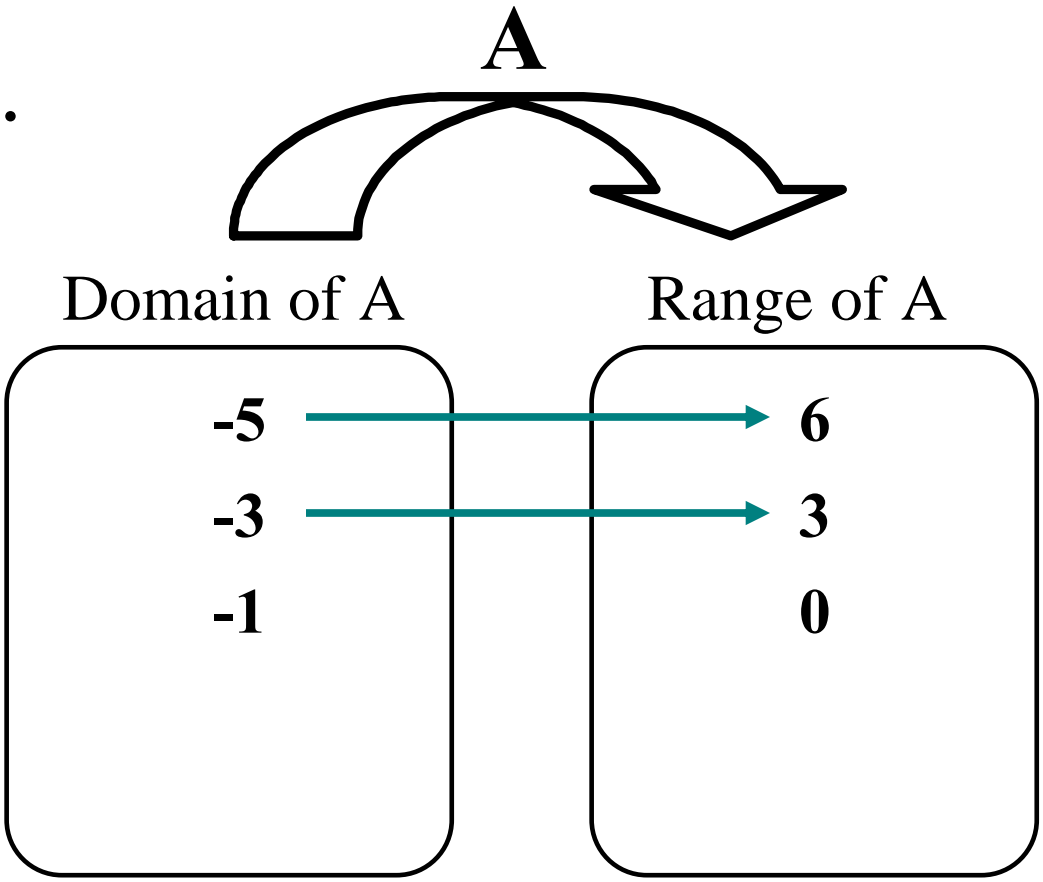

General Algebra II Unit 6 Class WS #1

Relation: A relation is a set of ordered pairs.

A relation is given using the listing method in each problem.

(b) Complete the mapping diagram for the relation.

1. A = { (-5 , 6) , (-3 , 3) , (-1 , 0) , (1, -3) , (3 , -6) }

b.

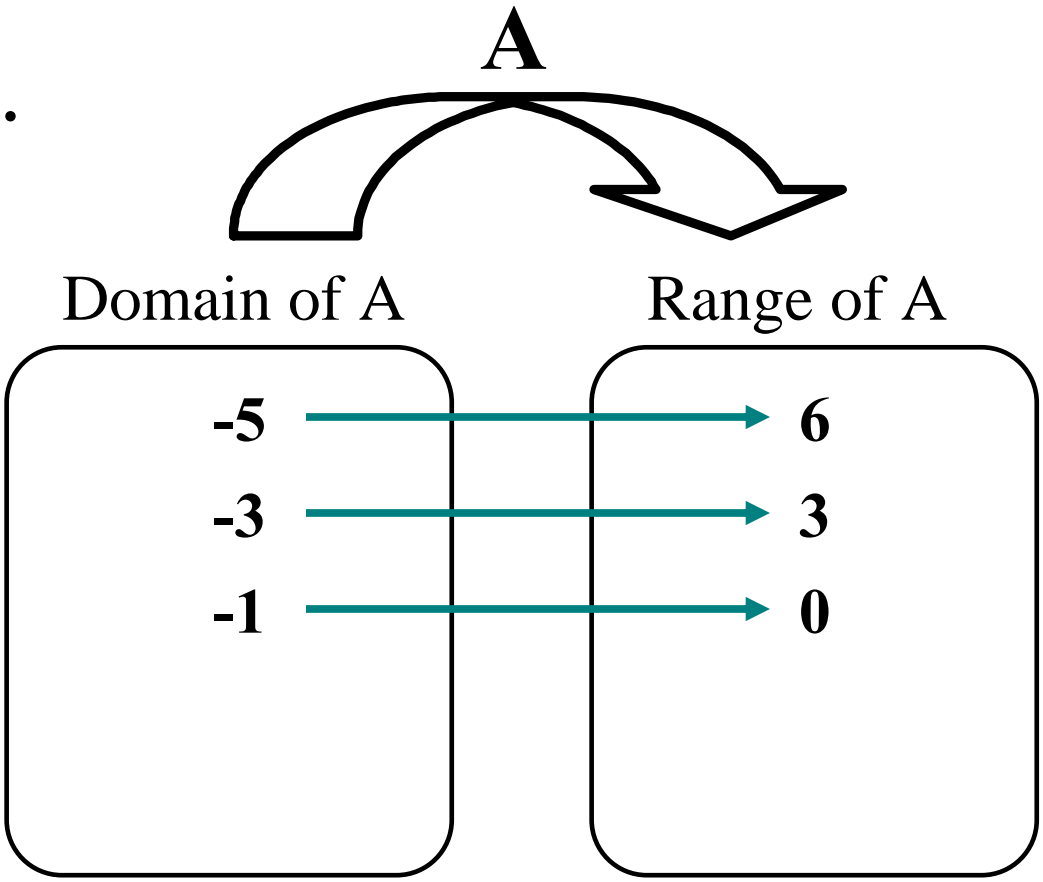

General Algebra II Unit 6 Class WS #1

Relation: A relation is a set of ordered pairs.

A relation is given using the listing method in each problem.

(b) Complete the mapping diagram for the relation.

1. A = { (-5 , 6) , (-3 , 3) , (-1 , 0) , (1, -3) , (3 , -6) }

b.

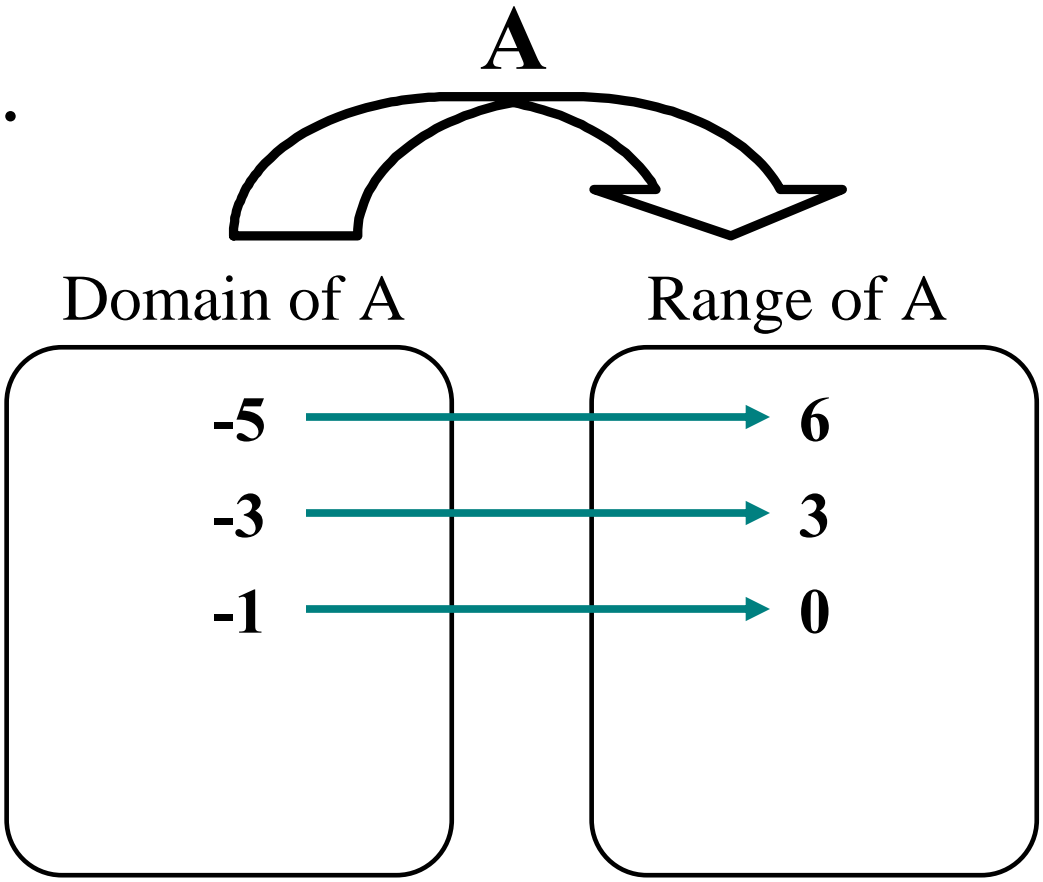

General Algebra II Unit 6 Class WS #1

Relation: A relation is a set of ordered pairs.

A relation is given using the listing method in each problem.

(b) Complete the mapping diagram for the relation.

1. A = { (-5 , 6) , (-3 , 3) , (-1 , 0) , (1, -3) , (3 , -6) }

b.

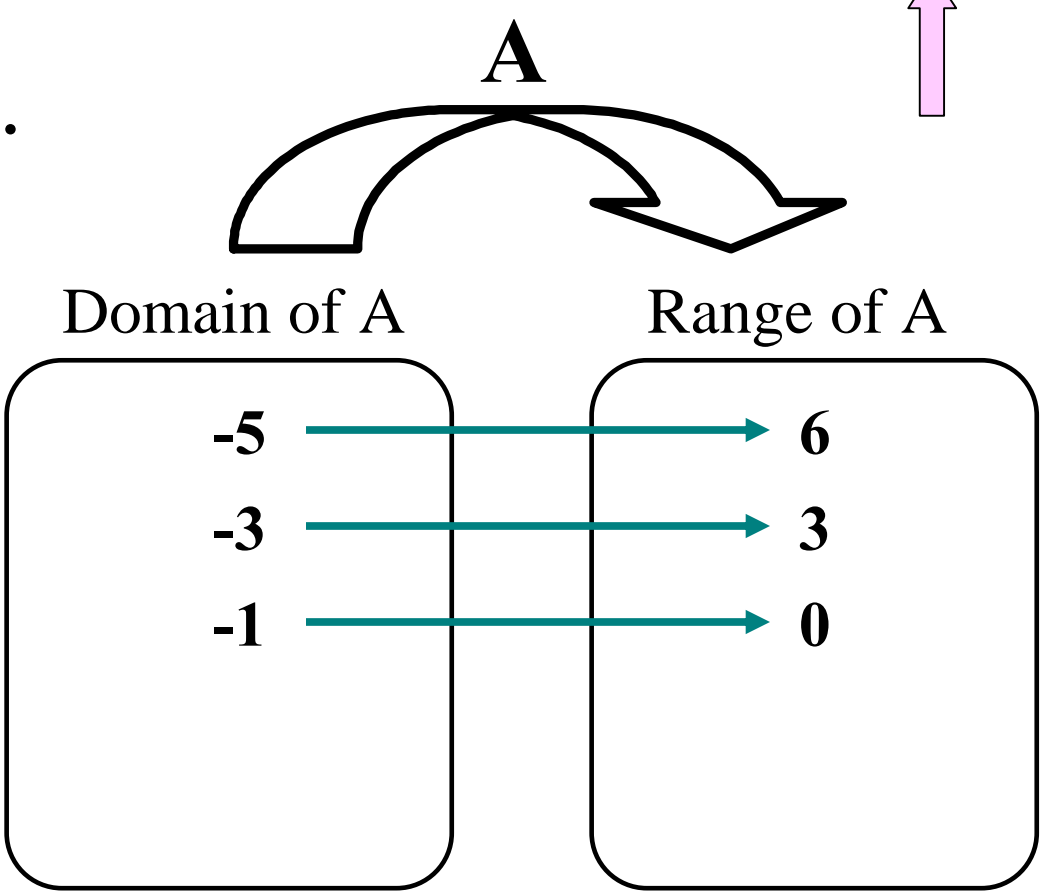

General Algebra II Unit 6 Class WS #1

Relation: A relation is a set of ordered pairs.

A relation is given using the listing method in each problem.

(b) Complete the mapping diagram for the relation.

1. A = { (-5 , 6) , (-3 , 3) , (-1 , 0) , (1, -3) , (3 , -6) }

b.

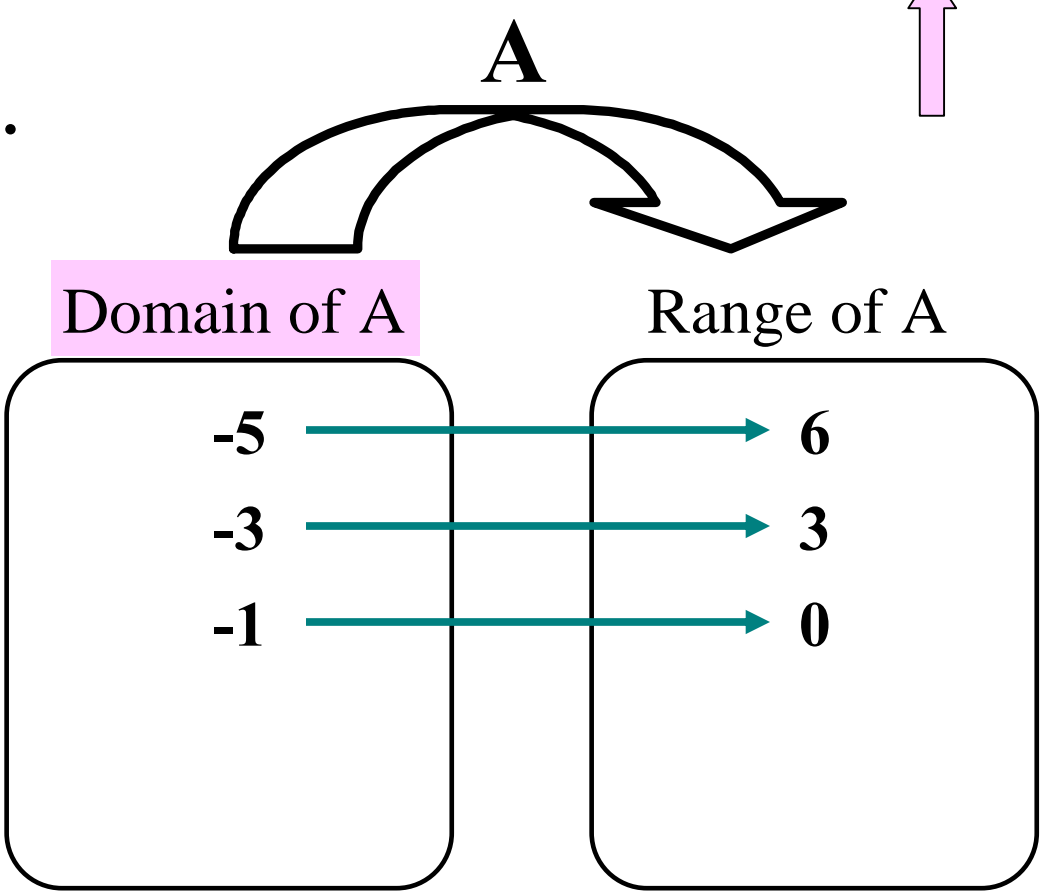

General Algebra II Unit 6 Class WS #1

Relation: A relation is a set of ordered pairs.

A relation is given using the listing method in each problem.

(b) Complete the mapping diagram for the relation.

1. A = { (-5 , 6) , (-3 , 3) , (-1 , 0) , (1, -3) , (3 , -6) }

b.

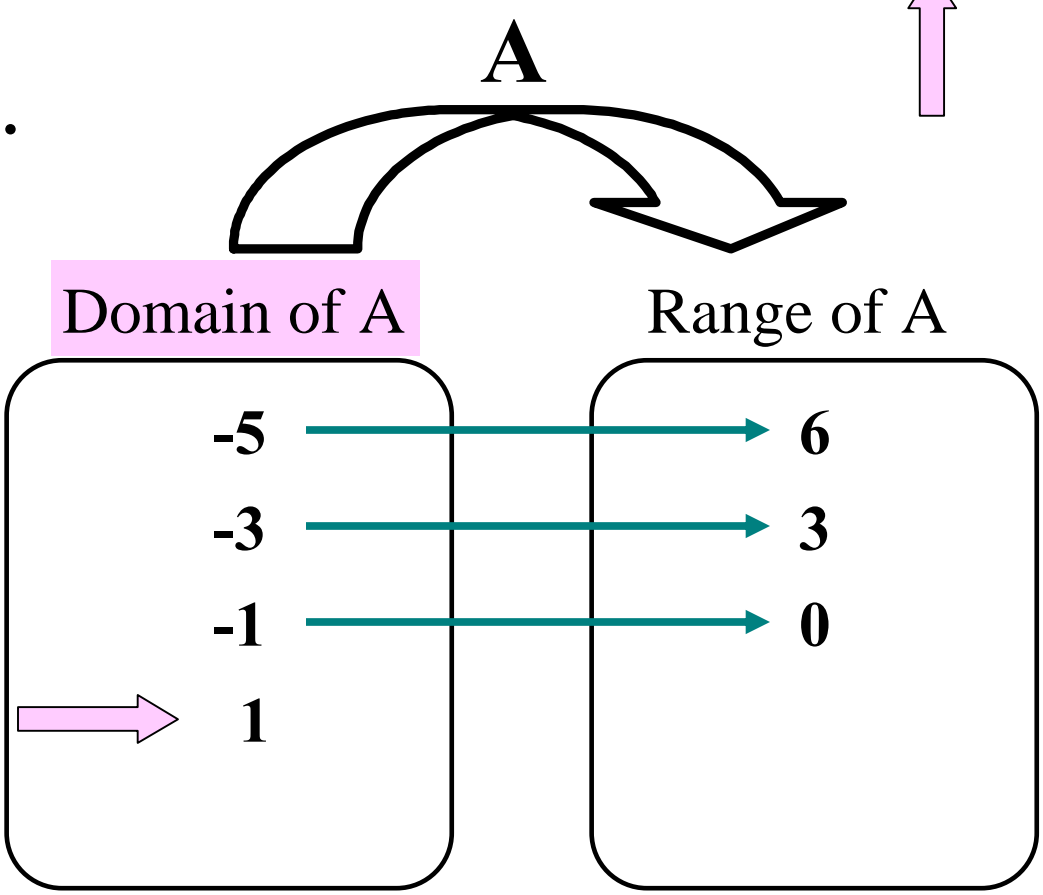

General Algebra II Unit 6 Class WS #1

Relation: A relation is a set of ordered pairs.

A relation is given using the listing method in each problem.

(b) Complete the mapping diagram for the relation.

1. A = { (-5 , 6) , (-3 , 3) , (-1 , 0) , (1, -3) , (3 , -6) }

b.

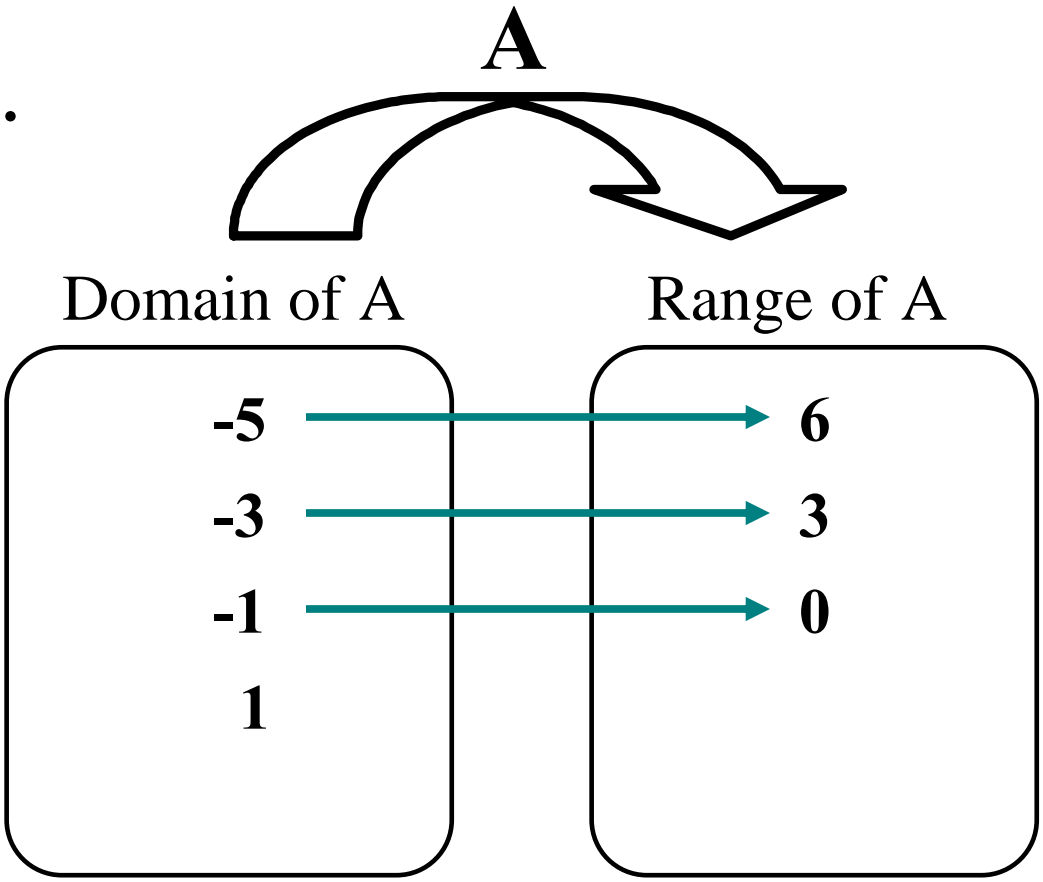

General Algebra II Unit 6 Class WS #1

Relation: A relation is a set of ordered pairs.

A relation is given using the listing method in each problem.

(b) Complete the mapping diagram for the relation.

1. A = { (-5 , 6) , (-3 , 3) , (-1 , 0) , (1, -3) , (3 , -6) }

b.

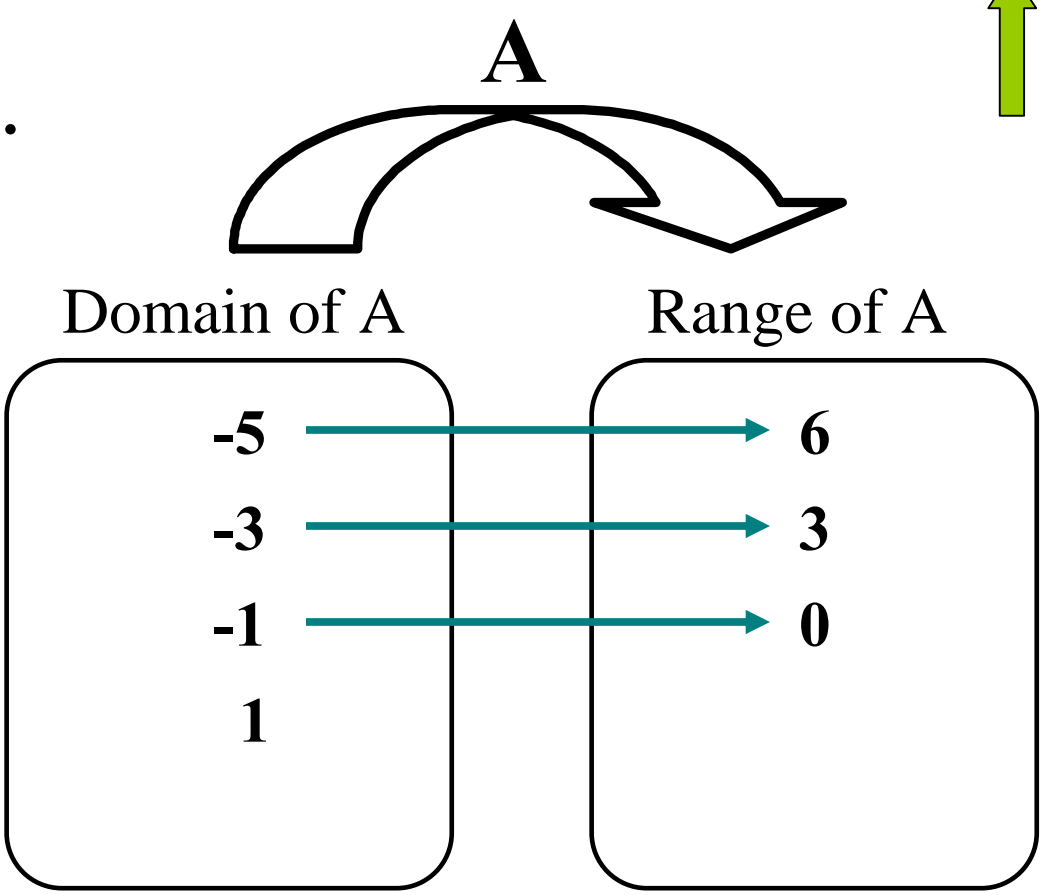

General Algebra II Unit 6 Class WS #1

Relation: A relation is a set of ordered pairs.

A relation is given using the listing method in each problem.

(b) Complete the mapping diagram for the relation.

1. A = { (-5 , 6) , (-3 , 3) , (-1 , 0) , (1, -3) , (3 , -6) }

b.

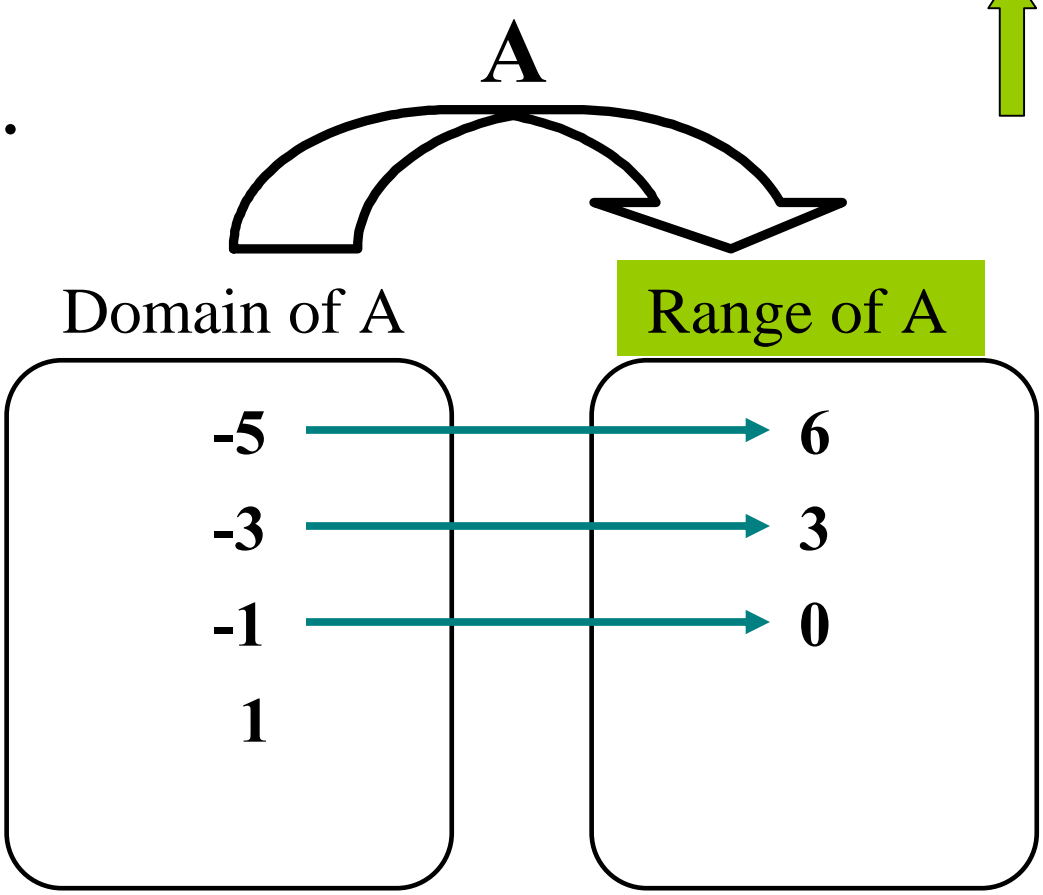

General Algebra II Unit 6 Class WS #1

Relation: A relation is a set of ordered pairs.

A relation is given using the listing method in each problem.

(b) Complete the mapping diagram for the relation.

1. A = { (-5 , 6) , (-3 , 3) , (-1 , 0) , (1, -3) , (3 , -6) }

b.

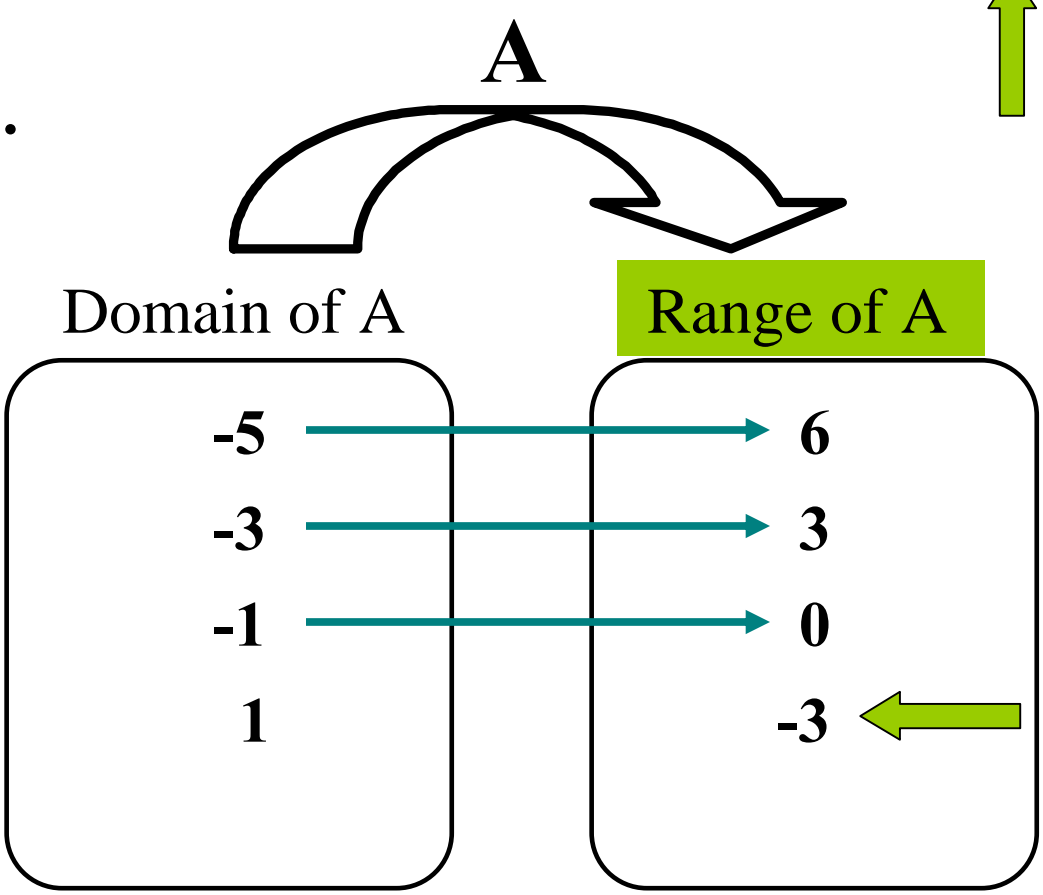

General Algebra II Unit 6 Class WS #1

Relation: A relation is a set of ordered pairs.

A relation is given using the listing method in each problem.

(b) Complete the mapping diagram for the relation.

1. A = { (-5 , 6) , (-3 , 3) , (-1 , 0) , (1, -3) , (3 , -6) }

b.

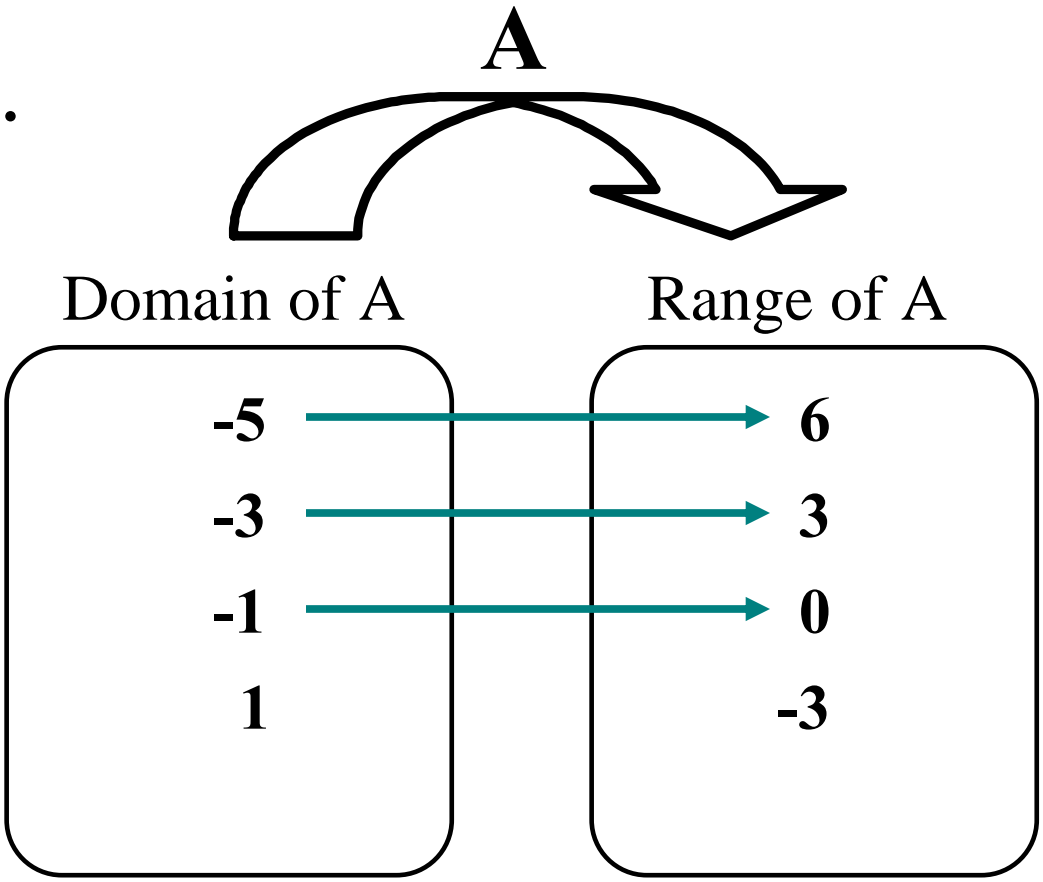

General Algebra II Unit 6 Class WS #1

Relation: A relation is a set of ordered pairs.

A relation is given using the listing method in each problem.

(b) Complete the mapping diagram for the relation.

1. A = { (-5 , 6) , (-3 , 3) , (-1 , 0) , (1, -3) , (3 , -6) }

b.

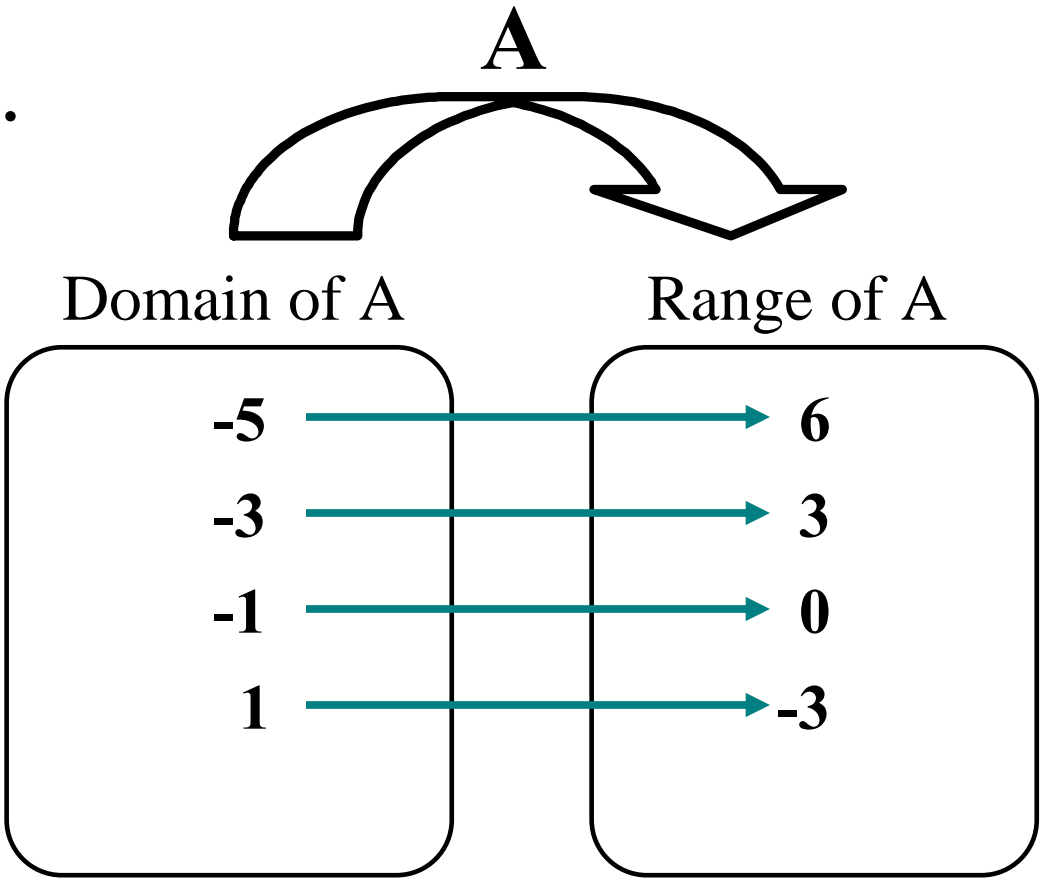

General Algebra II Unit 6 Class WS #1

Relation: A relation is a set of ordered pairs.

A relation is given using the listing method in each problem.

(b) Complete the mapping diagram for the relation.

1. A = { (-5 , 6) , (-3 , 3) , (-1 , 0) , (1, -3) , (3 , -6) }

b.

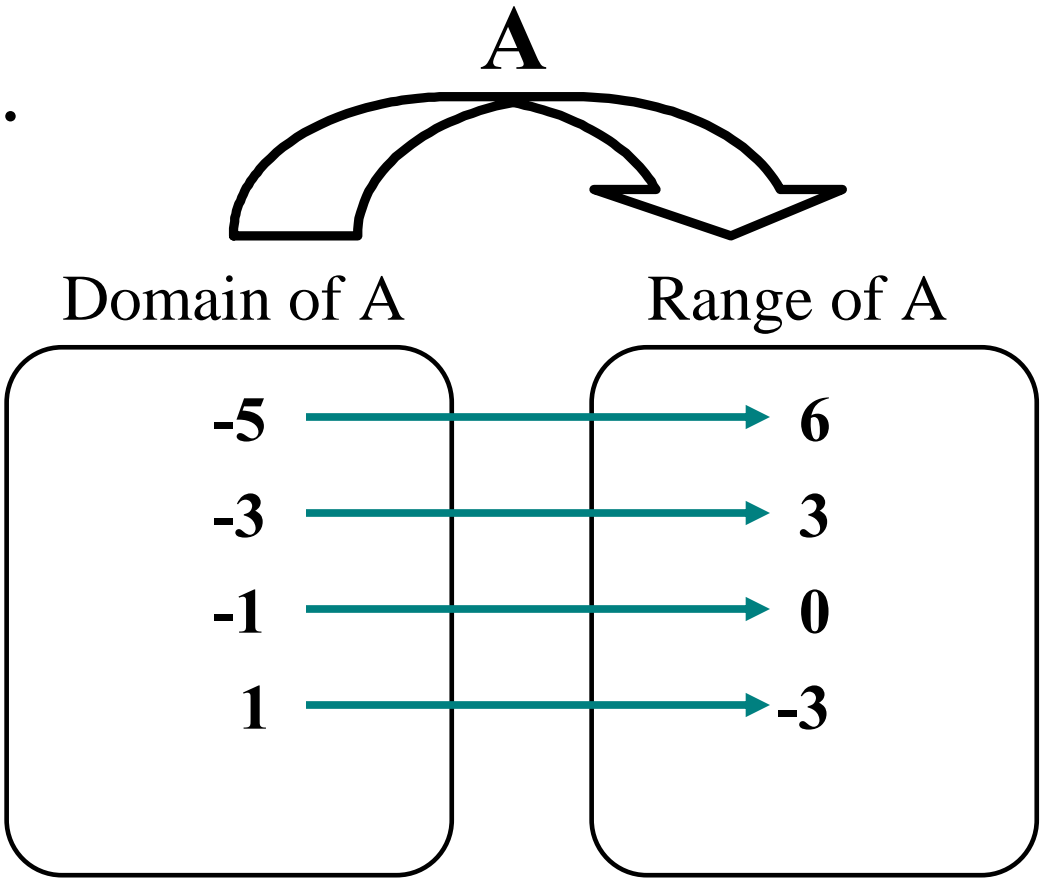

General Algebra II Unit 6 Class WS #1

Relation: A relation is a set of ordered pairs.

A relation is given using the listing method in each problem.

(b) Complete the mapping diagram for the relation.

1. A = { (-5 , 6) , (-3 , 3) , (-1 , 0) , (1, -3) , (3 , -6) }

b.

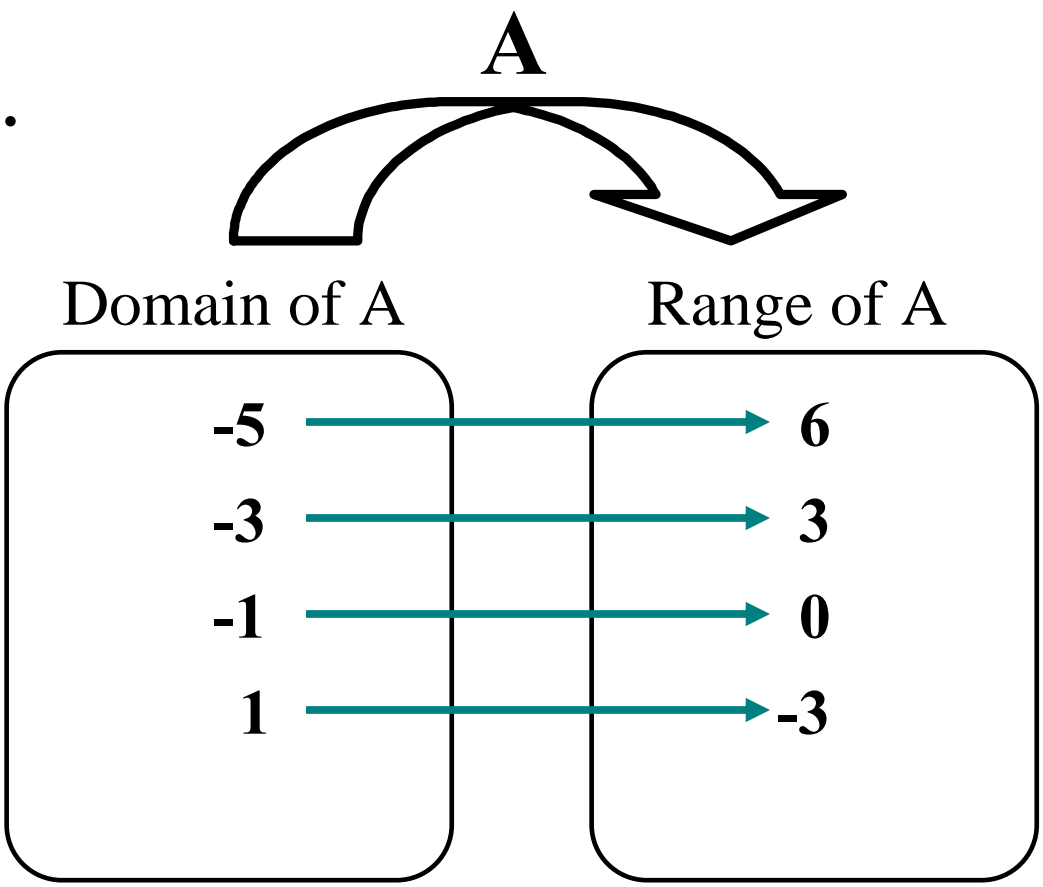

General Algebra II Unit 6 Class WS #1

Relation: A relation is a set of ordered pairs.

A relation is given using the listing method in each problem.

(b) Complete the mapping diagram for the relation.

1. A = { (-5 , 6) , (-3 , 3) , (-1 , 0) , (1, -3) , (3 , -6) }

b.

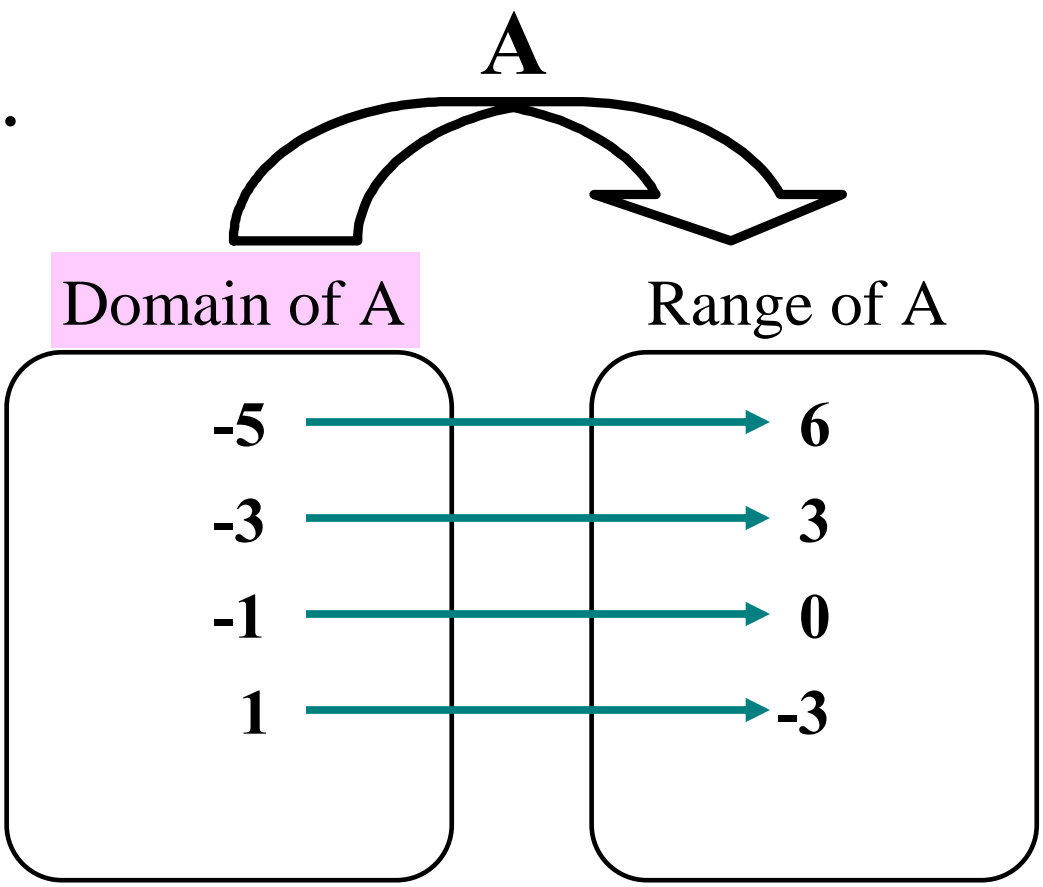

General Algebra II Unit 6 Class WS #1

Relation: A relation is a set of ordered pairs.

A relation is given using the listing method in each problem.

(b) Complete the mapping diagram for the relation.

1. A = { (-5 , 6) , (-3 , 3) , (-1 , 0) , (1, -3) , (3 , -6) }

b.

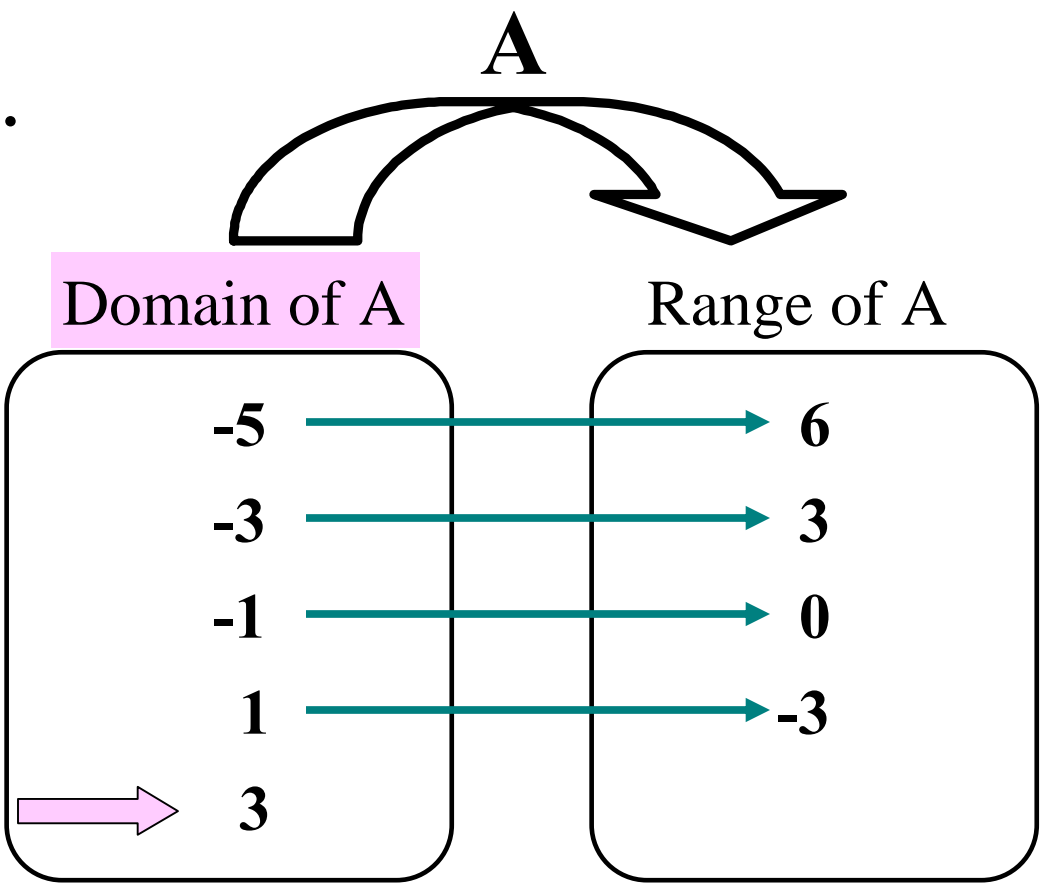

General Algebra II Unit 6 Class WS #1

Relation: A relation is a set of ordered pairs.

A relation is given using the listing method in each problem.

(b) Complete the mapping diagram for the relation.

1. A = { (-5 , 6) , (-3 , 3) , (-1 , 0) , (1, -3) , (3 , -6) }

b.

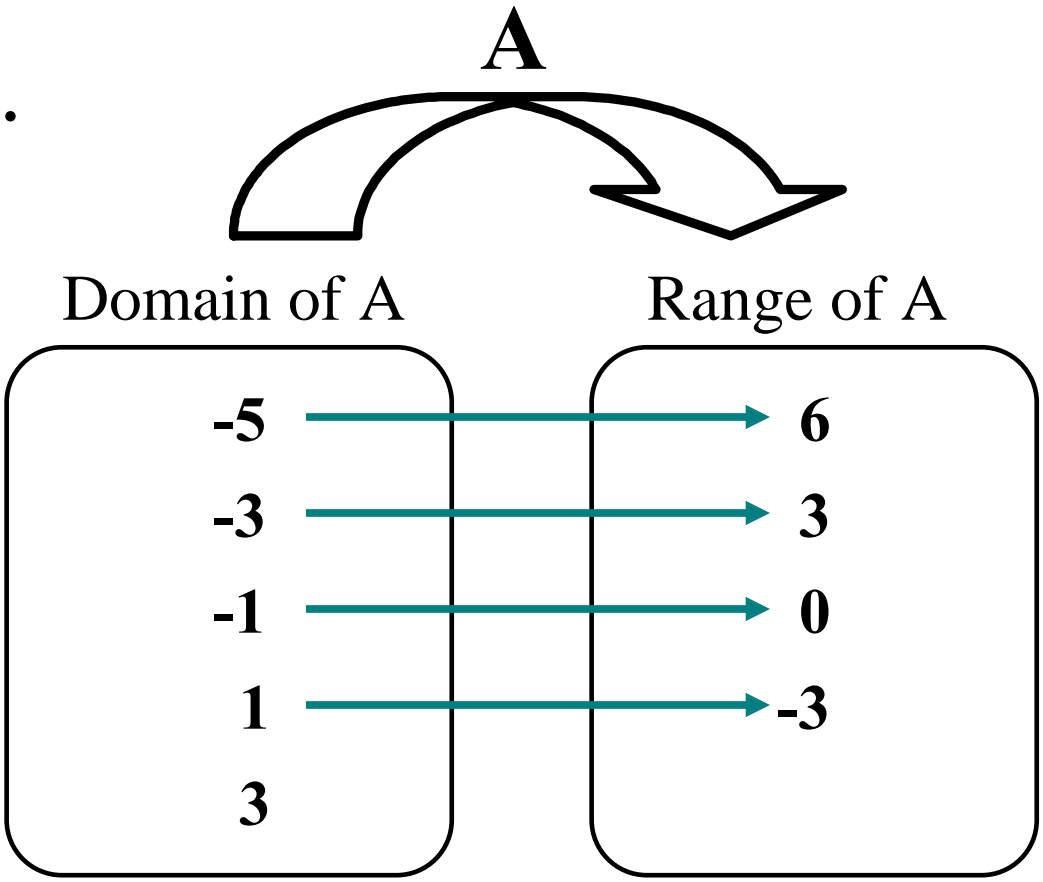

General Algebra II Unit 6 Class WS #1

Relation: A relation is a set of ordered pairs.

A relation is given using the listing method in each problem.

(b) Complete the mapping diagram for the relation.

1. A = { (-5 , 6) , (-3 , 3) , (-1 , 0) , (1, -3) , (3 , -6) }

b.

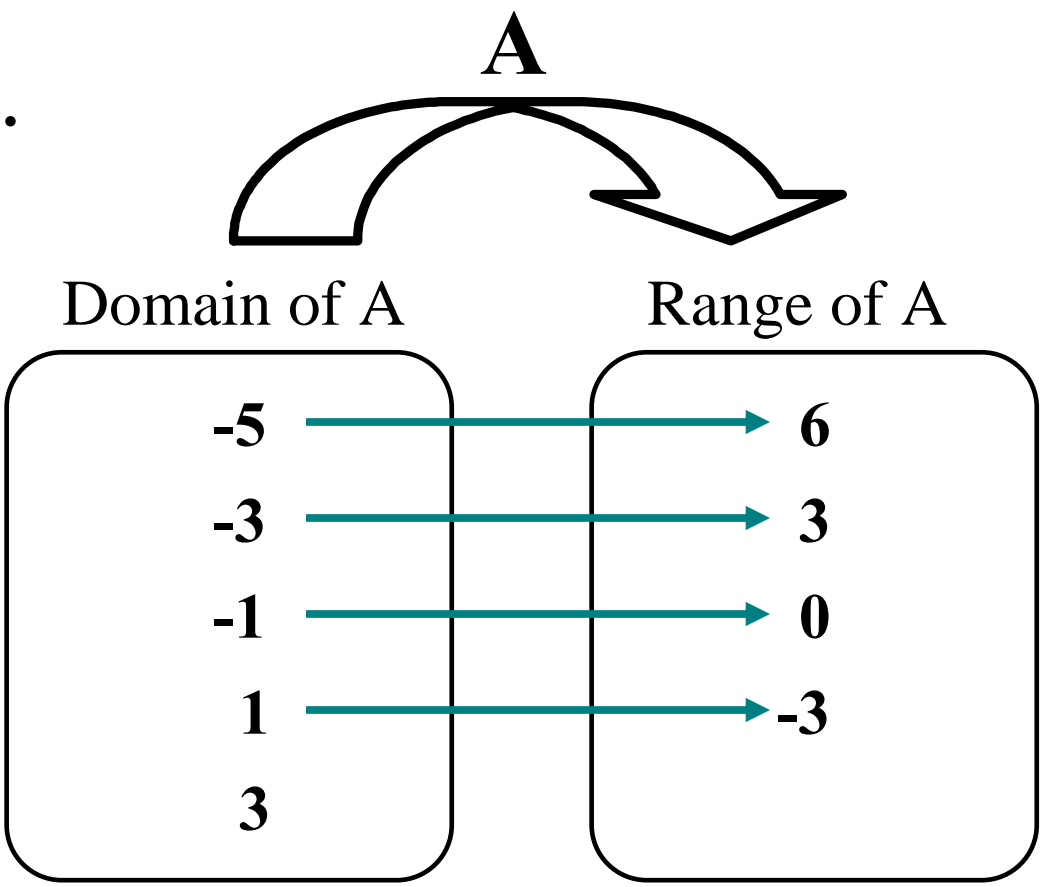

General Algebra II Unit 6 Class WS #1

Relation: A relation is a set of ordered pairs.

A relation is given using the listing method in each problem.

(b) Complete the mapping diagram for the relation.

1. A = { (-5 , 6) , (-3 , 3) , (-1 , 0) , (1, -3) , (3 , -6) }

b.

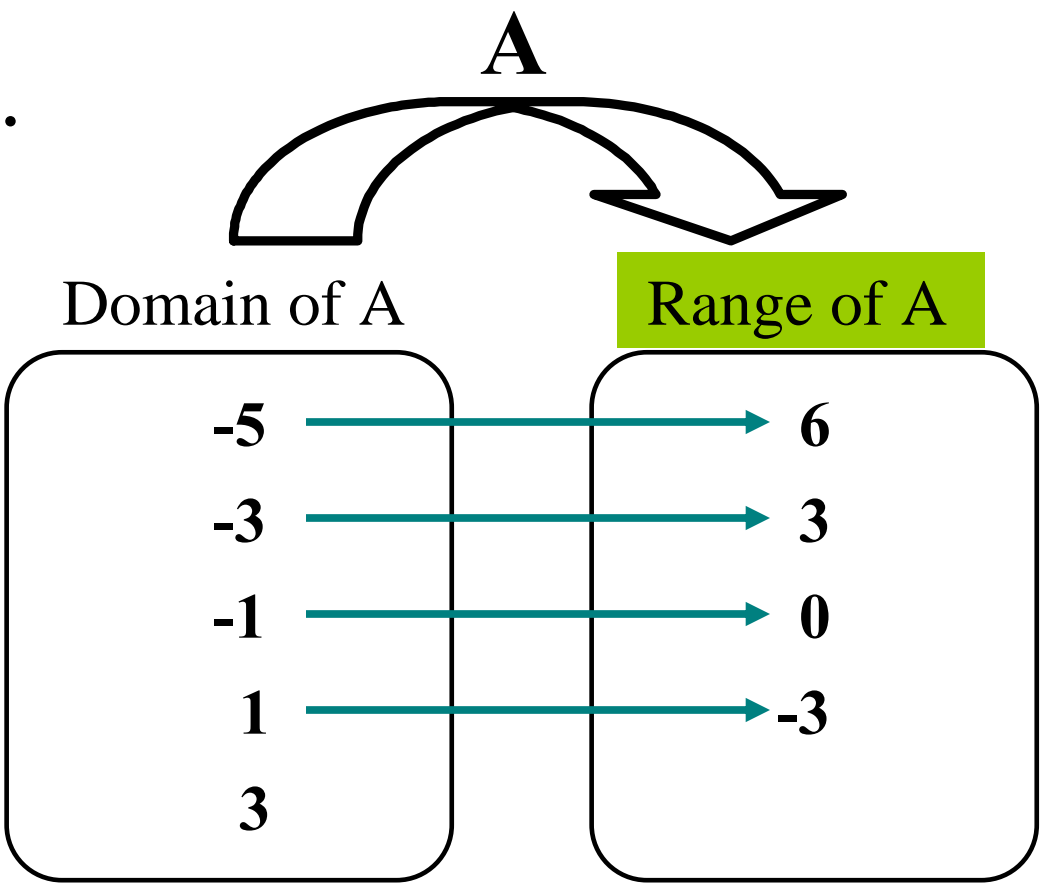

General Algebra II Unit 6 Class WS #1

Relation: A relation is a set of ordered pairs.

A relation is given using the listing method in each problem.

(b) Complete the mapping diagram for the relation.

1. A = { (-5 , 6) , (-3 , 3) , (-1 , 0) , (1, -3) , (3 , -6) }

b.

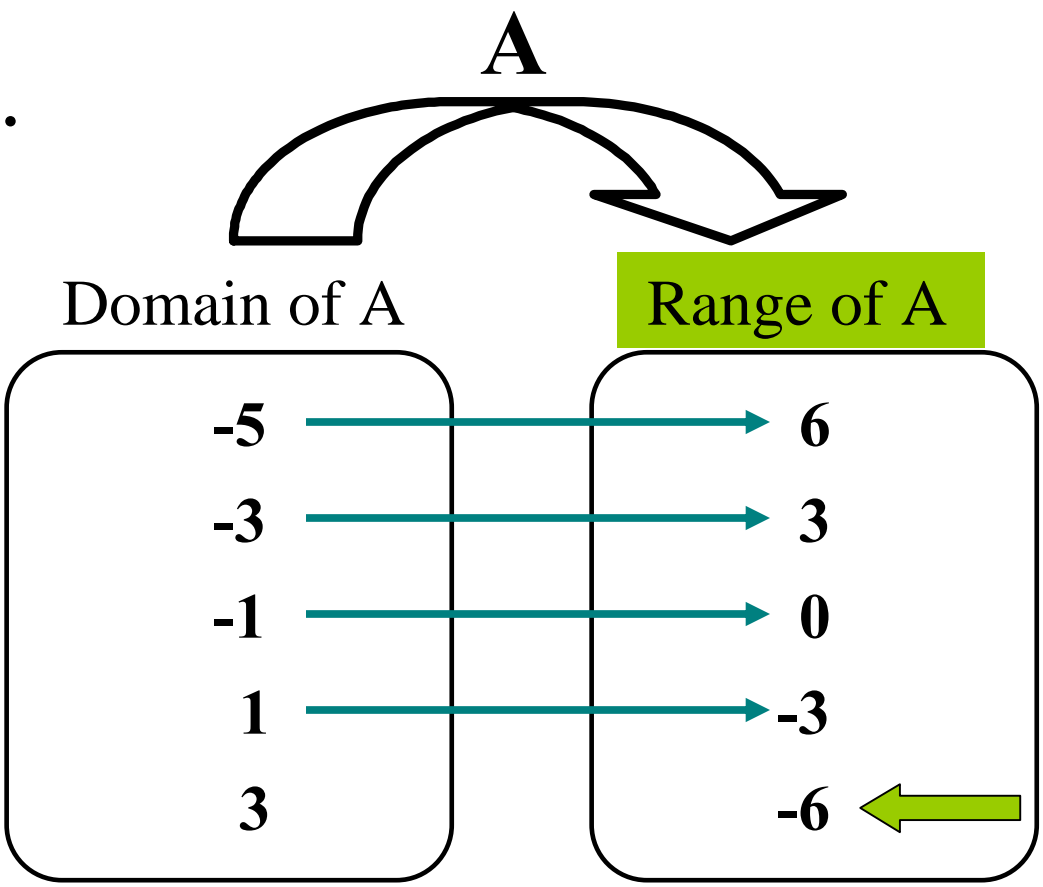

General Algebra II Unit 6 Class WS #1

Relation: A relation is a set of ordered pairs.

A relation is given using the listing method in each problem.

(b) Complete the mapping diagram for the relation.

1. A = { (-5 , 6) , (-3 , 3) , (-1 , 0) , (1, -3) , (3 , -6) }

b.

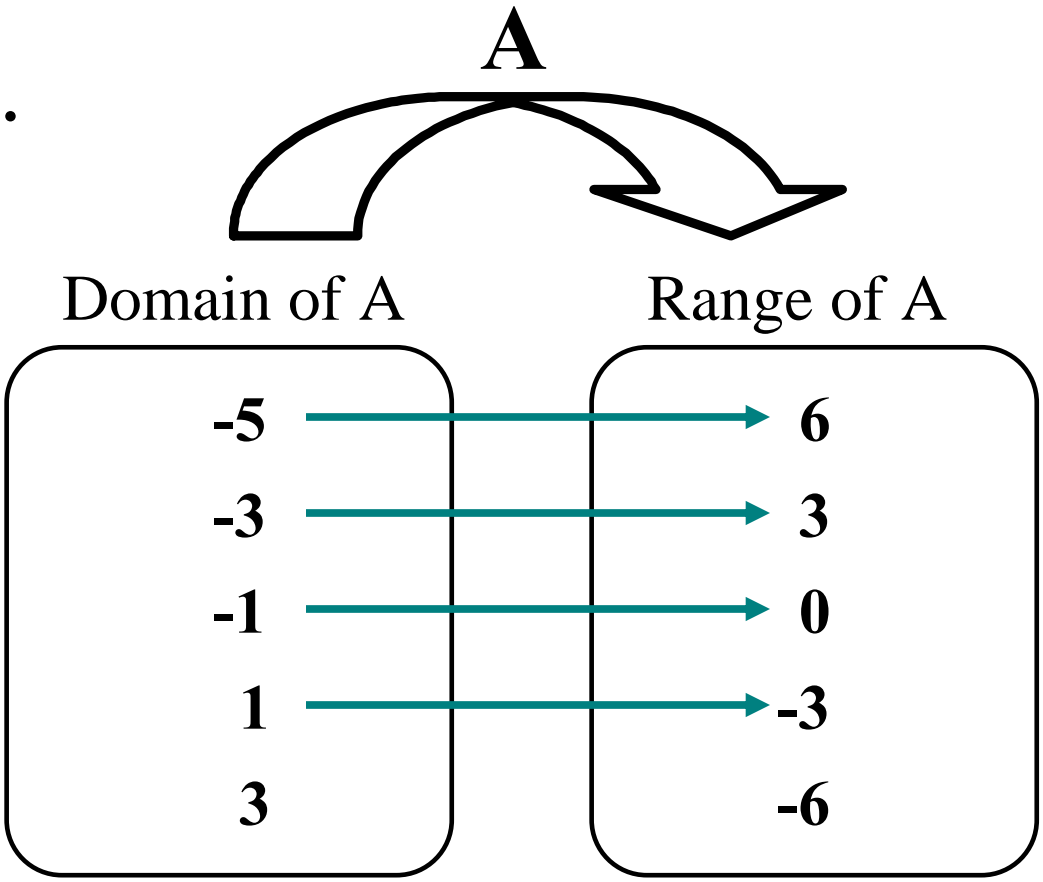

General Algebra II Unit 6 Class WS #1

Relation: A relation is a set of ordered pairs.

A relation is given using the listing method in each problem.

(b) Complete the mapping diagram for the relation.

1. A = { (-5 , 6) , (-3 , 3) , (-1 , 0) , (1, -3) , (3 , -6) }

b.

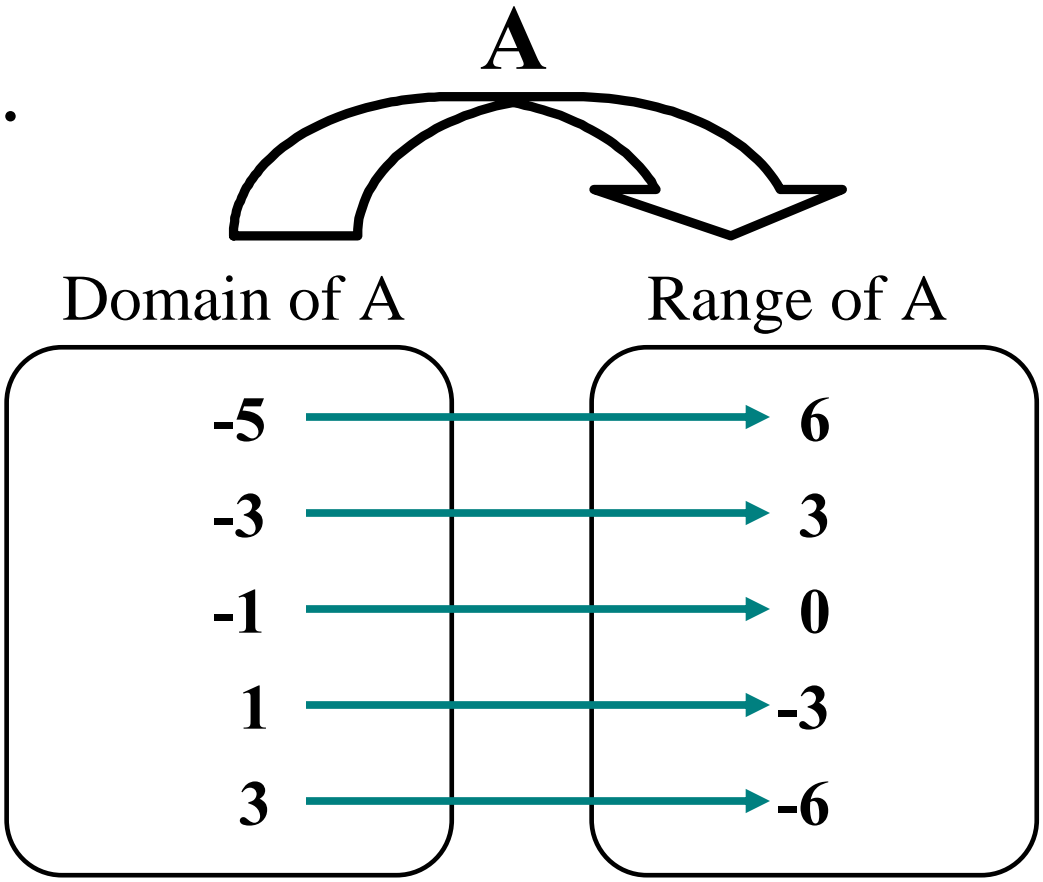

General Algebra II Unit 6 Class WS #1

Relation: A relation is a set of ordered pairs.

A relation is given using the listing method in each problem.

(a) Graph the relation.

2. B = {(-4 , 3), (-4 , 0), (-4 , -3), (0, 0), (4 , 3), (4 , 0), (4 , -3) }

General Algebra II Unit 6 Class WS #1

Relation: A relation is a set of ordered pairs.

A relation is given using the listing method in each problem.

(a) Graph the relation.

2. B = {(-4 , 3), (-4 , 0), (-4 , -3), (0, 0), (4 , 3), (4 , 0), (4 , -3) }

a.

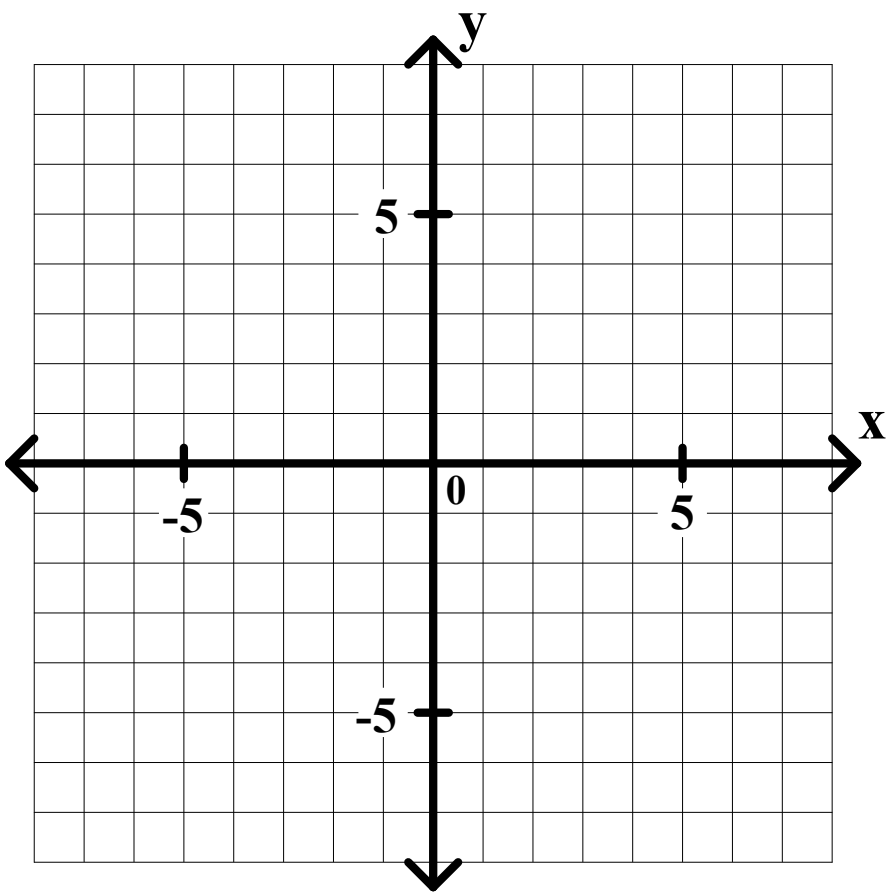

General Algebra II Unit 6 Class WS #1

Relation: A relation is a set of ordered pairs.

A relation is given using the listing method in each problem.

(a) Graph the relation.

2. B = {(-4 , 3), (-4 , 0), (-4 , -3), (0, 0), (4 , 3), (4 , 0), (4 , -3) }

a.

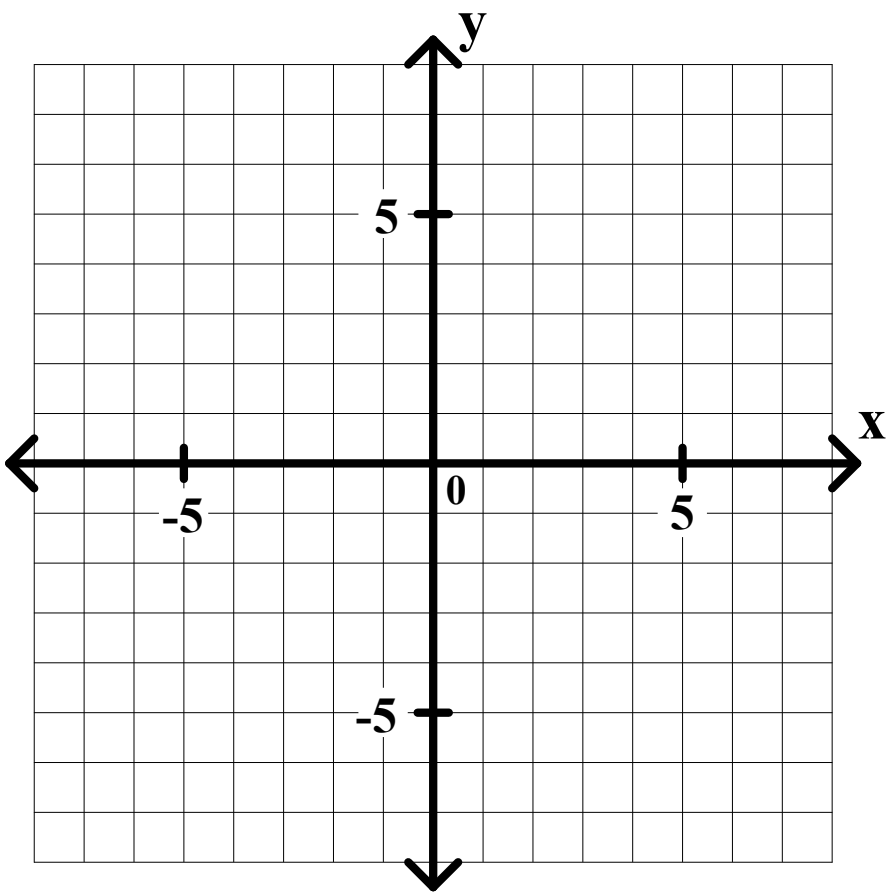

General Algebra II Unit 6 Class WS #1

Relation: A relation is a set of ordered pairs.

A relation is given using the listing method in each problem.

(a) Graph the relation.

2. B = {(-4 , 3), (-4 , 0), (-4 , -3), (0, 0), (4 , 3), (4 , 0), (4 , -3) }

a.

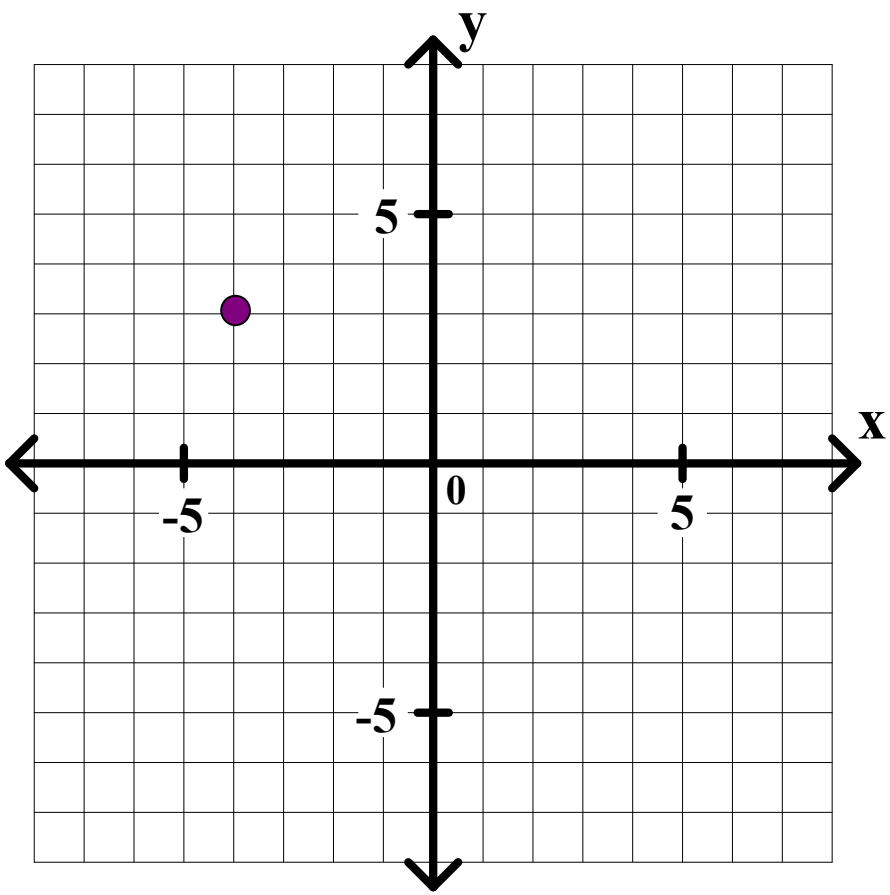

General Algebra II Unit 6 Class WS #1

Relation: A relation is a set of ordered pairs.

A relation is given using the listing method in each problem.

(a) Graph the relation.

2. B = {(-4 , 3), (-4 , 0), (-4 , -3), (0, 0), (4 , 3), (4 , 0), (4 , -3) }

a.

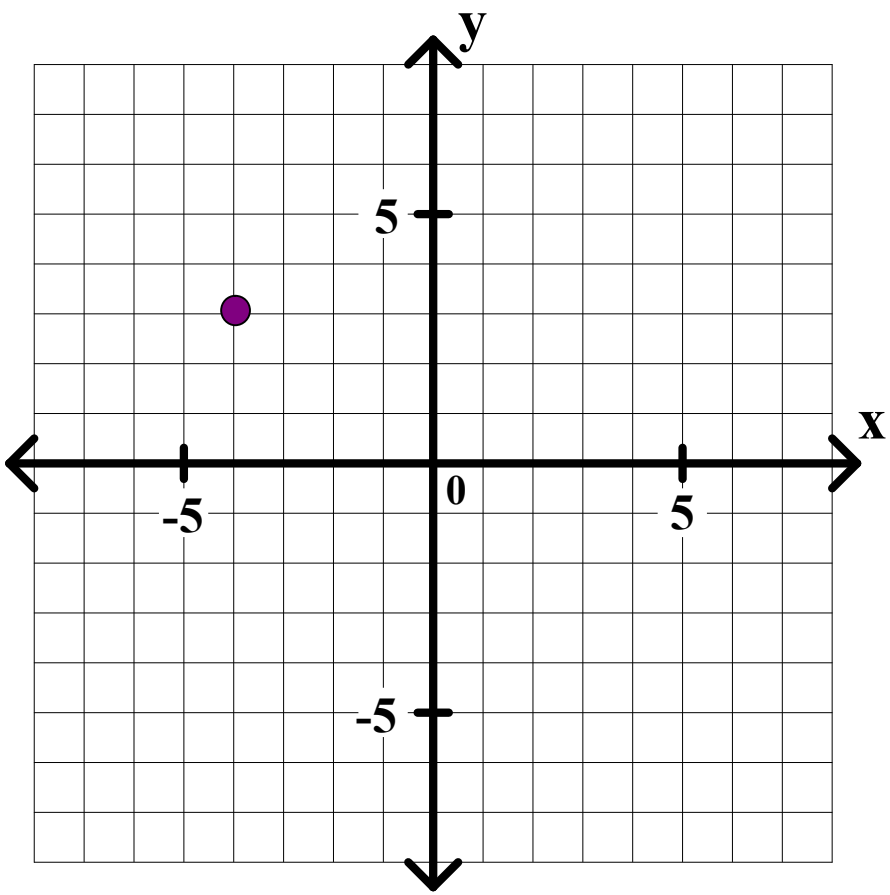

General Algebra II Unit 6 Class WS #1

Relation: A relation is a set of ordered pairs.

A relation is given using the listing method in each problem.

(a) Graph the relation.

2. B = {(-4 , 3), (-4 , 0), (-4 , -3), (0, 0), (4 , 3), (4 , 0), (4 , -3) }

a.

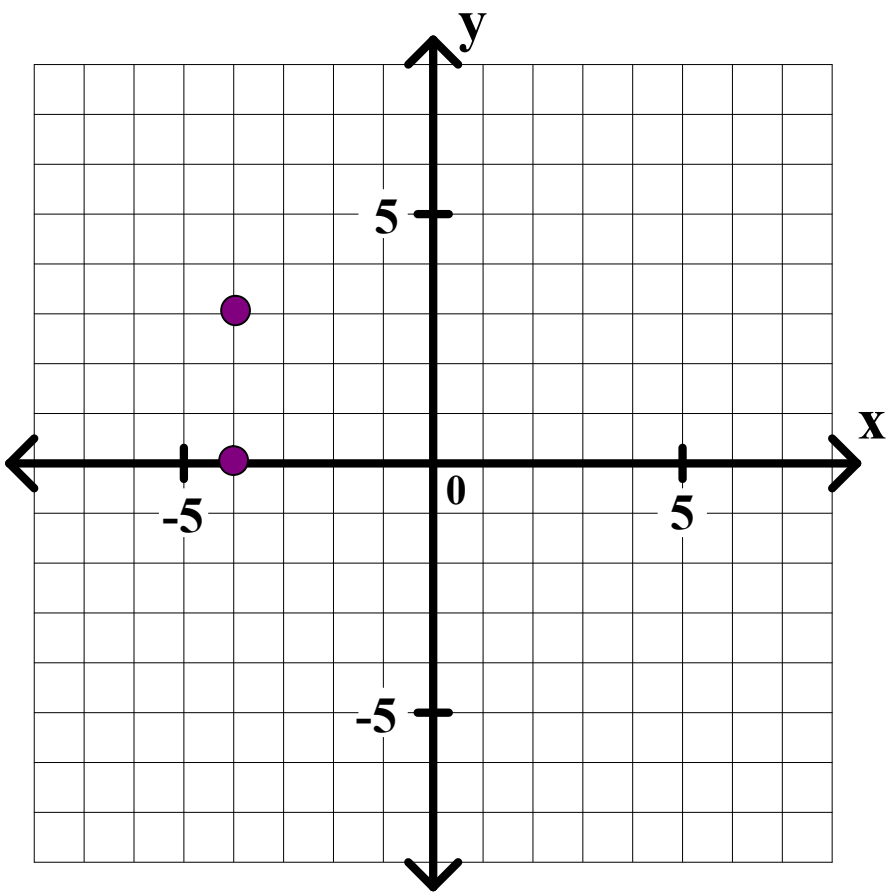

General Algebra II Unit 6 Class WS #1

Relation: A relation is a set of ordered pairs.

A relation is given using the listing method in each problem.

(a) Graph the relation.

2. B = {(-4 , 3), (-4 , 0), (-4 , -3), (0, 0), (4 , 3), (4 , 0), (4 , -3) }

a.

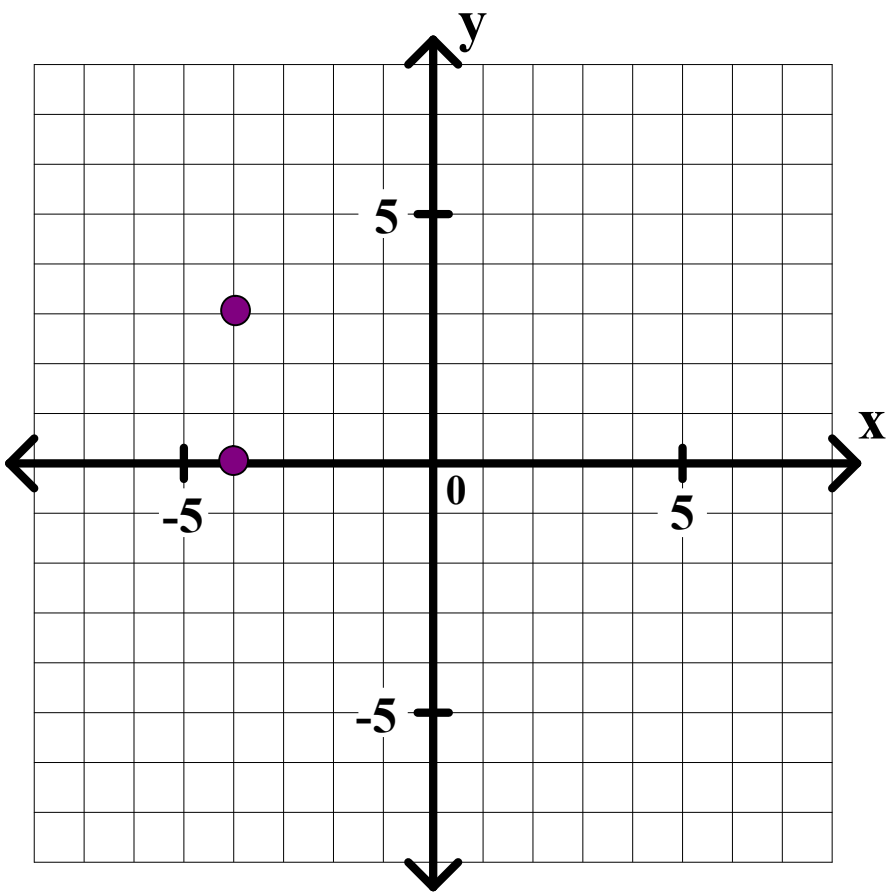

General Algebra II Unit 6 Class WS #1

Relation: A relation is a set of ordered pairs.

A relation is given using the listing method in each problem.

(a) Graph the relation.

2. B = {(-4 , 3), (-4 , 0), (-4 , -3), (0, 0), (4 , 3), (4 , 0), (4 , -3) }

a.

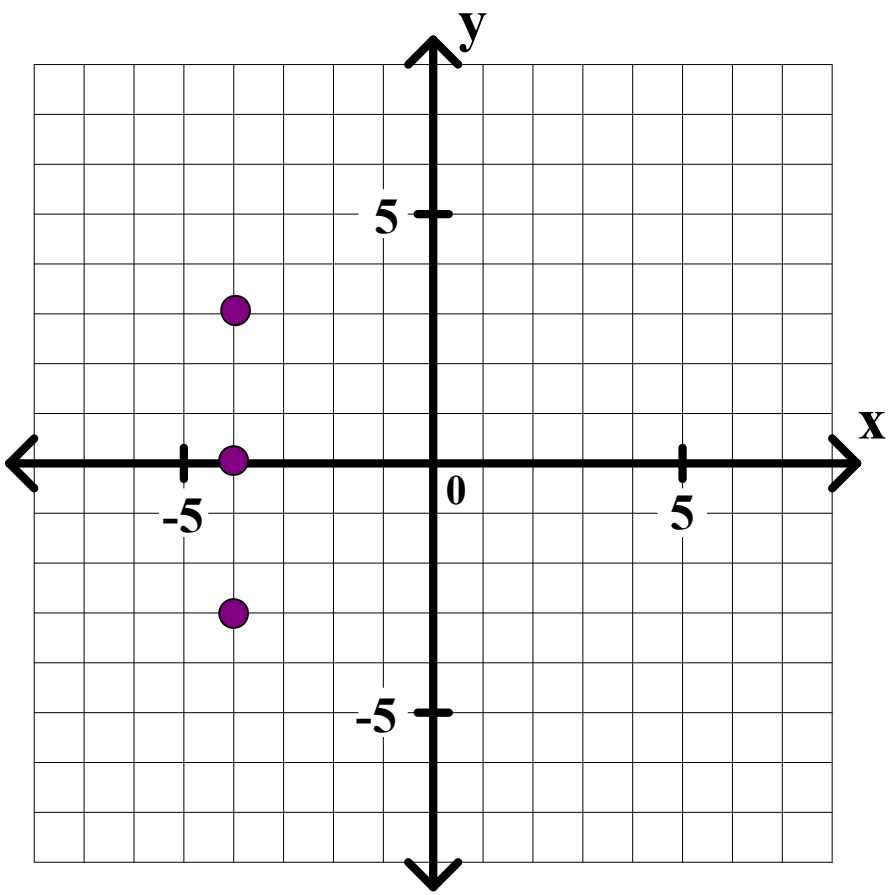

General Algebra II Unit 6 Class WS #1

Relation: A relation is a set of ordered pairs.

A relation is given using the listing method in each problem.

(a) Graph the relation.

2. B = {(-4 , 3), (-4 , 0), (-4 , -3), (0, 0), (4 , 3), (4 , 0), (4 , -3) }

a.

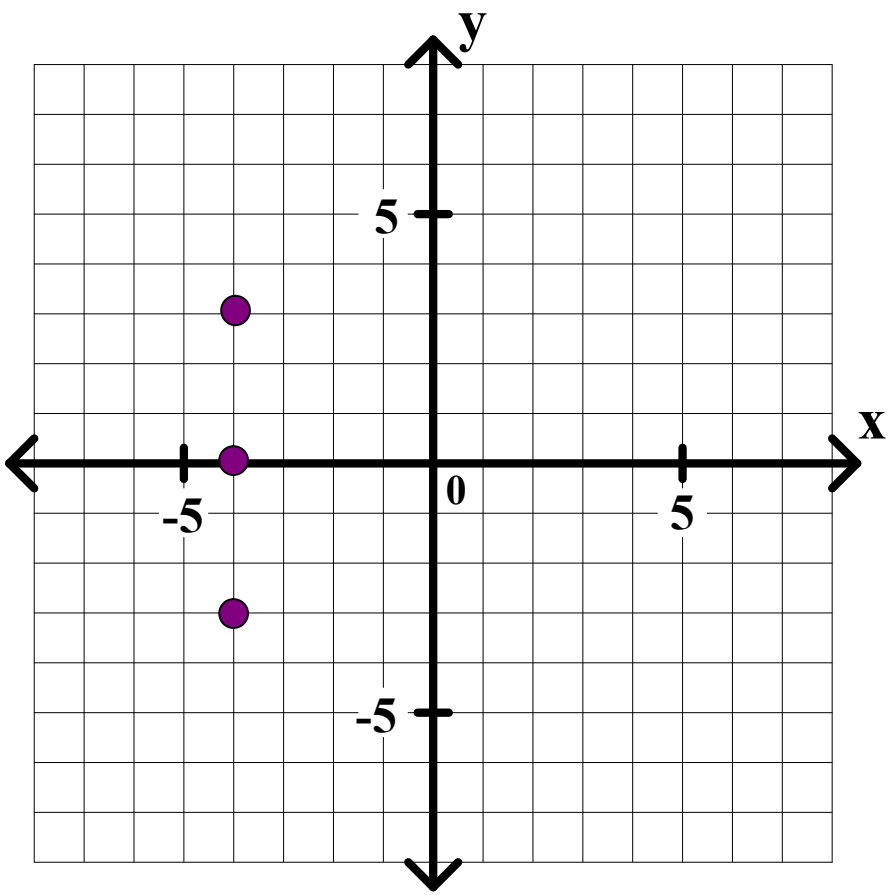

General Algebra II Unit 6 Class WS #1

Relation: A relation is a set of ordered pairs.

A relation is given using the listing method in each problem.

(a) Graph the relation.

2. B = {(-4 , 3), (-4 , 0), (-4 , -3), (0, 0), (4 , 3), (4 , 0), (4 , -3) }

a.

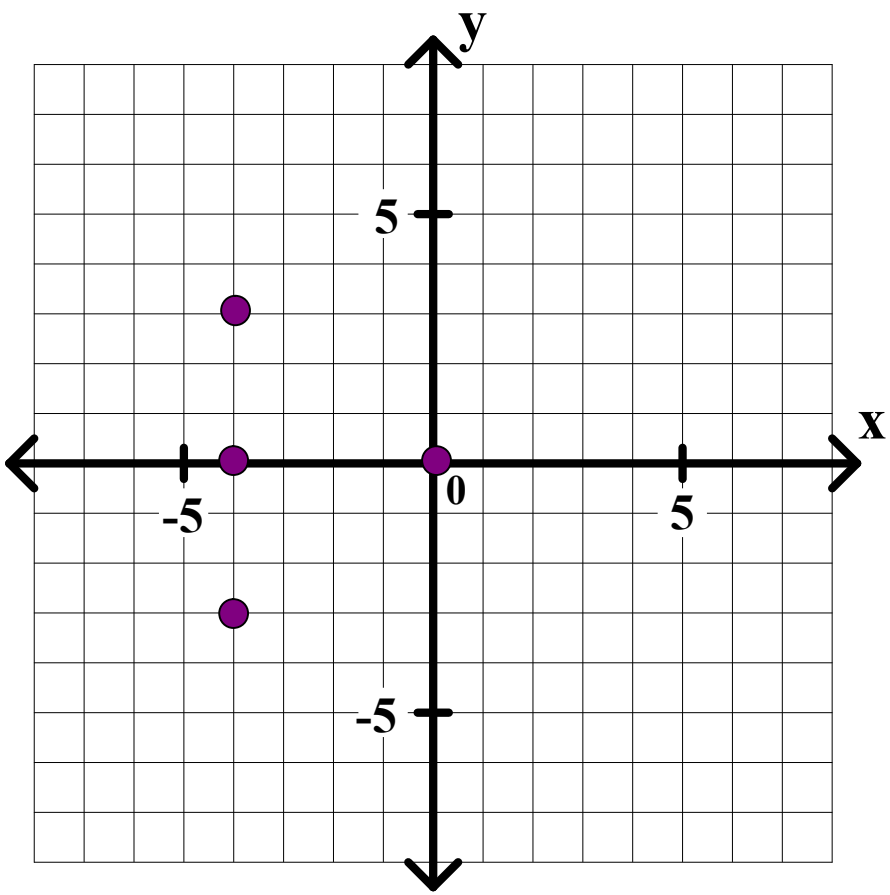

General Algebra II Unit 6 Class WS #1

Relation: A relation is a set of ordered pairs.

A relation is given using the listing method in each problem.

(a) Graph the relation.

2. B = {(-4 , 3), (-4 , 0), (-4 , -3), (0, 0), (4 , 3), (4 , 0), (4 , -3) }

a.

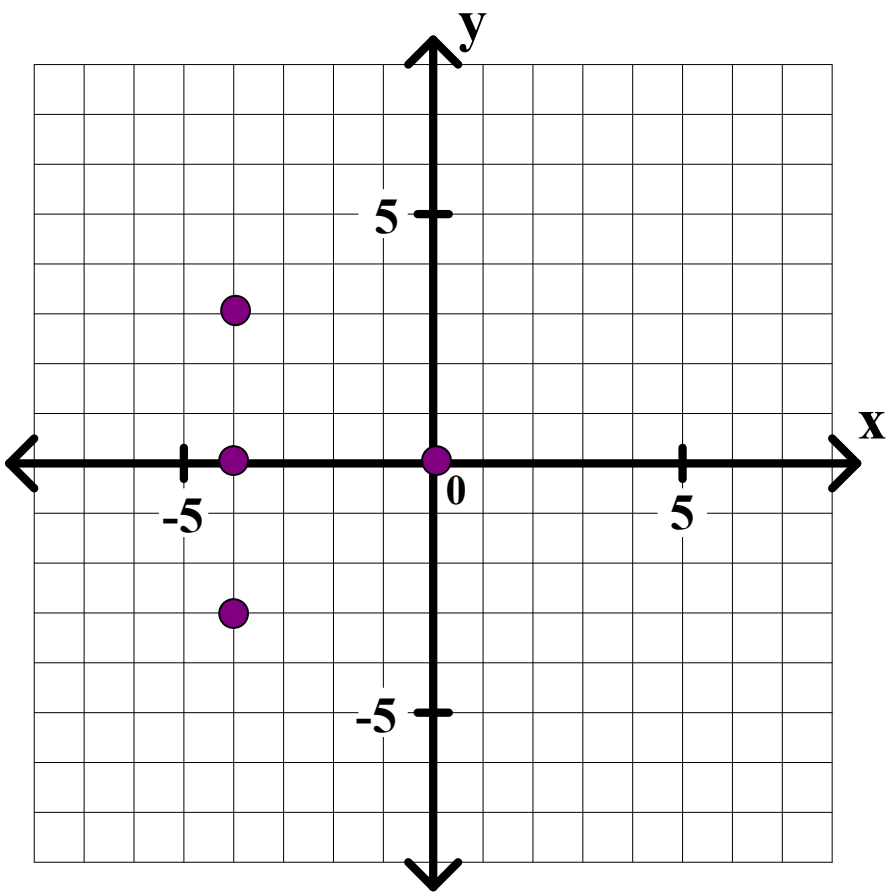

General Algebra II Unit 6 Class WS #1

Relation: A relation is a set of ordered pairs.

A relation is given using the listing method in each problem.

(a) Graph the relation.

2. B = {(-4 , 3), (-4 , 0), (-4 , -3), (0, 0), (4 , 3), (4 , 0), (4 , -3) }

a.

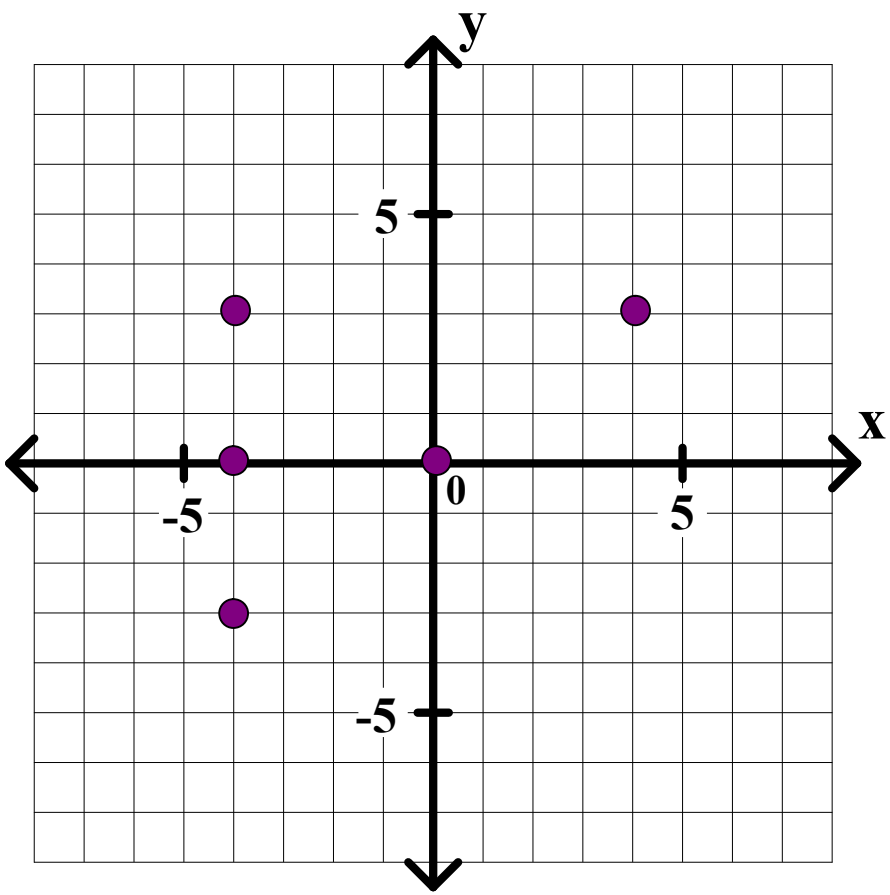

General Algebra II Unit 6 Class WS #1

Relation: A relation is a set of ordered pairs.

A relation is given using the listing method in each problem.

(a) Graph the relation.

2. B = {(-4 , 3), (-4 , 0), (-4 , -3), (0, 0), (4 , 3), (4 , 0), (4 , -3) }

a.

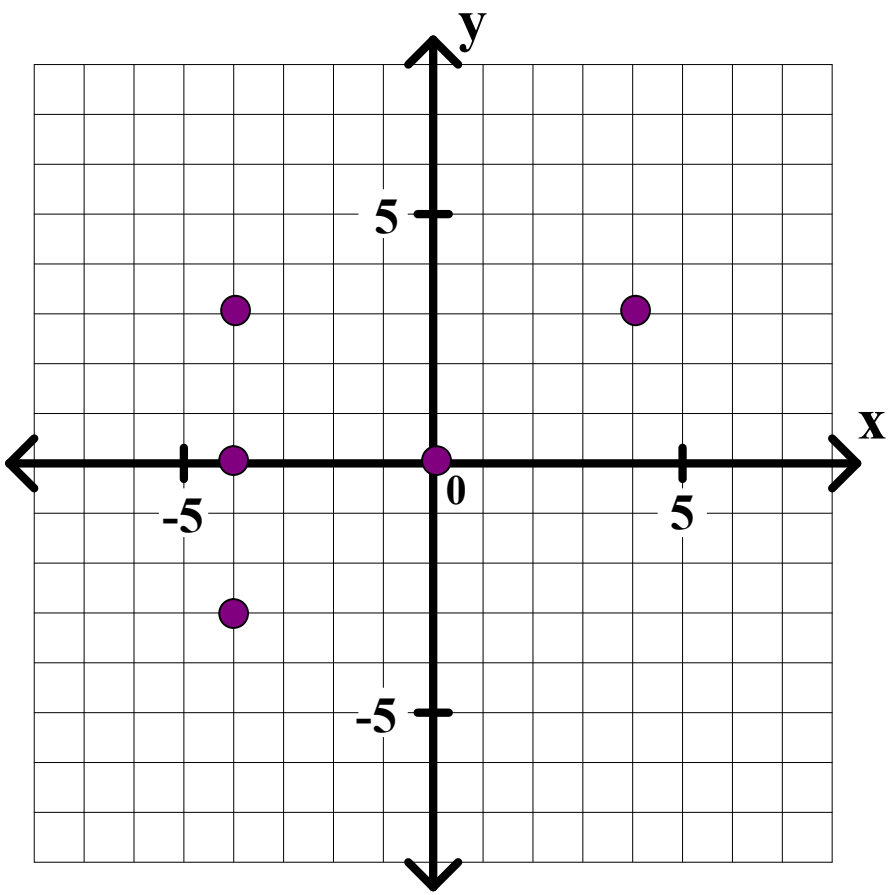

General Algebra II Unit 6 Class WS #1

Relation: A relation is a set of ordered pairs.

A relation is given using the listing method in each problem.

(a) Graph the relation.

2. B = {(-4 , 3), (-4 , 0), (-4 , -3), (0, 0), (4 , 3), (4 , 0), (4 , -3) }

a.

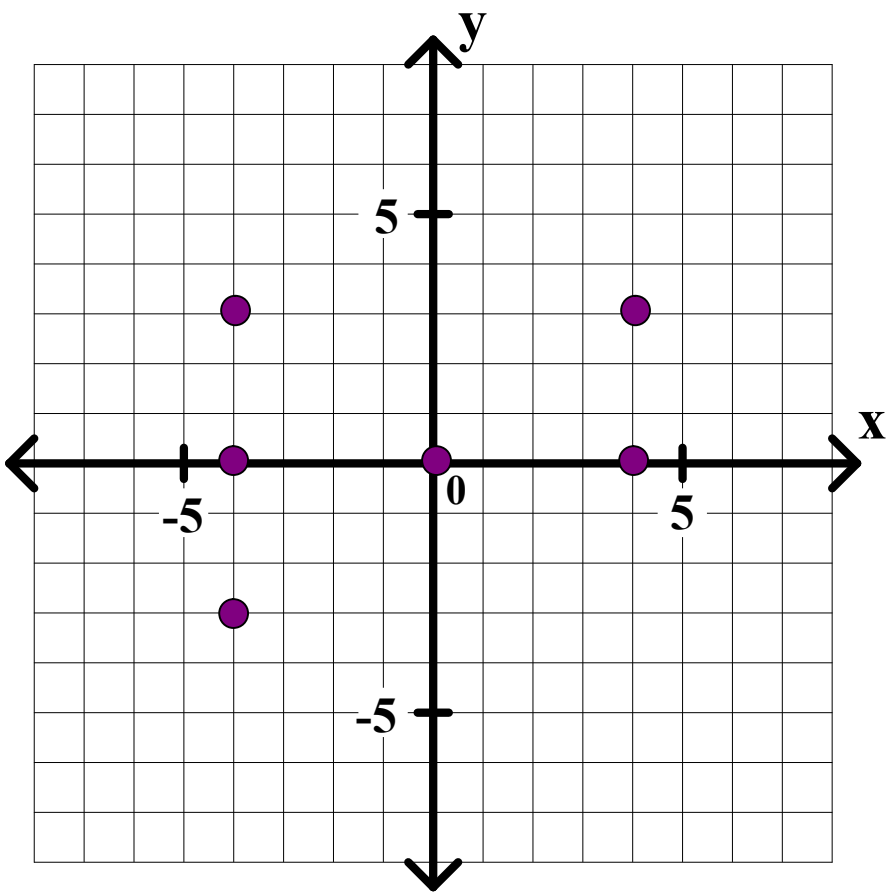

General Algebra II Unit 6 Class WS #1

Relation: A relation is a set of ordered pairs.

A relation is given using the listing method in each problem.

(a) Graph the relation.

2. B = {(-4 , 3), (-4 , 0), (-4 , -3), (0, 0), (4 , 3), (4 , 0), (4 , -3)}

a.

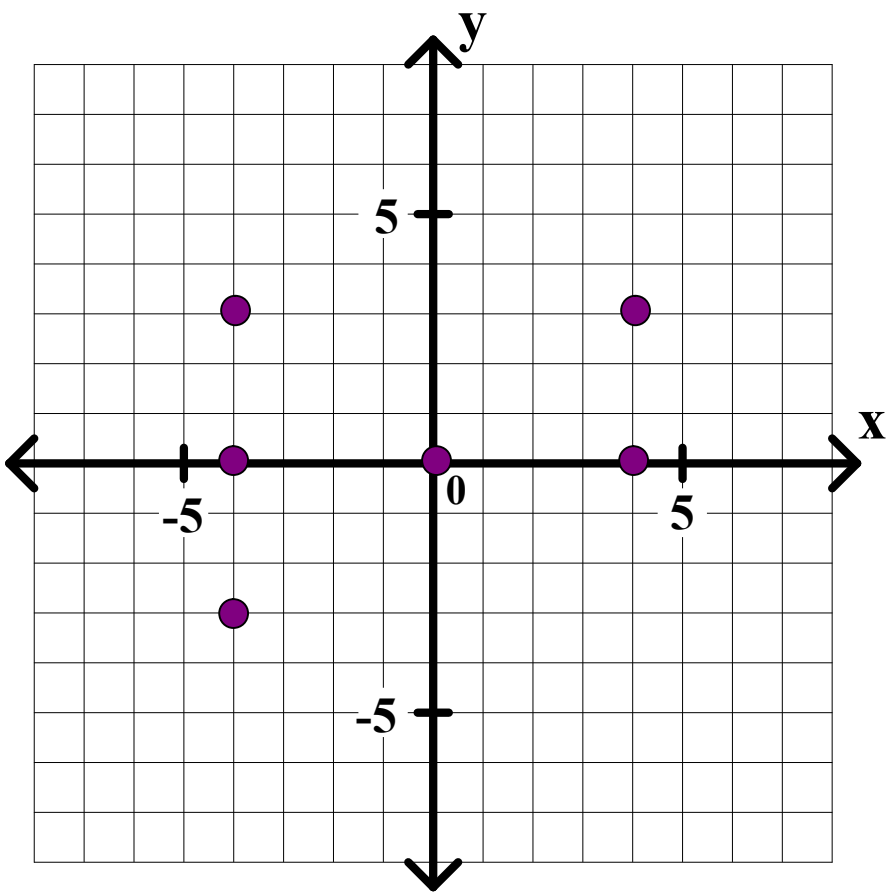

General Algebra II Unit 6 Class WS #1

Relation: A relation is a set of ordered pairs.

A relation is given using the listing method in each problem.

(a) Graph the relation.

2. B = {(-4 , 3), (-4 , 0), (-4 , -3), (0, 0), (4 , 3), (4 , 0), (4 , -3)}

a.

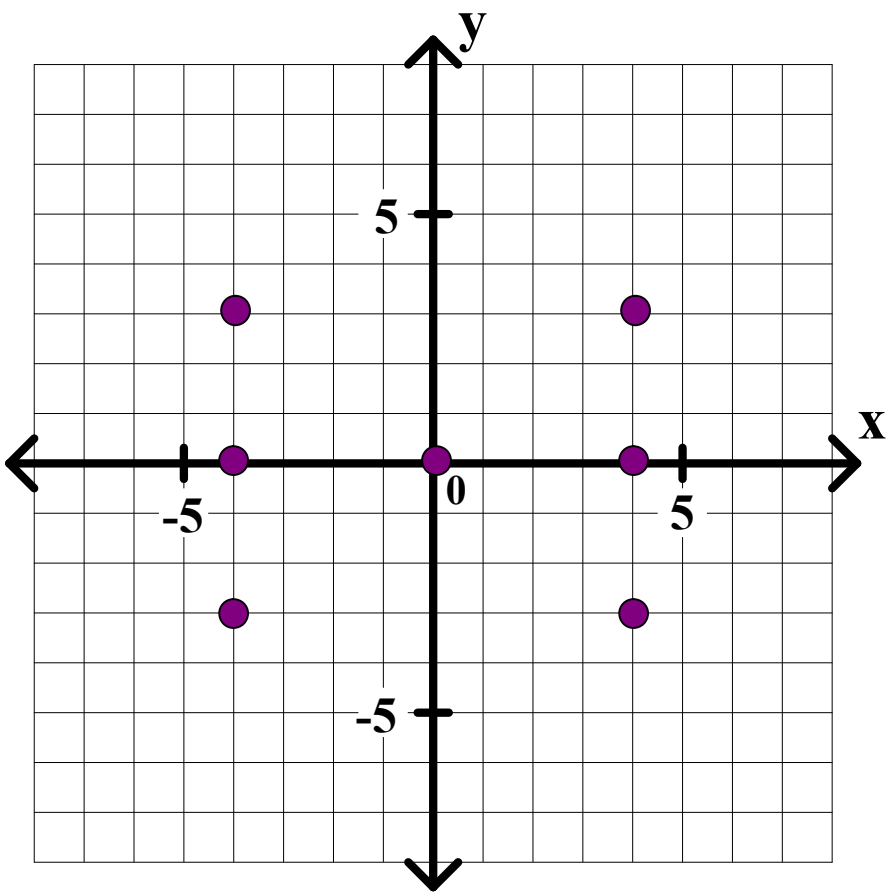

General Algebra II Unit 6 Class WS #1

Relation: A relation is a set of ordered pairs.

A relation is given using the listing method in each problem.

(a) Graph the relation.

2. B = {(-4 , 3), (-4 , 0), (-4 , -3), (0, 0), (4 , 3), (4 , 0), (4 , -3) }

a.

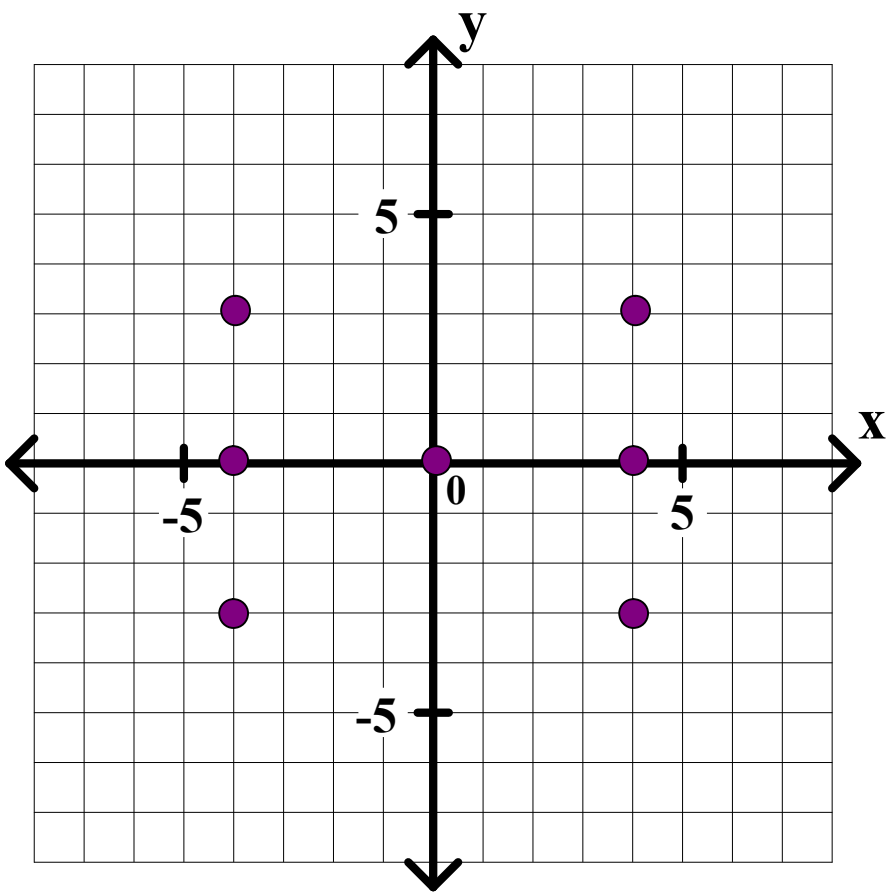

General Algebra II Unit 6 Class WS #1

Relation: A relation is a set of ordered pairs.

A relation is given using the listing method in each problem.

(b) Complete the mapping diagram for the relation.

2. B = {(-4 , 3), (-4 , 0), (-4 , -3), (0, 0), (4 , 3), (4 , 0), (4 , -3) }

General Algebra II Unit 6 Class WS #1

Relation: A relation is a set of ordered pairs.

A relation is given using the listing method in each problem.

(b) Complete the mapping diagram for the relation.

2. B = {(-4 , 3), (-4 , 0), (-4 , -3), (0, 0), (4 , 3), (4 , 0), (4 , -3) }

b.

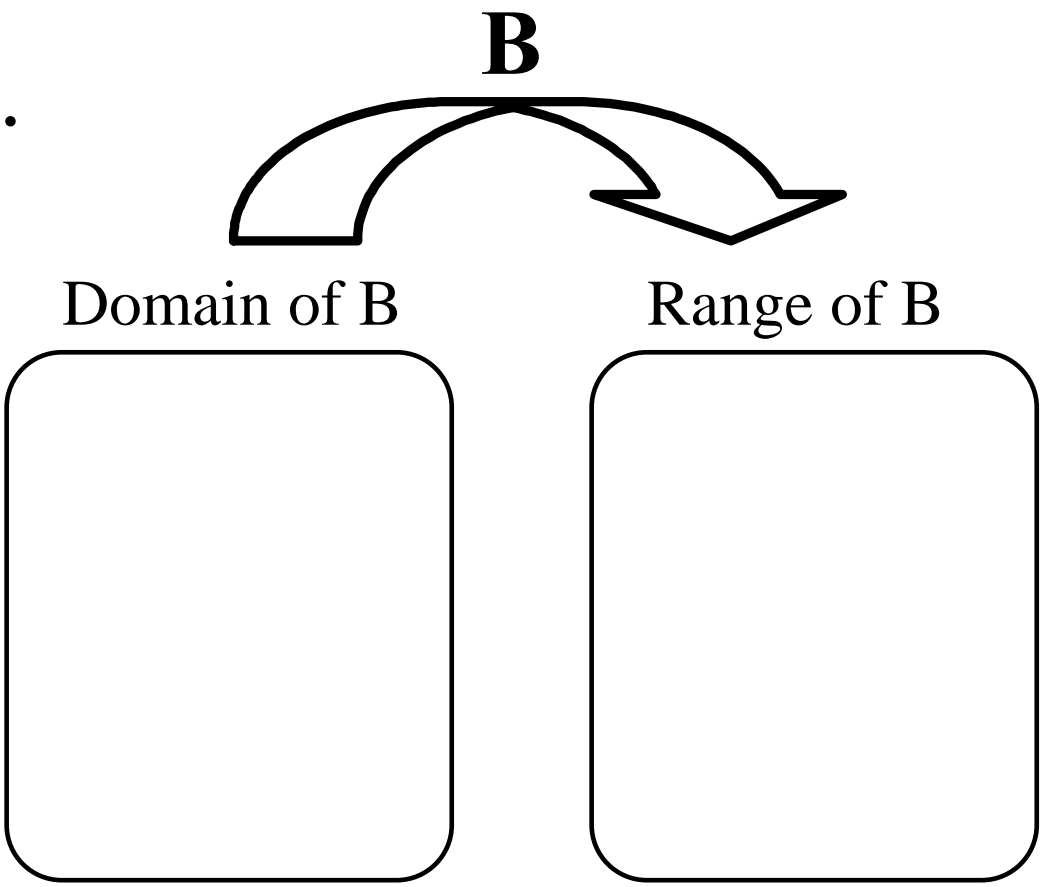

General Algebra II Unit 6 Class WS #1

Relation: A relation is a set of ordered pairs.

A relation is given using the listing method in each problem.

(b) Complete the mapping diagram for the relation.

2. B = {(-4 , 3), (-4 , 0), (-4 , -3), (0, 0), (4 , 3), (4 , 0), (4 , -3) }

b.

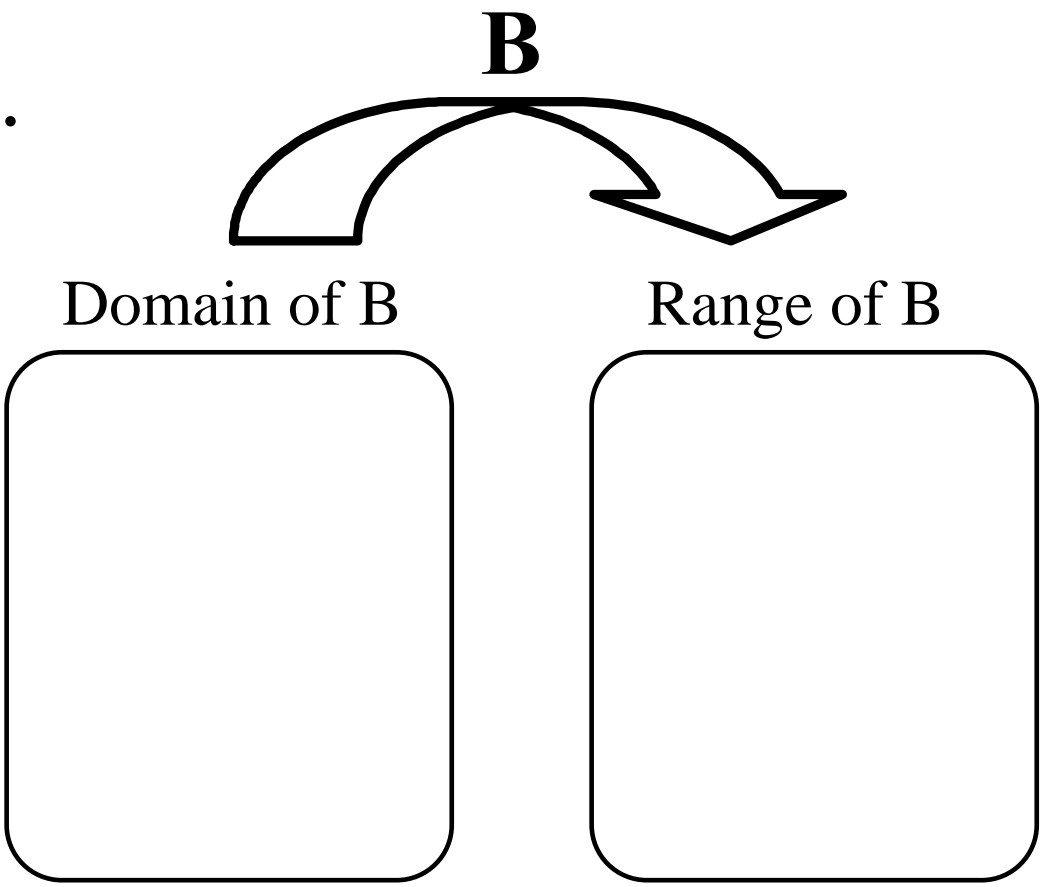

General Algebra II Unit 6 Class WS #1

Relation: A relation is a set of ordered pairs.

A relation is given using the listing method in each problem.

(b) Complete the mapping diagram for the relation.

2. B = {(-4 , 3), (-4 , 0), (-4 , -3), (0, 0), (4 , 3), (4 , 0), (4 , -3) }

b.

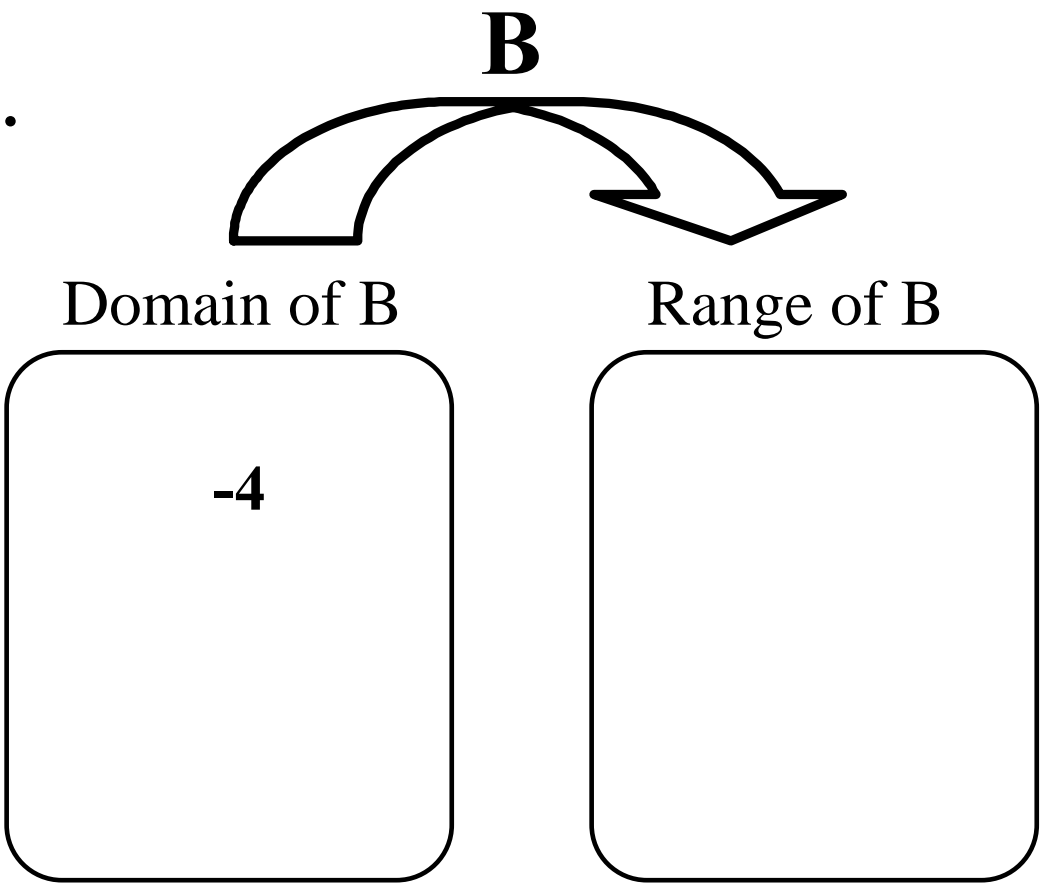

General Algebra II Unit 6 Class WS #1

Relation: A relation is a set of ordered pairs.

A relation is given using the listing method in each problem.

(b) Complete the mapping diagram for the relation.

2. B = {(-4 , 3), (-4 , 0), (-4 , -3), (0, 0), (4 , 3), (4 , 0), (4 , -3) }

b.

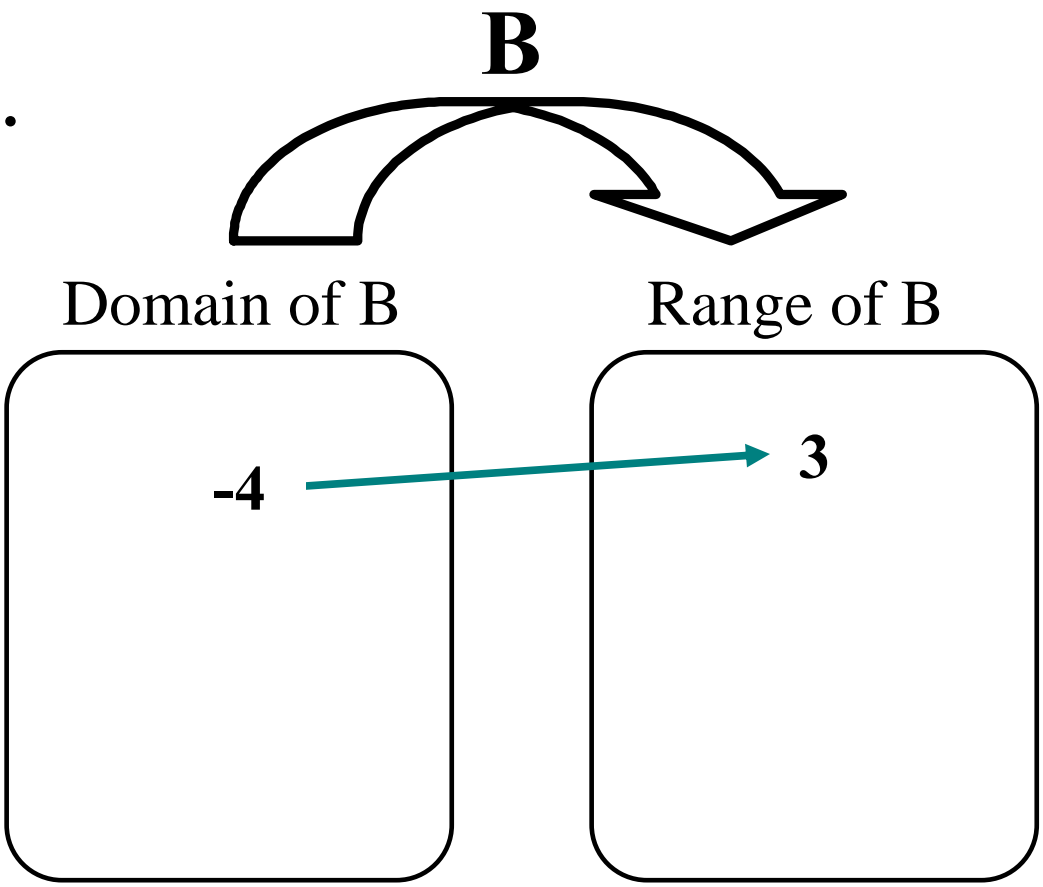

General Algebra II Unit 6 Class WS #1

Relation: A relation is a set of ordered pairs.

A relation is given using the listing method in each problem.

(b) Complete the mapping diagram for the relation.

2. B = {(-4 , 3), (-4 , 0), (-4 , -3), (0, 0), (4 , 3), (4 , 0), (4 , -3) }

b.

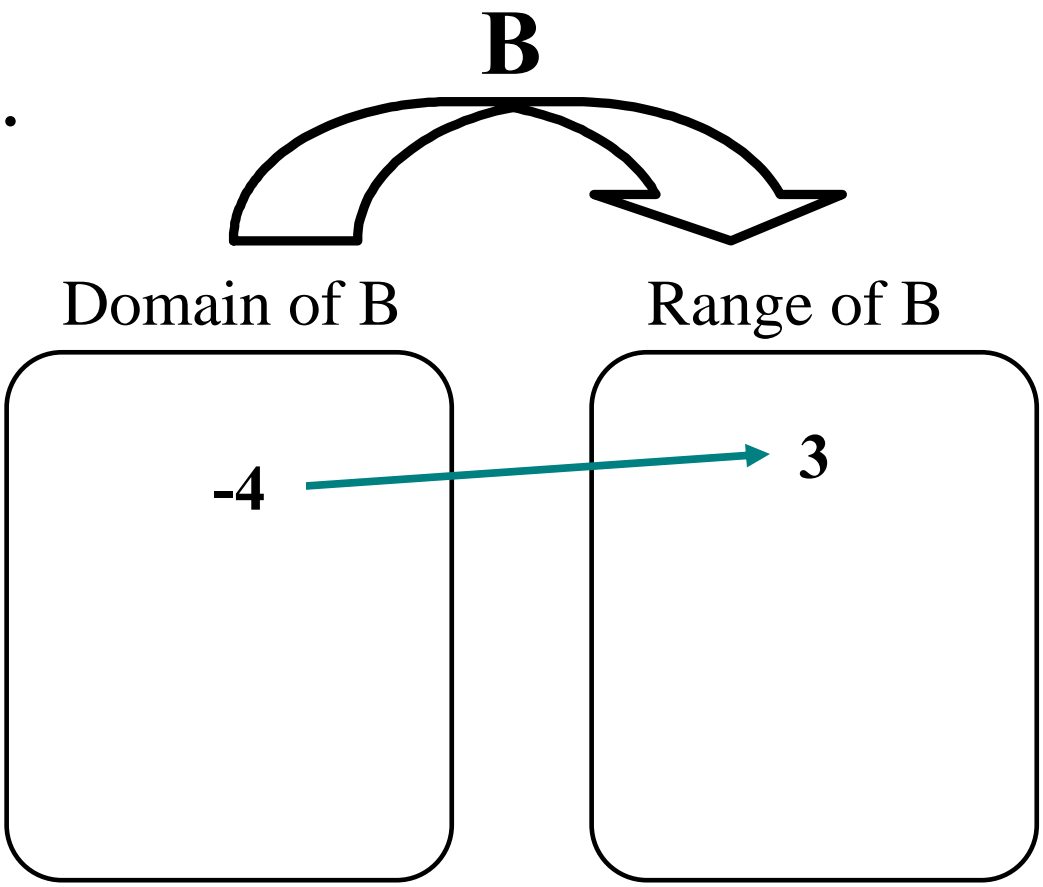

General Algebra II Unit 6 Class WS #1

Relation: A relation is a set of ordered pairs.

A relation is given using the listing method in each problem.

(b) Complete the mapping diagram for the relation.

2. B = {(-4 , 3), (-4 , 0), (-4 , -3), (0, 0), (4 , 3), (4 , 0), (4 , -3) }

b.

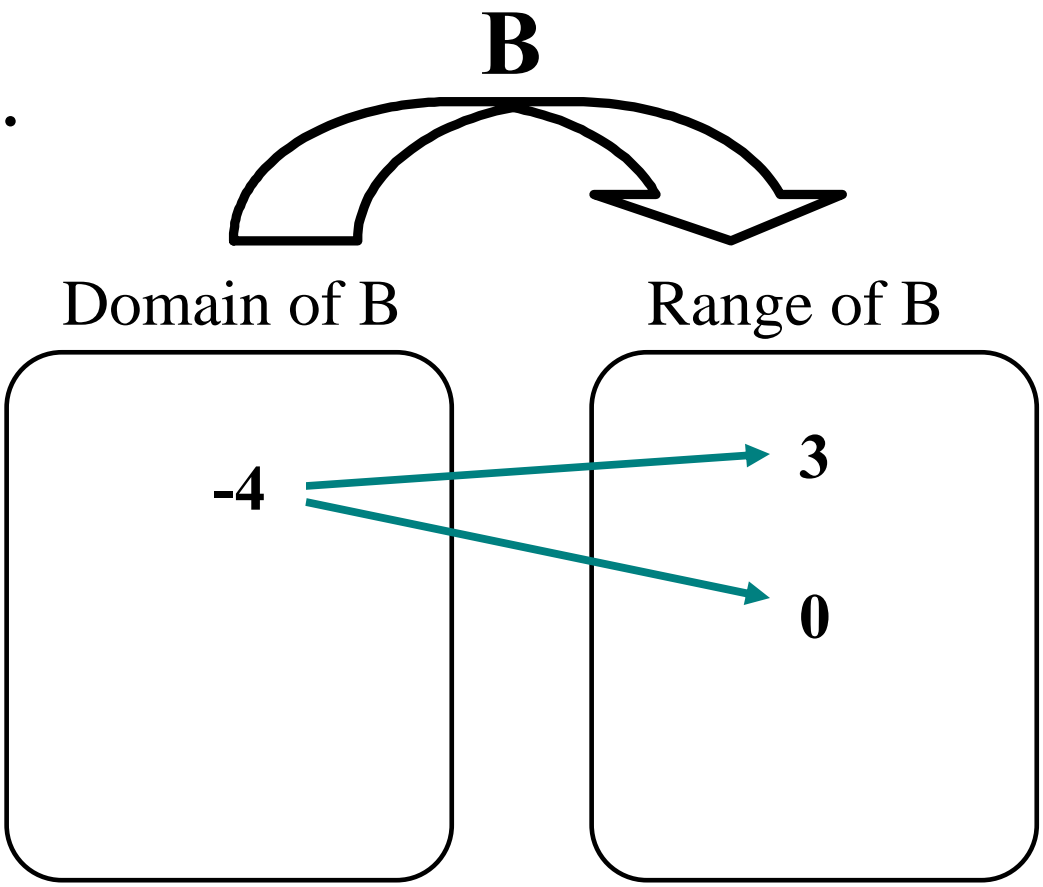

General Algebra II Unit 6 Class WS #1

Relation: A relation is a set of ordered pairs.

A relation is given using the listing method in each problem.

(b) Complete the mapping diagram for the relation.

2. B = {(-4 , 3), (-4 , 0), (-4 , -3), (0, 0), (4 , 3), (4 , 0), (4 , -3) }

b.

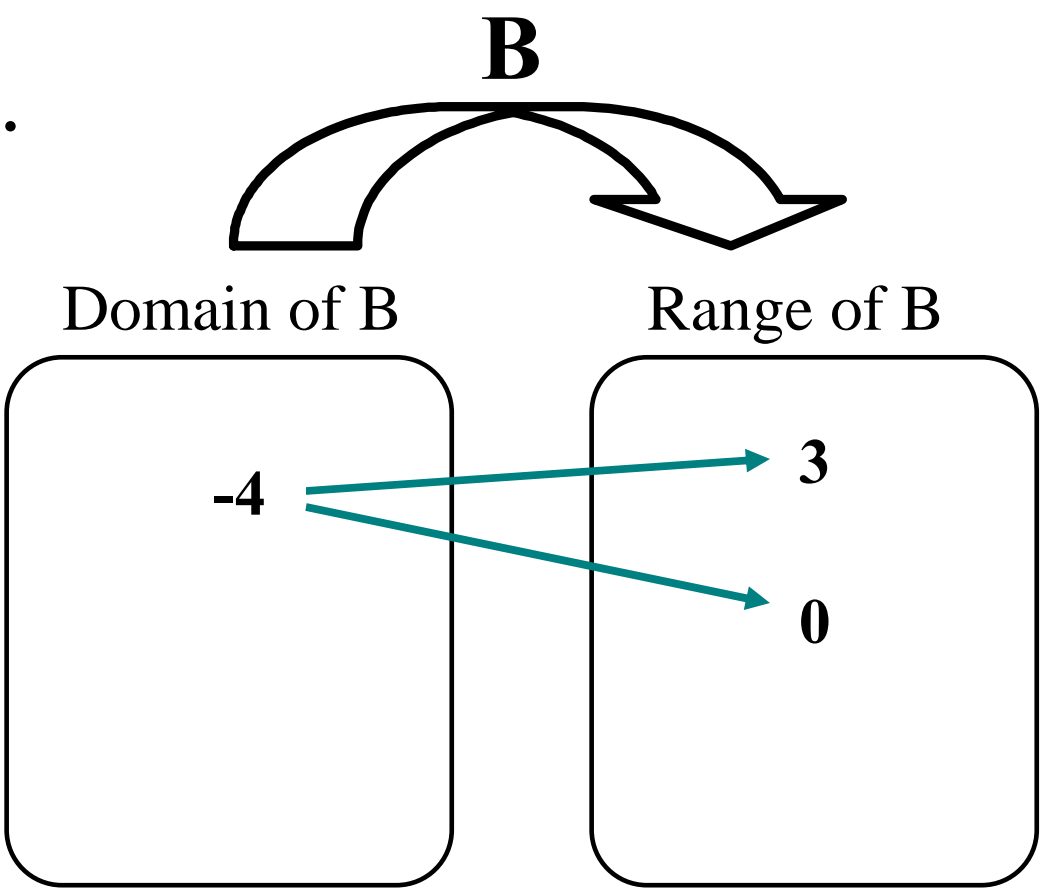

General Algebra II Unit 6 Class WS #1

Relation: A relation is a set of ordered pairs.

A relation is given using the listing method in each problem.

(b) Complete the mapping diagram for the relation.

2. B = {(-4 , 3), (-4 , 0), (-4 , -3), (0, 0), (4 , 3), (4 , 0), (4 , -3) }

b.

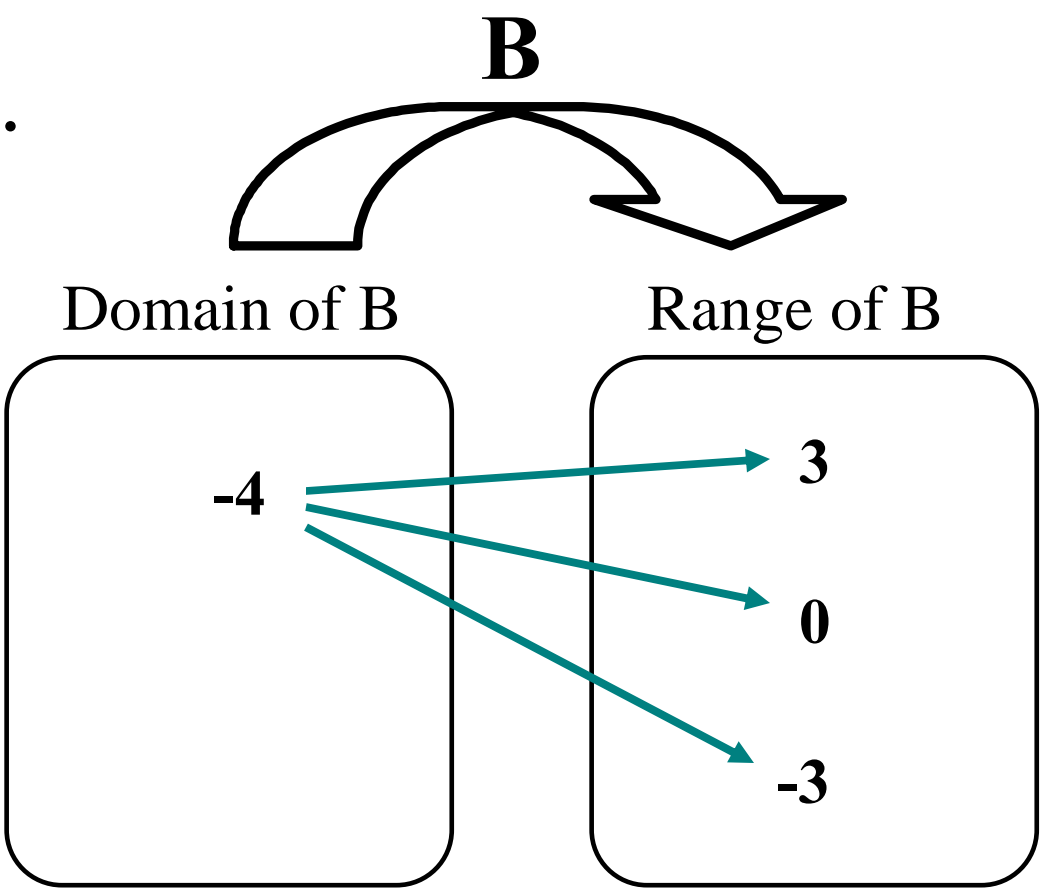

General Algebra II Unit 6 Class WS #1

Relation: A relation is a set of ordered pairs.

A relation is given using the listing method in each problem.

(b) Complete the mapping diagram for the relation.

2. B = {(-4 , 3), (-4 , 0), (-4 , -3), (0, 0), (4 , 3), (4 , 0), (4 , -3) }

b.

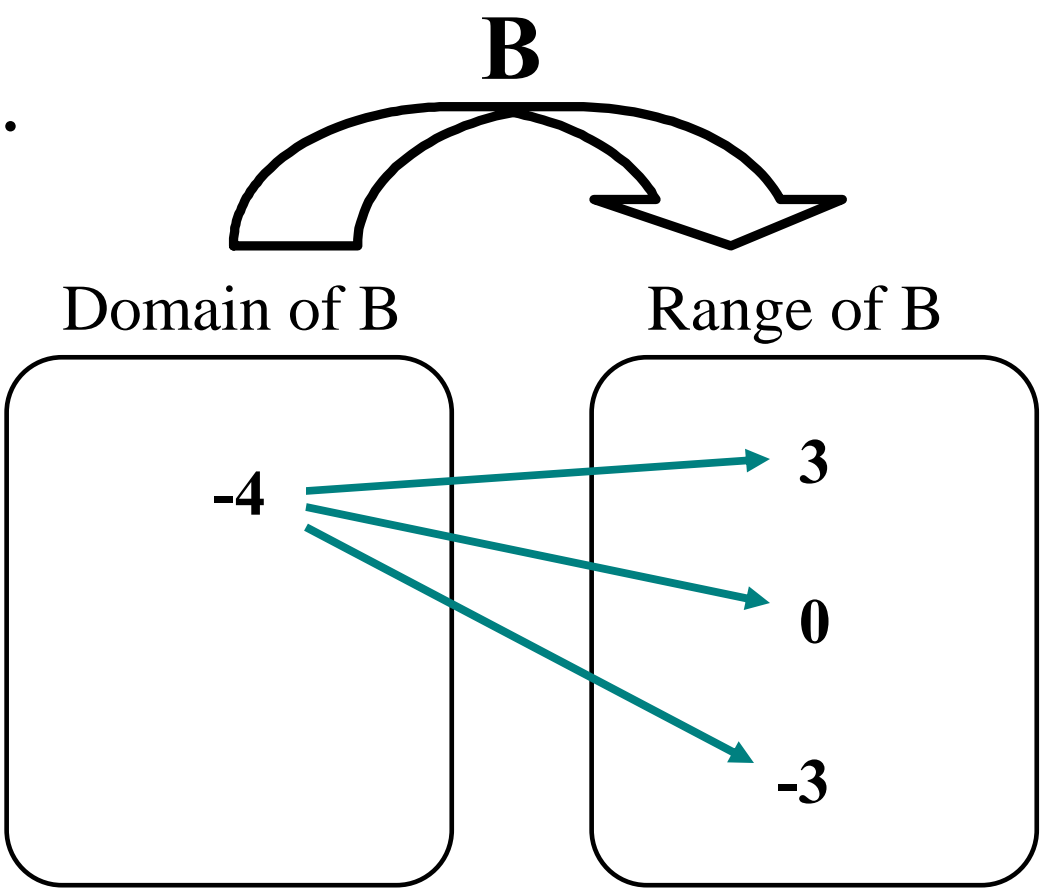

General Algebra II Unit 6 Class WS #1

Relation: A relation is a set of ordered pairs.

A relation is given using the listing method in each problem.

(b) Complete the mapping diagram for the relation.

2. B = {(-4 , 3), (-4 , 0), (-4 , -3), (0, 0), (4 , 3), (4 , 0), (4 , -3) }

b.

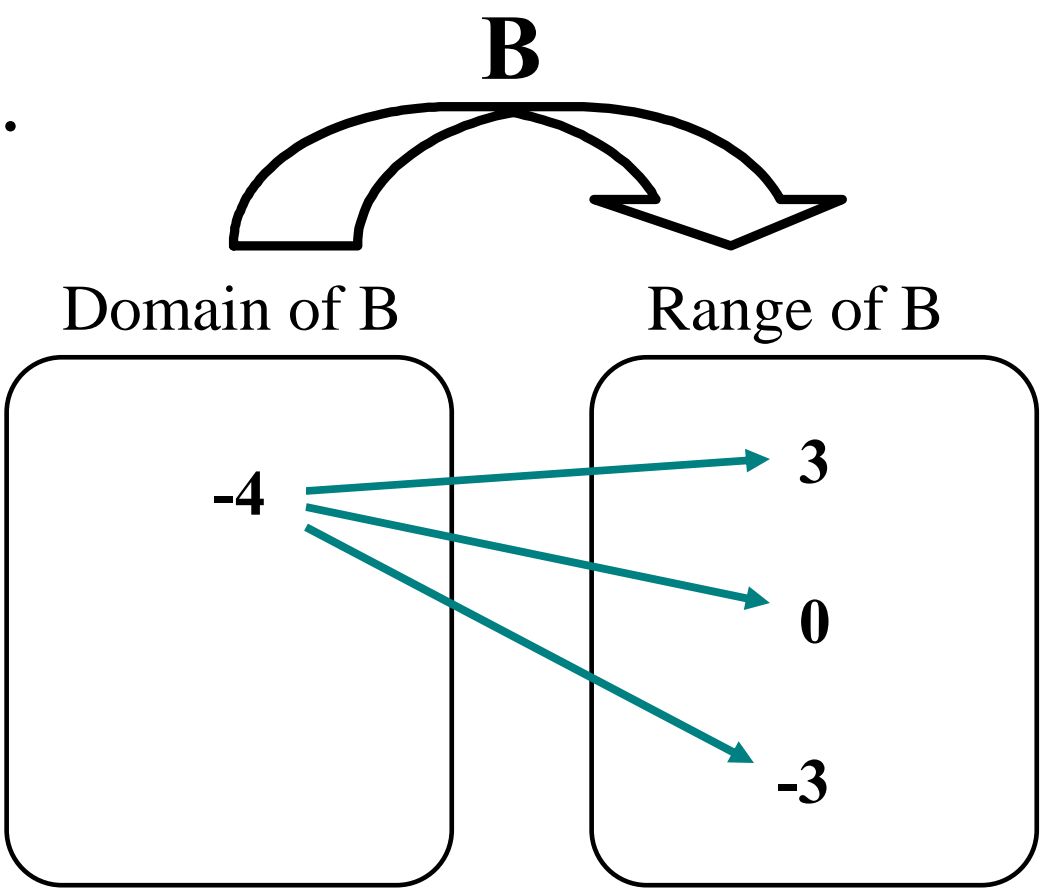

General Algebra II Unit 6 Class WS #1

Relation: A relation is a set of ordered pairs.

A relation is given using the listing method in each problem.

(b) Complete the mapping diagram for the relation.

2. B = {(-4 , 3), (-4 , 0), (-4 , -3), (0, 0), (4 , 3), (4 , 0), (4 , -3) }

b.

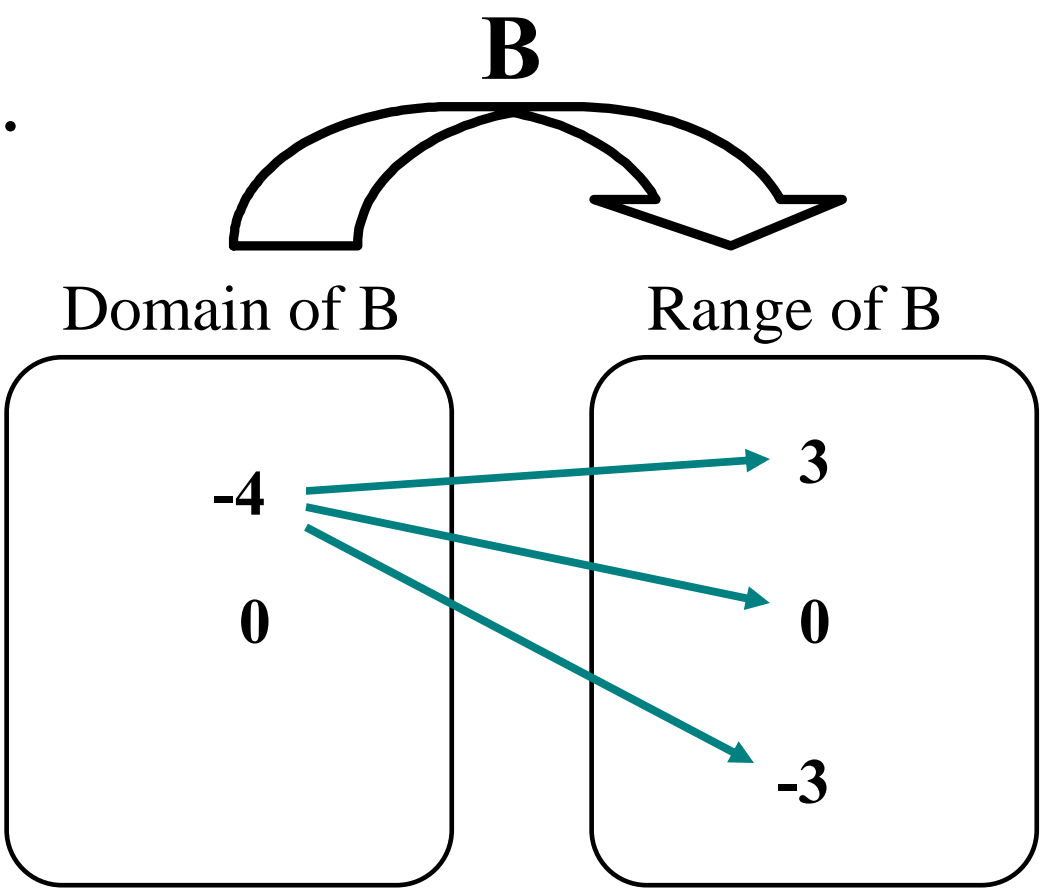

General Algebra II Unit 6 Class WS #1

Relation: A relation is a set of ordered pairs.

A relation is given using the listing method in each problem.

(b) Complete the mapping diagram for the relation.

2. B = {(-4 , 3), (-4 , 0), (-4 , -3), (0, 0), (4 , 3), (4 , 0), (4 , -3) }

b.

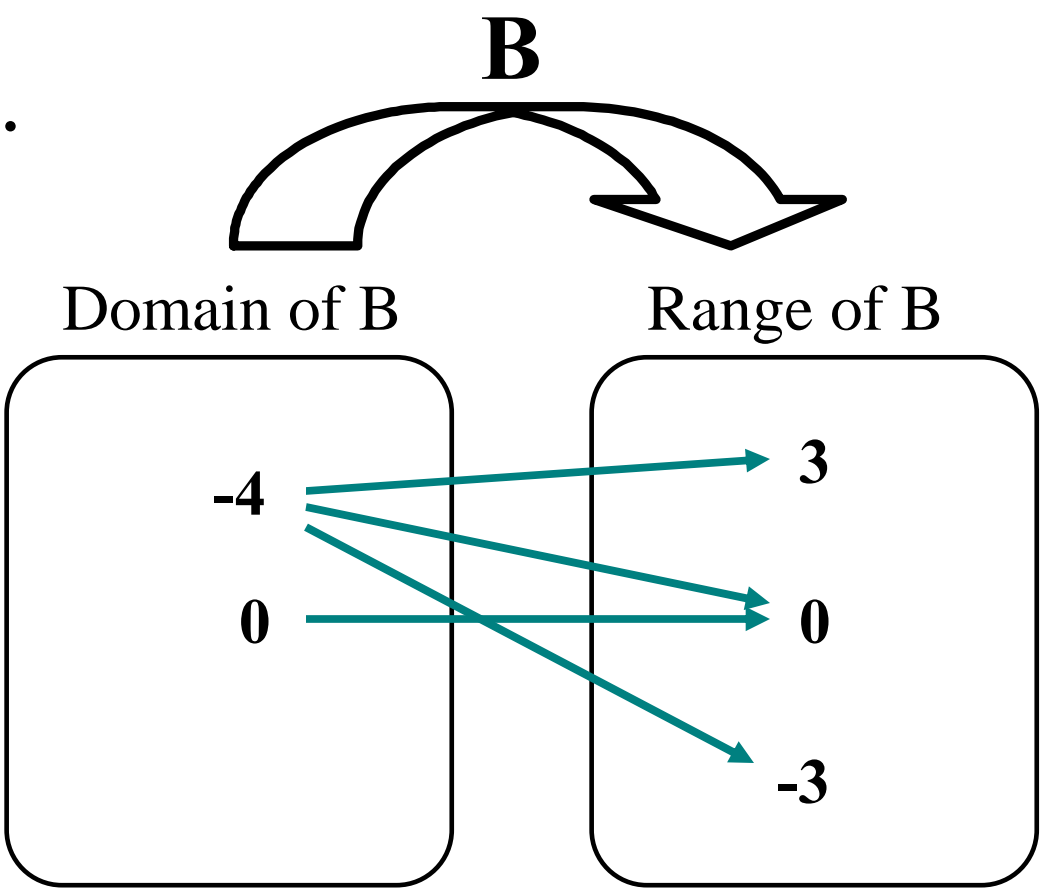

General Algebra II Unit 6 Class WS #1

Relation: A relation is a set of ordered pairs.

A relation is given using the listing method in each problem.

(b) Complete the mapping diagram for the relation.

2. B = {(-4 , 3), (-4 , 0), (-4 , -3), (0, 0), (4 , 3), (4 , 0), (4 , -3) }

b.

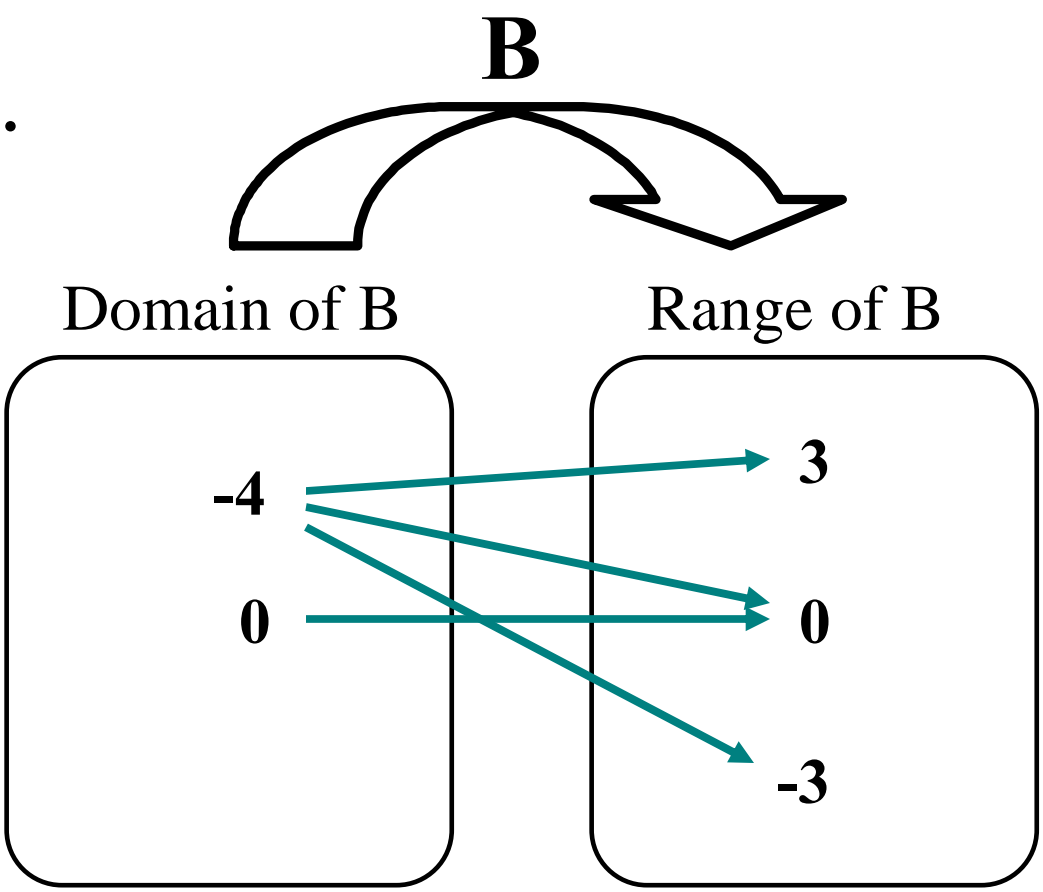

General Algebra II Unit 6 Class WS #1

Relation: A relation is a set of ordered pairs.

A relation is given using the listing method in each problem.

(b) Complete the mapping diagram for the relation.

2. B = {(-4 , 3), (-4 , 0), (-4 , -3), (0, 0), (4 , 3), (4 , 0), (4 , -3) }

b.

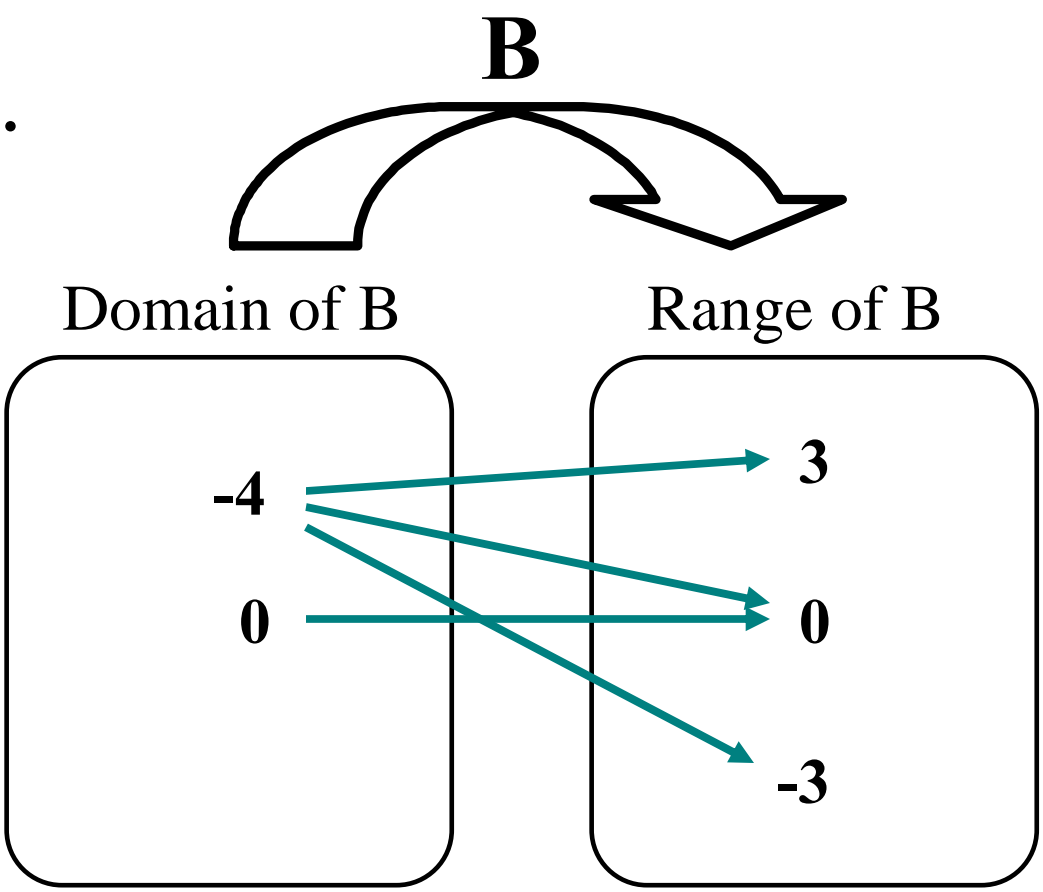

General Algebra II Unit 6 Class WS #1

Relation: A relation is a set of ordered pairs.

A relation is given using the listing method in each problem.

(b) Complete the mapping diagram for the relation.

2. B = {(-4 , 3), (-4 , 0), (-4 , -3), (0, 0), (4 , 3), (4 , 0), (4 , -3) }

b.

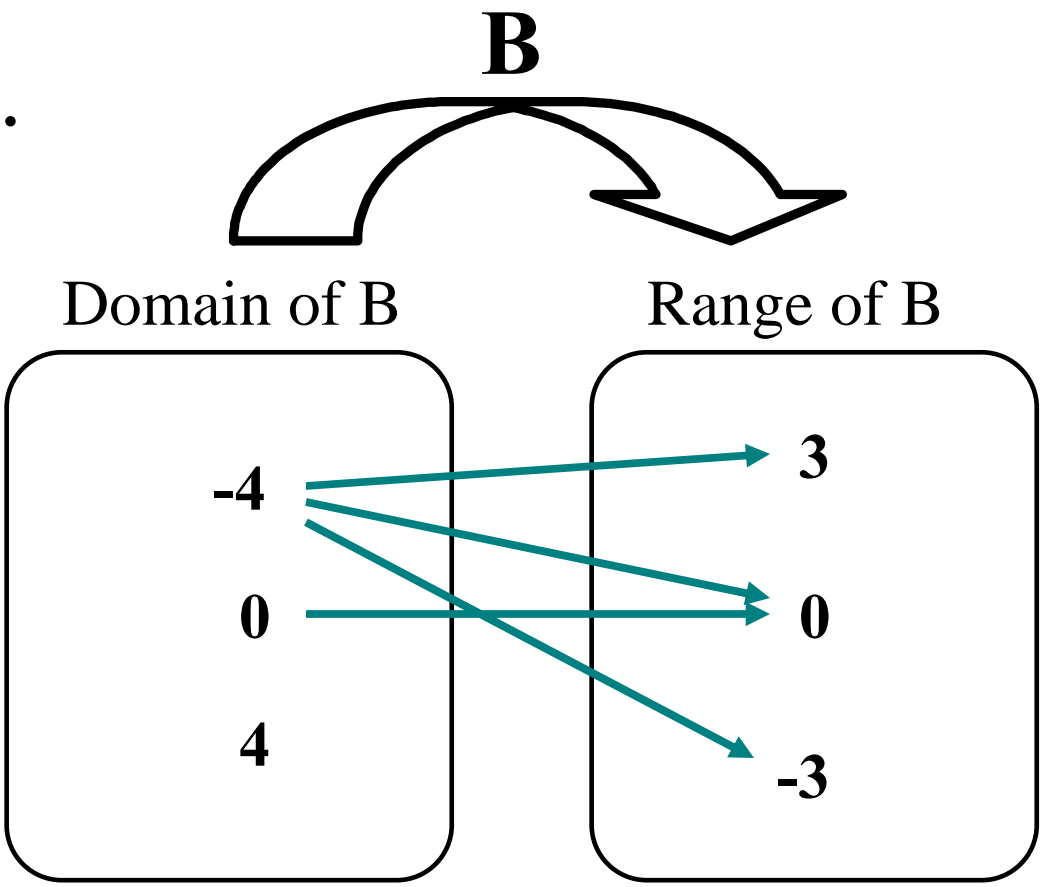

General Algebra II Unit 6 Class WS #1

Relation: A relation is a set of ordered pairs.

A relation is given using the listing method in each problem.

(b) Complete the mapping diagram for the relation.

2. B = {(-4 , 3), (-4 , 0), (-4 , -3), (0, 0), (4 , 3), (4 , 0), (4 , -3) }

b.

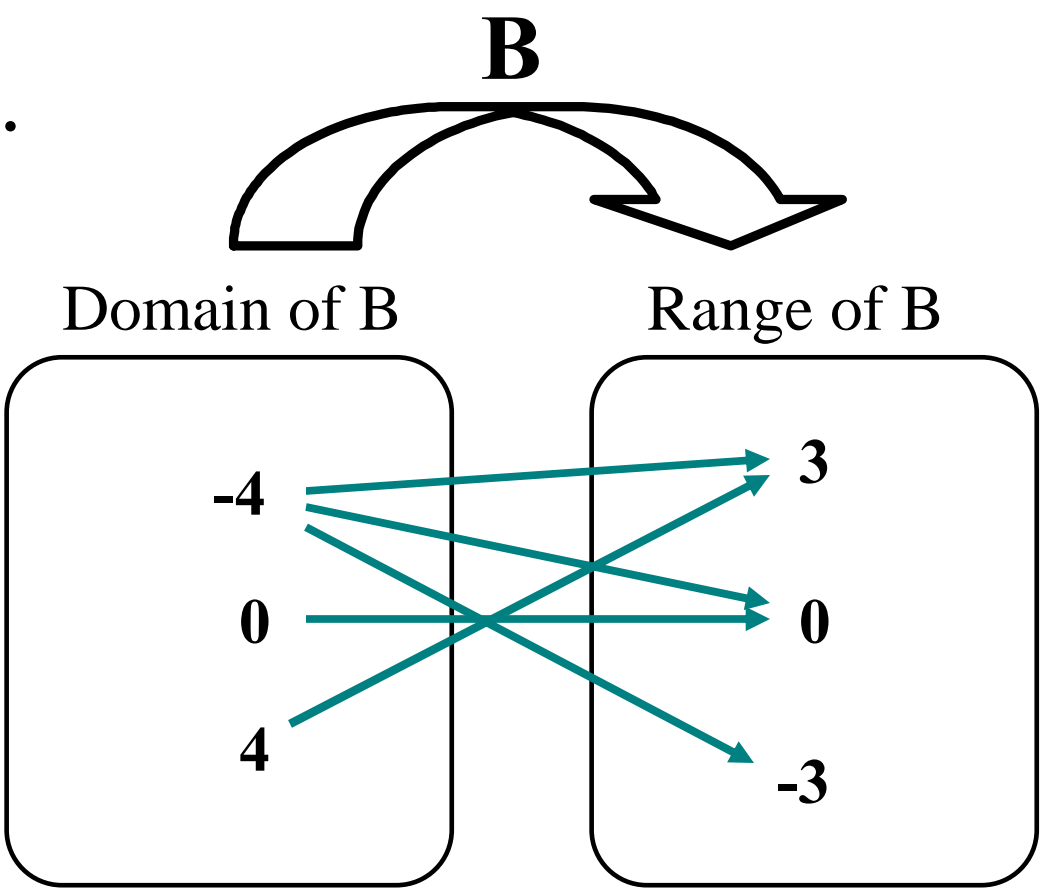

General Algebra II Unit 6 Class WS #1

Relation: A relation is a set of ordered pairs.

A relation is given using the listing method in each problem.

(b) Complete the mapping diagram for the relation.

2. B = {(-4 , 3), (-4 , 0), (-4 , -3), (0, 0), (4 , 3), (4 , 0), (4 , -3) }

b.

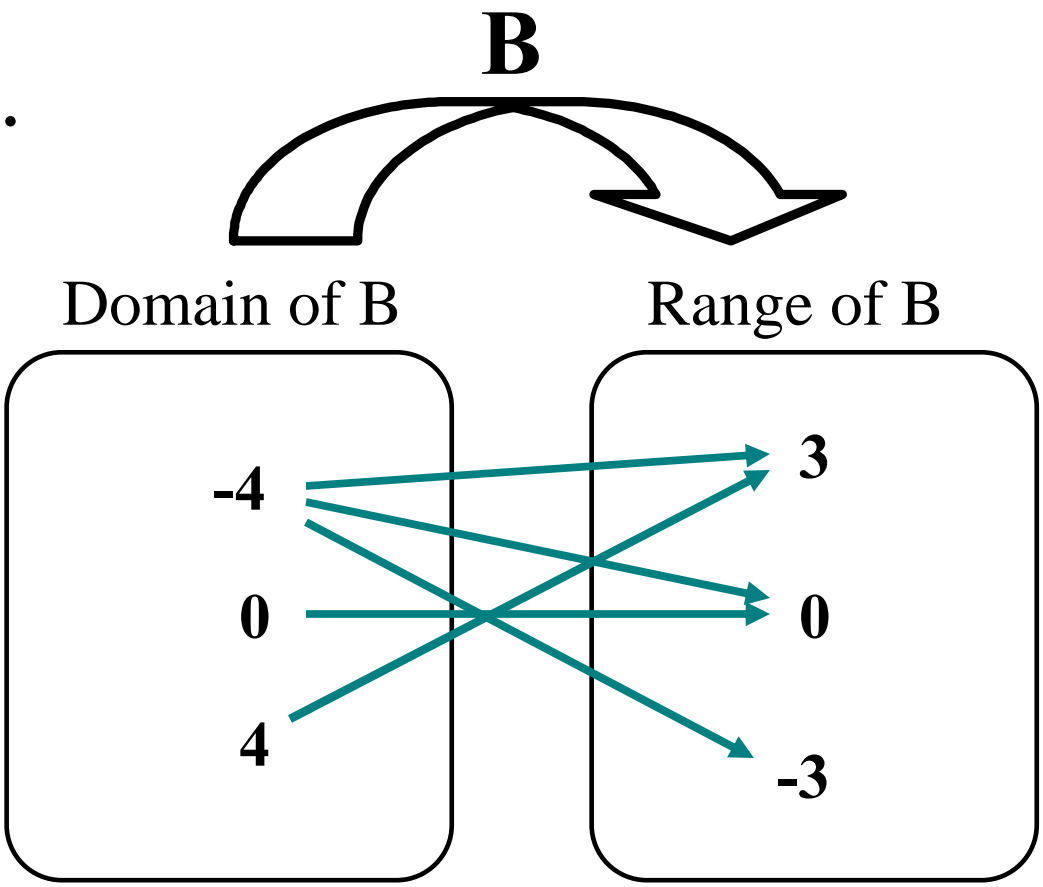

General Algebra II Unit 6 Class WS #1

Relation: A relation is a set of ordered pairs.

A relation is given using the listing method in each problem.

(b) Complete the mapping diagram for the relation.

2. B = {(-4 , 3), (-4 , 0), (-4 , -3), (0, 0), (4 , 3), (4 , 0), (4 , -3) }

b.

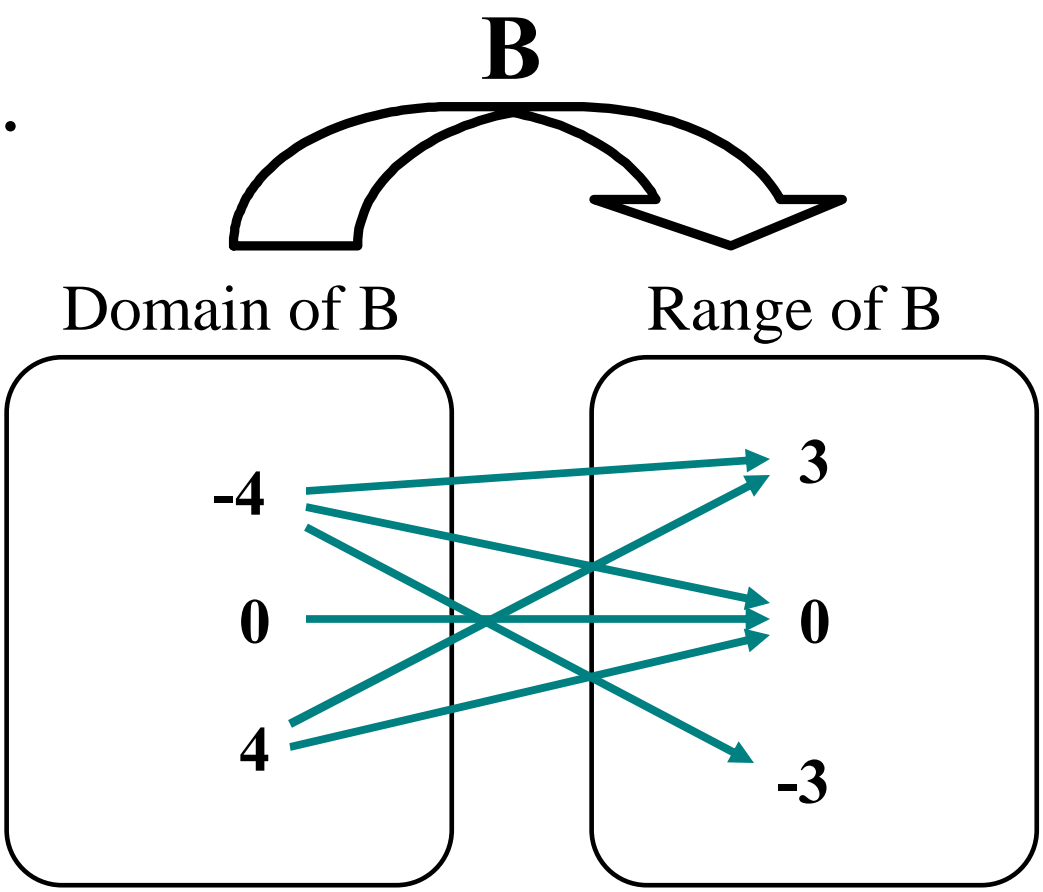

General Algebra II Unit 6 Class WS #1

Relation: A relation is a set of ordered pairs.

A relation is given using the listing method in each problem.

(b) Complete the mapping diagram for the relation.

2. B = {(-4 , 3), (-4 , 0), (-4 , -3), (0, 0), (4 , 3), (4 , 0), (4 , -3)}

b.

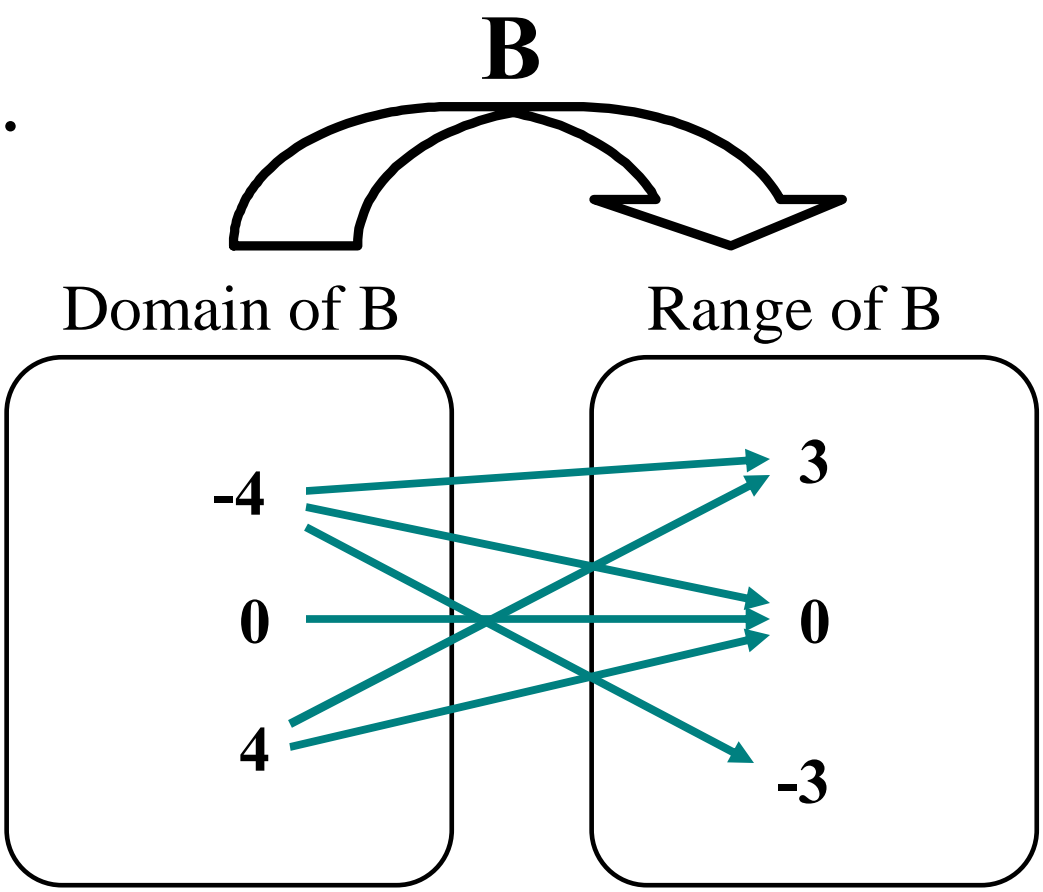

General Algebra II Unit 6 Class WS #1

Relation: A relation is a set of ordered pairs.

A relation is given using the listing method in each problem.

(b) Complete the mapping diagram for the relation.

2. B = {(-4 , 3), (-4 , 0), (-4 , -3), (0, 0), (4 , 3), (4 , 0), (4 , -3)}

b.

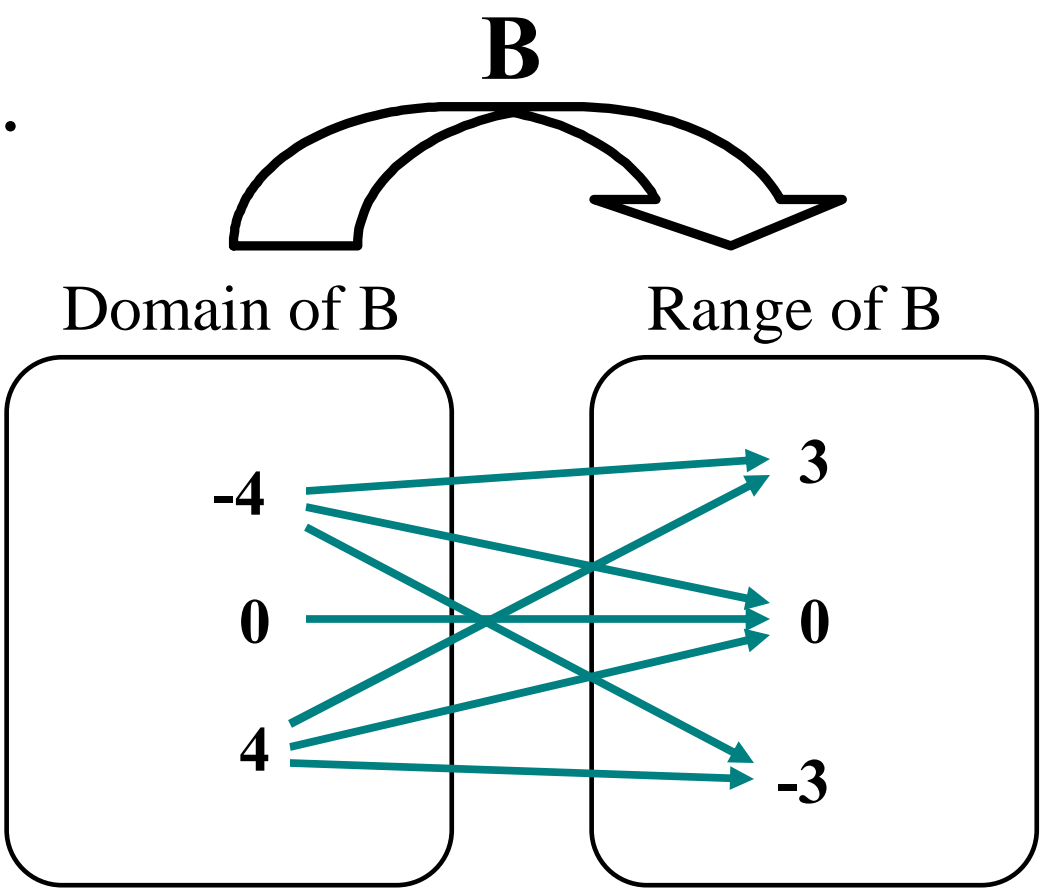

General Algebra II Unit 6 Class WS #1

Relation: A relation is a set of ordered pairs.

A relation is given using the listing method in each problem.

(b) Complete the mapping diagram for the relation.

2. B = {(-4 , 3), (-4 , 0), (-4 , -3), (0, 0), (4 , 3), (4 , 0), (4 , -3) }

b.

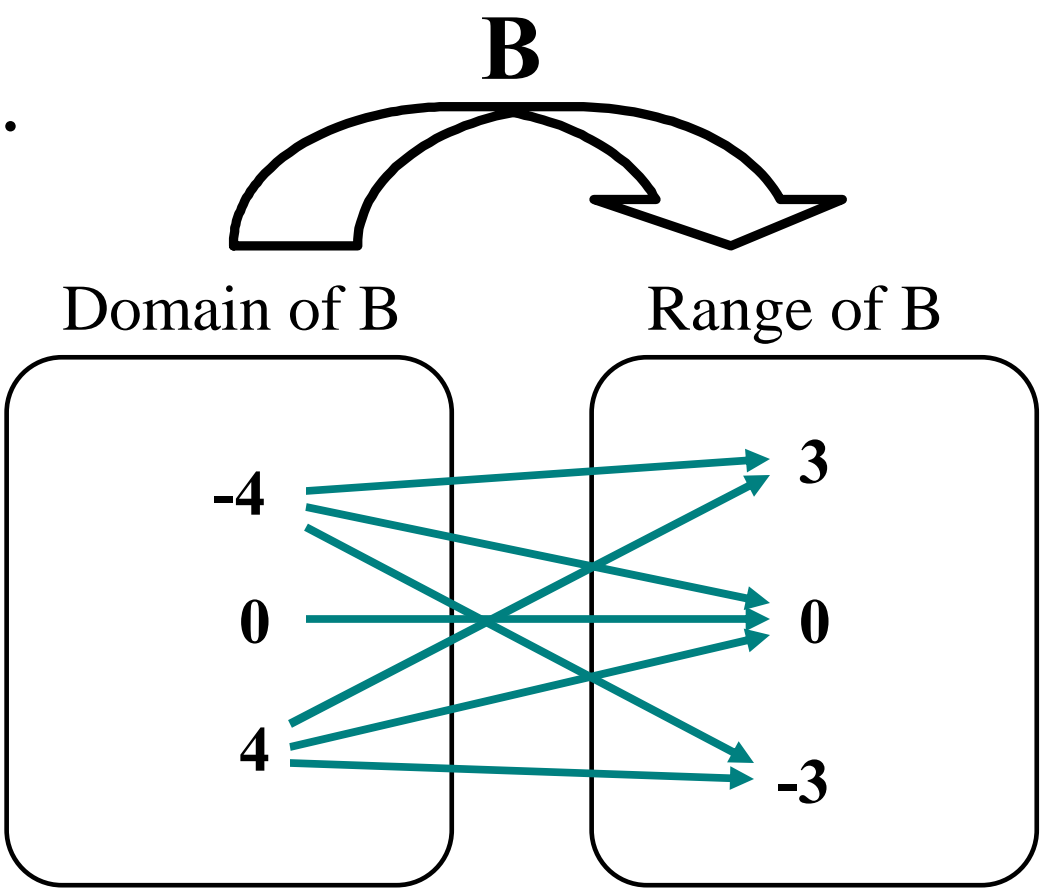

General Algebra II Unit 6 Class WS #1

Relation: A relation is a set of ordered pairs.

A relation is given using a graph in each problem.

(a) Describe the relation using the listing method.

(b) Complete the mapping diagram for the relation.

General Algebra II Unit 6 Class WS #1

Relation: A relation is a set of ordered pairs.

A relation is given using a graph in each problem.

(a) Describe the relation using the listing method.

General Algebra II Unit 6 Class WS #1

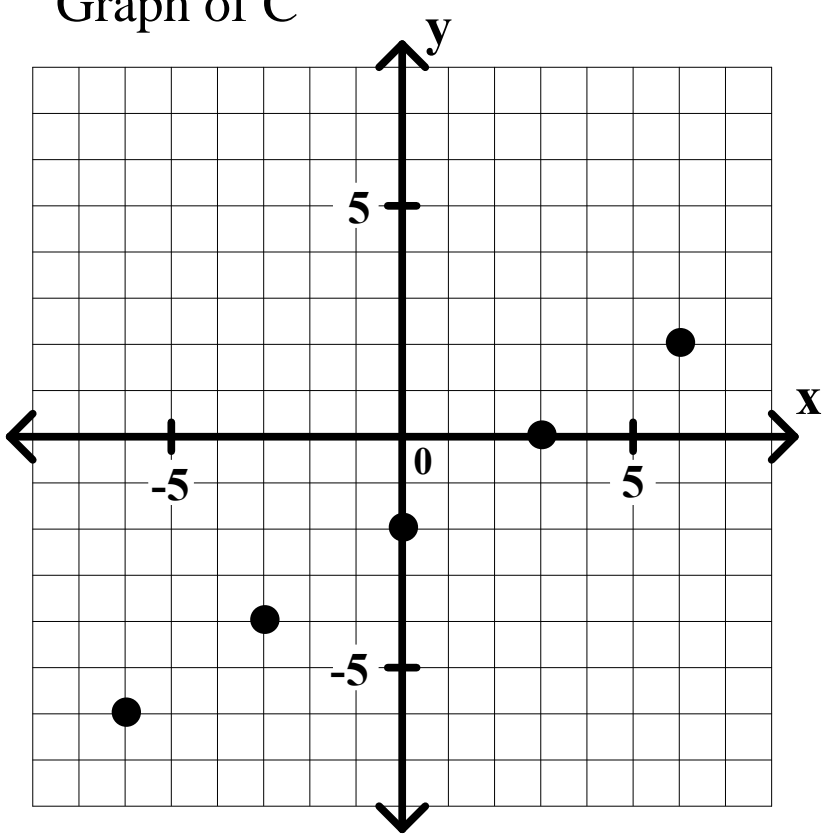

Graph of C

Relation: A relation is a set of ordered pairs.

A relation is given using a graph in each problem.

(a) Describe the relation using the listing method.

General Algebra II Unit 6 Class WS #1

Relation: A relation is a set of ordered pairs.

A relation is given using a graph in each problem.

(a) Describe the relation using the listing method.

3. C = _____

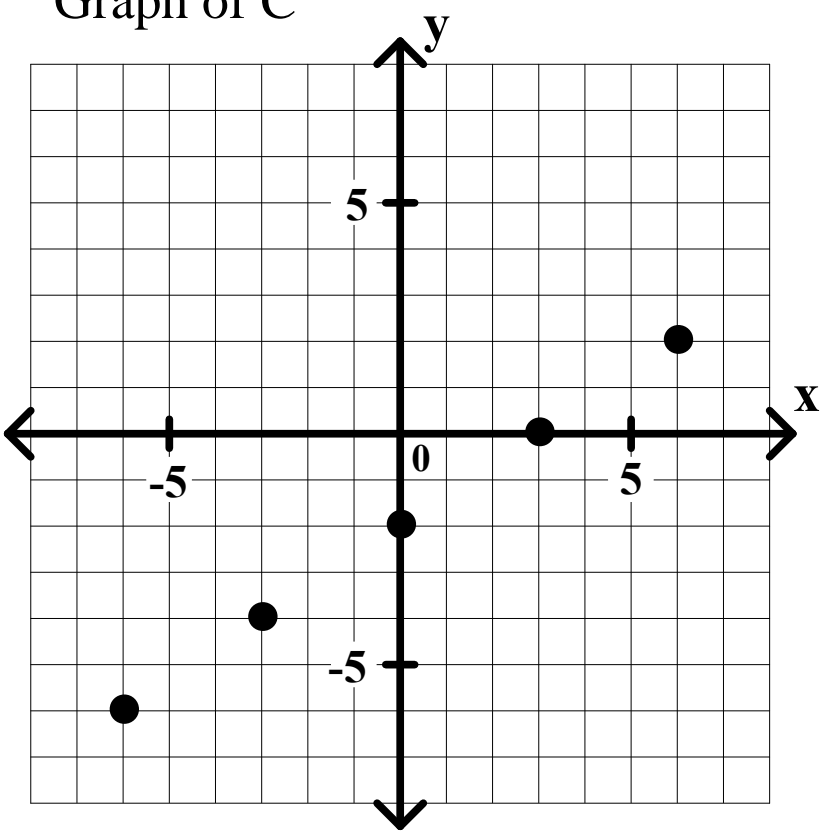

Graph of C

General Algebra II Unit 6 Class WS #1

Relation: A relation is a set of ordered pairs.

A relation is given using a graph in each problem.

(a) Describe the relation using the listing method.

3. C = _____

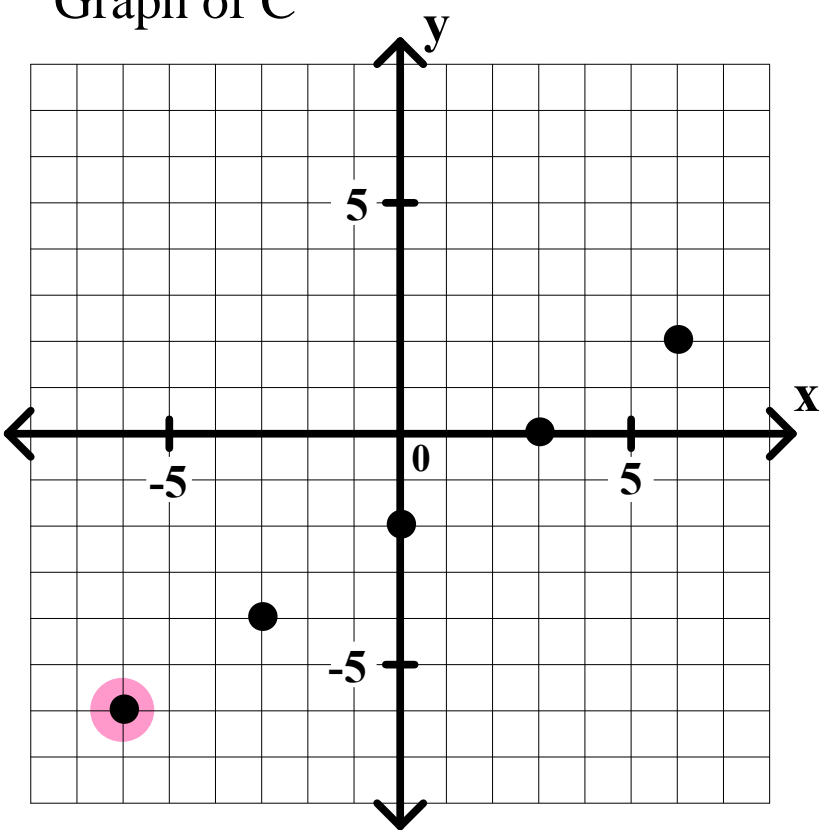

Graph of C

General Algebra II Unit 6 Class WS #1

Relation: A relation is a set of ordered pairs.

A relation is given using a graph in each problem.

(a) Describe the relation using the listing method.

3. C = { _____

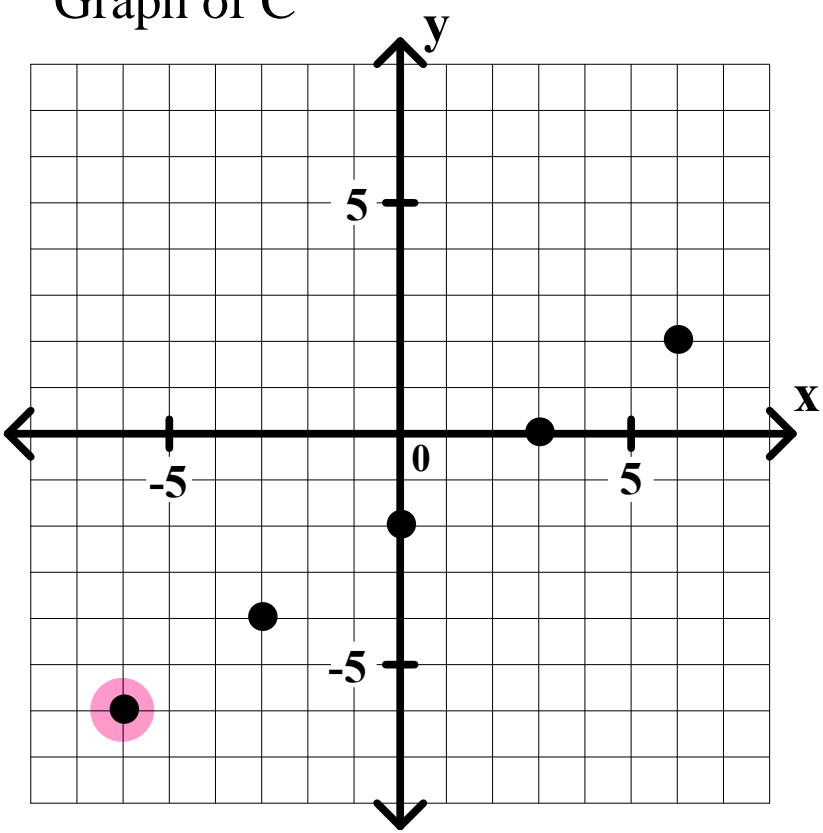

Graph of C

General Algebra II Unit 6 Class WS #1

Relation: A relation is a set of ordered pairs.

A relation is given using a graph in each problem.

(a) Describe the relation using the listing method.

3.

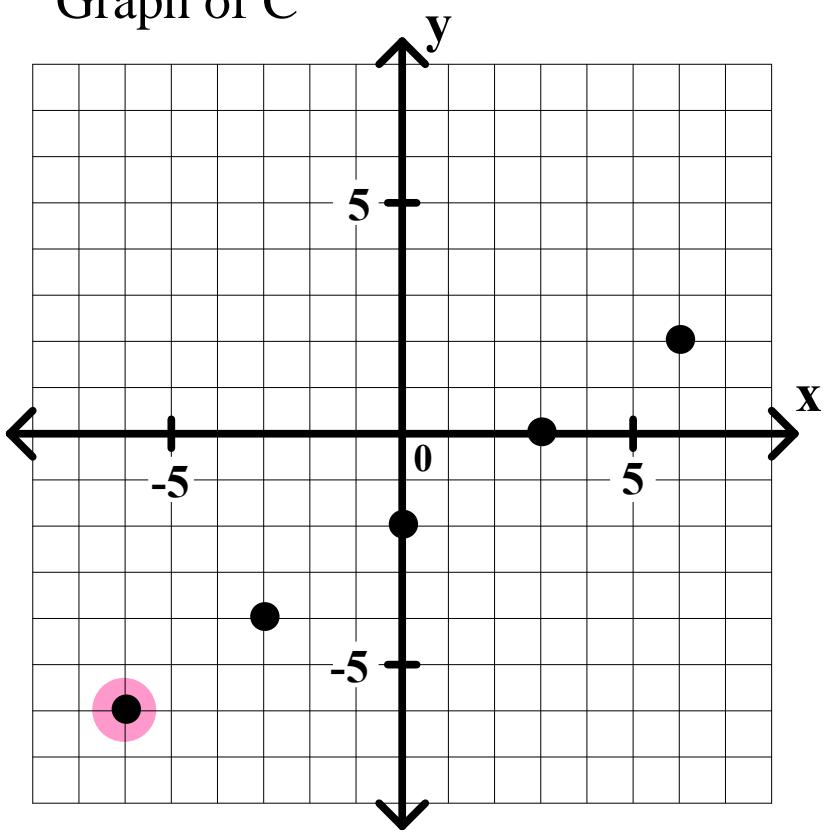

Graph of C

C = { (-6

General Algebra II Unit 6 Class WS #1

Relation: A relation is a set of ordered pairs.

A relation is given using a graph in each problem.

(a) Describe the relation using the listing method.

3.

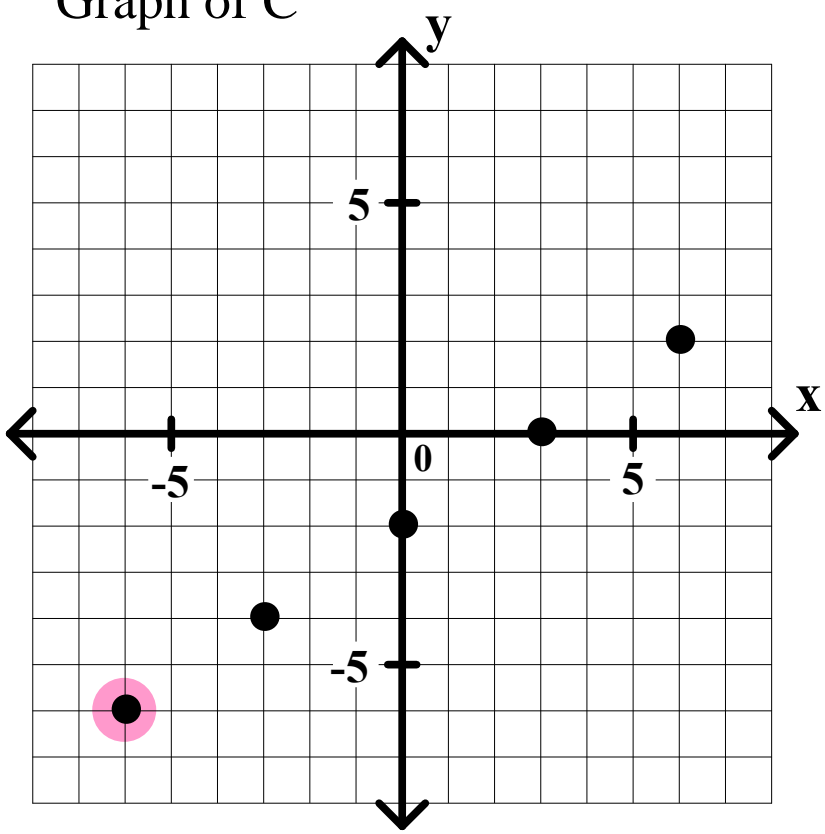

Graph of C

C = { (-6, -6)

General Algebra II Unit 6 Class WS #1

Relation: A relation is a set of ordered pairs.

A relation is given using a graph in each problem.

(a) Describe the relation using the listing method.

3.

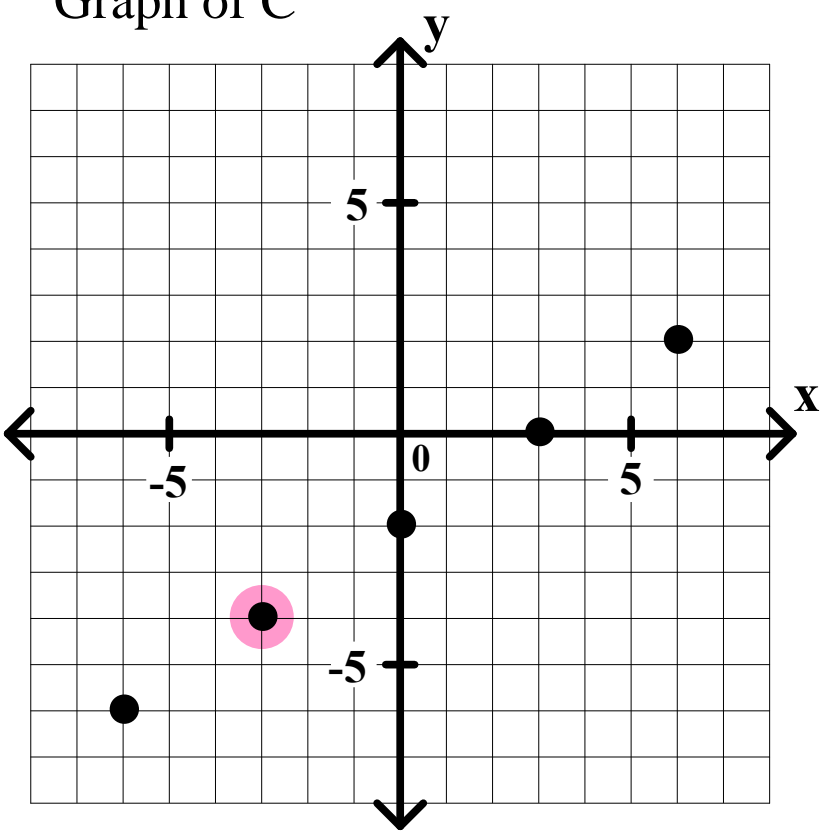

Graph of C

C = { (-6, -6)

General Algebra II Unit 6 Class WS #1

Relation: A relation is a set of ordered pairs.

A relation is given using a graph in each problem.

(a) Describe the relation using the listing method.

3.

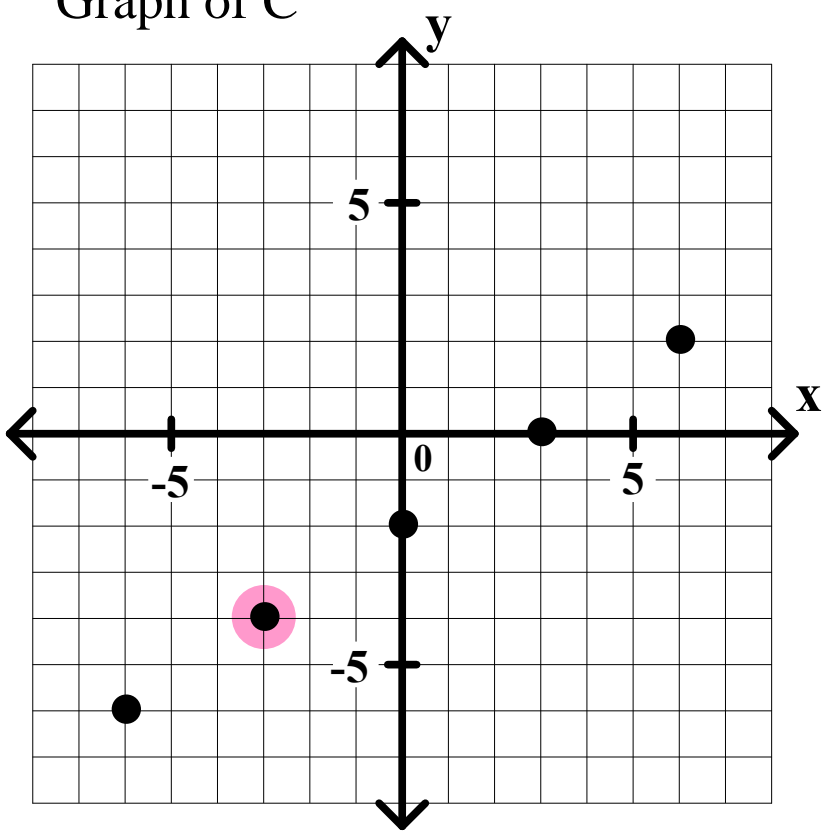

Graph of C

C = { (-6, -6) , _____

General Algebra II Unit 6 Class WS #1

Relation: A relation is a set of ordered pairs.

A relation is given using a graph in each problem.

(a) Describe the relation using the listing method.

3.

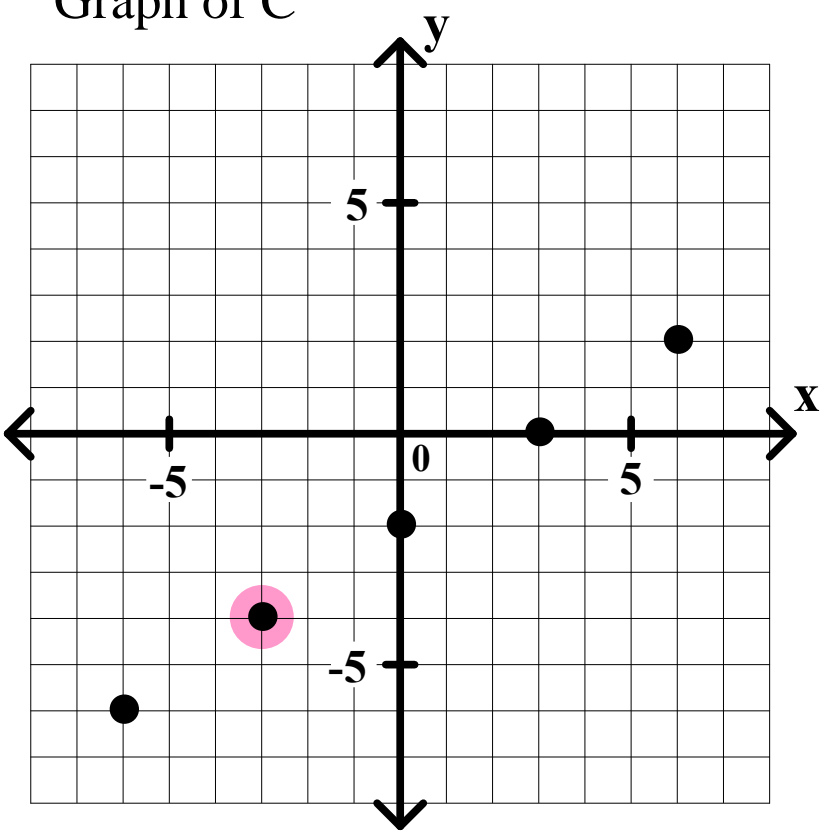

Graph of C

C = { (-6, -6) , (-3, _____

General Algebra II Unit 6 Class WS #1

Relation: A relation is a set of ordered pairs.

A relation is given using a graph in each problem.

(a) Describe the relation using the listing method.

3.

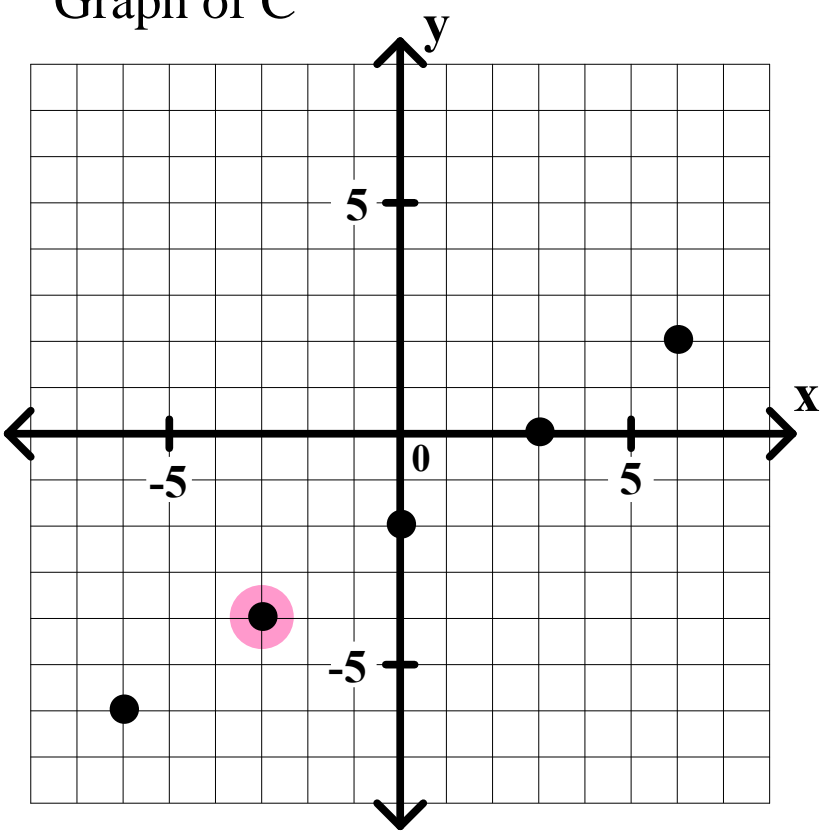

Graph of C

C = { (-6, -6) , (-3, -4)

General Algebra II Unit 6 Class WS #1

Relation: A relation is a set of ordered pairs.

A relation is given using a graph in each problem.

(a) Describe the relation using the listing method.

3.

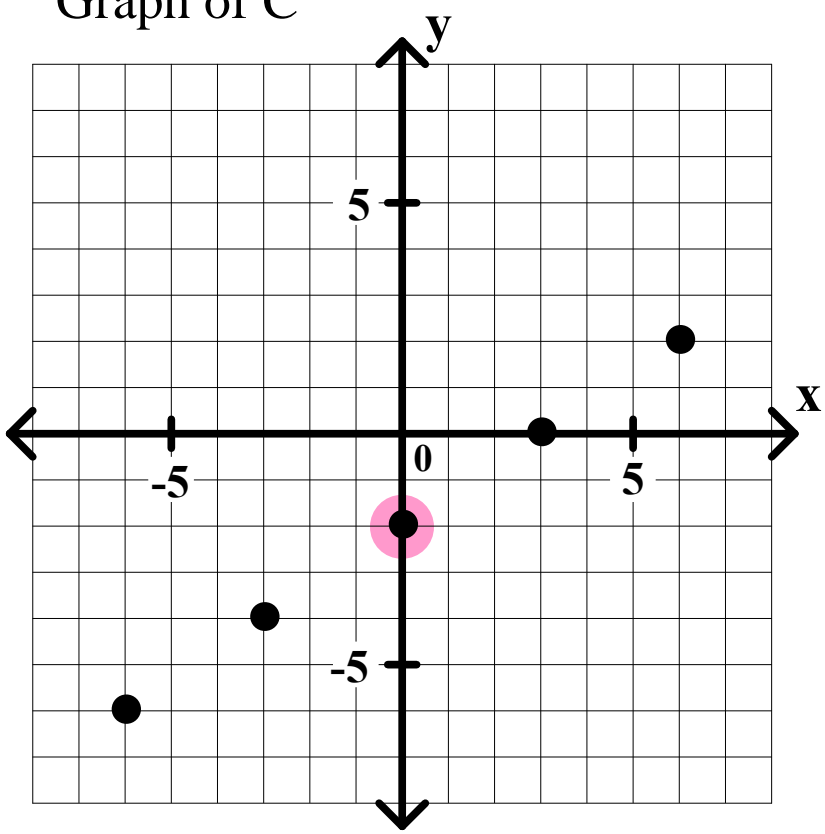

Graph of C

C = { (-6, -6) , (-3, -4)

General Algebra II Unit 6 Class WS #1

Relation: A relation is a set of ordered pairs.

A relation is given using a graph in each problem.

(a) Describe the relation using the listing method.

3.

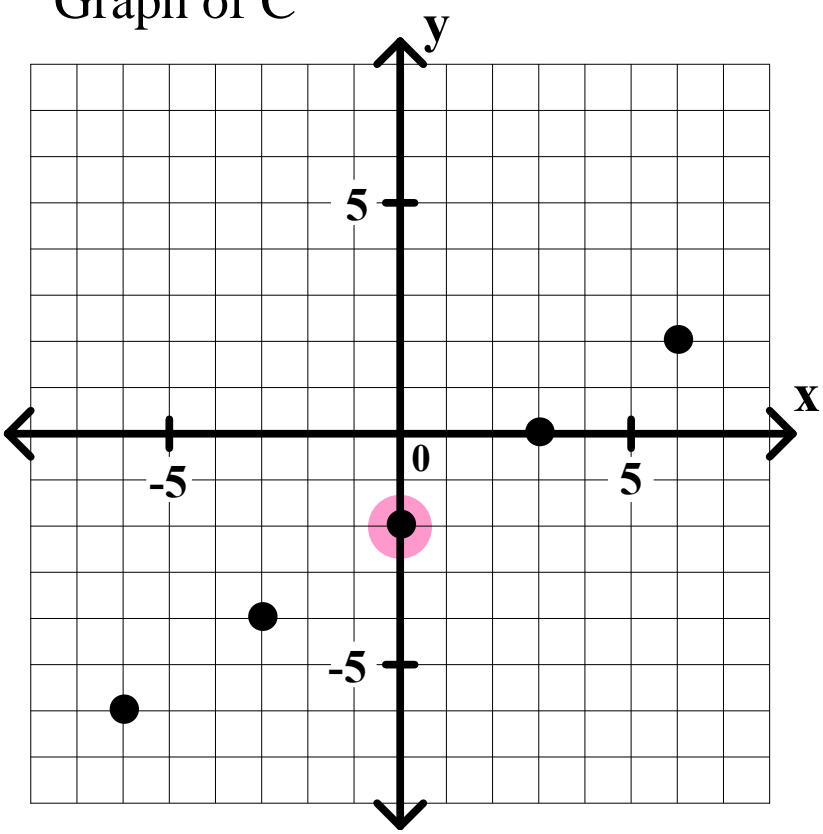

Graph of C

C = { (-6, -6) , (-3, -4) , _____

General Algebra II Unit 6 Class WS #1

Relation: A relation is a set of ordered pairs.

A relation is given using a graph in each problem.

(a) Describe the relation using the listing method.

3.

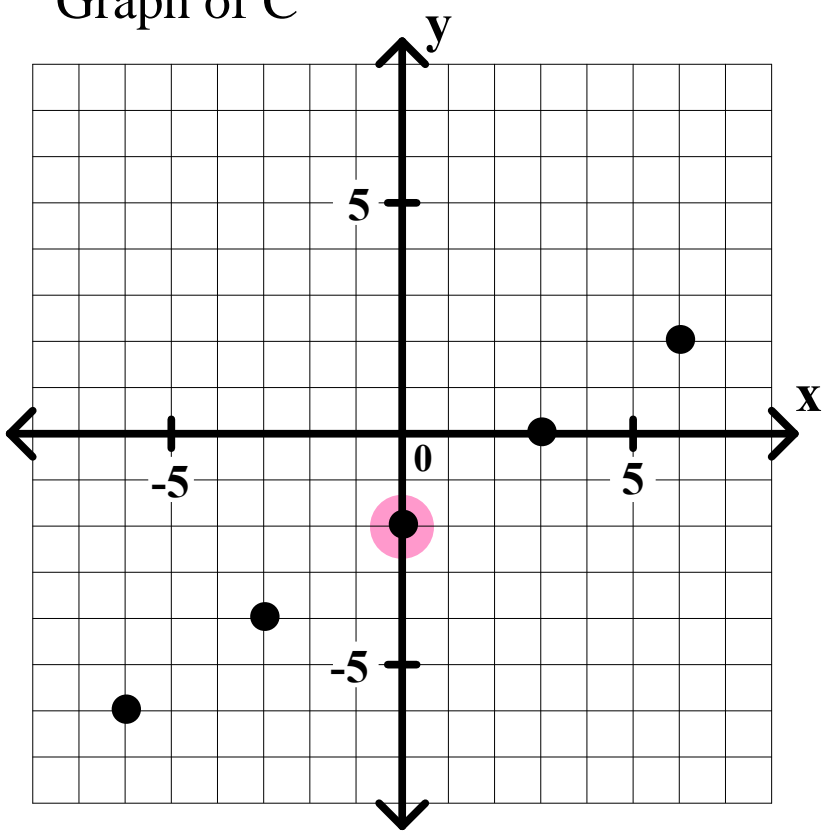

Graph of C

C = { (-6, -6) , (-3, -4) , (0,

General Algebra II Unit 6 Class WS #1

Relation: A relation is a set of ordered pairs.

A relation is given using a graph in each problem.

(a) Describe the relation using the listing method.

3.

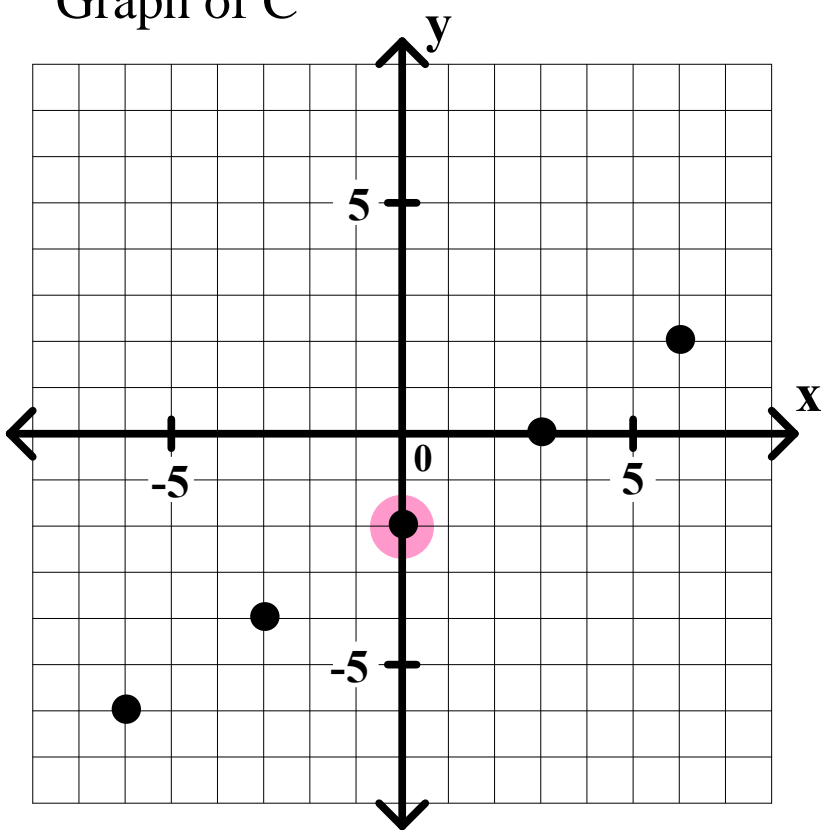

Graph of C

C = { (-6, -6) , (-3, -4) , (0, -2)

General Algebra II Unit 6 Class WS #1

Relation: A relation is a set of ordered pairs.

A relation is given using a graph in each problem.

(a) Describe the relation using the listing method.

3.

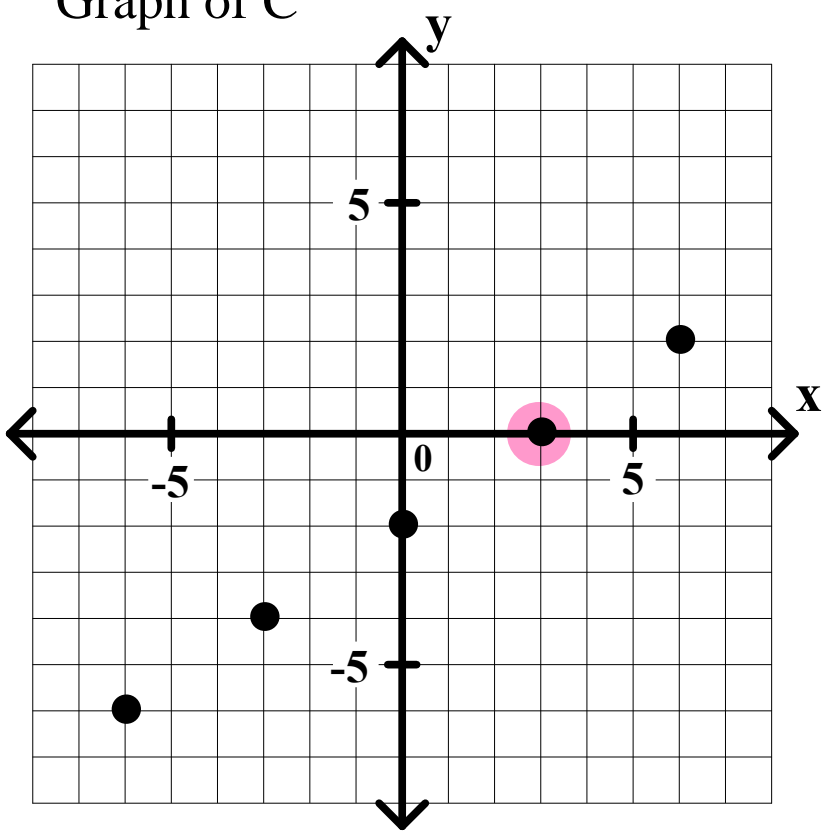

Graph of C

C = { (-6, -6) , (-3, -4) , (0, -2)

General Algebra II Unit 6 Class WS #1

Relation: A relation is a set of ordered pairs.

A relation is given using a graph in each problem.

(a) Describe the relation using the listing method.

3.

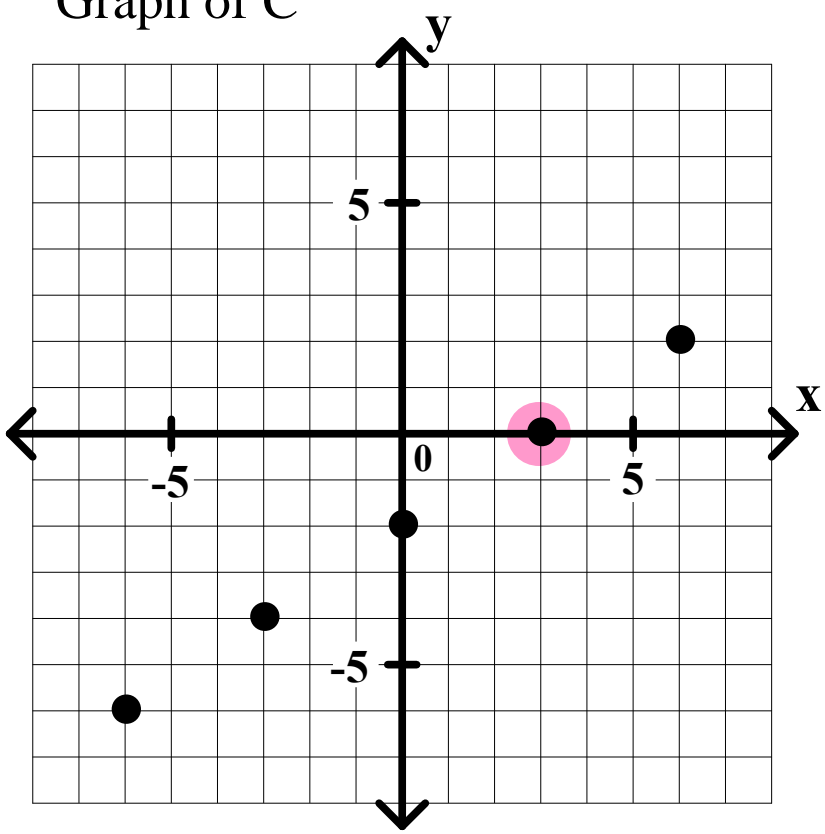

Graph of C

C = { (-6, -6) , (-3, -4) , (0, -2) ,

General Algebra II Unit 6 Class WS #1

Relation: A relation is a set of ordered pairs.

A relation is given using a graph in each problem.

(a) Describe the relation using the listing method.

3.

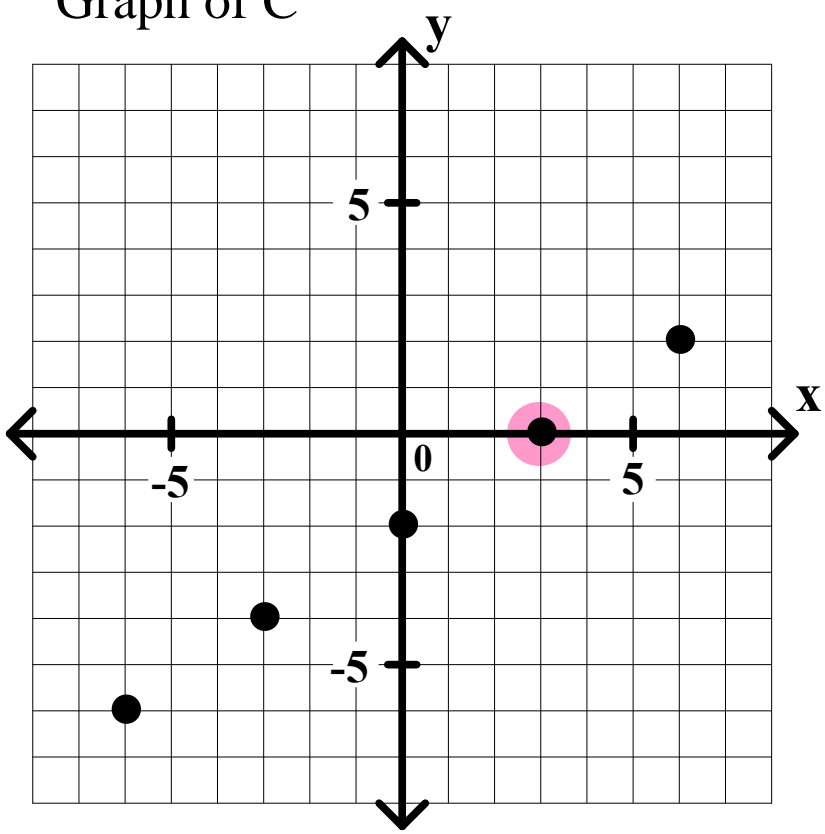

Graph of C

C = { (-6, -6) , (-3, -4) , (0, -2) , (3,

General Algebra II Unit 6 Class WS #1

Relation: A relation is a set of ordered pairs.

A relation is given using a graph in each problem.

(a) Describe the relation using the listing method.

3.

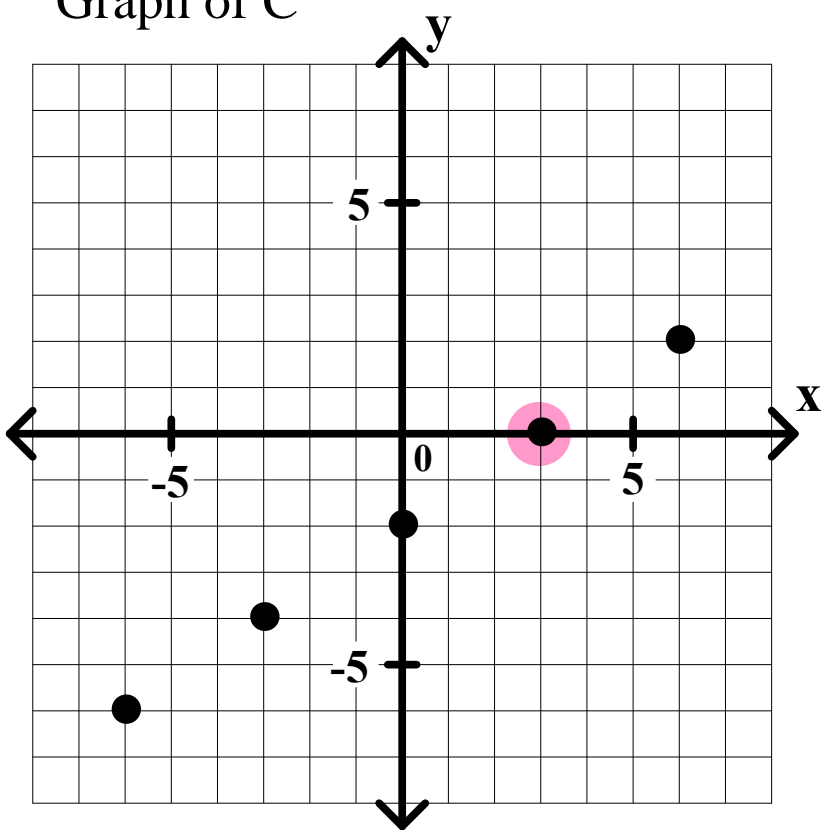

Graph of C

C = { (-6, -6) , (-3, -4) , (0, -2) , (3, 0)

General Algebra II Unit 6 Class WS #1

Relation: A relation is a set of ordered pairs.

A relation is given using a graph in each problem.

(a) Describe the relation using the listing method.

3.

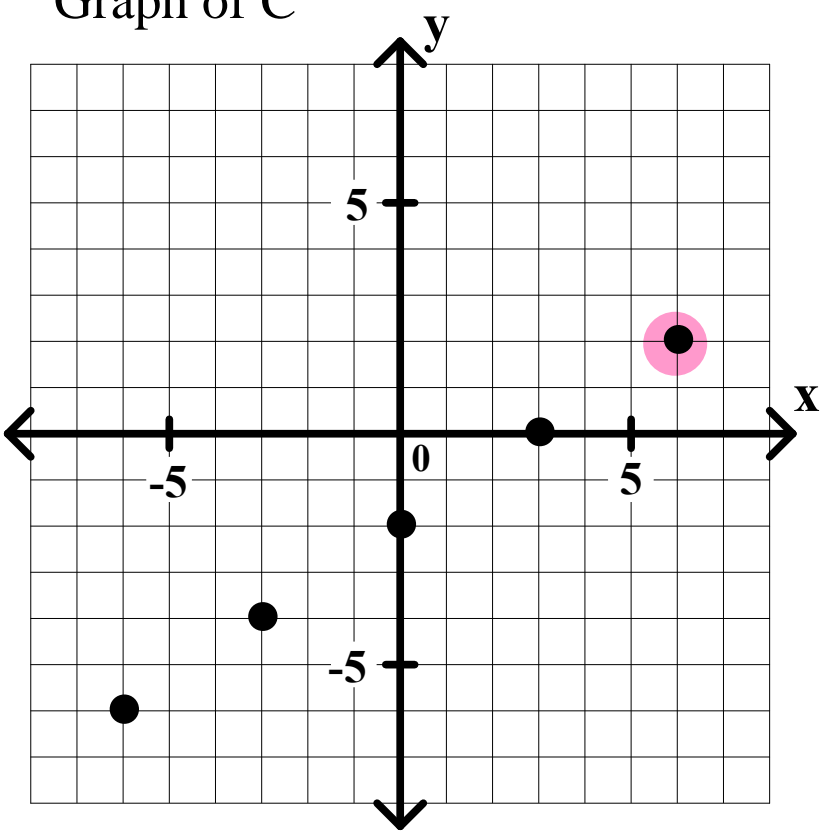

Graph of C

C = { (-6, -6) , (-3, -4) , (0, -2) , (3, 0)

General Algebra II Unit 6 Class WS #1

Relation: A relation is a set of ordered pairs.

A relation is given using a graph in each problem.

(a) Describe the relation using the listing method.

3.

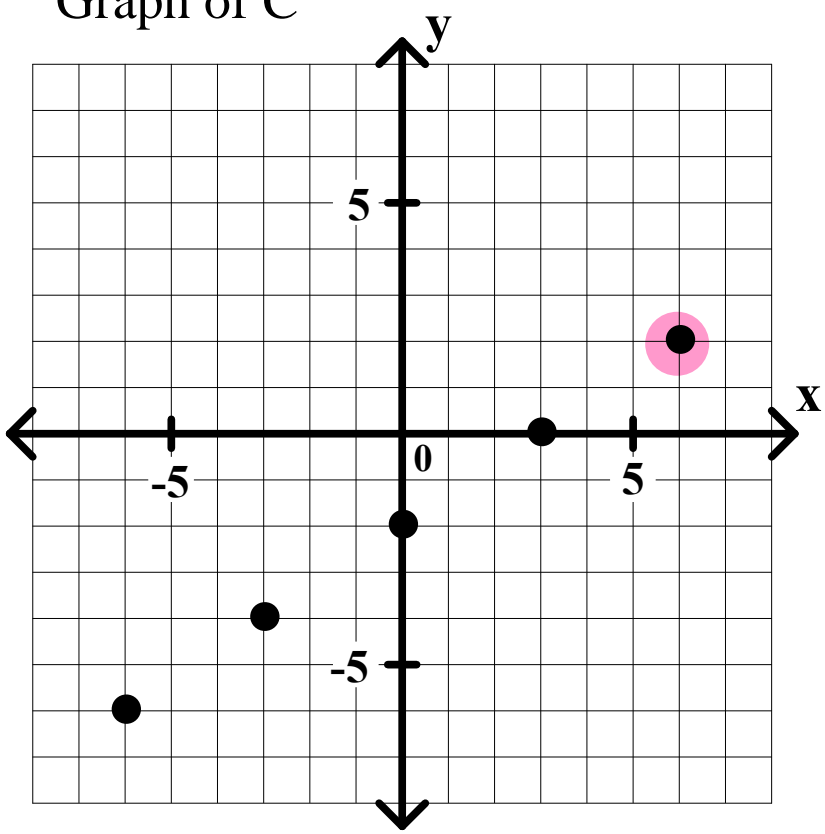

Graph of C

C = { (-6, -6) , (-3, -4) , (0, -2) , (3, 0) ,

General Algebra II Unit 6 Class WS #1

Relation: A relation is a set of ordered pairs.

A relation is given using a graph in each problem.

(a) Describe the relation using the listing method.

3.

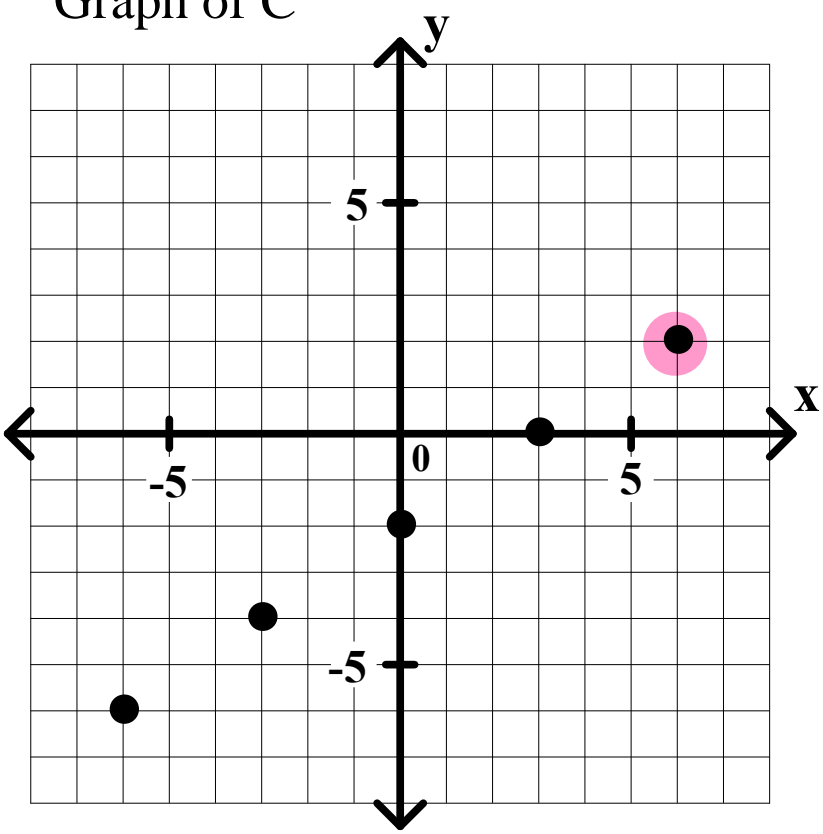

Graph of C

C = { (-6, -6) , (-3, -4) , (0, -2) , (3, 0) , (6,

General Algebra II Unit 6 Class WS #1

Relation: A relation is a set of ordered pairs.

A relation is given using a graph in each problem.

(a) Describe the relation using the listing method.

3.

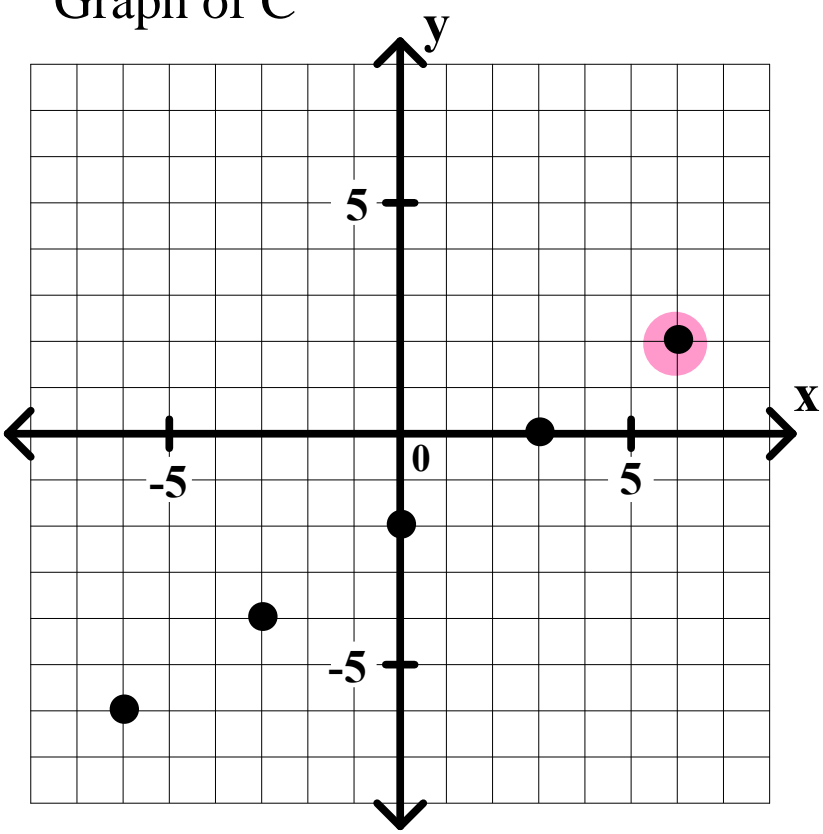

Graph of C

C = { (-6, -6) , (-3, -4) , (0, -2) , (3, 0) , (6, 2)

General Algebra II Unit 6 Class WS #1

Relation: A relation is a set of ordered pairs.

A relation is given using a graph in each problem.

(a) Describe the relation using the listing method.

3.

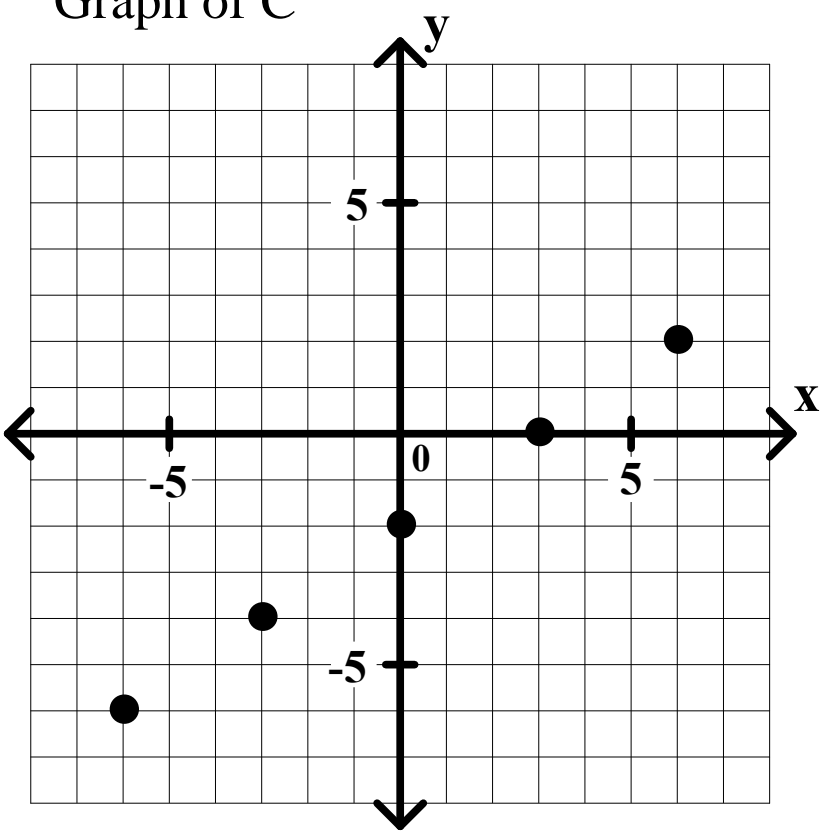

Graph of C

C = { (-6, -6) , (-3, -4) , (0, -2) , (3, 0) , (6, 2)

General Algebra II Unit 6 Class WS #1

Relation: A relation is a set of ordered pairs.

A relation is given using a graph in each problem.

(a) Describe the relation using the listing method.

3.

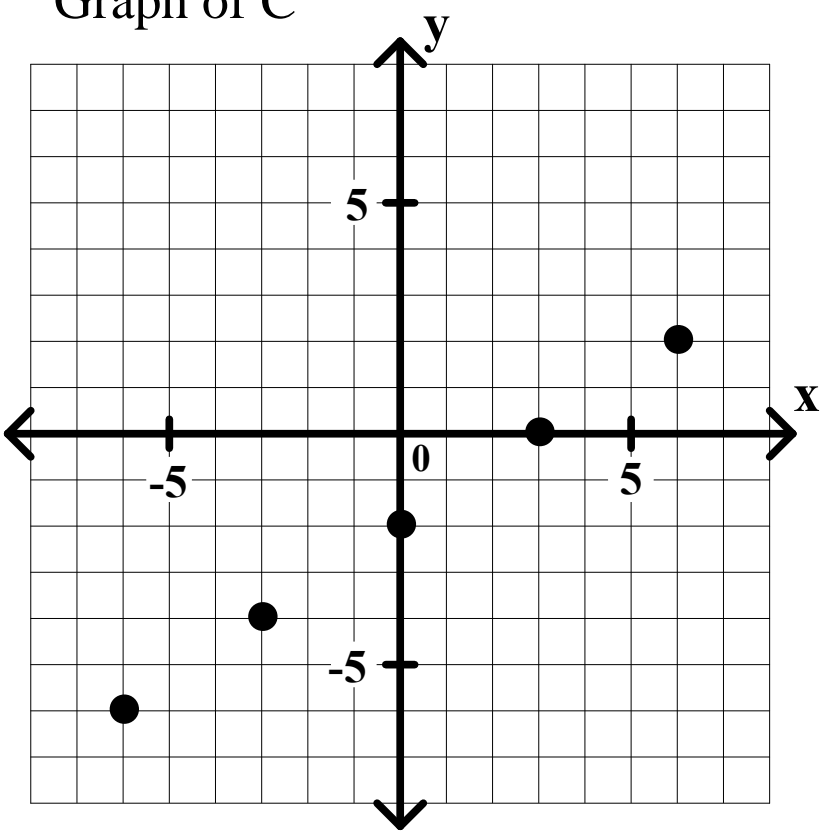

Graph of C

C = { (-6, -6) , (-3, -4) , (0, -2) , (3, 0) , (6, 2) }

General Algebra II Unit 6 Class WS #1

Relation: A relation is a set of ordered pairs.

A relation is given using a graph in each problem.

(b) Complete the mapping diagram for the relation.

3.

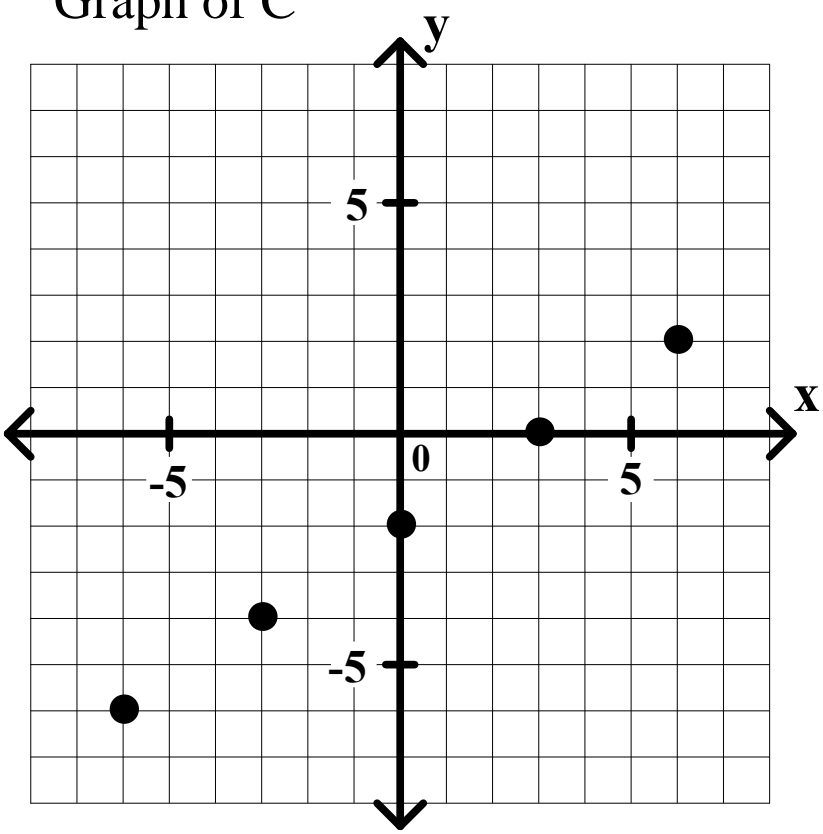

Graph of C

C = { (-6, -6) , (-3, -4) , (0, -2) , (3, 0) , (6, 2) }

General Algebra II Unit 6 Class WS #1

Relation: A relation is a set of ordered pairs.

A relation is given using a graph in each problem.

(b) Complete the mapping diagram for the relation.

3. C = { (-6, -6) , (-3, -4) , (0, -2) , (3, 0) , (6, 2) }

Graph of C

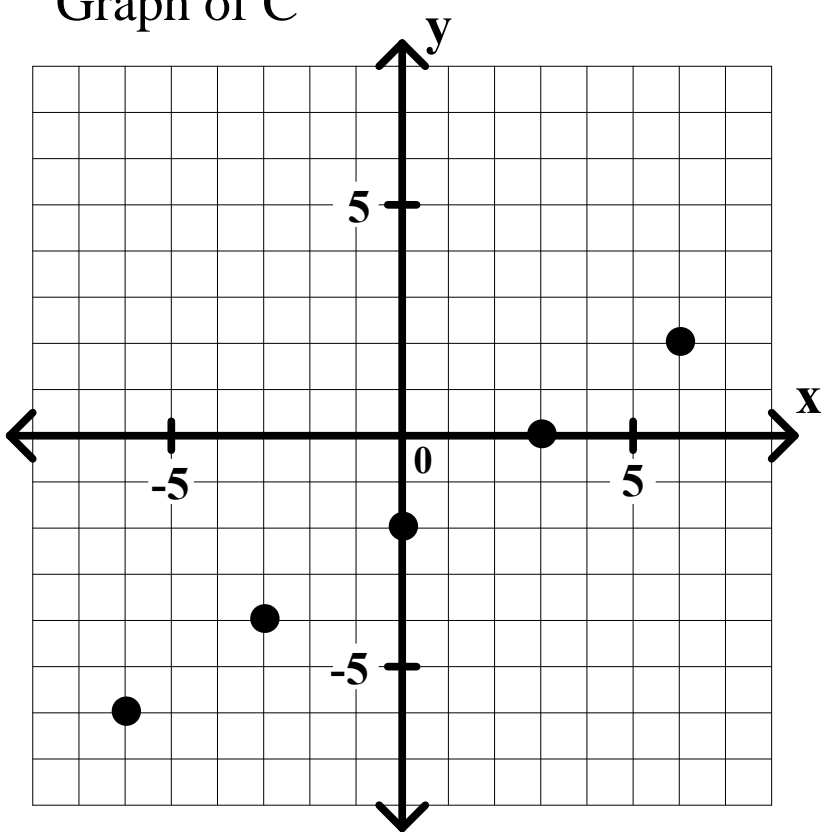

b.

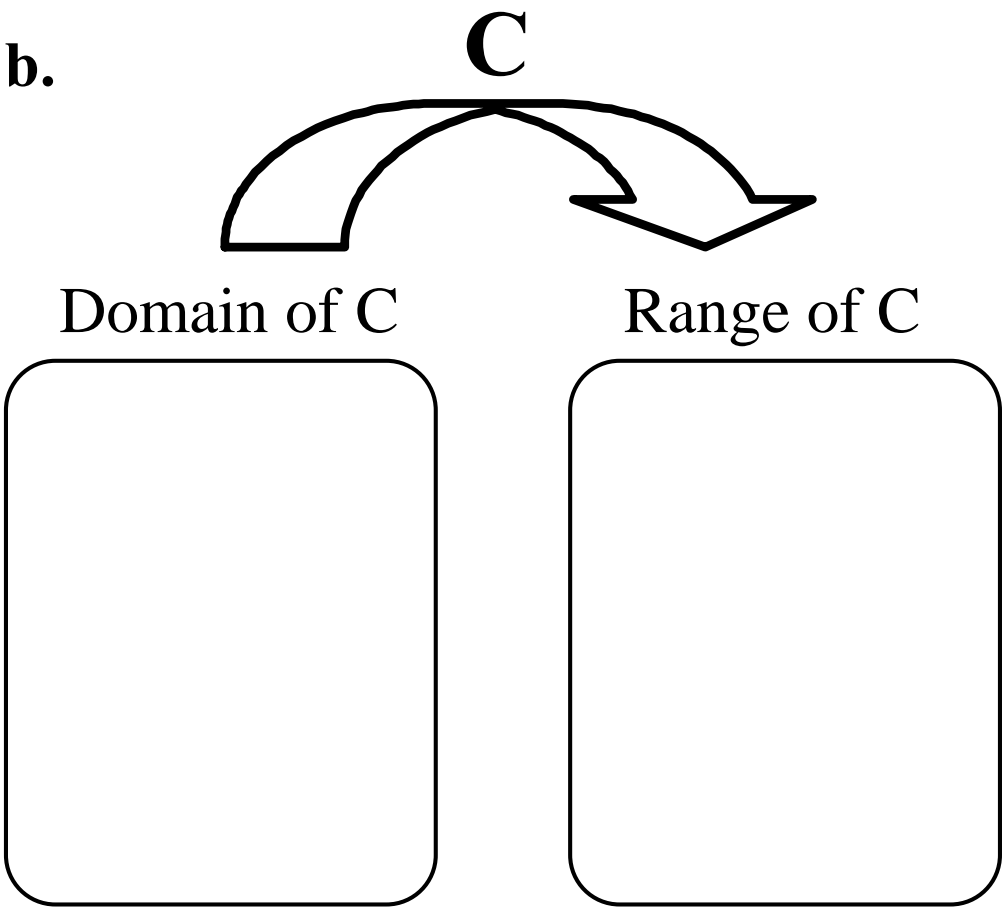

General Algebra II Unit 6 Class WS #1

Relation: A relation is a set of ordered pairs.

A relation is given using a graph in each problem.

(b) Complete the mapping diagram for the relation.

3. C = { (-6, -6) , (-3, -4) , (0, -2) , (3, 0) , (6, 2) }

Graph of C

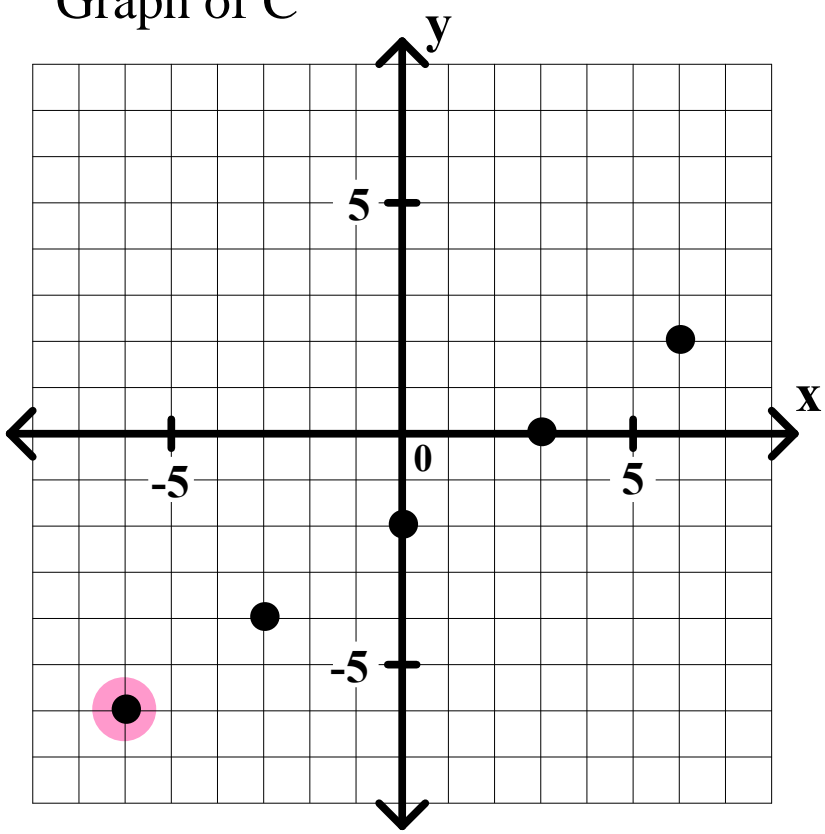

b.

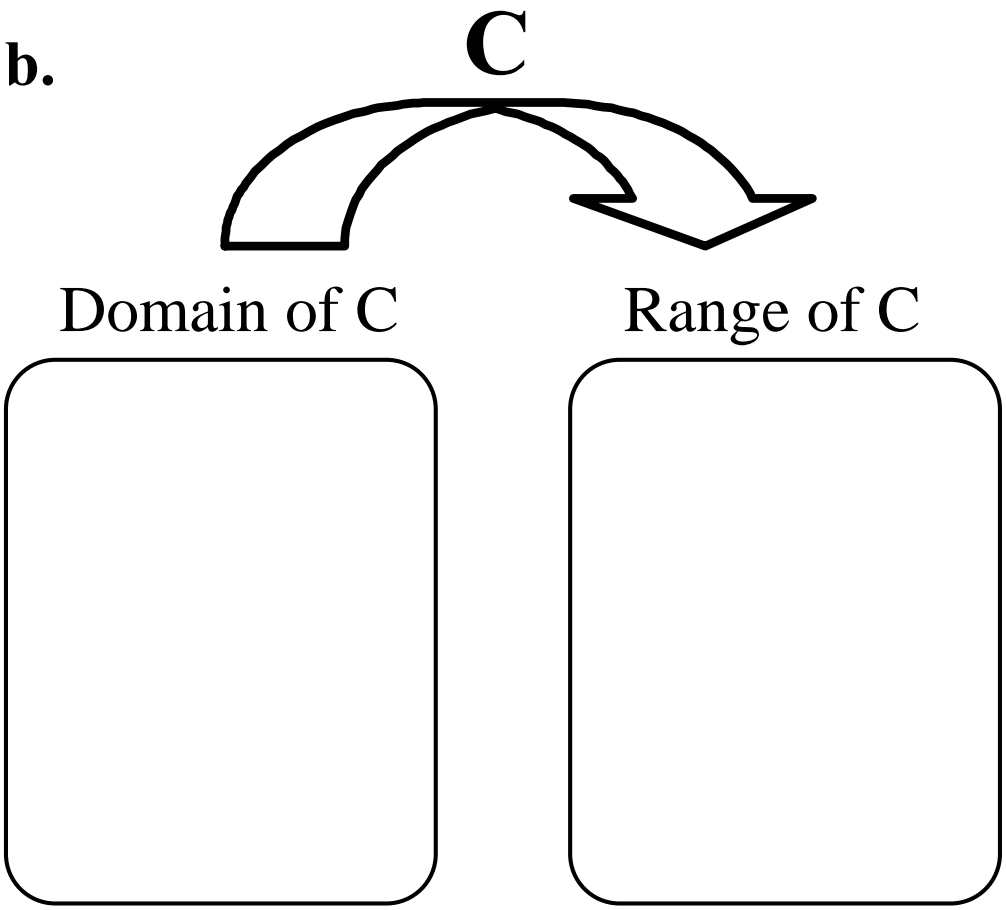

General Algebra II Unit 6 Class WS #1

Relation: A relation is a set of ordered pairs.

A relation is given using a graph in each problem.

(b) Complete the mapping diagram for the relation.

3. C = { (-6, -6) , (-3, -4) , (0, -2) , (3, 0) , (6, 2) }

Graph of C

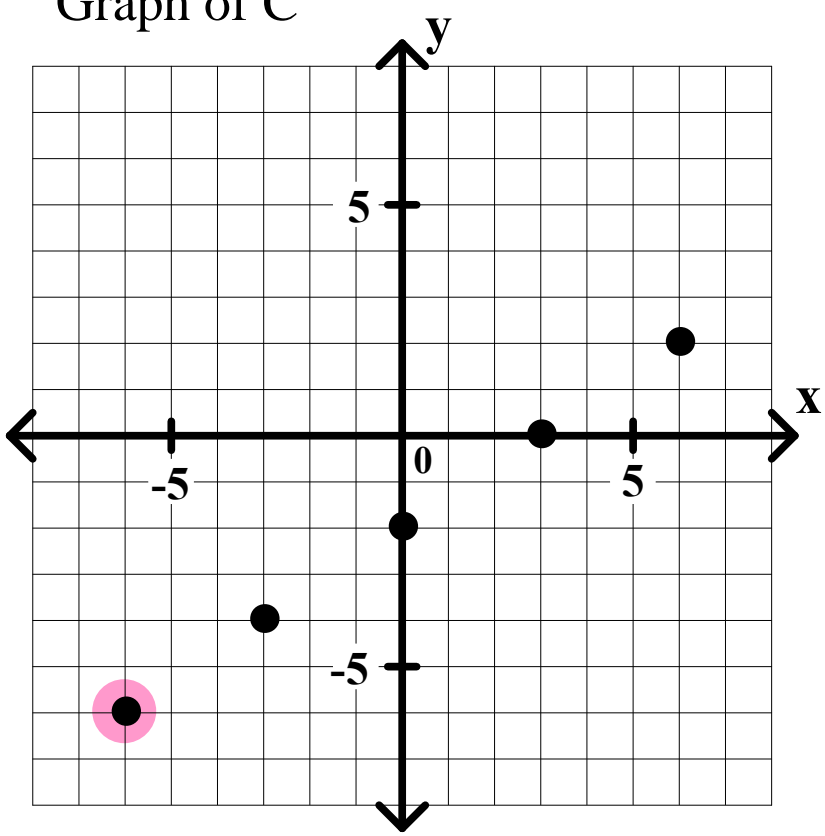

b.

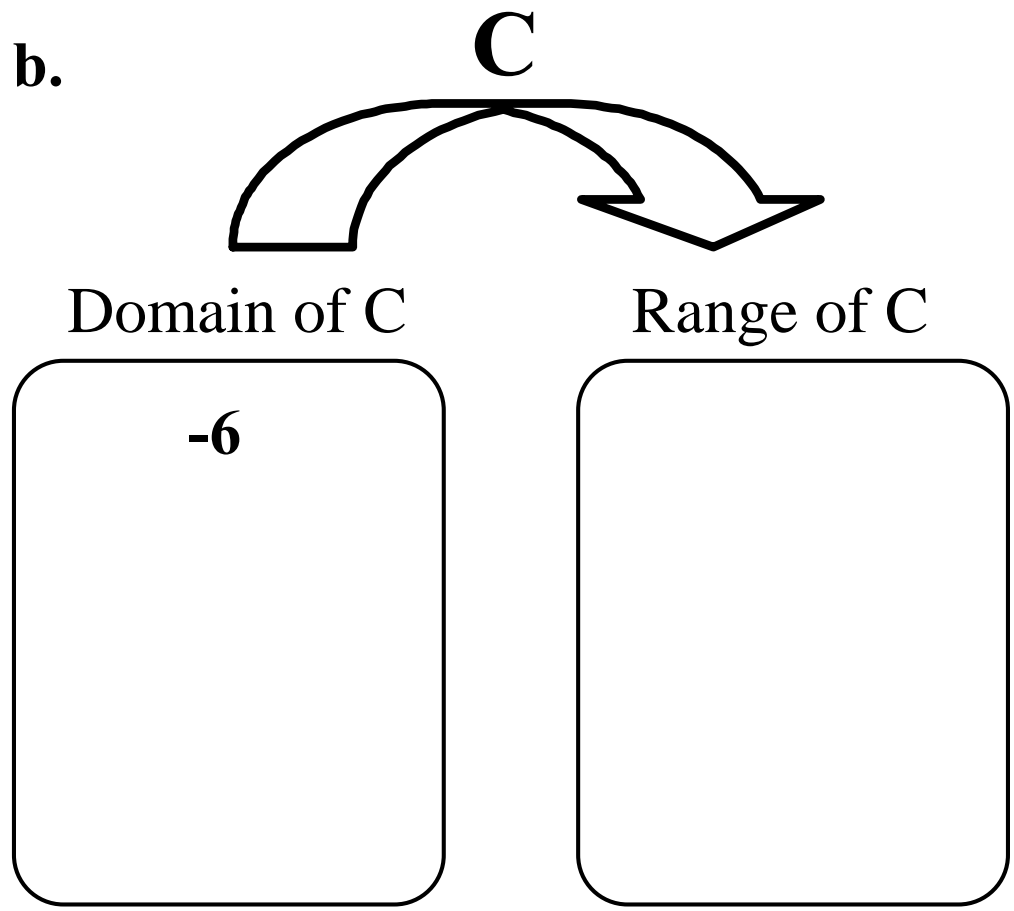

General Algebra II Unit 6 Class WS #1

Relation: A relation is a set of ordered pairs.

A relation is given using a graph in each problem.

(b) Complete the mapping diagram for the relation.

3. C = { (-6, -6) , (-3, -4) , (0, -2) , (3, 0) , (6, 2) }

Graph of C

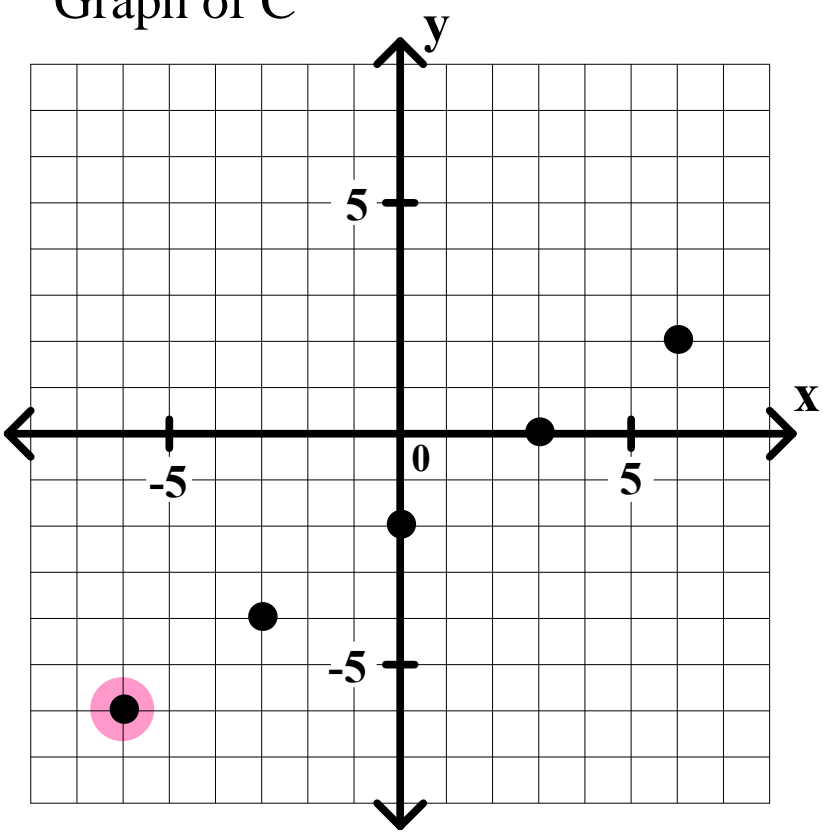

b.

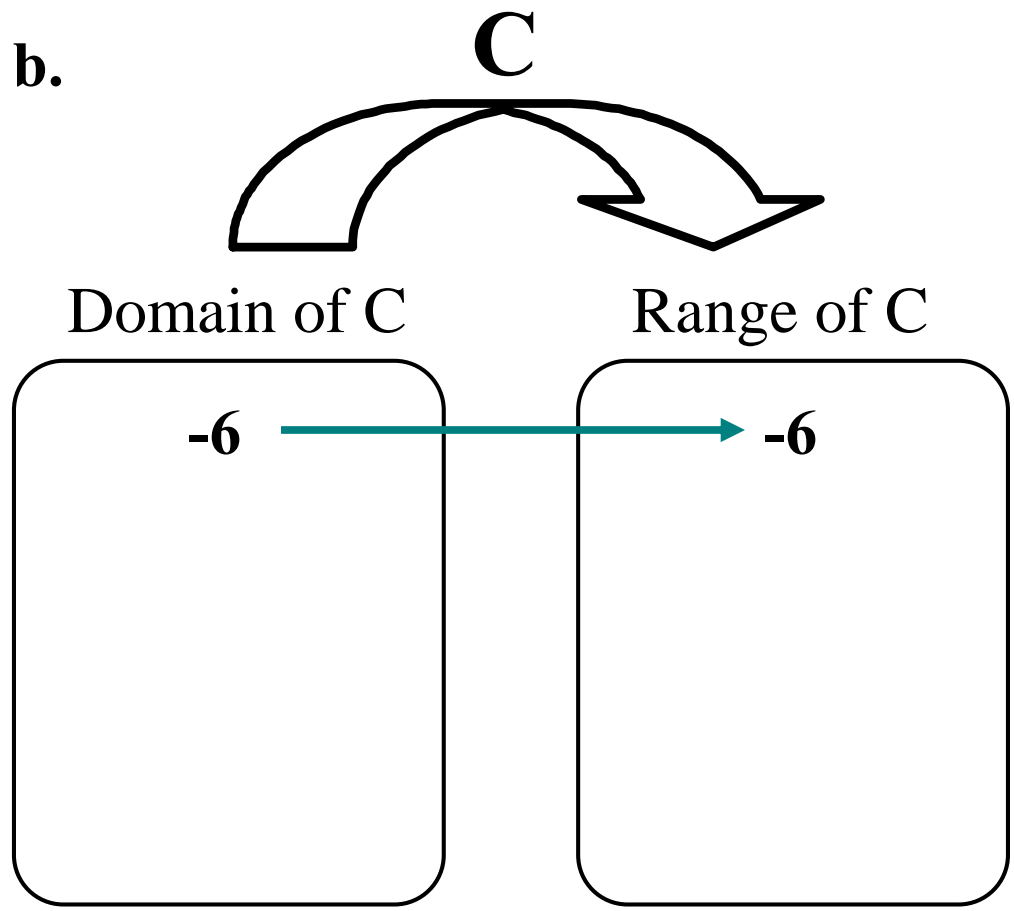

General Algebra II Unit 6 Class WS #1

Relation: A relation is a set of ordered pairs.

A relation is given using a graph in each problem.

(b) Complete the mapping diagram for the relation.

3. C = { (-6, -6) , (-3, -4) , (0, -2) , (3, 0) , (6, 2) }

Graph of C

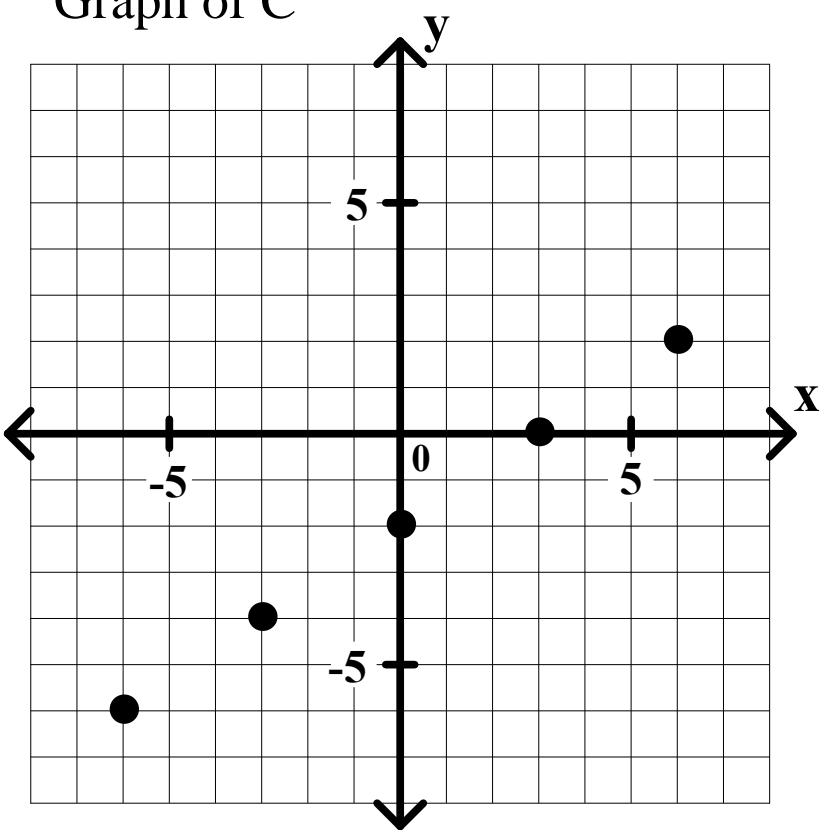

b.

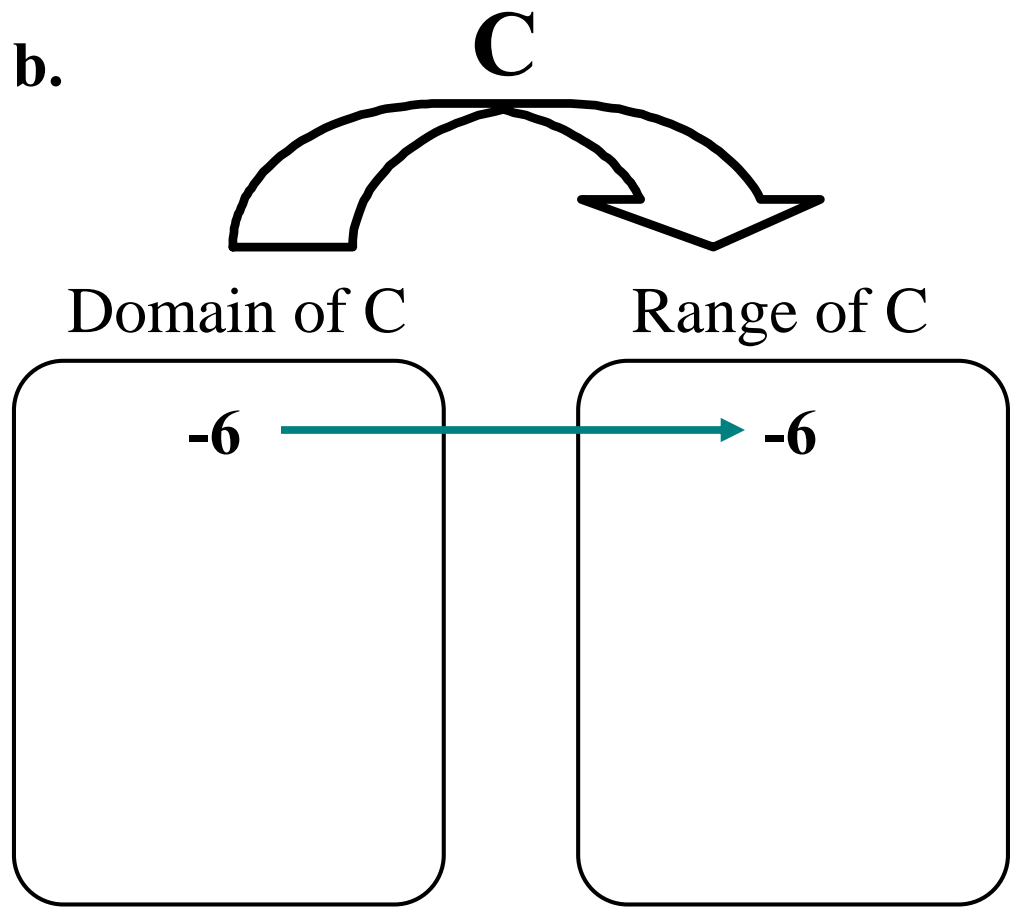

General Algebra II Unit 6 Class WS #1

Relation: A relation is a set of ordered pairs.

A relation is given using a graph in each problem.

(b) Complete the mapping diagram for the relation.

3. C = { (-6, -6) , (-3, -4) , (0, -2) , (3, 0) , (6, 2) }

Graph of C

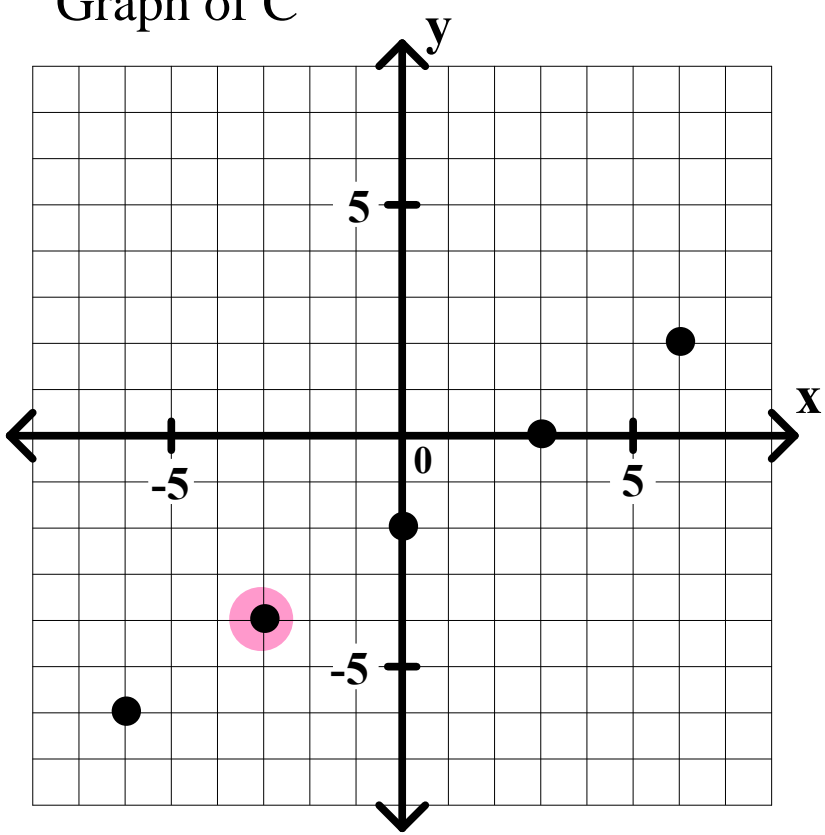

b.

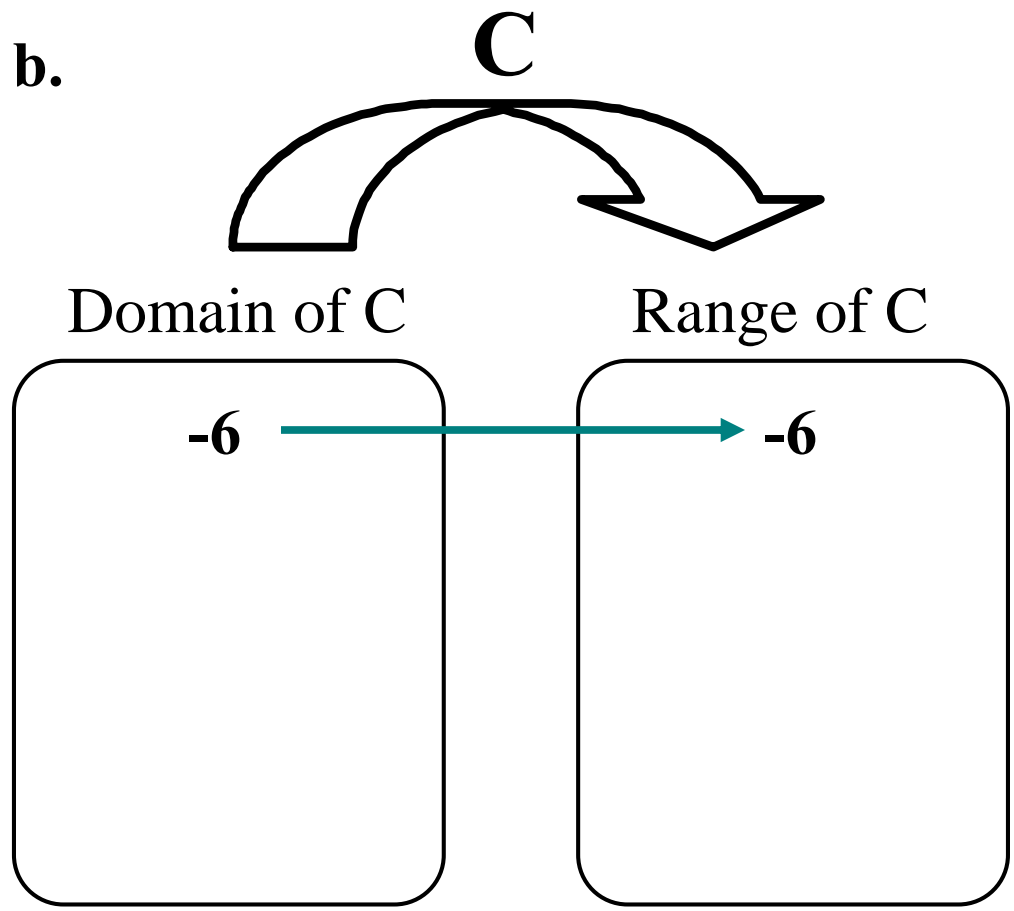

General Algebra II Unit 6 Class WS #1

Relation: A relation is a set of ordered pairs.

A relation is given using a graph in each problem.

(b) Complete the mapping diagram for the relation.

3. C = { (-6, -6) , (-3, -4) , (0, -2) , (3, 0) , (6, 2) }

Graph of C

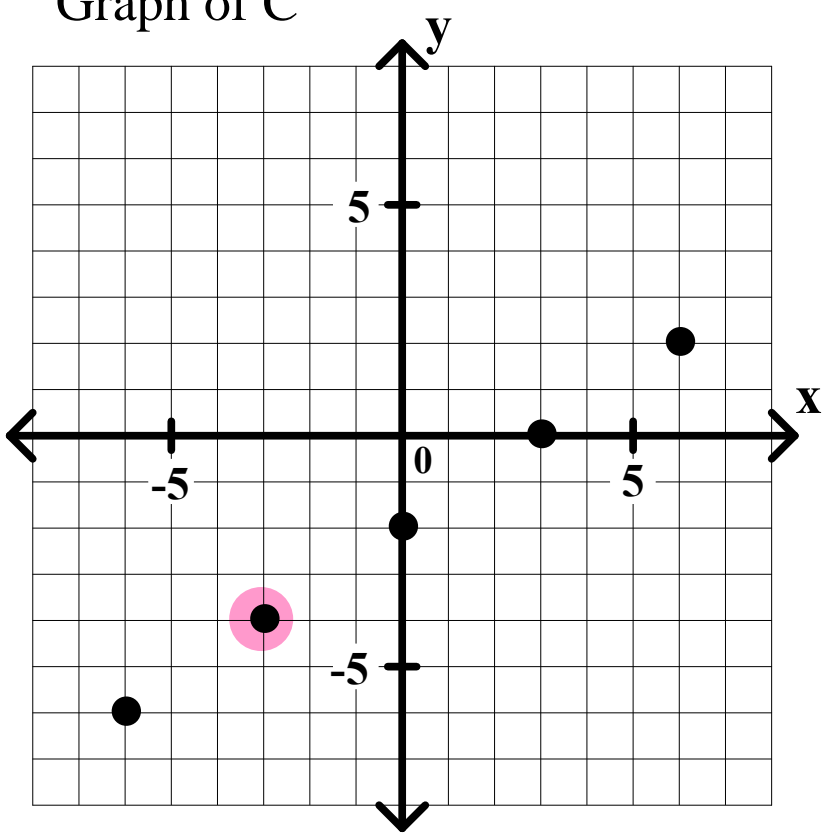

b.

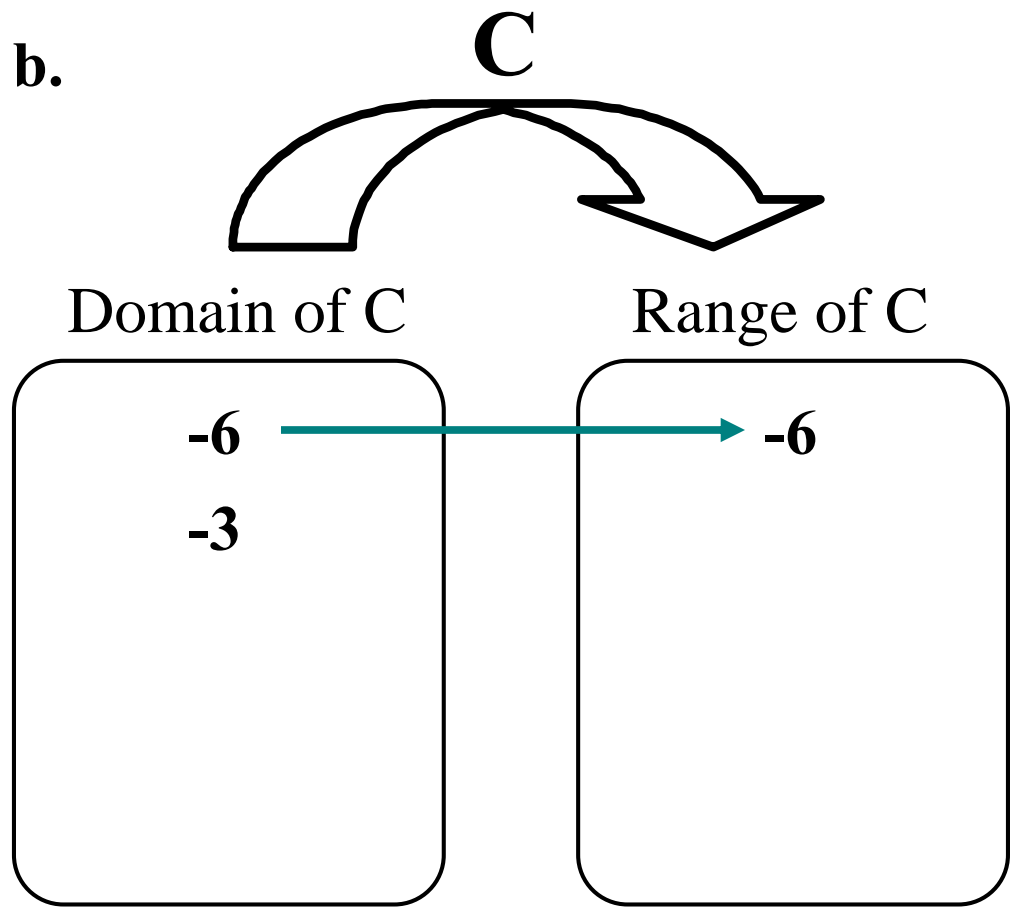

General Algebra II Unit 6 Class WS #1

Relation: A relation is a set of ordered pairs.

A relation is given using a graph in each problem.

(b) Complete the mapping diagram for the relation.

3. C = { (-6, -6) , (-3, -4) , (0, -2) , (3, 0) , (6, 2) }

Graph of C

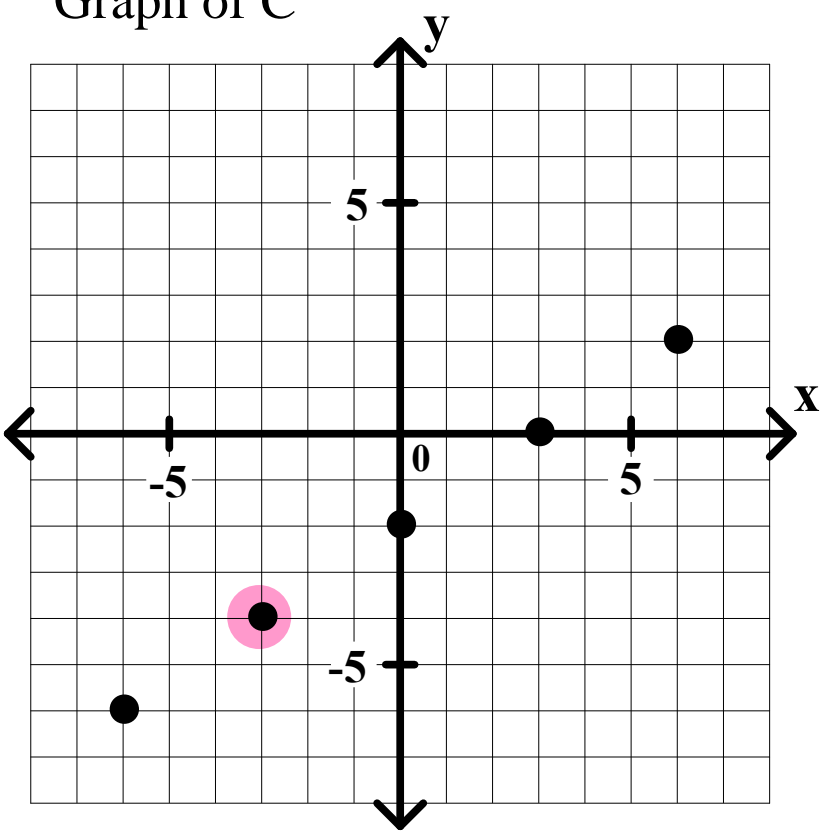

b.

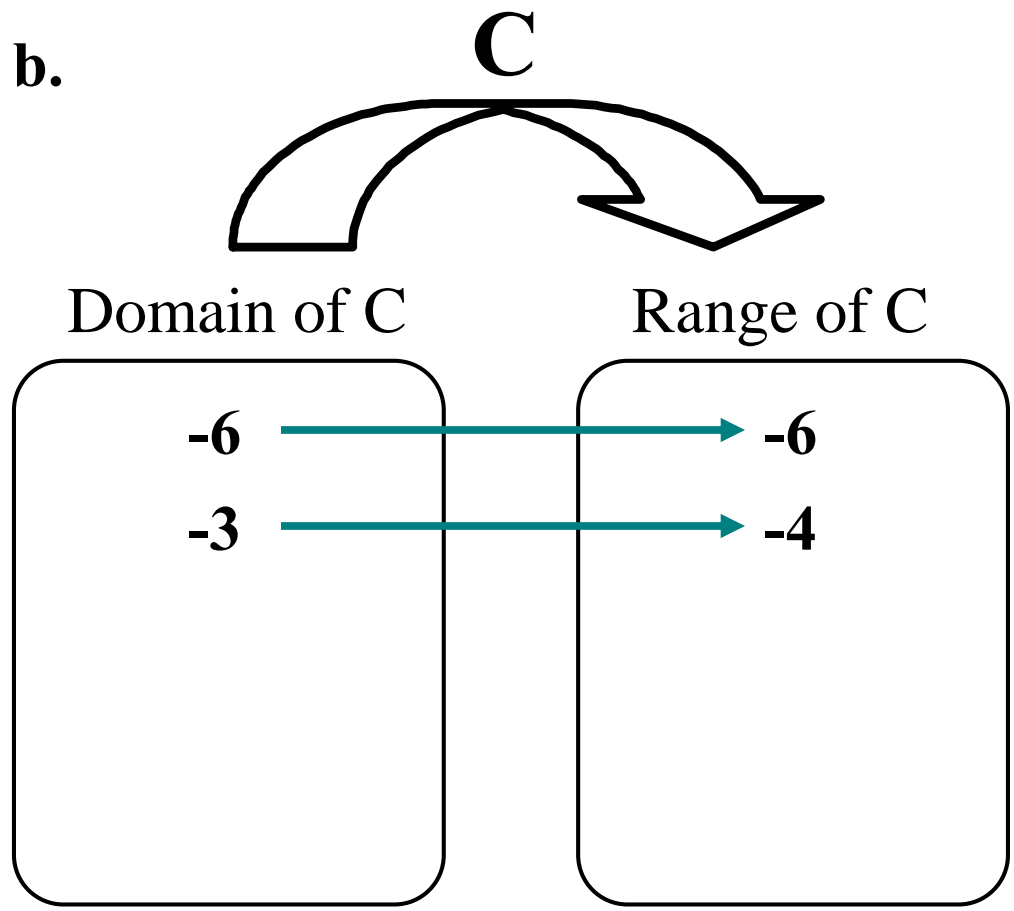

General Algebra II Unit 6 Class WS #1

Relation: A relation is a set of ordered pairs.

A relation is given using a graph in each problem.

(b) Complete the mapping diagram for the relation.

3. C = { (-6, -6) , (-3, -4) , (0, -2) , (3, 0) , (6, 2) }

Graph of C

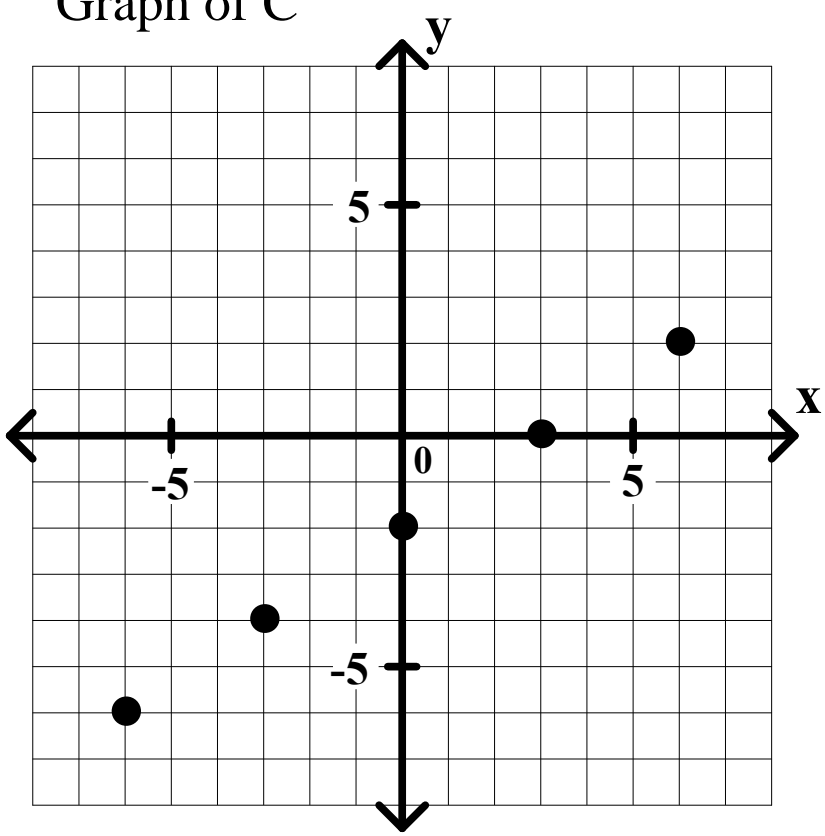

b.

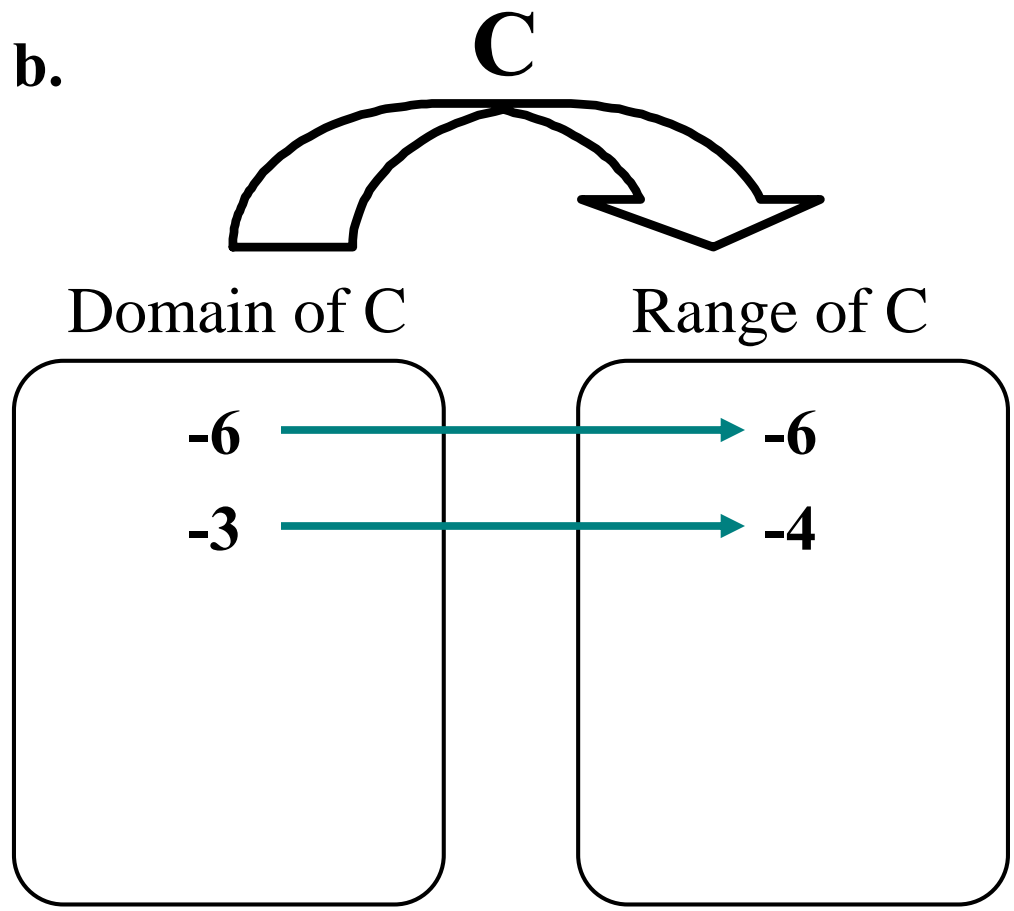

General Algebra II Unit 6 Class WS #1

Relation: A relation is a set of ordered pairs.

A relation is given using a graph in each problem.

(b) Complete the mapping diagram for the relation.

3. C = { (-6, -6) , (-3, -4) , (0, -2) , (3, 0) , (6, 2) }

Graph of C

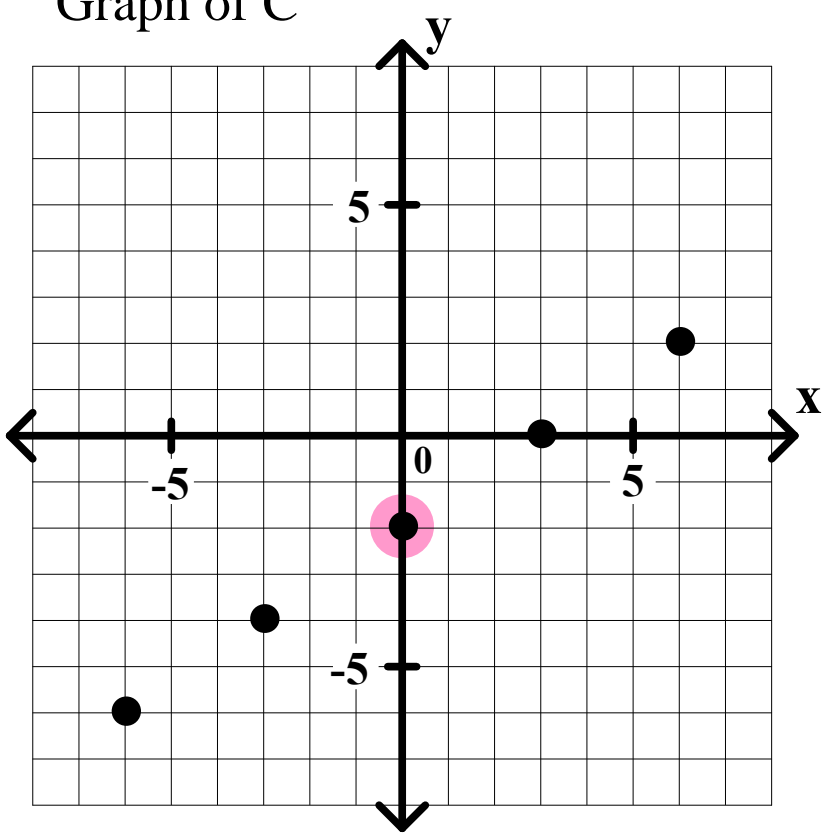

b.

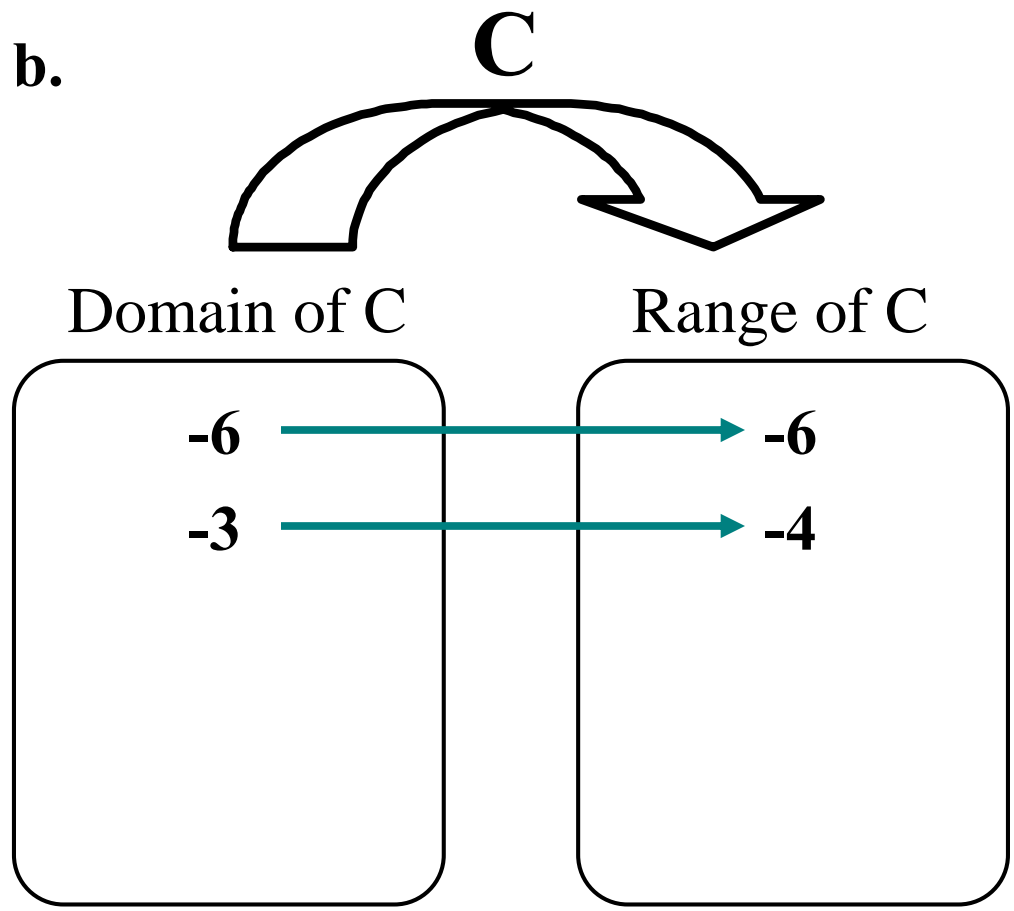

General Algebra II Unit 6 Class WS #1

Relation: A relation is a set of ordered pairs.

A relation is given using a graph in each problem.

(b) Complete the mapping diagram for the relation.

3. C = { (-6, -6) , (-3, -4) , (0, -2) , (3, 0) , (6, 2) }

Graph of C

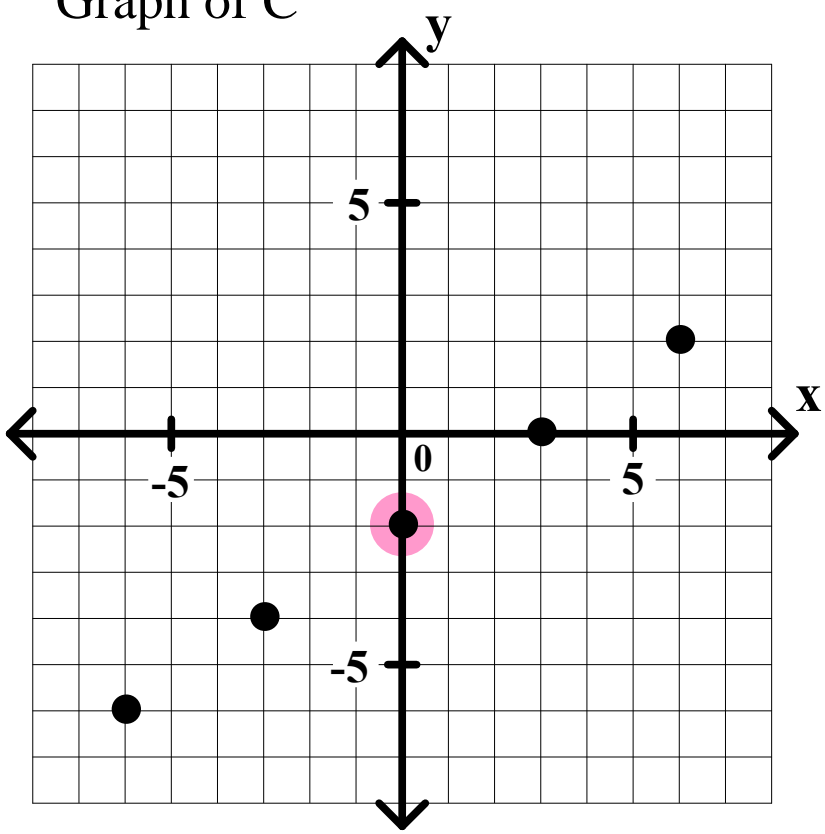

b.

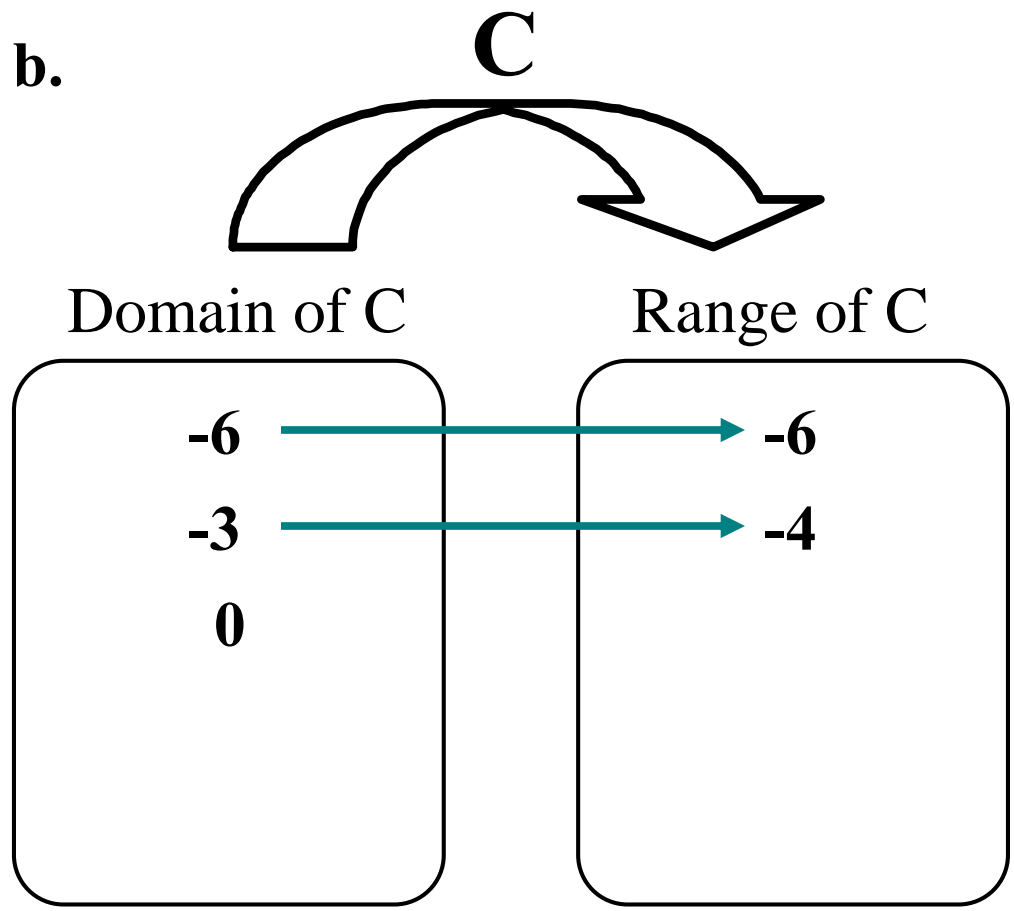

General Algebra II Unit 6 Class WS #1

Relation: A relation is a set of ordered pairs.

A relation is given using a graph in each problem.

(b) Complete the mapping diagram for the relation.

3. C = { (-6, -6) , (-3, -4) , (0, -2) , (3, 0) , (6, 2) }

Graph of C

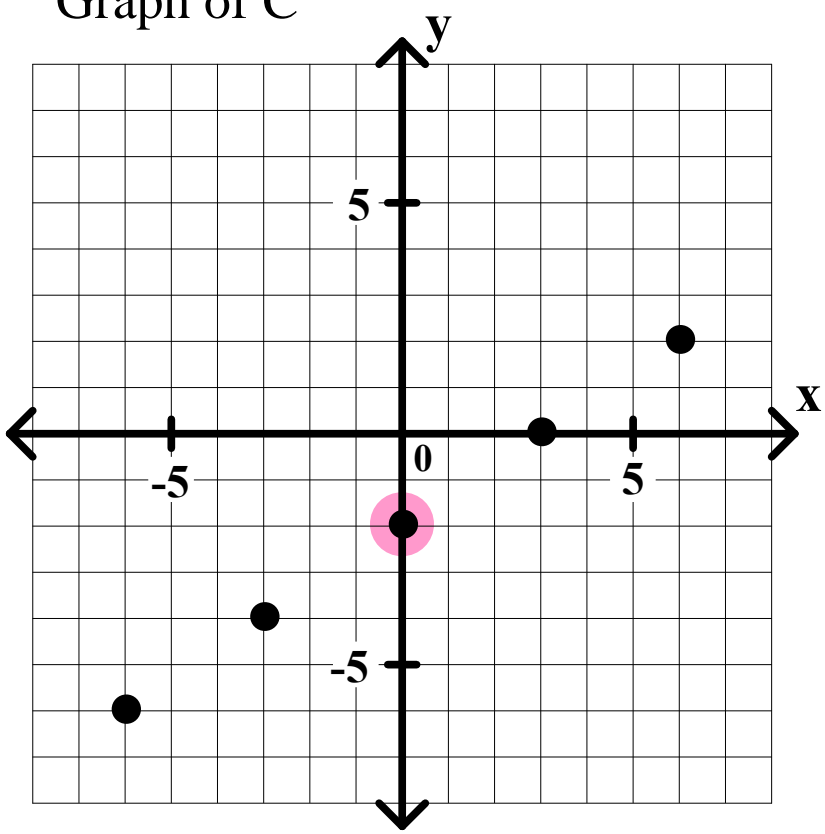

b.

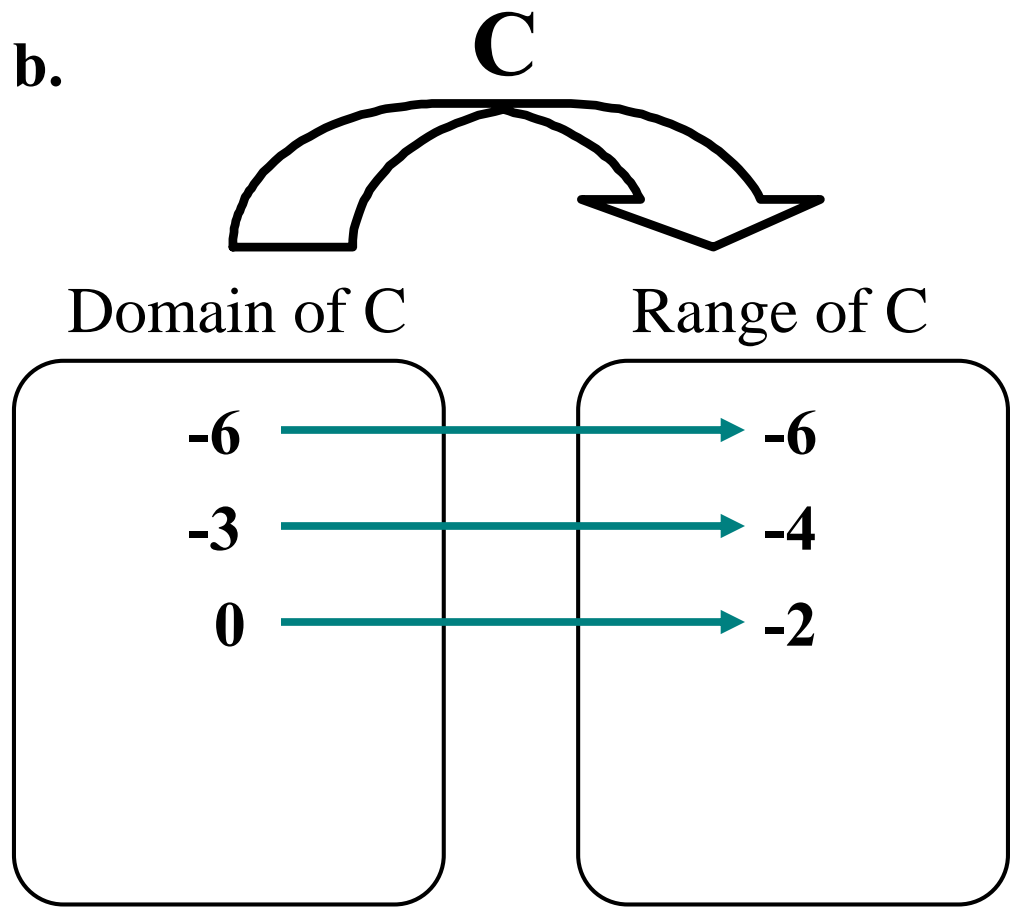

General Algebra II Unit 6 Class WS #1

Relation: A relation is a set of ordered pairs.

A relation is given using a graph in each problem.

(b) Complete the mapping diagram for the relation.

3. C = { (-6, -6) , (-3, -4) , (0, -2) , (3, 0) , (6, 2) }

Graph of C

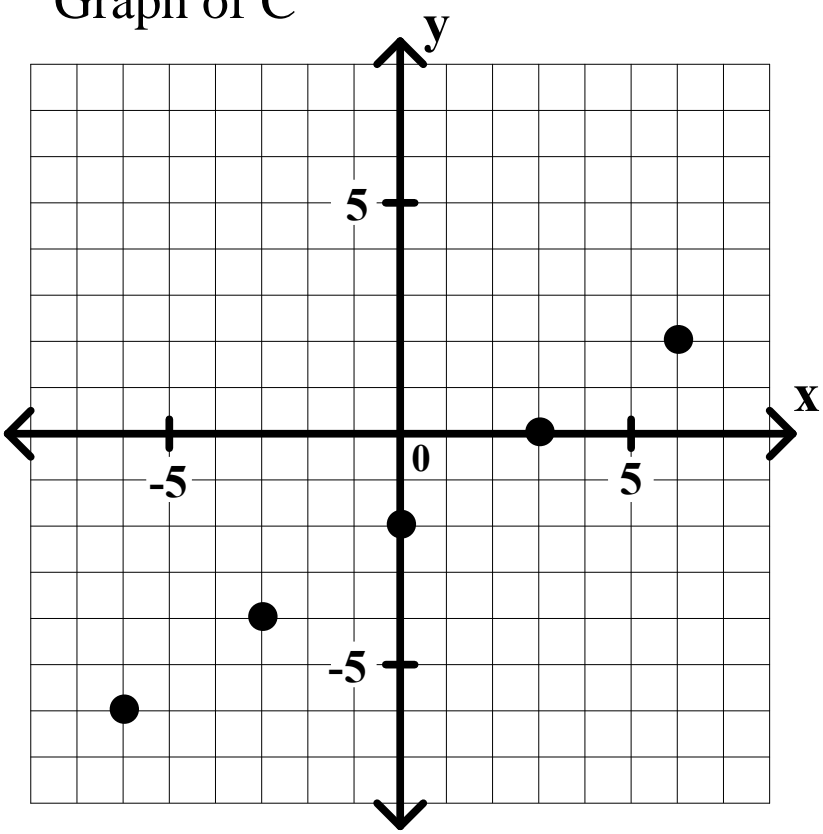

b.

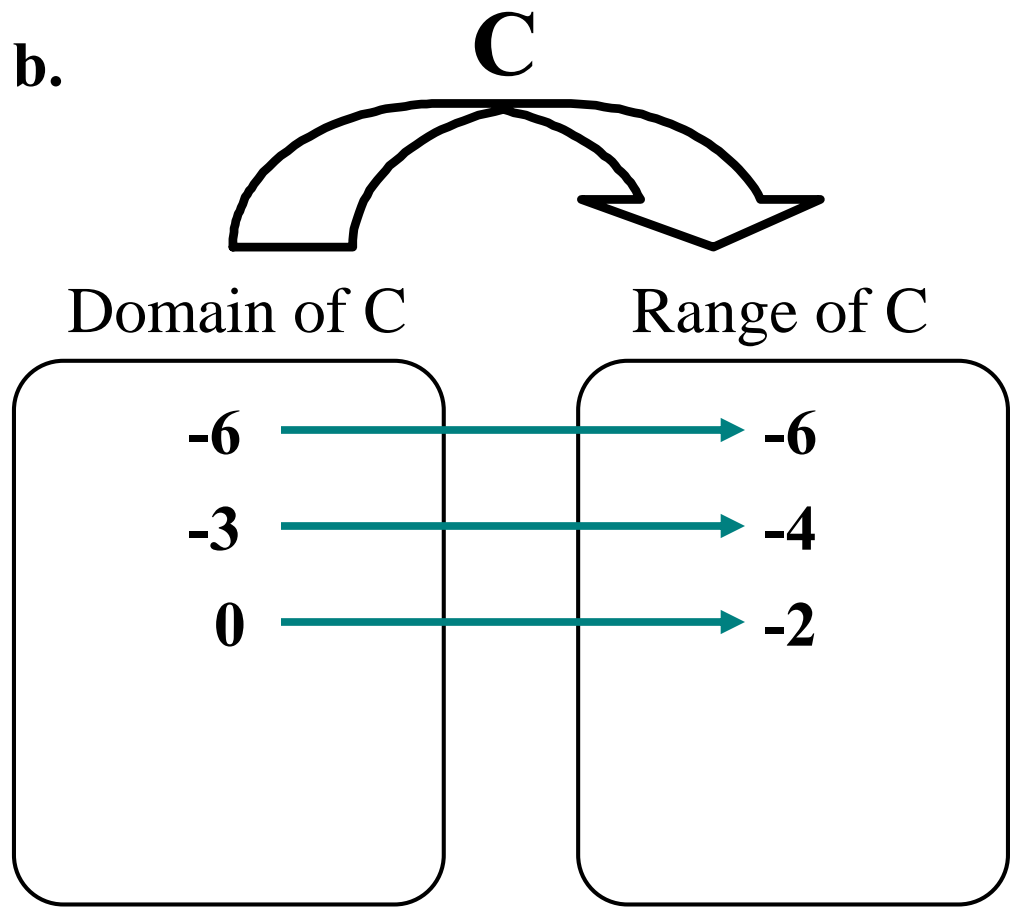

General Algebra II Unit 6 Class WS #1

Relation: A relation is a set of ordered pairs.

A relation is given using a graph in each problem.

(b) Complete the mapping diagram for the relation.

3. C = { (-6, -6) , (-3, -4) , (0, -2) , (3, 0) , (6, 2) }

Graph of C

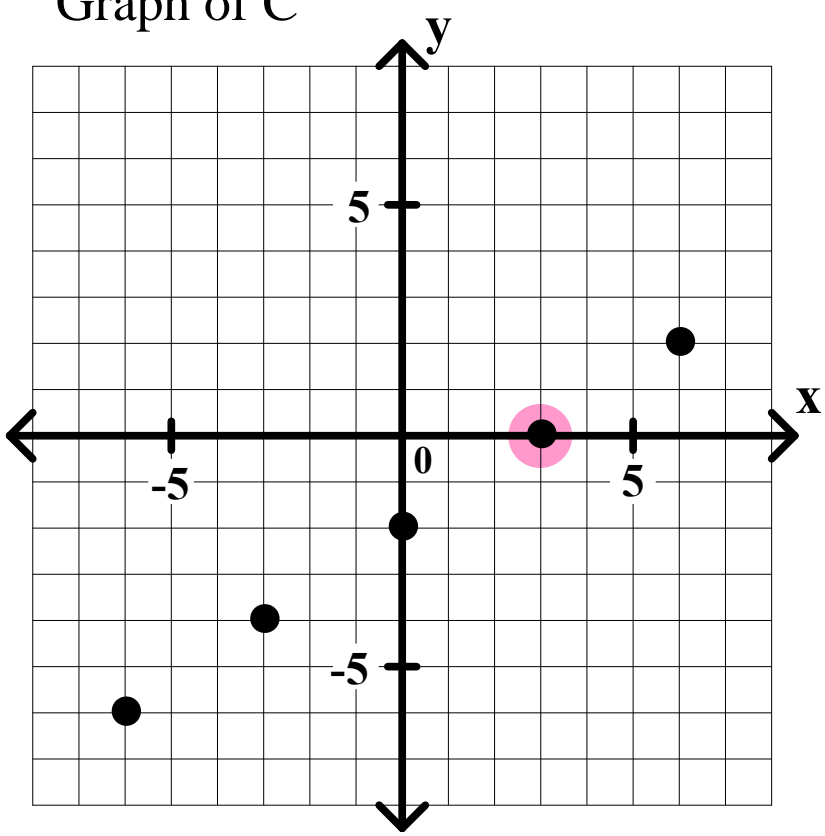

b.

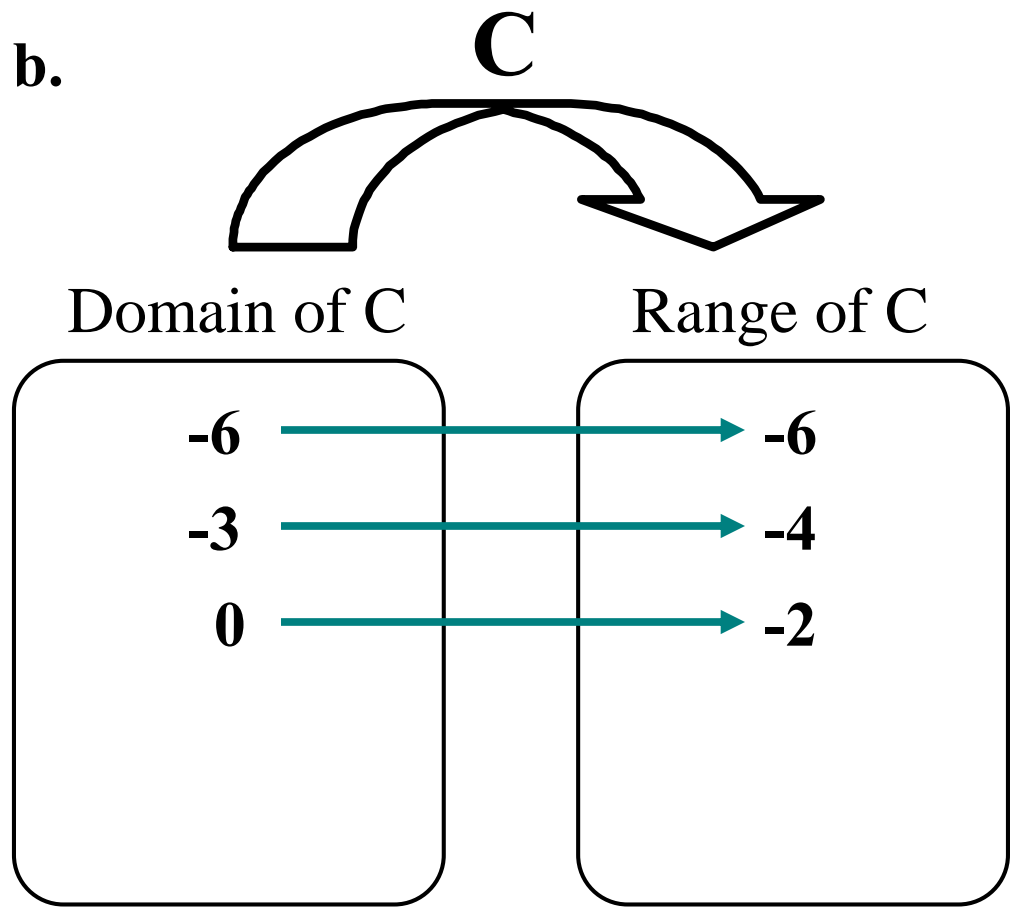

General Algebra II Unit 6 Class WS #1

Relation: A relation is a set of ordered pairs.

A relation is given using a graph in each problem.

(b) Complete the mapping diagram for the relation.

3. C = { (-6, -6) , (-3, -4) , (0, -2) , (3, 0) , (6, 2) }

Graph of C

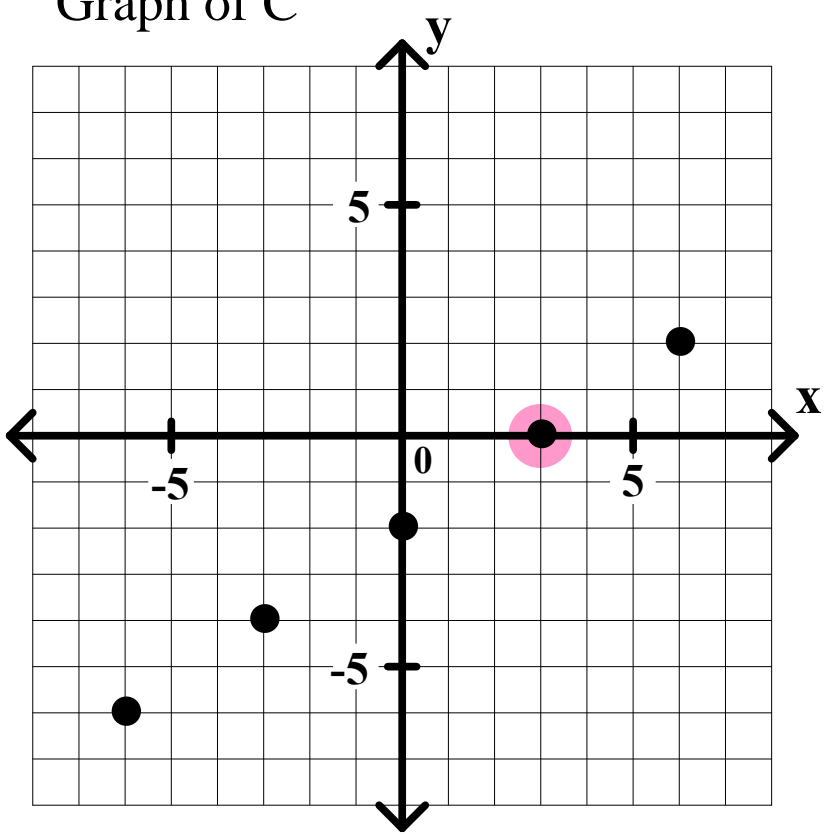

b.

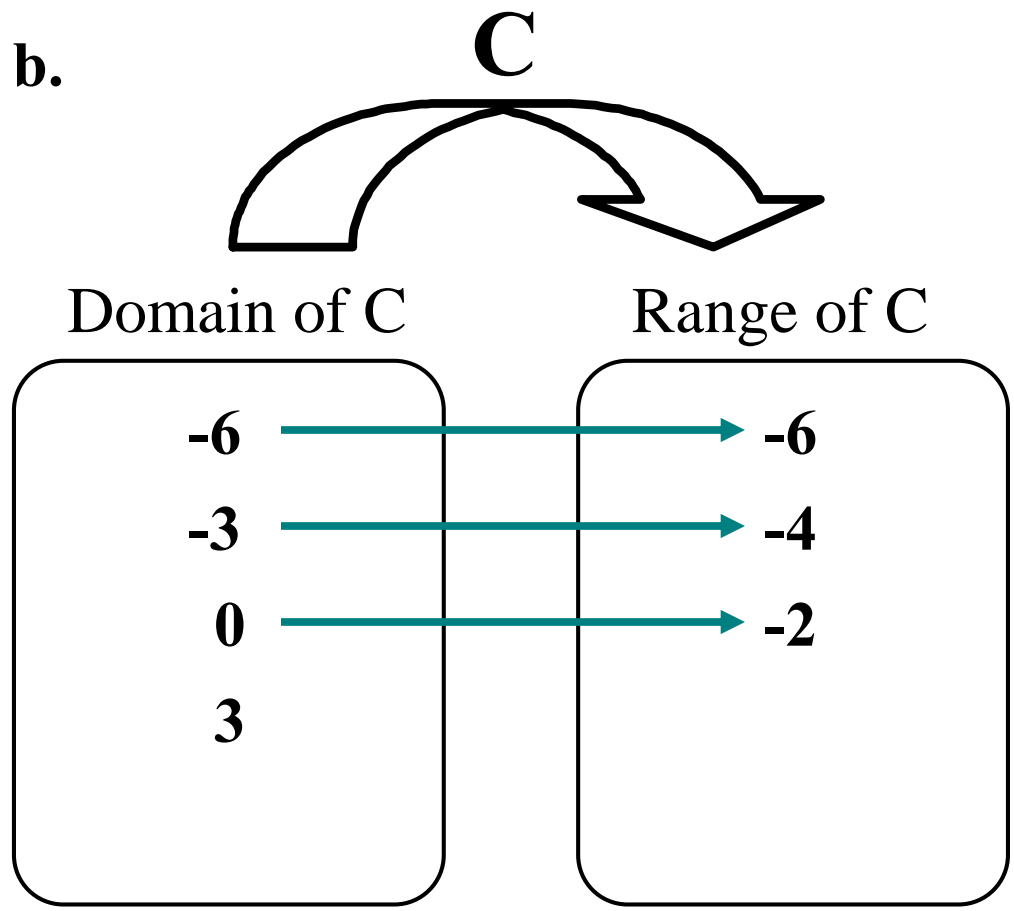

General Algebra II Unit 6 Class WS #1

Relation: A relation is a set of ordered pairs.

A relation is given using a graph in each problem.

(b) Complete the mapping diagram for the relation.

3. C = { (-6, -6) , (-3, -4) , (0, -2) , (3, 0) , (6, 2) }

Graph of C

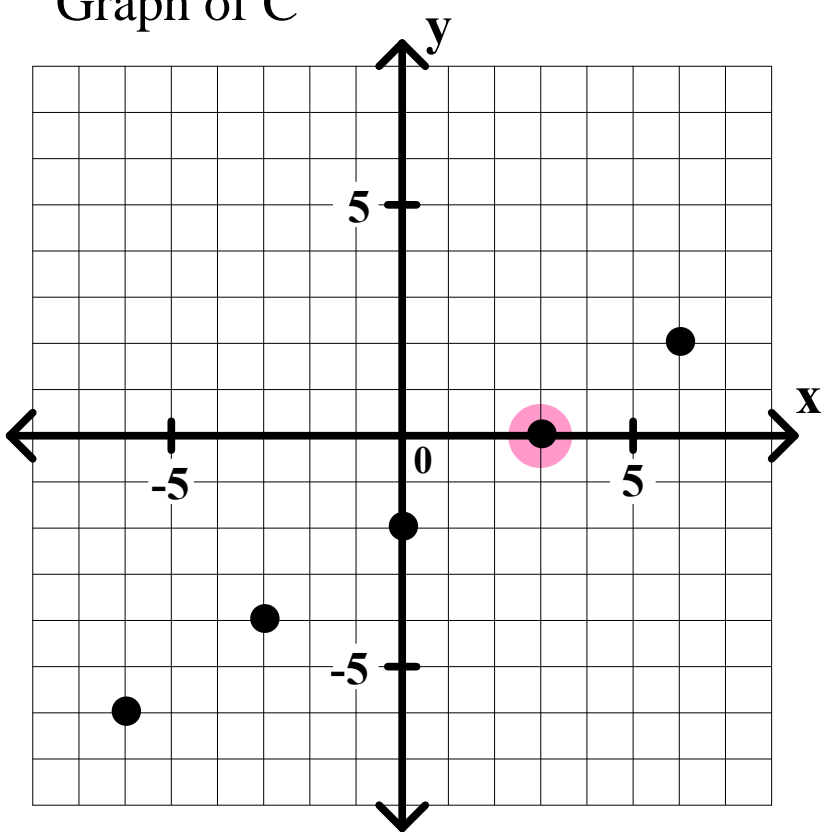

b.

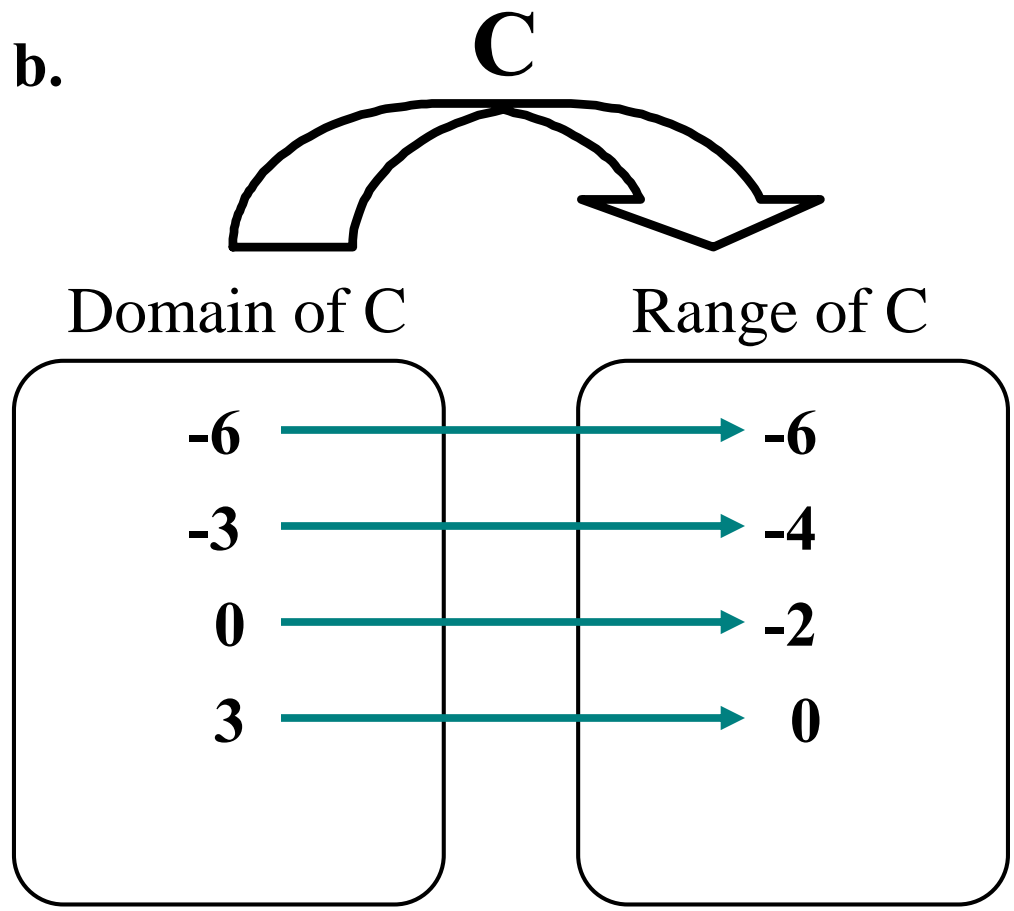

General Algebra II Unit 6 Class WS #1

Relation: A relation is a set of ordered pairs.

A relation is given using a graph in each problem.

(b) Complete the mapping diagram for the relation.

3. C = { (-6, -6) , (-3, -4) , (0, -2) , (3, 0) , (6, 2) }

Graph of C

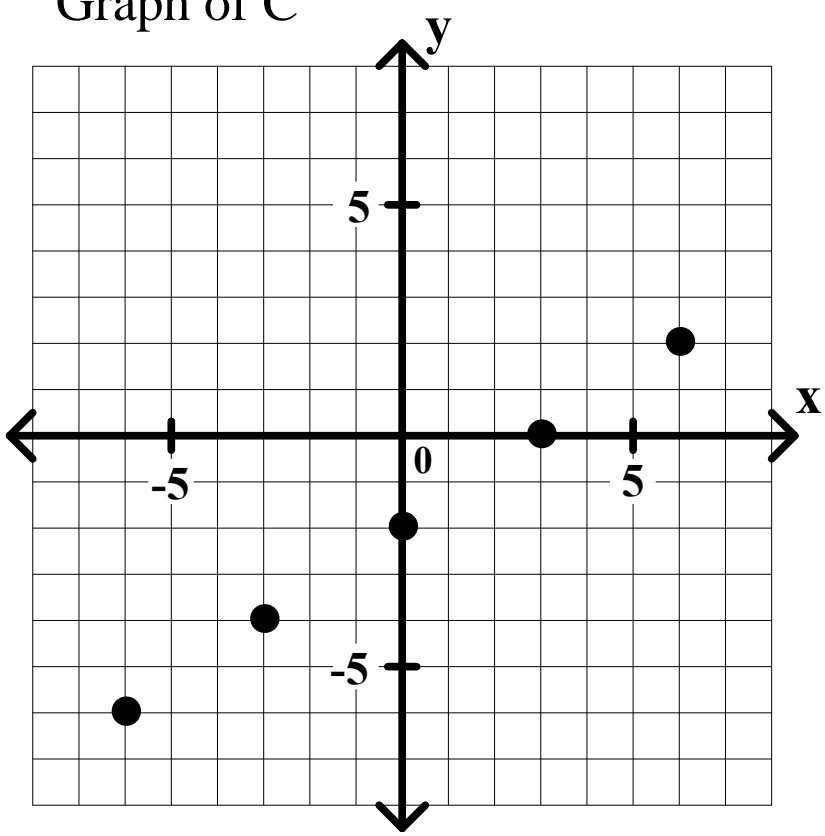

b.

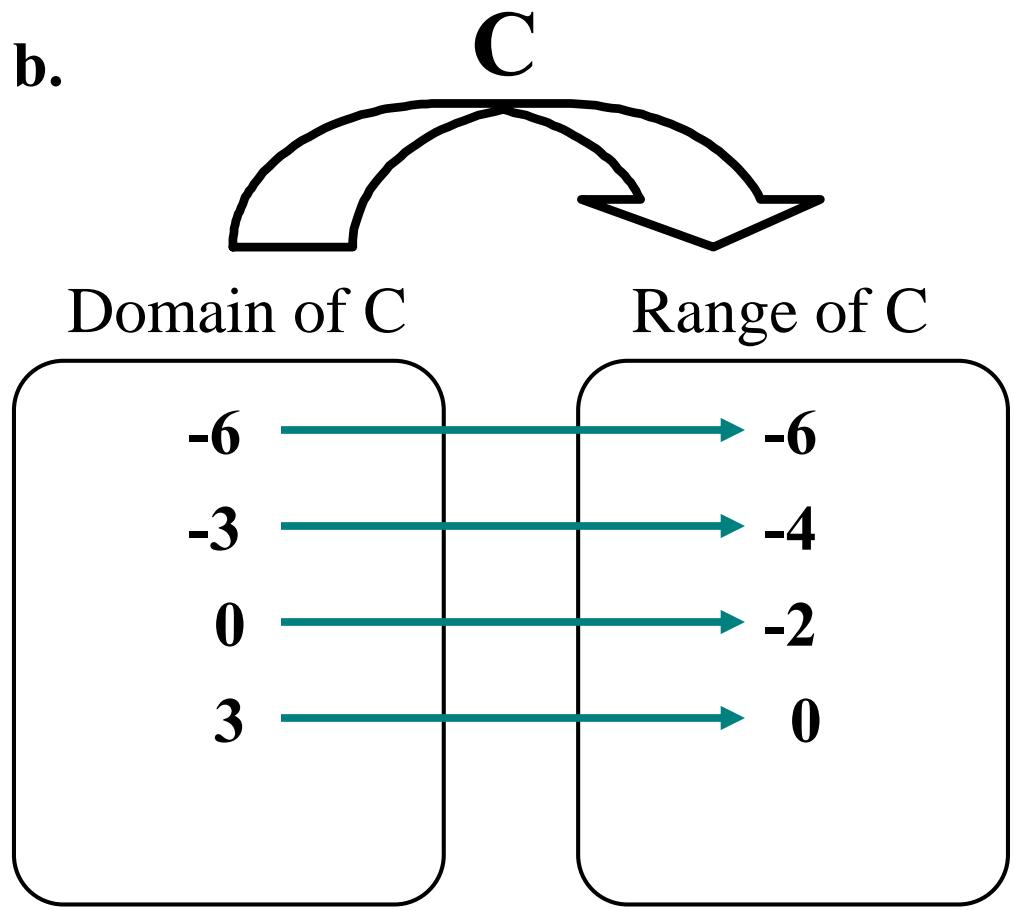

General Algebra II Unit 6 Class WS #1

Relation: A relation is a set of ordered pairs.

A relation is given using a graph in each problem.

(b) Complete the mapping diagram for the relation.

3. C = { (-6, -6) , (-3, -4) , (0, -2) , (3, 0) , (6, 2) }

Graph of C

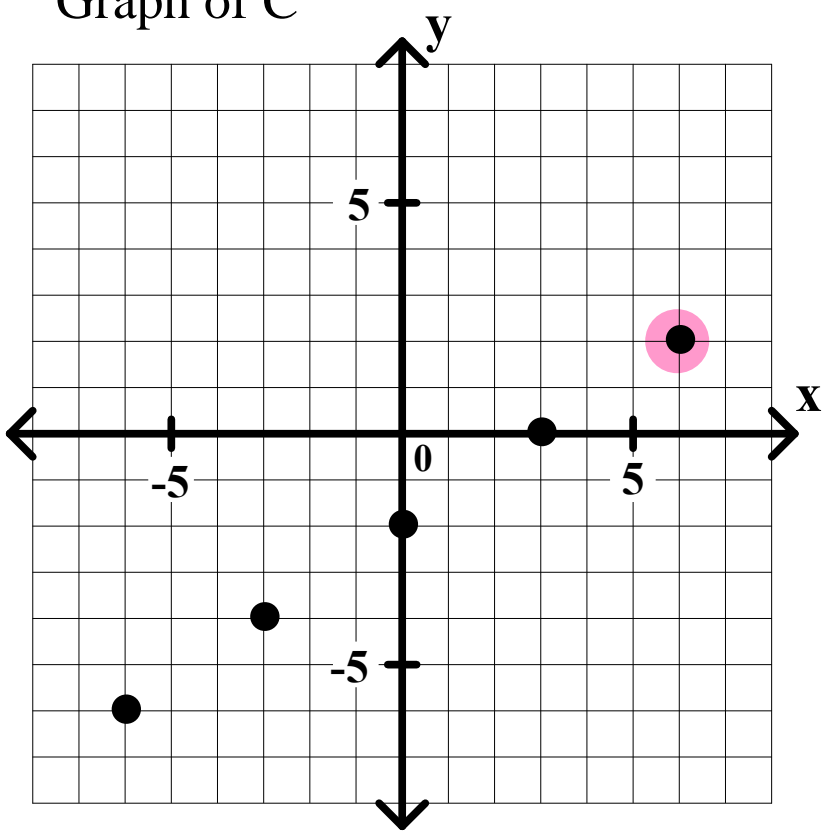

b.

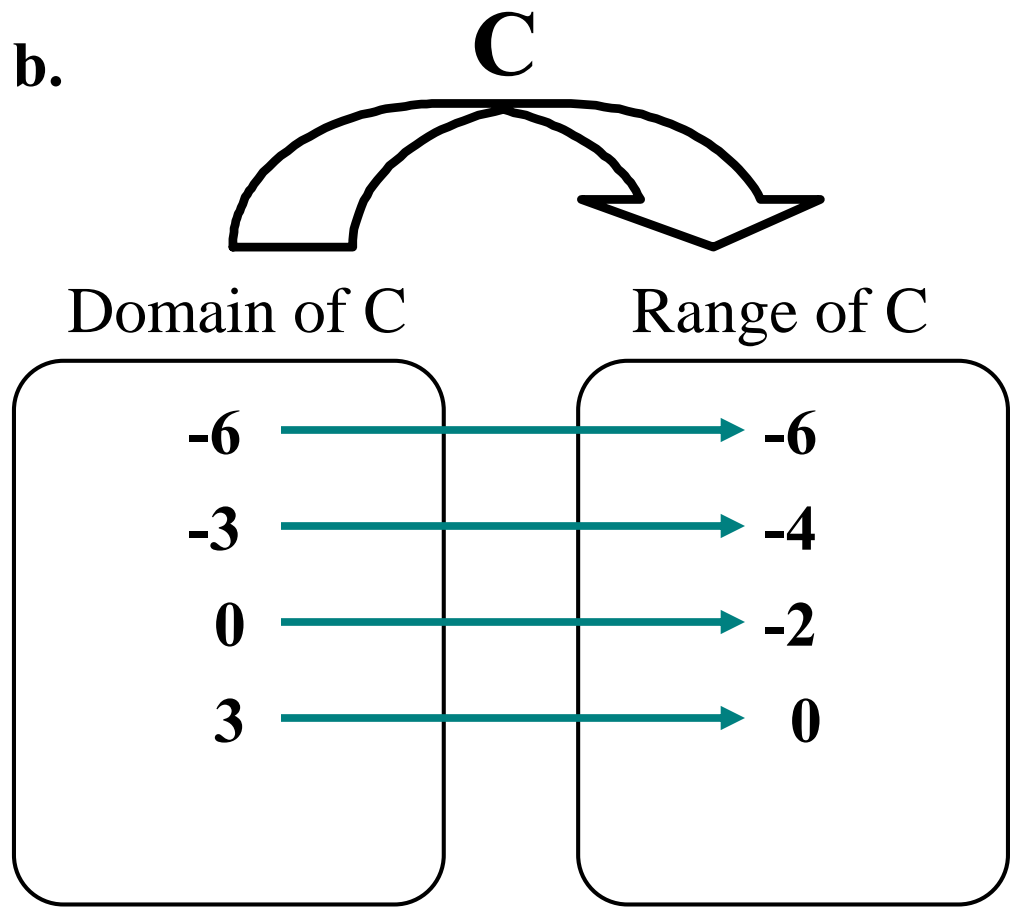

General Algebra II Unit 6 Class WS #1

Relation: A relation is a set of ordered pairs.

A relation is given using a graph in each problem.

(b) Complete the mapping diagram for the relation.

3. C = { (-6, -6) , (-3, -4) , (0, -2) , (3, 0) , (6, 2) }

Graph of C

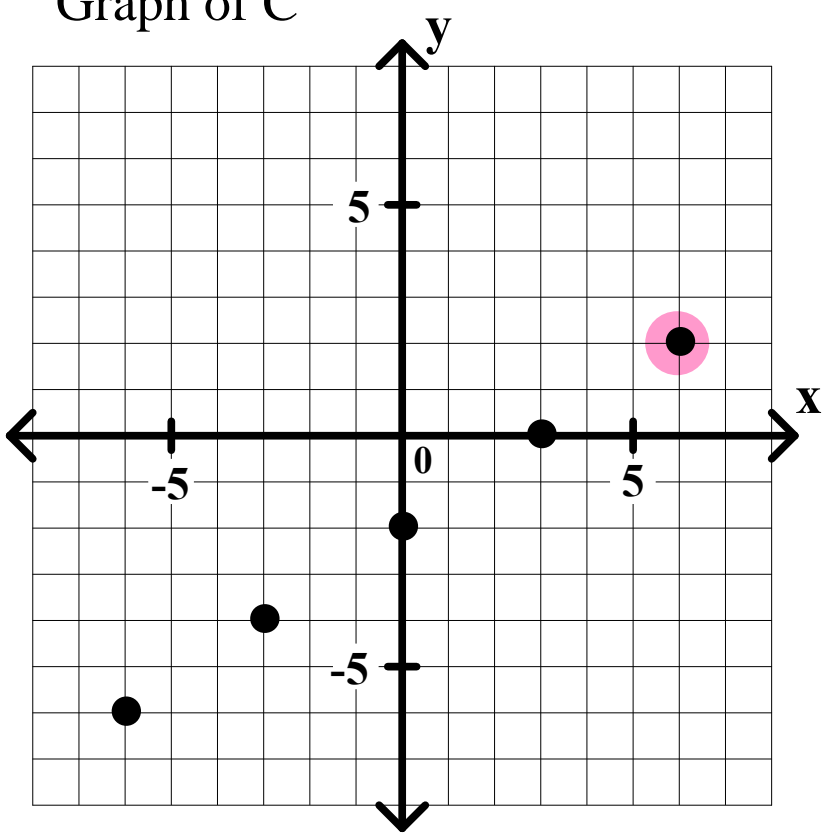

b.

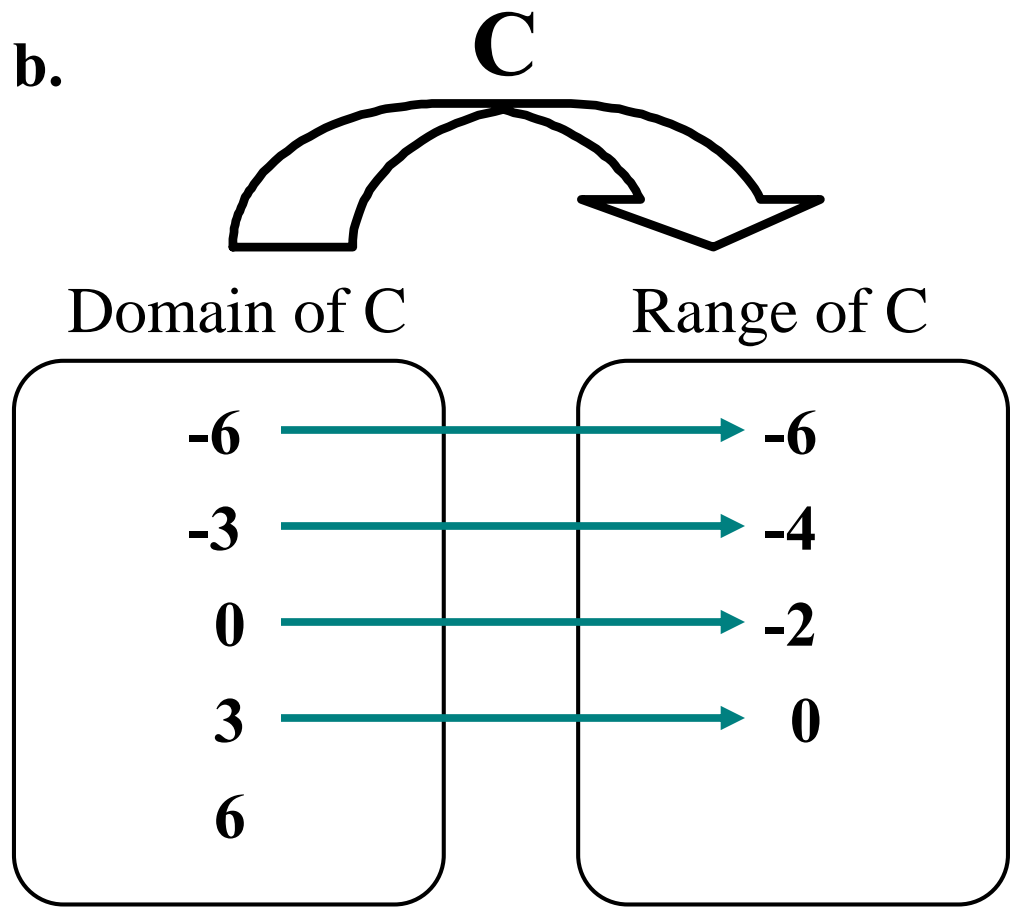

General Algebra II Unit 6 Class WS #1

Relation: A relation is a set of ordered pairs.

A relation is given using a graph in each problem.

(b) Complete the mapping diagram for the relation.

3. C = { (-6, -6) , (-3, -4) , (0, -2) , (3, 0) , (6, 2) }

Graph of C

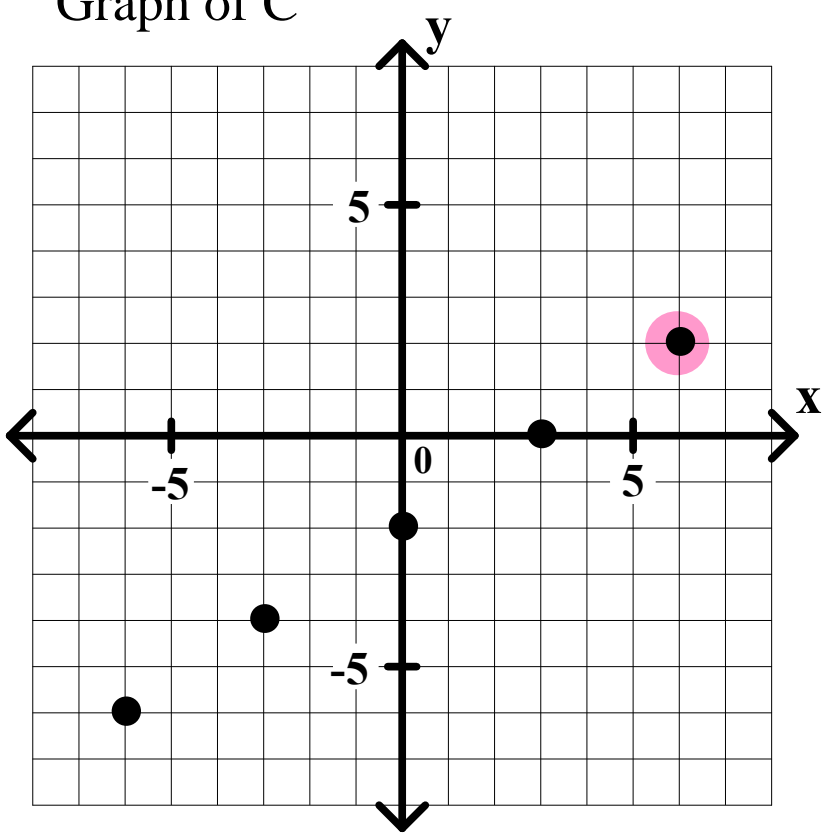

b.

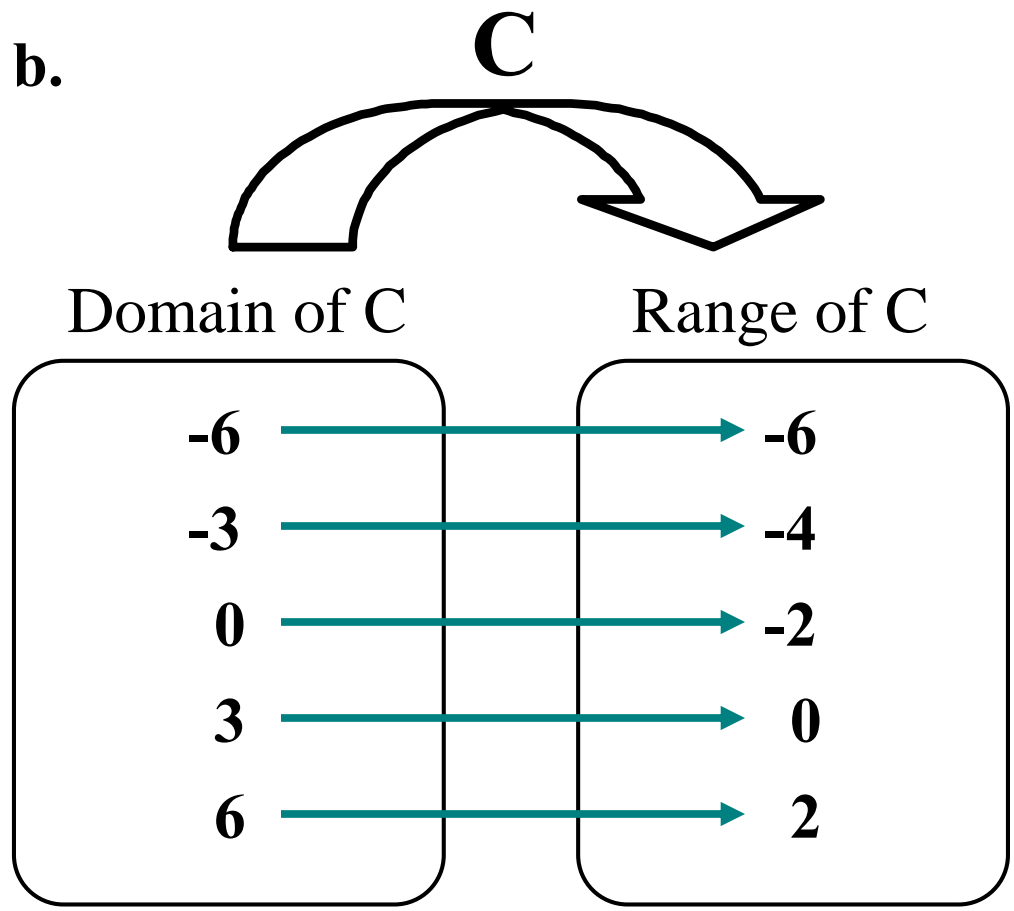

General Algebra II Unit 6 Class WS #1

Relation: A relation is a set of ordered pairs.

A relation is given using a graph in each problem.

(b) Complete the mapping diagram for the relation.

3. C = { (-6, -6) , (-3, -4) , (0, -2) , (3, 0) , (6, 2) }

Graph of C

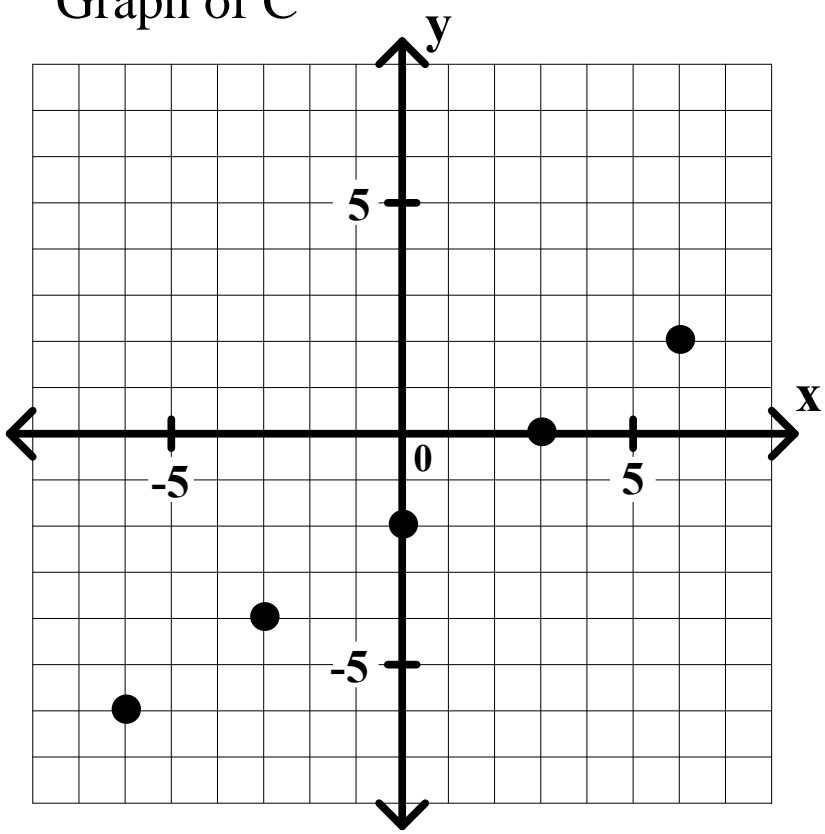

b.

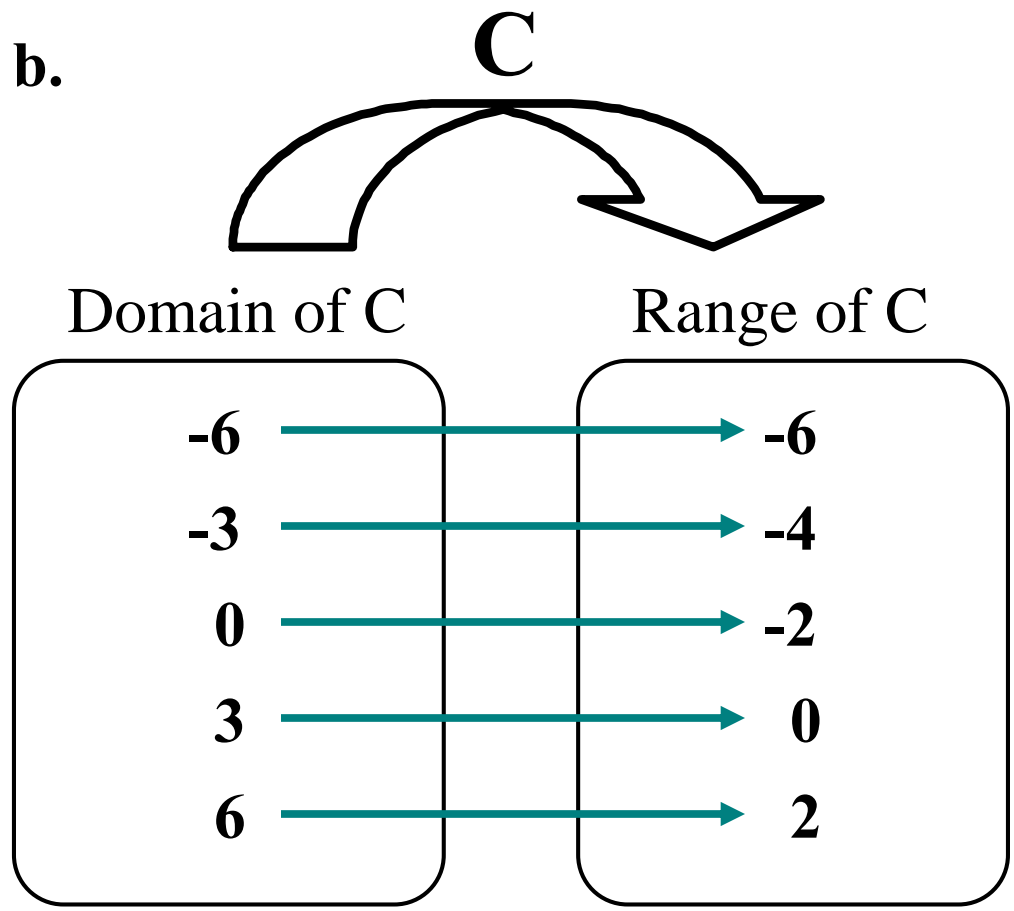

Relation: A relation is a set of ordered pairs.

A relation is given using a graph in each problem.

(a) Describe the relation using the listing method.

General Algebra II Unit 6 Class WS #1

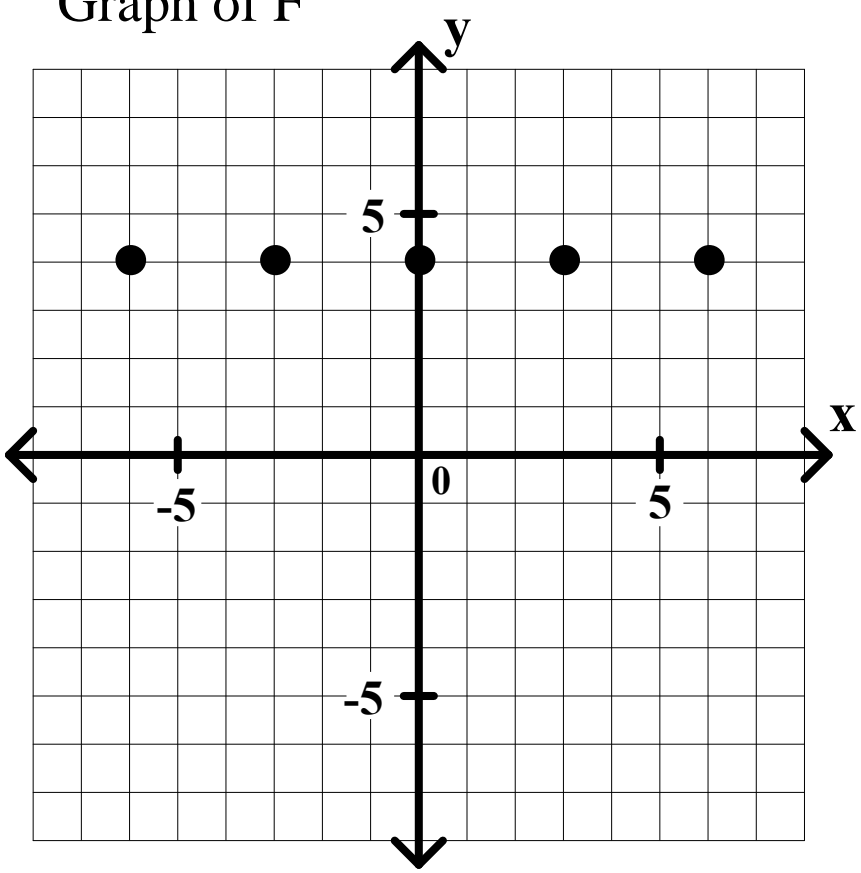

Graph of F

Relation: A relation is a set of ordered pairs.

A relation is given using a graph in each problem.

(a) Describe the relation using the listing method.

General Algebra II Unit 6 Class WS #1

Relation: A relation is a set of ordered pairs.

A relation is given using a graph in each problem.

(a) Describe the relation using the listing method.

4. _____

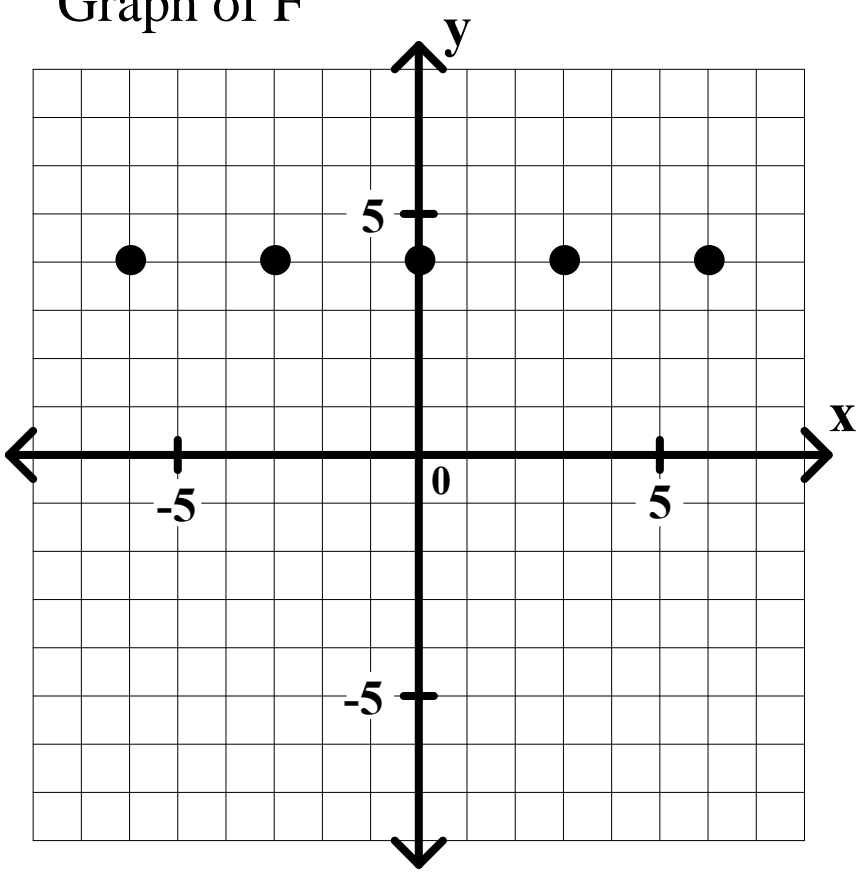

Graph of F

Relation: A relation is a set of ordered pairs.

A relation is given using a graph in each problem.

(a) Describe the relation using the listing method.

4. F = _____

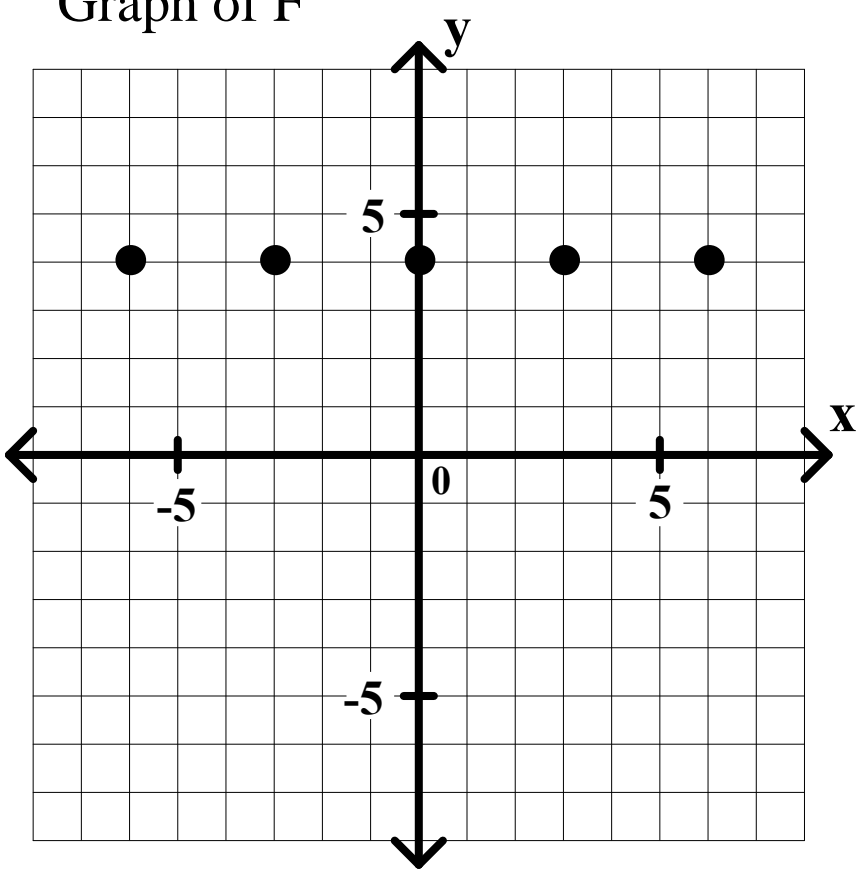

Graph of F

Relation: A relation is a set of ordered pairs.

A relation is given using a graph in each problem.

(a) Describe the relation using the listing method.

4. F = { _____

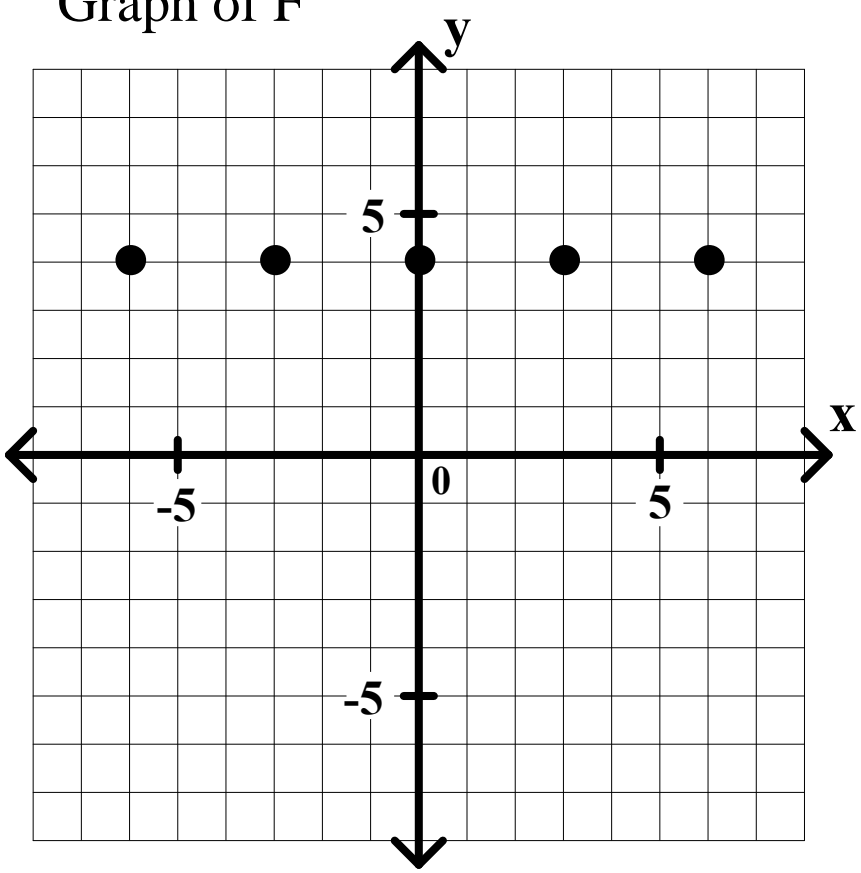

Graph of F

General Algebra II Unit 6 Class WS #1

Relation: A relation is a set of ordered pairs.

A relation is given using a graph in each problem.

(a) Describe the relation using the listing method.

4. F = { _____

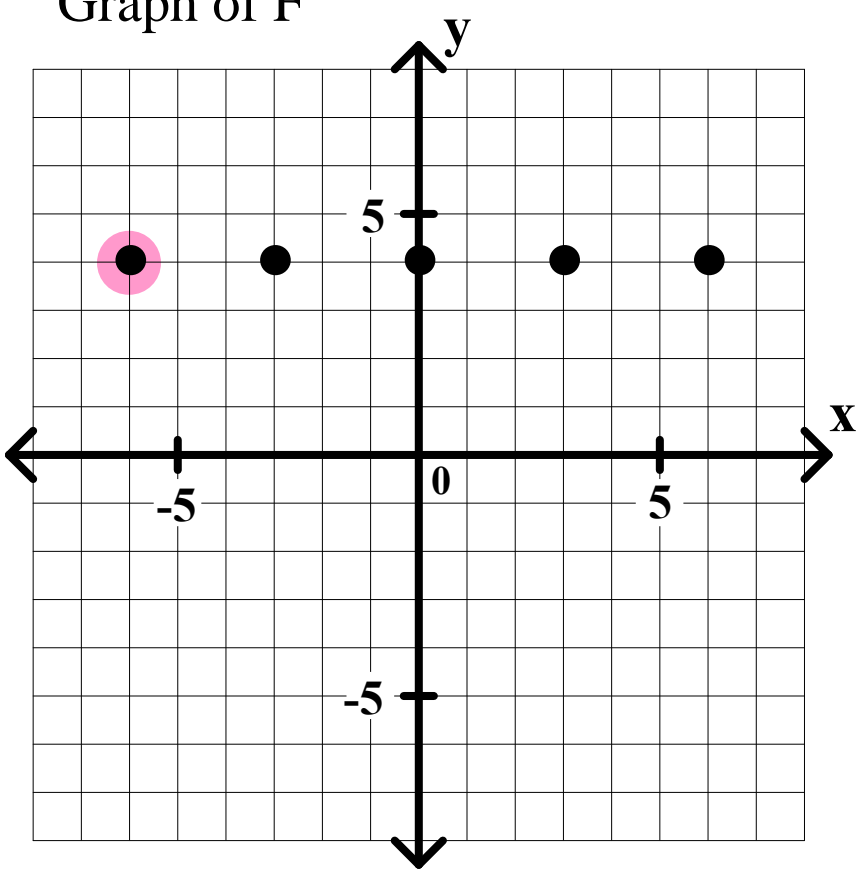

Graph of F

General Algebra II Unit 6 Class WS #1

Relation: A relation is a set of ordered pairs.

A relation is given using a graph in each problem.

(a) Describe the relation using the listing method.

4.

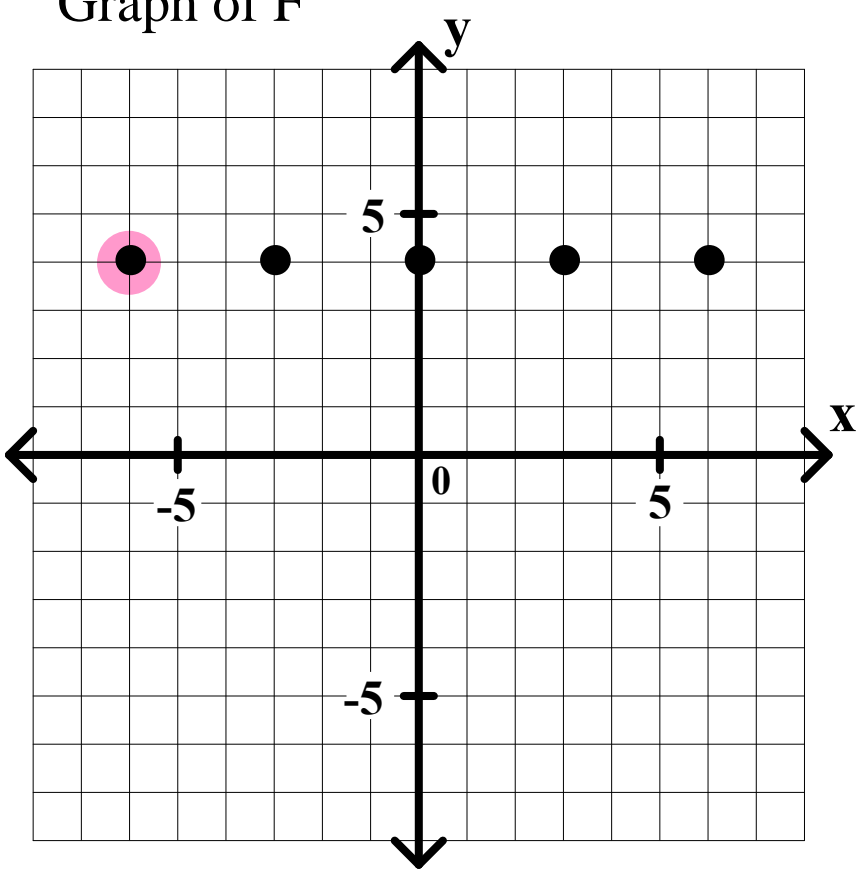

Graph of F

F = { (-6

General Algebra II Unit 6 Class WS #1

Relation: A relation is a set of ordered pairs.

A relation is given using a graph in each problem.

(a) Describe the relation using the listing method.

4.

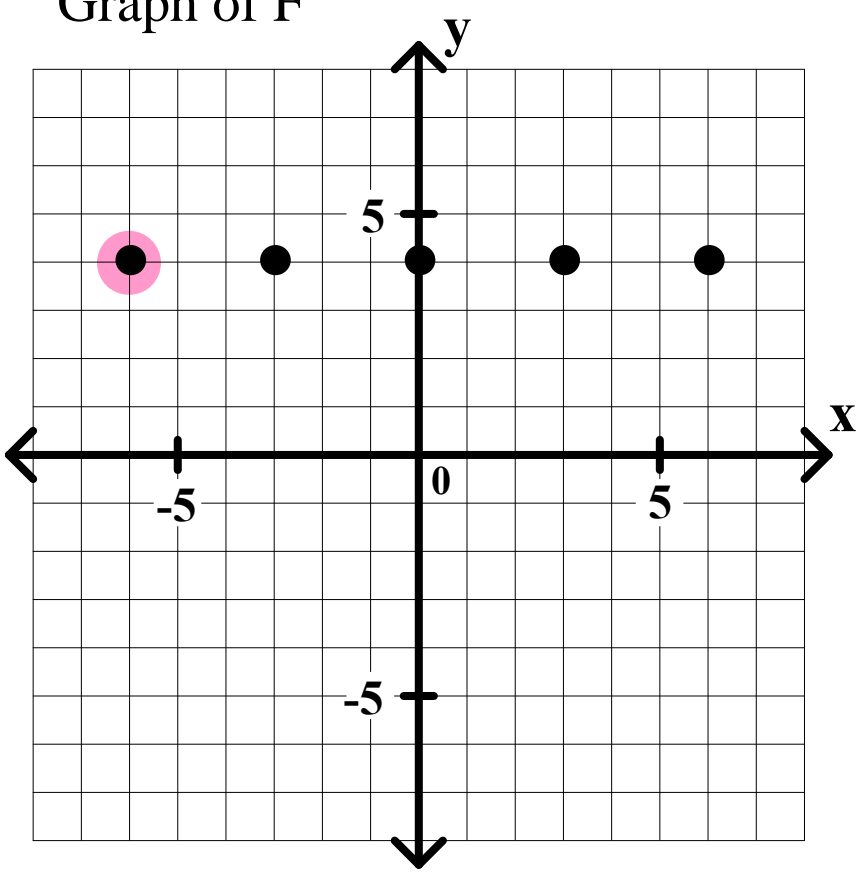

Graph of F

F = { (-6, 4)

General Algebra II Unit 6 Class WS #1

Relation: A relation is a set of ordered pairs.

A relation is given using a graph in each problem.

(a) Describe the relation using the listing method.

4.

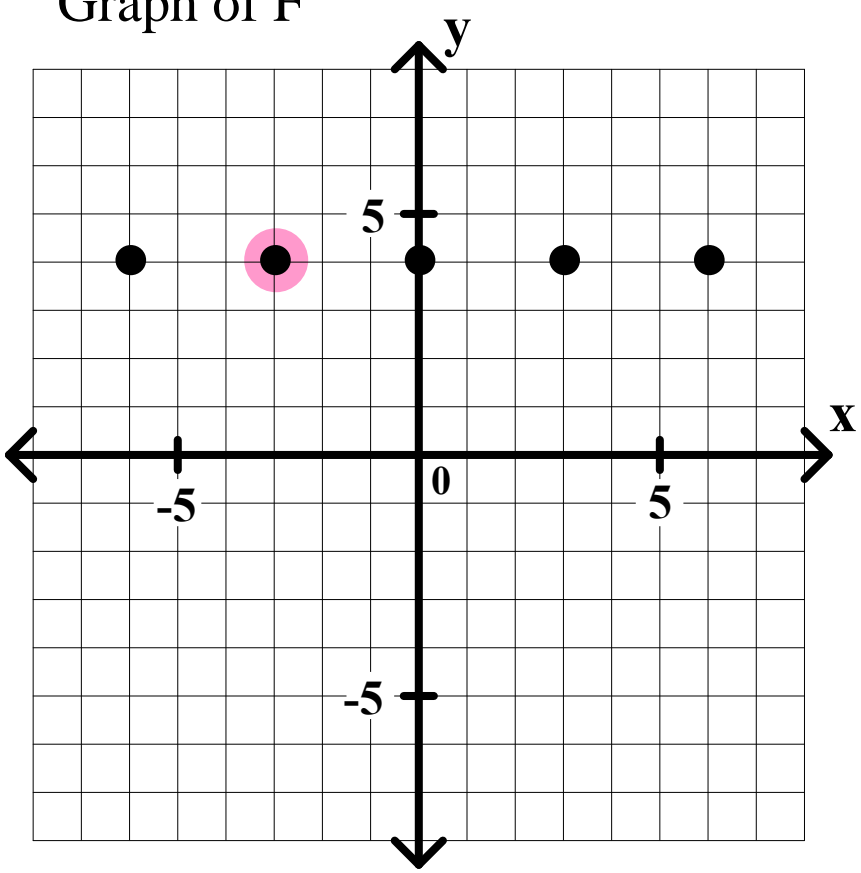

Graph of F

F = { (-6, 4)

General Algebra II Unit 6 Class WS #1

Relation: A relation is a set of ordered pairs.

A relation is given using a graph in each problem.

(a) Describe the relation using the listing method.

4.

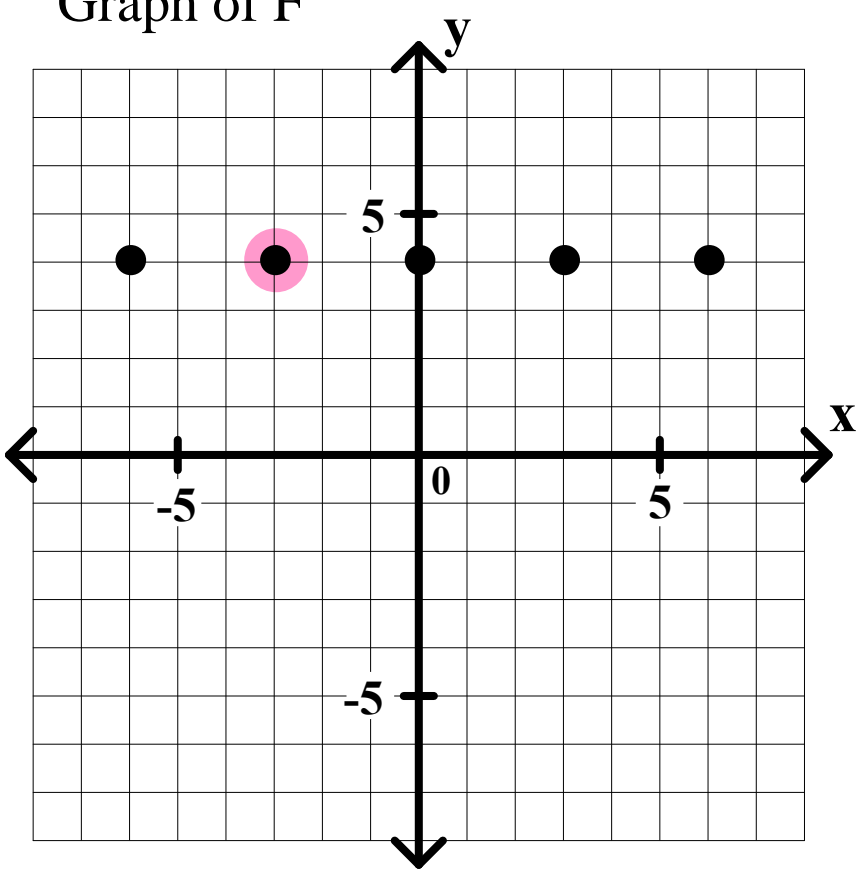

Graph of F

F = { (-6, 4) , _____

General Algebra II Unit 6 Class WS #1

Relation: A relation is a set of ordered pairs.

A relation is given using a graph in each problem.

(a) Describe the relation using the listing method.

4.

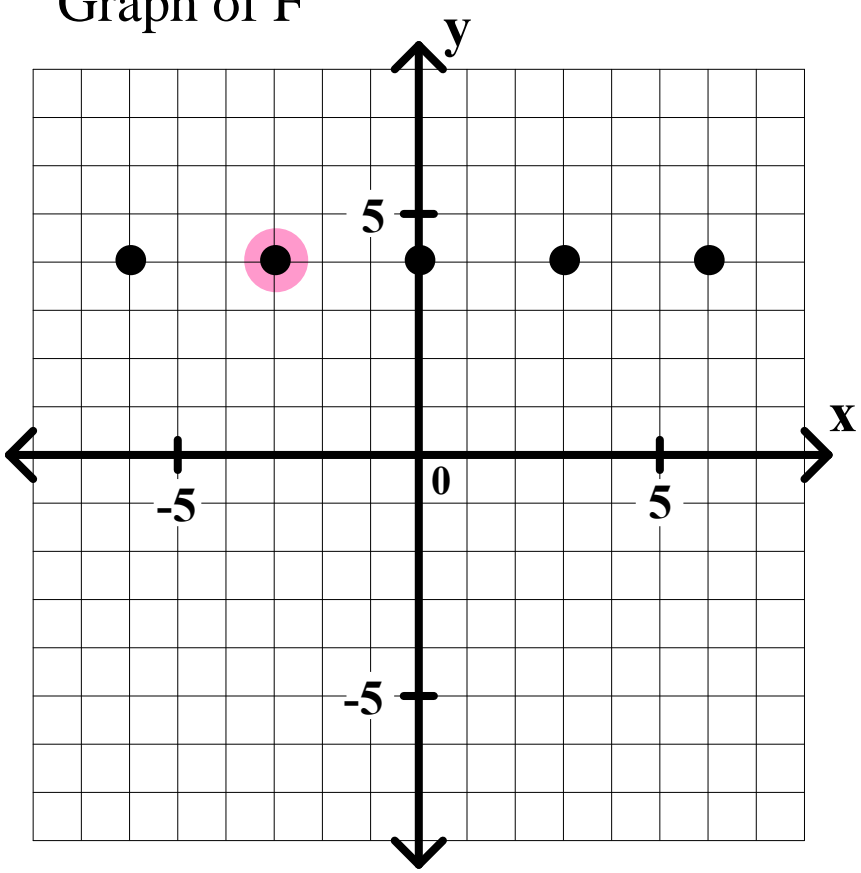

Graph of F

F = { (-6, 4) , (-3, _____

General Algebra II Unit 6 Class WS #1

Relation: A relation is a set of ordered pairs.

A relation is given using a graph in each problem.

(a) Describe the relation using the listing method.

4.

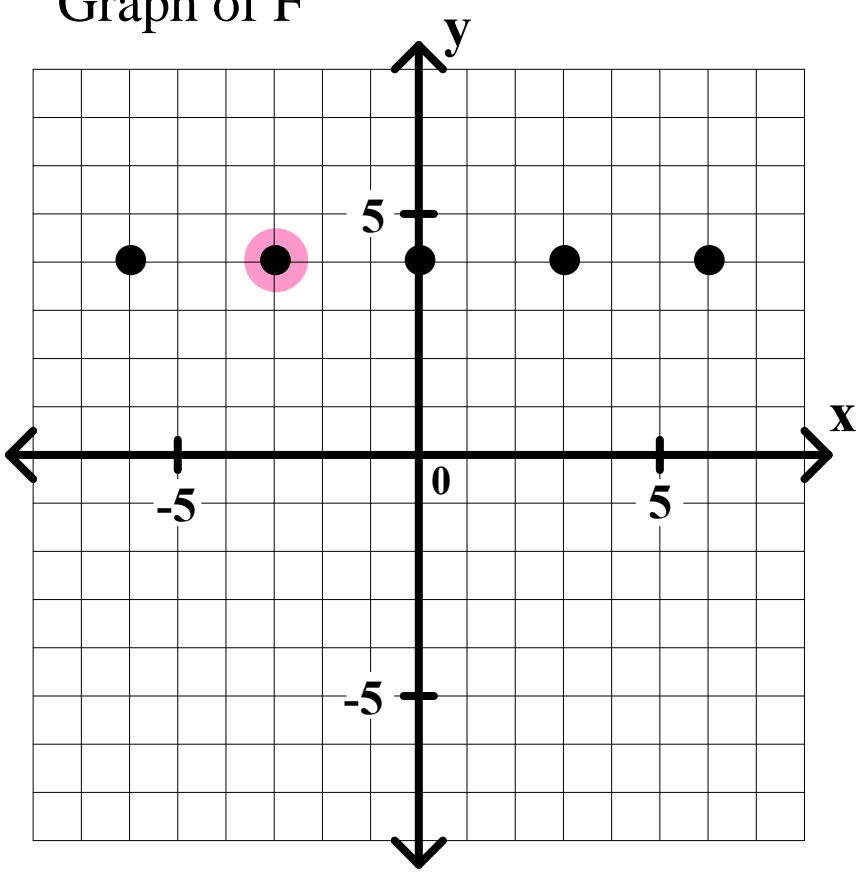

Graph of F

F = { (-6, 4) , (-3, 4)

General Algebra II Unit 6 Class WS #1

Relation: A relation is a set of ordered pairs.

A relation is given using a graph in each problem.

(a) Describe the relation using the listing method.

4.

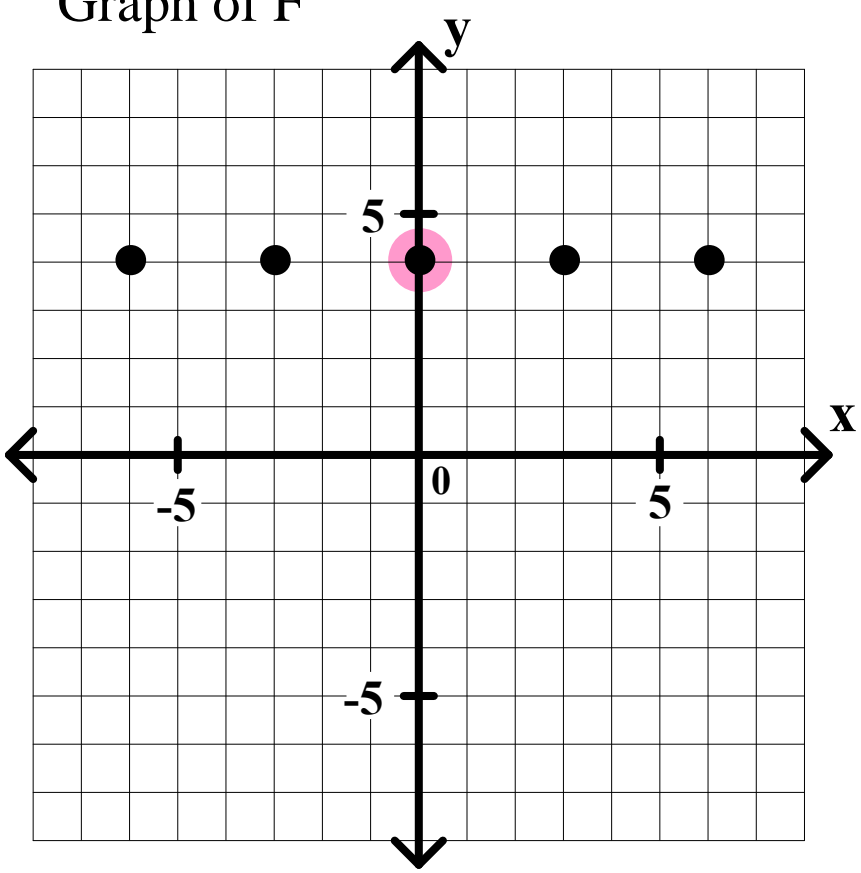

Graph of F

F = { (-6, 4) , (-3, 4)

General Algebra II Unit 6 Class WS #1

Relation: A relation is a set of ordered pairs.

A relation is given using a graph in each problem.

(a) Describe the relation using the listing method.

4.

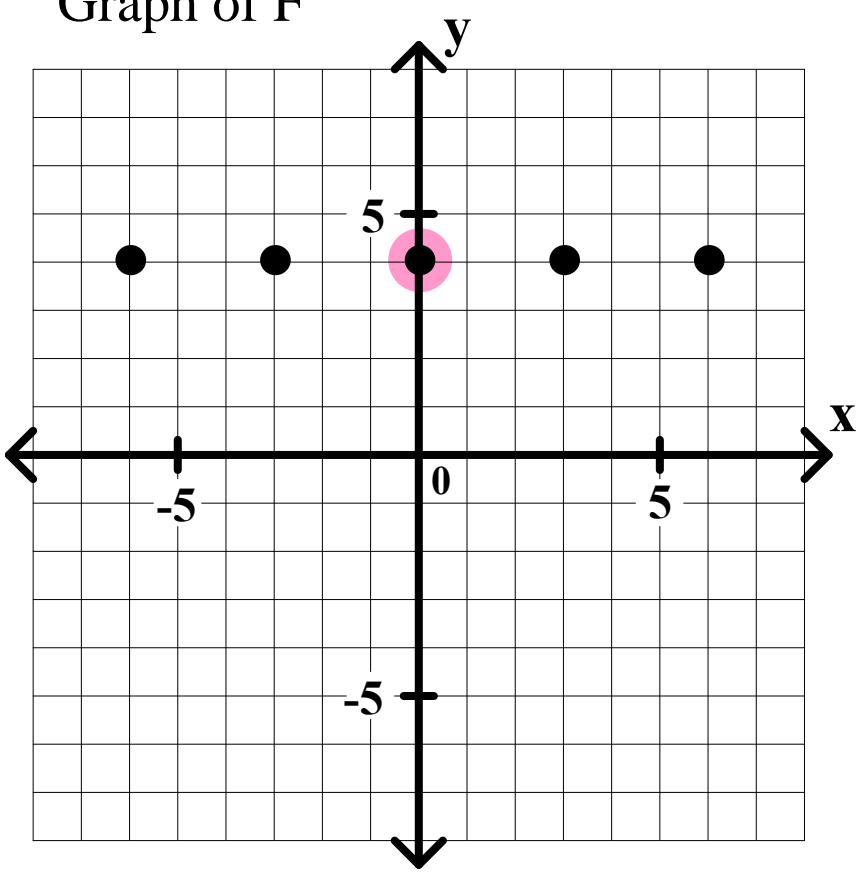

Graph of F

F = { (-6, 4) , (-3, 4) , _____

General Algebra II Unit 6 Class WS #1

Relation: A relation is a set of ordered pairs.

A relation is given using a graph in each problem.

(a) Describe the relation using the listing method.

4.

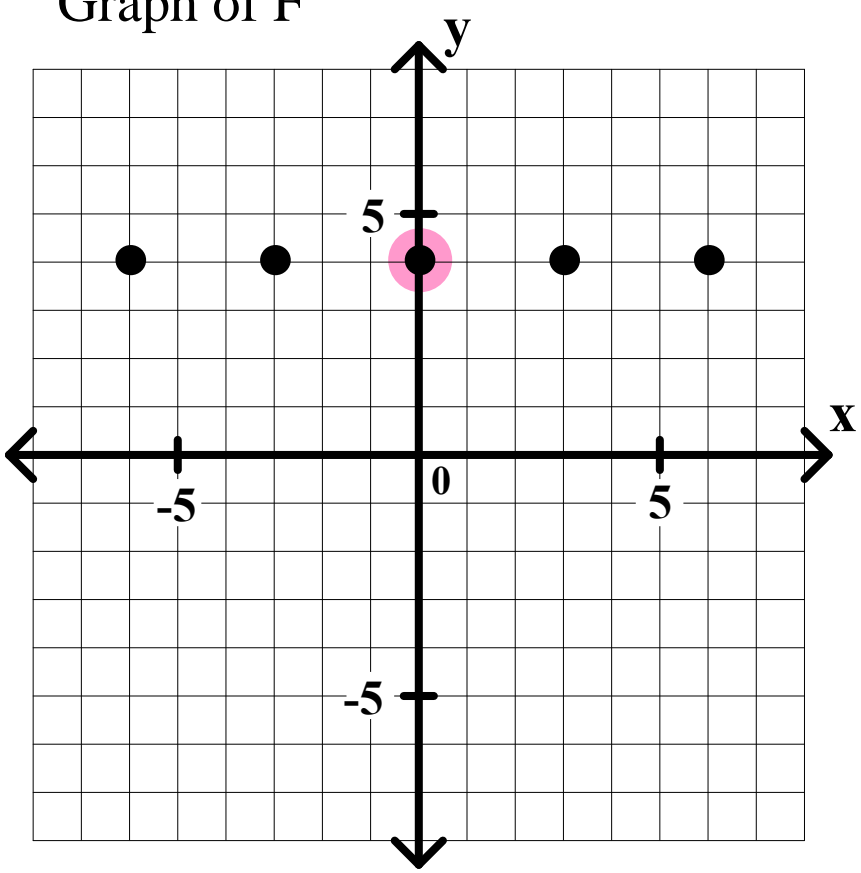

Graph of F

F = { (-6, 4) , (-3, 4) , (0,

General Algebra II Unit 6 Class WS #1

Relation: A relation is a set of ordered pairs.

A relation is given using a graph in each problem.

(a) Describe the relation using the listing method.

4.

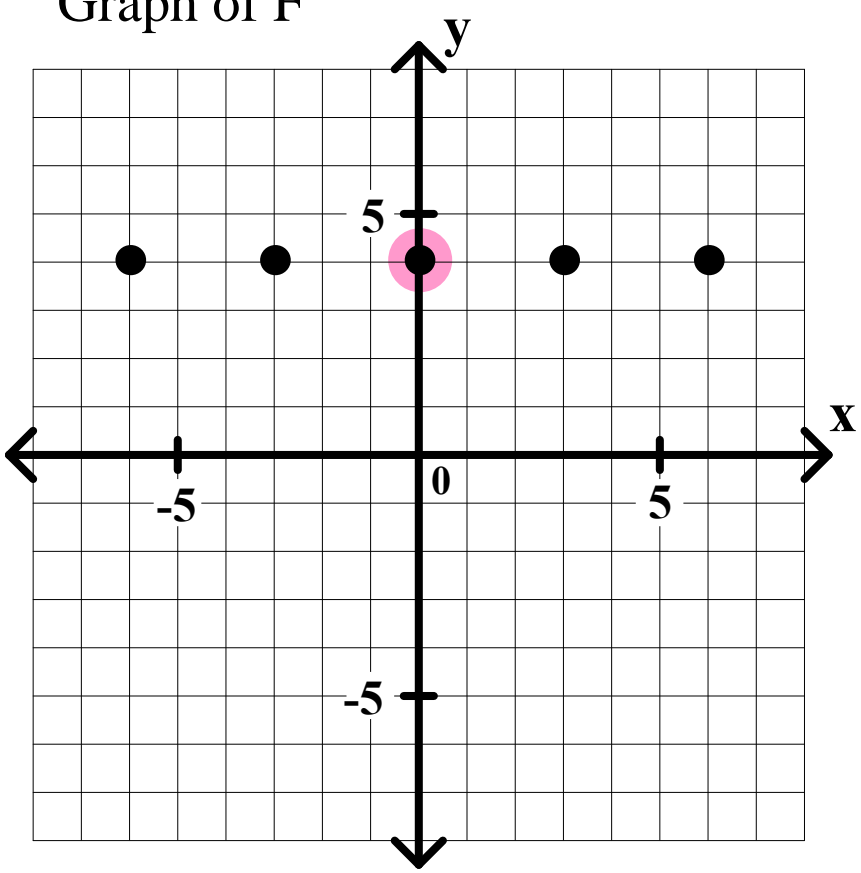

Graph of F

F = { (-6, 4) , (-3, 4) , (0, 4)

General Algebra II Unit 6 Class WS #1

Relation: A relation is a set of ordered pairs.

A relation is given using a graph in each problem.

(a) Describe the relation using the listing method.

4.

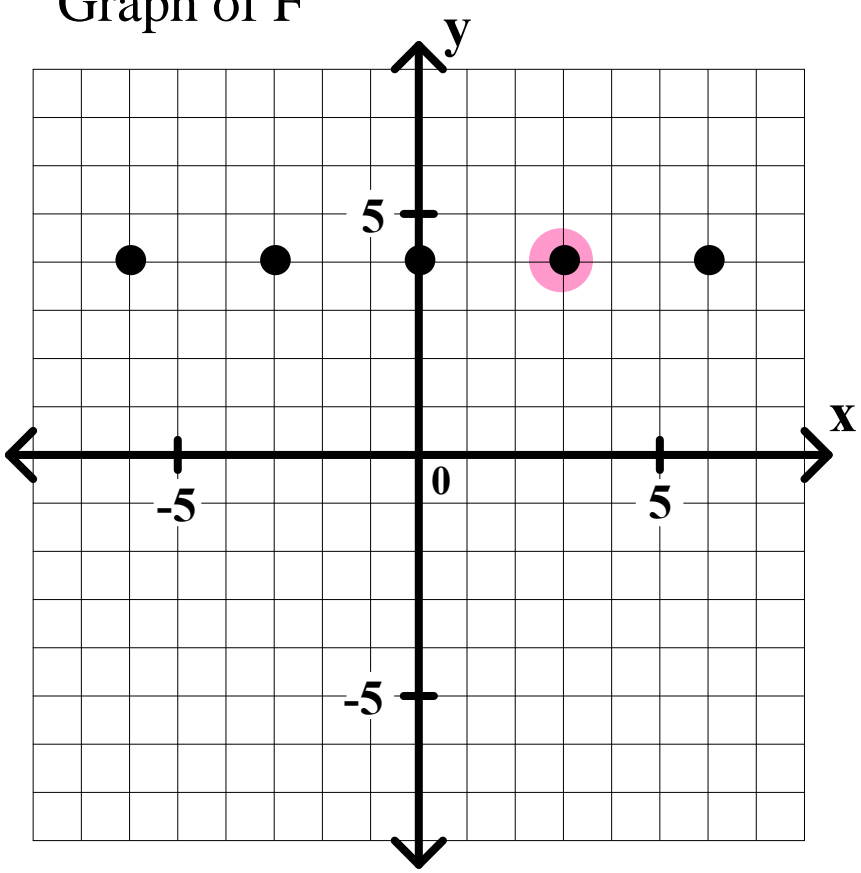

Graph of F

F = { (-6, 4) , (-3, 4) , (0, 4)

General Algebra II Unit 6 Class WS #1

Relation: A relation is a set of ordered pairs.

A relation is given using a graph in each problem.

(a) Describe the relation using the listing method.

4.

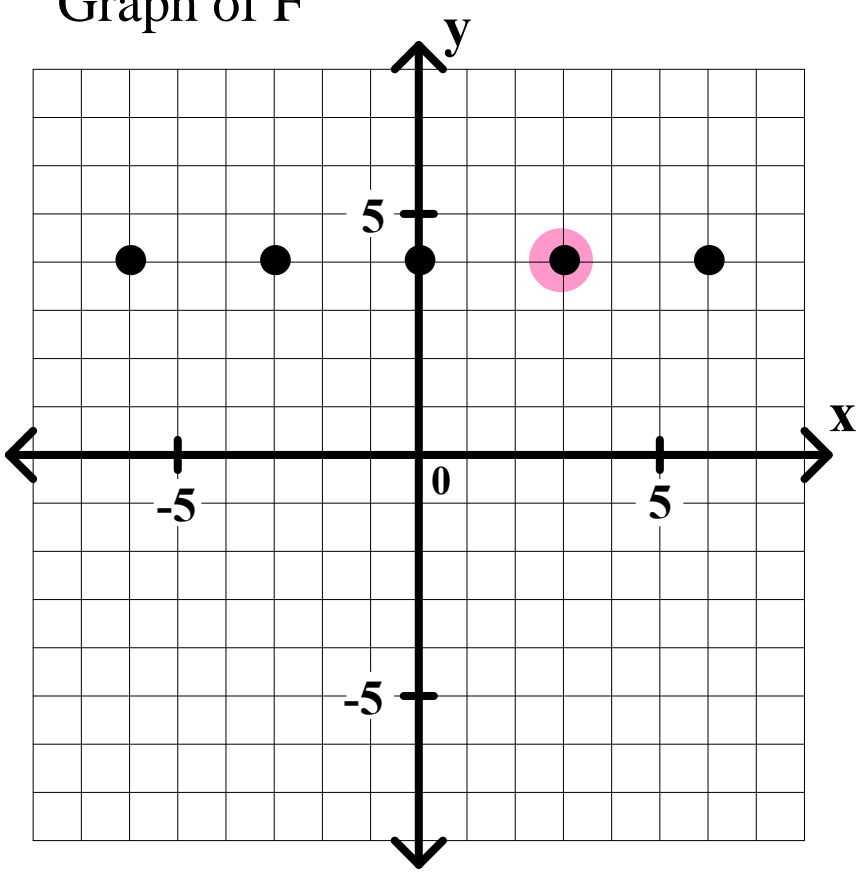

Graph of F

F = { (-6, 4) , (-3, 4) , (0, 4) ,

General Algebra II Unit 6 Class WS #1

Relation: A relation is a set of ordered pairs.

A relation is given using a graph in each problem.

(a) Describe the relation using the listing method.

4.

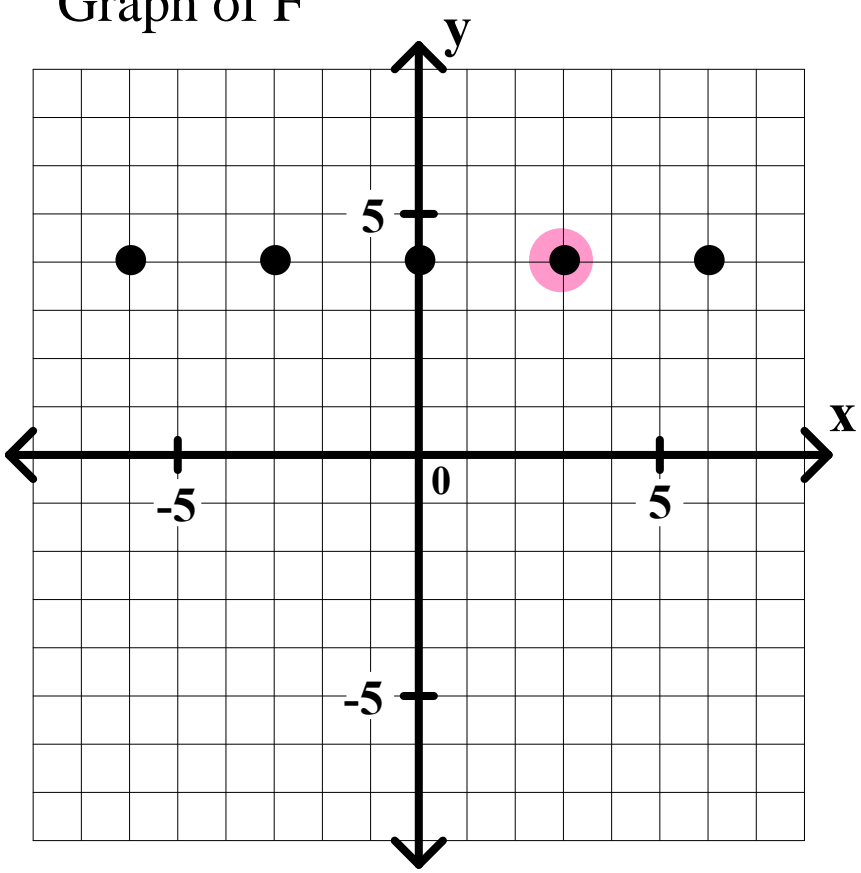

Graph of F

F = { (-6, 4) , (-3, 4) , (0, 4) , (3,

General Algebra II Unit 6 Class WS #1

Relation: A relation is a set of ordered pairs.

A relation is given using a graph in each problem.

(a) Describe the relation using the listing method.

4.

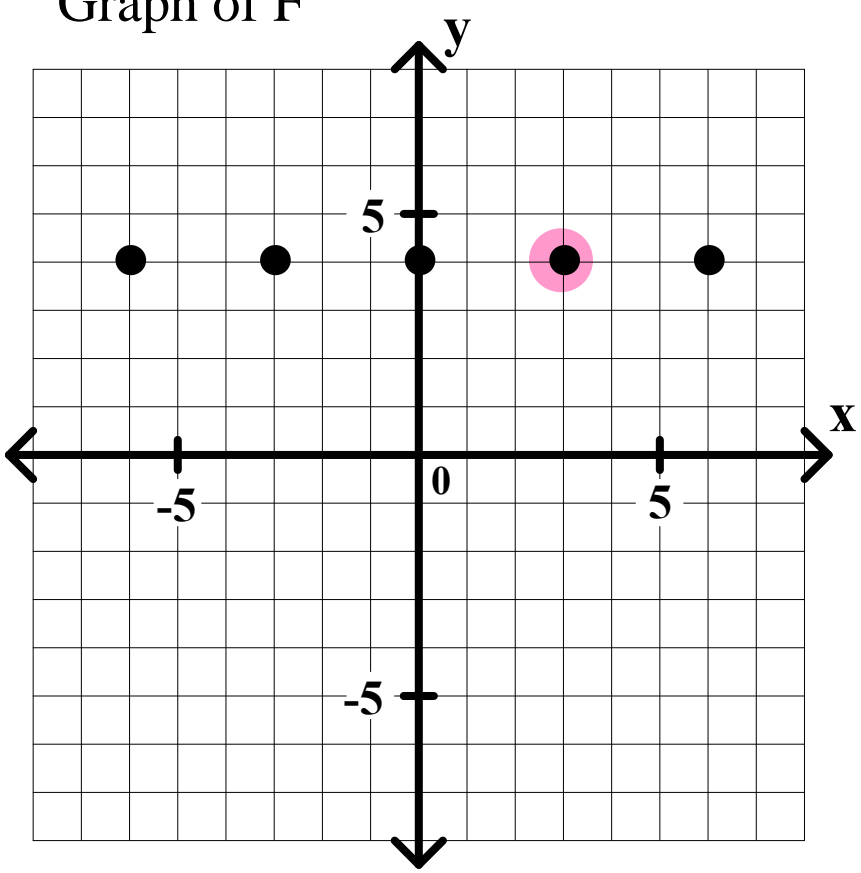

Graph of F

F = { (-6, 4) , (-3, 4) , (0, 4) , (3, 4)

General Algebra II Unit 6 Class WS #1

Relation: A relation is a set of ordered pairs.

A relation is given using a graph in each problem.

(a) Describe the relation using the listing method.

4.

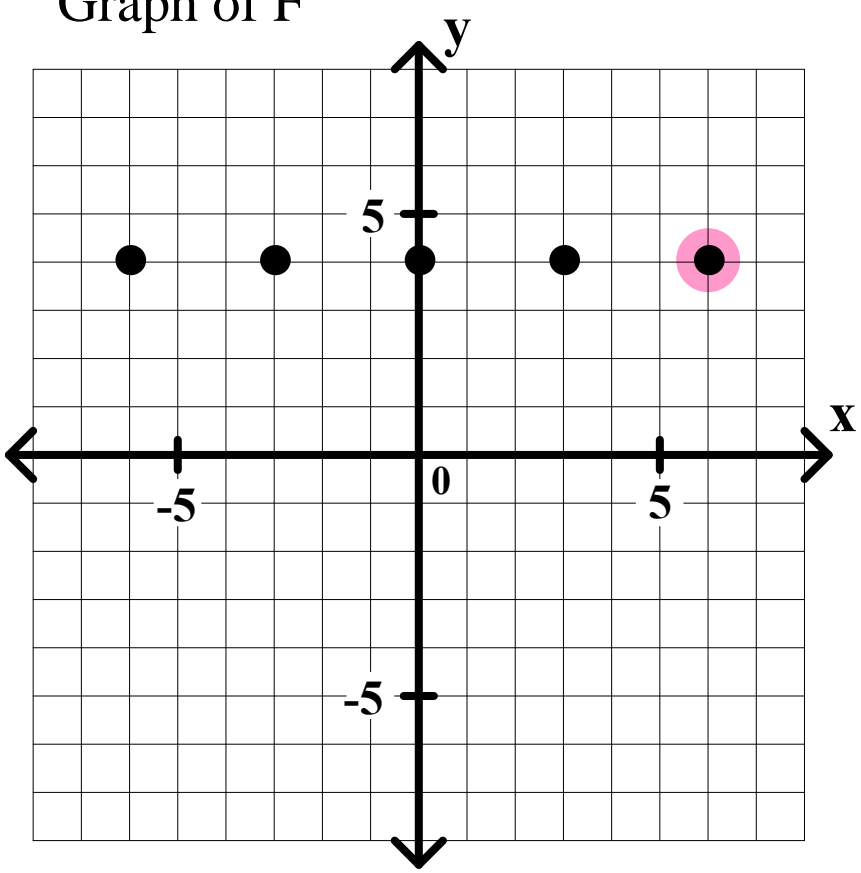

Graph of F

F = { (-6, 4) , (-3, 4) , (0, 4) , (3, 4)

General Algebra II Unit 6 Class WS #1

Relation: A relation is a set of ordered pairs.

A relation is given using a graph in each problem.

(a) Describe the relation using the listing method.

4.

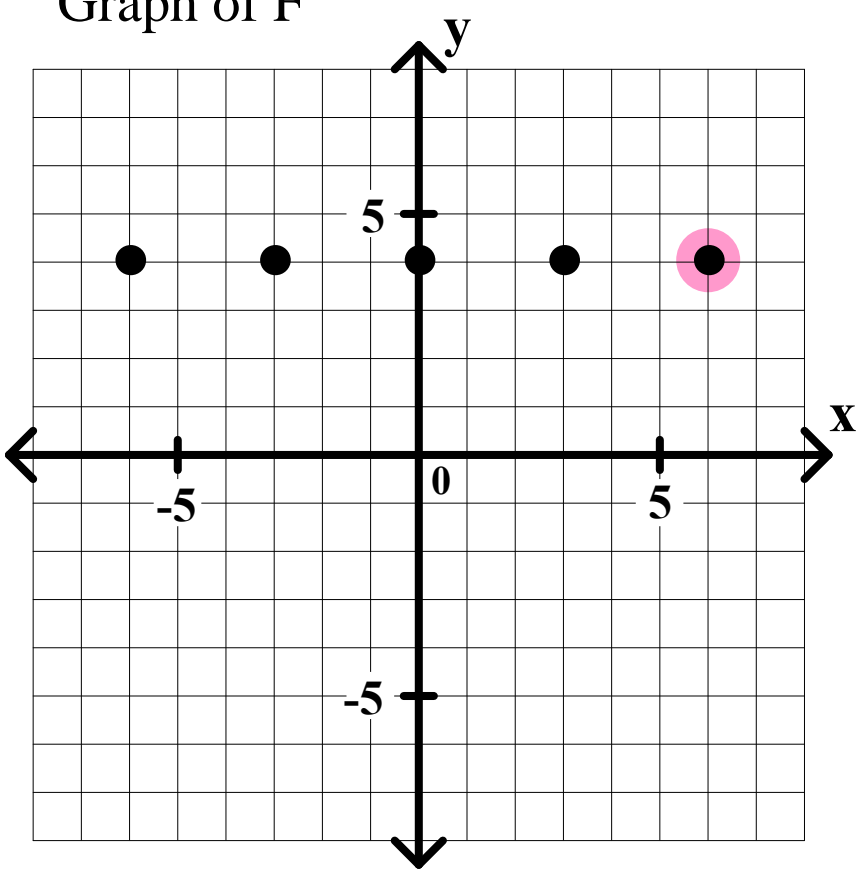

Graph of F

F = { (-6, 4) , (-3, 4) , (0, 4) , (3, 4) ,

General Algebra II Unit 6 Class WS #1

Relation: A relation is a set of ordered pairs.

A relation is given using a graph in each problem.

(a) Describe the relation using the listing method.

4.

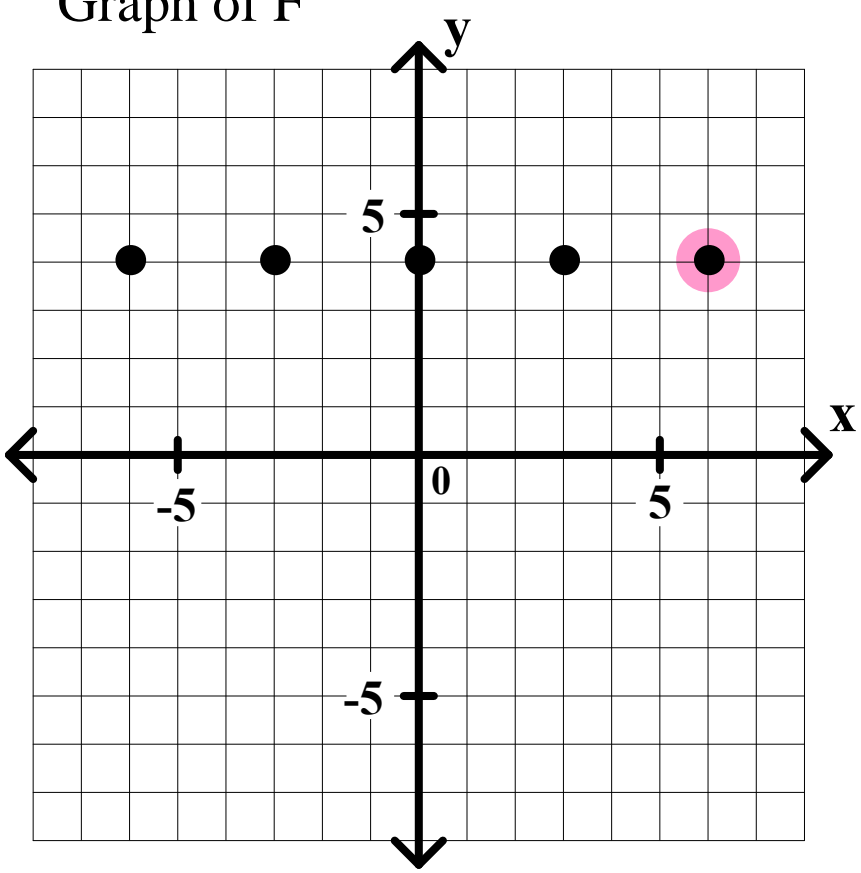

Graph of F

F = { (-6, 4) , (-3, 4) , (0, 4) , (3, 4) , (6,

General Algebra II Unit 6 Class WS #1

Relation: A relation is a set of ordered pairs.

A relation is given using a graph in each problem.

(a) Describe the relation using the listing method.

4.

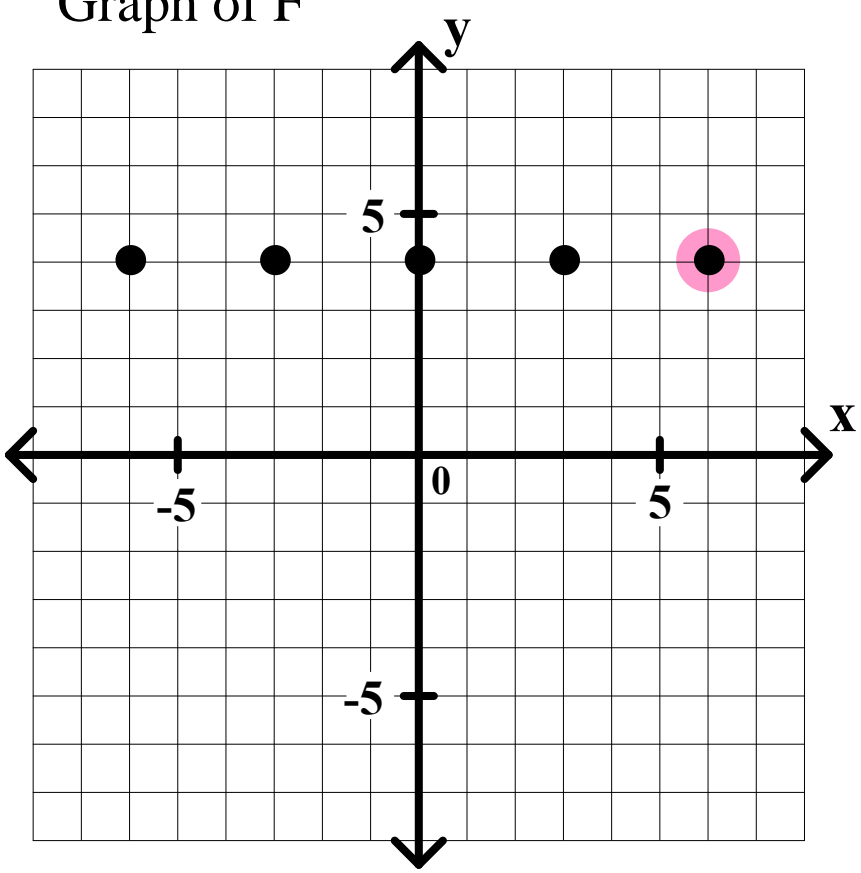

Graph of F

F = { (-6, 4) , (-3, 4) , (0, 4) , (3, 4) , (6, 4)

General Algebra II Unit 6 Class WS #1

Relation: A relation is a set of ordered pairs.

A relation is given using a graph in each problem.

(a) Describe the relation using the listing method.

4.

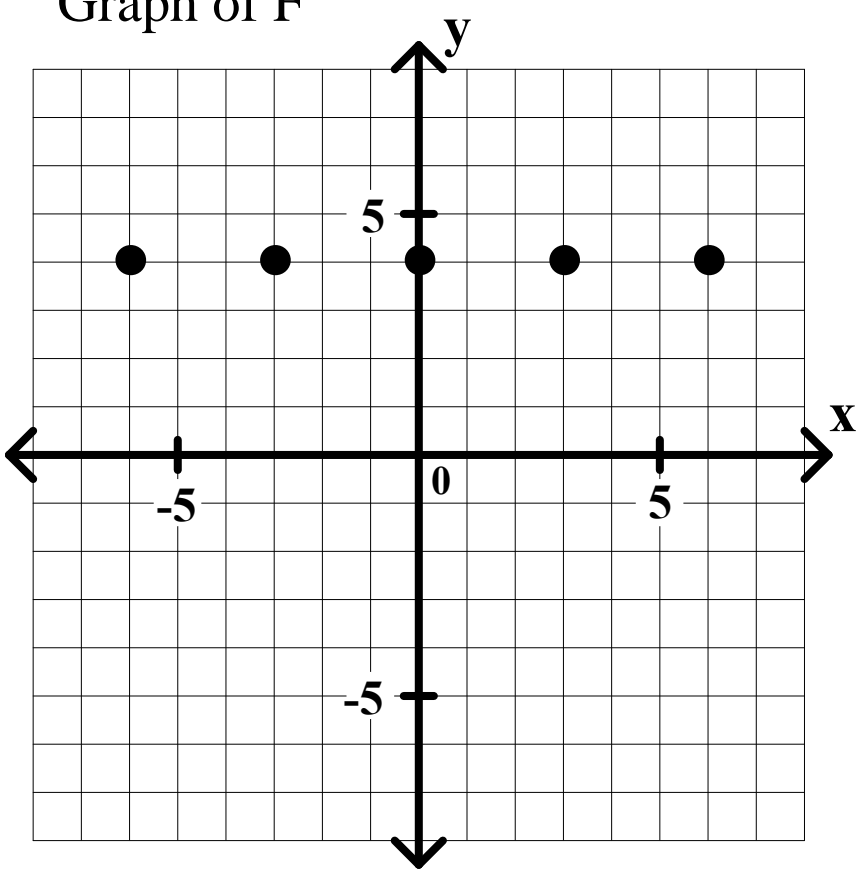

Graph of F

F = { (-6, 4) , (-3, 4) , (0, 4) , (3, 4) , (6, 4)

General Algebra II Unit 6 Class WS #1

Relation: A relation is a set of ordered pairs.

A relation is given using a graph in each problem.

(a)

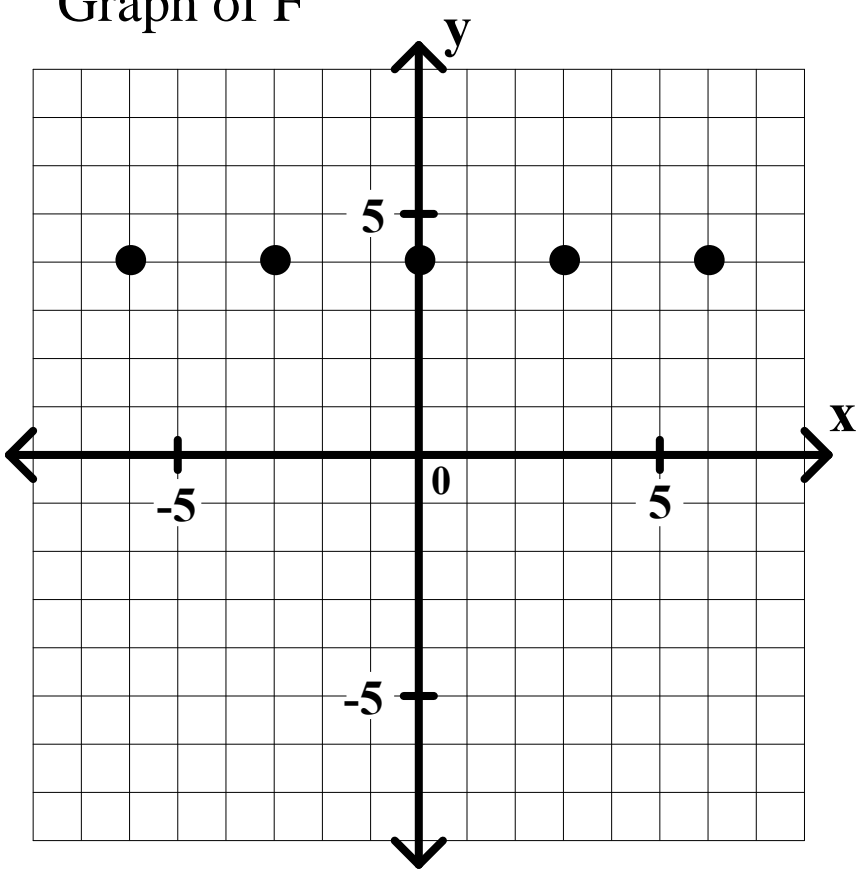

Graph of F

Describe the relation using the listing method.

4. F = { (-6, 4) , (-3, 4) , (0, 4) , (3, 4) , (6, 4) }

General Algebra II Unit 6 Class WS #1

Relation: A relation is a set of ordered pairs.

A relation is given using a graph in each problem.

(b)

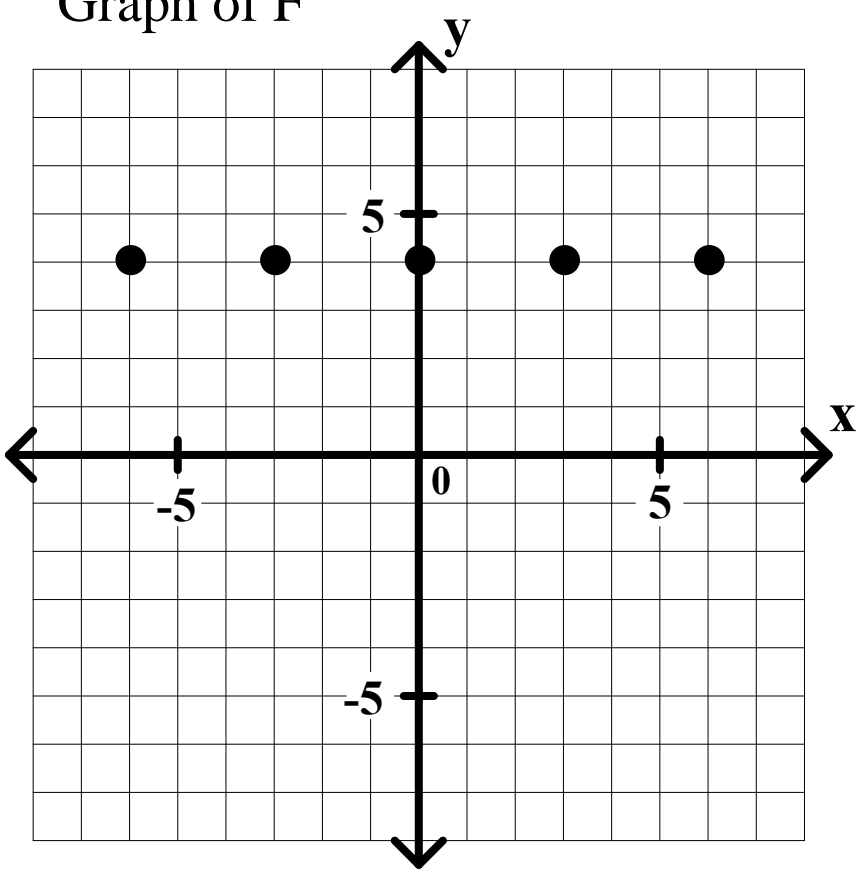

Graph of F

Complete the mapping diagram for the relation.

4. F = { (-6, 4) , (-3, 4) , (0, 4) , (3, 4) , (6, 4) }

General Algebra II Unit 6 Class WS #1

Relation: A relation is a set of ordered pairs.

A relation is given using a graph in each problem.

(b) Complete the mapping diagram for the relation.

4. F = { (-6, 4) , (-3, 4) , (0, 4) , (3, 4) , (6, 4) }

Graph of F

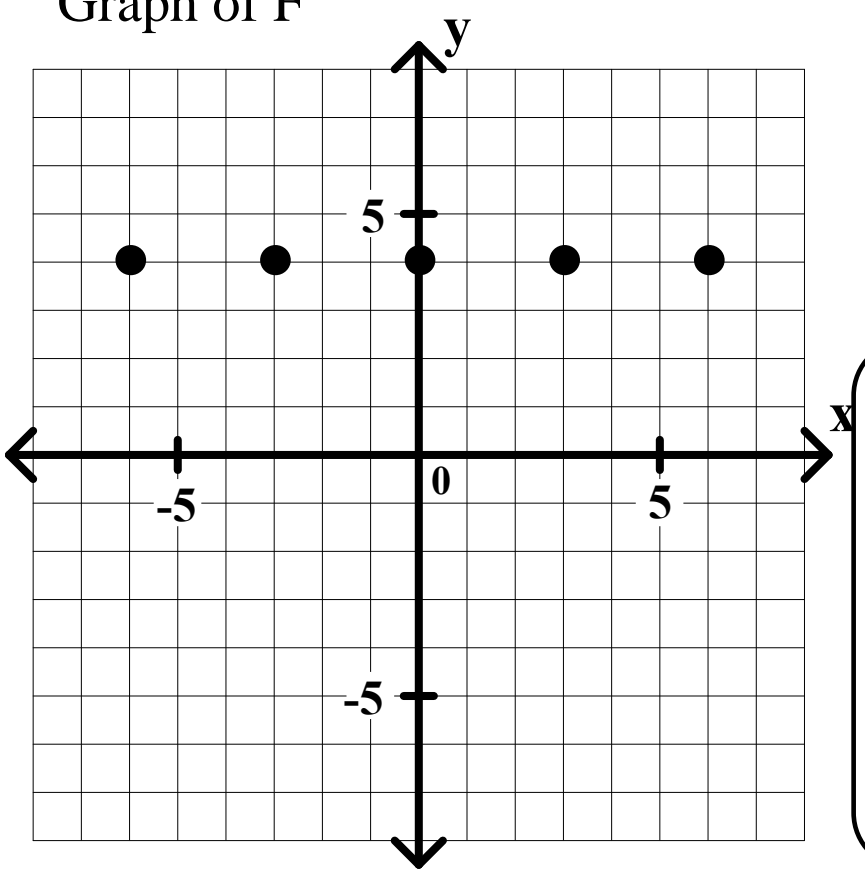

b.

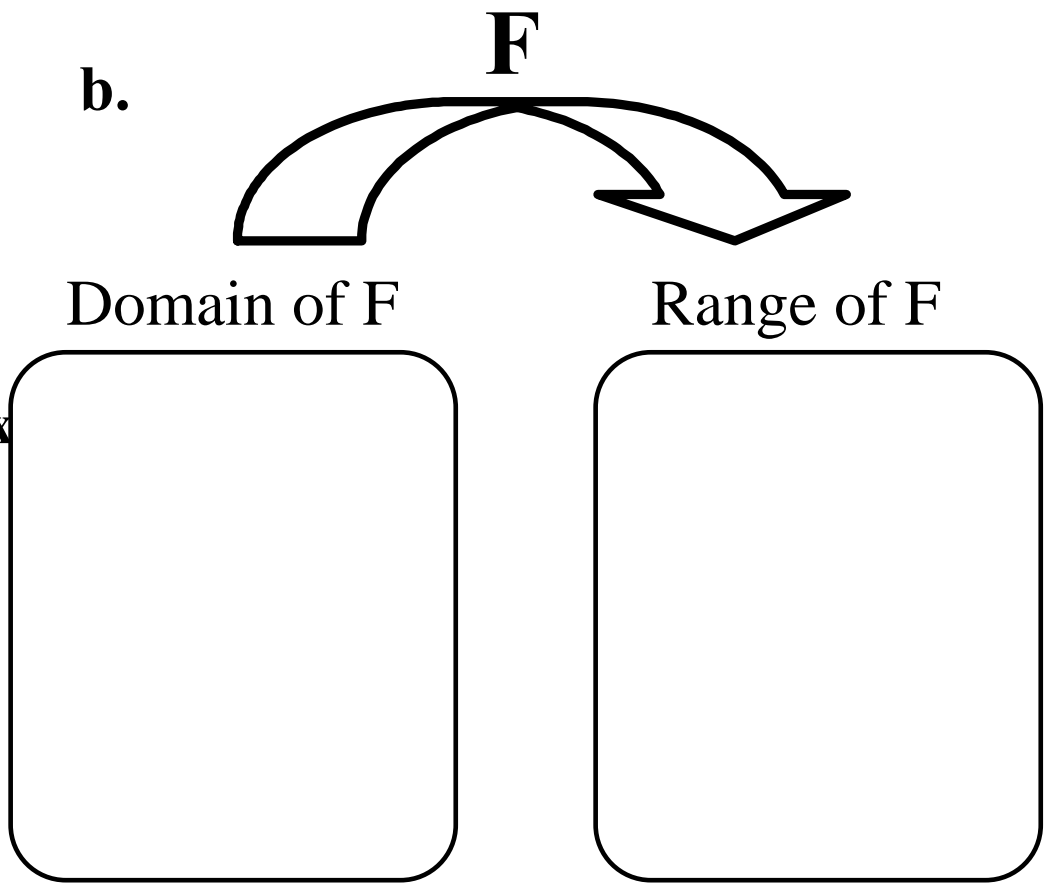

General Algebra II Unit 6 Class WS #1

Relation: A relation is a set of ordered pairs.

A relation is given using a graph in each problem.

(b) Complete the mapping diagram for the relation.

4. F = { (-6, 4) , (-3, 4) , (0, 4) , (3, 4) , (6, 4) }

Graph of F

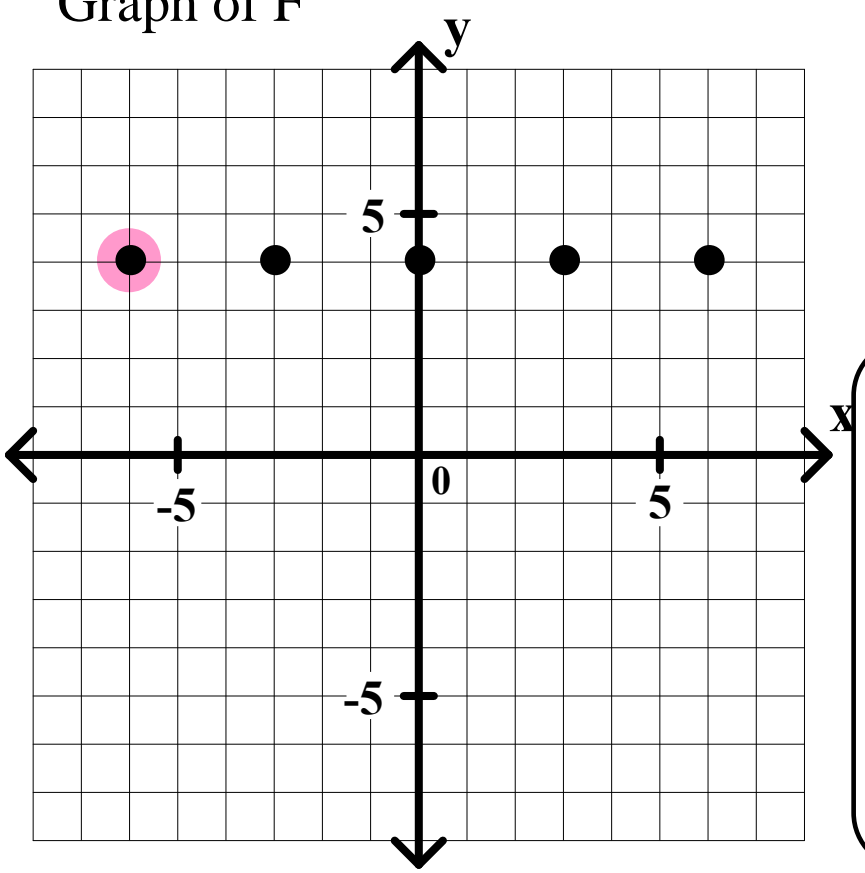

b.

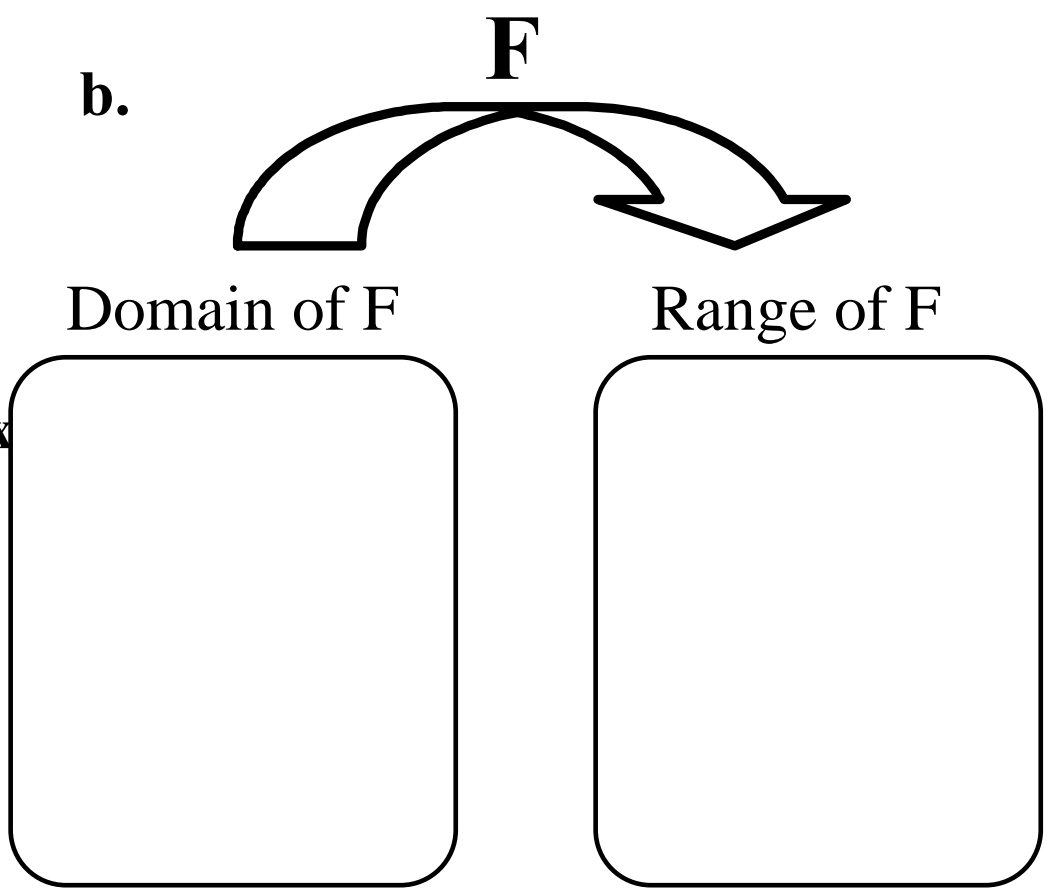

General Algebra II Unit 6 Class WS #1

Relation: A relation is a set of ordered pairs.

A relation is given using a graph in each problem.

(b) Complete the mapping diagram for the relation.

4. F = { (-6, 4) , (-3, 4) , (0, 4) , (3, 4) , (6, 4) }

Graph of F

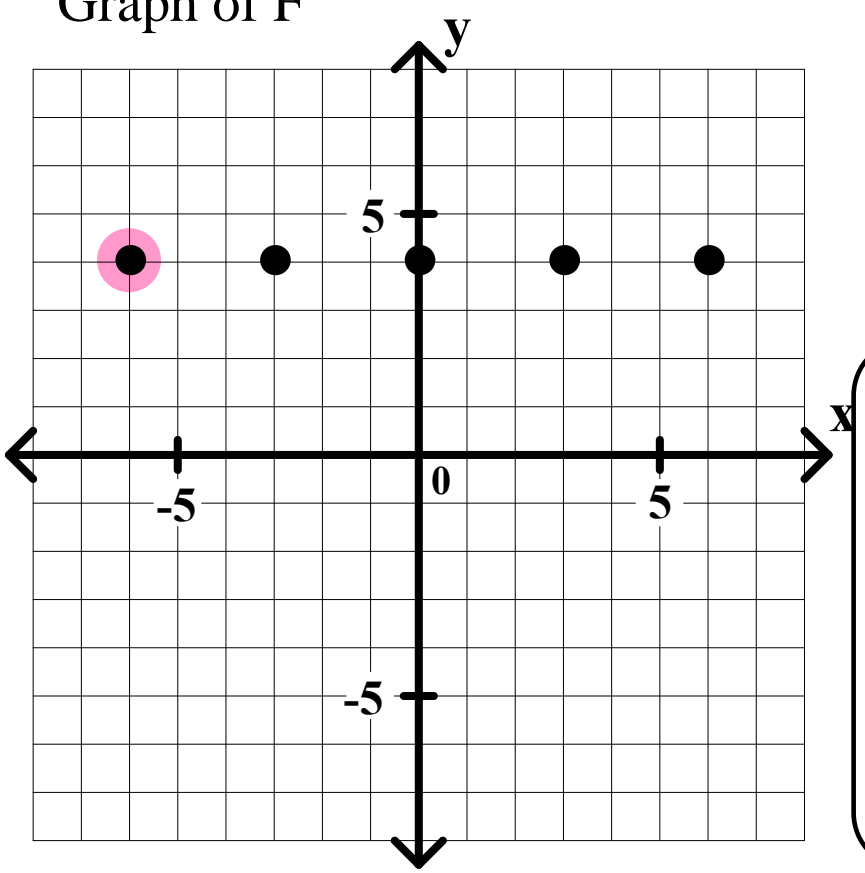

b.

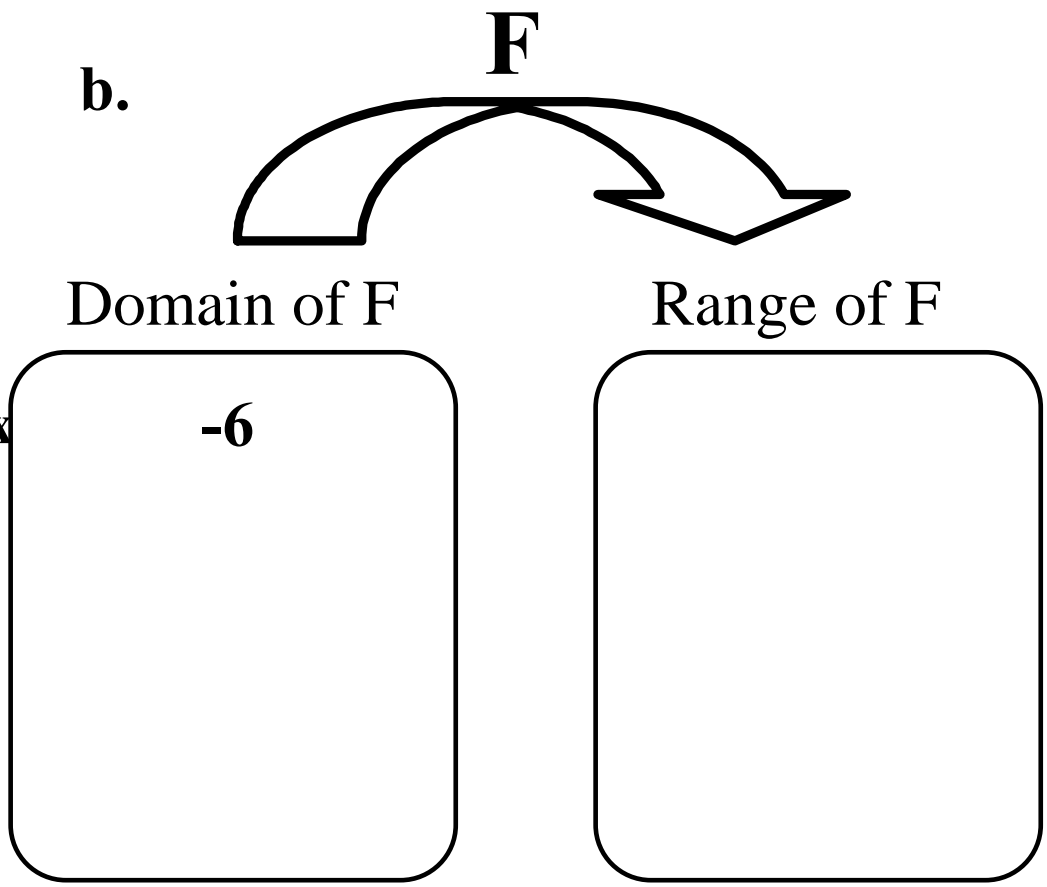

General Algebra II Unit 6 Class WS #1

Relation: A relation is a set of ordered pairs.

A relation is given using a graph in each problem.

(b) Complete the mapping diagram for the relation.

4. F = { (-6, 4) , (-3, 4) , (0, 4) , (3, 4) , (6, 4) }

Graph of F

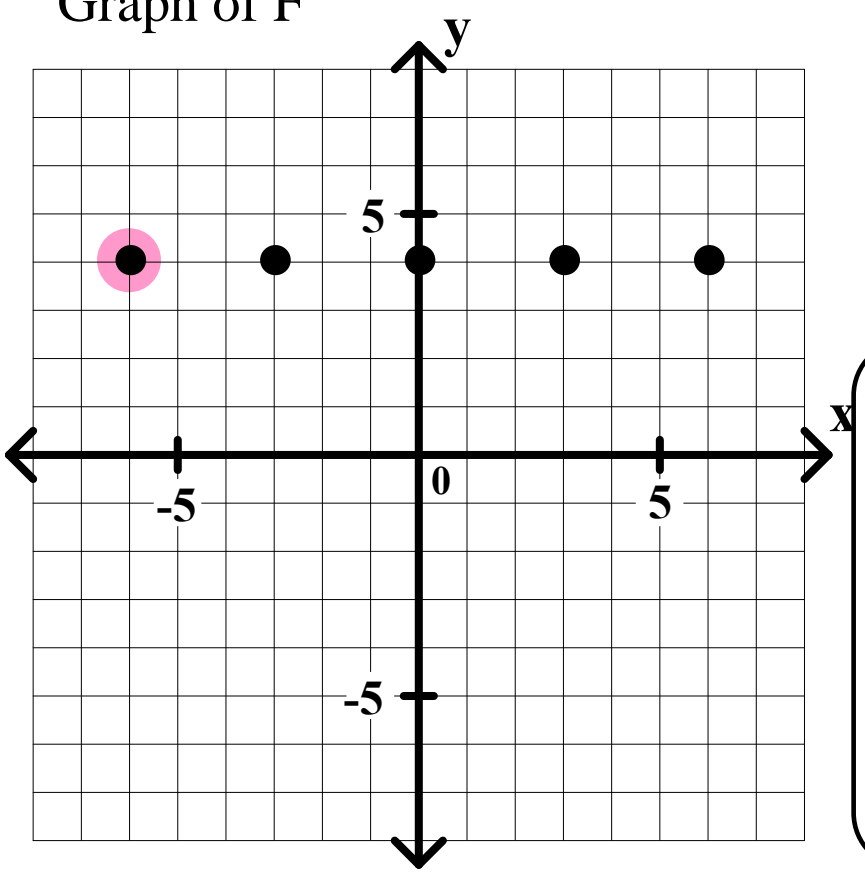

b.

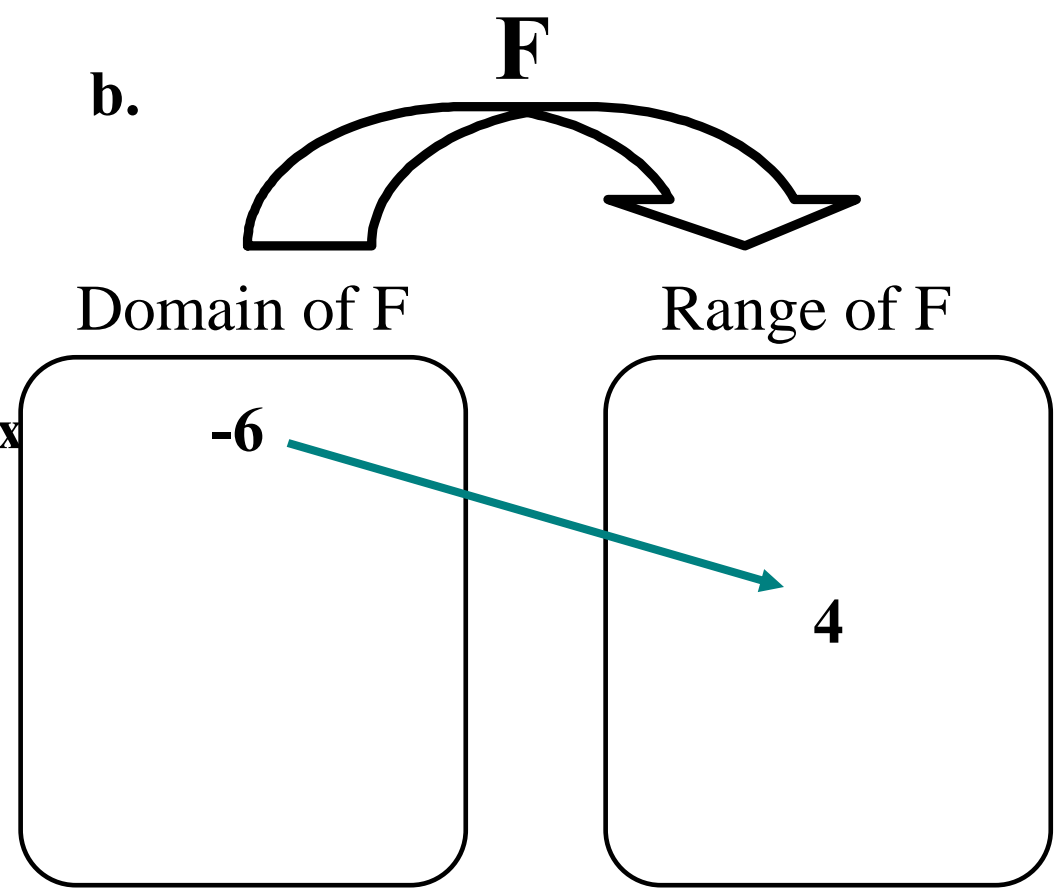

General Algebra II Unit 6 Class WS #1

Relation: A relation is a set of ordered pairs.

A relation is given using a graph in each problem.

(b) Complete the mapping diagram for the relation.

4. F = { (-6, 4) , (-3, 4) , (0, 4) , (3, 4) , (6, 4) }

Graph of F

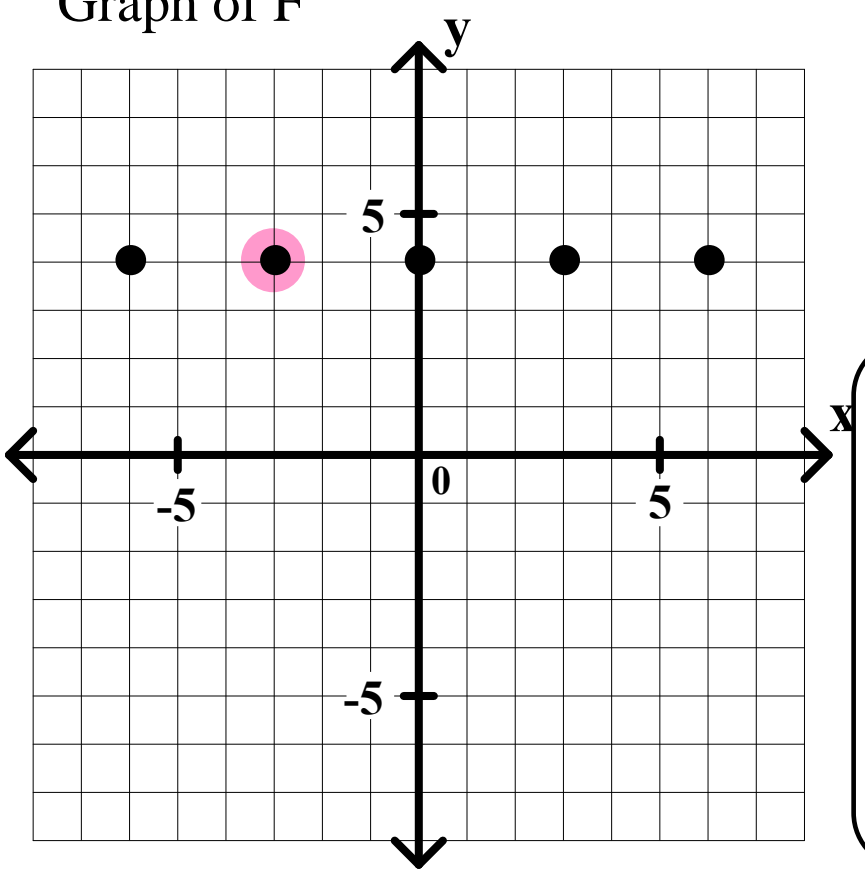

b.

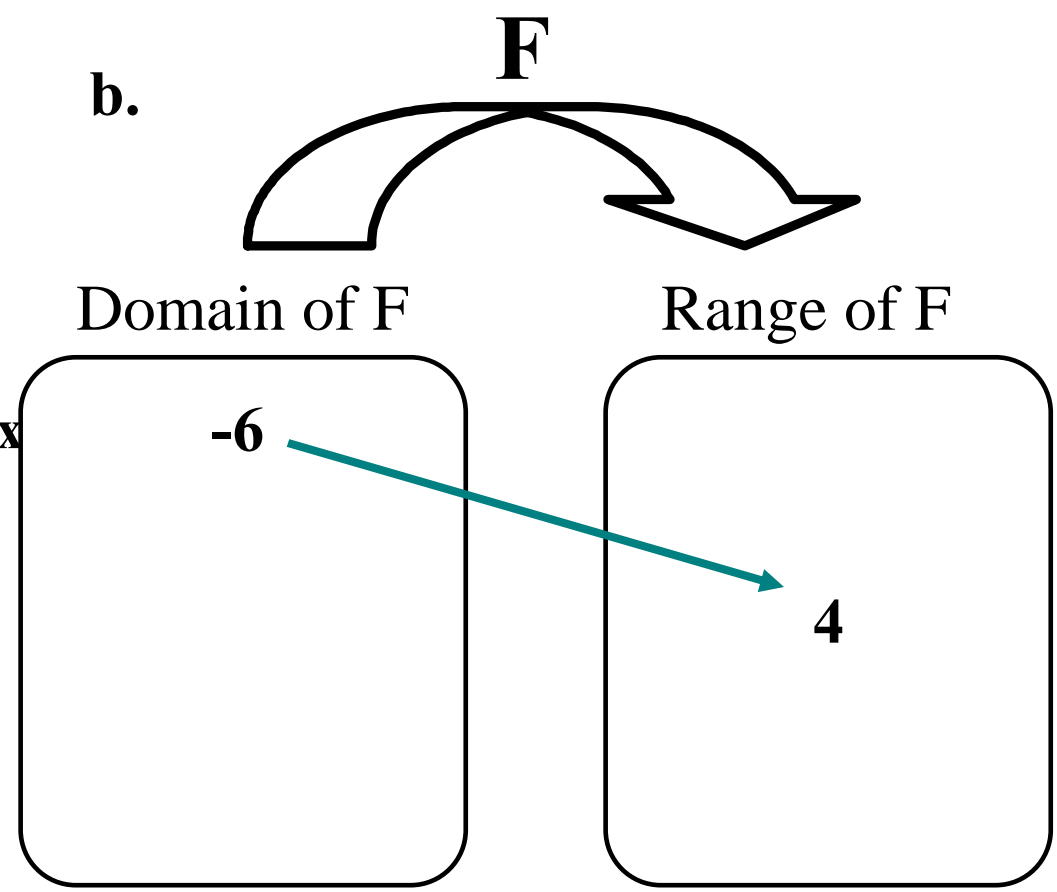

General Algebra II Unit 6 Class WS #1

Relation: A relation is a set of ordered pairs.

A relation is given using a graph in each problem.

(b) Complete the mapping diagram for the relation.

4. F = { (-6, 4) , (-3, 4) , (0, 4) , (3, 4) , (6, 4) }

Graph of F

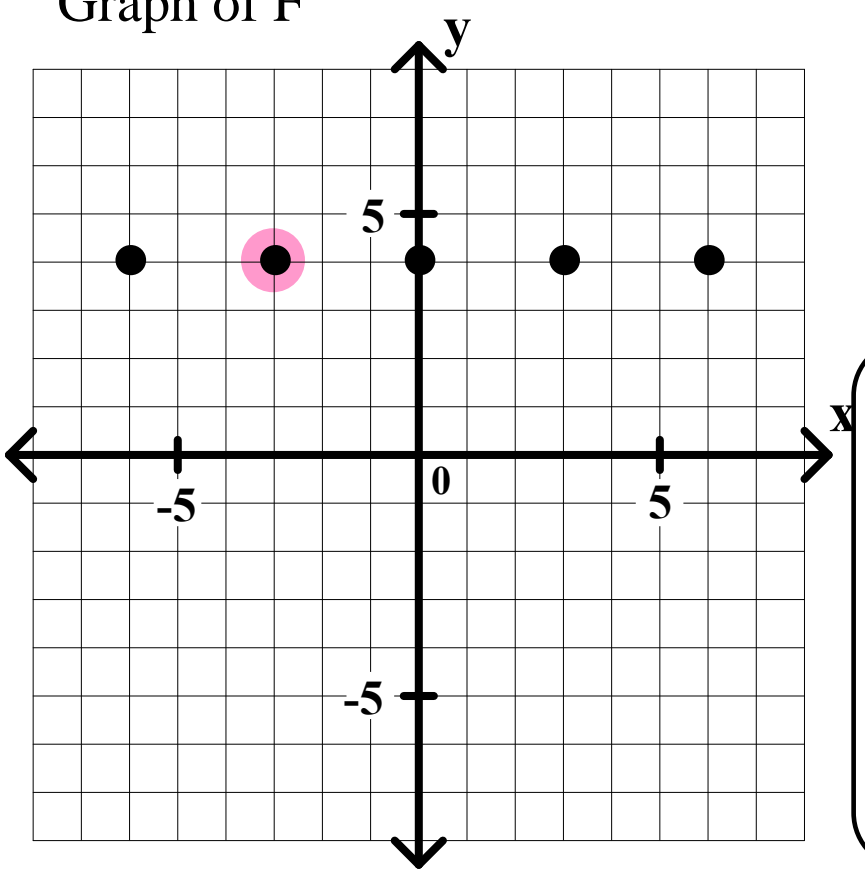

b.

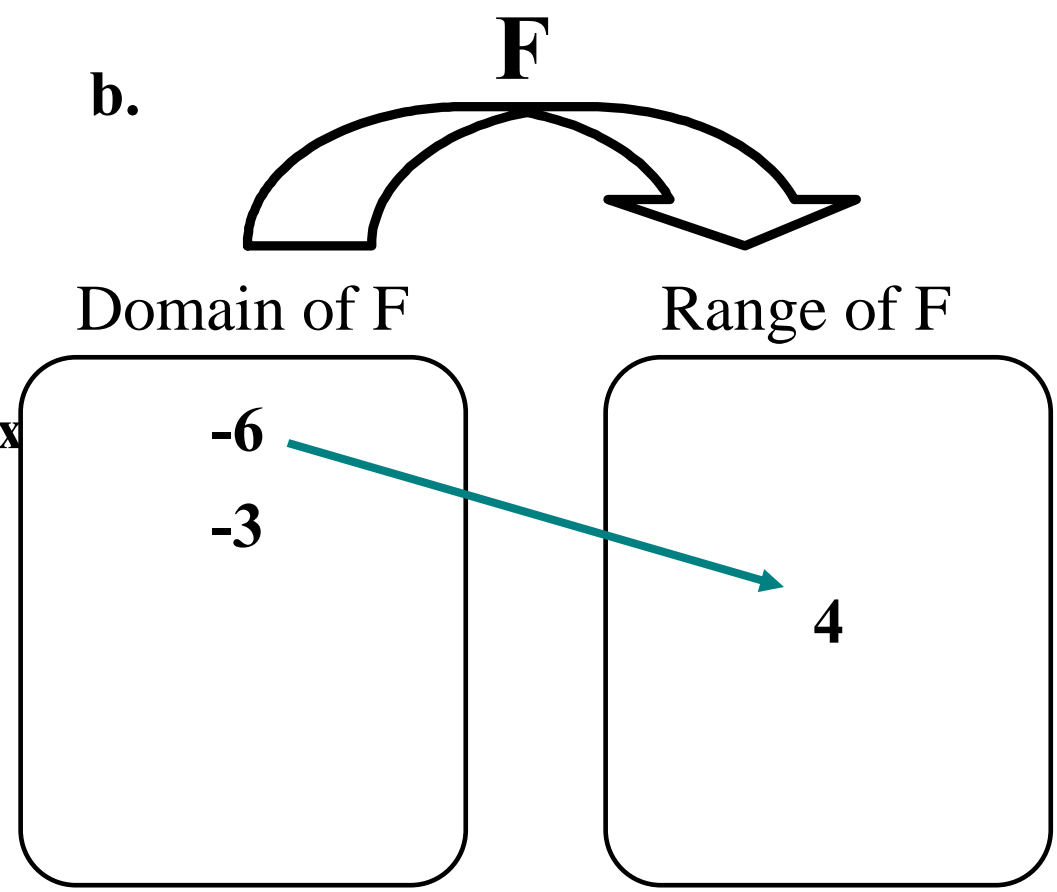

General Algebra II Unit 6 Class WS #1

Relation: A relation is a set of ordered pairs.

A relation is given using a graph in each problem.

(b) Complete the mapping diagram for the relation.

4. F = { (-6, 4) , (-3, 4) , (0, 4) , (3, 4) , (6, 4) }

Graph of F

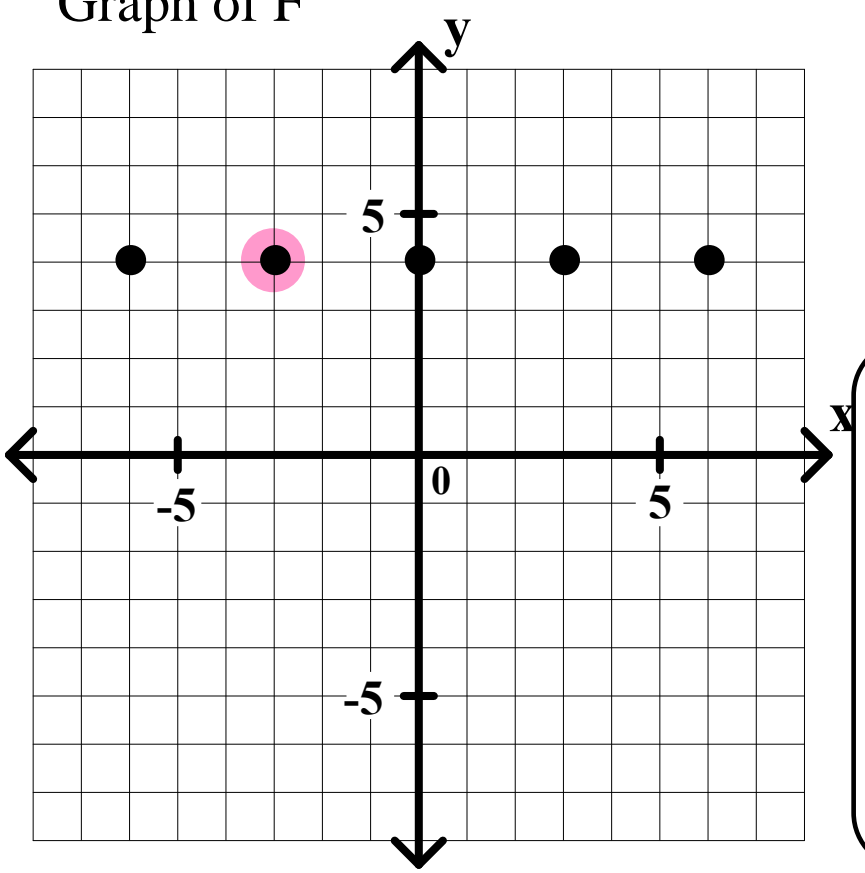

b.

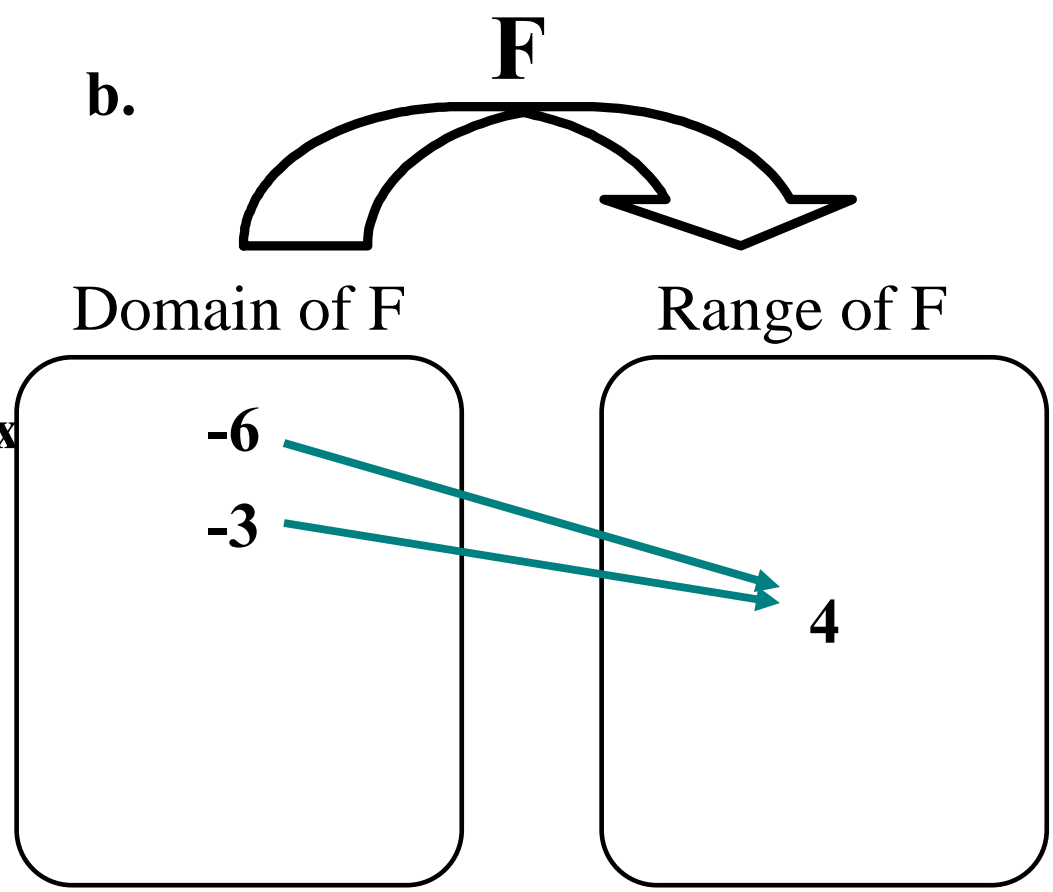

General Algebra II Unit 6 Class WS #1

Relation: A relation is a set of ordered pairs.

A relation is given using a graph in each problem.

(b) Complete the mapping diagram for the relation.

4. F = { (-6, 4) , (-3, 4) , (0, 4) , (3, 4) , (6, 4) }

Graph of F

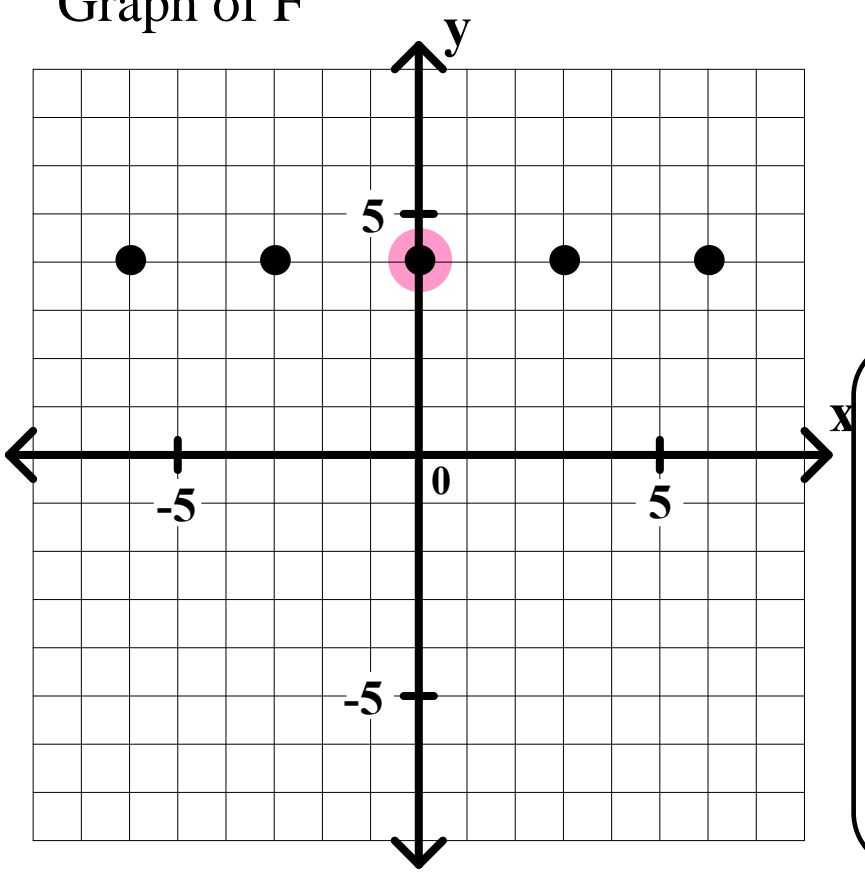

b.

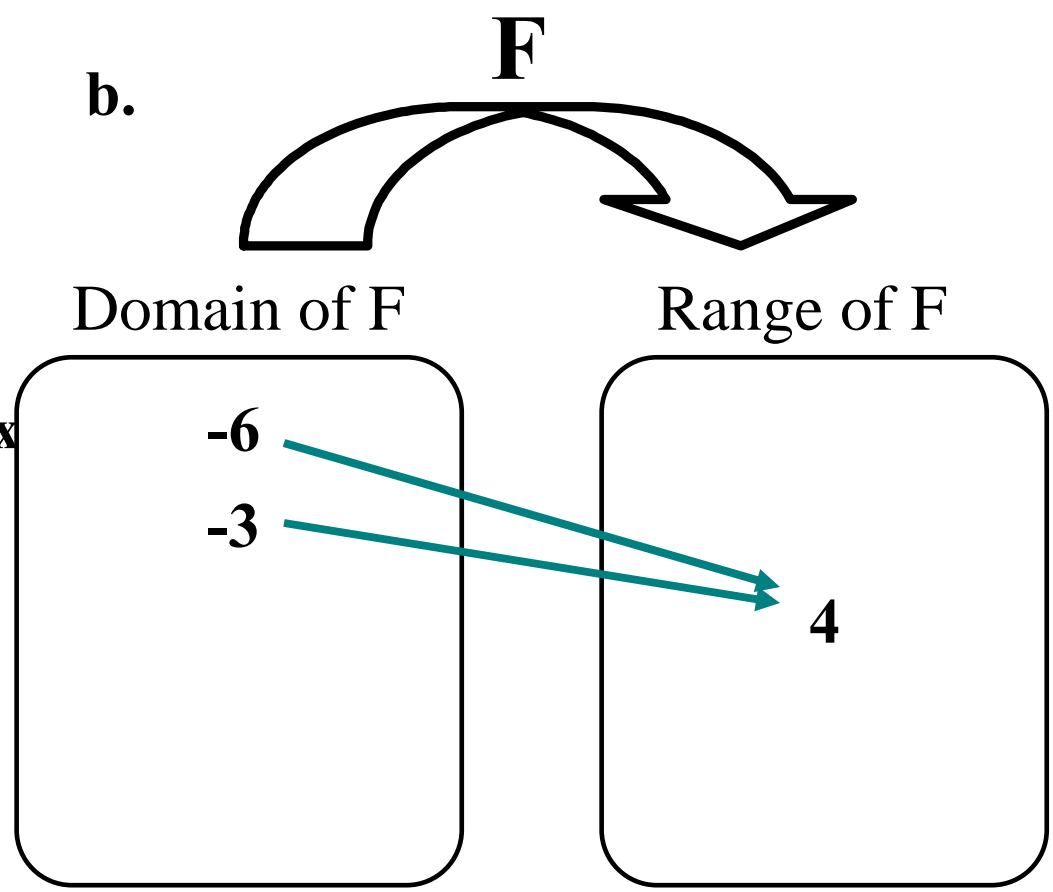

General Algebra II Unit 6 Class WS #1

Relation: A relation is a set of ordered pairs.

A relation is given using a graph in each problem.

(b) Complete the mapping diagram for the relation.

4. F = { (-6, 4) , (-3, 4) , (0, 4) , (3, 4) , (6, 4) }

Graph of F

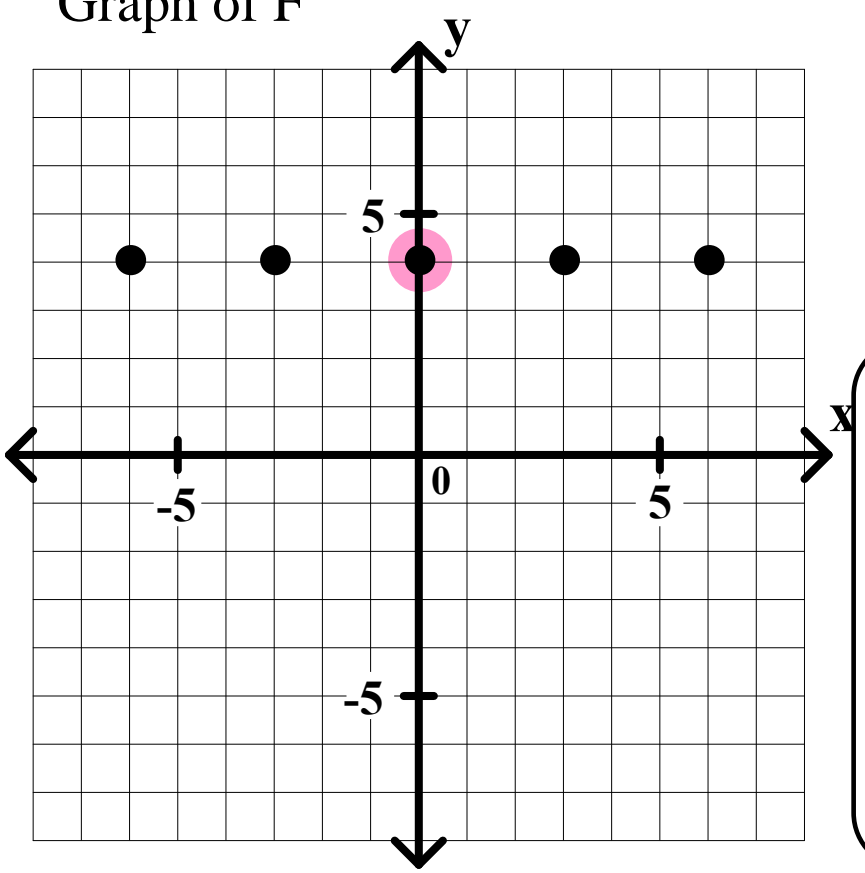

b.

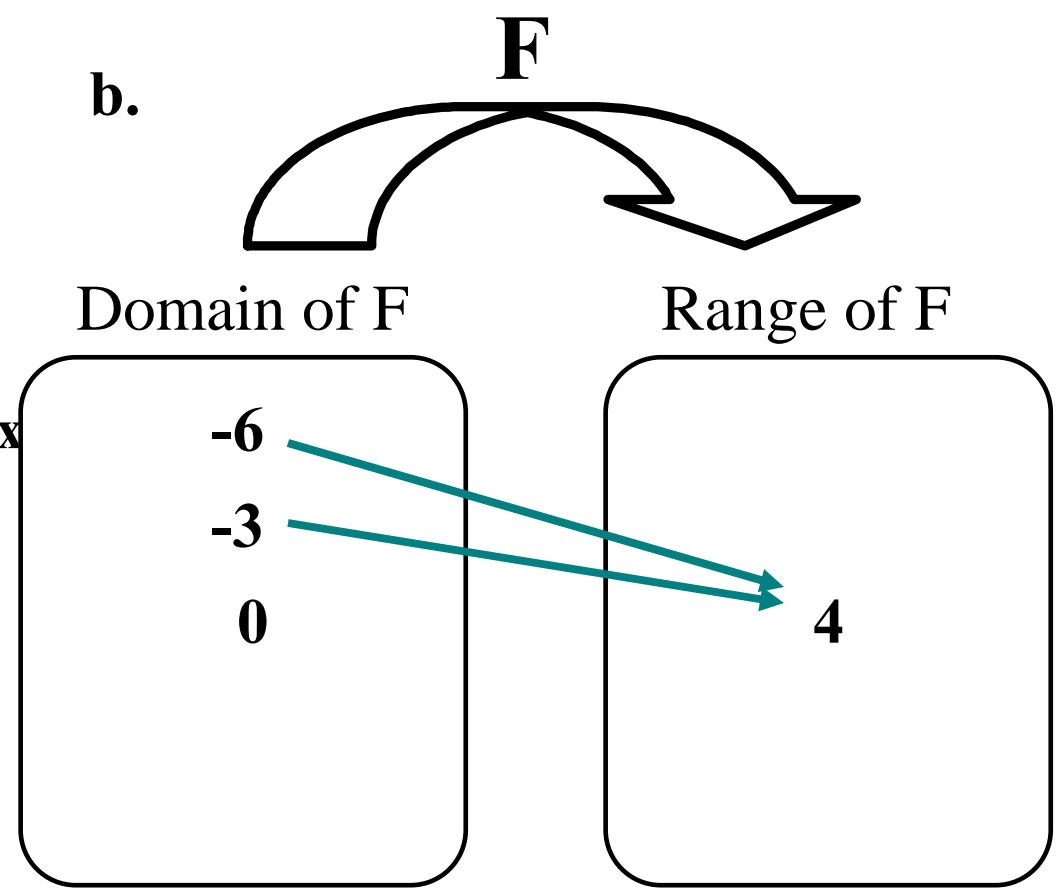

General Algebra II Unit 6 Class WS #1

Relation: A relation is a set of ordered pairs.

A relation is given using a graph in each problem.

(b) Complete the mapping diagram for the relation.

4. F = { (-6, 4) , (-3, 4) , (0, 4) , (3, 4) , (6, 4) }

Graph of F

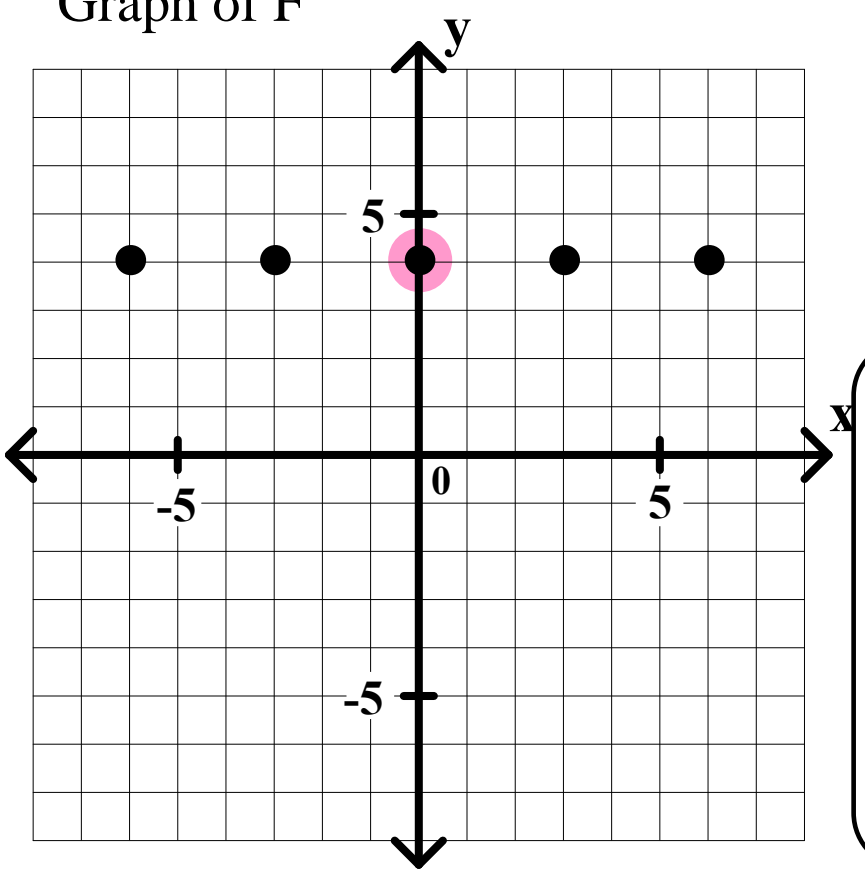

b.

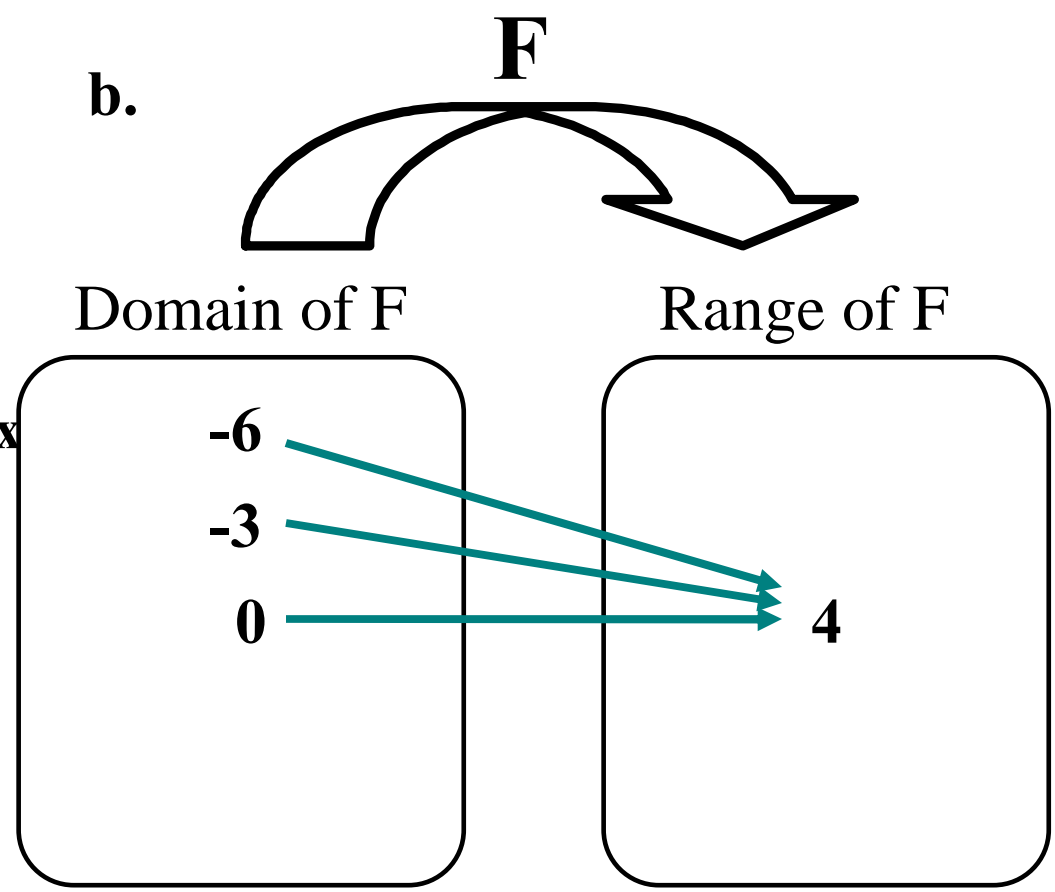

General Algebra II Unit 6 Class WS #1

Relation: A relation is a set of ordered pairs.

A relation is given using a graph in each problem.

(b) Complete the mapping diagram for the relation.

4. F = { (-6, 4) , (-3, 4) , (0, 4) , (3, 4) , (6, 4) }

Graph of F

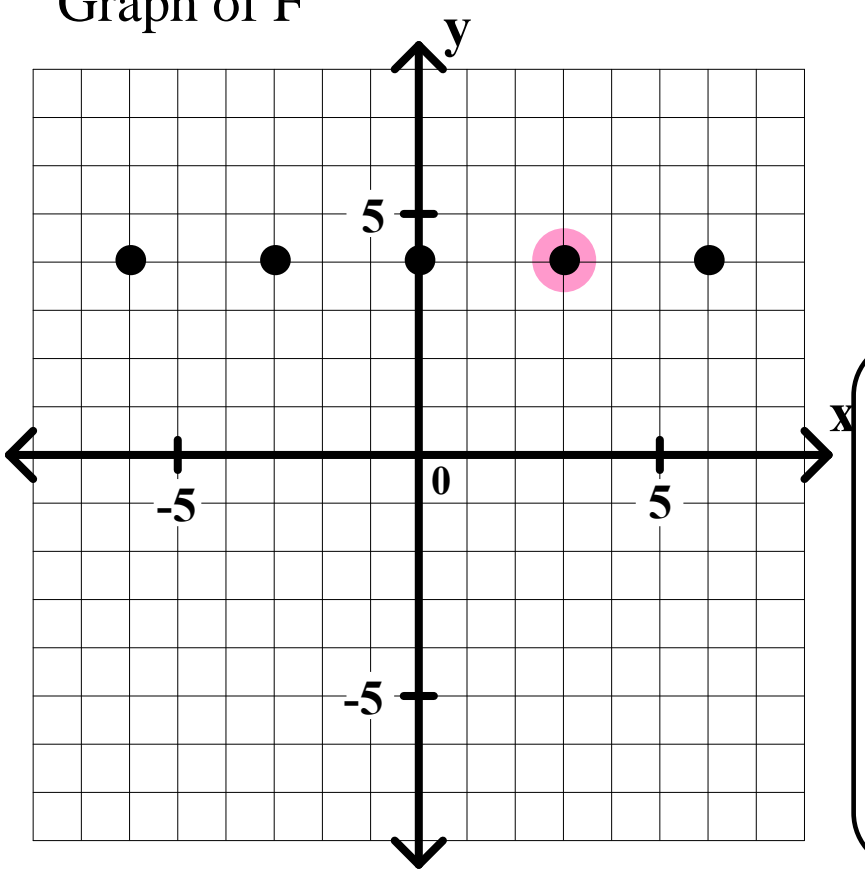

b.

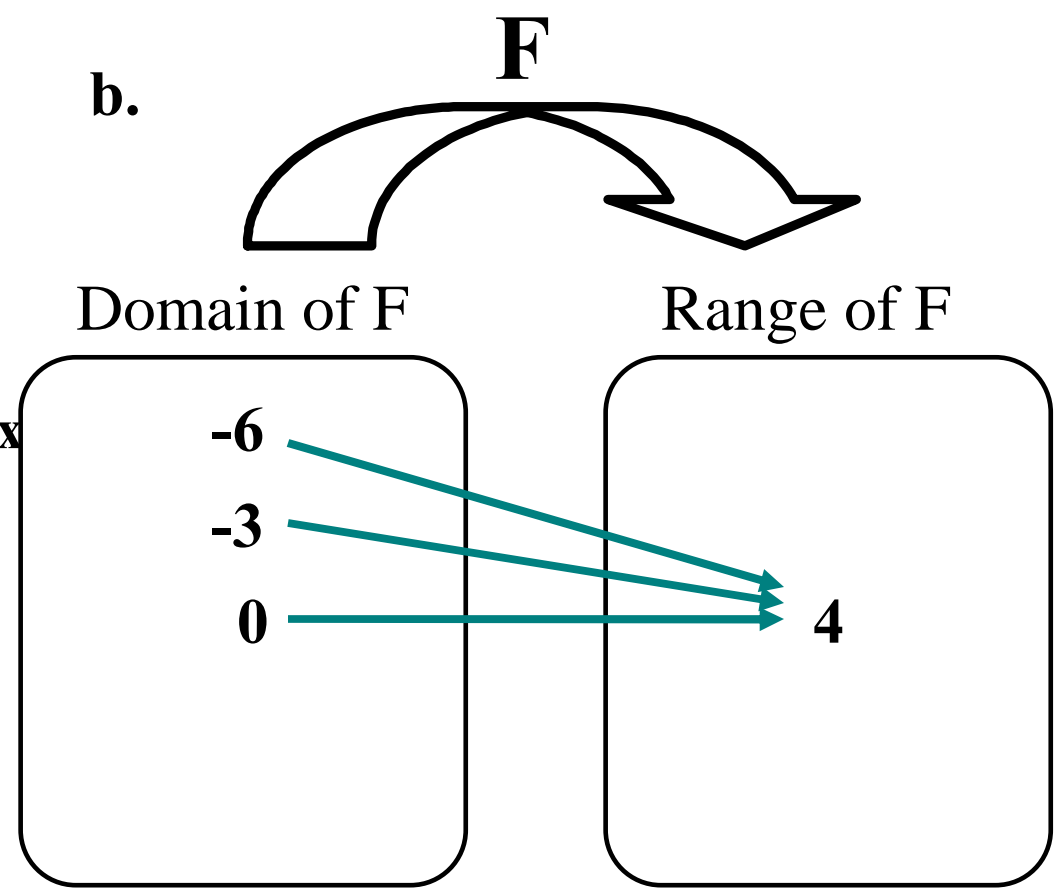

General Algebra II Unit 6 Class WS #1

Relation: A relation is a set of ordered pairs.

A relation is given using a graph in each problem.

(b) Complete the mapping diagram for the relation.

4. F = { (-6, 4) , (-3, 4) , (0, 4) , (3, 4) , (6, 4) }

Graph of F

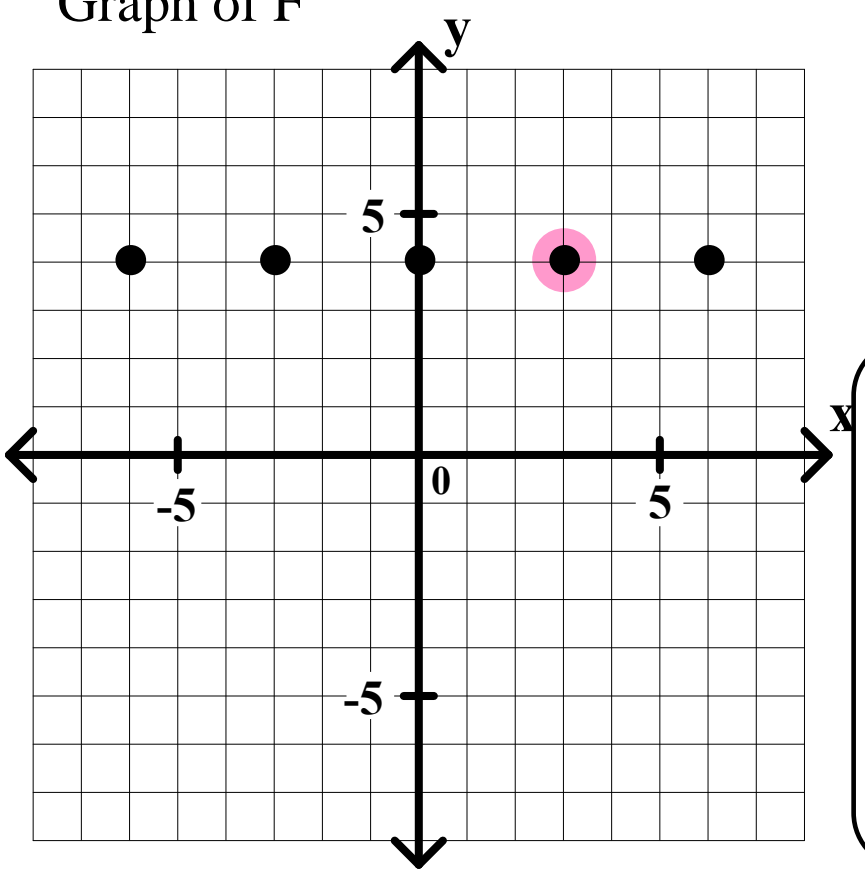

b.

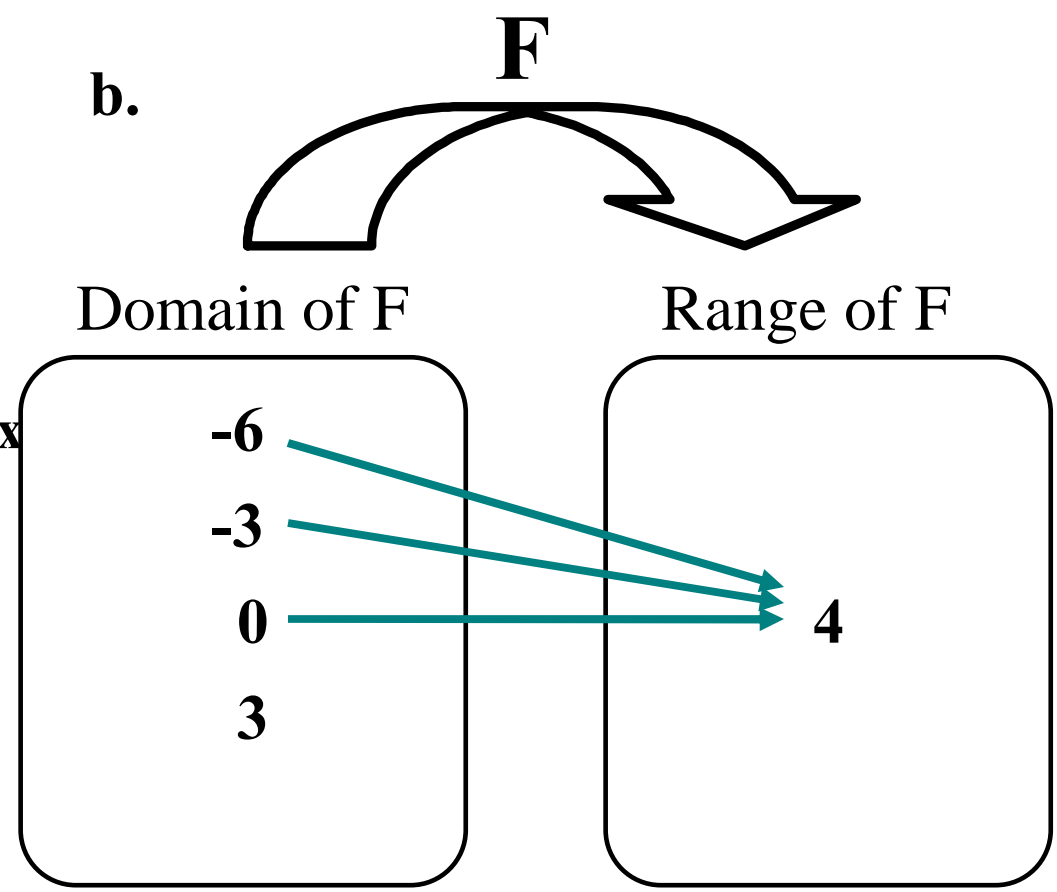

General Algebra II Unit 6 Class WS #1

Relation: A relation is a set of ordered pairs.

A relation is given using a graph in each problem.

(b) Complete the mapping diagram for the relation.

4. F = { (-6, 4) , (-3, 4) , (0, 4) , (3, 4) , (6, 4) }

Graph of F

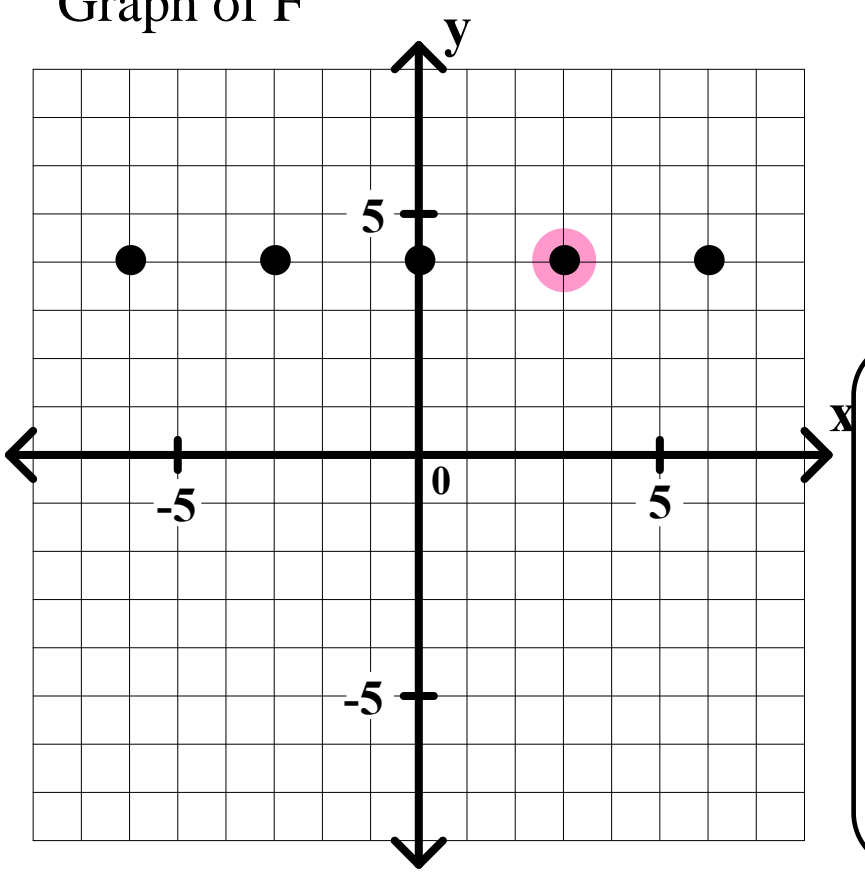

b.

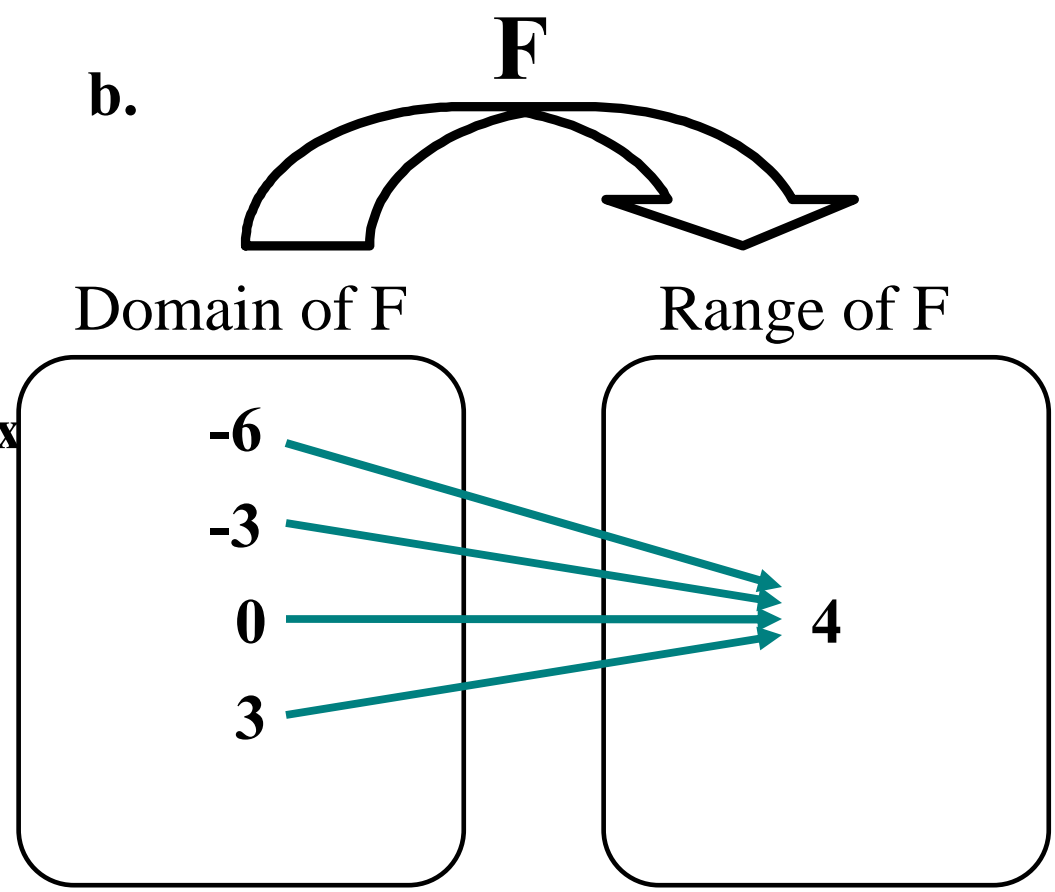

General Algebra II Unit 6 Class WS #1

Relation: A relation is a set of ordered pairs.

A relation is given using a graph in each problem.

(b) Complete the mapping diagram for the relation.

4. F = { (-6, 4) , (-3, 4) , (0, 4) , (3, 4) , (6, 4) }

Graph of F

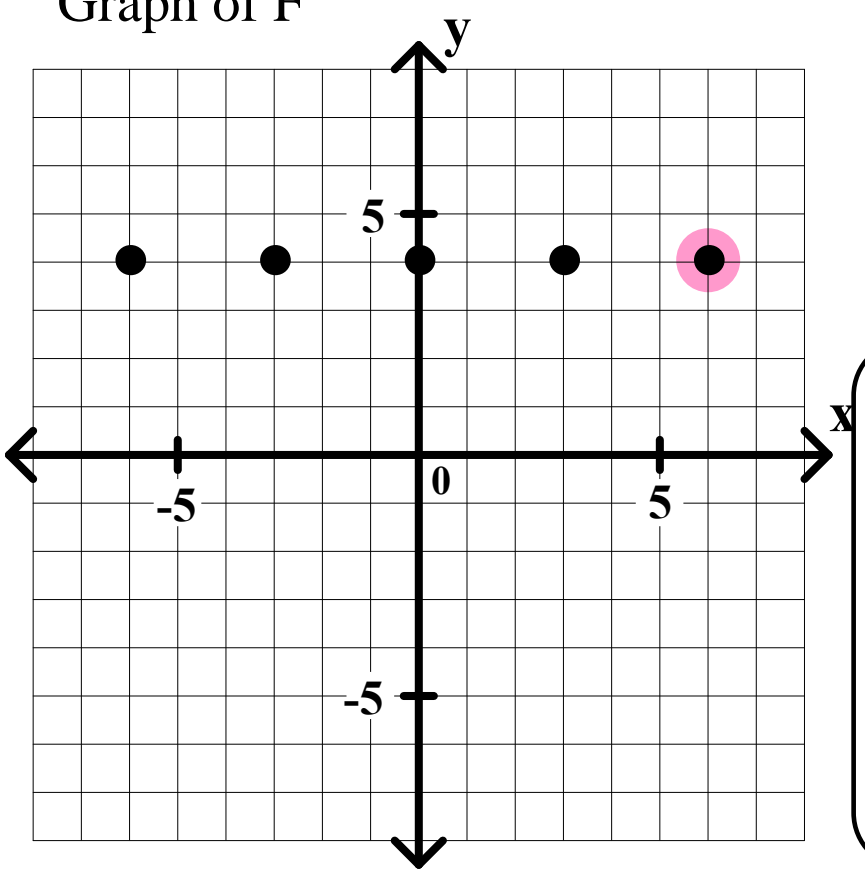

b.

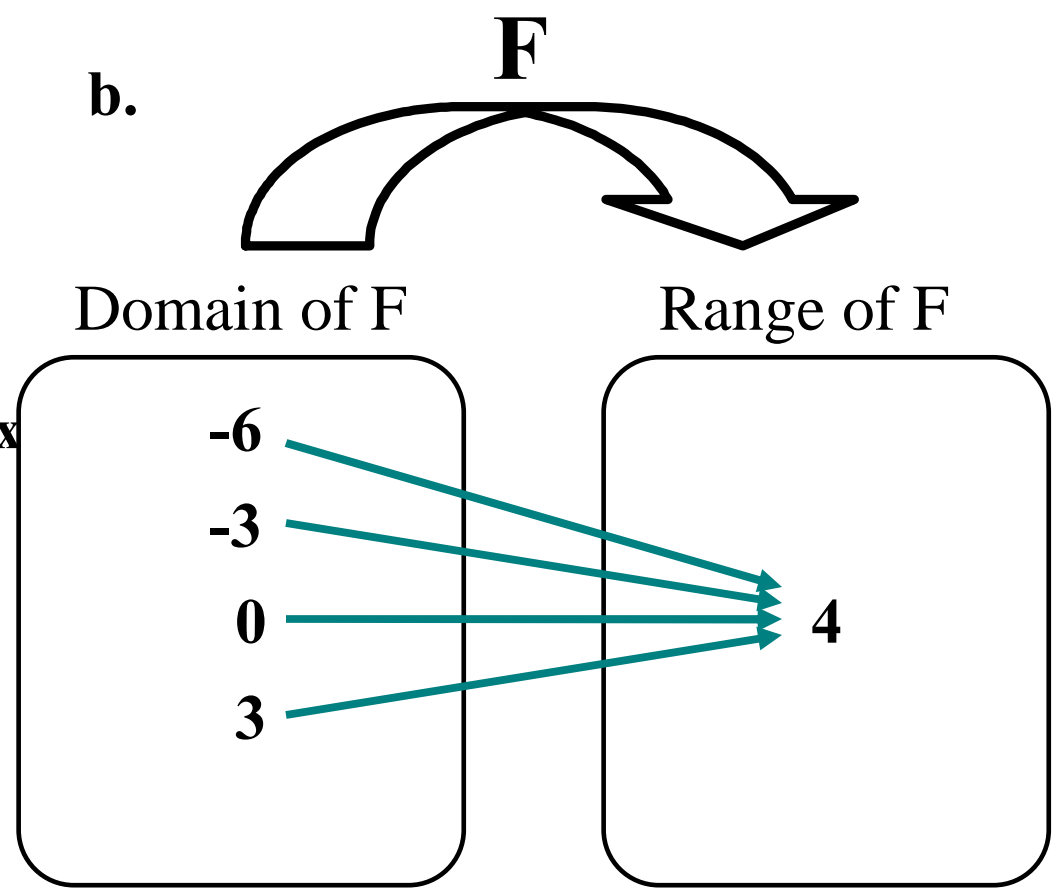

General Algebra II Unit 6 Class WS #1

Relation: A relation is a set of ordered pairs.

A relation is given using a graph in each problem.

(b) Complete the mapping diagram for the relation.

4. F = { (-6, 4) , (-3, 4) , (0, 4) , (3, 4) , (6, 4) }

Graph of F

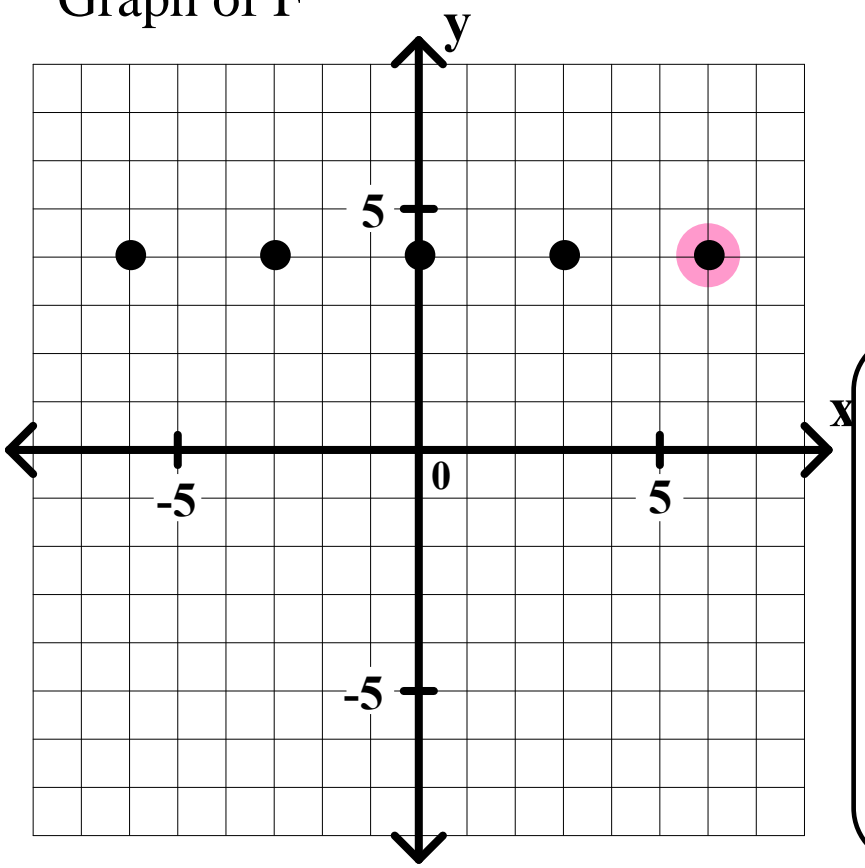

b.

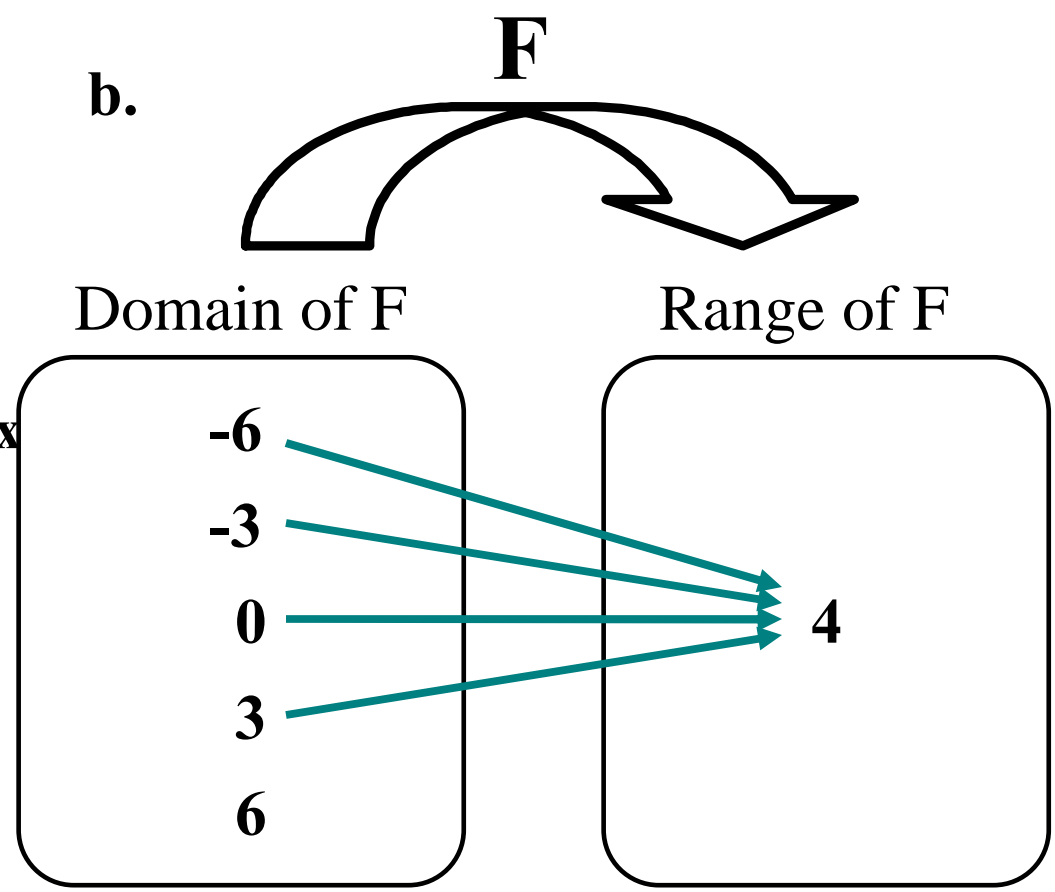

General Algebra II Unit 6 Class WS #1

Relation: A relation is a set of ordered pairs.

A relation is given using a graph in each problem.

(b) Complete the mapping diagram for the relation.

4. F = { (-6, 4) , (-3, 4) , (0, 4) , (3, 4) , (6, 4) }

Graph of F

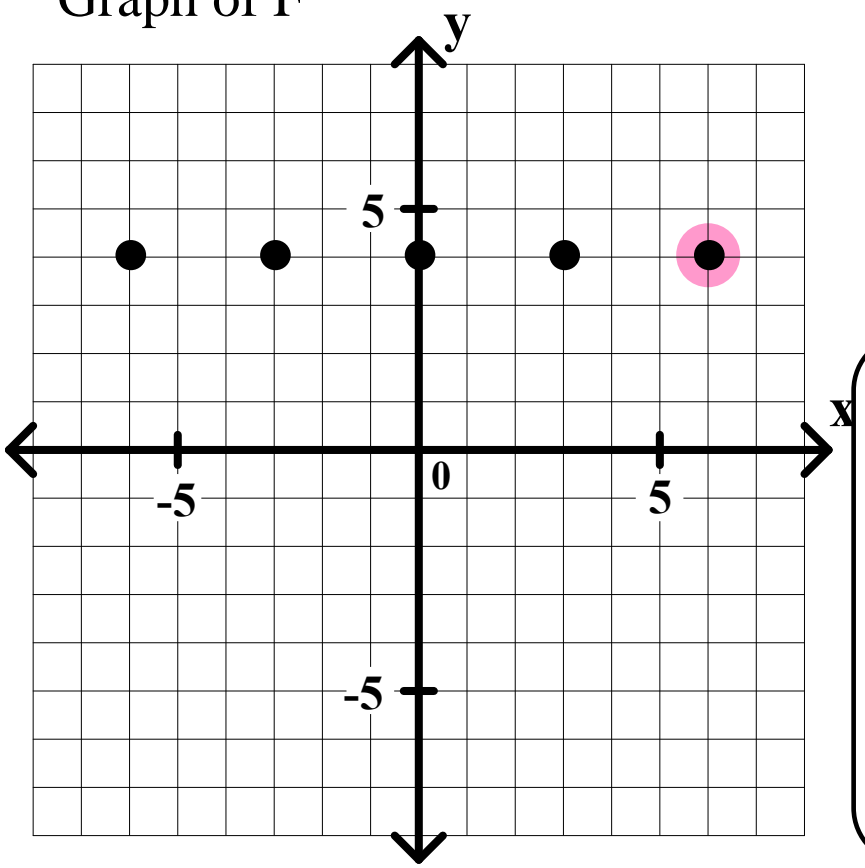

b.

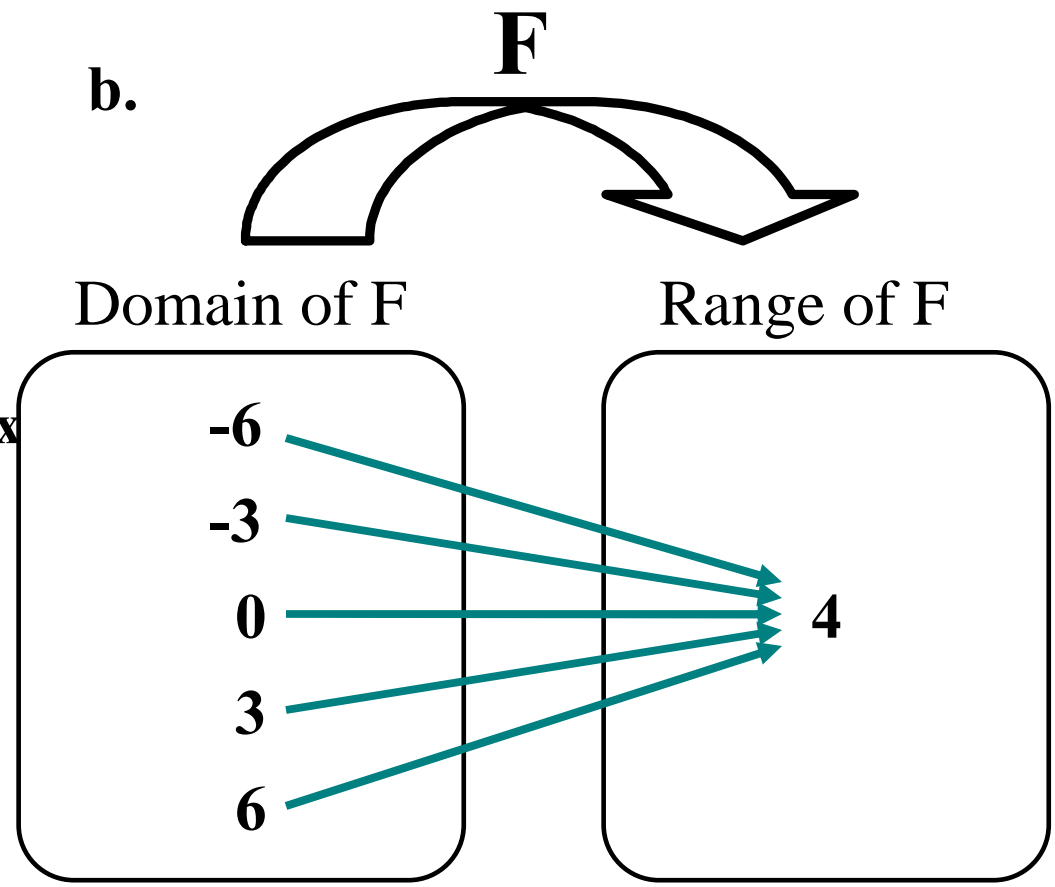

General Algebra II Unit 6 Class WS #1

Relation: A relation is a set of ordered pairs.

A relation is given using a graph in each problem.

(b) Complete the mapping diagram for the relation.

4. F = { (-6, 4) , (-3, 4) , (0, 4) , (3, 4) , (6, 4) }

Graph of F

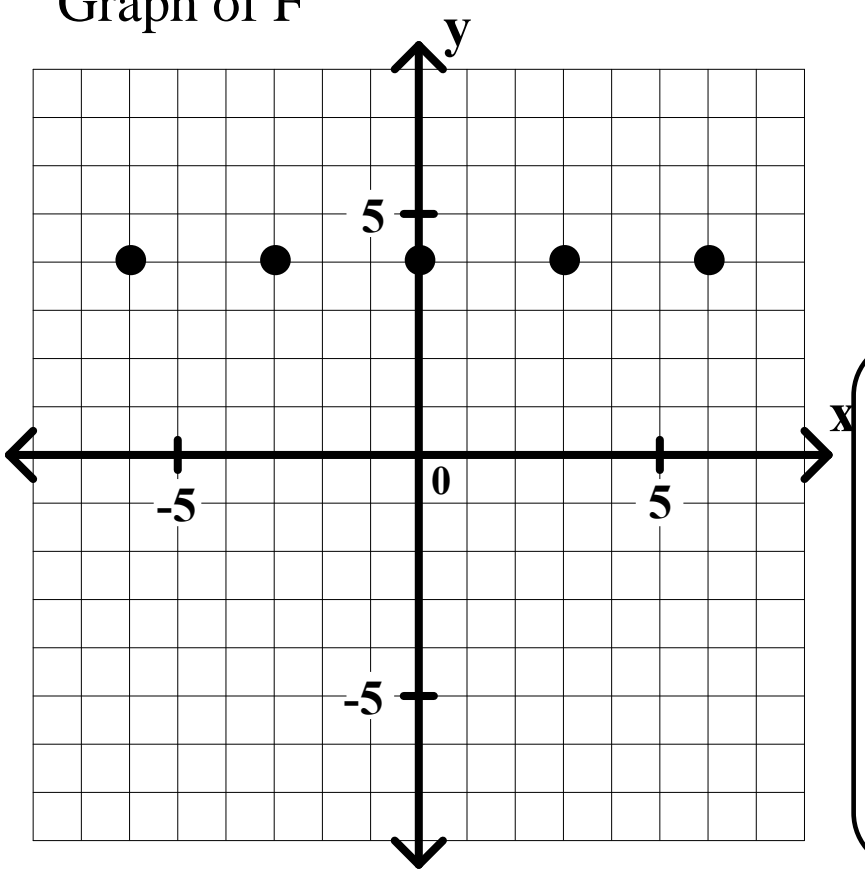

b.

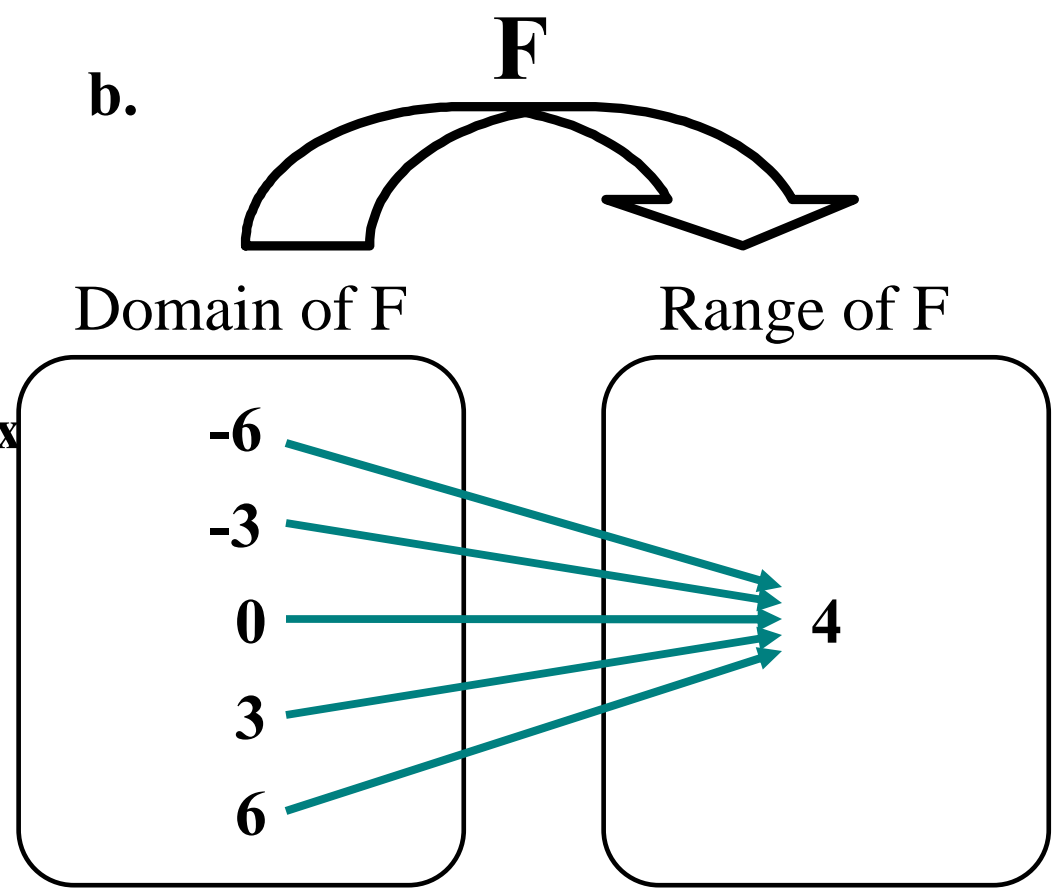

Relation: A relation is a set of ordered pairs.

A relation is given using a mapping diagram in each problem.

(a) Describe the relation using the listing method.

(b) Graph the relation.

General Algebra II Unit 6 Class WS #1

Relation: A relation is a set of ordered pairs.

A relation is given using a mapping diagram in each problem.

(a) Describe the relation using the listing method.

General Algebra II Unit 6 Class WS #1

Relation: A relation is a set of ordered pairs.

A relation is given using a mapping diagram in each problem.

(a)

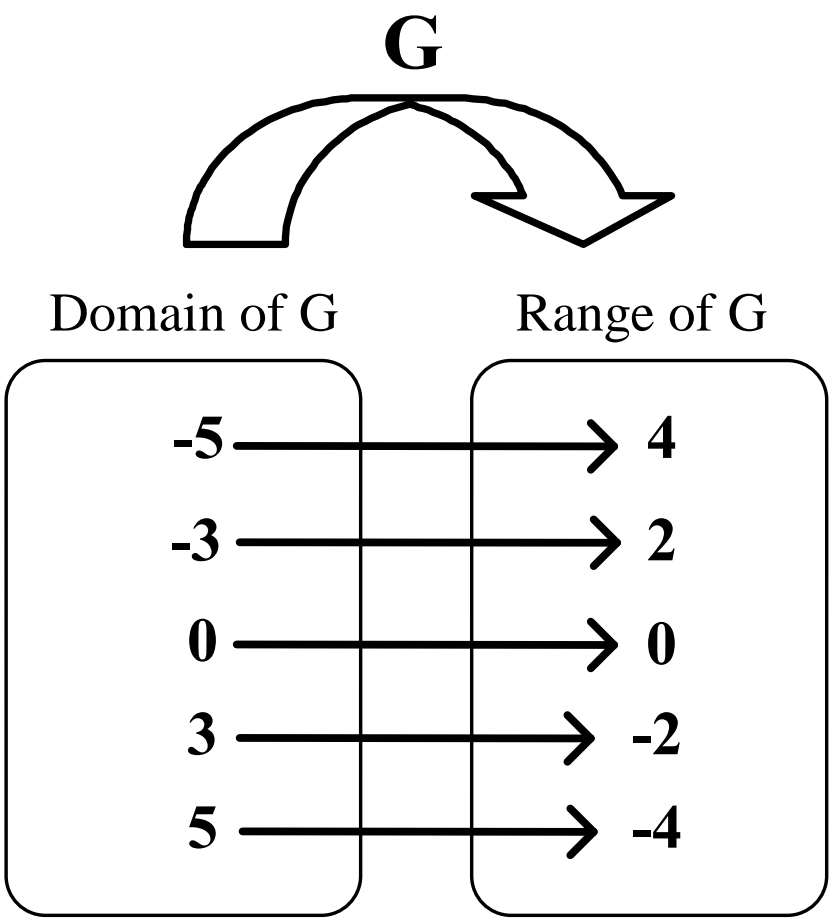

Describe the relation using the listing method.

General Algebra II Unit 6 Class WS #1

Relation: A relation is a set of ordered pairs.

A relation is given using a mapping diagram in each problem.

(a) Describe the relation using the listing method.

5. _____

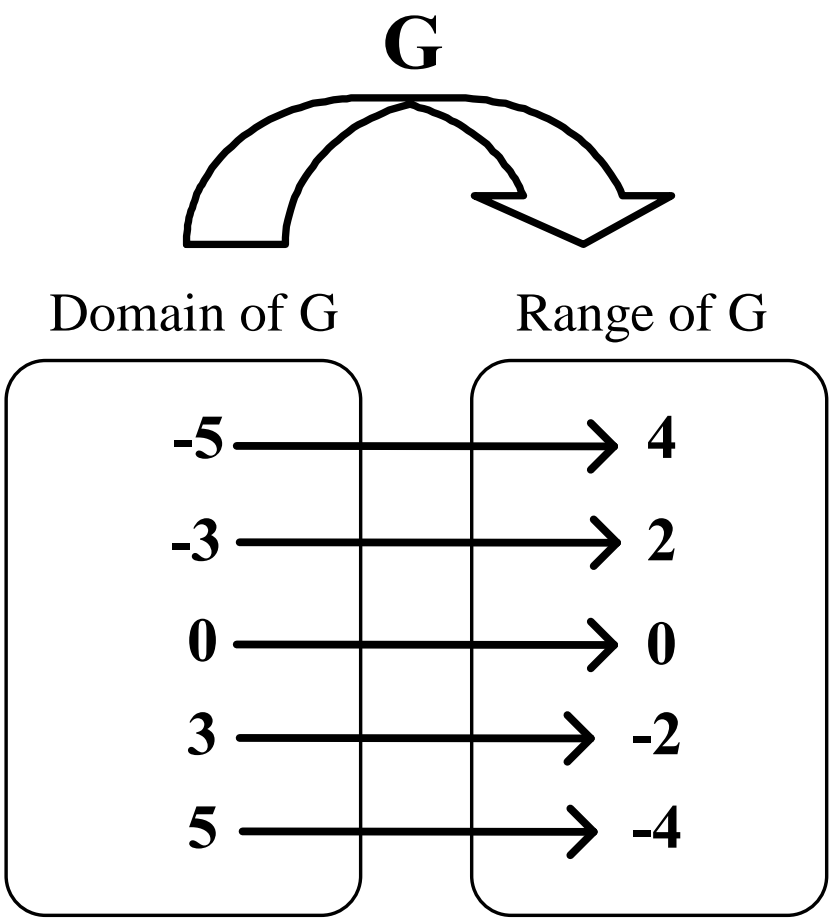

General Algebra II Unit 6 Class WS #1

Relation: A relation is a set of ordered pairs.

A relation is given using a mapping diagram in each problem.

(a) Describe the relation using the listing method.

5. G = _____

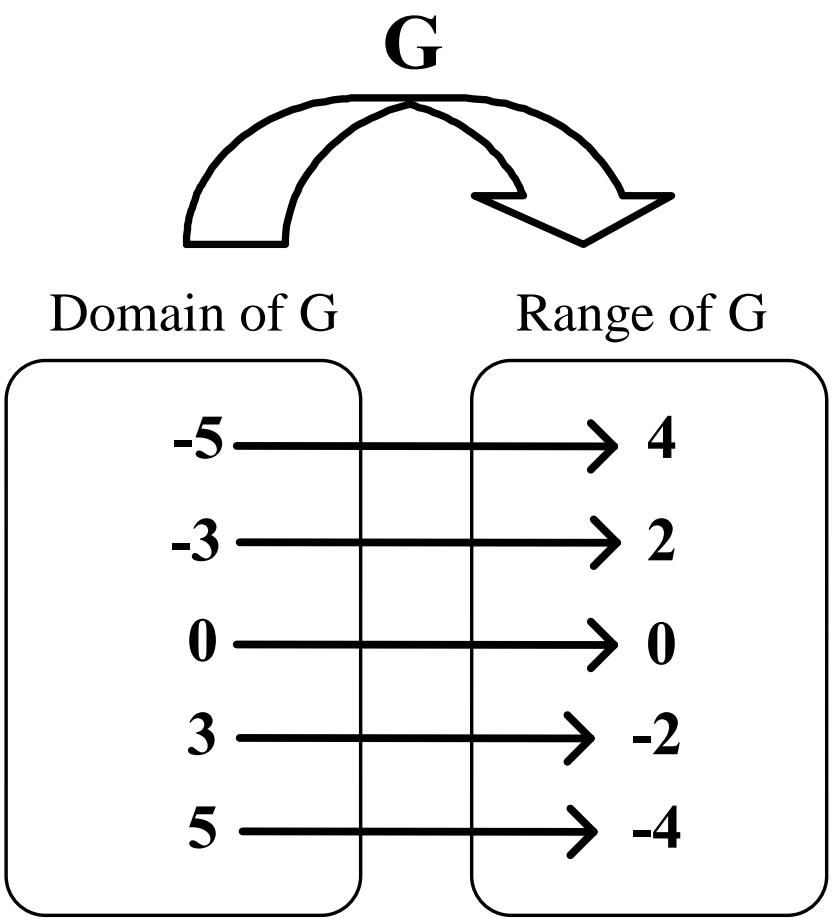

General Algebra II Unit 6 Class WS #1

Relation: A relation is a set of ordered pairs.

A relation is given using a mapping diagram in each problem.

(a) Describe the relation using the listing method.

5. G = { _____

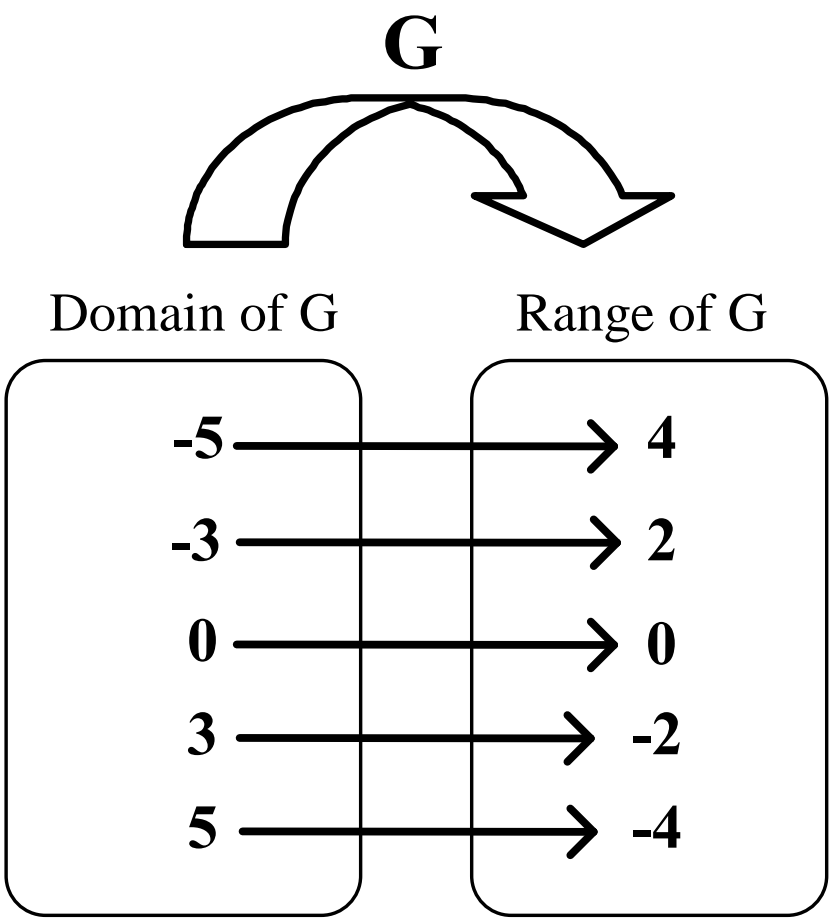

Relation: A relation is a set of ordered pairs.

A relation is given using a mapping diagram in each problem.

(a) Describe the relation using the listing method.

5. G = { _____

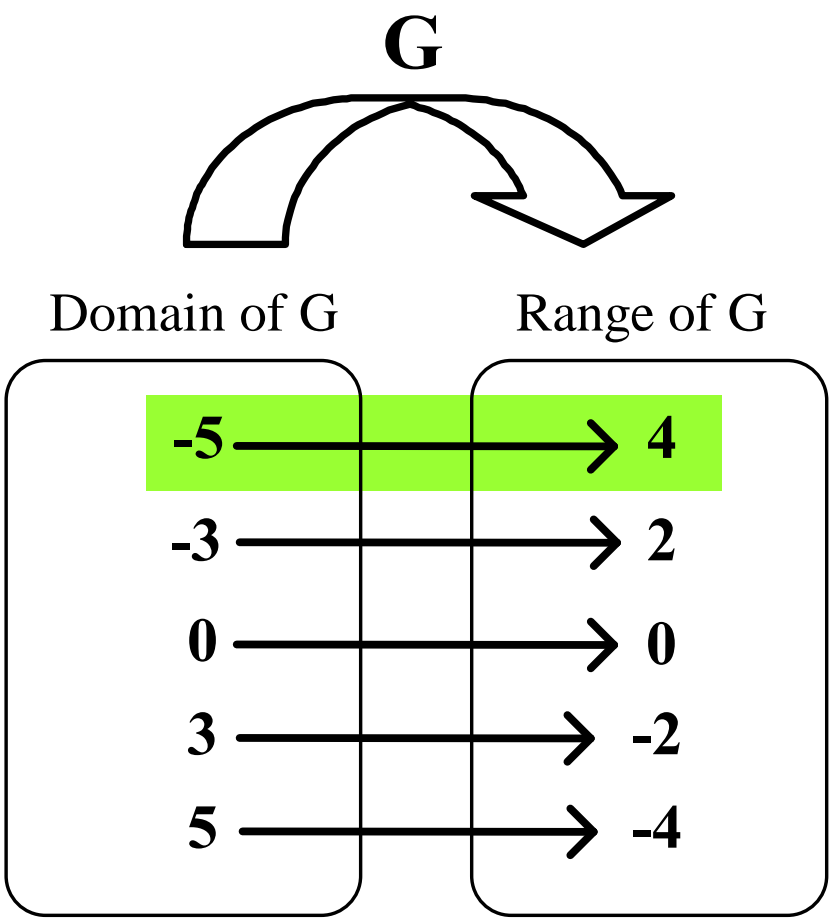

General Algebra II Unit 6 Class WS #1

Relation: A relation is a set of ordered pairs.

A relation is given using a mapping diagram in each problem.

(a) Describe the relation using the listing method.

5.

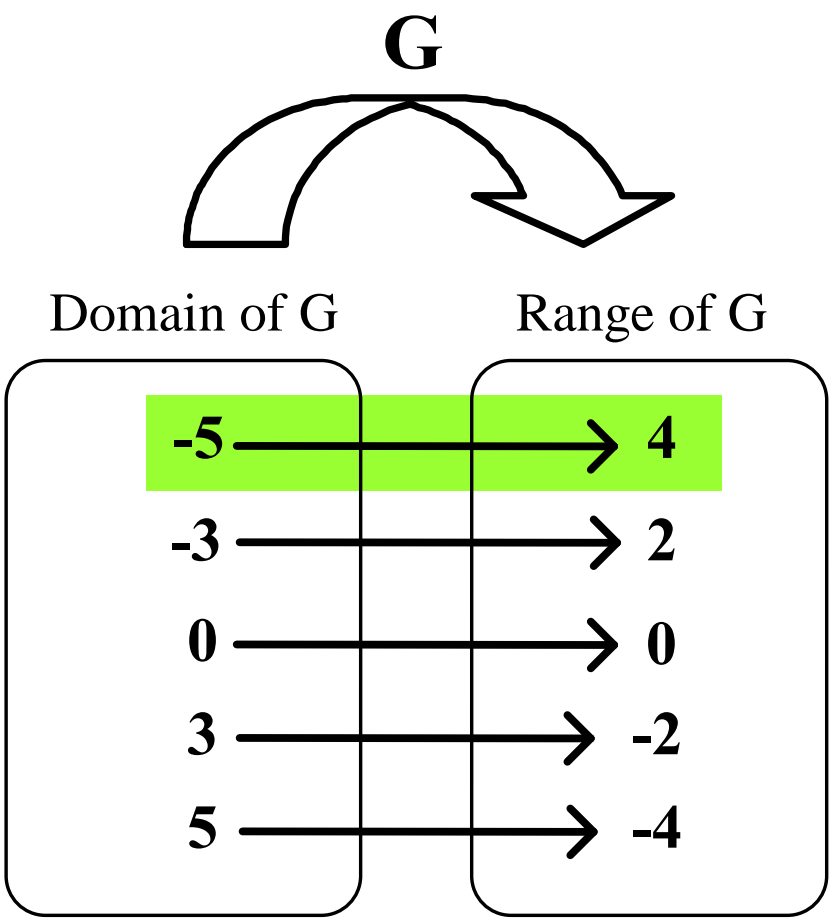

G = { (-5, _____

General Algebra II Unit 6 Class WS #1

Relation: A relation is a set of ordered pairs.

A relation is given using a mapping diagram in each problem.

(a) Describe the relation using the listing method.

5.

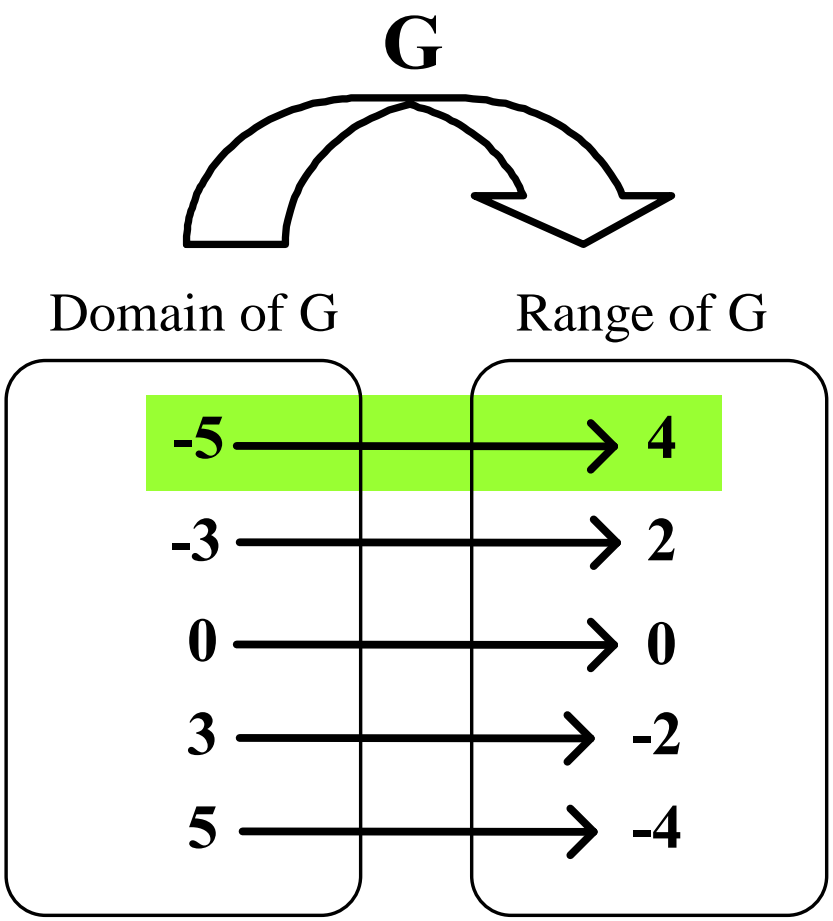

G = { (-5, 4)

General Algebra II Unit 6 Class WS #1

Relation: A relation is a set of ordered pairs.

A relation is given using a mapping diagram in each problem.

(a) Describe the relation using the listing method.

5.

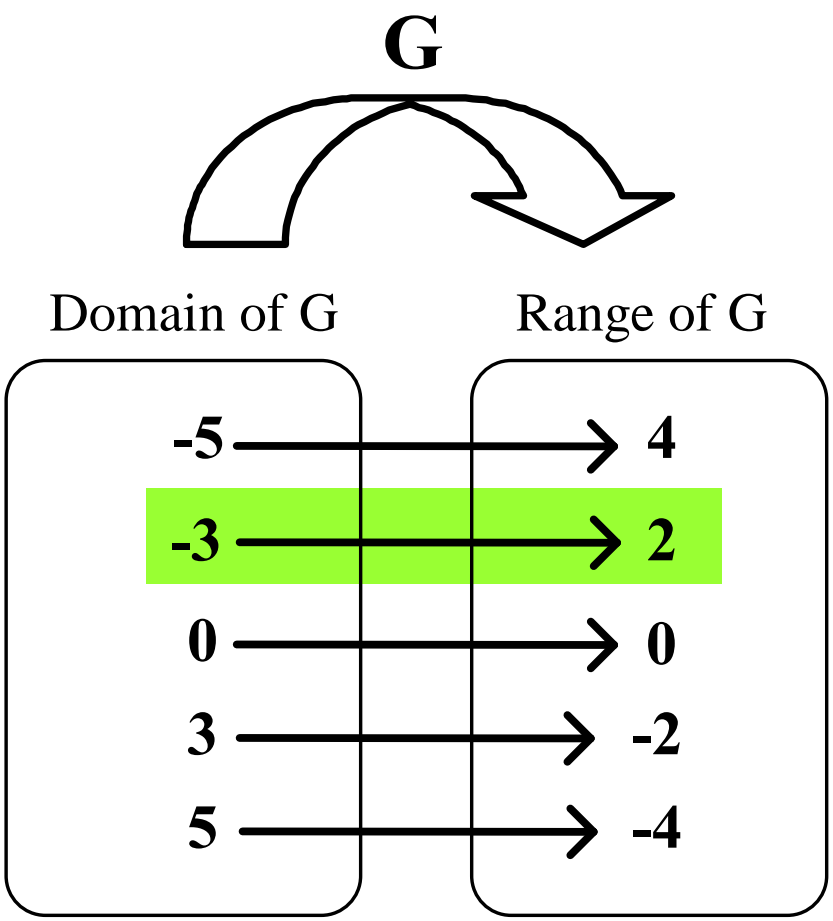

G = { (-5, 4)

General Algebra II Unit 6 Class WS #1

Relation: A relation is a set of ordered pairs.

A relation is given using a mapping diagram in each problem.

(a) Describe the relation using the listing method.

5.

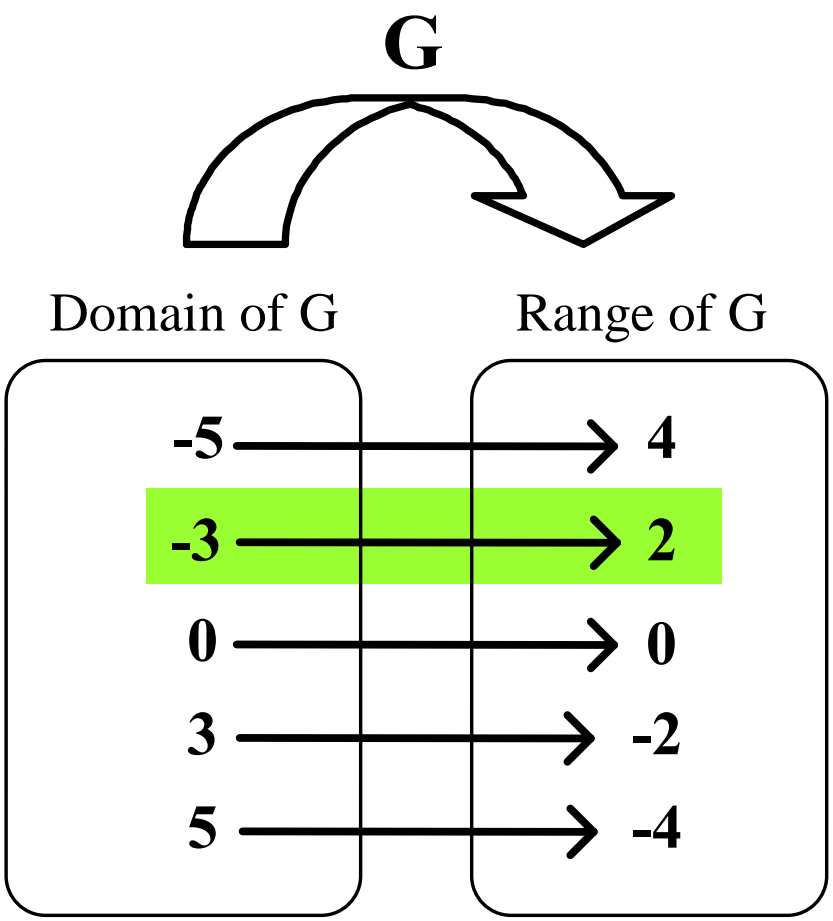

G = { (-5, 4) ,

General Algebra II Unit 6 Class WS #1

Relation: A relation is a set of ordered pairs.

A relation is given using a mapping diagram in each problem.

(a) Describe the relation using the listing method.

5.

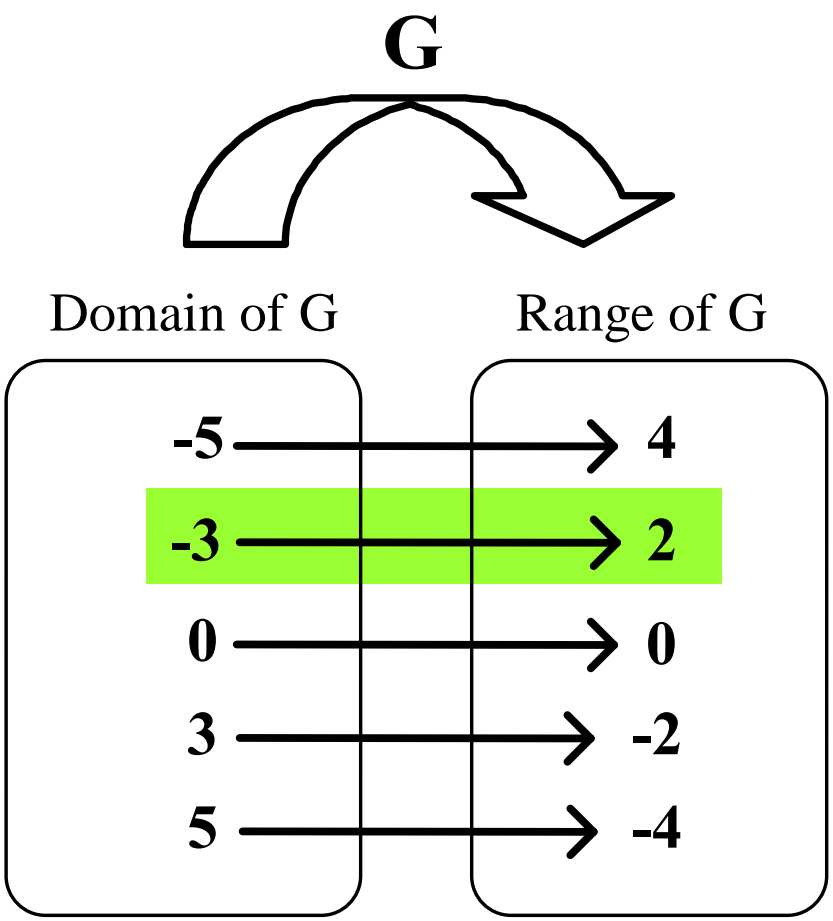

G = { (-5, 4) , (-3,

General Algebra II Unit 6 Class WS #1

Relation: A relation is a set of ordered pairs.

A relation is given using a mapping diagram in each problem.

(a) Describe the relation using the listing method.

5.

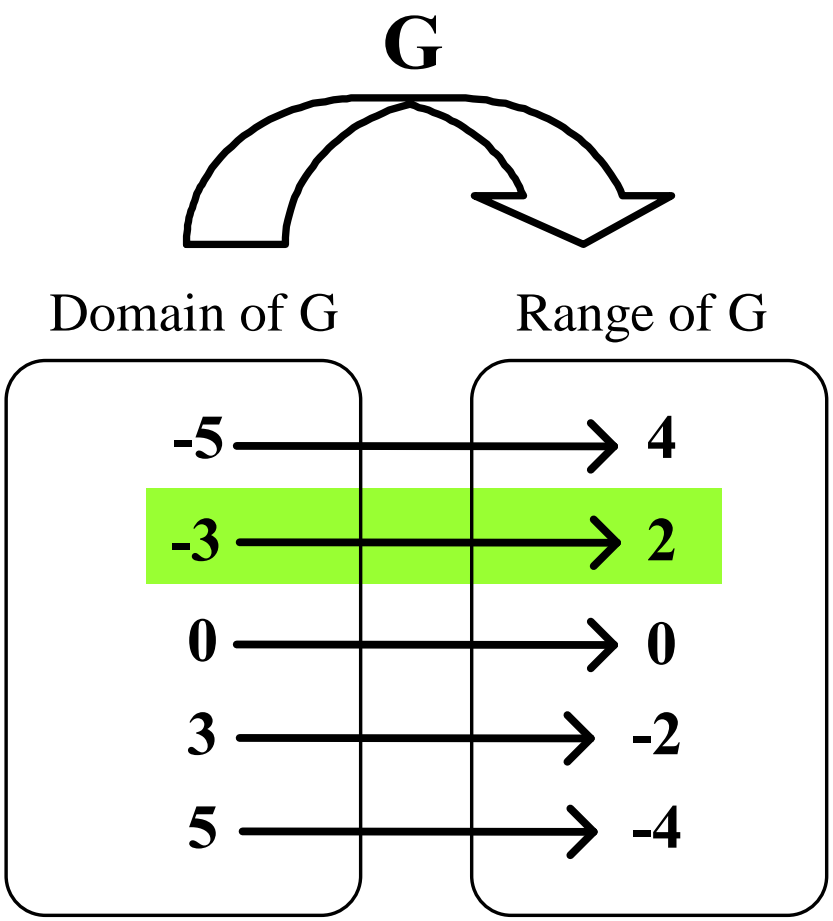

G = { (-5, 4) , (-3, 2)

General Algebra II Unit 6 Class WS #1

Relation: A relation is a set of ordered pairs.

A relation is given using a mapping diagram in each problem.

(a) Describe the relation using the listing method.

5.

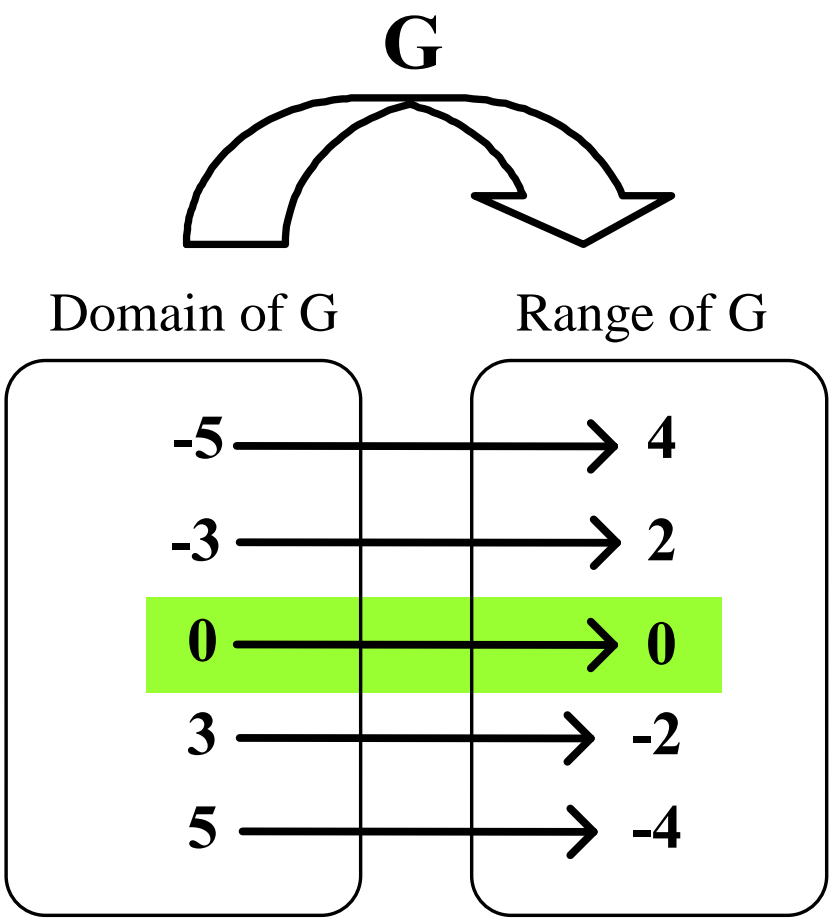

G = { (-5, 4) , (-3, 2)

General Algebra II Unit 6 Class WS #1

Relation: A relation is a set of ordered pairs.

A relation is given using a mapping diagram in each problem.

(a) Describe the relation using the listing method.

5.

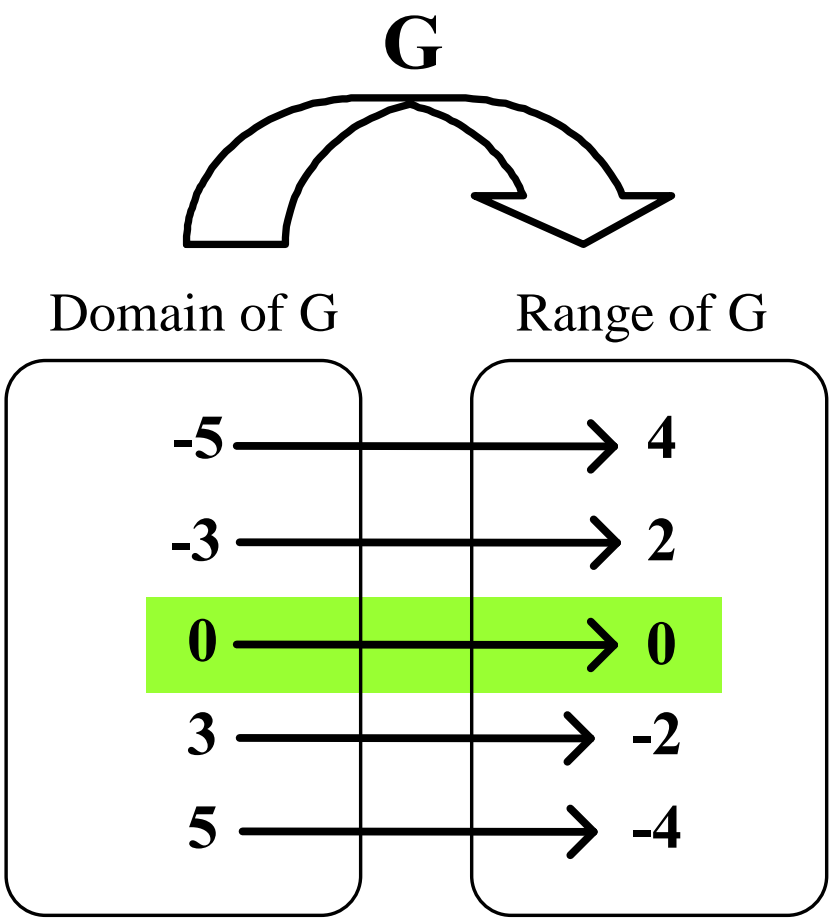

G = { (-5, 4) , (-3, 2) ,

General Algebra II Unit 6 Class WS #1

Relation: A relation is a set of ordered pairs.

A relation is given using a mapping diagram in each problem.

(a) Describe the relation using the listing method.

5.

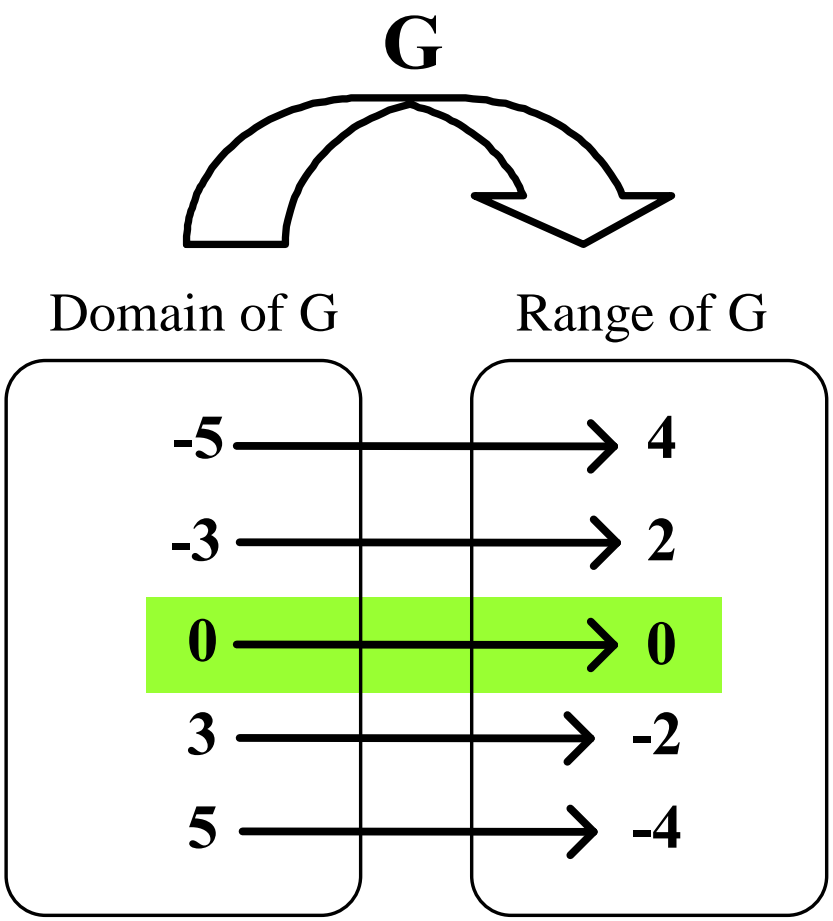

G = { (-5, 4) , (-3, 2) , (0,

General Algebra II Unit 6 Class WS #1

Relation: A relation is a set of ordered pairs.

A relation is given using a mapping diagram in each problem.

(a) Describe the relation using the listing method.

5.

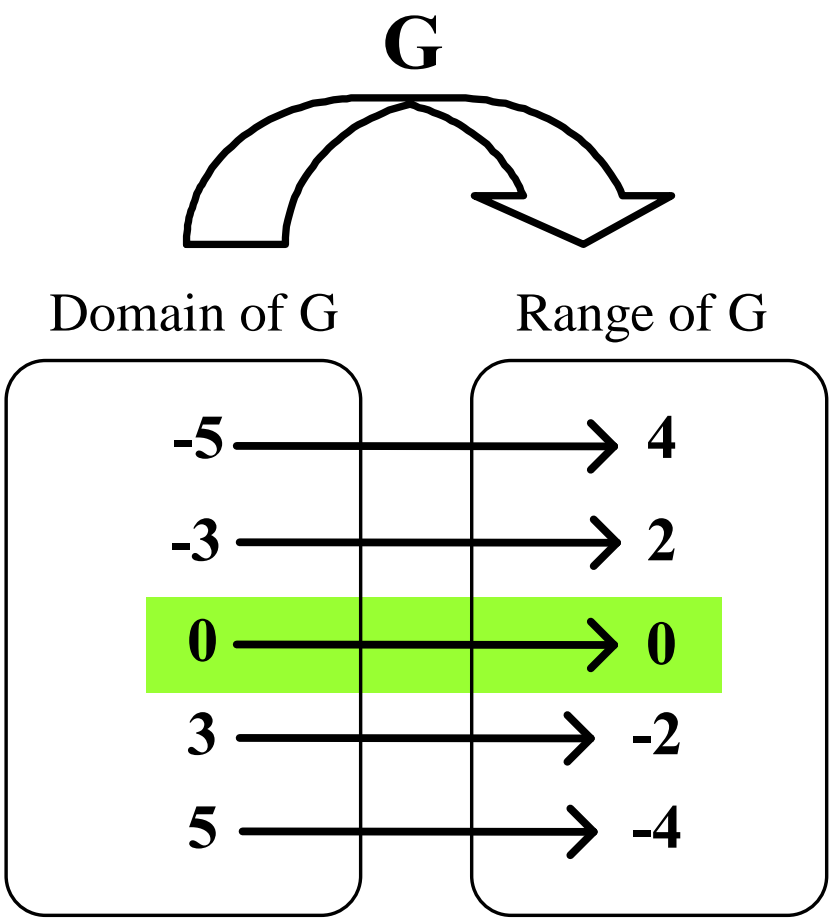

G = { (-5, 4) , (-3, 2) , (0, 0)

General Algebra II Unit 6 Class WS #1

Relation: A relation is a set of ordered pairs.

A relation is given using a mapping diagram in each problem.

(a) Describe the relation using the listing method.

5.

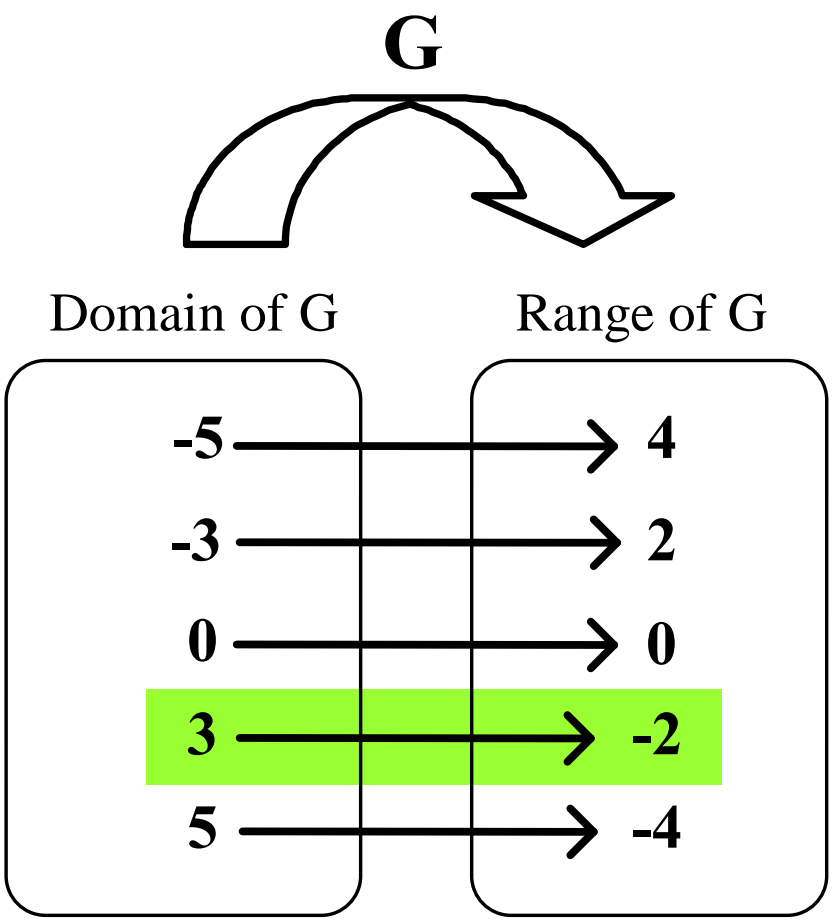

G = { (-5, 4) , (-3, 2) , (0, 0)

General Algebra II Unit 6 Class WS #1

Relation: A relation is a set of ordered pairs.

A relation is given using a mapping diagram in each problem.

(a) Describe the relation using the listing method.

5.

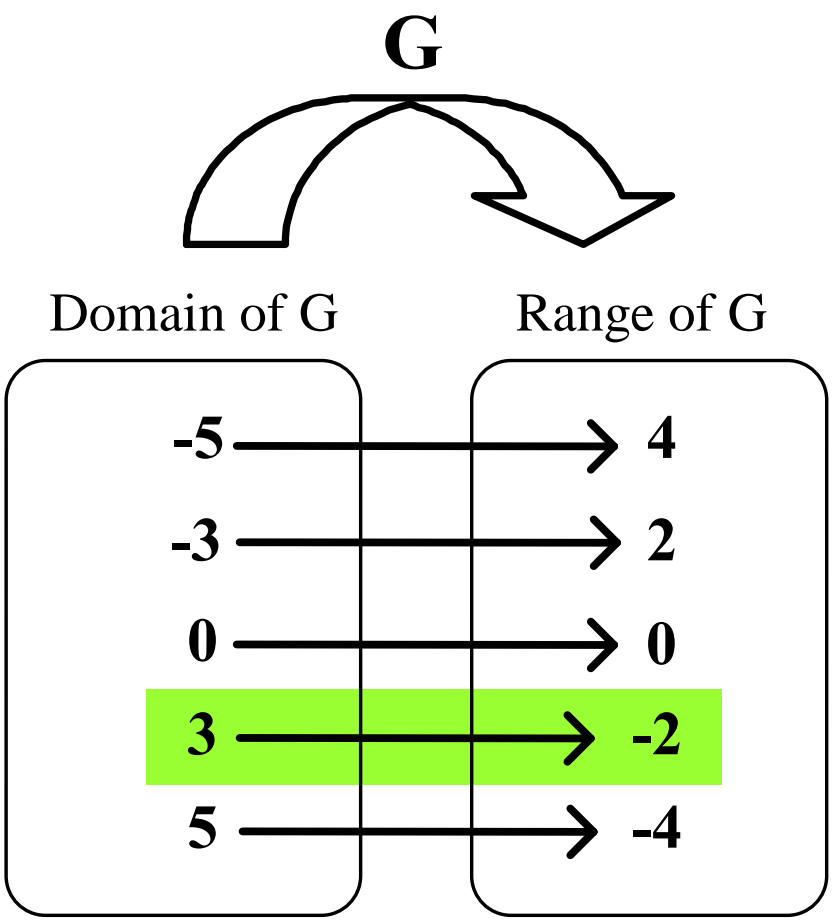

G = { (-5, 4) , (-3, 2) , (0, 0) ,

General Algebra II Unit 6 Class WS #1

Relation: A relation is a set of ordered pairs.

A relation is given using a mapping diagram in each problem.

(a) Describe the relation using the listing method.

5.

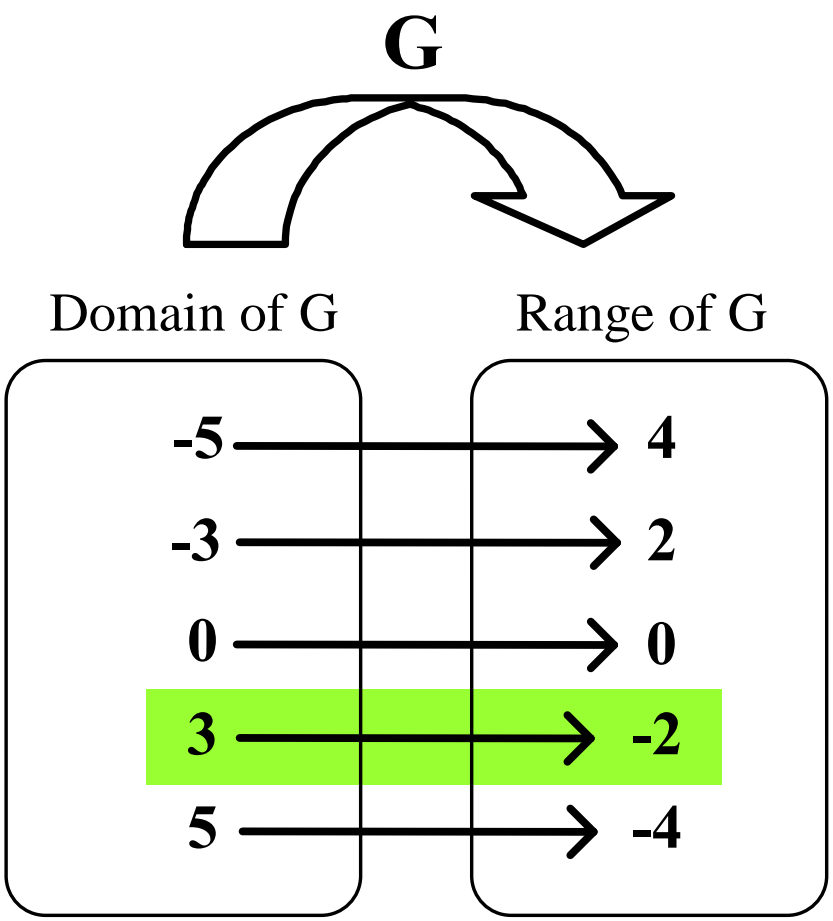

G = { (-5, 4) , (-3, 2) , (0, 0) , (3,

Relation: A relation is a set of ordered pairs.

A relation is given using a mapping diagram in each problem.

(a) Describe the relation using the listing method.

5.

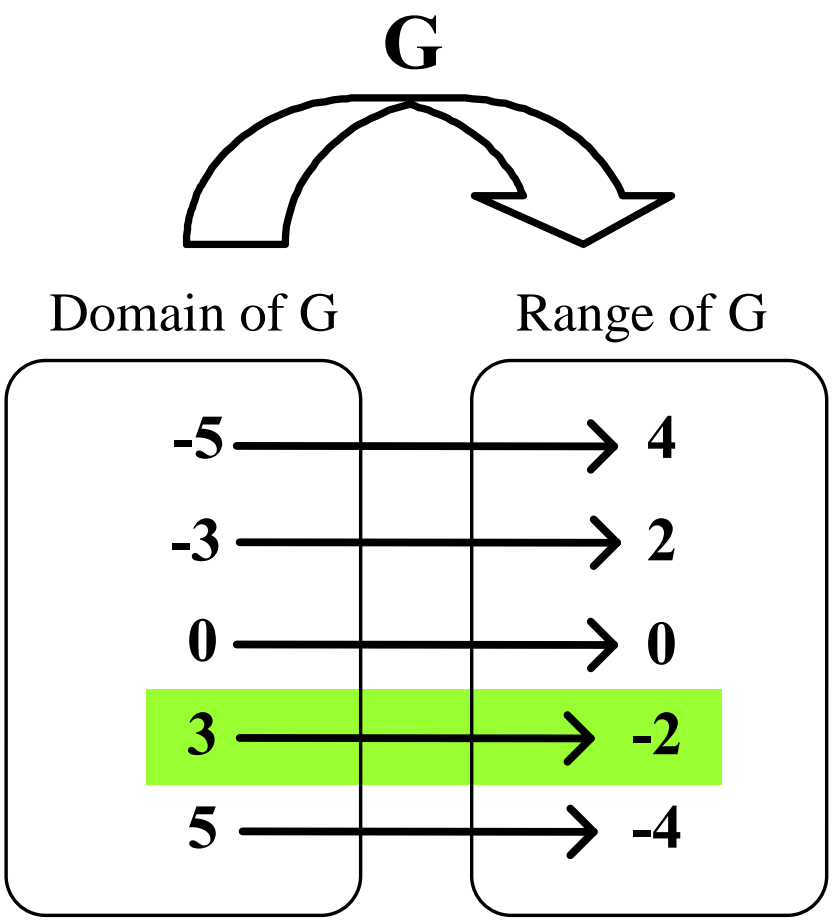

G = { (-5, 4) , (-3, 2) , (0, 0) , (3, -2)

General Algebra II Unit 6 Class WS #1

Relation: A relation is a set of ordered pairs.

A relation is given using a mapping diagram in each problem.

(a) Describe the relation using the listing method.

5.

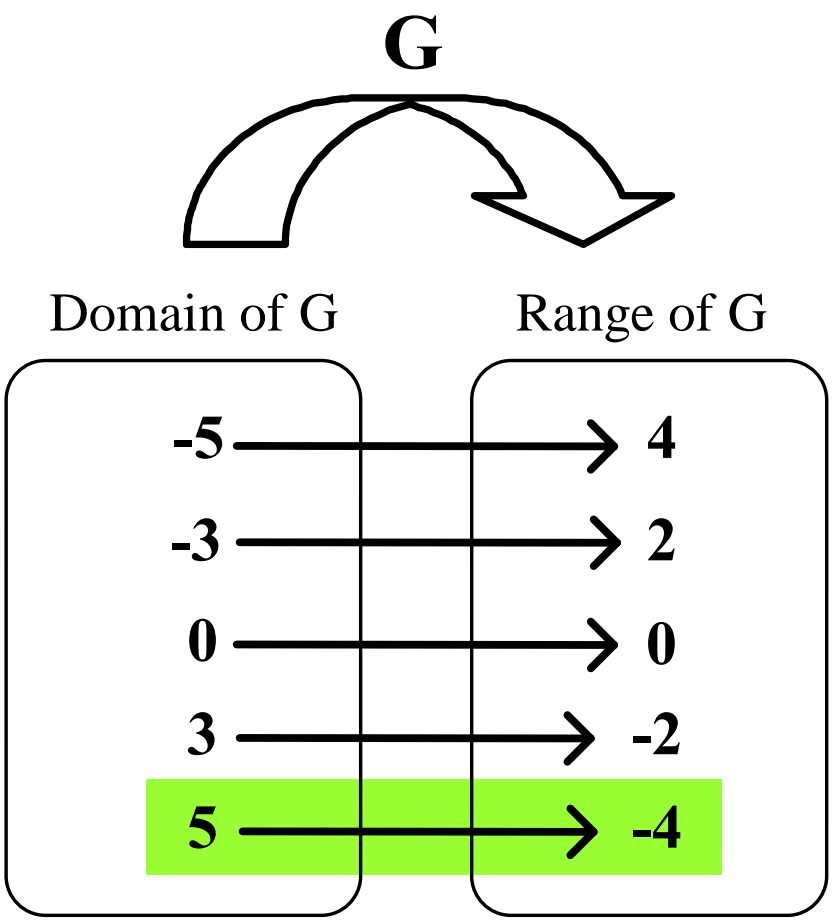

G = { (-5, 4) , (-3, 2) , (0, 0) , (3, -2)

General Algebra II Unit 6 Class WS #1

Relation: A relation is a set of ordered pairs.

A relation is given using a mapping diagram in each problem.

(a) Describe the relation using the listing method.

5.

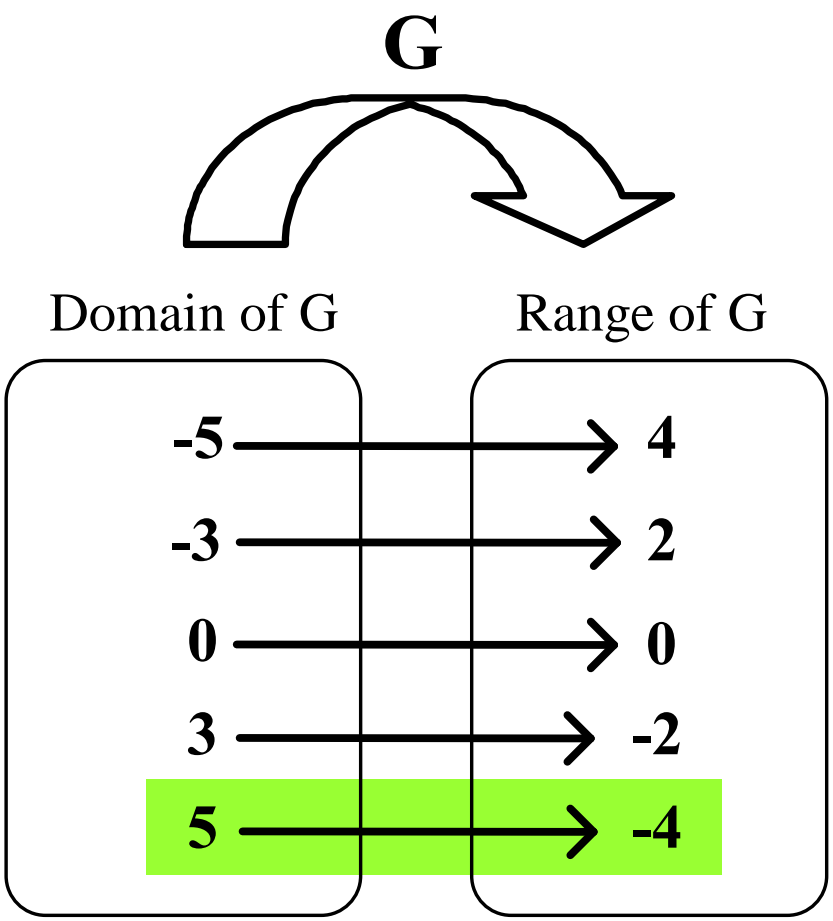

G = { (-5, 4) , (-3, 2) , (0, 0) , (3, -2) ,

General Algebra II Unit 6 Class WS #1

Relation: A relation is a set of ordered pairs.

A relation is given using a mapping diagram in each problem.

(a) Describe the relation using the listing method.

5.

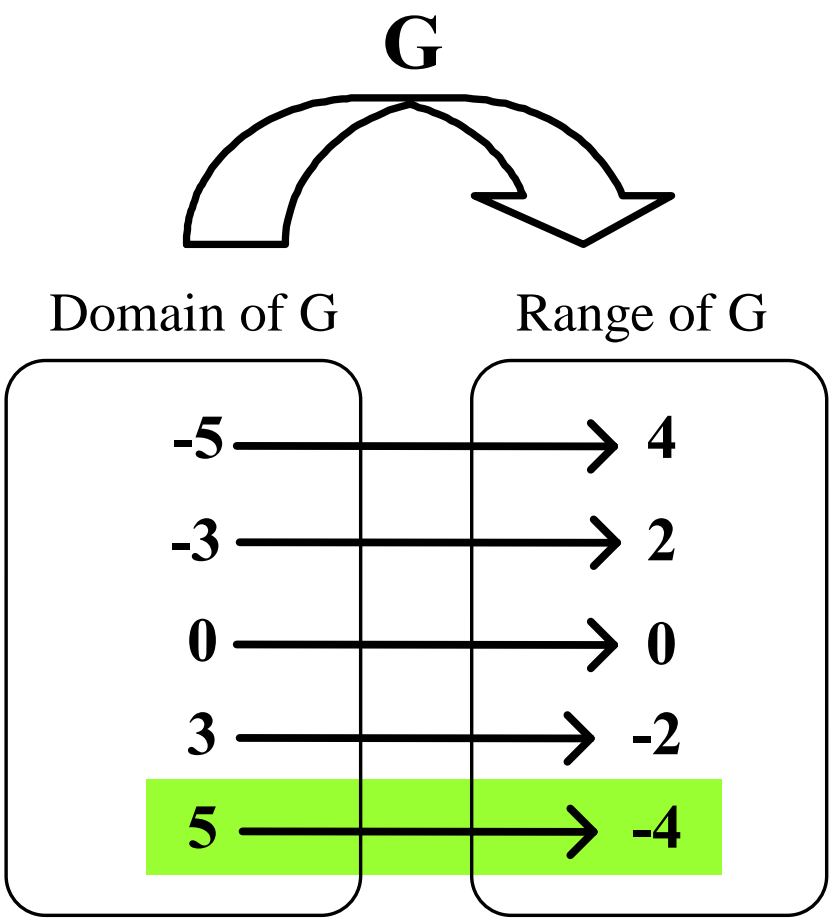

G = { (-5, 4) , (-3, 2) , (0, 0) , (3, -2) , (5,

General Algebra II Unit 6 Class WS #1

Relation: A relation is a set of ordered pairs.

A relation is given using a mapping diagram in each problem.

(a) Describe the relation using the listing method.

5.

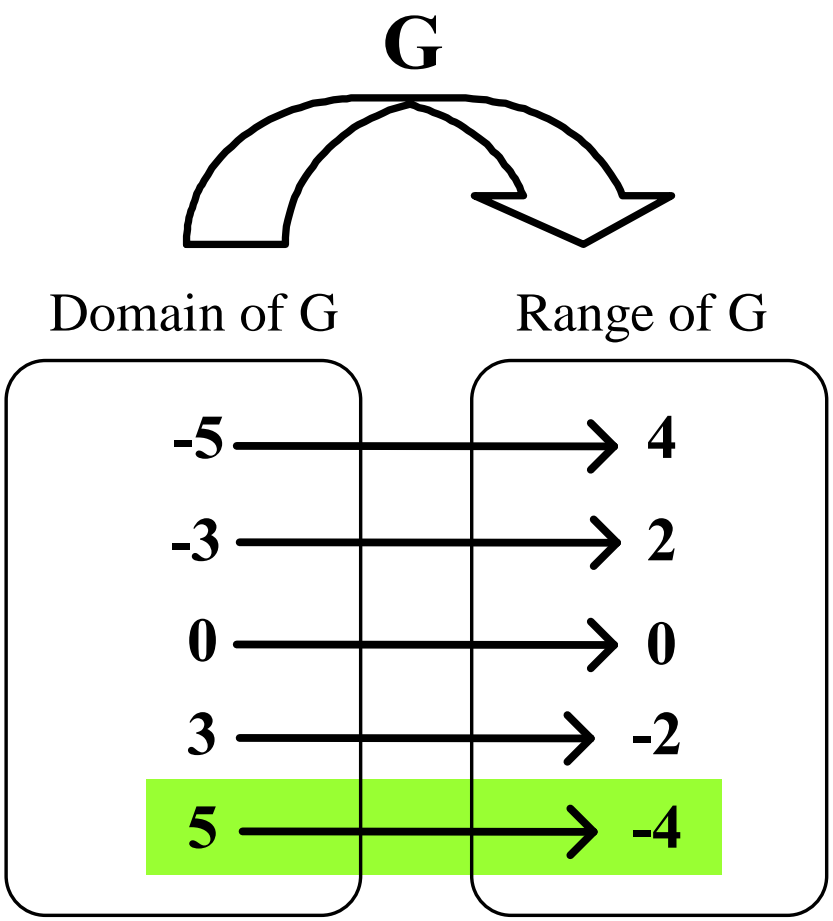

G = { (-5, 4) , (-3, 2) , (0, 0) , (3, -2) , (5, -4)

General Algebra II Unit 6 Class WS #1

Relation: A relation is a set of ordered pairs.

A relation is given using a mapping diagram in each problem.

(a) Describe the relation using the listing method.

5.

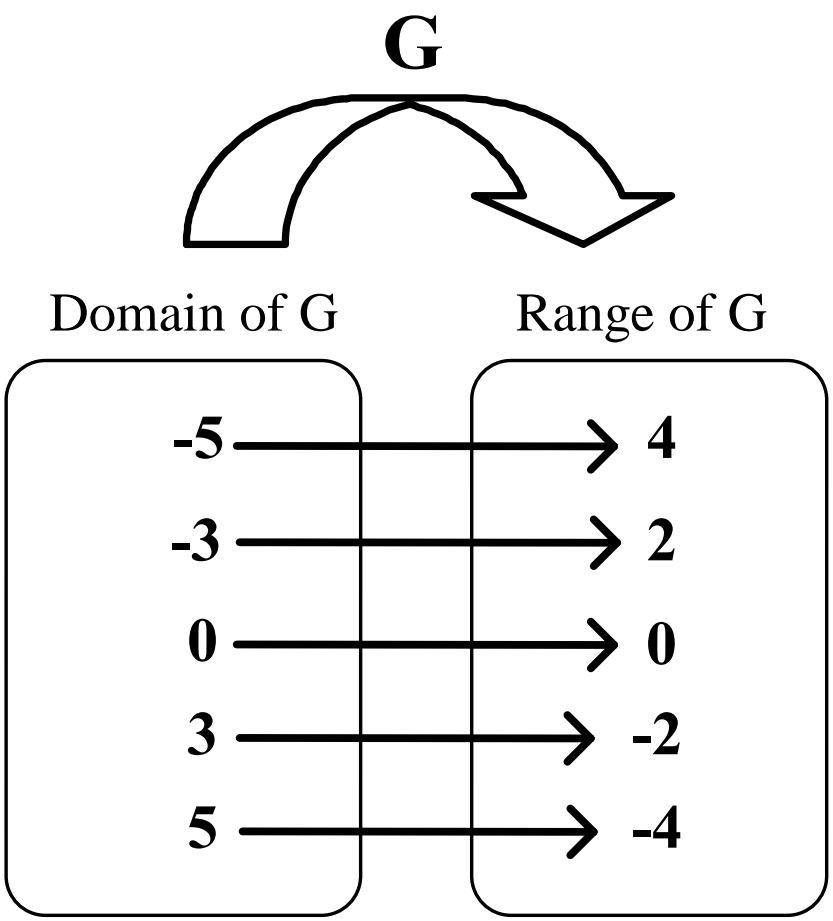

G = { (-5, 4) , (-3, 2) , (0, 0) , (3, -2) , (5, -4)

Relation: A relation is a set of ordered pairs.

A relation is given using a mapping diagram in each problem.

(a) Describe the relation using the listing method.

5.

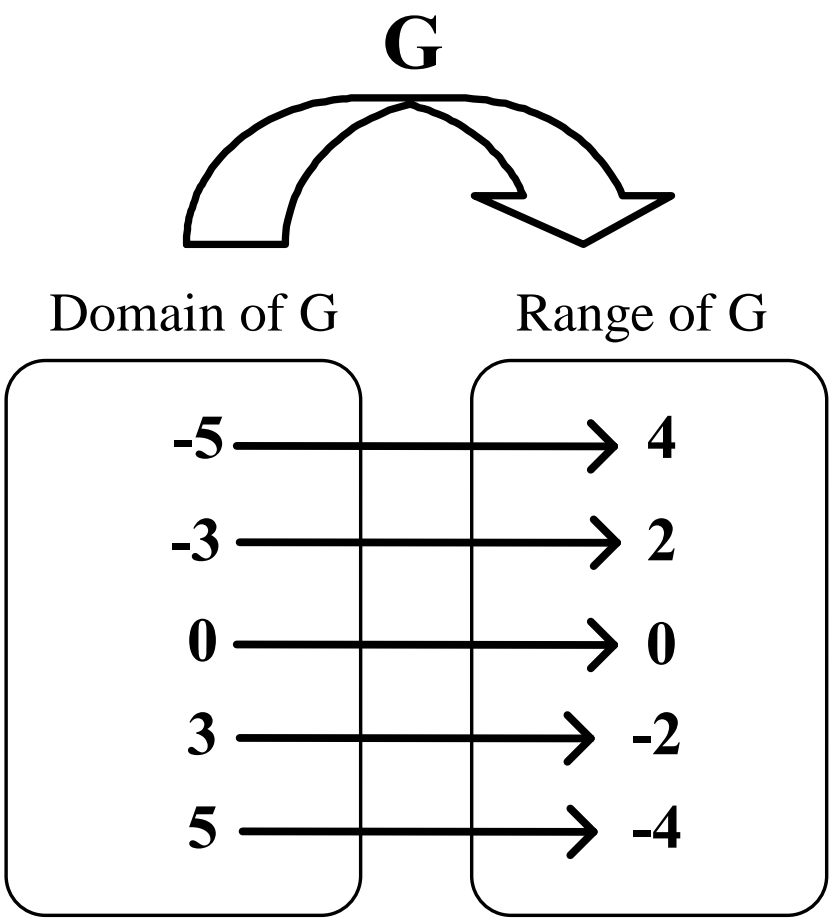

G = { (-5, 4) , (-3, 2) , (0, 0) , (3, -2) , (5, -4) }

General Algebra II Unit 6 Class WS #1

Relation: A relation is a set of ordered pairs.

A relation is given using a mapping diagram in each problem.

(b)

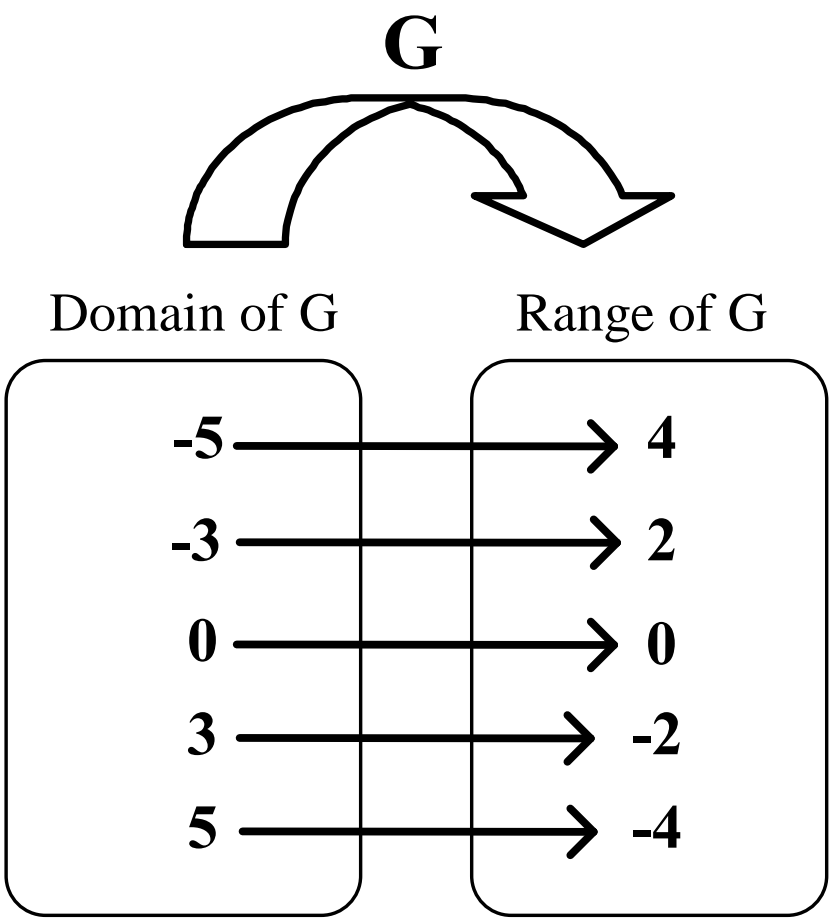

Graph the relation.

5. G = { (-5, 4) , (-3, 2) , (0, 0) , (3, -2) , (5, -4) }

General Algebra II Unit 6 Class WS #1

Relation: A relation is a set of ordered pairs.

A relation is given using a mapping diagram in each problem.

(b)

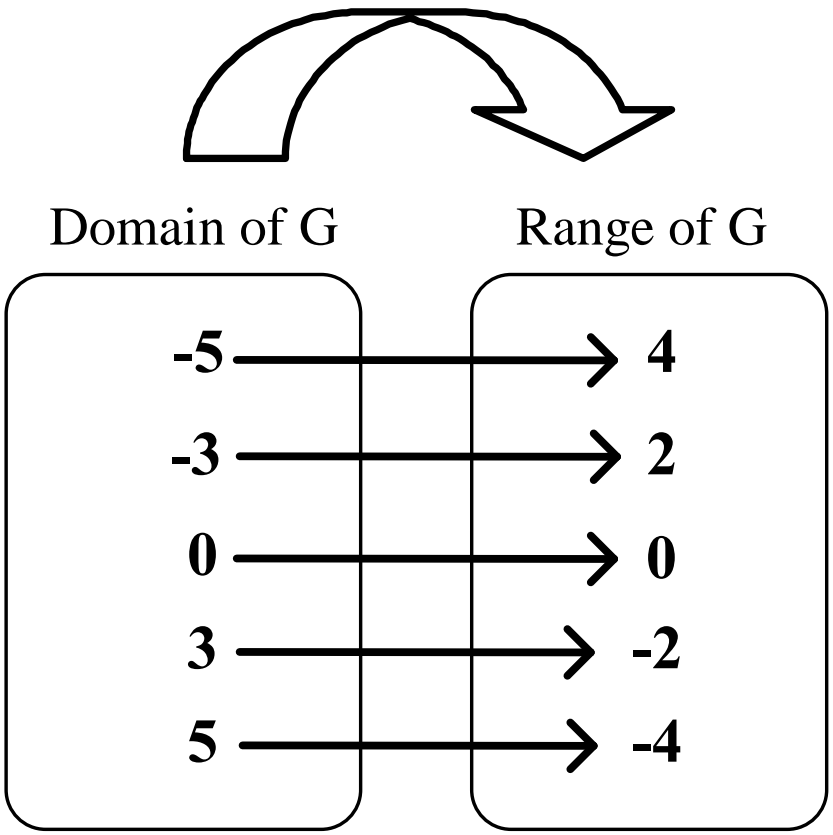

Graph the relation.

5. G = { (-5, 4) , (-3, 2) , (0, 0) , (3, -2) , (5, -4) }

G

b.

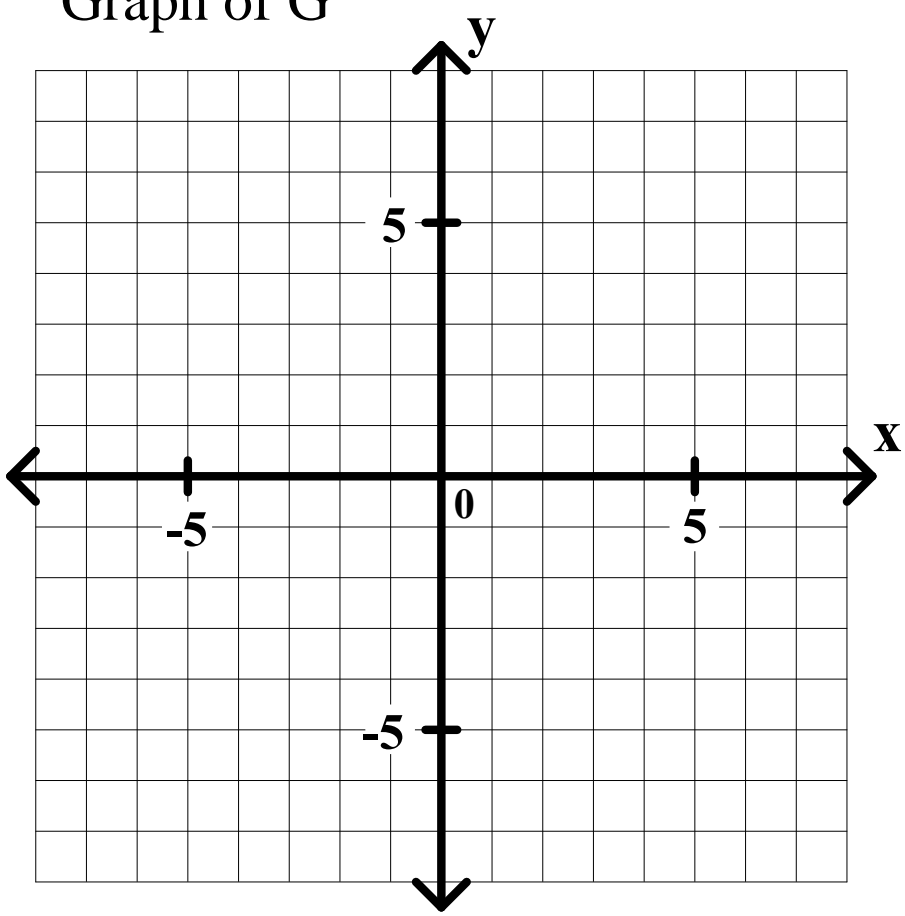

Graph of G

General Algebra II Unit 6 Class WS #1

Relation: A relation is a set of ordered pairs.

A relation is given using a mapping diagram in each problem.

(b)

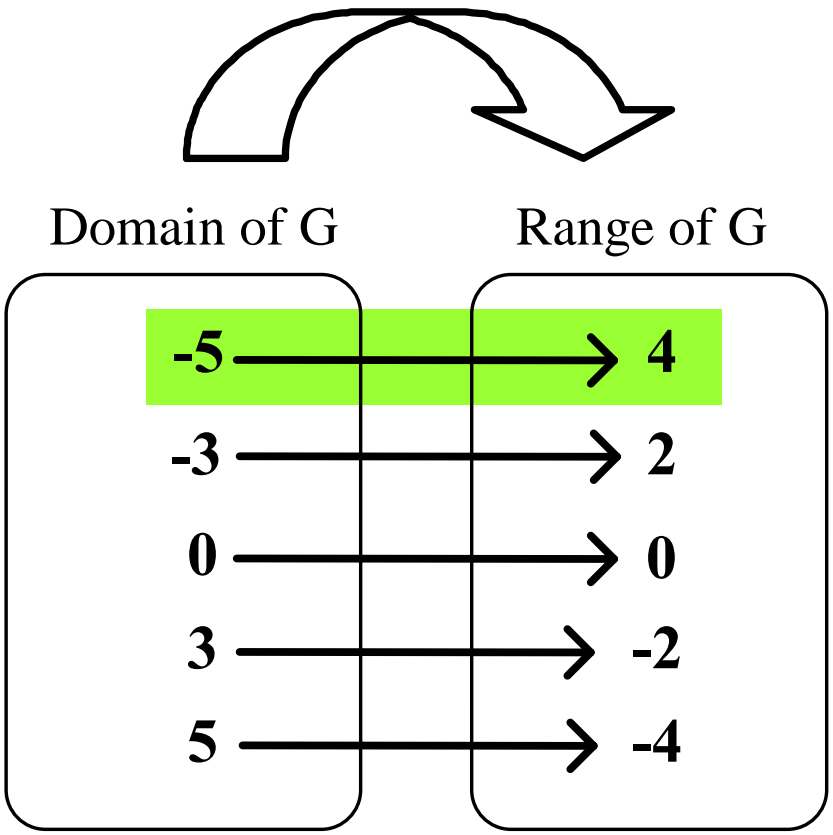

Graph the relation.

5. G = { (-5, 4) , (-3, 2) , (0, 0) , (3, -2) , (5, -4) }

G

b.

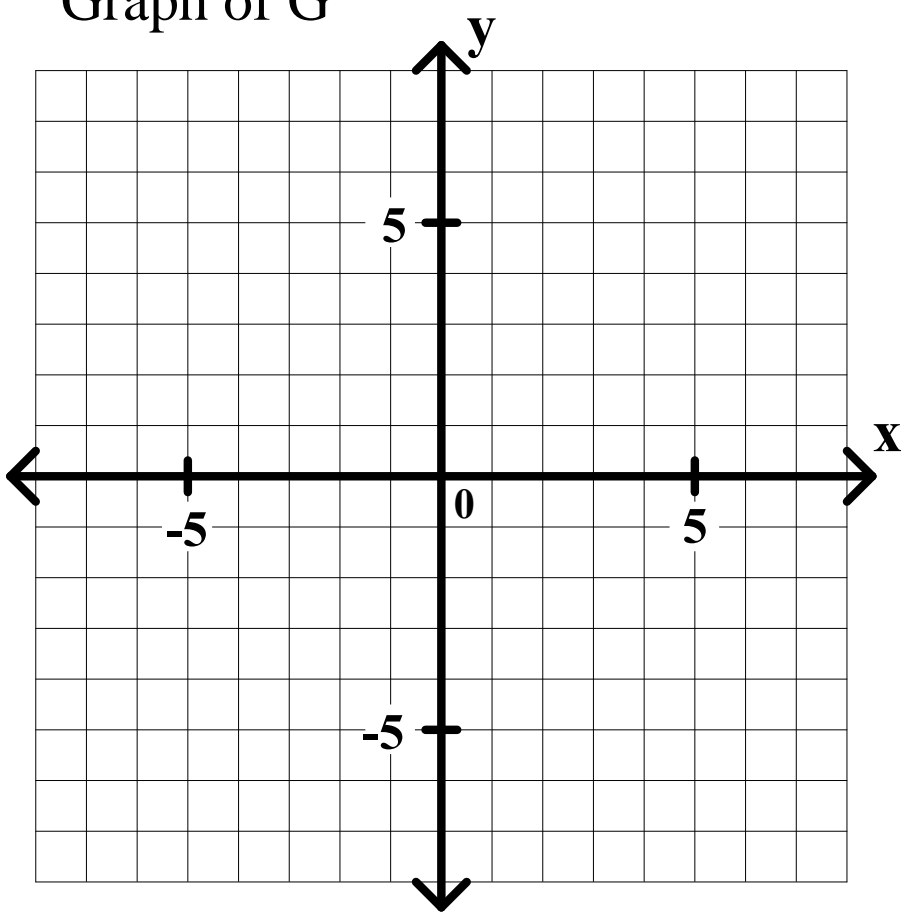

Graph of G

General Algebra II Unit 6 Class WS #1

Relation: A relation is a set of ordered pairs.

A relation is given using a mapping diagram in each problem.

(b) Graph the relation.

5.

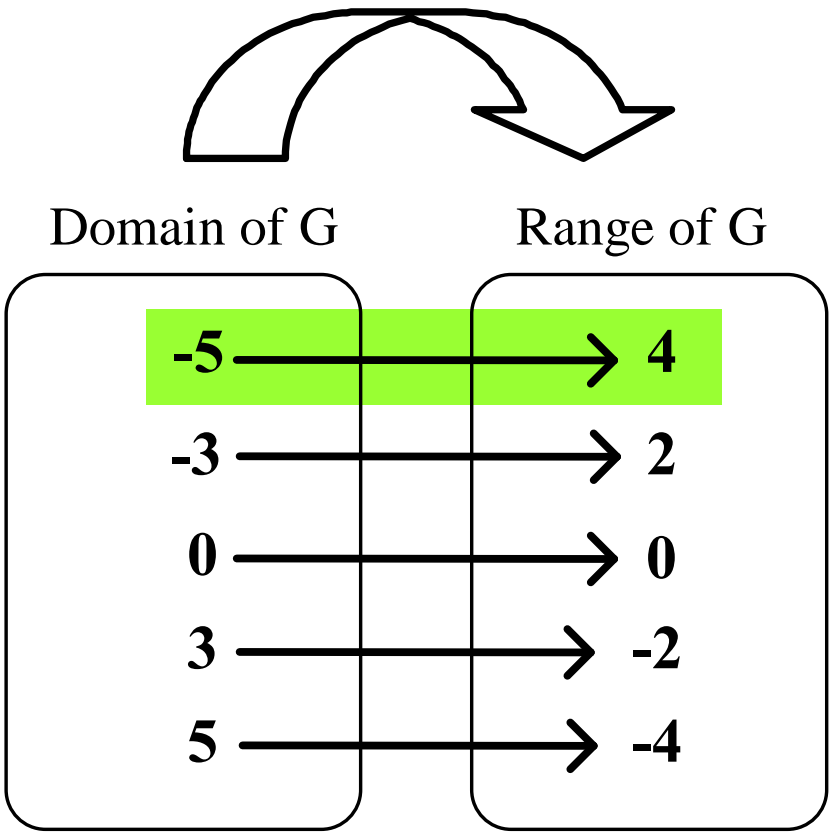

G = { (-5, 4) , (-3, 2) , (0, 0) , (3, -2) , (5, -4) }

G

b.

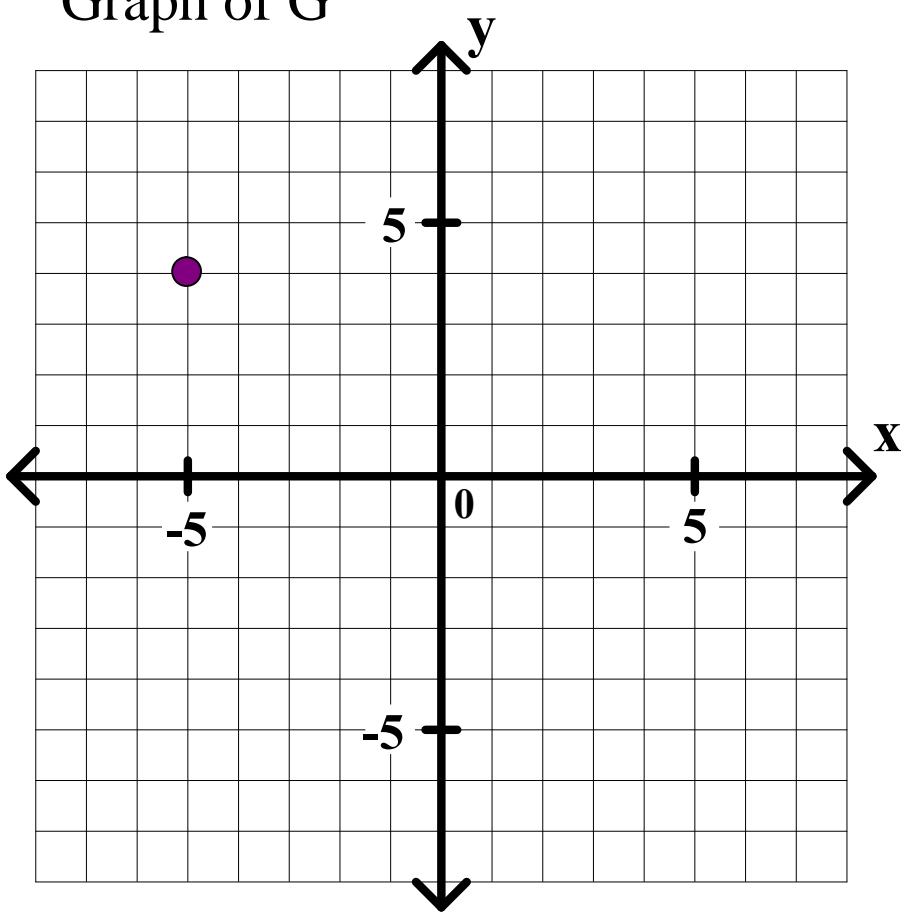

Graph of G

General Algebra II Unit 6 Class WS #1

Relation: A relation is a set of ordered pairs.

A relation is given using a mapping diagram in each problem.

(b) Graph the relation.

5.

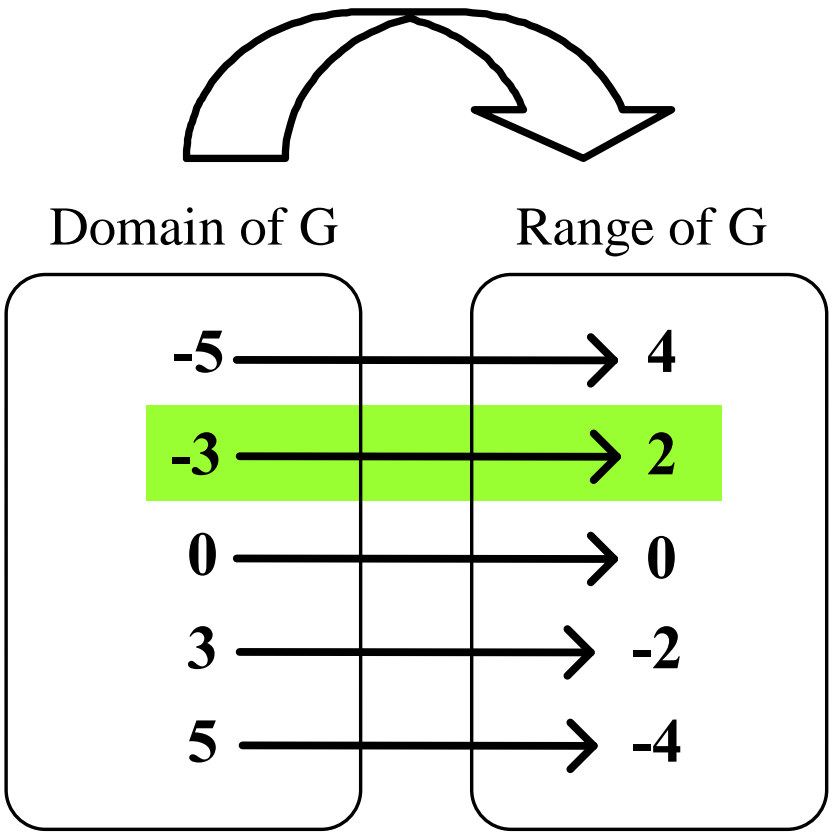

G = { (-5, 4) , (-3, 2) , (0, 0) , (3, -2) , (5, -4) }

G

b.

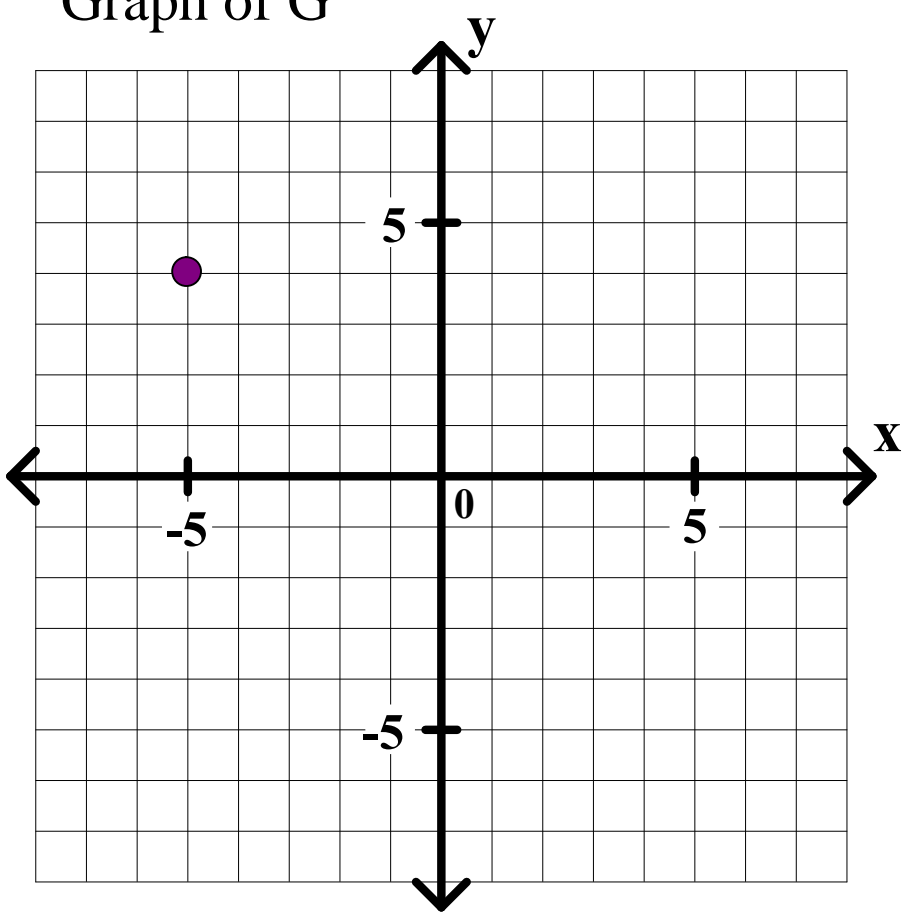

Graph of G

General Algebra II Unit 6 Class WS #1

Relation: A relation is a set of ordered pairs.

A relation is given using a mapping diagram in each problem.

(b) Graph the relation.

5.

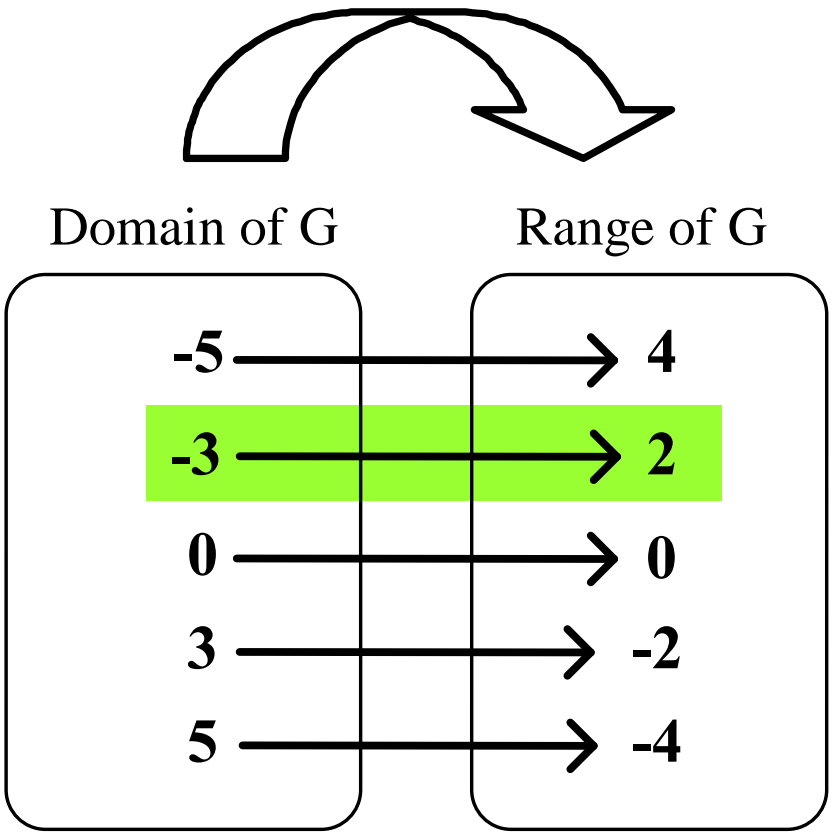

G = { (-5, 4) , (-3, 2) , (0, 0) , (3, -2) , (5, -4) }

G

b.

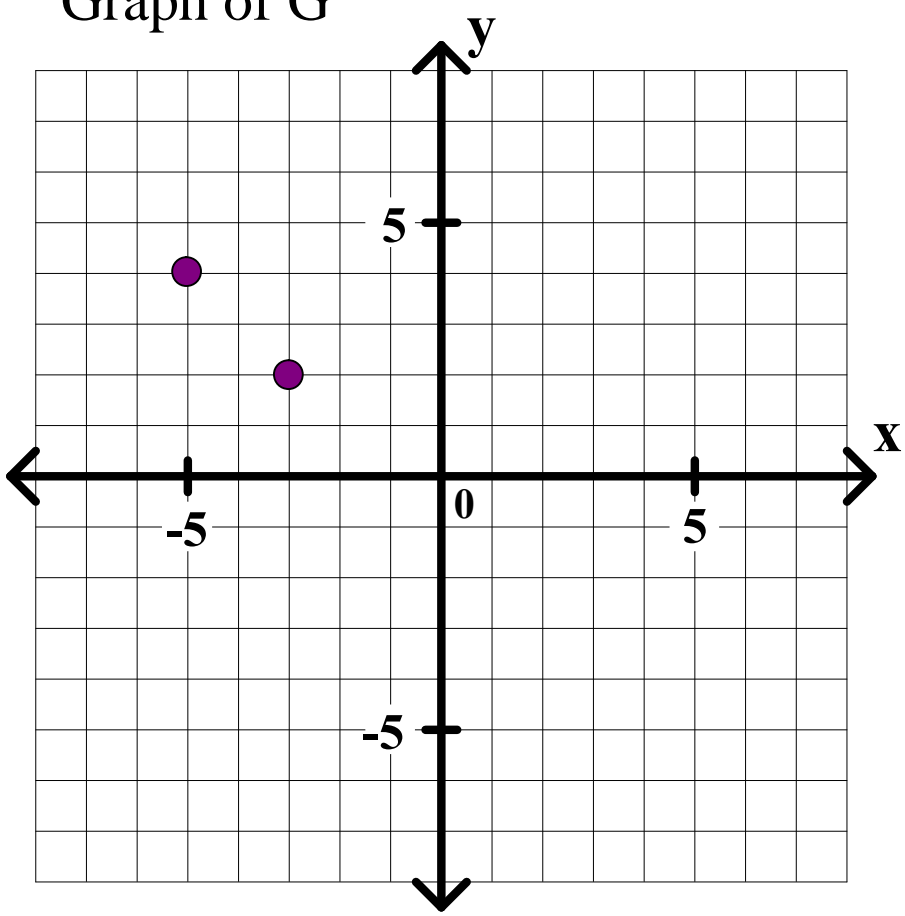

Graph of G

General Algebra II Unit 6 Class WS #1

Relation: A relation is a set of ordered pairs.

A relation is given using a mapping diagram in each problem.

(b) Graph the relation.

5.

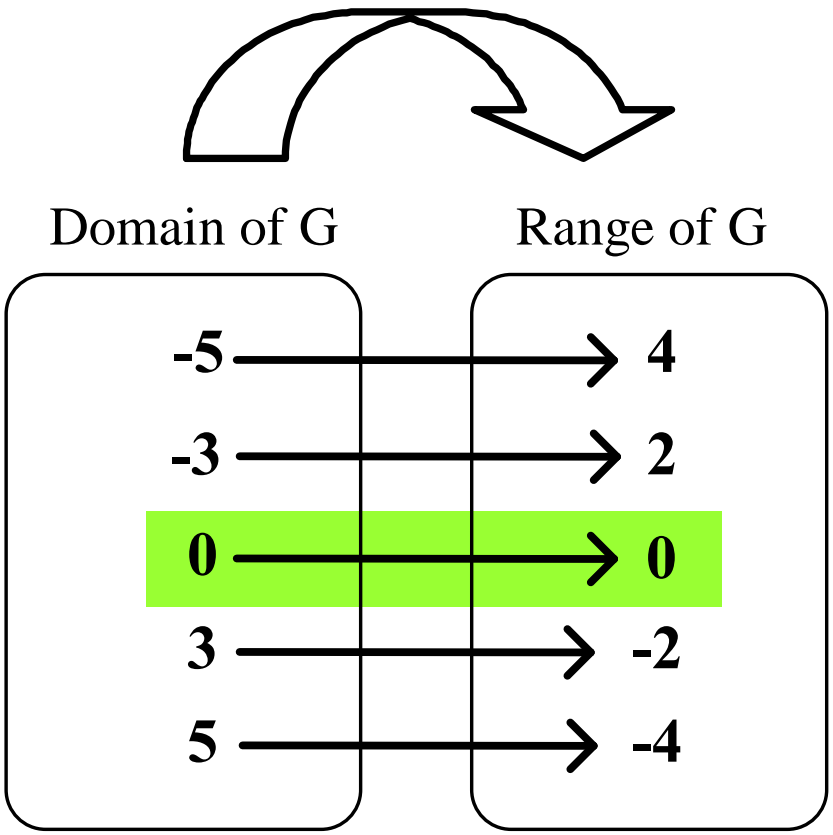

G = { (-5, 4) , (-3, 2) , (0, 0) , (3, -2) , (5, -4) }

G

b.

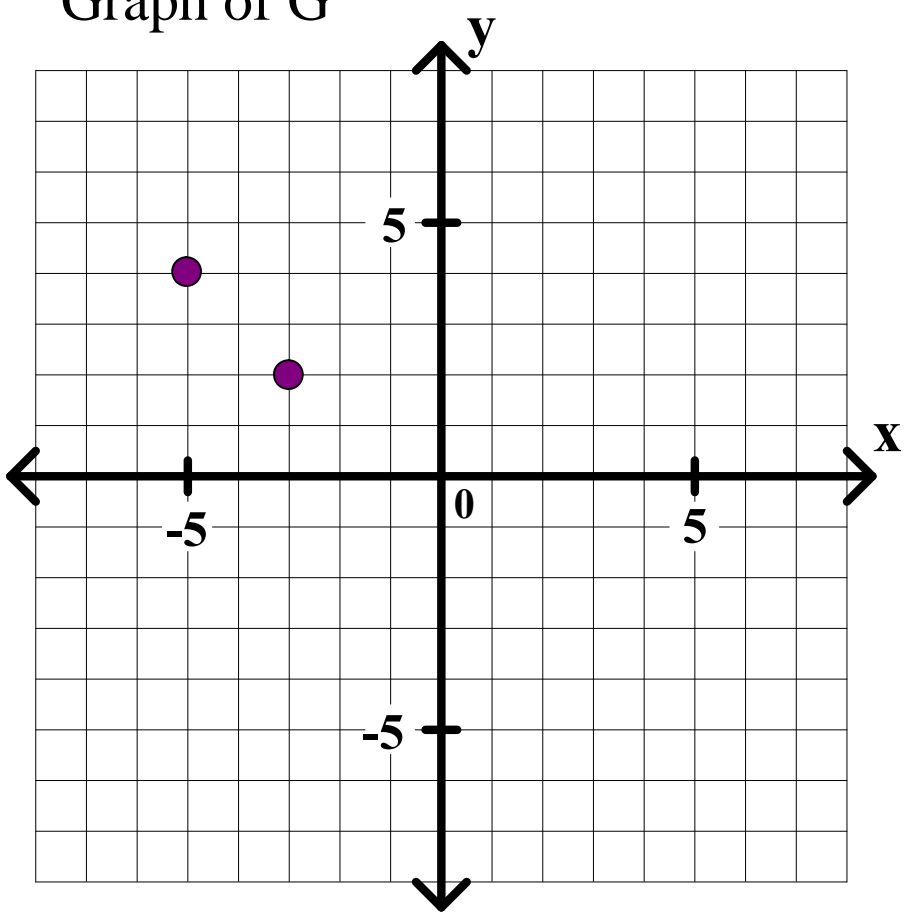

Graph of G

General Algebra II Unit 6 Class WS #1

Relation: A relation is a set of ordered pairs.

A relation is given using a mapping diagram in each problem.

(b) Graph the relation.

5.

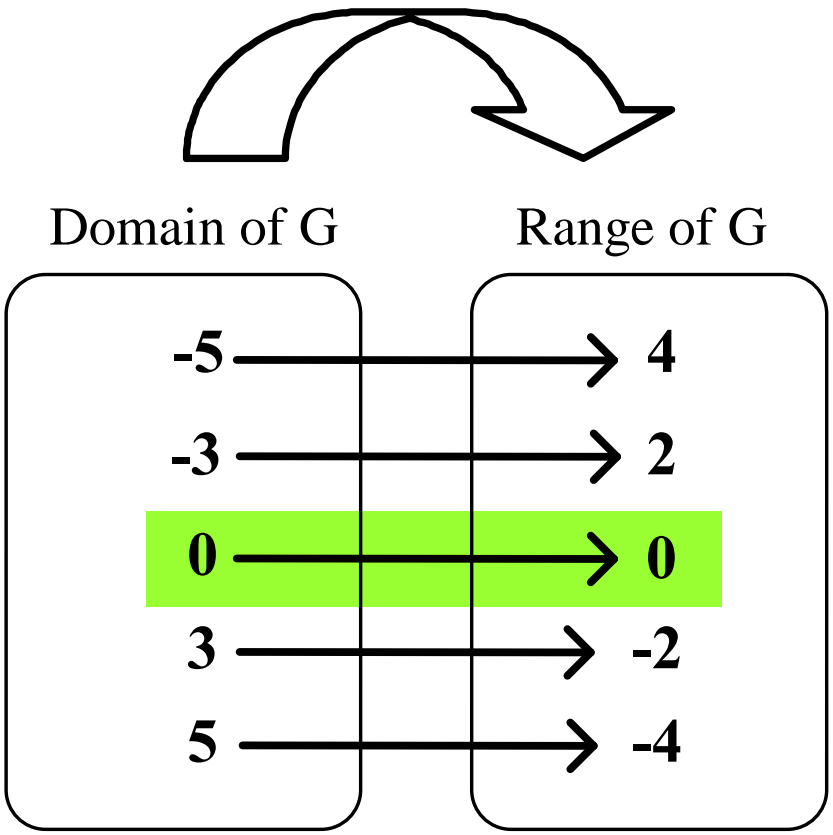

G = { (-5, 4) , (-3, 2) , (0, 0) , (3, -2) , (5, -4) }

G

b.

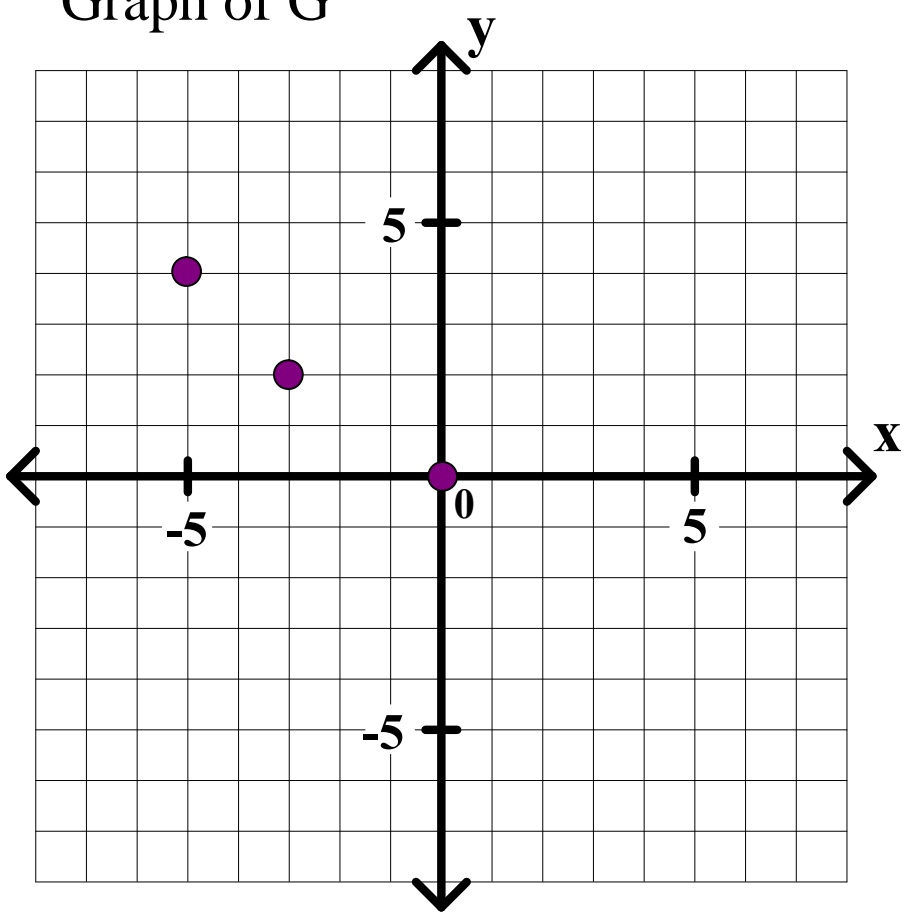

Graph of G

General Algebra II Unit 6 Class WS #1

Relation: A relation is a set of ordered pairs.

A relation is given using a mapping diagram in each problem.

(b) Graph the relation.

5.

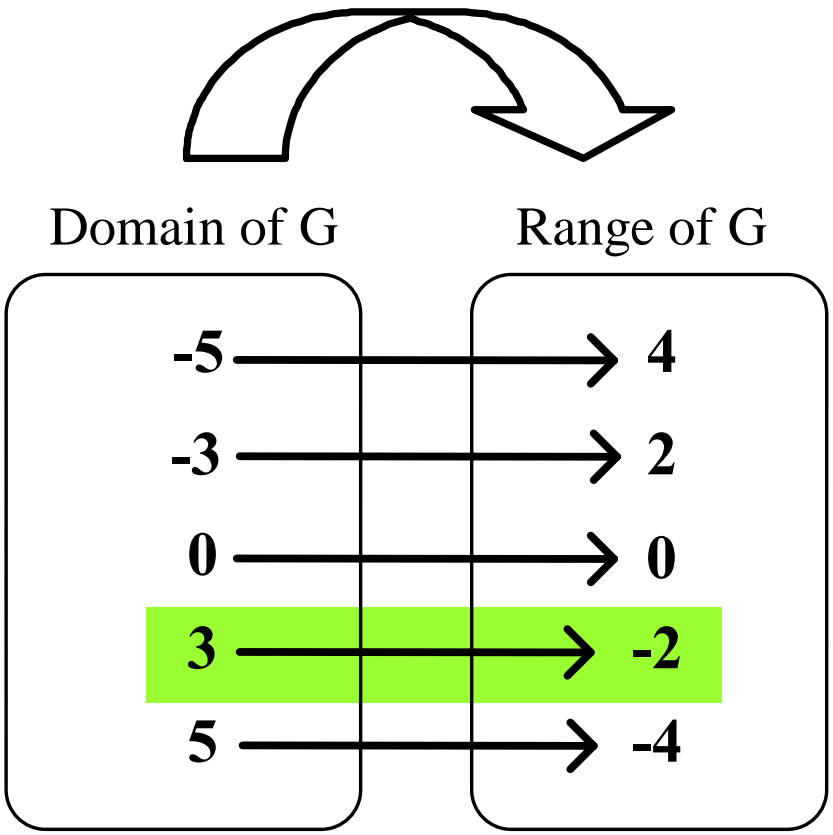

G = { (-5, 4) , (-3, 2) , (0, 0) , (3, -2) , (5, -4) }

G

b.

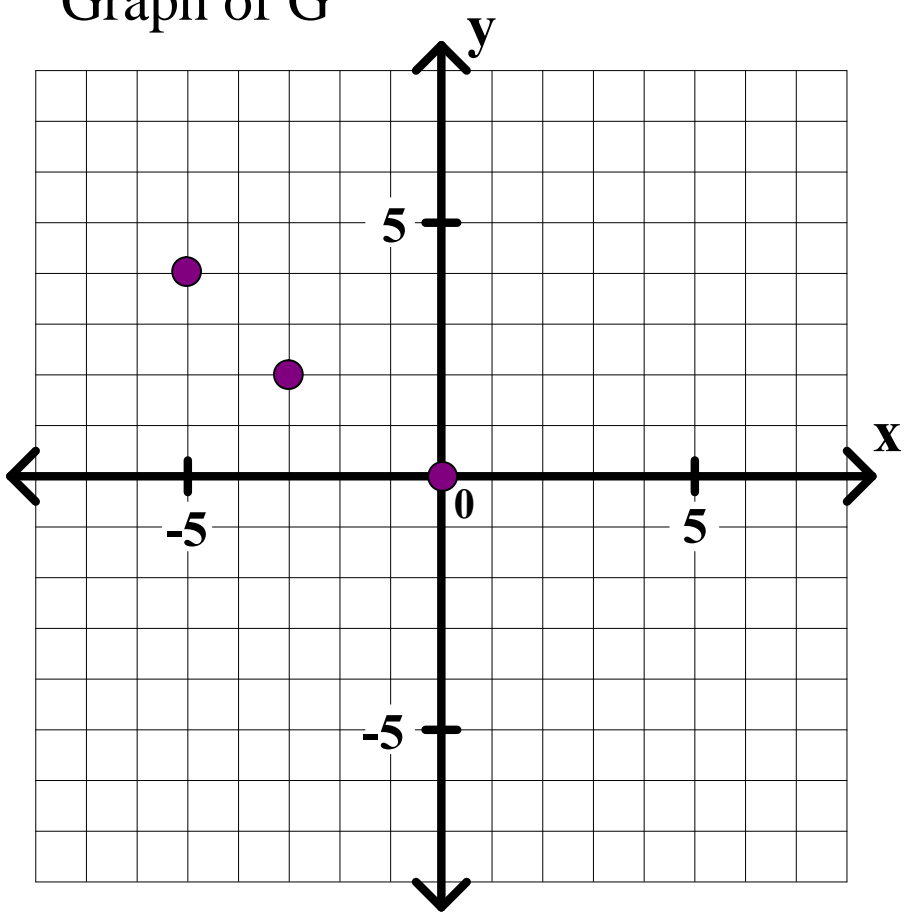

Graph of G

General Algebra II Unit 6 Class WS #1

Relation: A relation is a set of ordered pairs.

A relation is given using a mapping diagram in each problem.

(b) Graph the relation.

5.

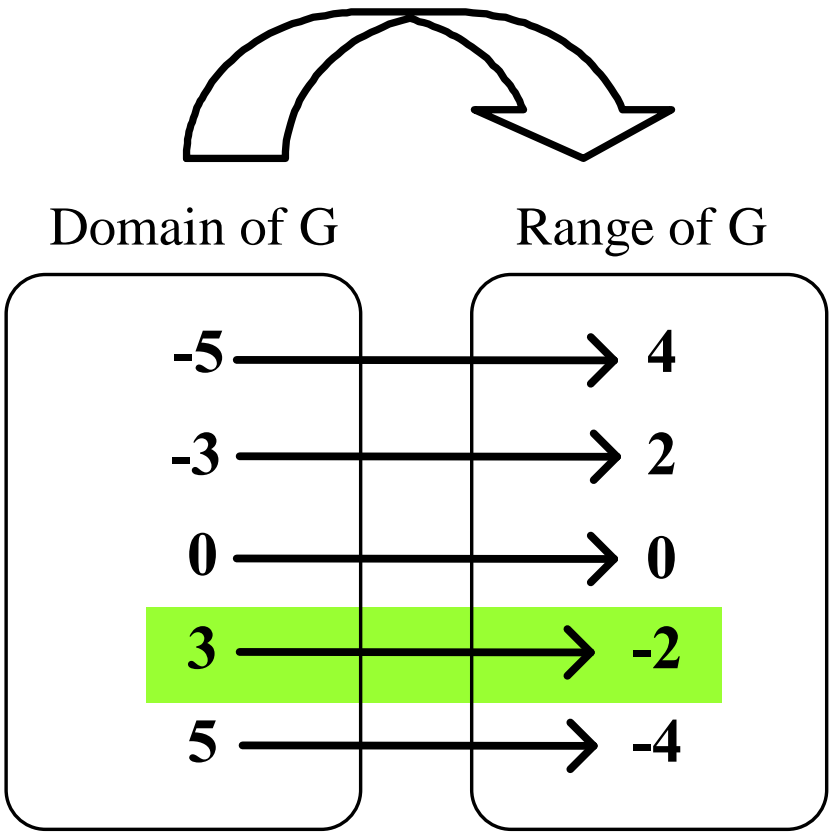

G = { (-5, 4) , (-3, 2) , (0, 0) , (3, -2) , (5, -4) }

G

b.

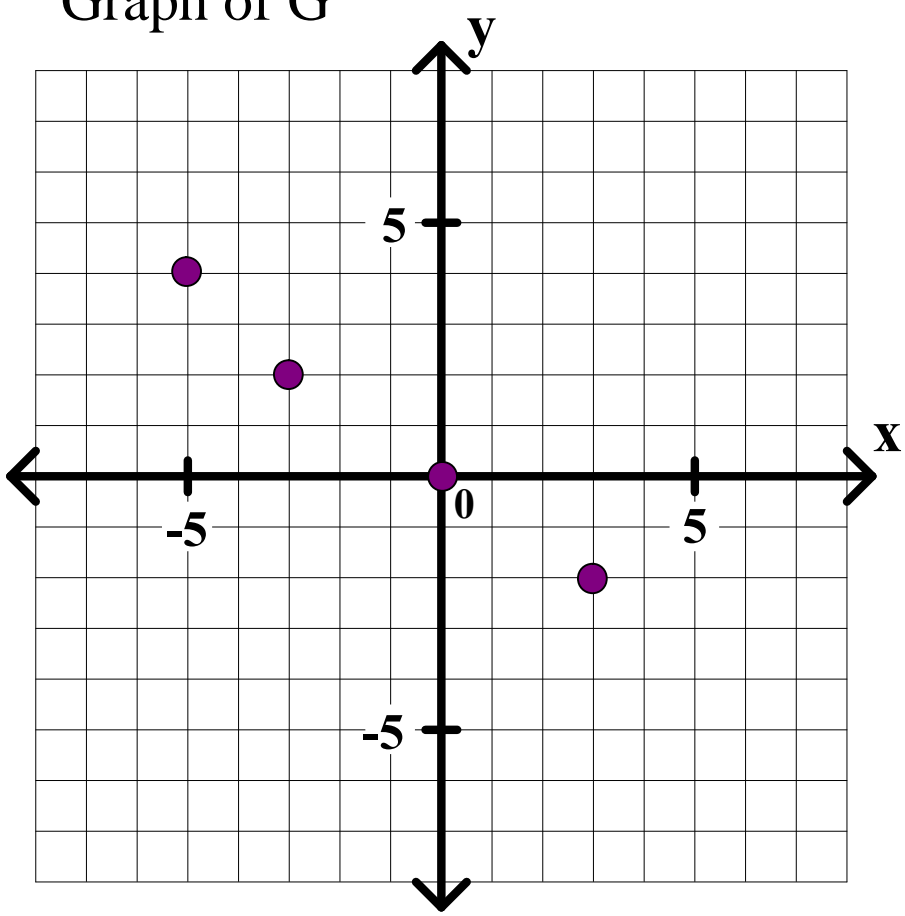

Graph of G

General Algebra II Unit 6 Class WS #1

Relation: A relation is a set of ordered pairs.

A relation is given using a mapping diagram in each problem.

(b) Graph the relation.

5.

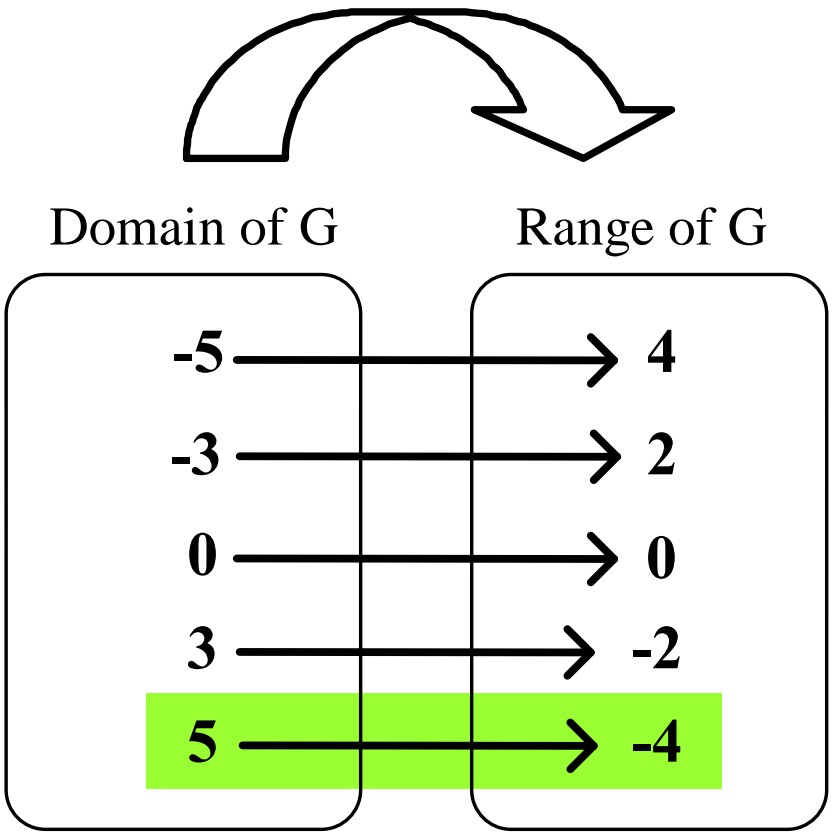

G = { (-5, 4) , (-3, 2) , (0, 0) , (3, -2) , (5, -4) }

G

b.

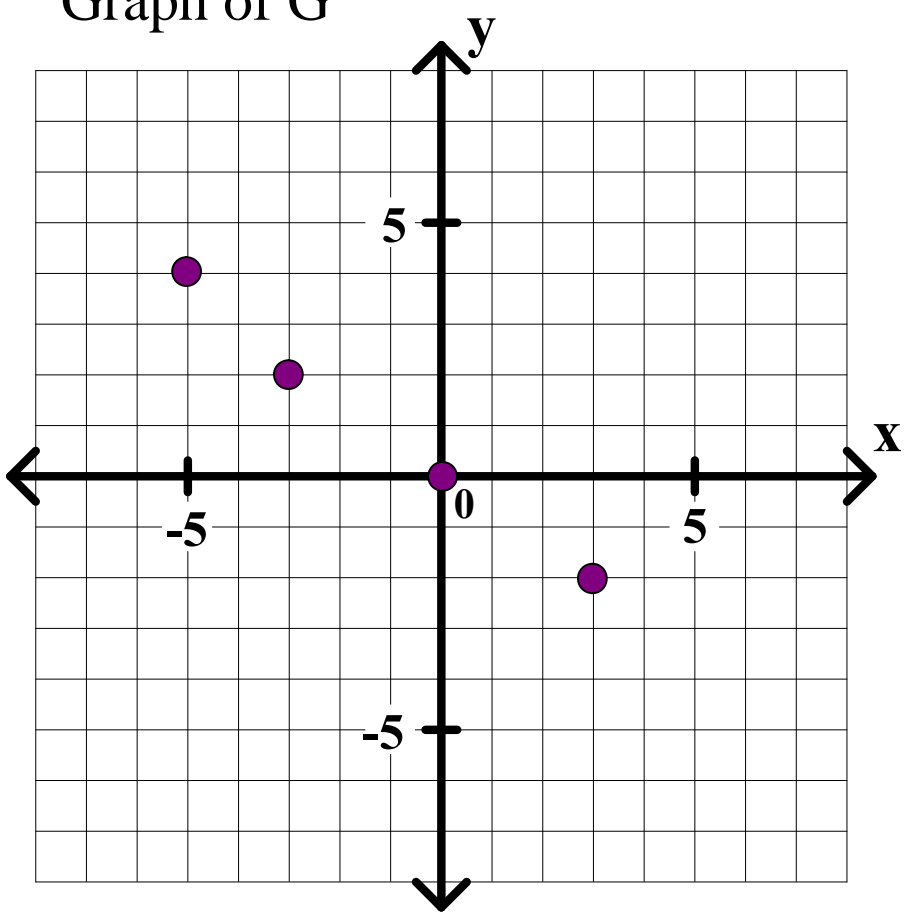

Graph of G

General Algebra II Unit 6 Class WS #1

Relation: A relation is a set of ordered pairs.

A relation is given using a mapping diagram in each problem.

(b) Graph the relation.

5.

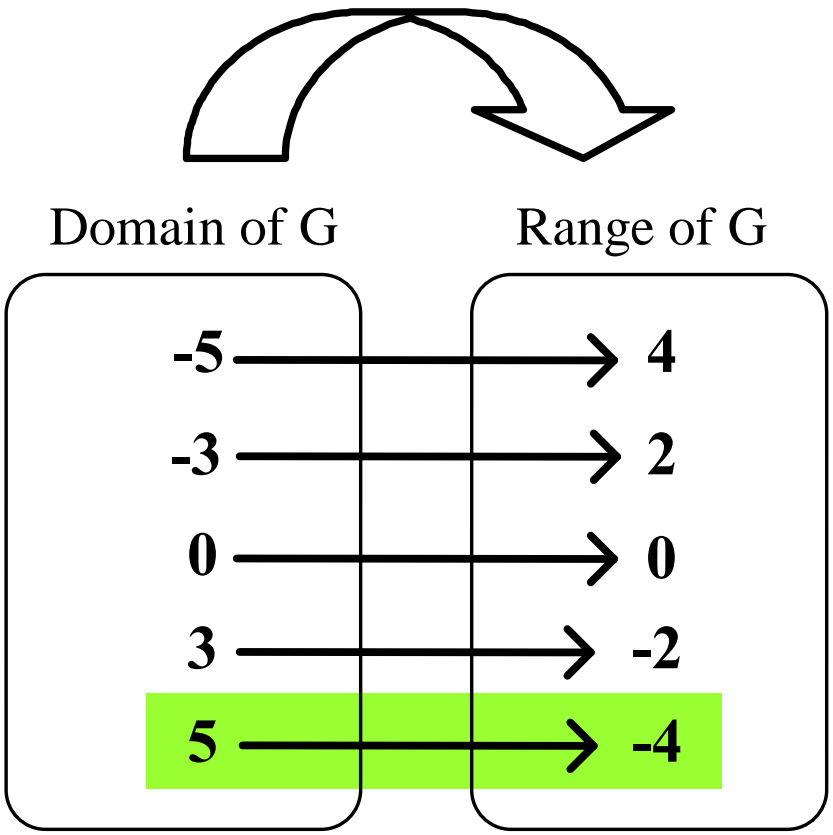

G = { (-5, 4) , (-3, 2) , (0, 0) , (3, -2) , (5, -4) }

G

b.

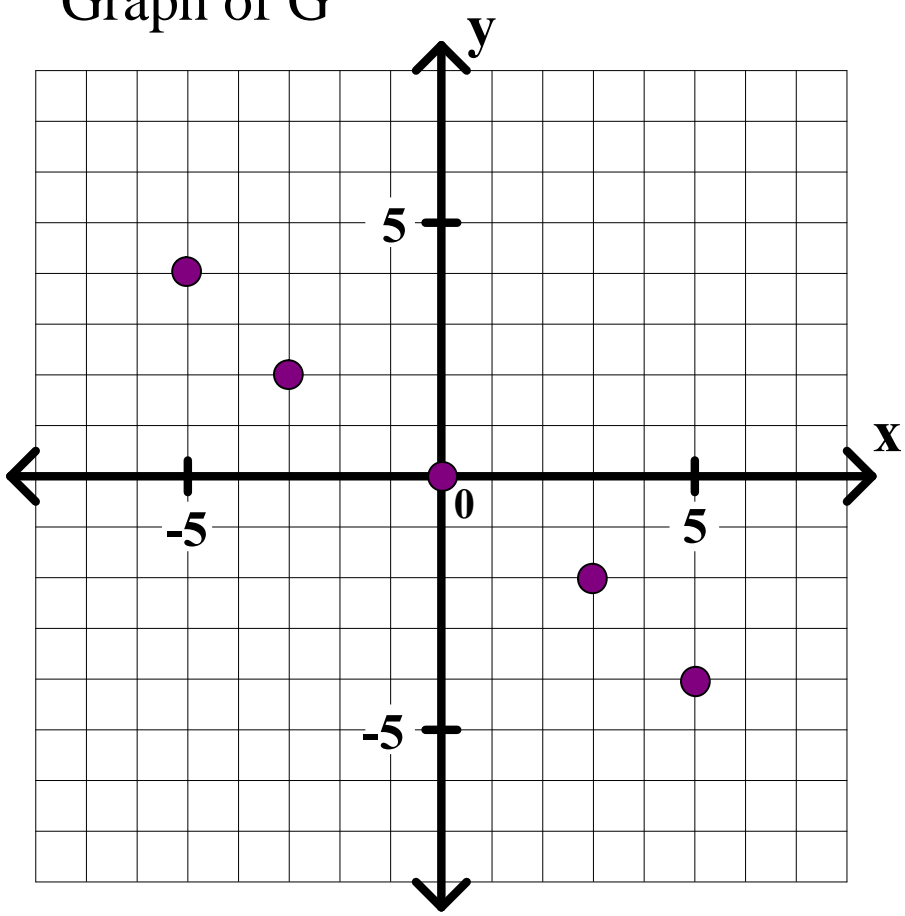

Graph of G

General Algebra II Unit 6 Class WS #1

Relation: A relation is a set of ordered pairs.

A relation is given using a mapping diagram in each problem.

(b) Graph the relation.

5.

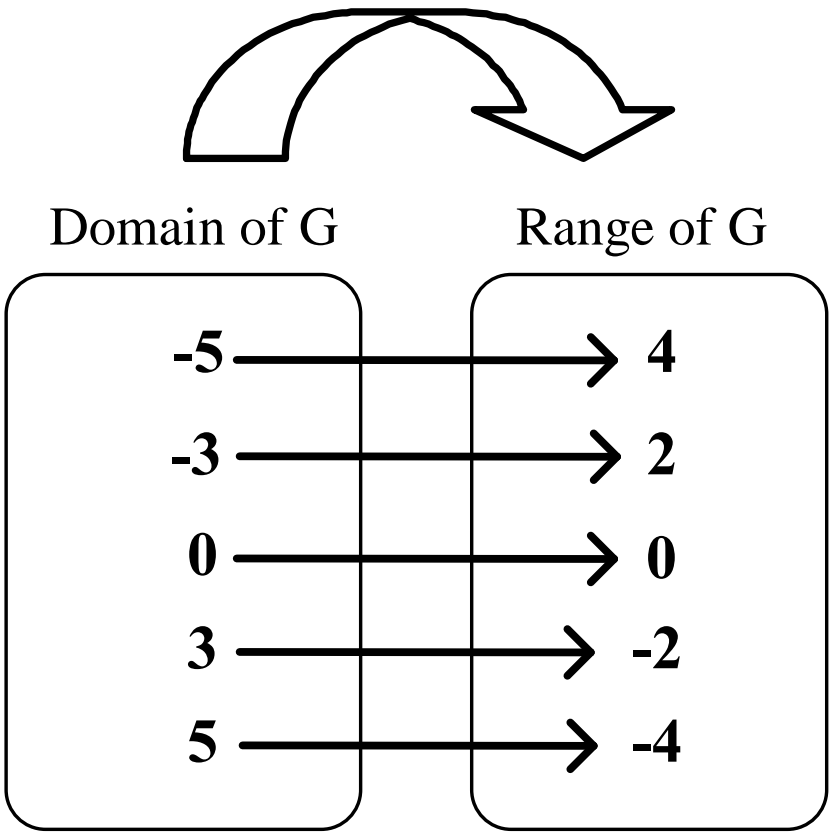

G = { (-5, 4) , (-3, 2) , (0, 0) , (3, -2) , (5, -4) }

G

b. Graph of G

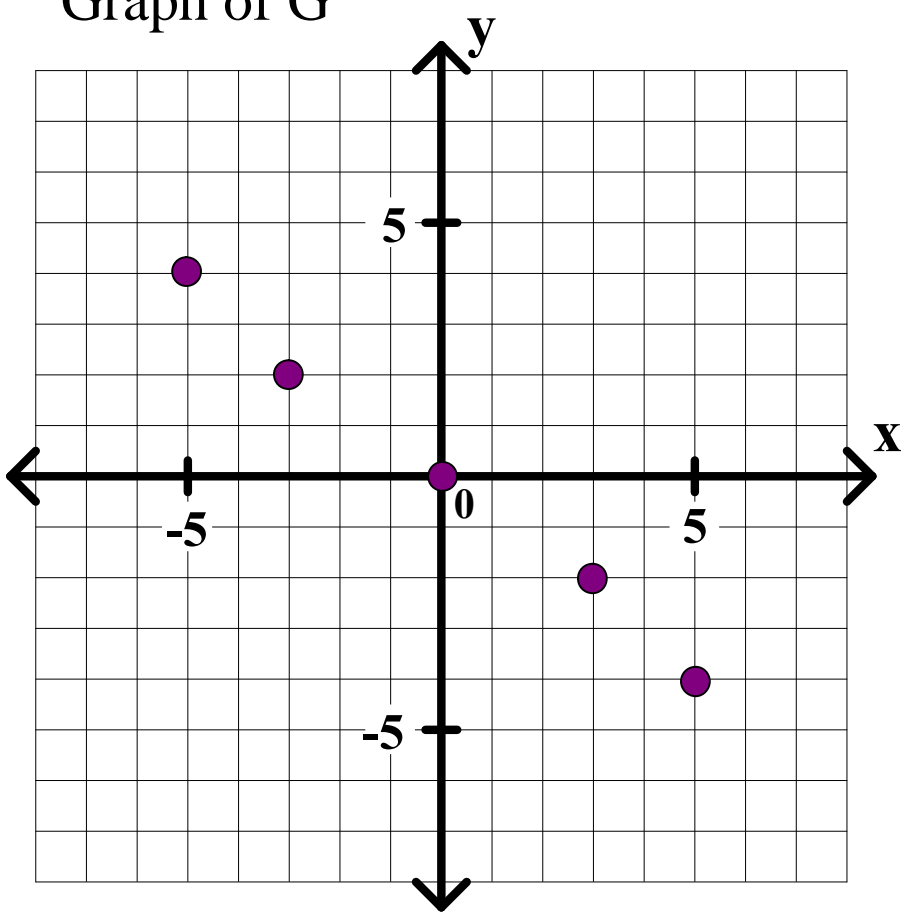

General Algebra II Unit 6 Class WS #1

Relation: A relation is a set of ordered pairs.

A relation is given using a mapping diagram in each problem.

(a) Describe the relation using the listing method.

General Algebra II Unit 6 Class WS #1

Relation: A relation is a set of ordered pairs.

A relation is given using a mapping diagram in each problem.

(a)

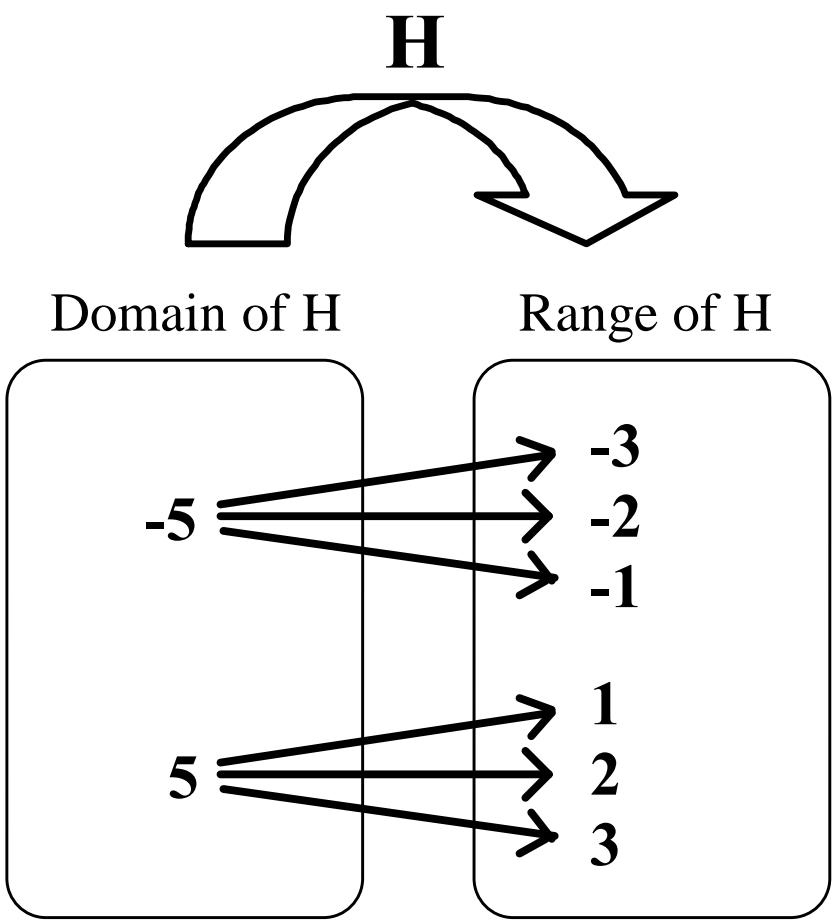

Describe the relation using the listing method.

General Algebra II Unit 6 Class WS #1

Relation: A relation is a set of ordered pairs.

A relation is given using a mapping diagram in each problem.

(a) Describe the relation using the listing method.

6.

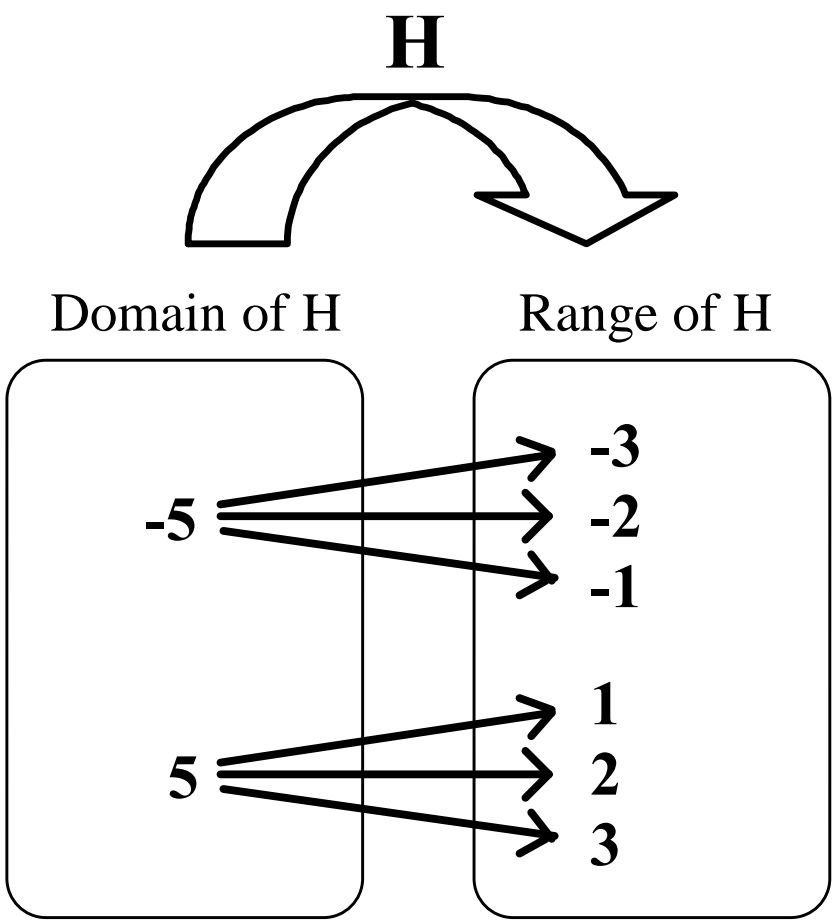

General Algebra II Unit 6 Class WS #1

Relation: A relation is a set of ordered pairs.

A relation is given using a mapping diagram in each problem.

(a) Describe the relation using the listing method.

6. H = _____

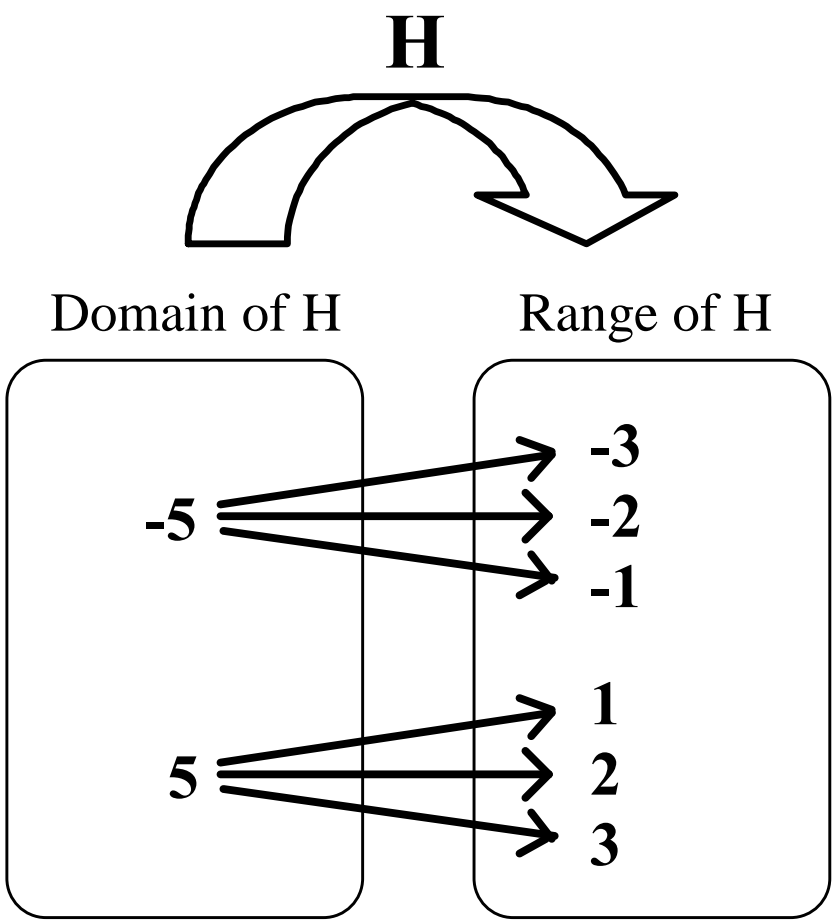

General Algebra II Unit 6 Class WS #1

Relation: A relation is a set of ordered pairs.

A relation is given using a mapping diagram in each problem.

(a) Describe the relation using the listing method.

6. H = {

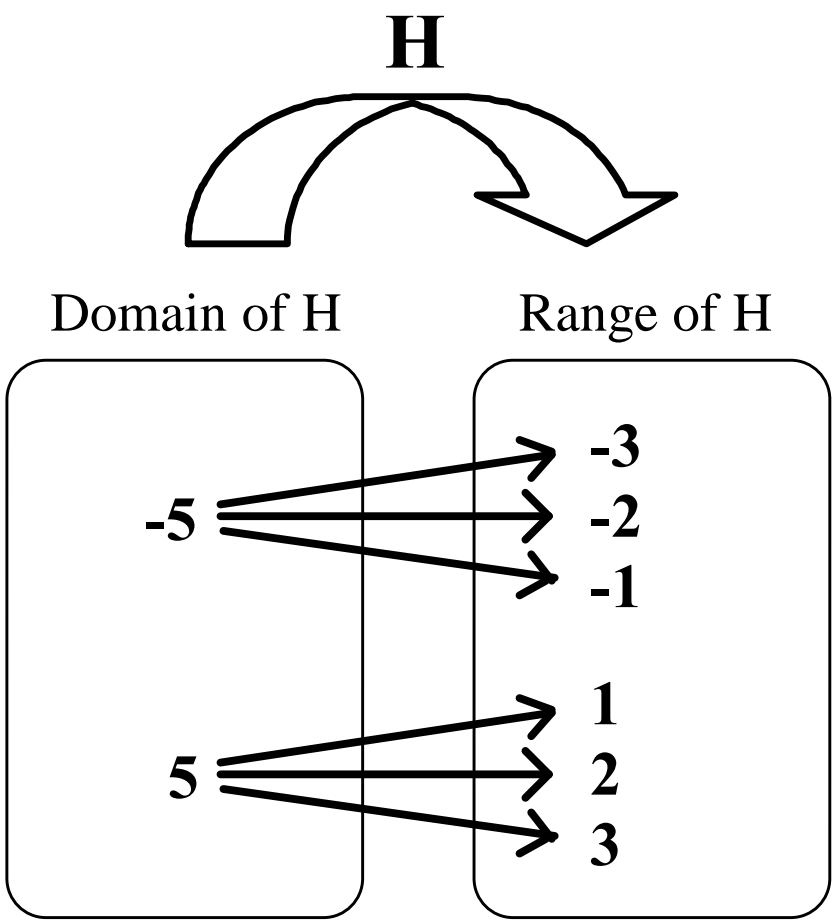

General Algebra II Unit 6 Class WS #1

Relation: A relation is a set of ordered pairs.

A relation is given using a mapping diagram in each problem.

(a) Describe the relation using the listing method.

6. H = {

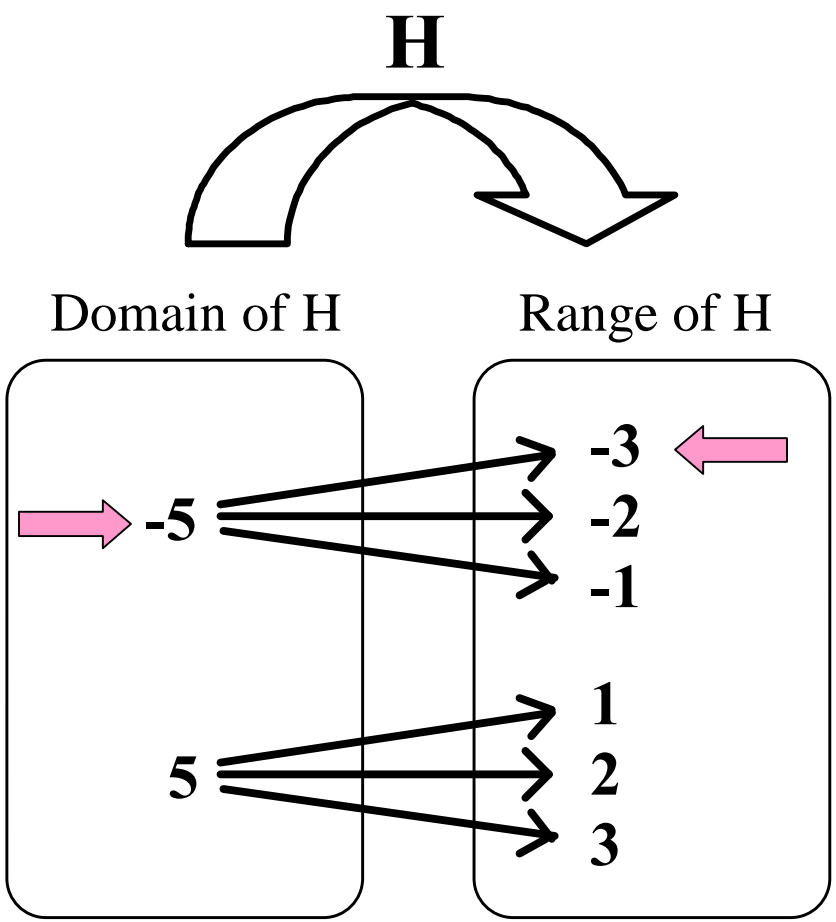

General Algebra II Unit 6 Class WS #1

Relation: A relation is a set of ordered pairs.

A relation is given using a mapping diagram in each problem.

(a) Describe the relation using the listing method.

6.

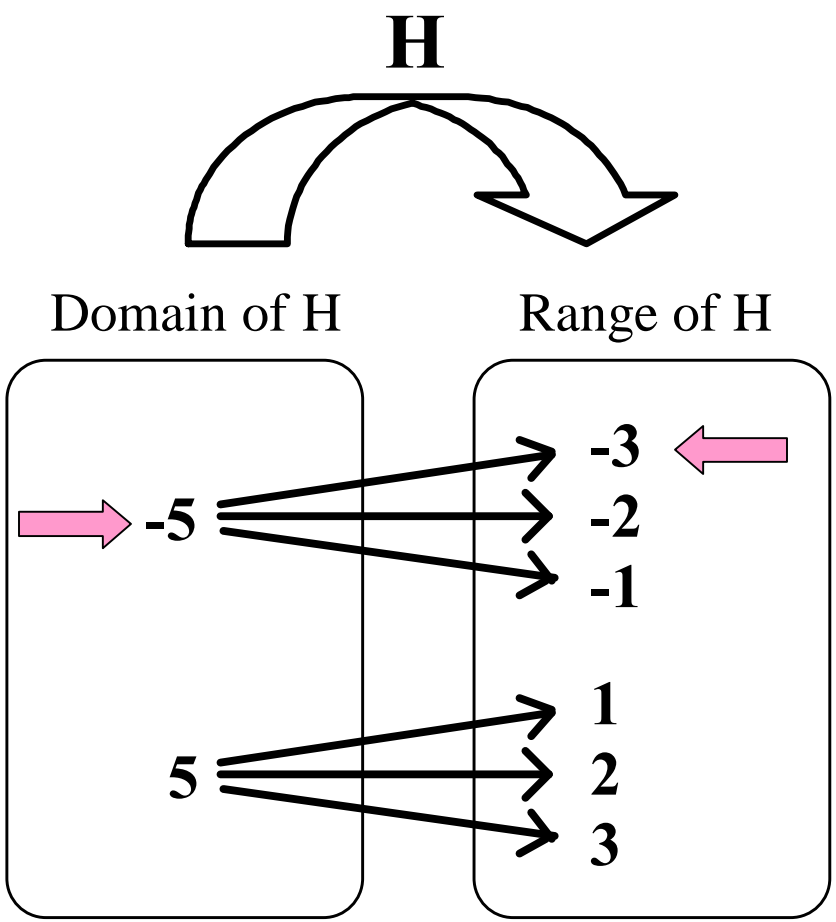

H = { (-5, _____

General Algebra II Unit 6 Class WS #1

Relation: A relation is a set of ordered pairs.

A relation is given using a mapping diagram in each problem.

(a) Describe the relation using the listing method.

6.

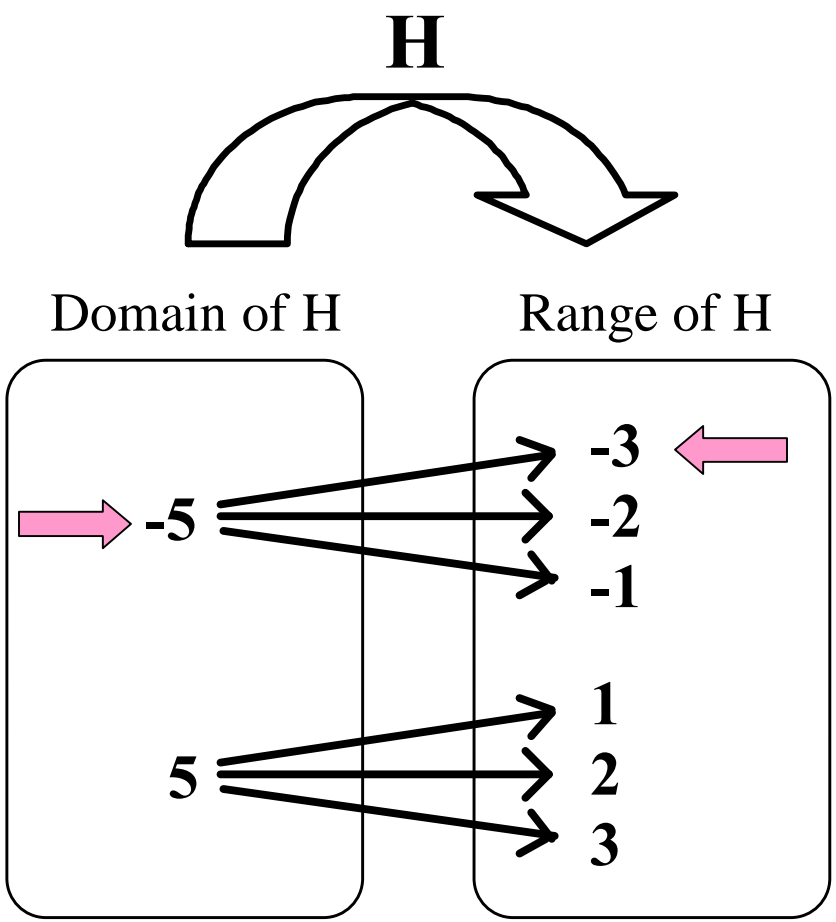

H = { (-5, -3)

General Algebra II Unit 6 Class WS #1

Relation: A relation is a set of ordered pairs.

A relation is given using a mapping diagram in each problem.

(a) Describe the relation using the listing method.

6.

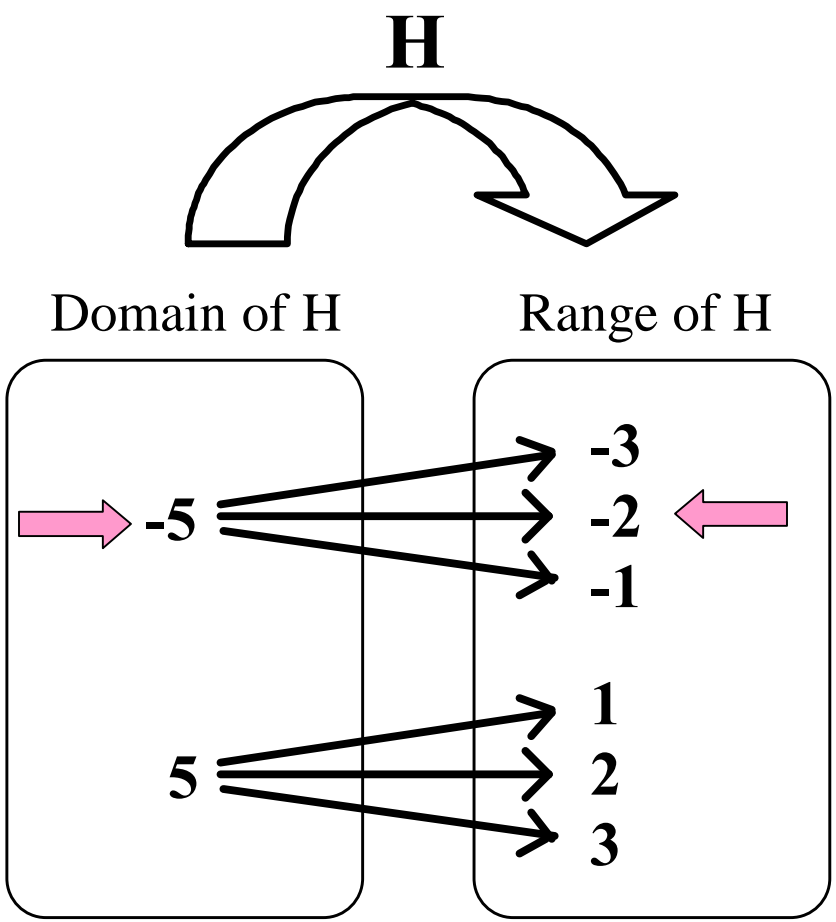

H = { (-5, -3)

General Algebra II Unit 6 Class WS #1

Relation: A relation is a set of ordered pairs.

A relation is given using a mapping diagram in each problem.

(a) Describe the relation using the listing method.

6.

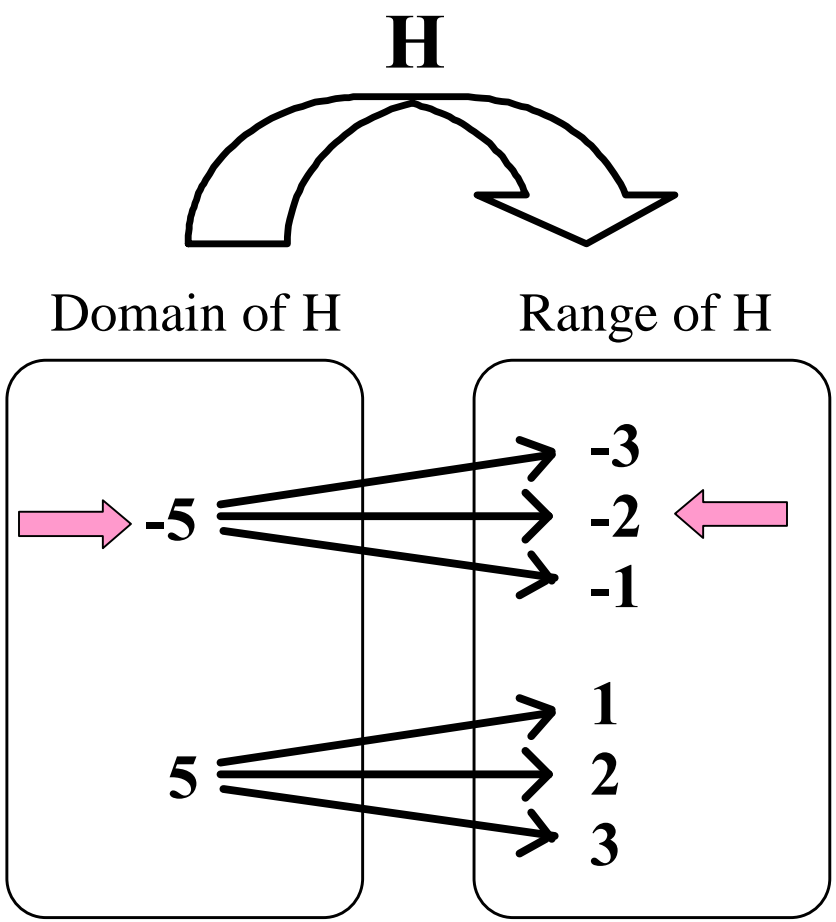

H = { (-5, -3) ,

General Algebra II Unit 6 Class WS #1

Relation: A relation is a set of ordered pairs.

A relation is given using a mapping diagram in each problem.

(a) Describe the relation using the listing method.

6.

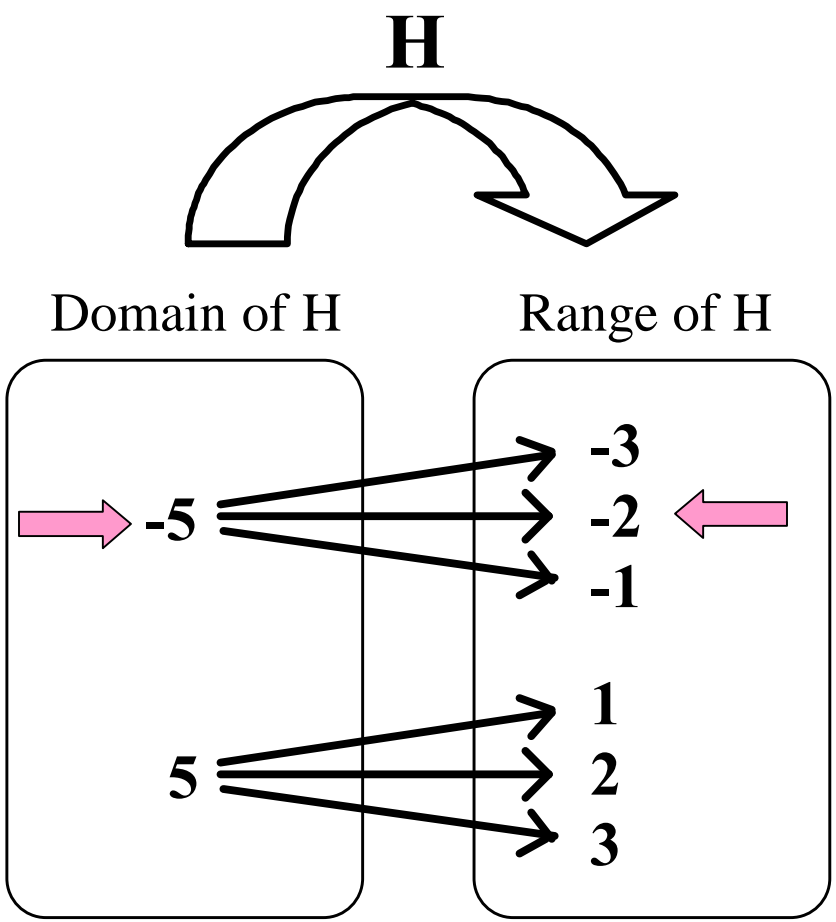

H = { (-5, -3) , (-5,

General Algebra II Unit 6 Class WS #1

Relation: A relation is a set of ordered pairs.

A relation is given using a mapping diagram in each problem.

(a) Describe the relation using the listing method.

6.

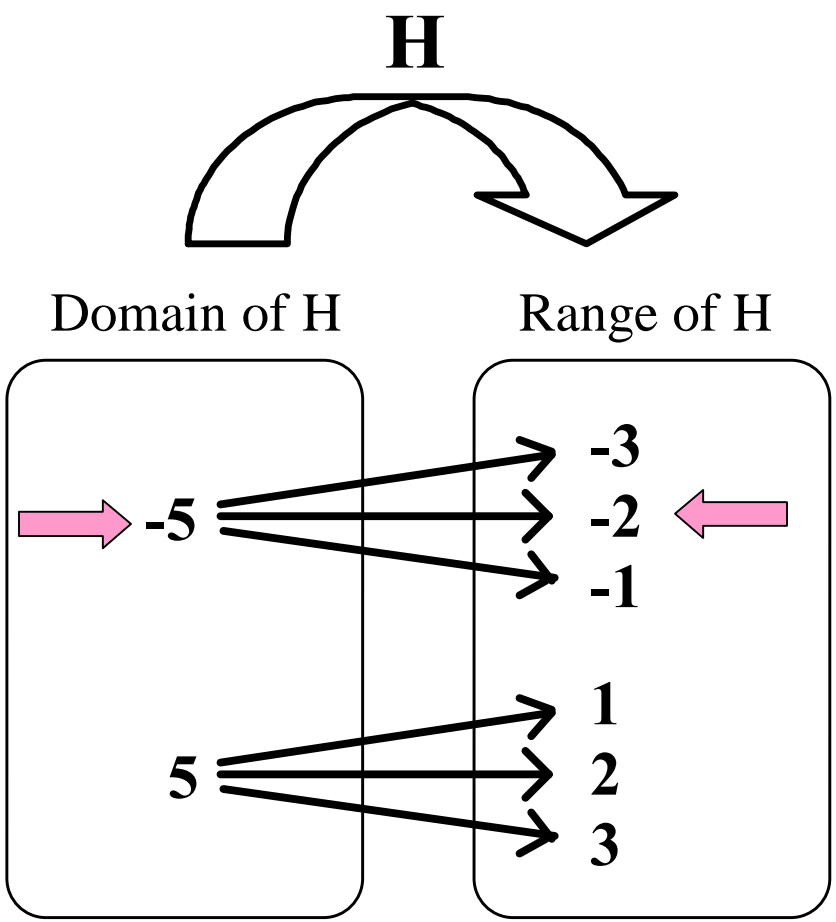

H = { (-5, -3) , (-5, -2)

Relation: A relation is a set of ordered pairs.

A relation is given using a mapping diagram in each problem.

(a) Describe the relation using the listing method.

6.

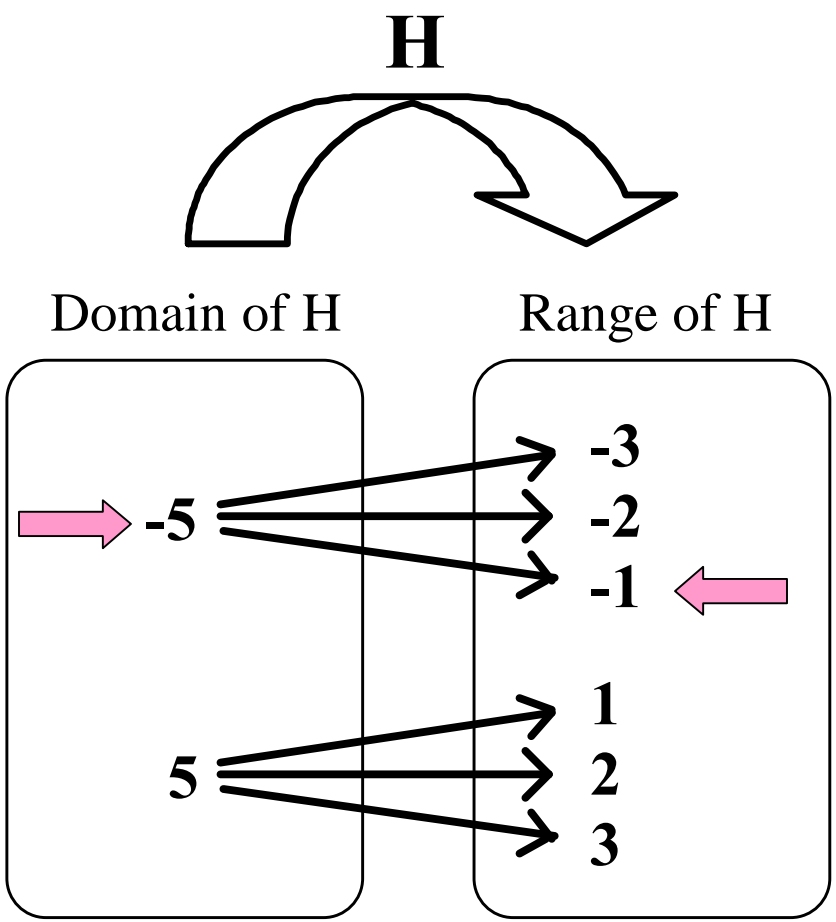

H = { (-5, -3) , (-5, -2)

General Algebra II Unit 6 Class WS #1

Relation: A relation is a set of ordered pairs.

A relation is given using a mapping diagram in each problem.

(a) Describe the relation using the listing method.

6.

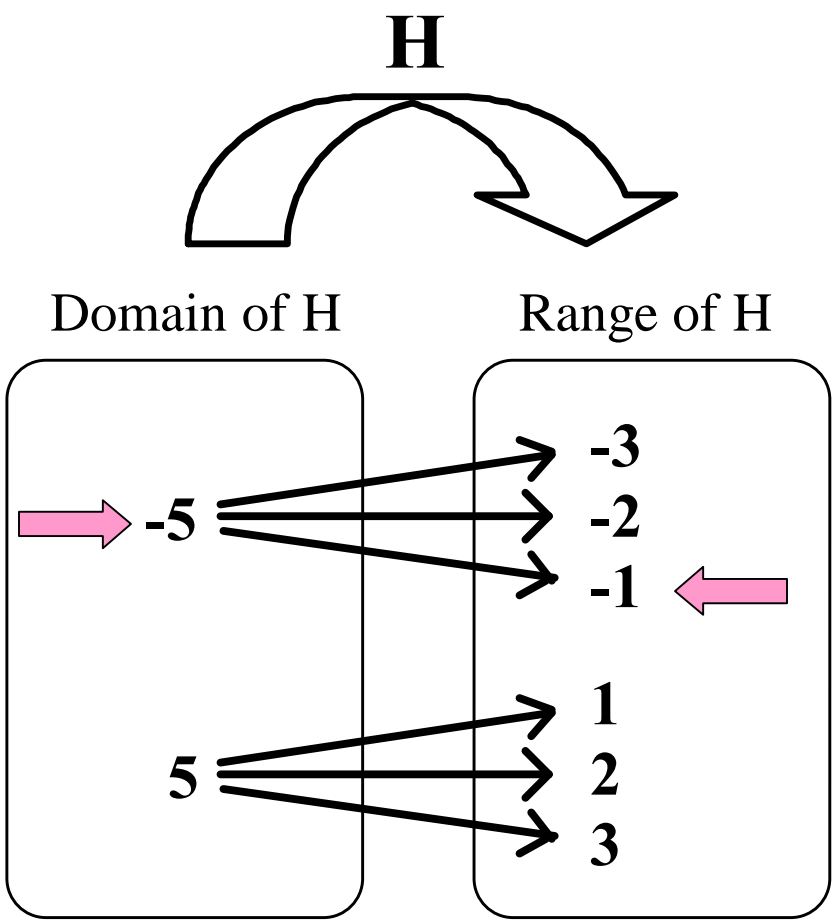

H = { (-5, -3) , (-5, -2) ,

General Algebra II Unit 6 Class WS #1

Relation: A relation is a set of ordered pairs.

A relation is given using a mapping diagram in each problem.

(a) Describe the relation using the listing method.

6.

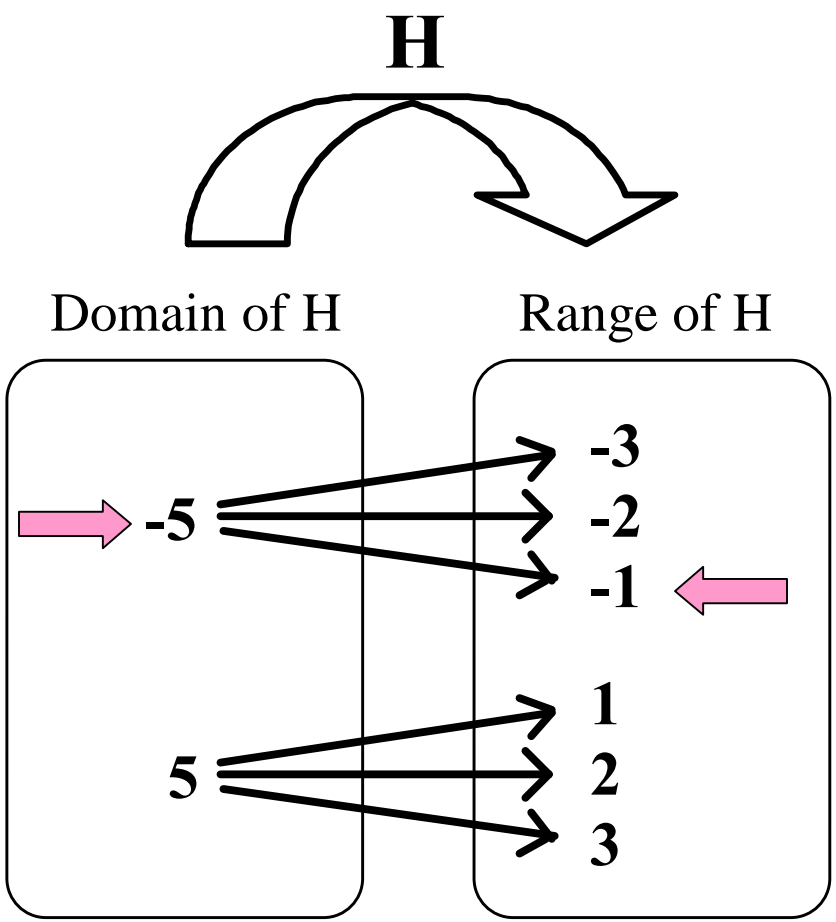

H = { (-5, -3) , (-5, -2) , (-5,

General Algebra II Unit 6 Class WS #1

Relation: A relation is a set of ordered pairs.

A relation is given using a mapping diagram in each problem.

(a) Describe the relation using the listing method.

6.

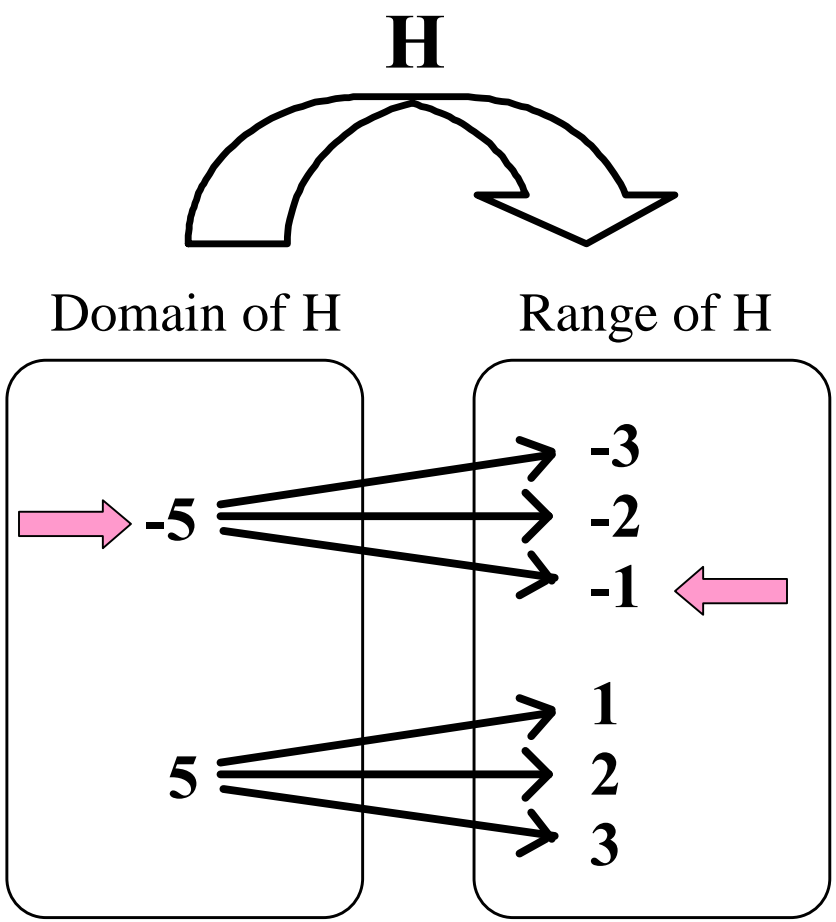

H = { (-5, -3) , (-5, -2) , (-5, -1)

General Algebra II Unit 6 Class WS #1

Relation: A relation is a set of ordered pairs.

A relation is given using a mapping diagram in each problem.

(a) Describe the relation using the listing method.

6.

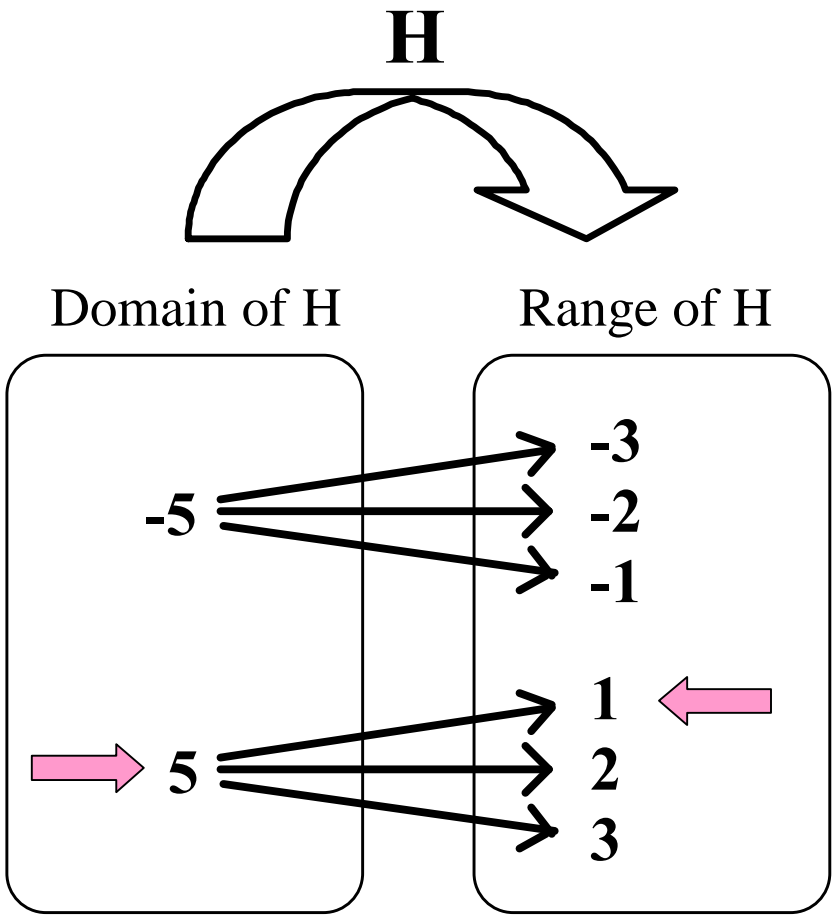

H = { (-5, -3) , (-5, -2) , (-5, -1)

General Algebra II Unit 6 Class WS #1

Relation: A relation is a set of ordered pairs.

A relation is given using a mapping diagram in each problem.

(a) Describe the relation using the listing method.

6.

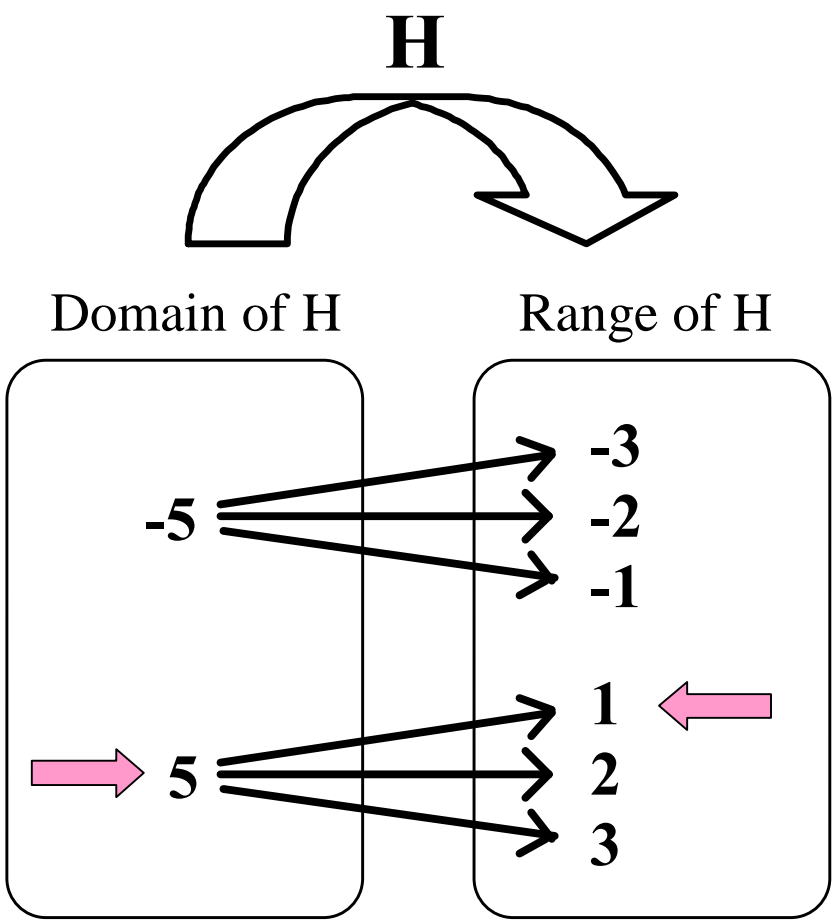

H = { (-5, -3) , (-5, -2) , (-5, -1) ,

General Algebra II Unit 6 Class WS #1

Relation: A relation is a set of ordered pairs.

A relation is given using a mapping diagram in each problem.

(a) Describe the relation using the listing method.

6.

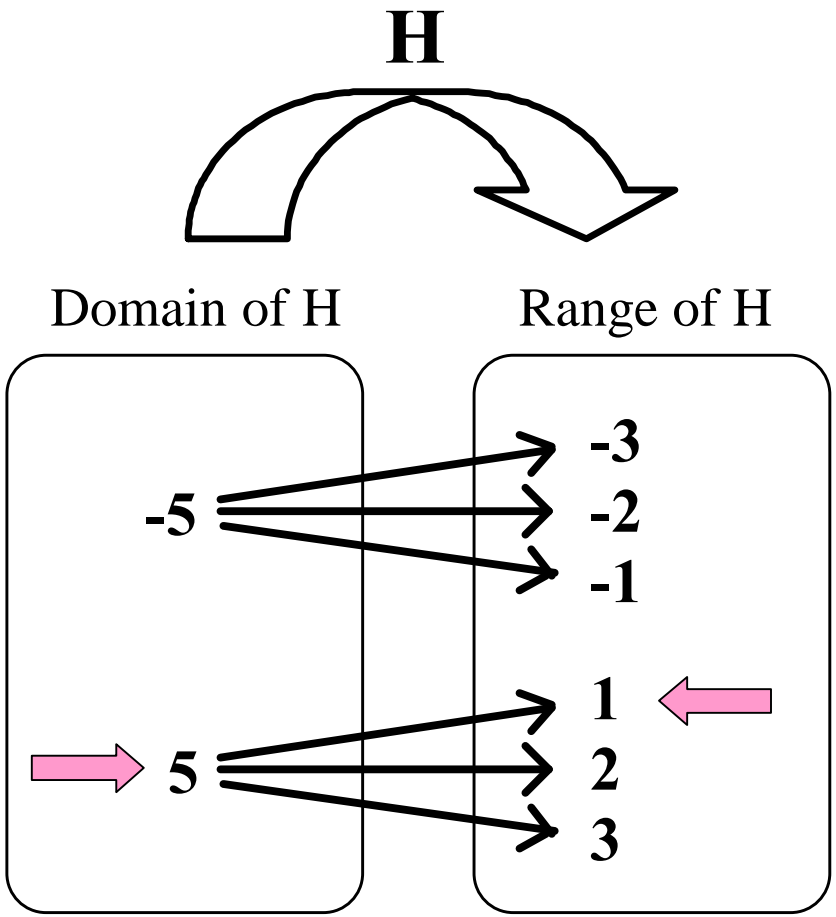

H = { (-5, -3) , (-5, -2) , (-5, -1) , (5,

General Algebra II Unit 6 Class WS #1

Relation: A relation is a set of ordered pairs.

A relation is given using a mapping diagram in each problem.

(a) Describe the relation using the listing method.

6.

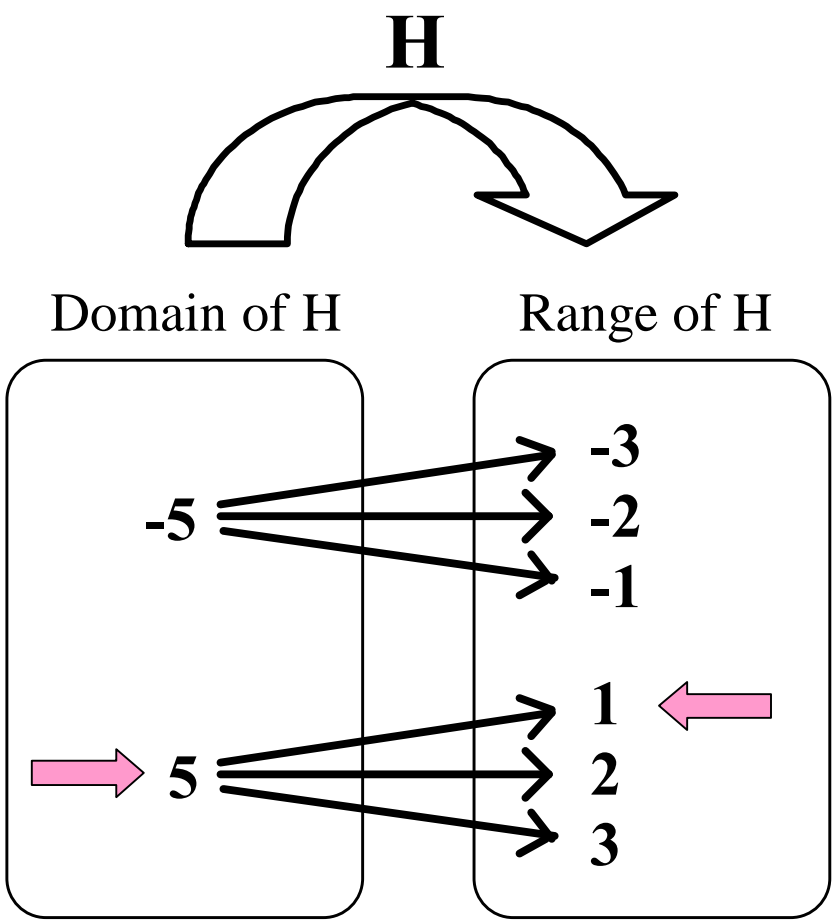

H = { (-5, -3) , (-5, -2) , (-5, -1) , (5, 1)

General Algebra II Unit 6 Class WS #1

Relation: A relation is a set of ordered pairs.

A relation is given using a mapping diagram in each problem.

(a) Describe the relation using the listing method.

6.

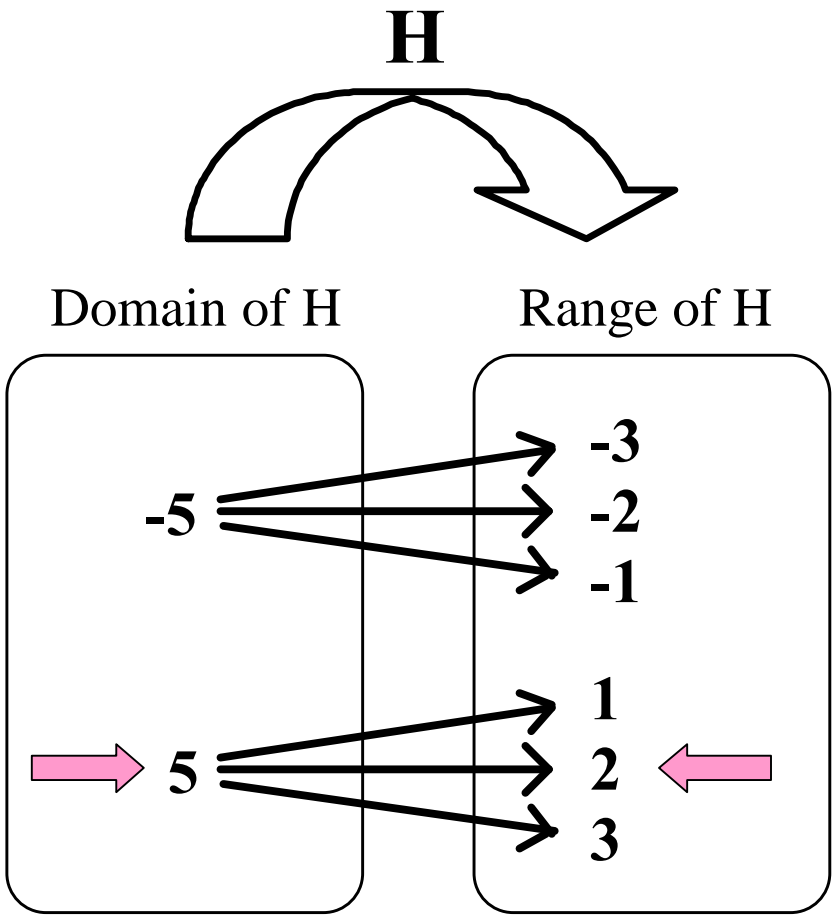

H = { (-5, -3) , (-5, -2) , (-5, -1) , (5, 1)

General Algebra II Unit 6 Class WS #1

Relation: A relation is a set of ordered pairs.

A relation is given using a mapping diagram in each problem.

(a) Describe the relation using the listing method.

6.

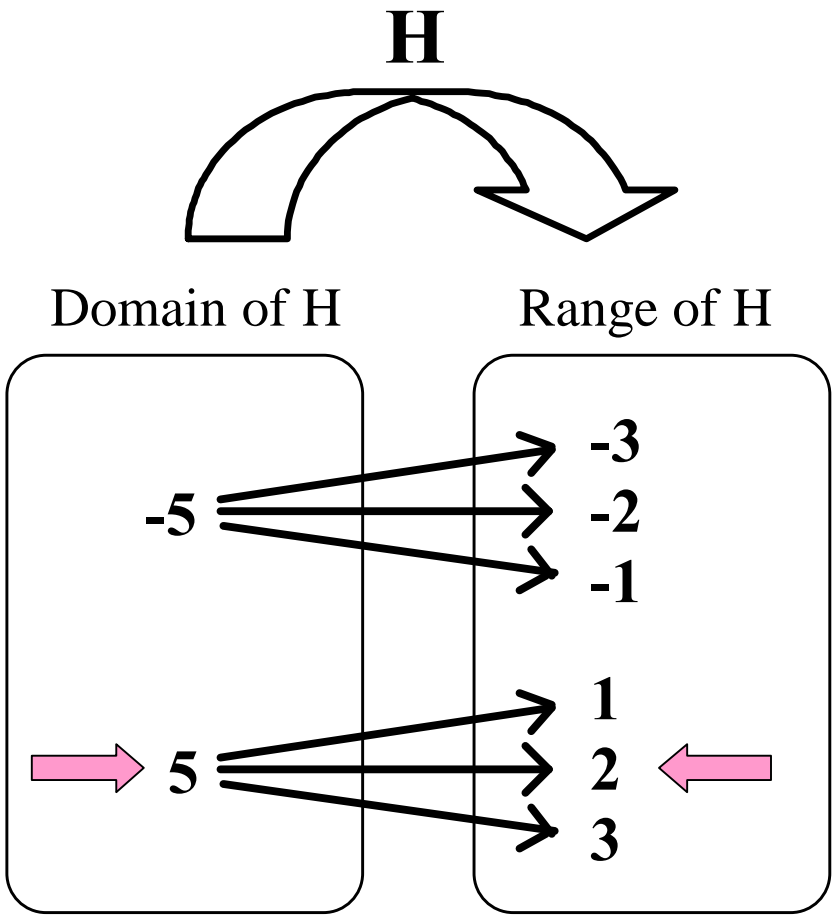

H = { (-5, -3) , (-5, -2) , (-5, -1) , (5, 1) ,

Relation: A relation is a set of ordered pairs.

A relation is given using a mapping diagram in each problem.

(a) Describe the relation using the listing method.

6.

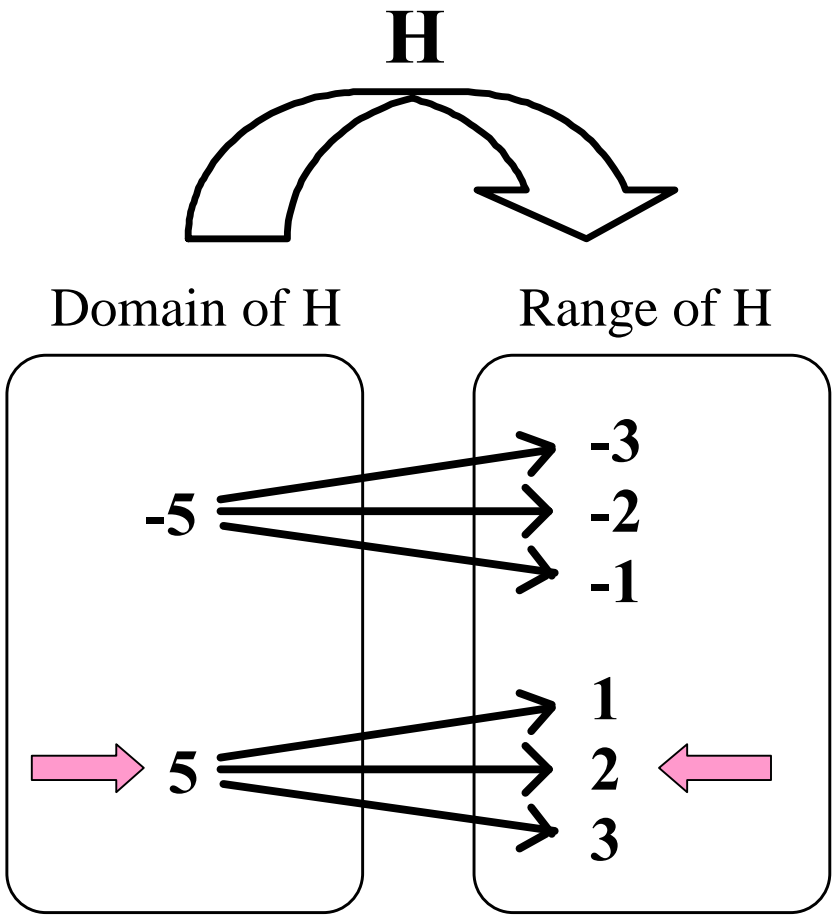

H = { (-5, -3) , (-5, -2) , (-5, -1) , (5, 1) , (5,

General Algebra II Unit 6 Class WS #1

Relation: A relation is a set of ordered pairs.

A relation is given using a mapping diagram in each problem.

(a) Describe the relation using the listing method.

6.

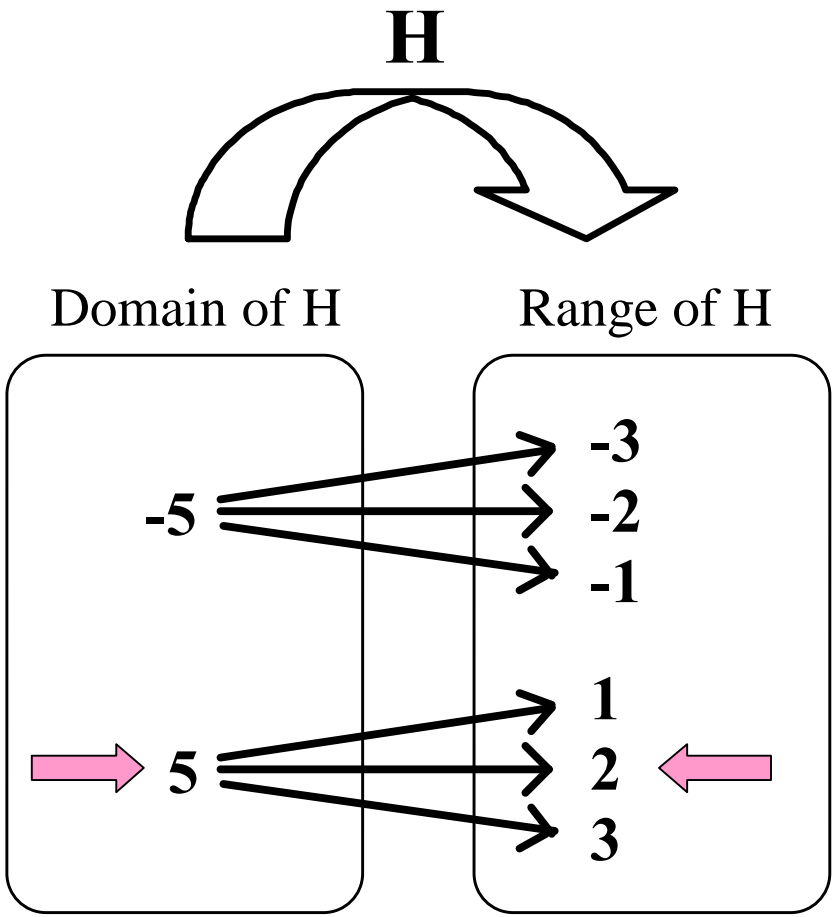

H = { (-5, -3) , (-5, -2) , (-5, -1) , (5, 1) , (5, 2)

General Algebra II Unit 6 Class WS #1

Relation: A relation is a set of ordered pairs.

A relation is given using a mapping diagram in each problem.

(a) Describe the relation using the listing method.

6.

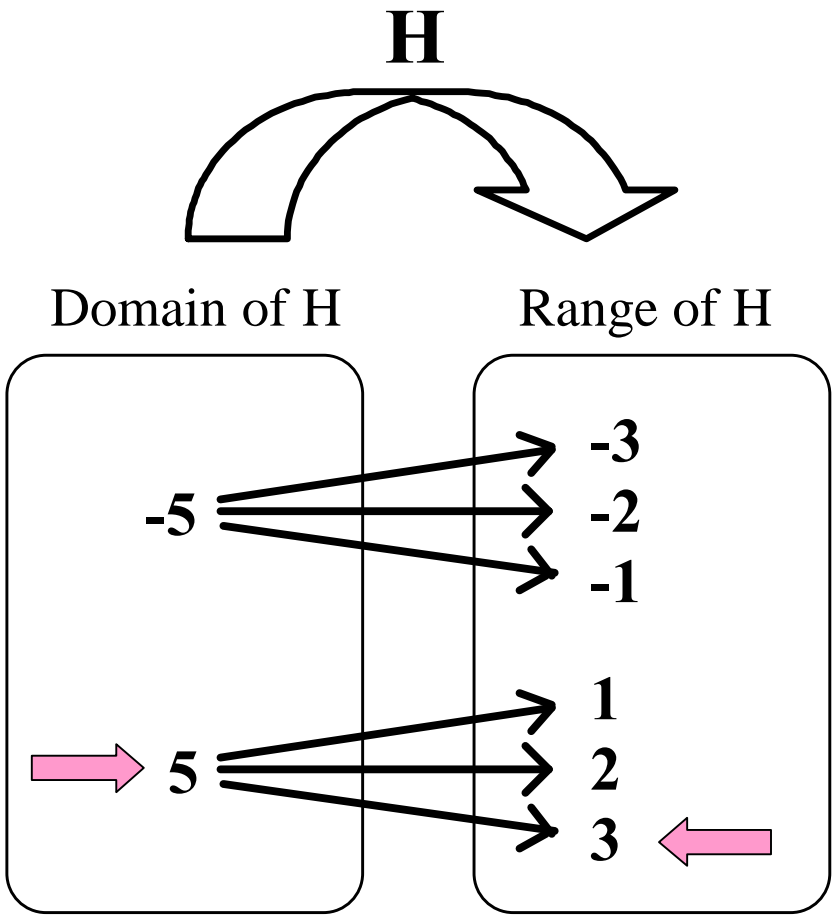

H = { (-5, -3) , (-5, -2) , (-5, -1) , (5, 1) , (5, 2)

General Algebra II Unit 6 Class WS #1

Relation: A relation is a set of ordered pairs.

A relation is given using a mapping diagram in each problem.

(a) Describe the relation using the listing method.

6.

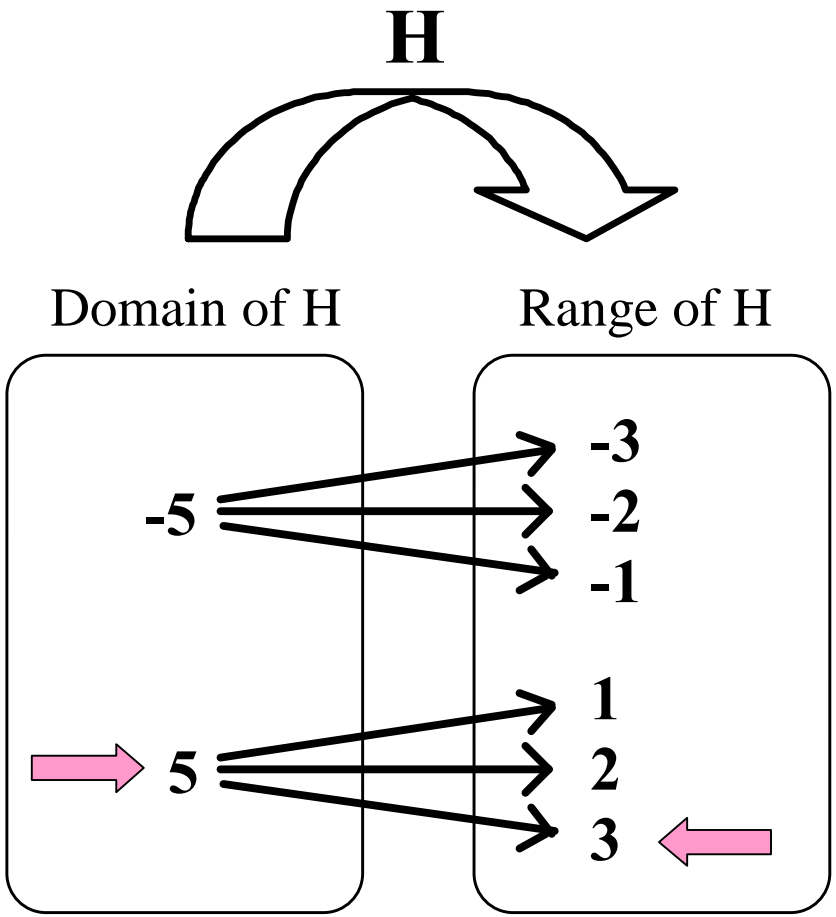

H = { (-5, -3) , (-5, -2) , (-5, -1) , (5, 1) , (5, 2) ,

General Algebra II Unit 6 Class WS #1

Relation: A relation is a set of ordered pairs.

A relation is given using a mapping diagram in each problem.

(a) Describe the relation using the listing method.

6.

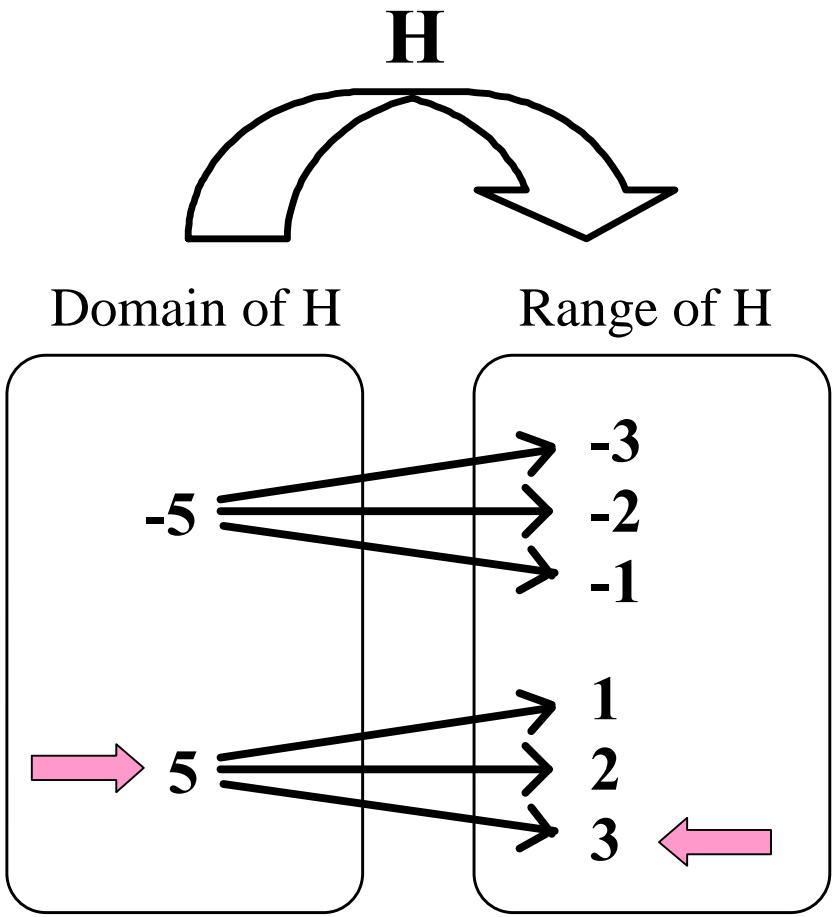

H = { (-5, -3) , (-5, -2) , (-5, -1) , (5, 1) , (5, 2) , (5,

General Algebra II Unit 6 Class WS #1

Relation: A relation is a set of ordered pairs.

A relation is given using a mapping diagram in each problem.

(a) Describe the relation using the listing method.

6.

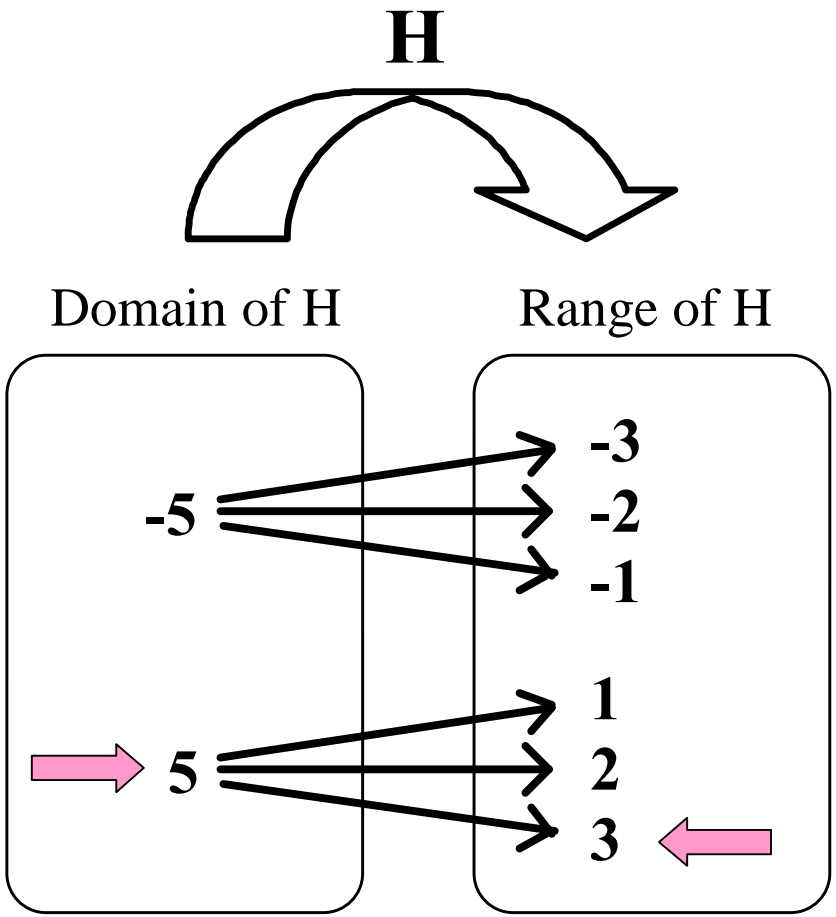

H = { (-5, -3) , (-5, -2) , (-5, -1) , (5, 1) , (5, 2) , (5, 3)

General Algebra II Unit 6 Class WS #1

Relation: A relation is a set of ordered pairs.

A relation is given using a mapping diagram in each problem.

(a) Describe the relation using the listing method.

6.

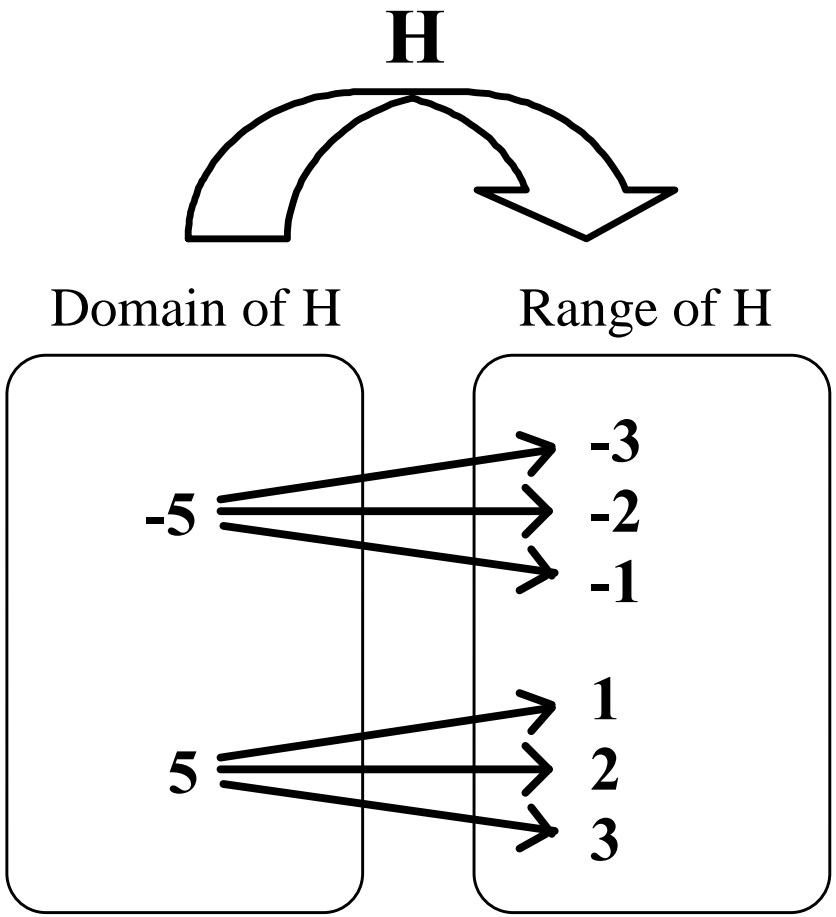

H = { (-5, -3) , (-5, -2) , (-5, -1) , (5, 1) , (5, 2) , (5, 3)

General Algebra II Unit 6 Class WS #1

Relation: A relation is a set of ordered pairs.

A relation is given using a mapping diagram in each problem.

(a) Describe the relation using the listing method.

6.

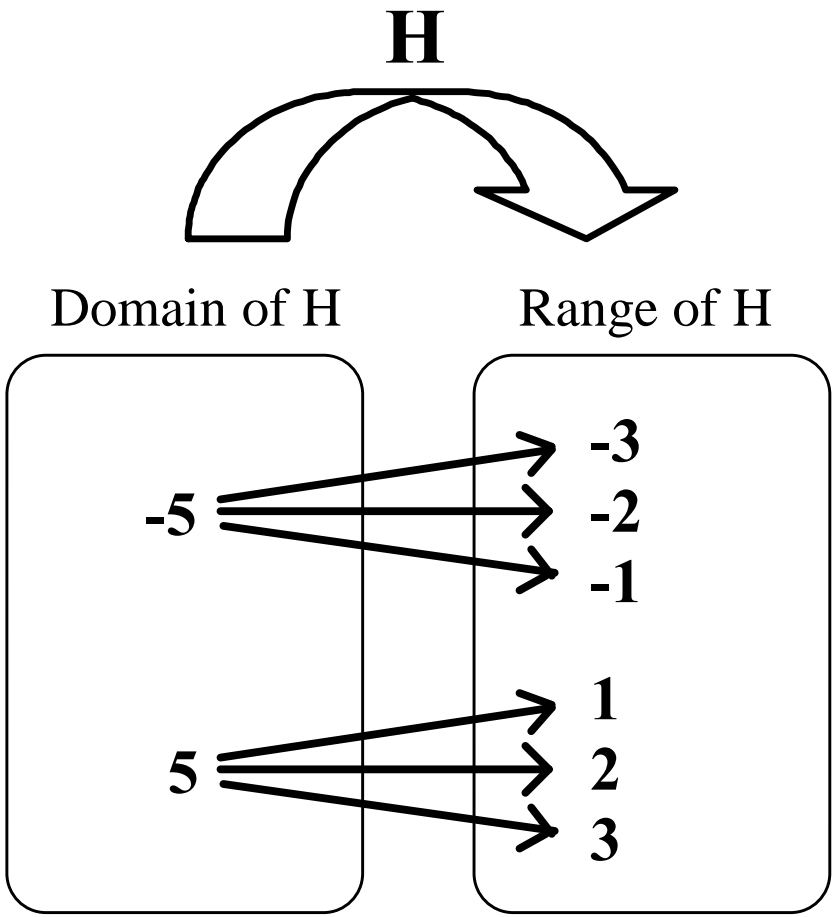

H = { (-5, -3) , (-5, -2) , (-5, -1) , (5, 1) , (5, 2) , (5, 3) }

Relation: A relation is a set of ordered pairs.

A relation is given using a mapping diagram in each problem.

(b)

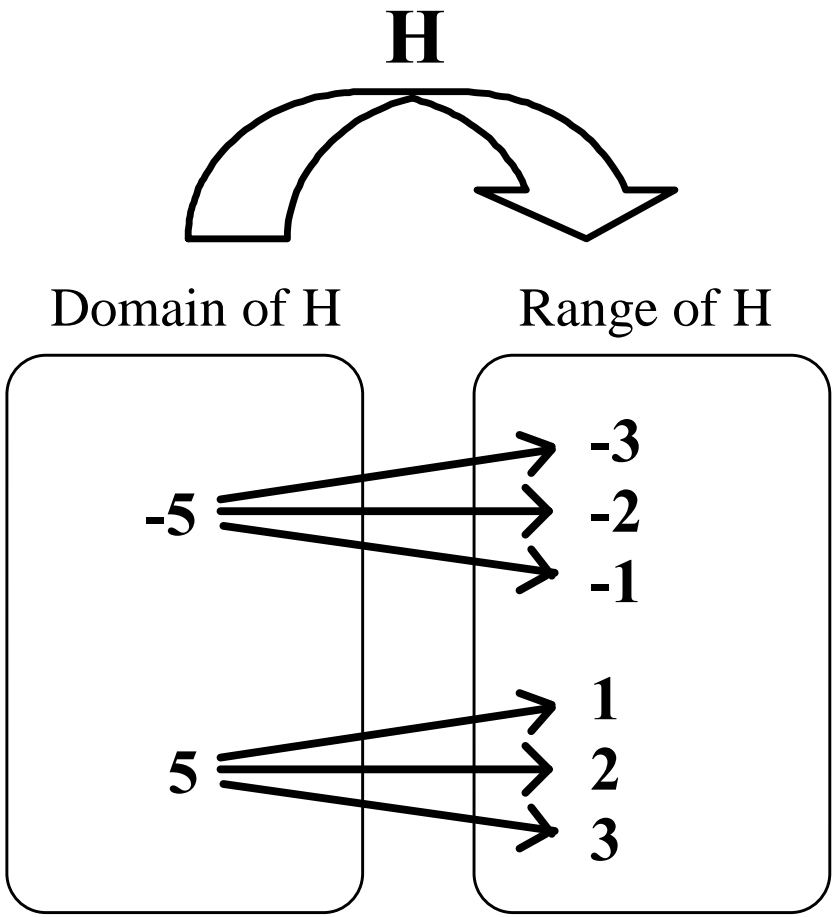

Graph the relation.

6. H = { (-5, -3) , (-5, -2) , (-5, -1) , (5, 1) , (5, 2) , (5, 3) }

General Algebra II Unit 6 Class WS #1

Relation: A relation is a set of ordered pairs.

A relation is given using a mapping diagram in each problem.

(b)

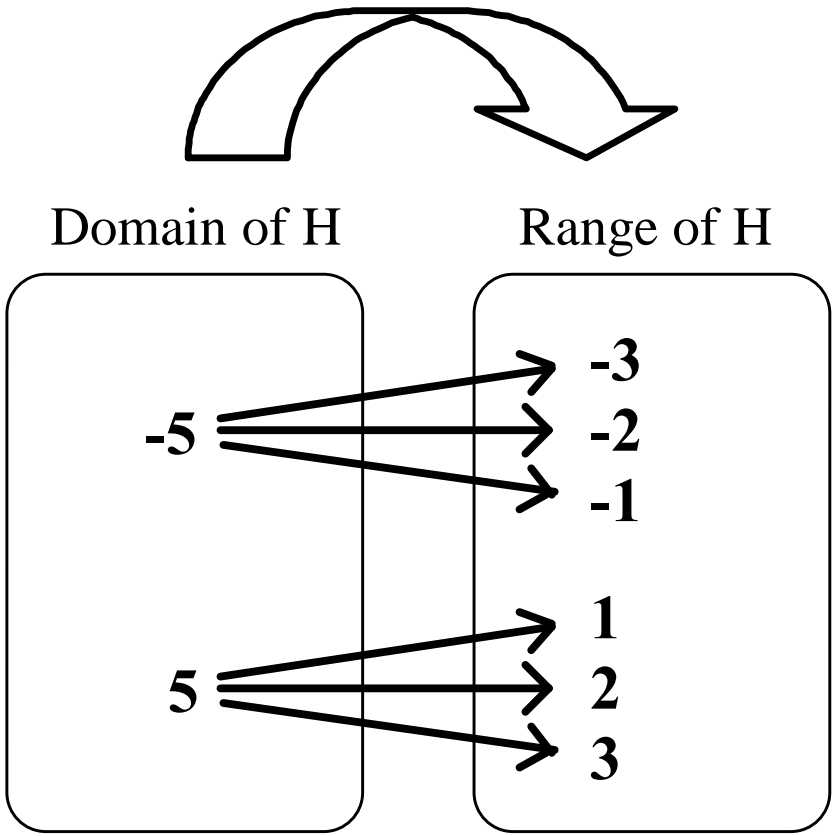

Graph the relation.

6. H = { (-5, -3) , (-5, -2) , (-5, -1) , (5, 1) , (5, 2) , (5, 3) }

H

b.

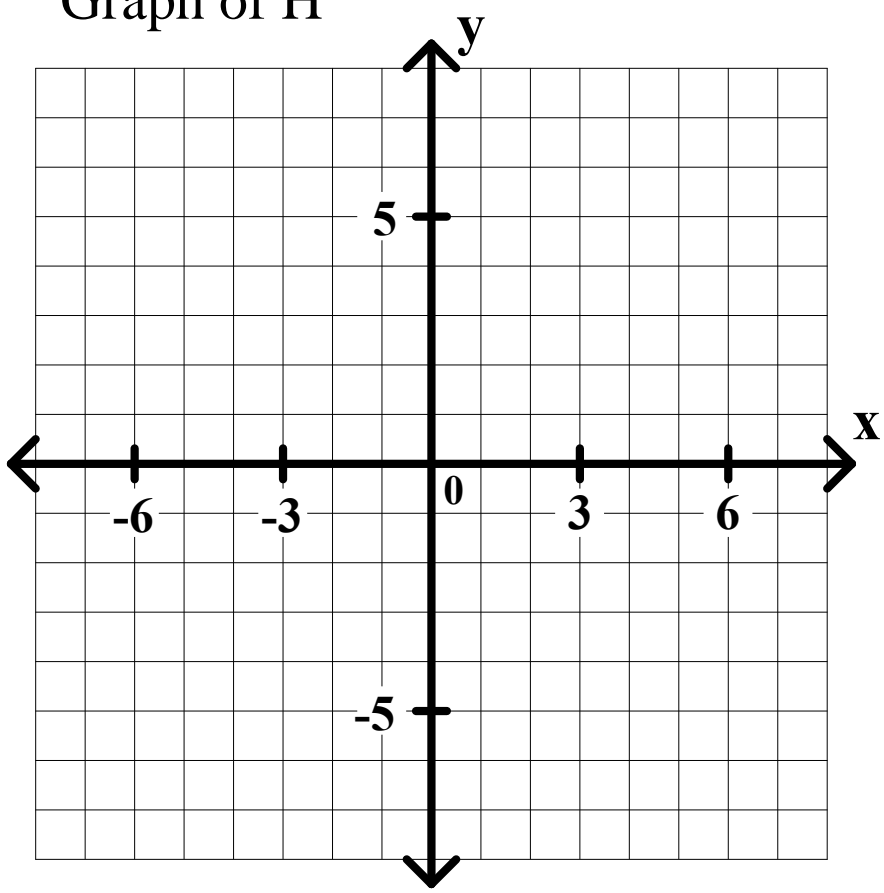

Graph of H

General Algebra II Unit 6 Class WS #1

Relation: A relation is a set of ordered pairs.

A relation is given using a mapping diagram in each problem.

(b) Graph the relation.

6.

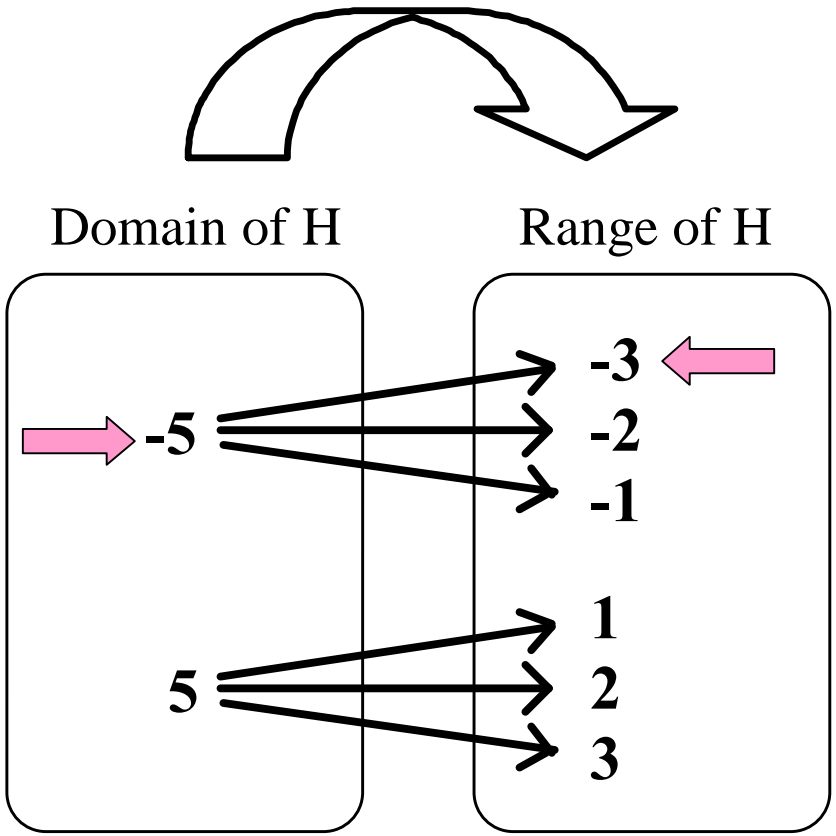

H = { (-5, -3) , (-5, -2) , (-5, -1) , (5, 1) , (5, 2) , (5, 3) }

H

b.

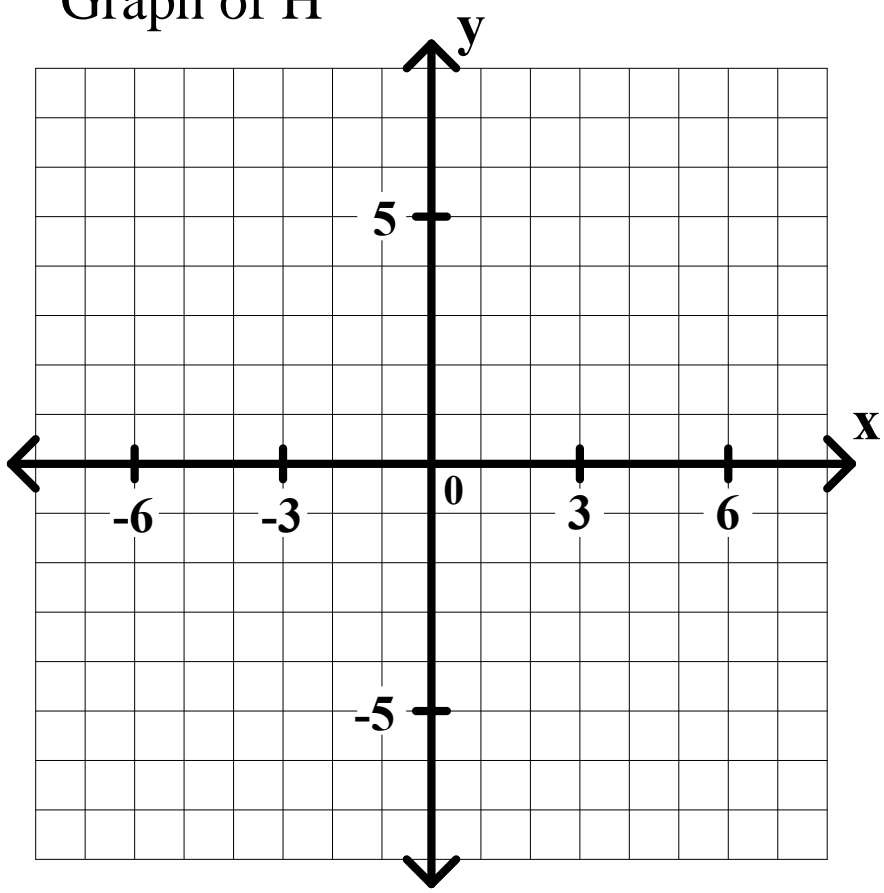

Graph of H

General Algebra II Unit 6 Class WS #1

Relation: A relation is a set of ordered pairs.

A relation is given using a mapping diagram in each problem.

(b) Graph the relation.

6.

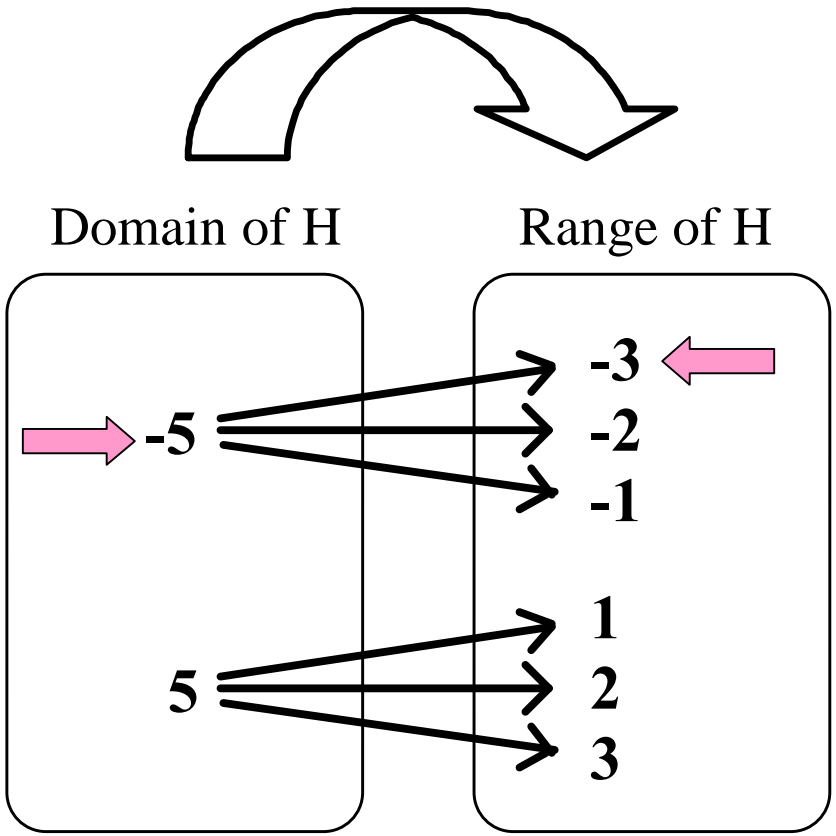

H = { (-5, -3) , (-5, -2) , (-5, -1) , (5, 1) , (5, 2) , (5, 3) }

H

b.

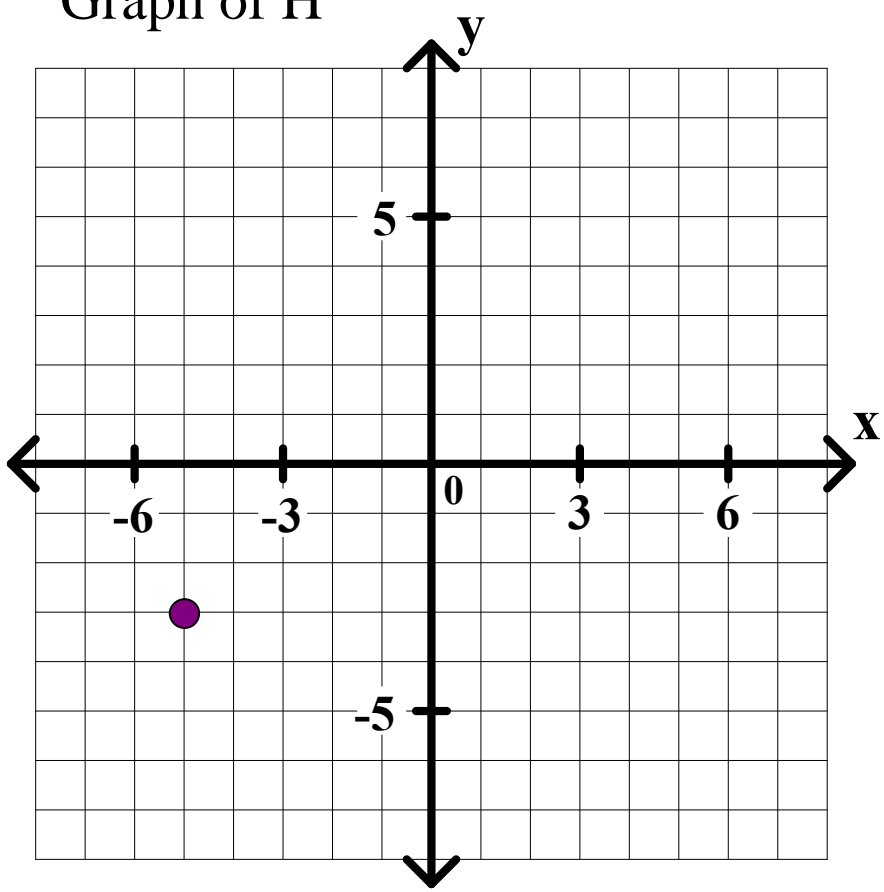

Graph of H

General Algebra II Unit 6 Class WS #1

Relation: A relation is a set of ordered pairs.

A relation is given using a mapping diagram in each problem.

(b) Graph the relation.

6.

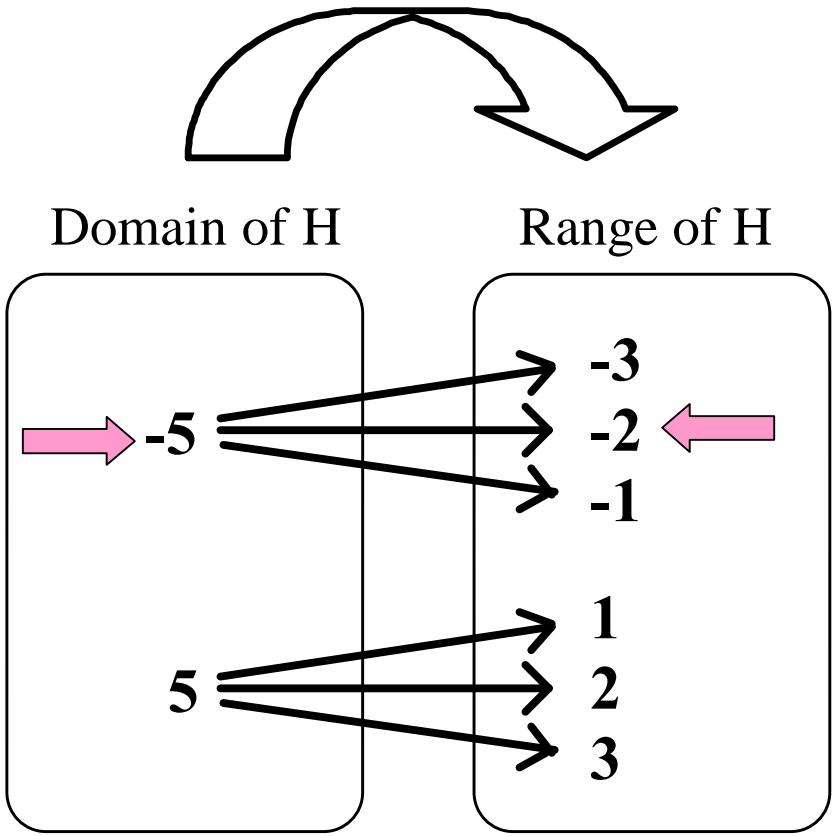

H = { (-5, -3) , (-5, -2) , (-5, -1) , (5, 1) , (5, 2) , (5, 3) }

H

b.

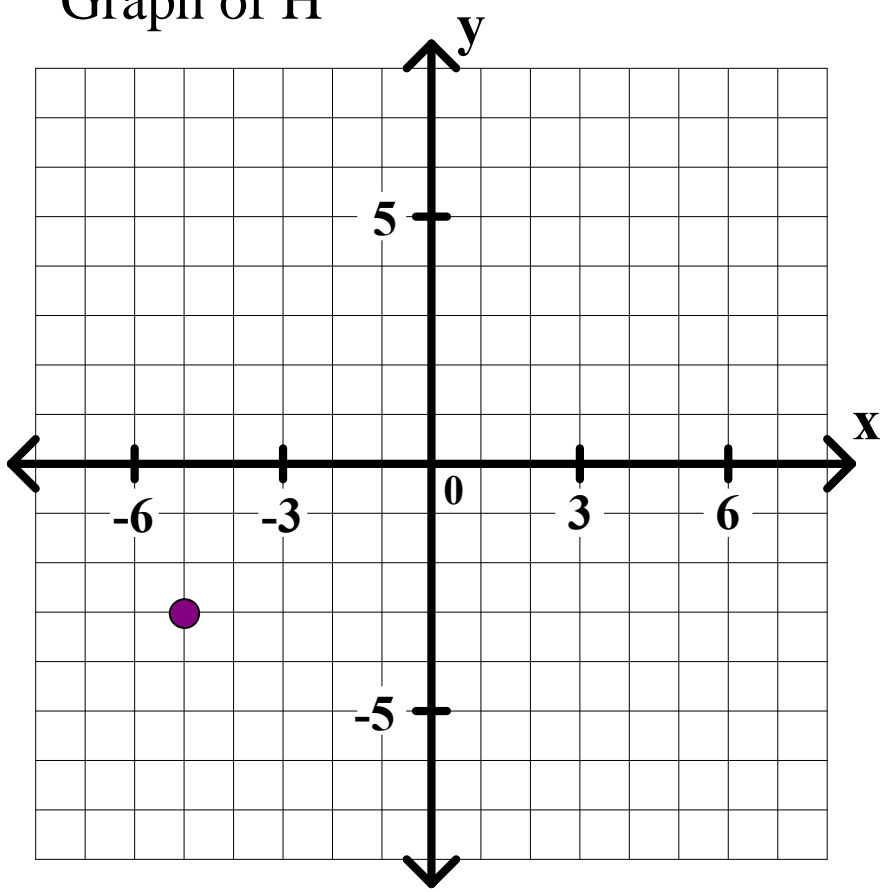

Graph of H

General Algebra II Unit 6 Class WS #1

Relation: A relation is a set of ordered pairs.

A relation is given using a mapping diagram in each problem.

(b) Graph the relation.

6.

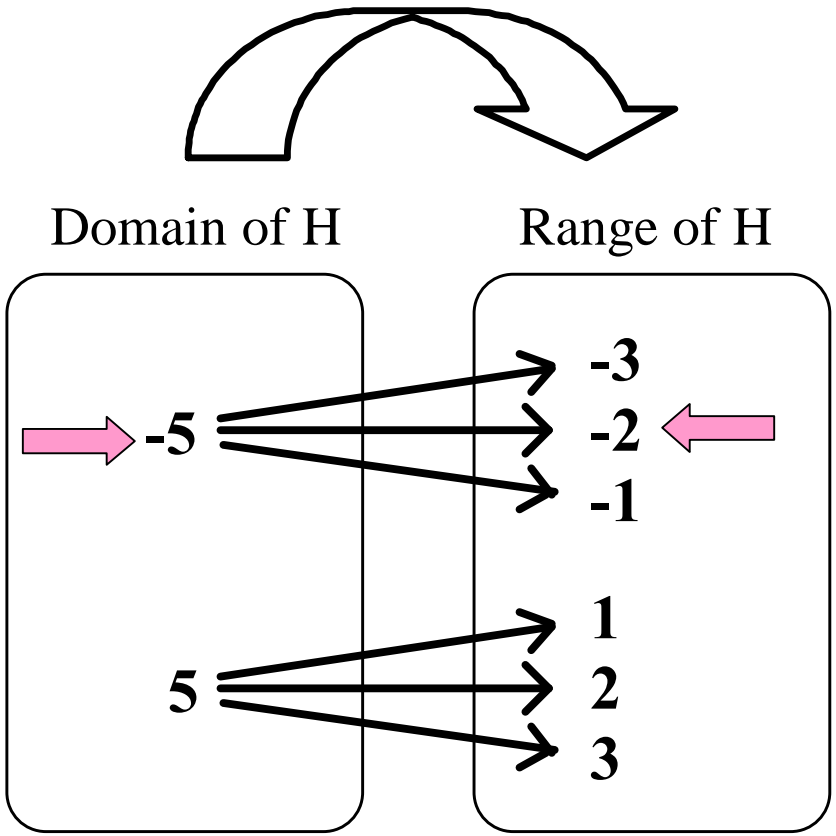

H = { (-5, -3) , (-5, -2) , (-5, -1) , (5, 1) , (5, 2) , (5, 3) }

H

b. Graph of H

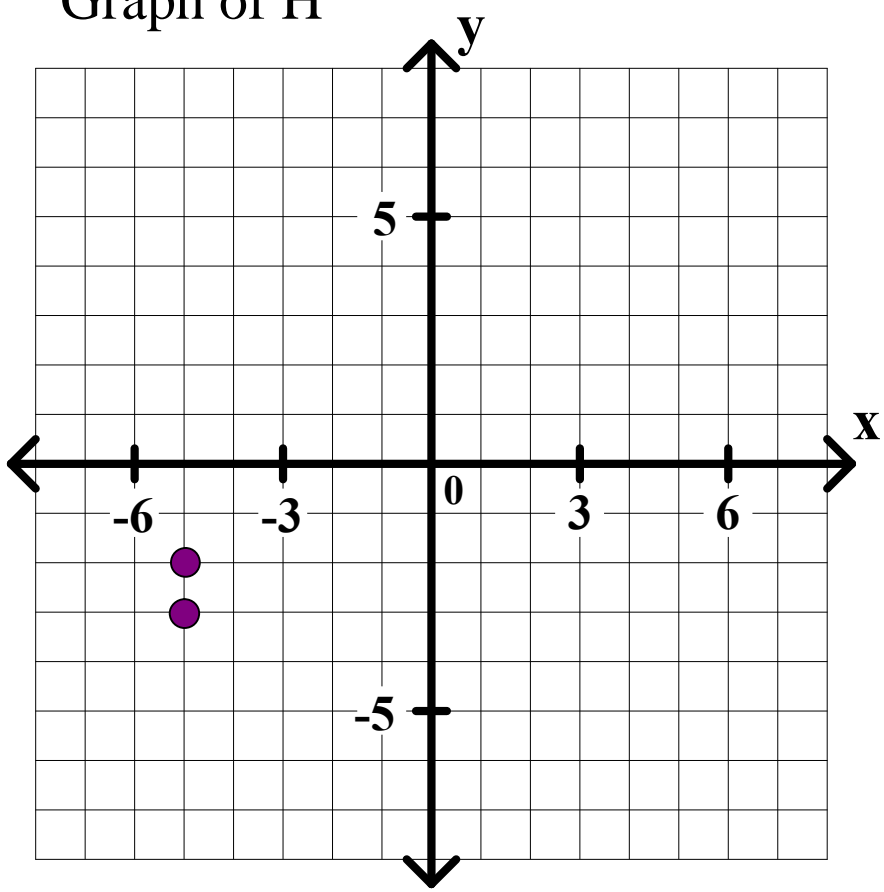

General Algebra II Unit 6 Class WS #1

Relation: A relation is a set of ordered pairs.

A relation is given using a mapping diagram in each problem.

(b) Graph the relation.

6.

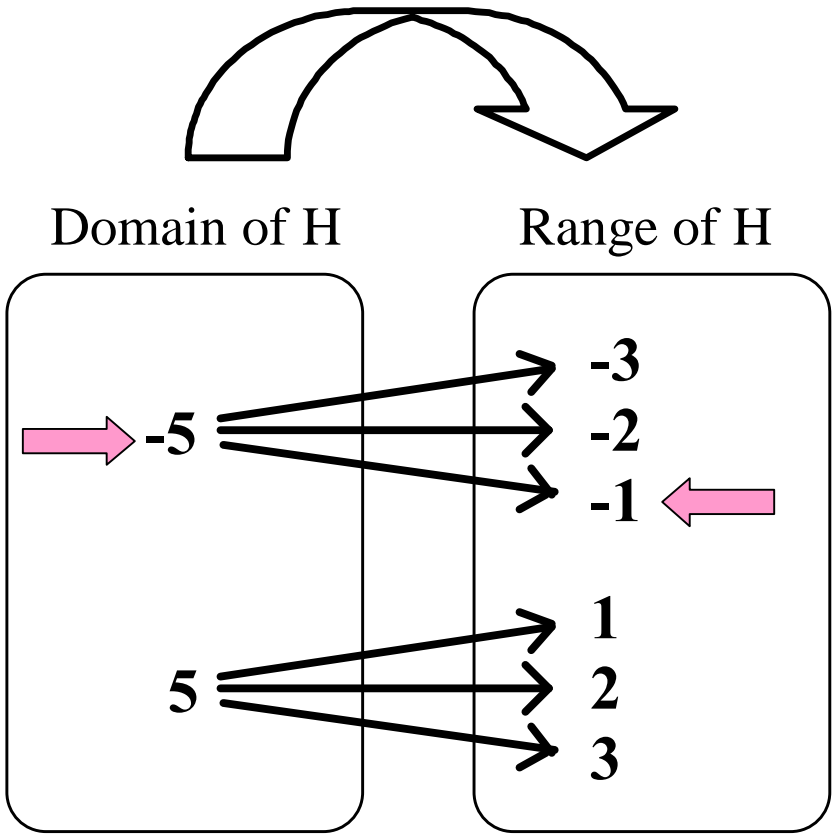

H = { (-5, -3) , (-5, -2) , (-5, -1) , (5, 1) , (5, 2) , (5, 3) }

H

b. Graph of H

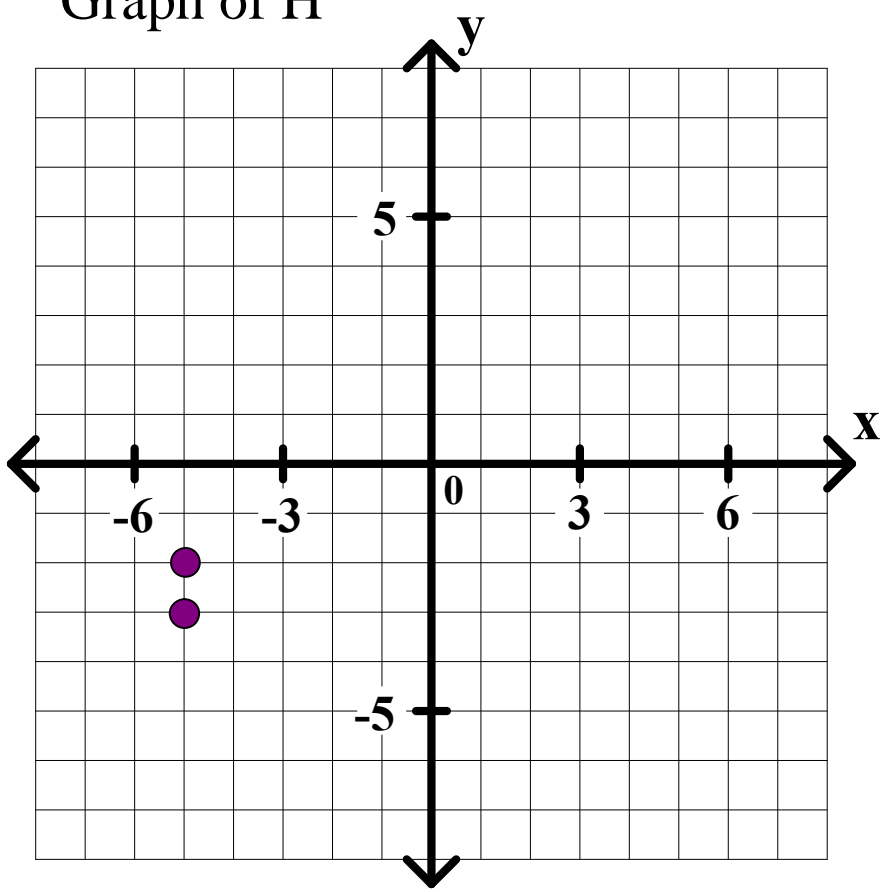

General Algebra II Unit 6 Class WS #1

Relation: A relation is a set of ordered pairs.

A relation is given using a mapping diagram in each problem.

(b) Graph the relation.

6.

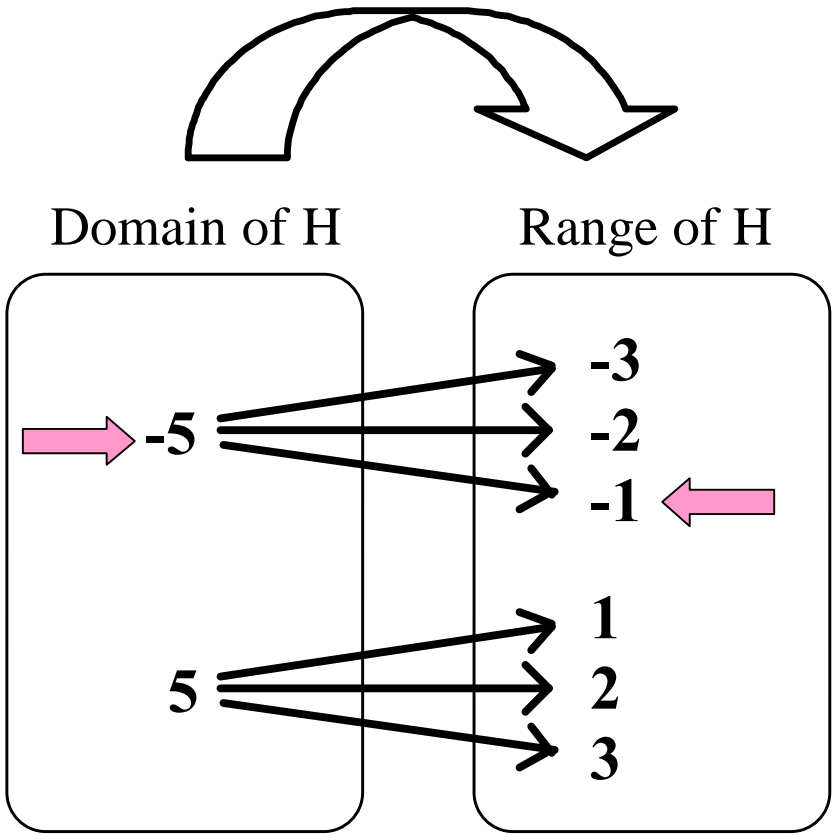

H = { (-5, -3) , (-5, -2) , (-5, -1) , (5, 1) , (5, 2) , (5, 3) }

H

b. Graph of H

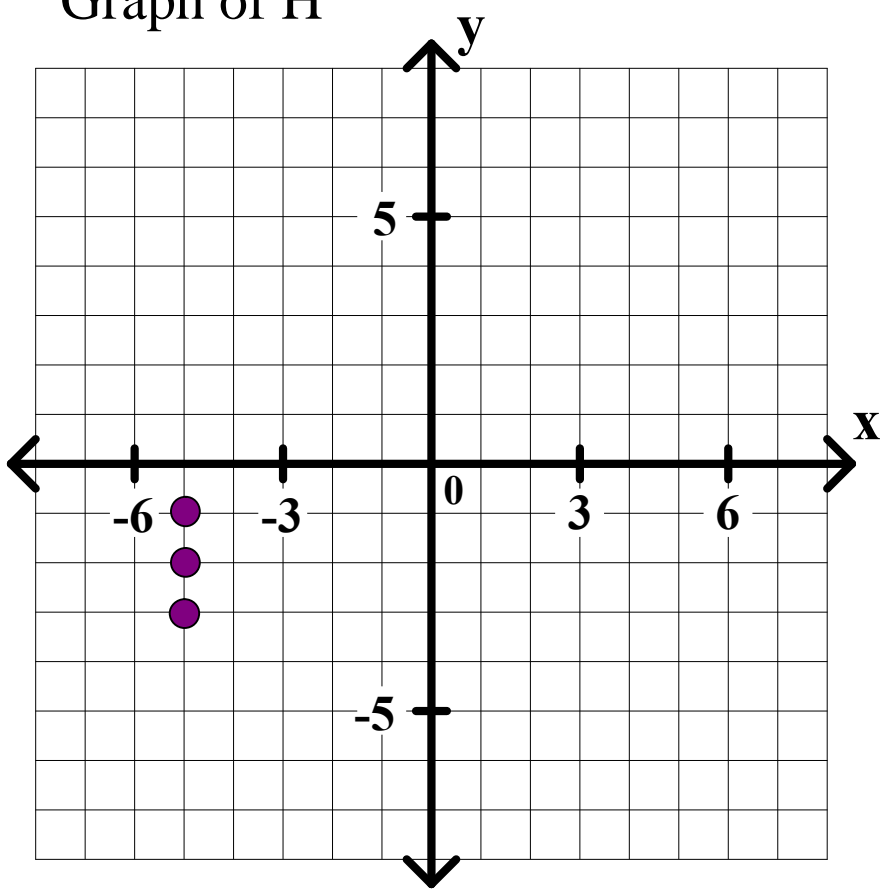

General Algebra II Unit 6 Class WS #1

Relation: A relation is a set of ordered pairs.

A relation is given using a mapping diagram in each problem.

(b) Graph the relation.

6.

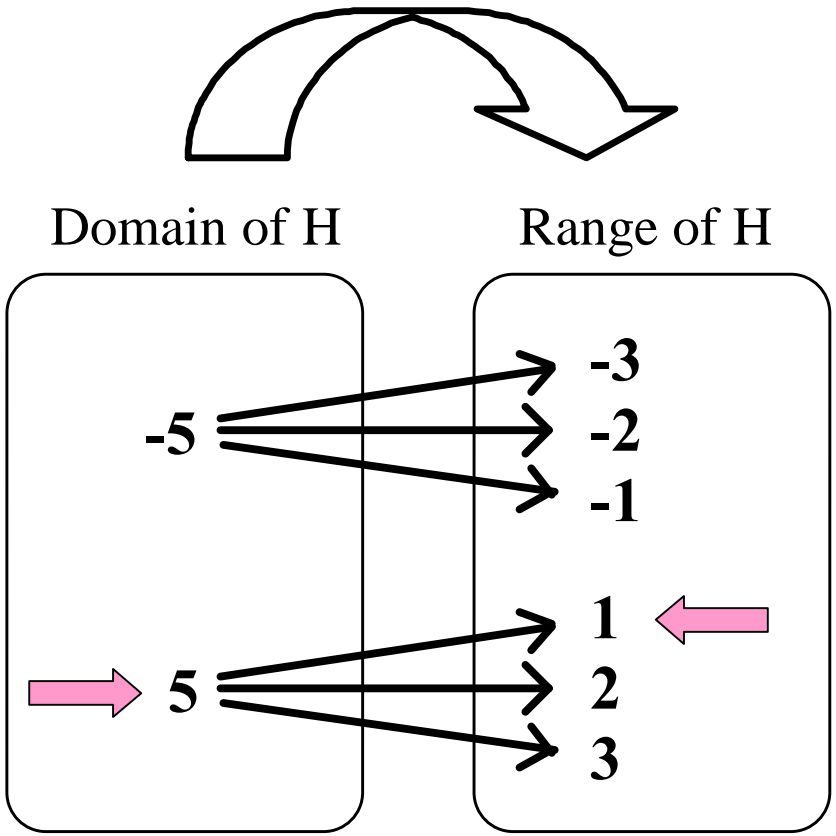

H = { (-5, -3) , (-5, -2) , (-5, -1) , (5, 1) , (5, 2) , (5, 3) }

H

b. Graph of H

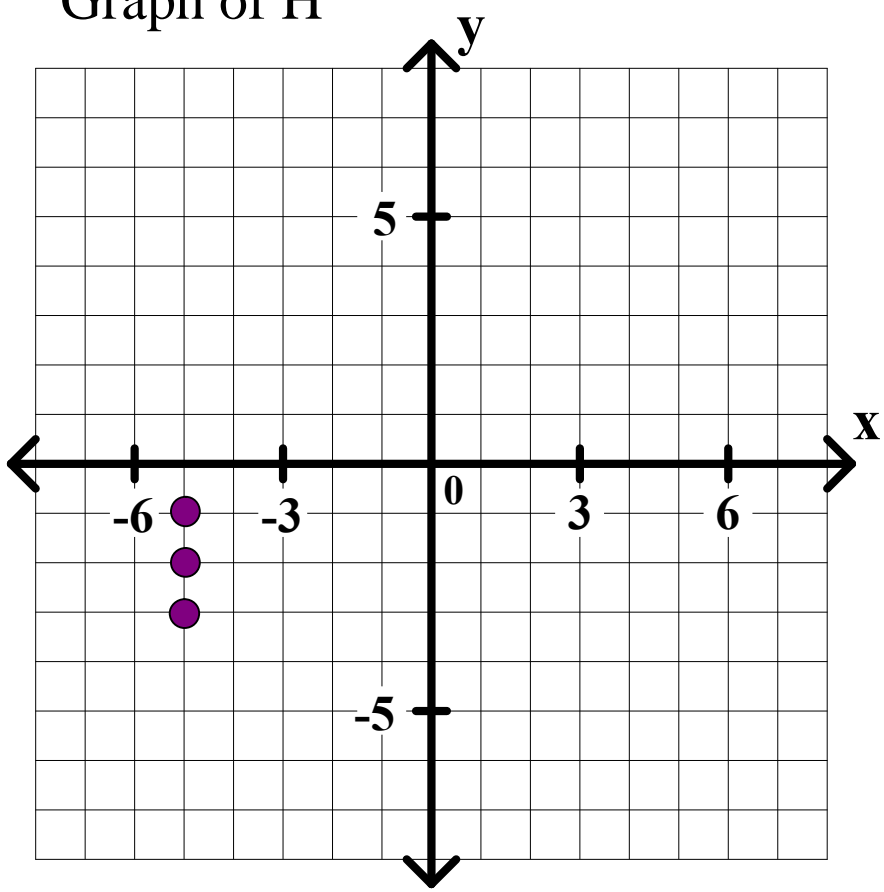

General Algebra II Unit 6 Class WS #1

Relation: A relation is a set of ordered pairs.

A relation is given using a mapping diagram in each problem.

(b) Graph the relation.

6.

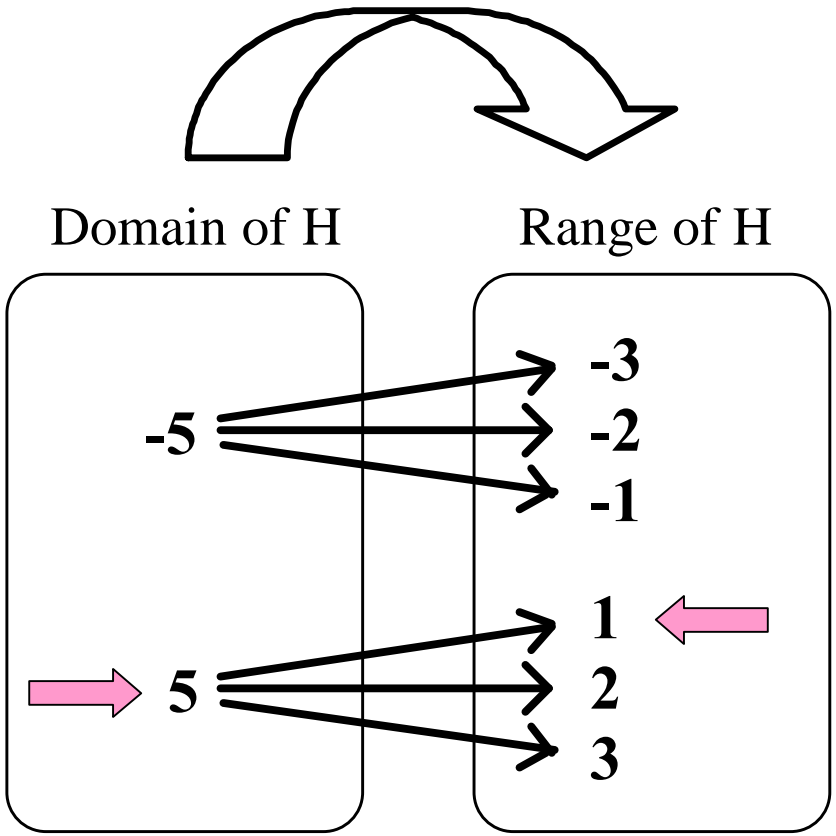

H = { (-5, -3) , (-5, -2) , (-5, -1) , (5, 1) , (5, 2) , (5, 3) }

H

b. Graph of H

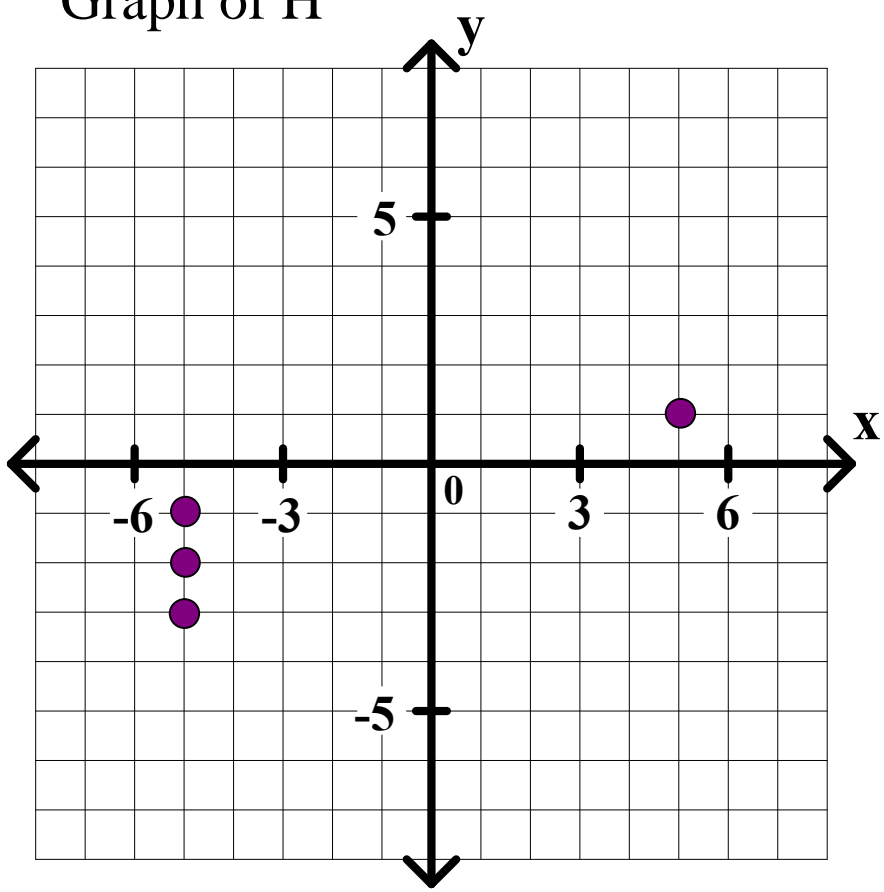

General Algebra II Unit 6 Class WS #1

Relation: A relation is a set of ordered pairs.

A relation is given using a mapping diagram in each problem.

(b) Graph the relation.

6.

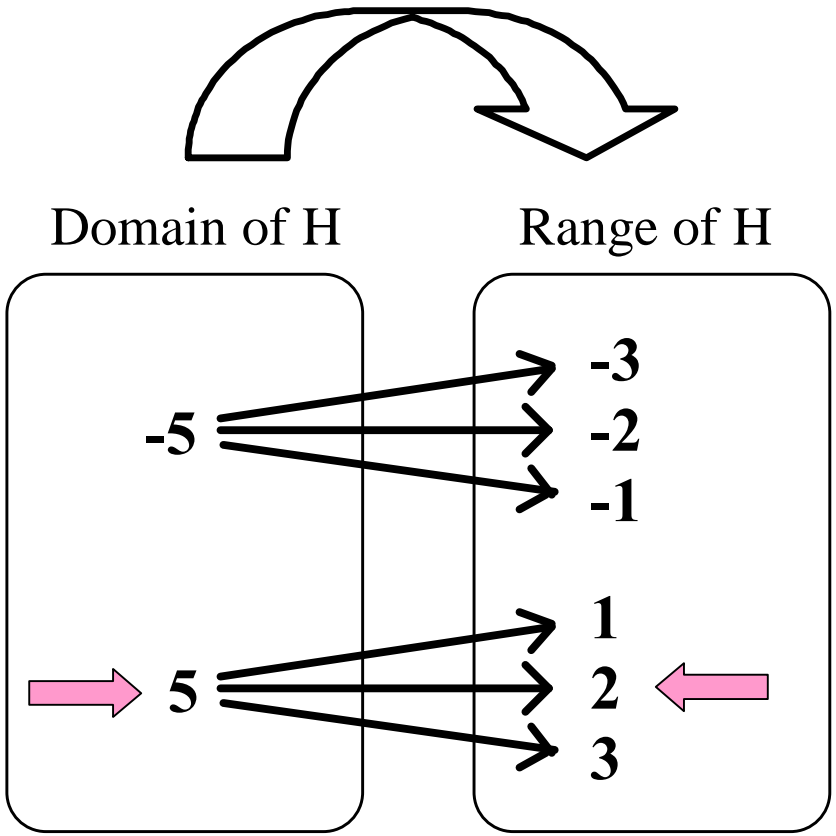

H = { (-5, -3) , (-5, -2) , (-5, -1) , (5, 1) , (5, 2) , (5, 3) }

H

b. Graph of H

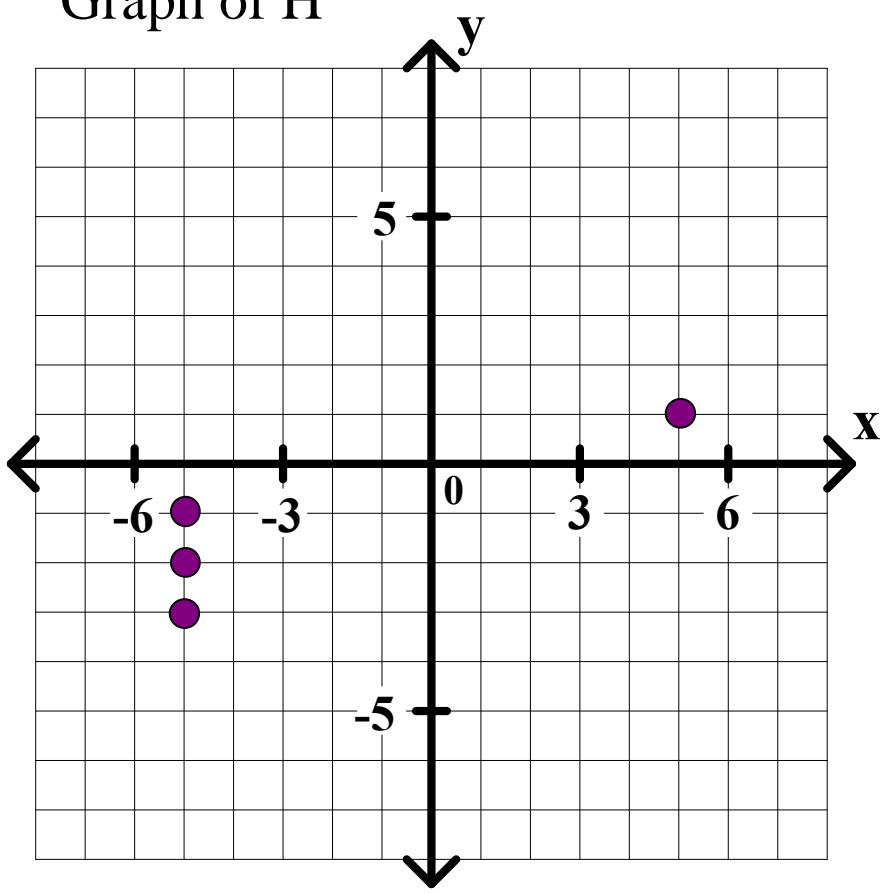

General Algebra II Unit 6 Class WS #1

Relation: A relation is a set of ordered pairs.

A relation is given using a mapping diagram in each problem.

(b) Graph the relation.

6.

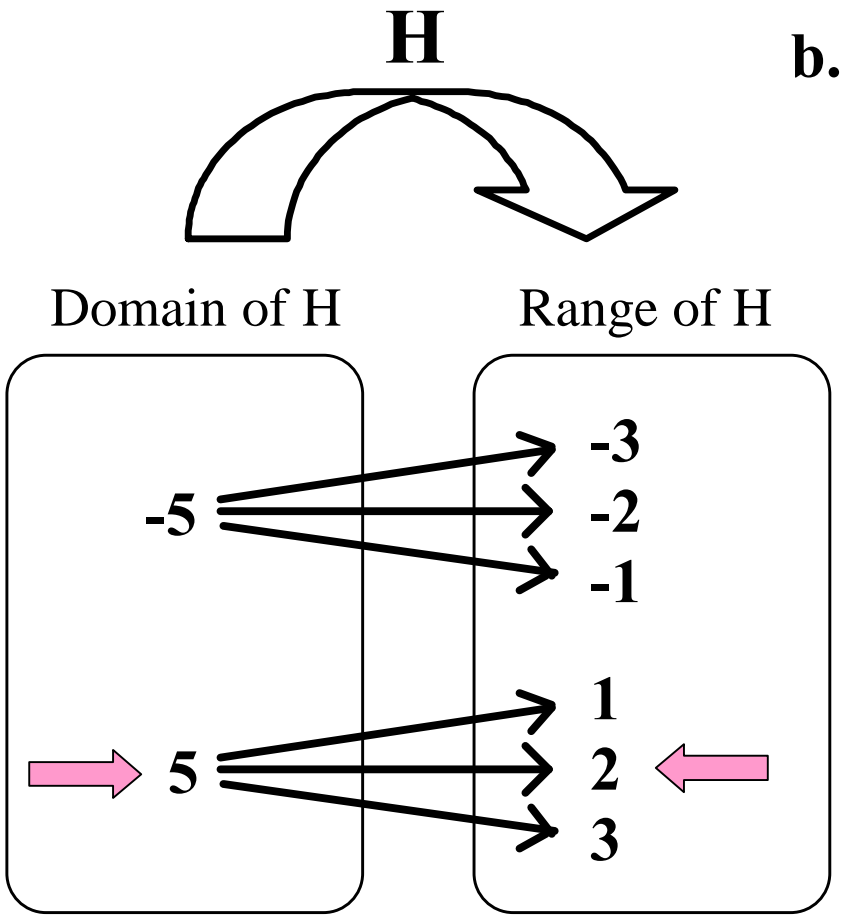

H = { (-5, -3) , (-5, -2) , (-5, -1) , (5, 1) , (5, 2) , (5, 3) }

b.

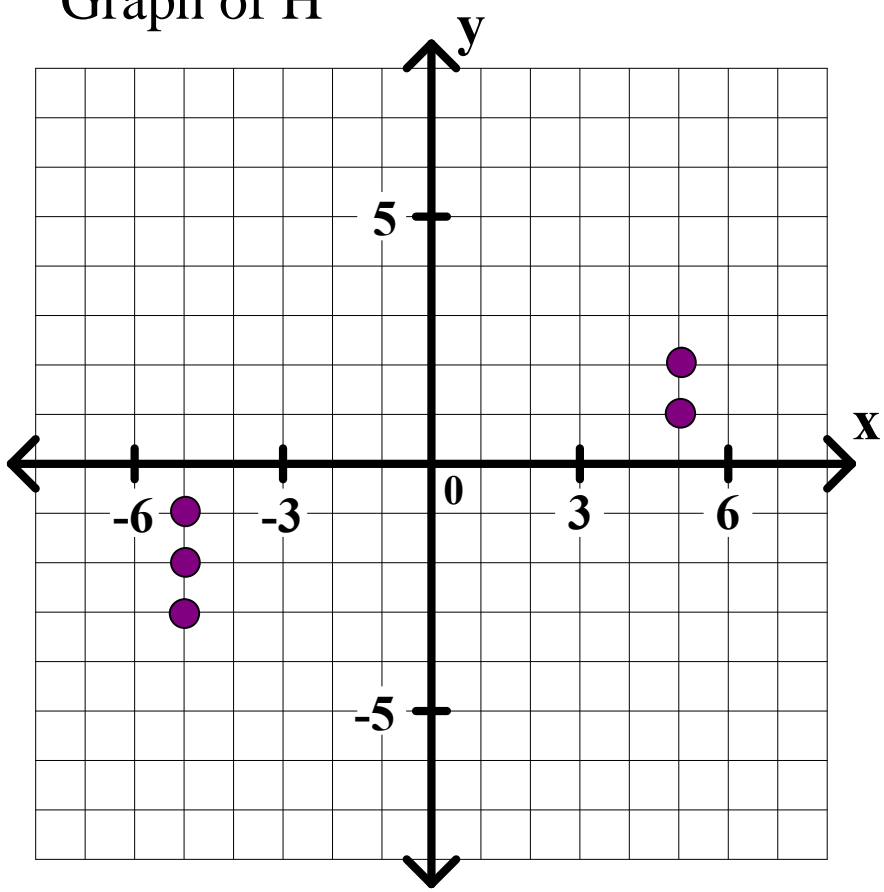

Graph of H

General Algebra II Unit 6 Class WS #1

Relation: A relation is a set of ordered pairs.

A relation is given using a mapping diagram in each problem.

(b) Graph the relation.

6. H = { (-5, -3) , (-5, -2) , (-5, -1) , (5, 1) , (5, 2) , (5, 3) }

H

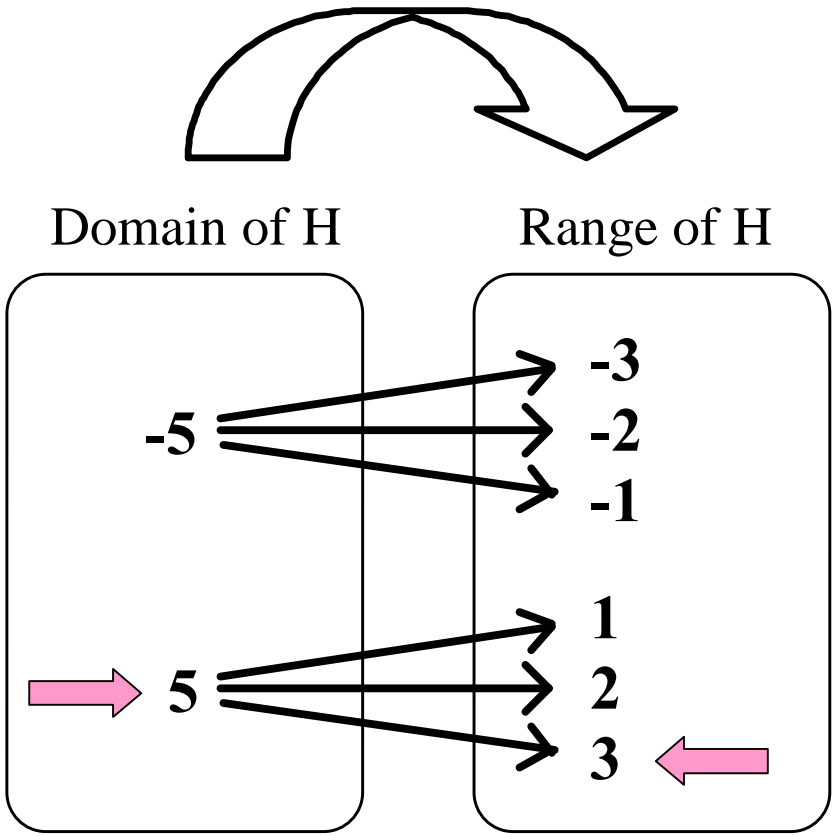

b.

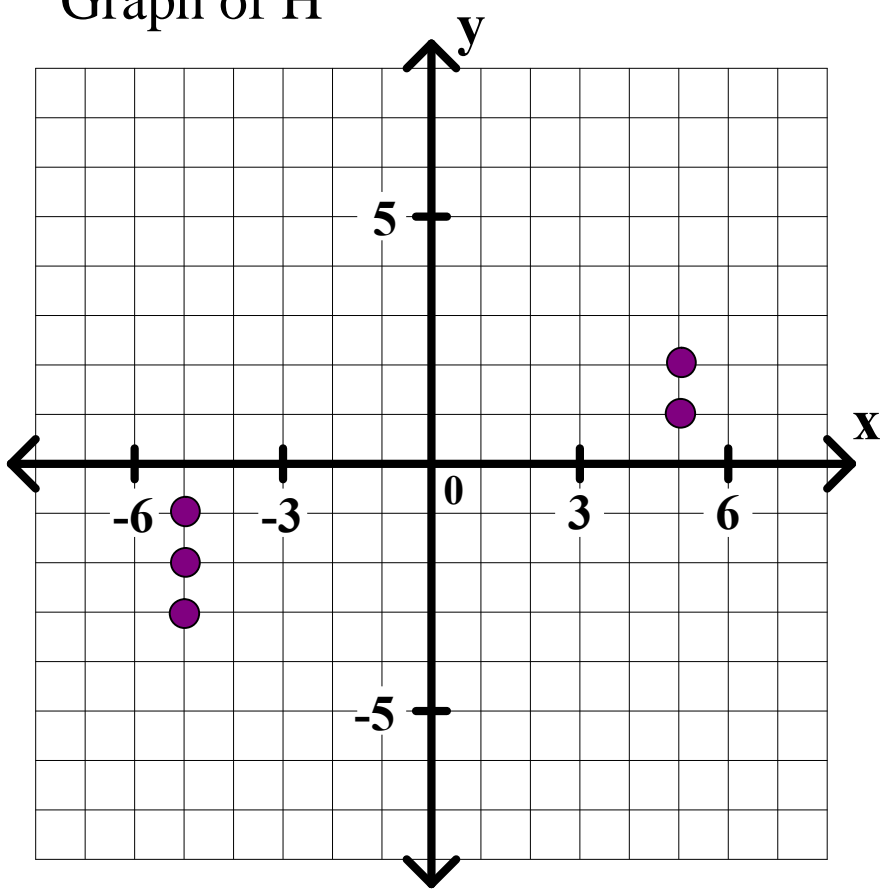

Graph of H

General Algebra II Unit 6 Class WS #1

Relation: A relation is a set of ordered pairs.

A relation is given using a mapping diagram in each problem.

(b) Graph the relation.

6.

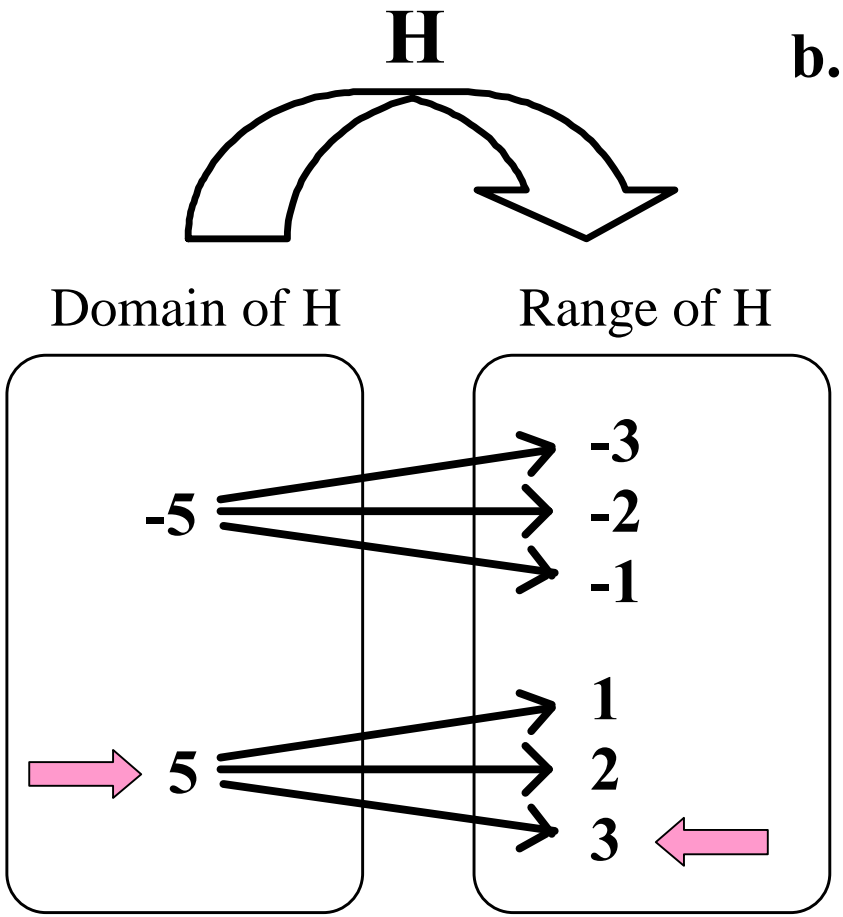

H = { (-5, -3) , (-5, -2) , (-5, -1) , (5, 1) , (5, 2) , (5, 3) }

b.

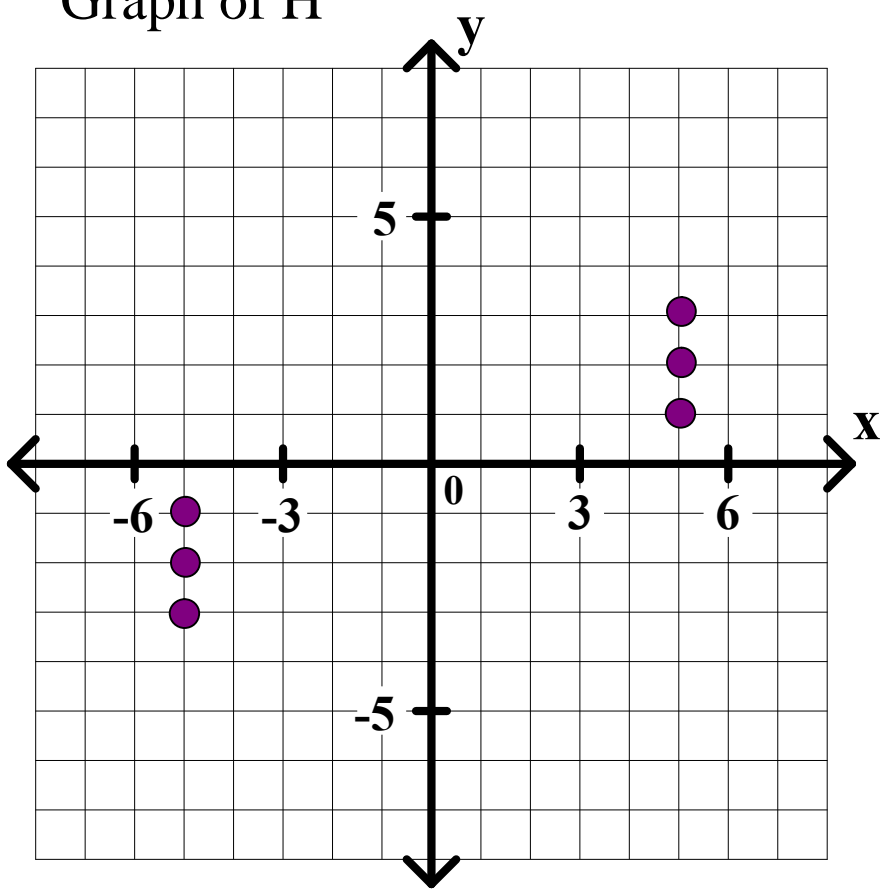

Graph of H

General Algebra II Unit 6 Class WS #1

Relation: A relation is a set of ordered pairs.

A relation is given using a mapping diagram in each problem.

(b) Graph the relation.

6.

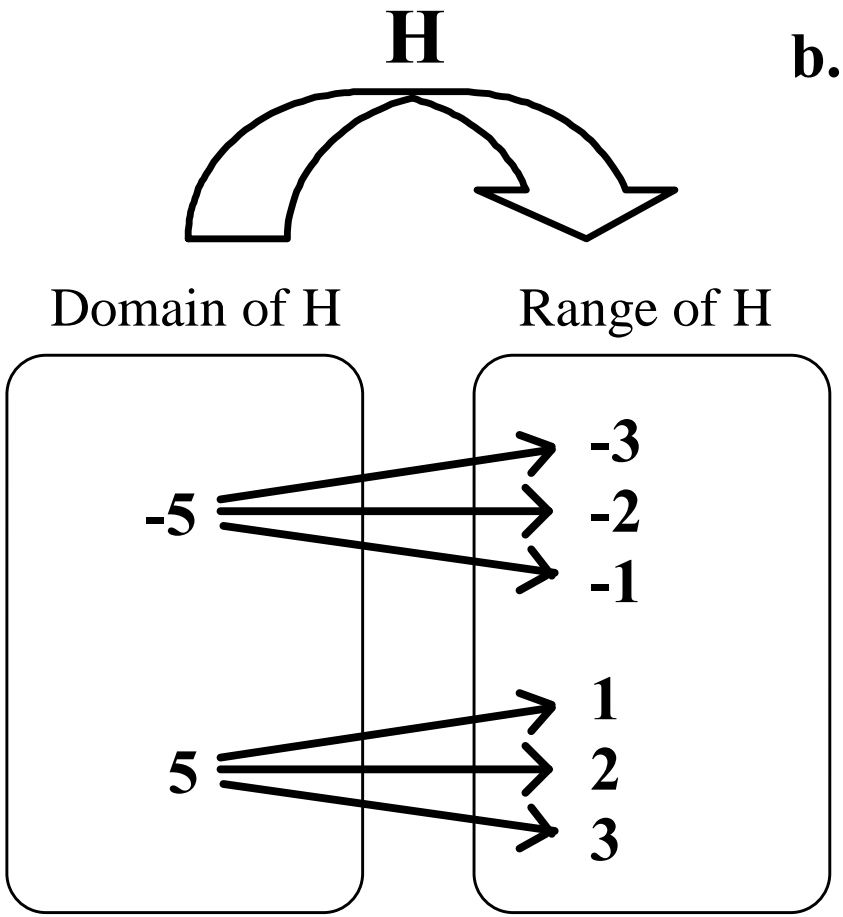

H = { (-5, -3) , (-5, -2) , (-5, -1) , (5, 1) , (5, 2) , (5, 3) }

b.

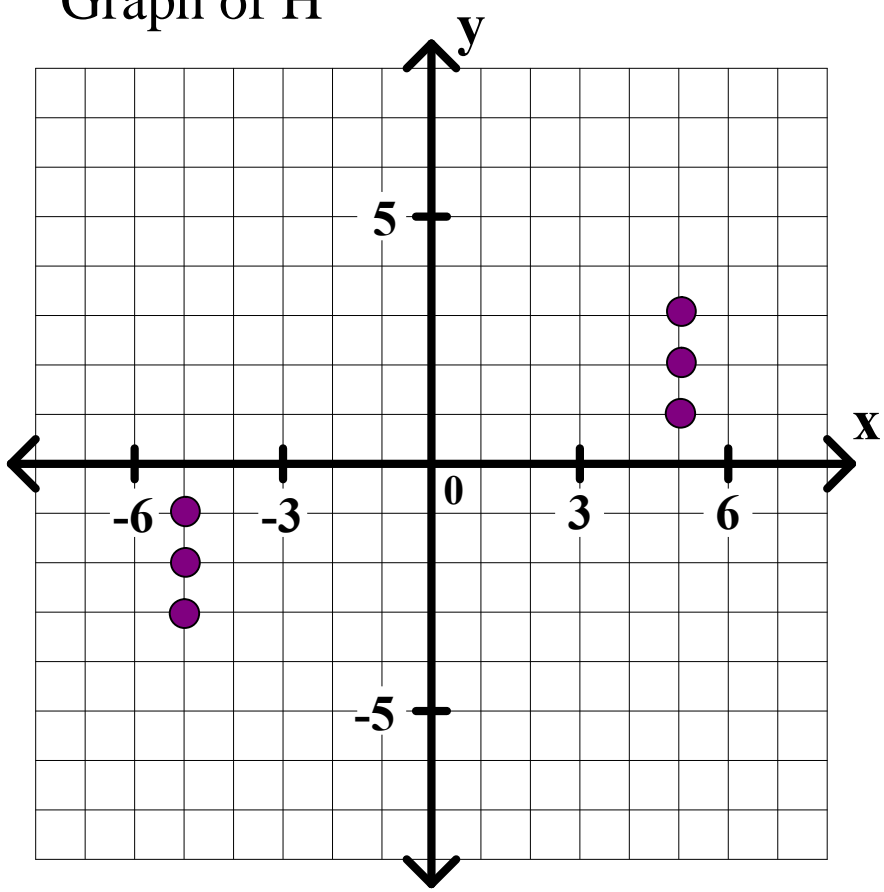

Graph of H

General Algebra II Unit 6 Class WS #1

Relation: A relation is a set of ordered pairs.

A relation is given using a mapping diagram in each problem.

(b) Graph the relation.

6. H = { (-5, -3) , (-5, -2) , (-5, -1) , (5, 1) , (5, 2) , (5, 3) }

H

b.

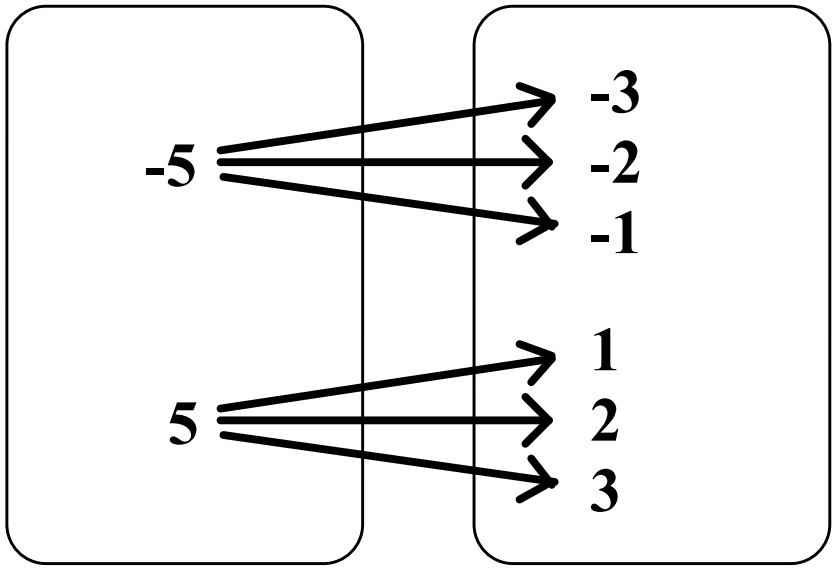

Graph of H

Good luck on your homework !!

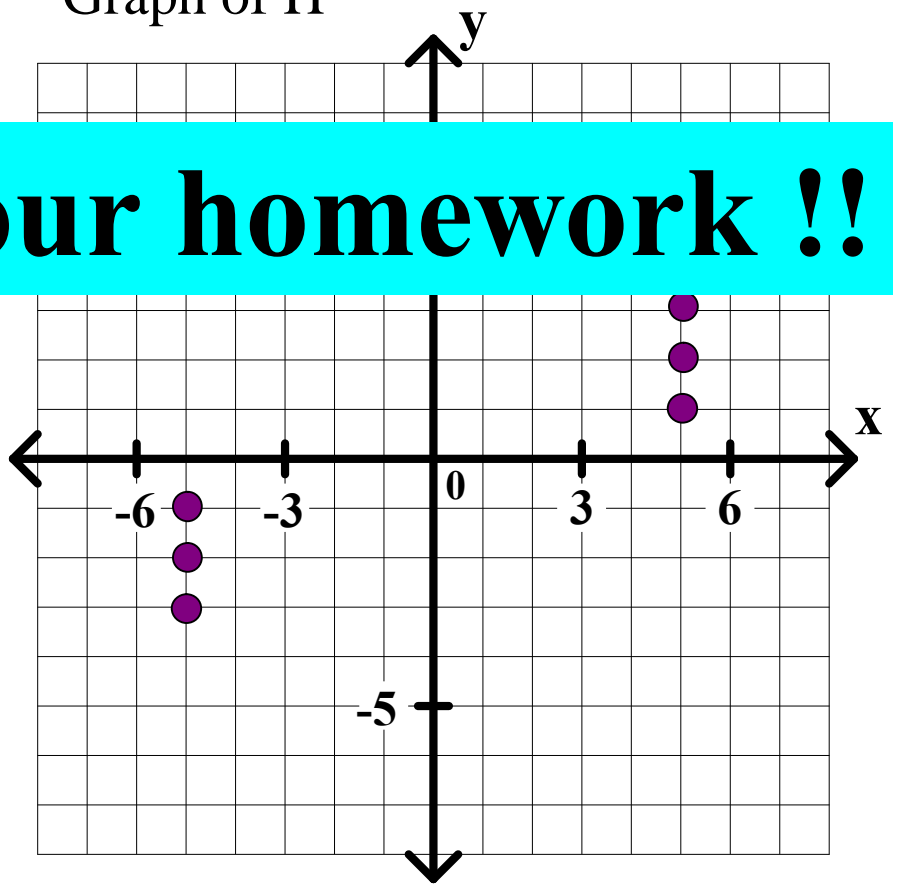