Algebra I Class Worksheet #1 Unit 8 page 1 _____

In each problem below a relation is given using the listing method. In each case you are to

(a) graph the relation and

(b) complete the mapping diagram for the relation.

1. A = { (-5 , 6) , (-3 , 3) , (-1 , 0) , (1, -3) , (3 , -6) }

(a)

Graph of A

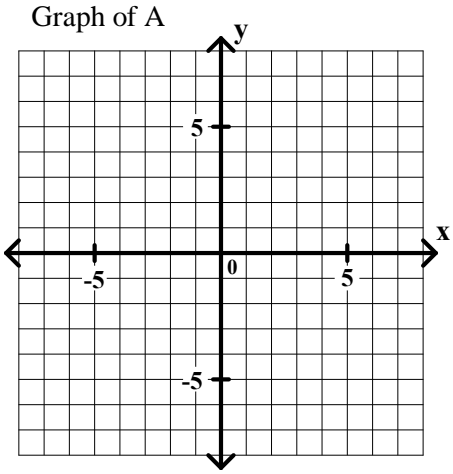

(b)

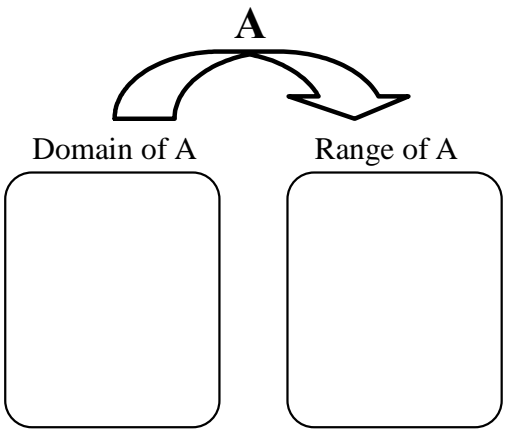

2. B = { (-4 , 3) , (-4 , 0) , (-4 , -3) , (0, 0) , (4 , 3) , (4 , 0) , (4 , -3) }

(a)

Graph of B

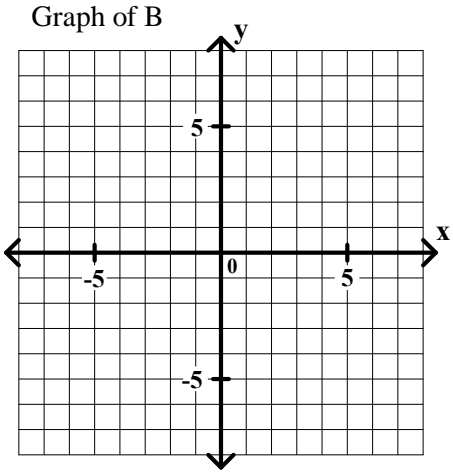

(b)

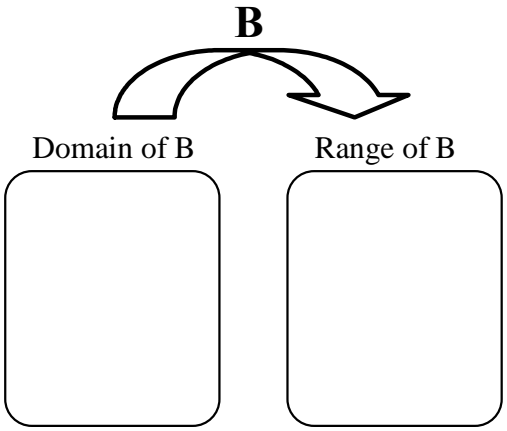

Algebra I Class Worksheet #1 Unit 8 page 2

In each problem below a relation is given using a graph. In each case you are to

(a) describe the relation using the listing method and

(b) complete the mapping diagram for the relation.

3. (a) C = _____

Graph of C

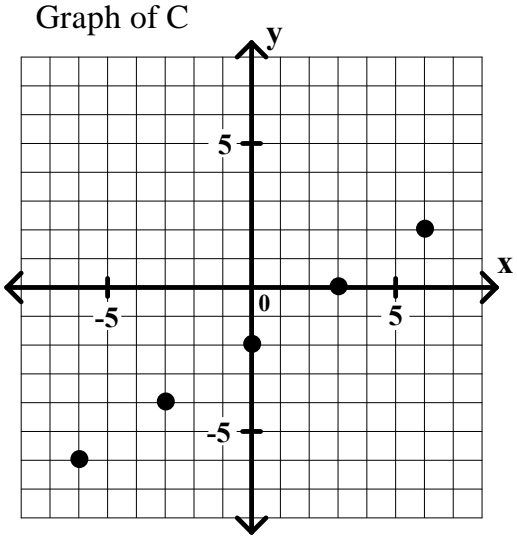

(b)

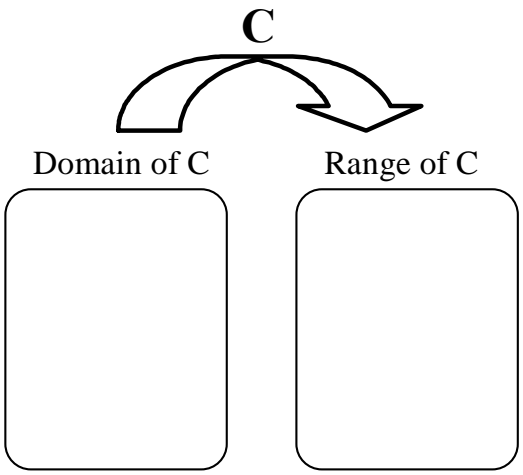

4. (a) F = _____

Graph of F

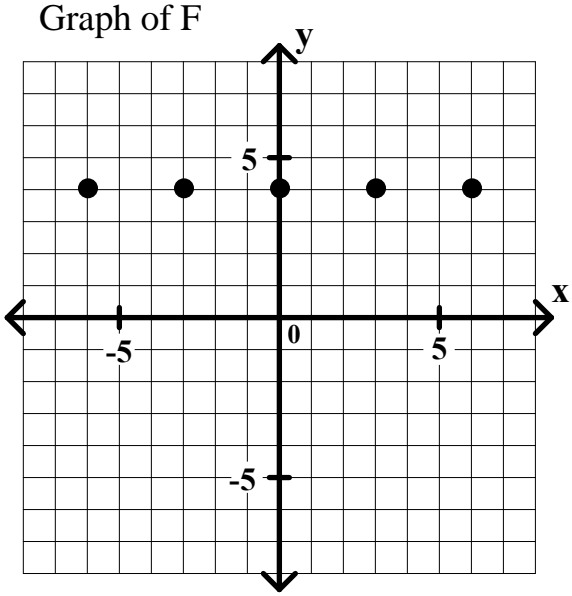

(b)

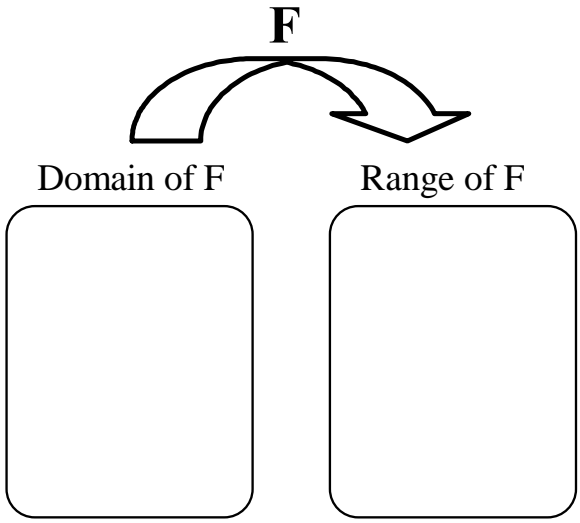

Algebra I Class Worksheet #1 Unit 8 page 3

In each problem below a relation is given using a mapping diagram. In each case you are to

(a) describe the relation using the listing method and

(b) graph the relation.

5. (a) G = _____

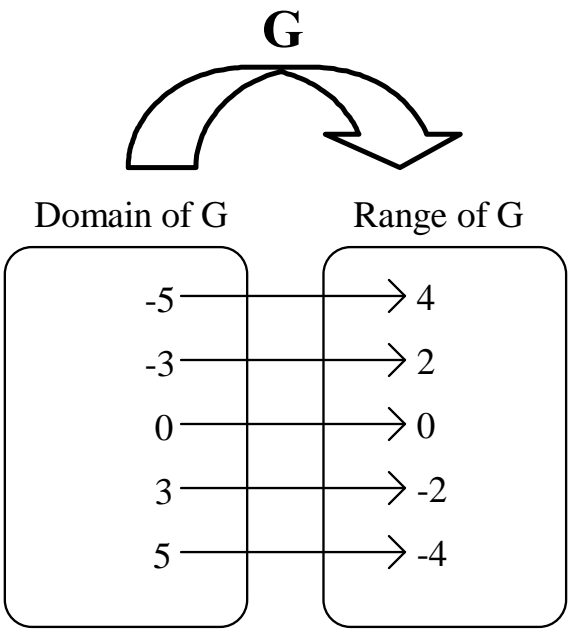

(b)

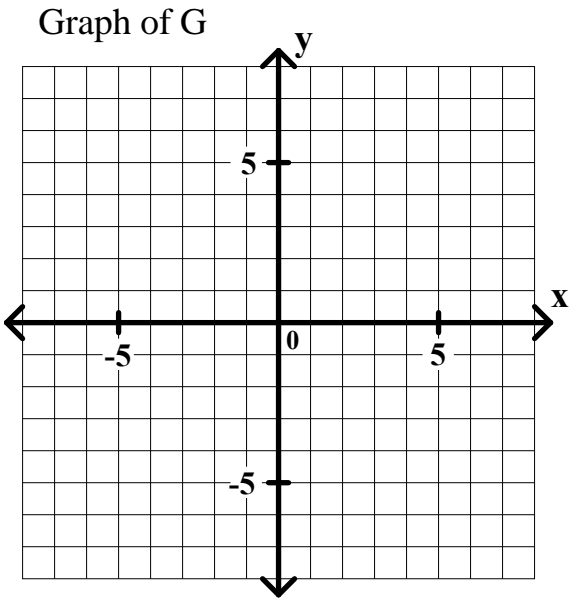

6. (a) H = _____

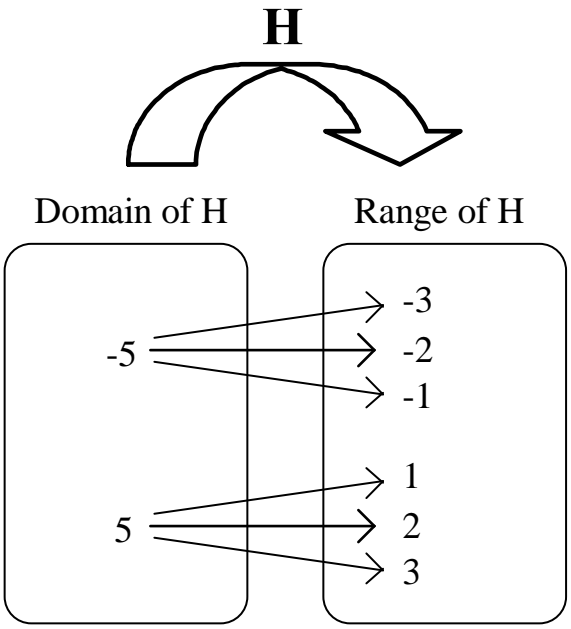

(b)

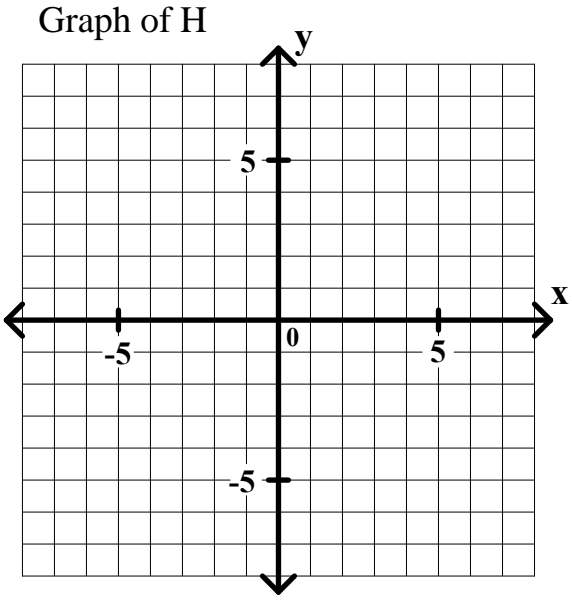